Combined Graduate Level Examination 2024 Tier I

Exam Date	19/09/2024
Exam Time	9:00 AM - 10:00 AM
Subject	Combined Graduate Level Examination Tier I

Section : **General Intelligence and Reasoning**

Q.1 **17 is related to 21 following a certain logic. Following the same logic, 22 is related to 36. To which of the following is 29 related, following the same logic? (NOTE : Operations should be performed on the whole numbers, without breaking down the numbers into its constituent digits. E.g. 13 – Operations on 13 such as adding /deleting /multiplying etc., to 13 can be performed. Breaking down 13 into 1 and 3 and then performing mathematical operations on 1 and 3 is not allowed.)**

Ans

✗ 1. 58

✗ 2. 49

✗ 3. 46

✓ 4. 57

Q.2 **Read the given statements and conclusions carefully. Assuming that the information given in the statements is true, even if it appears to be at variance with commonly known facts, decide which of the given conclusion(s) logically follow(s) from the statements.**

Statements:
Some eagles are sparrows.
All sparrows are parrots.
No parrot is a penguin.

Conclusions:
(I) Some parrots are eagles.
(II) No penguin is a sparrow.

Ans

✓ 1. Both conclusions I and II follow.

✗ 2. Neither conclusion I nor II follows.

✗ 3. Only conclusion II follows.

✗ 4. Only conclusion I follows.

Q.3 **Which of the following numbers will replace the question mark (?) in the given series?**
3, 17, 83, 329, ?, 1961

Ans

✓ 1. 983

✗ 2. 883

✗ 3. 880

✗ 4. 980

Q.4

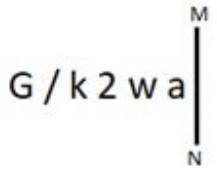

Select the correct mirror image of the given figure when the mirror is placed at MN as shown below.

Ans

✔ 1. 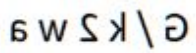

✘ 2. 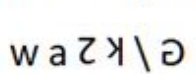

✘ 3.

✘ 4. 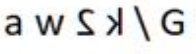

Q.5 In a certain code language, 'TOUGH' is coded as '89251' and 'GHOST' is coded as '93258'. What is the code for 'S' in the given code language?

Ans

✘ 1. 9

✔ 2. 3

✘ 3. 8

✘ 4. 1

Q.6

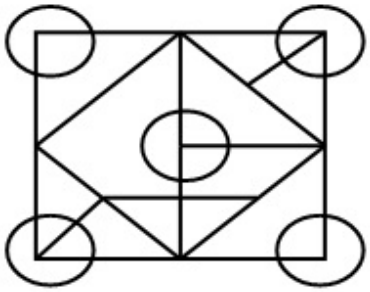

How many triangles are there in the given figure?

Ans

✘ 1. 14

✘ 2. 13

✘ 3. 16

✔ 4. 15

Q.7 Which number will come in the place of the question mark (?) in the following equation if '+' and '−' are interchanged and '×' and '÷' are interchanged?
20 + 10 × 2 − 4 ÷ 5 = ?

Ans

✘ 1. 45

✘ 2. 30

✔ 3. 35

✘ 4. 40

Q.8 'Wander' is related to 'Ramble' in the same way as 'Stray' is related to '_____'.
(The words must be considered as meaningful English words and must not be related to each other based on the number of letters/number of consonants/vowels in the word.)

Ans

✘ 1. Trek

✘ 2. Steady

✔ 3. Random

✘ 4. Constant

Adda247

Q.9

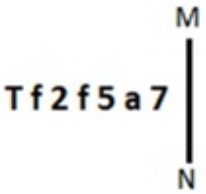

Select the correct mirror image of the given figure when the mirror is placed at MN.

Ans

✗ 1. 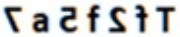

✗ 2. 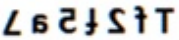

✓ 3. 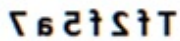

✗ 4. 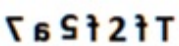

Q.10 **Two sets of numbers are given below. In each set of numbers, certain mathematical operation(s) on the first number result(s) in the second number. Similarly, certain mathematical operation(s) on the second number result(s) in the third number and so on. Which of the given options follows the same set of operations as in the given sets?**

(NOTE: Operations should be performed on the whole numbers, without breaking down the numbers into their constituent digits. E.g. 13 – Operations on 13 such as adding/subtracting/multiplying to 13 can be performed. Breaking down 13 into 1 and 3 and then performing mathematical operations on 1 and 3 is not allowed.)

11 – 14 – 8 – 17; 12 – 15 – 9 – 18

Ans

✗ 1. 3 – 6 – 2 – 8

✗ 2. 5 – 8 – 3 – 10

✗ 3. 4 – 7 – 12 – 18

✓ 4. 6 – 9 – 3 – 12

Q.11 **Each of the letters in the word 'KEYBOARD' are arranged in the English alphabetical order. How many letters are in the English alphabetical order between the letter which is the third from the right end and the second from the right end in the group of letters thus formed?**

Ans

✗ 1. Four

✗ 2. Three

✓ 3. Two

✗ 4. One

Adda247

Q.12

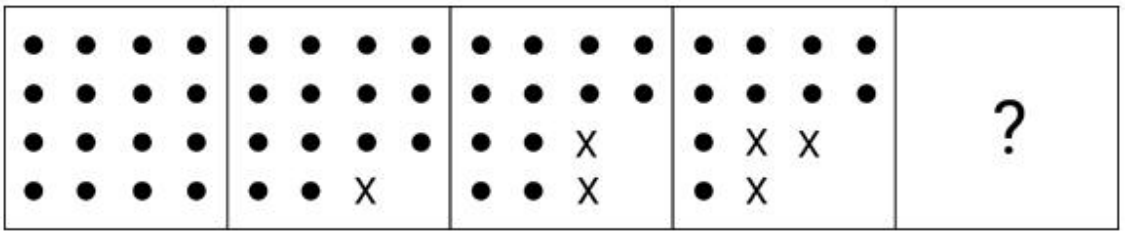

Identify the figure from among the given options which when put in place of the question mark (?) will logically complete the series.

Ans

✗ 1.

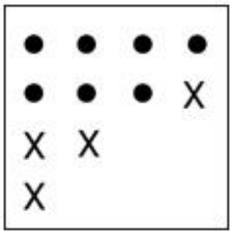

✗ 2.

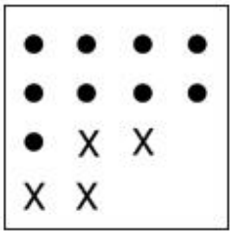

✓ 3.

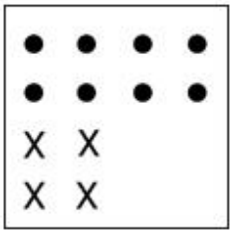

✗ 4.

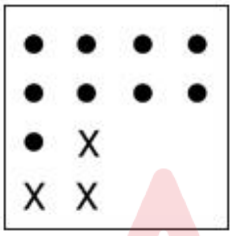

Q.13 **In a certain code language, 'SHE' is written as 'EIT' and 'SAD' is written as 'DBT'. How will 'SUN' be written in that language?**

Ans

✗ 1. NTV

✗ 2. NTY

✗ 3. NYT

✓ 4. NVT

Q.14 **Select the option that represents the letters that when placed from left to right in the blanks below will complete the given letter series.**

B _ E N B _ C E N B B C _ N B B C E _ B _ C

Ans

✗ 1. BCENB

✗ 2. BNECB

✗ 3. CNEBB

✓ 4. CBENB

Adda247

Q.15

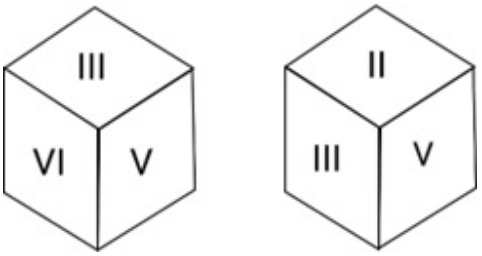

Six Roman numbers I, II, III, IV, V and VI are written on different faces of a dice. Two positions of this dice are shown in the figure below. Find the Roman number on the face opposite to 'VI'.

Ans
- ✗ 1. V
- ✓ 2. II
- ✗ 3. III
- ✗ 4. IV

Q.16 What will come in place of the question mark (?) in the following equation, if '+' and '–' are interchanged and '×' and '÷' are interchanged?
1205 × 5 + 35 – 197 ÷ 18 = ?

Ans
- ✗ 1. 3482
- ✓ 2. 3752
- ✗ 3. 3824
- ✗ 4. 3284

Q.17 Which of the following terms will replace the question mark (?) in the given series?
AWSO, KGCY, UQMI, EAWS, ?

Ans
- ✓ 1. OKGC
- ✗ 2. WAEI
- ✗ 3. ZWTQ
- ✗ 4. OGKH

Q.18

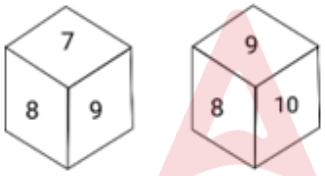

Six numbers 5, 6, 7, 8, 9 and 10 are written on different faces of a dice. Two positions of this dice are shown in the figure below. Find the number on the face opposite to '7'.

Ans
- ✗ 1. 6
- ✗ 2. 9
- ✗ 3. 8
- ✓ 4. 10

Q.19 Based on the English alphabetical order, three of the following four letter-clusters are alike in a certain way and thus form a group. Which is the letter-cluster that DOES NOT belong to that group?

(Note: The odd man out is not based on the number of consonants/vowels or their position in the letter-cluster.)

Ans
- ✓ 1. CHE
- ✗ 2. AGD
- ✗ 3. MSP
- ✗ 4. FLI

Q.20 Select the option that is related to the fifth number in the same way as the second number is related to the first number and the fourth number is related to the third number.
14 : 30 :: 9 : 20 :: 4 : ?
(NOTE : Operations should be performed on the whole numbers, without breaking down the numbers into its constituent digits. E.g. 13 – Operations on 13 such as adding /deleting /multiplying etc., to 13 can be performed. Breaking down 13 into 1 and 3 and then performing mathematical operations on 1 and 3 is not allowed.)

Ans
✗ 1. 11
✗ 2. 13
✗ 3. 12
✓ 4. 10

Q.21

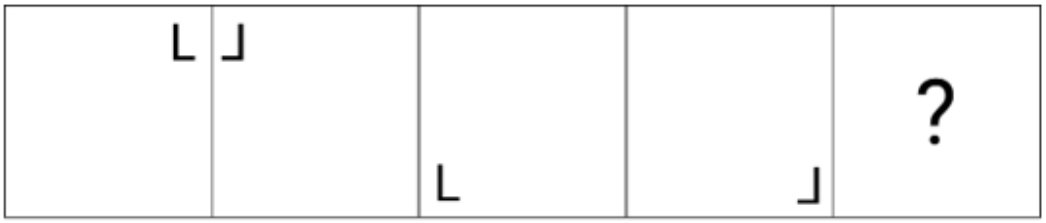

Identify the figure given in the options which when put in place of ? will logically complete the series.

Ans
✓ 1. 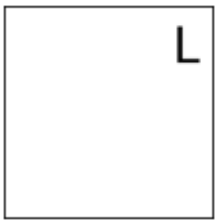
✗ 2. 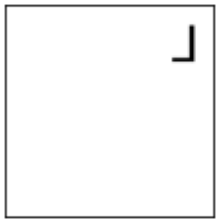
✗ 3. 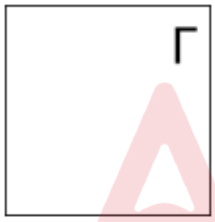
✗ 4. 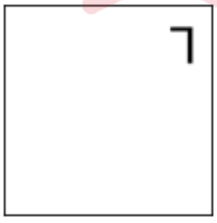

Q.22 BIRTHDAY - IBTRDHYA
BLAZER - LBZARE
REMOVE - ?
Using the same logic as applied for the first two pairs of terms, select the term that can replace the question mark (?) in the third pair.

Ans
✗ 1. ERMOVE
✗ 2. EROMVE
✓ 3. EROMEV
✗ 4. EVOMER

Adda247

Q.23 In a certain code language,
'A + B' means 'A is the mother of B';
'A − B' means 'A is the brother of B';
'A × B' means 'A is the wife of B' and
'A ÷ B' means 'A is the father of B'.

Based on the above, how is A related to D if 'A × B ÷ C × D'?

Ans
- ✗ 1. Father-in-law
- ✗ 2. Father's sister
- ✓ 3. Wife's mother
- ✗ 4. Father's brother

Q.24 'RUCK' is related to 'TWAI' in a certain way based on the English alphabetical order. In the same way, 'DPHM' is related to 'FRFK'. To which of the following is 'KNOM' related, following the same logic?

Ans
- ✗ 1. IQNK
- ✗ 2. MQNJ
- ✓ 3. MPMK
- ✗ 4. IPMJ

Q.25 The same operation(s) are followed in all the given number pairs except one. Find that odd number pair.
(NOTE : Operations should be performed on the whole numbers, without breaking down the numbers into its constituent digits. E.g. 13 – Operations on 13 such as adding /deleting /multiplying etc., to 13 can be performed. Breaking down 13 into 1 and 3 and then performing mathematical operations on 1 and 3 is not allowed.)

Ans
- ✗ 1. 19 : 3
- ✗ 2. 55 : 9
- ✗ 3. 49 : 8
- ✓ 4. 24 : 4

Section : General Awareness

Q.1 Pandit Omkar Nath Thakur was a student of _____.

Ans
- ✗ 1. Ustad Abdul Karim Khan
- ✓ 2. Pandit Vishnu Digambar Paluskar
- ✗ 3. Pandit Gopal Shankar Mishra
- ✗ 4. Pandit Vishnu Narayan Bhatkhande

Q.2 As per a report of the Ministry of Labour and Employment, what was the rate of unemployment in Maharashtra for the year 2021-22?

Ans
- ✓ 1. 3.5%
- ✗ 2. 3.01%
- ✗ 3. 4.2%
- ✗ 4. 4.4%

Q.3 Navratri festival is dedicated to which of the following Goddesses?

Ans
- ✗ 1. Jawala
- ✗ 2. Laxmi
- ✓ 3. Durga
- ✗ 4. Saraswati

Q.4 Khudai Khidmatgar, a voluntary organisation, was established by which of the following leaders of India?

Ans
- ✗ 1. Muhammad Ali Jinnah
- ✓ 2. Khan Abdul Ghaffar Khan
- ✗ 3. Hakim Ajmal Khan
- ✗ 4. Maulana Muhammad Ali

Adda247

Q.5 Vijender Singh has represented India in Olympics for how many times?

Ans
- ✗ 1. 4
- ✗ 2. 5
- ✓ 3. 3
- ✗ 4. 2

Q.6 In which sport did India win its first individual Olympic medal?

Ans
- ✗ 1. Swimming
- ✗ 2. Judo
- ✓ 3. Wrestling
- ✗ 4. Shooting

Q.7 Who among the following was one of the recipients of the inaugural 'Prof CR Rao Centenary Gold Medal' award in 2021?

Ans
- ✗ 1. Raghuram Rajan
- ✗ 2. Surjit Bhalla
- ✗ 3. Amartya Sen
- ✓ 4. Jagdish Bhagwati

Q.8 Who among the following classical dancers is NOT related to Odissi?

Ans
- ✓ 1. Geetanjali Lal
- ✗ 2. Mayadhar Raut
- ✗ 3. Kiran Segal
- ✗ 4. Kumkum Mohanty

Q.9 Which of the following Articles states that the Prime Minister should be appointed by the President?

Ans
- ✗ 1. Article 71
- ✗ 2. Article 66
- ✓ 3. Article 75
- ✗ 4. Article 62

Q.10 The oath of office to the Vice-President is administered by the _____.

Ans
- ✗ 1. Chief Justice of India
- ✓ 2. President
- ✗ 3. CAG
- ✗ 4. Prime Minister

Q.11 What was the name of the wind measuring instrument invented for the first time in 1450?

Ans
- ✗ 1. Transmissometer
- ✗ 2. Dropsonde
- ✓ 3. Anemometer
- ✗ 4. Ceiling Projector

Q.12 Due to which of the following events did Rabindranath Tagore return the title of 'Knighthood' to the British Government while expressing his anguish?

Ans
- ✗ 1. Charan Paduka Incident
- ✗ 2. Partition of Bengal
- ✓ 3. Jallianwala Bagh massacre
- ✗ 4. Chauri Chaura Incident

Adda247

Q.13 **Tarun Bhattacharya, who was awarded the Sangeet Natak Akademi Award in 2018, is known for playing which musical instrument?**

Ans
- ✔ 1. Santoor
- ✘ 2. Violin
- ✘ 3. Tabla
- ✘ 4. Sitar

Q.14 **Which of the following is an example of Phylum Arthropoda?**

Ans
- ✘ 1. Nereis
- ✔ 2. Butterfly
- ✘ 3. Hirudinaria
- ✘ 4. Pila

Q.15 **As per the Timurid tradition, Humayun had to share power with his brothers. Humayun had the control of Delhi, Agra and Central India, while his brother Kamran controlled which of the following regions?**

Ans
- ✔ 1. Afghanistan and Punjab
- ✘ 2. Deccan
- ✘ 3. Gujarat and Rajasthan
- ✘ 4. Bengal and Bihar

Q.16 **Which two organic chemists are known for observing the peroxide effect in adding reagents to unsaturated compounds in 1933?**

Ans
- ✔ 1. Morris S Kharasch and Frank R Mayo
- ✘ 2. C John Cadogan and Luis M Campos
- ✘ 3. B Steven Bachrach and Roald Hoffmann
- ✘ 4. Justus von Liebig and Friedrich Wöhler

Q.17 **Which of the following is NOT a Fundamental Duty?**

Ans
- ✔ 1. To prohibit trade in rare and endangered species
- ✘ 2. To value and preserve rich heritage of the country's composite culture
- ✘ 3. To safeguard public property and to abjure violence
- ✘ 4. To uphold and protect the sovereignty, unity and integrity of India

Q.18 **What were the main obstacles during the industrial development of India at the time of independence?**

Ans
- ✘ 1. Market for industrial produce
- ✔ 2. Capital investment in industries
- ✘ 3. Employment required for industries
- ✘ 4. Land for industrial establishment

Q.19 **Which of the following is NOT a unit of energy?**

Ans
- ✘ 1. Joule
- ✘ 2. Calorie
- ✔ 3. Newton
- ✘ 4. Kilowatt hour

Q.20 **Which of the following is a component of the SHG-bank linkage program in India?**

Ans
- ✘ 1. Microfinance institutions providing loans directly to SHGs
- ✔ 2. Banks providing loans to individual members of SHGs
- ✘ 3. Non-governmental organisations providing capacity building training to SHGs
- ✘ 4. State government providing subsidies to SHGs for credit

Adda247

Q.21 In which of the following years was the Right of Persons with Disabilities Act passed?

Ans
- ✗ 1. 2010
- ✗ 2. 2002
- ✓ 3. 2016
- ✗ 4. 2019

Q.22 The Wardha is a tributary of which of the following rivers?

Ans
- ✗ 1. Mahanadi river
- ✗ 2. Tapi river
- ✓ 3. Godavari river
- ✗ 4. Narmada river

Q.23 During which of the following rules did Buddhism get split into two schools - Hinayana and Mahayana in the fourth Buddhist council?

Ans
- ✓ 1. Kushana
- ✗ 2. Parthian
- ✗ 3. Gupta
- ✗ 4. Shaka

Q.24 As of Financial year 2019, which of the following state has the highest road density in India?

Ans
- ✗ 1. Haryana
- ✗ 2. Tamil Nadu
- ✓ 3. Kerala
- ✗ 4. Punjab

Q.25 What is the other name of tetanus caused by toxin producing bacteria called clostridium tetani?

Ans
- ✓ 1. Lockjaw
- ✗ 2. Snap jaw
- ✗ 3. Cleft jaw
- ✗ 4. Broken jaw

Adda247

Section : **Quantitative Aptitude**

Q.1 WXYZ is a quadrilateral in which XQ and ZP are perpendicular to WY such that XQ = ZP. Diagonals ZX and WY intersect each other at point O. If OX = 12 cm, then find the value of ZX (in cm).

Ans
- ✗ 1. 12
- ✓ 2. 24
- ✗ 3. 36
- ✗ 4. 18

Q.2 The area of a parallelogram with base 26 cm and height 18 cm is:

Ans
- ✗ 1. $234\ cm^2$
- ✗ 2. $936\ cm^2$
- ✗ 3. $932\ cm^2$
- ✓ 4. $468\ cm^2$

Q.3 R is a point outside a circle and is 18 cm away from its centre. A secant drawn from the point R intersects the circle at points A and B in such a way that RA = 7 cm and AB = 5 cm. The radius of the circle (in cm) is:

Ans

✔ 1. $4\sqrt{15}$

✘ 2. $5\sqrt{15}$

✘ 3. $7\sqrt{15}$

✘ 4. $3\sqrt{15}$

Q.4 The value of the expression $\sin x + \operatorname{cosec} x = 2$, then the value of $\sin^7 x + \operatorname{cosec}^7 x$ is:

Ans

✘ 1. 0

✘ 2. 1

✔ 3. 2

✘ 4. 4

Q.5 The marks of 6 students are given. All the marks are out of 100.

Student	English	Hindi	Maths	Physics	Chemistry	Biology
A	70	60	99	80	80	75
B	75	65	85	75	75	70
C	80	80	70	60	70	60
D	72	63	65	70	60	60
E	70	60	60	60	55	55
F	60	60	70	70	60	50

Find the percentage scored by C.

Ans

✘ 1. 75%

✔ 2. 70%

✘ 3. 68%

✘ 4. 65%

Q.6 The following table shows the sales during two seasons of a company. Study the table and answer the question that follows.

Sales in summer season (in ₹)			Sales in winter season (in ₹)		
May	June	July	November	December	January
25,000	24,000	18,000	35,000	26,000	22,000

What is the percentage share of sales during months of June and July to the total sales?

Ans

✔ 1. 28%

✘ 2. 30%

✘ 3. 33%

✘ 4. 24%

Adda247

Q.7 In a family, the combined age of husband, wife and a son is 90 years. The husband is the oldest. The difference in the ages of the husband and wife is $\frac{1}{3}$rd the age of their son. After 10 years, the age of the son would be half the age of his father. What is the present age of his mother (in years)?

Ans
- ✗ 1. 40
- ✗ 2. 45
- ✓ 3. 35
- ✗ 4. 30

Q.8 If $\left(a+\frac{1}{a}\right)=7\sqrt{3}$, then what is the value of (a^6+a^{-6})?

Ans
- ✓ 1. 3048190
- ✗ 2. 3048542
- ✗ 3. 3048132
- ✗ 4. 3048625

Q.9 **The table given below shows the marks obtained by four students in 4 different subjects. Maximum marks for each subject is 175.**

Student	Subject			
	Mathematics	Physics	Chemistry	English
Amit	105	98	109	86
Gunja	112	119	99	97
Arpit	103	121	94	100
Kavya	108	102	104	120

What is the aggregate percentage of marks obtained by Gunja in all the four subjects?

Ans
- ✗ 1. 67
- ✓ 2. 61
- ✗ 3. 58
- ✗ 4. 71

Q.10 What number should be subtracted from $x^3-4x^2-8x+11$ to make the number divisible by $(x+2)$?

Ans
- ✗ 1. 9
- ✗ 2. 5
- ✓ 3. 3
- ✗ 4. 7

Q.11 If $\sin A+\cos A=\sqrt{3}$, then find the value of $\tan A+\cot A+2\sin A\cos A$.

Ans
- ✗ 1. 6
- ✗ 2. 2
- ✗ 3. 1
- ✓ 4. 3

Adda247

Q.12 Successive discounts of 10% and 20% are given on the purchase of a purse. If the marked price of the purse is ₹2,250, find the selling price.

Ans

✗ 1. ₹1,320

✓ 2. ₹1,620

✗ 3. ₹1,290

✗ 4. ₹1,520

Q.13 The cost of a diamond varies directly as the square of its weight. Once, this diamond broke into four pieces with weights in the ratio of 4 : 3 : 2 : 1 .When the pieces were sold, the merchant got ₹63,000 less than that of one piece. Find the original price of the diamond.

Ans

✗ 1. ₹86,000

✗ 2. ₹80,000

✓ 3. ₹90,000

✗ 4. ₹75,000

Q.14 A vendor started selling vegetables at ₹10 per kg, but couldn't find buyers at this rate. So he reduced the price to ₹7.2 per kg, but uses a faulty weight of 900 g instead of 1 kg. Find the percentage change in the actual price.

Ans

✗ 1. 10%

✗ 2. 15%

✓ 3. 20%

✗ 4. 25%

Q.15 The cost of tomatoes per kg is increased by 300%. A housewife reduces her consumption of tomatoes by 70%. By what percentage does her expenditure on tomatoes increase or decrease?

Ans

✗ 1. Decreases, 30%

✗ 2. Decreases, 20%

✗ 3. Increases, 30%

✓ 4. Increases, 20%

Q.16 AB is a chord of length 32 cm of a circle of radius 20 cm, the tangents at A and B intersect at a point T. Find length TA (rounded off to two digits after decimal).

Ans

✗ 1. 36.50 cm

✗ 2. 21.33 cm

✓ 3. 26.67 cm

✗ 4. 19.93 cm

Q.17 The value of $4\frac{1}{6} \div 25 \times 75 \div \frac{1}{5}$ of 125 is:

Ans

✗ 1. $\frac{1}{3}$

✗ 2. $\frac{1}{4}$

✗ 3. $\frac{1}{6}$

✓ 4. $\frac{1}{2}$

Adda247

Q.18 Pipe X can fill a tank in 9 hours and Pipe Y can fill it in 21 hours. If they are opened on alternate hours and Pipe X is opened first, in how many hours shall the tank be full?

Ans

✗ 1. $10\frac{3}{7}$

✓ 2. $12\frac{3}{7}$

✗ 3. $9\frac{3}{7}$

✗ 4. $11\frac{3}{7}$

Q.19 P, Q and R are the three angles of a triangle. If P − Q = 20° and Q − R = 26°, then ∠P is equal to:

Ans

✗ 1. 52°

✗ 2. 46°

✗ 3. 92°

✓ 4. 82°

Q.20 Aman invested a sum of money in scheme A at the rate of 8% p.a. for a period of 5 years on simple interest. He invested four times of the sum of scheme A in scheme B at the rate of 5% p.a. for 7 years on simple interest. He received a total interest amount of ₹1,620. How much (in ₹) did he invest in scheme B?

Ans

✗ 1. 2,400

✗ 2. 900

✗ 3. 3,200

✓ 4. 3,600

Q.21 A student studying in 6th class scored the following marks in 6 subjects.
The maximum marks for each subject are 100.

Subjects	Marks
Hindi	98
English	97
Mathematics	93
Social Science	94
Computer	92
Science	93

What are the average marks scored by the student?

Ans

✗ 1. 92.5

✗ 2. 96

✗ 3. 95

✓ 4. 94.5

Q.22 Two trains of lengths 150 m and 250 m run on parallel lines. When they run in the same direction, they take 20 seconds to cross each other and, when they run in the opposite direction, they take 5 seconds to cross each other. What is the speed of the two trains?

Ans

✗ 1. 150 km/h and 105 km/h

✗ 2. 150 km/h and 250 km/h

✓ 3. 180 km/h and 108 km/h

✗ 4. 160 km/h and 106 km/h

Adda247

Q.23 Each of Ravi and Kavita had some marbles. Kavita had 12 more marbles than Ravi had. If each of them had one more marble, then three times the number of marbles Kavita would then have had would have been equal to four times the number of marbles Ravi would then have had. How many marbles did Kavita actually have?

Ans
- ✗ 1. 43
- ✓ 2. 47
- ✗ 3. 51
- ✗ 4. 48

Q.24 15 kg of ₹10 per kg wheat is mixed with 5 kg of another type of wheat to get a mixture costing ₹30 per kg. Find the price (per kg) of the costlier wheat.

Ans
- ✗ 1. ₹70
- ✗ 2. ₹80
- ✗ 3. ₹60
- ✓ 4. ₹90

Q.25 If $3\sin^2\theta + 5\cos^2\theta = 4$ and θ is an acute angle, then the value of $\tan\theta$ is:

Ans
- ✗ 1. $\frac{1}{\sqrt{2}}$
- ✗ 2. $\frac{1}{\sqrt{3}}$
- ✗ 3. $\frac{1}{2}$
- ✓ 4. 1

Section : **English Comprehension**

Q.1 Select the most appropriate meaning of the given idiom.

Start from scratch

Ans
- ✓ 1. To start or create something from the very beginning
- ✗ 2. To address an issue
- ✗ 3. To develop something out of waste material
- ✗ 4. To point out something wrong

Q.2 Select the most appropriate ANTONYM of the underlined word.

Evenings get <u>dark</u> very early in this cold weather.

Ans
- ✗ 1. Shadowy
- ✗ 2. Dim
- ✓ 3. Bright
- ✗ 4. Gloomy

Q.3 Sentences of a paragraph are given below in jumbled order. Arrange the sentences in the correct order to form a meaningful and coherent paragraph.
A. However, their population is declining nowadays due to noise pollution.
B. It is one of the most common birds along with the other two species, the European starling, and the rock pigeon.
C. Their constant presence outside our homes makes it easy to overlook them.
D. House sparrows can be found in most places with and without houses (or other structures).

Ans
- ✗ 1. DACB
- ✗ 2. BDCA
- ✗ 3. DABC
- ✓ 4. DBCA

Adda247

Q.4 **Select the option that can be used as a one-word substitute for the given group of words.**

A person who performs magic to entertain people

Ans
- ✗ 1. Alchemist
- ✗ 2. Angel
- ✓ 3. Magician
- ✗ 4. Palmist

Q.5 **Select the most appropriate option to substitute the underlined segment in the given sentence.**
Transnational linkages, for example, sever the nation-state's <u>integrity and corrupt</u> state-society relations.

Ans
- ✓ 1. cohesion and erode
- ✗ 2. divergence and relativity
- ✗ 3. severance and revolution
- ✗ 4. controversy and diminution

Q.6 **Select the most appropriate ANTONYM of the given word.**
Desolate

Ans
- ✓ 1. Festive
- ✗ 2. Allusive
- ✗ 3. Frugal
- ✗ 4. Melancholic

Q.7 **Select the option that expresses the given sentence in passive voice.**
The cashier had finished the assigned task on time.

Ans
- ✗ 1. The assigned task is finished by the cashier on time.
- ✗ 2. The assigned task has been finished by the cashier on time.
- ✓ 3. The assigned task had been finished by the cashier on time.
- ✗ 4. The assigned task was finished by the cashier on time.

Q.8 **Select the most appropriate option that has the same meaning as the italicised segment.**
His illness became *a blessing in disguise* when he married his nurse.

Ans
- ✓ 1. an apparent misfortune that eventually has good results
- ✗ 2. when someone finds it difficult to choose between two alternatives
- ✗ 3. to present a counter- argument
- ✗ 4. deal with a problem if and when it becomes necessary

Q.9 **Select the most appropriate synonym of the given word.**
Garnish

Ans
- ✗ 1. Dwindle
- ✗ 2. Tarnish
- ✗ 3. Blemish
- ✓ 4. Decorate

Q.10 **Select the most appropriate synonym of the given word.**
Determined

Ans
- ✗ 1. hesitant
- ✗ 2. loathe
- ✗ 3. faltering
- ✓ 4. resolute

Adda247

Q.11 **Select the most appropriate synonym of the given word.**
Fallacy

Ans
✔ 1. Error
✘ 2. Veracity
✘ 3. Evidence
✘ 4. Verify

Q.12 **Select the most appropriate ANTONYM of the given word to fill in the blank.**
Capricious
Share market prices have remained _____ for weeks.

Ans
✘ 1. fickle
✔ 2. stable
✘ 3. mischievous
✘ 4. volatile

Q.13 **Select the most appropriate order of the segments in the options that will fill in the blanks and make a coherent paragraph.**
Though Sheela loves watching horror movies, _____/_____/_____/_____ she rented another romantic today.

Ans
✔ 1. she planned to try something different yesterday / so she rented the latest romantic / and to her surprise she enjoyed it very much / so much so that
✘ 2. and to her surprise she enjoyed it very much /so much so that /so she rented the latest romantic /she planned to try something different yesterday
✘ 3. so she rented the latest romantic / and to her surprise she enjoyed it very much / so much so that / she planned to try something different yesterday
✘ 4. so much so that / and to her surprise she enjoyed it very much / she planned to try something different yesterday / so she rented the latest romantic

Q.14 **Parts of the following sentence have been given as options. Select the option that contains an error.**
The police told the agitators to back in, else they would lathi-charge.

Ans
✘ 1. lathi-charge
✘ 2. else they would
✔ 3. the agitators to back in
✘ 4. The police told

Q.15 **Select the option that expresses the given sentence in active voice.**
Data is being collected by the researcher.

Ans
✘ 1. The researcher has collected data.
✔ 2. The researcher is collecting data.
✘ 3. The researcher has been collecting data.
✘ 4. The researcher will be collecting data.

Q.16 **Select the most appropriate option to substitute the underlined segment in the given sentence.**
His house <u>is smaller than you</u> .

Ans
✔ 1. is smaller than yours
✘ 2. is small as you
✘ 3. is small than you
✘ 4. is smaller than your

Q.17 **Parts of the following sentence have been given as options. Select the option that contains an error.**
We took dinner in a Chinese restaurant and were amazed to see the interior of a restaurant.

Ans
✘ 1. and were amazed to see
✔ 2. the interior of a restaurant
✘ 3. We took dinner
✘ 4. in a Chinese restaurant

Adda247

Q.18 **Select the INCORRECTLY spelt word in the given sentence.**

Fundamentels of every subject need to be learnt on priority basis.

Ans
- ✗ 1. priority
- ✗ 2. basis
- ✓ 3. Fundamentels
- ✗ 4. learnt

Q.19 **Out of the four sentences given, three have spelling errors. Identify the sentence that has no spelling error.**

Ans
- ✗ 1. What advice did he give to young entreprenuers?
- ✓ 2. She tried to manoeuvre her trolley around people.
- ✗ 3. The computer's software detected an anamoly caused by a virus.
- ✗ 4. A clergyman read the litturgy from the prayer-book.

Q.20 **Select the option that can be used as a one-word substitute for the given phrase.**

A person who is kept captive for fulfilment of demands of money or conditions

Ans
- ✓ 1. Hostage
- ✗ 2. Hermit
- ✗ 3. Heretic
- ✗ 4. Introvert

Comprehension:

In the following passage, some words have been deleted. Read the passage carefully and select the most appropriate option to fill in each blank.

When Ojeya Cruz Banks moved to Ohio from New Zealand (1) _____ years ago, she was overwhelmed by the logistics of uprooting her life. But Cruz Banks, a Denison University professor and a single mom, who is also my neighbour and friend, was (2) _____ to find a house next to a public elementary school. She assumed that she would be able to walk to pick up her daughter, a needed convenience given that she didn't yet have a car. Unfortunately, when she went to register her daughter for kindergarten, she was met with an (3) _____ surprise: The only (4) _____ option was a half-day program that would bus students to a day-care centre on the outskirts of the town for the afternoon. The district did offer a limited number of full-day slots, but those had all been claimed in a lottery earlier that spring and came with a tuition cost. "I was like, 'Cost me? What? Public school costs money here?'" she told me.

Many parents across the United States, like Cruz Banks, may assume that free, full-day kindergarten is a (5) _____ part of the country's public education system. I was one of them, until my youngest had to enter our district's lottery several months ago. When he was assigned to the half-day program, I swung between alarm and frustration.

SubQuestion No : 21

Q.21 **Select the most appropriate option to fill in blank no. 1.**

Ans
- ✓ 1. several
- ✗ 2. particular
- ✗ 3. enormous
- ✗ 4. immense

Adda247

Comprehension:

In the following passage, some words have been deleted. Read the passage carefully and select the most appropriate option to fill in each blank.
When Ojeya Cruz Banks moved to Ohio from New Zealand (1) _____ years ago, she was overwhelmed by the logistics of uprooting her life. But Cruz Banks, a Denison University professor and a single mom, who is also my neighbour and friend, was (2) _____ to find a house next to a public elementary school. She assumed that she would be able to walk to pick up her daughter, a needed convenience given that she didn't yet have a car. Unfortunately, when she went to register her daughter for kindergarten, she was met with an (3) _____ surprise: The only (4) _____ option was a half-day program that would bus students to a day-care centre on the outskirts of the town for the afternoon. The district did offer a limited number of full-day slots, but those had all been claimed in a lottery earlier that spring and came with a tuition cost. "I was like, 'Cost me? What? Public school costs money here?'" she told me.
Many parents across the United States, like Cruz Banks, may assume that free, full-day kindergarten is a (5) _____ part of the country's public education system. I was one of them, until my youngest had to enter our district's lottery several months ago. When he was assigned to the half-day program, I swung between alarm and frustration.

SubQuestion No : 22

Q.22 Select the most appropriate option to fill in blank no. 2.

Ans

✗ 1. distraught

✗ 2. dispassionate

✓ 3. relieved

✗ 4. worried

Comprehension:

In the following passage, some words have been deleted. Read the passage carefully and select the most appropriate option to fill in each blank.
When Ojeya Cruz Banks moved to Ohio from New Zealand (1) _____ years ago, she was overwhelmed by the logistics of uprooting her life. But Cruz Banks, a Denison University professor and a single mom, who is also my neighbour and friend, was (2) _____ to find a house next to a public elementary school. She assumed that she would be able to walk to pick up her daughter, a needed convenience given that she didn't yet have a car. Unfortunately, when she went to register her daughter for kindergarten, she was met with an (3) _____ surprise: The only (4) _____ option was a half-day program that would bus students to a day-care centre on the outskirts of the town for the afternoon. The district did offer a limited number of full-day slots, but those had all been claimed in a lottery earlier that spring and came with a tuition cost. "I was like, 'Cost me? What? Public school costs money here?'" she told me.
Many parents across the United States, like Cruz Banks, may assume that free, full-day kindergarten is a (5) _____ part of the country's public education system. I was one of them, until my youngest had to enter our district's lottery several months ago. When he was assigned to the half-day program, I swung between alarm and frustration.

SubQuestion No : 23

Q.23 Select the most appropriate option to fill in blank no. 3.

Ans

✗ 1. agreeable

✓ 2. unpleasant

✗ 3. amusing

✗ 4. enjoyable

Adda247

Comprehension:

In the following passage, some words have been deleted. Read the passage carefully and select the most appropriate option to fill in each blank.
When Ojeya Cruz Banks moved to Ohio from New Zealand (1) _____ years ago, she was overwhelmed by the logistics of uprooting her life. But Cruz Banks, a Denison University professor and a single mom, who is also my neighbour and friend, was (2) _____ to find a house next to a public elementary school. She assumed that she would be able to walk to pick up her daughter, a needed convenience given that she didn't yet have a car. Unfortunately, when she went to register her daughter for kindergarten, she was met with an (3) _____ surprise: The only (4) _____ option was a half-day program that would bus students to a day-care centre on the outskirts of the town for the afternoon. The district did offer a limited number of full-day slots, but those had all been claimed in a lottery earlier that spring and came with a tuition cost. "I was like, 'Cost me? What? Public school costs money here?'" she told me.
Many parents across the United States, like Cruz Banks, may assume that free, full-day kindergarten is a (5) _____ part of the country's public education system. I was one of them, until my youngest had to enter our district's lottery several months ago. When he was assigned to the half-day program, I swung between alarm and frustration.

SubQuestion No : 24

Q.24 Select the most appropriate option to fill in blank no. 4.

Ans

✗ 1. futile

✓ 2. available

✗ 3. nonviable

✗ 4. inaccessible

Comprehension:

In the following passage, some words have been deleted. Read the passage carefully and select the most appropriate option to fill in each blank.

When Ojeya Cruz Banks moved to Ohio from New Zealand (1) _____ years ago, she was overwhelmed by the logistics of uprooting her life. But Cruz Banks, a Denison University professor and a single mom, who is also my neighbour and friend, was (2) _____ to find a house next to a public elementary school. She assumed that she would be able to walk to pick up her daughter, a needed convenience given that she didn't yet have a car. Unfortunately, when she went to register her daughter for kindergarten, she was met with an (3) _____ surprise: The only (4) _____ option was a half-day program that would bus students to a day-care centre on the outskirts of the town for the afternoon. The district did offer a limited number of full-day slots, but those had all been claimed in a lottery earlier that spring and came with a tuition cost. "I was like, 'Cost me? What? Public school costs money here?'" she told me.

Many parents across the United States, like Cruz Banks, may assume that free, full-day kindergarten is a (5) _____ part of the country's public education system. I was one of them, until my youngest had to enter our district's lottery several months ago. When he was assigned to the half-day program, I swung between alarm and frustration.

SubQuestion No : 25

Q.25 Select the most appropriate option to fill in blank no. 5.

Ans

✗ 1. disapproved

✗ 2. ceaseless

✗ 3. inessential

✓ 4. required

Adda247