Adda247 GET IT ON Google Play

Multi Tasking Non Technical Staff and Havaldar CBIC and CBN Examination 2024

Exam Date	29/10/2024
Exam Time	12:30 PM - 2:30 PM
Subject	MTS Non Tech Havaldar CBIC and CBN Examination 2024

Section : **Numerical and Mathematical Ability**

Q.1 The given table shows the percentage of marks obtained by two students in three different subjects in a college. (Maximum marks are given in brackets)

Subject / Student	Physics (175)	Chemistry (130)	Mathematics (150)
Anil	52	85	73
Vidya	72	78	92

Find the total marks obtained by Anil and Vidya together in Physics.

Ans
✔ 1. 217
✘ 2. 317
✘ 3. 287
✘ 4. 267

Q.2 **In how many years will ₹4,000 invested at the rate of 18% per annum simple interest amounts to ₹5,800?**

Ans
✘ 1. 3.5
✔ 2. 2.5
✘ 3. 3
✘ 4. 2

Q.3 **The lengths of two sides of a parallelogram are 6 cm and 20 cm. What is the sum of the squares of the diagonals of the parallelogram (in cm^2)?**

Ans
✔ 1. 872
✘ 2. 728
✘ 3. 800
✘ 4. 782

Q.4 **By selling an article for ₹20, a dealer makes a profit of 10%. By how much should he increase his selling price (in ₹, rounded off to two decimal place) so as to make a profit of 25%?**

Ans
✘ 1. 5.73
✘ 2. 3.73
✘ 3. 4.73
✔ 4. 2.73

Test Prime

ALL EXAMS, ONE SUBSCRIPTION

40,000+ Mock Tests

Personalised Report Card

Unlimited Re-Attempt

500+ Exam Covered

Previous Year Papers

500% Refund

DOWNLOAD NOW

Adda247 GET IT ON Google Play

Q.5 The average of 11 consecutive numbers is 30. The smallest number among these is:

Ans
- ✗ 1. 12
- ✗ 2. 18
- ✓ 3. 25
- ✗ 4. 28

Q.6 Three cubes of sides 1 cm, 6 cm and 8 cm are melted to form a new cube. Find one-fourth of the surface area of the new cube.

Ans
- ✗ 1. 131.5 cm^2
- ✓ 2. 121.5 cm^2
- ✗ 3. 101.5 cm^2
- ✗ 4. 111.5 cm^2

Q.7

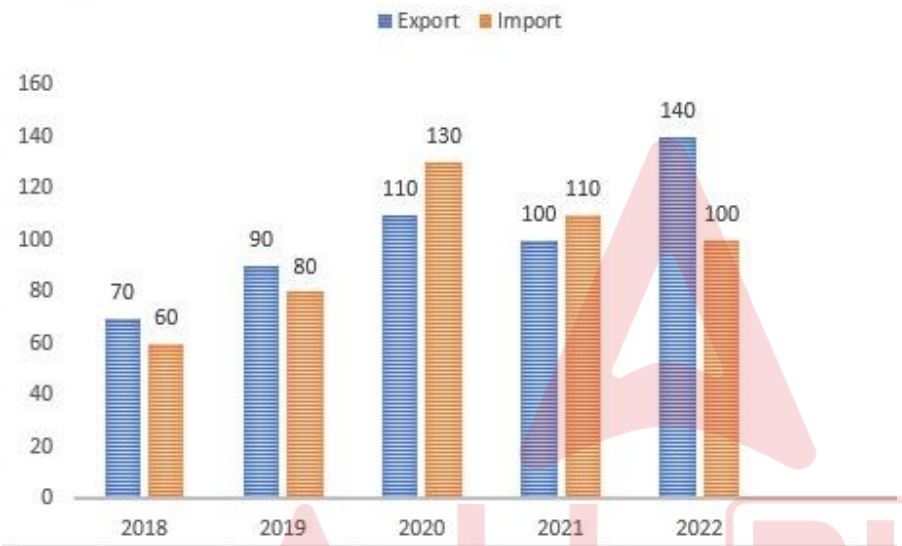

The following bar graph shows the export and import of goods (in lakh numbers) of a company in consecutive years 2018 to 2022. What will be the growth percentage for imports from 2018 to 2021? (Rounded off to 2 decimal places)

Ans
- ✗ 1. 94.63%
- ✗ 2. 88.53%
- ✓ 3. 83.33%
- ✗ 4. 76.53%

Q.8 An item was sold for ₹40 with a profit of 15%. If it were sold for ₹36, then what would have been the percentage of profit or loss? (rounded off to 1 decimal places).

Ans
- ✗ 1. Profit 4.7%
- ✗ 2. Loss 3.7%
- ✗ 3. Loss 4.5%
- ✓ 4. Profit 3.5%

Q.9 The average of 7 numbers is 10.8. If the average of the first three be 10.5 and that of the last three is 11.4, find the value of the middle number.

Ans
- ✗ 1. 9.7
- ✗ 2. 9.5
- ✓ 3. 9.9
- ✗ 4. 9.8

Q.10 Express 29.5% as a ratio in the simplest form.

Ans
- ✗ 1. 200 : 59
- ✗ 2. 59 : 100
- ✓ 3. 59 : 200

Adda247 GET IT ON Google Play

Q.11 If P is a prime number, then the LCM of P and its successive number would be:

Ans

✗ 1. $\frac{P}{(P+1)}$

✗ 2. $P+1$

✓ 3. $P(P+1)$

✗ 4. P

Q.12 Find the simple interest (in ₹) on ₹4000 as a sum borrowed at 4% per year rate of interest for 2 years.

Ans

✗ 1. 280

✓ 2. 320

✗ 3. 360

✗ 4. 260

Q.13 If 5 + x, 2x + 7, 6x + 9 and y are in proportion when x = 2,then find the value of y.

Ans

✓ 1. 33

✗ 2. 45

✗ 3. 42

✗ 4. 28

Q.14 The marked price of an item is 50% more than its cost price. The shopkeeper offers two successive discounts of 10% and 15%. What is his profit percentage?

Ans

✗ 1. 15%

✓ 2. 14.75%

✗ 3. 12.75%

✗ 4. 15.75%

Q.15 The average of 10 observations is 46. It was realised later that an observation was misread as 42 in place of 142. Find the correct average.

Ans

✗ 1. 65

✗ 2. 54

✓ 3. 56

✗ 4. 45

Q.16 Two trains of lengths 108 metre and 112 metre are running at speeds of 45 km/h and 54 km/h, respectively, towards each other on parallel tracks. In how many seconds will they cross each other?

Ans

✗ 1. 12 seconds

✗ 2. 9 seconds

✓ 3. 8 seconds

✗ 4. 10 seconds

Q.17 On a circular race track of 2500 m, Sahil and Reena are running in the same direction at speeds of 27 km/h and 45 km/h, respectively. After how much time will they meet each other for the first time?

Ans

✓ 1. 500 seconds

✗ 2. 450 seconds

✗ 3. 480 seconds

✗ 4. 530 seconds

Adda247 GET IT ON Google Play

Q.18 **The average age of 6 children and their father is 13 years, and this average is reduced by 4 years if the father is excluded. How old is the father?**

Ans
- ✗ 1. 38 years
- ✗ 2. 42 years
- ✗ 3. 41 years
- ✓ 4. 37 years

Q.19 **If the radius of a right circular cylinder is decreased by 40% and its height is increased by 75%, its volume will be decreased by:**

Ans
- ✗ 1. 65%
- ✗ 2. 35%
- ✓ 3. 37%
- ✗ 4. 57%

Q.20 **Find the simple interest (in ₹) on ₹4000 as a sum borrowed at 4% per year rate of interest for 4 years.**

Ans
- ✗ 1. 580
- ✗ 2. 600
- ✗ 3. 680
- ✓ 4. 640

Section : **Reasoning Ability and Problem Solving**

Q.1 **S, U, B, J, E, C and T are sitting around a circular table facing the center (but not necessarily in the same order). C is sitting to the immediate right of T. U is an immediate neighbour of both T and E. Only one person is sitting between C and S when counted from the right of C. B is sitting to the immediate left of E. Who are the immediate neighbours of J?**

Ans
- ✓ 1. S and C
- ✗ 2. S and E
- ✗ 3. B and E
- ✗ 4. U and B

Adda247

Adda247 GET IT ON Google Play

Q.2

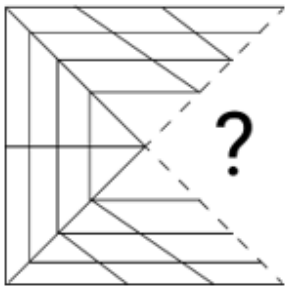

Select the option figure that will replace the question mark (?) in the figure given below to complete the pattern.

Ans

✗ 1.

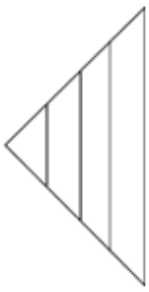

✗ 2.

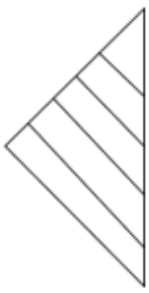

✓ 3.

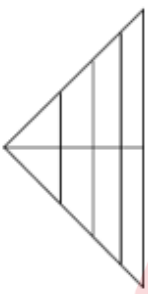

✗ 4.

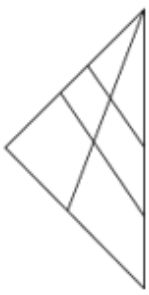

Q.3 **What will come in place of the question mark (?) of the following equation, if '+' and '−' are interchanged and '×' and '÷' are interchanged?**

17 – 9 + 20 × 4 ÷ 5 = ?

Ans

✗ 1. 20

✓ 2. 1

✗ 3. 15

✗ 4. 26

Adda247

Adda247 GET IT ON Google Play

Q.4 In a certain code language, 'written on paper' is written as 'ma rc gp' and 'paper and pen' is writtenas 'hk ma bo'. How will 'paper' be writtenin that language?

Ans
- ✗ 1. gp
- ✓ 2. ma
- ✗ 3. bo
- ✗ 4. hk

Q.5 This question has two statements followed by two conclusions numbered I and II. You have to take the given statements to be true even if they seem to be at variance from commonly known facts. You have to decide which of the given conclusions logically follow(s) from the given statements.
Statements:
Some metres are litres.
No litre is a gram.
Conclusions
(I) Some grams are not metres
(II) All grams being metres is a possibility.

Ans
- ✗ 1. Only conclusion (I) follows
- ✓ 2. Only conclusion (II) follows
- ✗ 3. Both conclusions (I) and (II) follow
- ✗ 4. Neither conclusion (I) nor (II) follows

Q.6 In the following number-pairs, the second number is obtained by applying certain mathematical operations to the first number. Select the set in which the numbers are related in the same way as are the numbers of the following sets.

(NOTE: Operations should be performed on the whole numbers, without breaking down the numbers into their constituent digits. E.g. 13 – Operations on 13 such as adding/ subtracting /multiplying to 13 can be performed. Breaking down 13 into 1 and 3 and then performing mathematical operations on 1 and 3 is not allowed.)
34, 24
85, 75

Ans
- ✗ 1. 42, 31
- ✗ 2. 54, 52
- ✗ 3. 36, 32
- ✓ 4. 66, 56

Q.7 In a certain code language, 'ORANGE' is written as 'LIZMTV' and 'PURPLE' is written as 'KFIKOV'. What is the code for 'MAGENTA' in the given code language?

Ans
- ✗ 1. NZTVMHZ
- ✗ 2. NZSVMGZ
- ✓ 3. NZTVMGZ
- ✗ 4. NZTVNGZ

Q.8 In a certain code language, 'rose are similar' is written as 'ki ko ku' and 'rose has thorns' is coded as 'ke ki ka'. How is 'rose' coded in that language?

Ans
- ✓ 1. ki
- ✗ 2. ko
- ✗ 3. ka
- ✗ 4. ku

Q.9 AS 9 is related to UU 2 in a certain way. In the same way, BT 6 is related to VV −1. To which of the following is HG 9 related, following the same logic?

Ans
- ✓ 1. BI 2
- ✗ 2. BG −2
- ✗ 3. AJ 2
- ✗ 4. AI 2

Adda247 GET IT ON Google Play

Q.10 Select the figure from among the given options that can replace the question mark (?) in the following series and complete the pattern.

D	3	↑	X	O	Z	Z	↑	3	O	X	D	
Z	O	X	↑	3	D	D	X	O	3	↑	Z	?

Ans

✔ 1.

D	3	↑
Z	O	X

✘ 2.

D	O	X
Z	3	↑

✘ 3.

D	↑	O
Z	X	3

✘ 4.

D	↑	Z
O	X	3

Q.11 What should come in place of the question mark (?) in the following series?
263, 268, 278, 293, 313, ?

Ans
✘ 1. 341
✘ 2. 339
✘ 3. 340
✔ 4. 338

Q.12 P, Q, R, S, T and U are six friends sitting around a circular table, facing the centre (but not necessarily in the same order), having their breakfast. U is sitting exactly between Q and S and is third to the right of T. R is sitting to the immediate left of S. Who is the immediate neighbour of both P and R?

Ans
✘ 1. S
✔ 2. T
✘ 3. U
✘ 4. Q

Adda247 GET IT ON Google Play

Q.13 23 is related to 62 following a certain logic. Following the same logic, 37 is related to 104. To which ofthe following is 19 related, following the same logic?(NOTE: Operations should be performed on the whole numbers, without breaking down the numbersinto its constituent digits. E.g. 13 – Operations on 13 such as adding /subtracting /multiplying etc. to 13can be performed. Breaking down 13 into 1 and 3 and then performing mathematical operations on 1and 3 is not allowed)

Ans
- ✗ 1. 57
- ✓ 2. 50
- ✗ 3. 42
- ✗ 4. 38

Q.14 TOVR is related to UPWS in a certain way based on the English alphabetical order. In the same way, QLSO is related to RMTP. To which of the following is NIPL related following the same logic?

Ans
- ✓ 1. OJQM
- ✗ 2. JOQM
- ✗ 3. JOMQ
- ✗ 4. OJMQ

Q.15

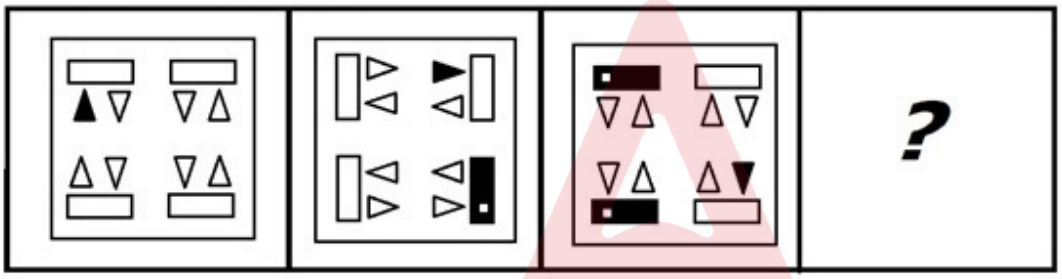

Select the figure from among the following options that can replace the question mark (?) in the given series

Ans

✓ 1.
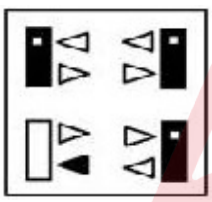

✗ 2.
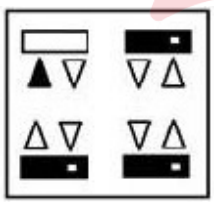

✗ 3.
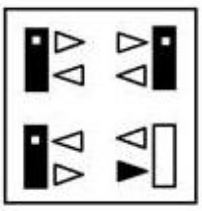

✗ 4.
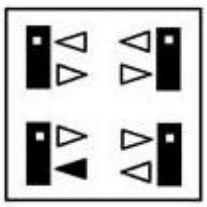

Adda247 GET IT ON Google Play

Q.16 **Read the given statement(s) and conclusions carefully. Assuming that the information given in the statements is true, even if it appears to be at variance with commonly known facts, decide which of the given conclusions logically follow(s) from the statement(s).**

Statements:
Some books are notes.
All notes are copies.

Conclusions:
(I) Some books are copies.
(II) No books is copies.

Ans
- ✗ 1. Both conclusions (I) and (II) follow.
- ✓ 2. Only conclusion (I) follows.
- ✗ 3. Only conclusion (II) follows.
- ✗ 4. Neither conclusion (I) nor (II) follows.

Q.17 **Select the letter-cluster from among the given options that can replace the question mark (?) in the following series.**

BCD, FGH, JKL, NOP, ?

Ans
- ✗ 1. QRS
- ✗ 2. RQS
- ✓ 3. RST
- ✗ 4. QSR

Q.18 **In a certain code language, 'she can sing' is written as 'dq tk dp' and 'sing with me' is writtenas 'az dq js'. How is 'sing' writtenin the given language?**

Ans
- ✗ 1. dp
- ✗ 2. tk
- ✓ 3. dq
- ✗ 4. az

Q.19

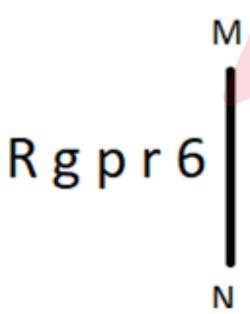

Select the correct mirror image of the given figure when the mirror is placed at MN as shown below.

Ans
- ✓ 1. 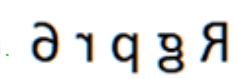
- ✗ 2. 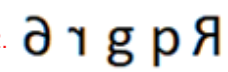
- ✗ 3. 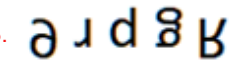
- ✗ 4. 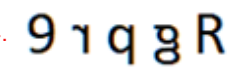

Q.20 **What will come in the place of the question mark '?' in the following equation, if '+' and '−' are interchanged and '×' and '÷' are interchanged?**
39 + 3 ÷ 12 − 33 × 11 =?

Ans
- ✗ 1. 5
- ✓ 2. 6
- ✗ 3. 3
- ✗ 4. 4

Adda247 GET IT ON Google Play

Section : **General Awareness**

Q.1 **Which of the following Parts of the Indian Constitution mentions about the relations between the Union and the States?**

Ans
- ✗ 1. Part VIII
- ✓ 2. Part XI
- ✗ 3. Part X
- ✗ 4. Part VII

Q.2 **By what name is the species of Scaphopoda Mollusca 'Dentalium' commonly known?**

Ans
- ✗ 1. Duck mussel
- ✓ 2. Tusk shells
- ✗ 3. Heart clam
- ✗ 4. Head foot

Q.3 **Stunted growth, which is common in children growing up in extreme poverty, is a sure sign of _____.**

Ans
- ✓ 1. Undernutrition
- ✗ 2. Lack of Clothing
- ✗ 3. Lack of Housing
- ✗ 4. Sleep Deprivation

Q.4 **In November 2023, who was appointed as the Chief Information Commissioner of India?**

Ans
- ✓ 1. Heeralal Samariya
- ✗ 2. Arvind Subramanian
- ✗ 3. Rajiv Gauba
- ✗ 4. Randeep Guleria

Q.5 **Which of the following is NOT a service of micro finance institution?**

Ans
- ✗ 1. Micro insurance
- ✗ 2. Micro loan
- ✗ 3. Micro saving
- ✓ 4. Micro deposit

Q.6 **When did Bindusara ascend the Maurya throne?**

Ans
- ✗ 1. 321 BCE
- ✗ 2. 299 BCE
- ✓ 3. 297 BCE
- ✗ 4. 301 BCE

Q.7 **Which of the following Articles of the Constitution of India provides for the promotion of international peace and security?**

Ans
- ✗ 1. Article 47
- ✓ 2. Article 51
- ✗ 3. Article 44
- ✗ 4. Article 49

Q.8 **Who among the following is the author of the autobiography 'Lone Fox Dancing: My Autobiography'?**

Ans
- ✗ 1. Brij Mohan Kaul
- ✗ 2. Khushwant Singh
- ✗ 3. John Dalvi
- ✓ 4. Ruskin Bond

Adda247

Adda247 GET IT ON Google Play

Q.9 Where of the following was Bal Gangadhar Tilak's Home Rule Movement active?

Ans
- ✗ 1. Bihar
- ✓ 2. Maharashtra
- ✗ 3. Madras
- ✗ 4. Punjab

Q.10 In which of the following years did the battle of Plassey take place?

Ans
- ✗ 1. 1796
- ✗ 2. 1776
- ✗ 3. 1787
- ✓ 4. 1757

Q.11 According to Census of India 2011, which is the largest religious community in India?

Ans
- ✗ 1. Sikhs
- ✗ 2. Christians
- ✗ 3. Muslims
- ✓ 4. Hindus

Q.12 The 'Mangla' oil field is located in which district of Rajasthan?

Ans
- ✗ 1. Bharatpur
- ✓ 2. Barmer
- ✗ 3. Kota
- ✗ 4. Jaipur

Q.13 At which of the following places is the Lalbagh Flower Show organised, where thousands of flower varieties are put on display in different forms with a particular theme (which changes every year) during the exhibition?

Ans
- ✓ 1. Bengaluru
- ✗ 2. Hyderabad
- ✗ 3. Patiala
- ✗ 4. Patna

Q.14 Women's Reservation Bill 2023 [The Constitution (One Hundred Twenty-Eighth Amendment) Bill, 2023] was introduced in Lok Sabha on _____.

Ans
- ✗ 1. 21 Sep 2023
- ✗ 2. 20 Sep 2023
- ✓ 3. 19 Sep 2023
- ✗ 4. 22 Sep 2023

Q.15 To which of the following classes of compounds does cyclohexane belong?

Ans
- ✗ 1. Benzenoid aromatic compound
- ✗ 2. Heterocyclic compound
- ✗ 3. Non-benzenoid aromatic compound
- ✓ 4. Alicyclic compound

Q.16 Vedantam Satyanarayana Sarma is associated with which of the following dances?

Ans
- ✗ 1. Kathakali
- ✗ 2. Mohiniyattam
- ✓ 3. Kuchipudi
- ✗ 4. Odissi

Adda247

Adda247 GET IT ON Google Play

Q.17 Groundwater is an important source of water. The top level of the groundwater layer is called:

Ans
- ✔ 1. water table
- ✘ 2. underground water
- ✘ 3. sea level
- ✘ 4. well

Q.18 Sanchi stupa was rediscovered in the year _____ by General Henry Taylor.

Ans
- ✘ 1. 1819
- ✔ 2. 1818
- ✘ 3. 1816
- ✘ 4. 1817

Q.19 If the server manages to land a legal serve and the receiver is unable to return the ball, it is known as an ace and the server gets the point. Which of the following sport is referred here?

Ans
- ✘ 1. Boxing
- ✔ 2. Tennis
- ✘ 3. Shooting
- ✘ 4. Wrestling

Q.20 Which Indian actress from the following, is also a popular dancer and received the Smita Patil Memorial award for her role in the movie Damini?

Ans
- ✘ 1. Rekha
- ✘ 2. Jaya Prada
- ✔ 3. Meenakshi Seshadri
- ✘ 4. Madhuri Dixit

Q.21 In which of the following cities was the headquarters of Theosophical Society established in British India?

Ans
- ✘ 1. Ashok Nagar
- ✔ 2. Adyar
- ✘ 3. Alandur
- ✘ 4. Ayanavaram

Q.22 _____ was/were the mascot(s) of the Women's Asian Hockey Champions Trophy in 2023.

Ans
- ✔ 1. Juhi
- ✘ 2. Blaze and Tonk
- ✘ 3. Yashi
- ✘ 4. Hansa

Q.23 Which of the following Union Territories of India marks the lowest poverty in National Multidimensional Poverty Index: A Progress Review 2023?

Ans
- ✔ 1. Puducherry
- ✘ 2. Chandigarh
- ✘ 3. Delhi
- ✘ 4. Lakshdweep

Q.24 The Narora _____ Power Station is located in Uttar Pradesh.

Ans
- ✘ 1. Natural Gas
- ✘ 2. Thermal
- ✔ 3. Atomic
- ✘ 4. Wind

Adda247 GET IT ON Google Play

Q.25 **Which Hindustani classical musician is credited with popularising the Sarangi as a solo classical instrument?**

Ans
- ✗ 1. Pandit Ravi Shankar
- ✗ 2. Pandit Shiv Kumar Sharma
- ✗ 3. Pandit Jnan Prakash Ghosh
- ✓ 4. Pandit Ram Narayan

Section : English Language and Comprehension

Q.1 **The following sentence has been split into four segments. Identify the segment that contains a grammatical error.**
The dog / eager wagged / its tail when / it saw its owner.

Ans
- ✗ 1. The dog
- ✗ 2. it saw its owner
- ✓ 3. eager wagged
- ✗ 4. its tail when

Q.2 **Select the correct idiom to substitute the underlined segment in the following sentence.**
Roma was <u>the dearest child of her parents.</u>

Ans
- ✗ 1. At sixes and sevens with her parents
- ✓ 2. The apple of her parents' eyes
- ✗ 3. The star of her parents' eyes
- ✗ 4. The body and soul of her parents

Q.3 **Select the appropriate option that can substitute the underlined word in the following sentence to make it grammatically correct.**

Meerut is <u>farthest</u> from Delhi.

Ans
- ✓ 1. far
- ✗ 2. most farthest
- ✗ 3. farther
- ✗ 4. more farther

Q.4 **The following sentence has been split into four segments. Identify the segment that contains a grammatical error.**
The soldiers / sacrifice their lives / to guarding / the nation and its boundaries.

Ans
- ✗ 1. sacrifice their lives
- ✓ 2. to guarding
- ✗ 3. the nation and its boundaries
- ✗ 4. The soldiers

Q.5 **Select the correctly spelled sentence.**

Ans
- ✓ 1. The librarian told the children to return their books by Friday.
- ✗ 2. The libraian told the childrean to return their books by Friday.
- ✗ 3. The librarian told the childern to return their books by Fryday.
- ✗ 4. The liberian told the childrean to return their boooks by Friday.

Q.6 **Select the INCORRECTLY spelt word.**

Majority of communication satelites are placed in geostationary orbits around the earth, which means that their speed matches the rate of its rotation.

Ans
- ✓ 1. Satelites
- ✗ 2. Rotation
- ✗ 3. Geostationary
- ✗ 4. Communication

Adda247

Adda247 GET IT ON Google Play

Q.7 Select the most appropriate synonym of the given word.
Meticulous

Ans
- ✗ 1. Negligent
- ✗ 2. Random
- ✗ 3. Careless
- ✓ 4. Precise

Q.8 Select the most appropriate option to fill in the blank.

The sudden plot twist in the story added an element of _____ that kept readers on the edge of their seats.

Ans
- ✗ 1. monotony
- ✓ 2. ambiguity
- ✗ 3. redundancy
- ✗ 4. predictability

Q.9 Select the most appropriate ANTONYM of the word given in brackets to fill in the blank.
The _____(sarcastic) comments by her husband made her feel uncomfortable, and she decided to walk out of the relationship.

Ans
- ✗ 1. ambiguous
- ✓ 2. gracious
- ✗ 3. ruinous
- ✗ 4. harmonious

Q.10 Change the following into superlative degree.

She is taller than other girls in the class.

Ans
- ✓ 1. She is the tallest girl in the class.
- ✗ 2. She is tall girl in the class.
- ✗ 3. No other girl in the class is as tall as she.
- ✗ 4. In the class she is taller than other girls.

Q.11 Select the most appropriate meaning of the given phrase.

Reading between the lines

Ans
- ✗ 1. Avoiding reading and engaging in gossips
- ✓ 2. Understanding a deeper or hidden meaning
- ✗ 3. Reading a book
- ✗ 4. Taking things literally

Q.12 Identify the most appropriate ANTONYM of the word in brackets.
The teacher commended the student for his (diligent) efforts.

Ans
- ✗ 1. Conscientious
- ✗ 2. Hardworking
- ✓ 3. Lazy
- ✗ 4. Industrious

Q.13 Select the option that can be used as a one-word substitute for the given phrase.
One who is a newcomer

Ans
- ✗ 1. Narcissist
- ✗ 2. Polyglot
- ✗ 3. Nepotist
- ✓ 4. Neophyte

Adda247 GET IT ON Google Play

Q.14 Select the most appropriate synonym of the underlined word in the following sentence.
She is an <u>epitome</u> of grace.

Ans
- ✗ 1. Destroyer
- ✗ 2. Believer
- ✗ 3. Admirer
- ✓ 4. Example

Q.15 Select the most appropriate option to fill in the blank.

She had a _____ for creating beautiful artwork.

Ans
- ✗ 1. post
- ✗ 2. mode
- ✓ 3. talent
- ✗ 4. trigger

Q.16 Select the INCORRECTLY spelt word.

Ans
- ✓ 1. Eficcient
- ✗ 2. Tournament
- ✗ 3. Belligerent
- ✗ 4. Parliament

Q.17 Parts of the following sentence have been given as options. Select the option that contains an error.
The 100-year-old banyan was blown off in the storm last night.

Ans
- ✗ 1. in the storm
- ✓ 2. was blown off
- ✗ 3. The 100-year-old banyan
- ✗ 4. last night

Q.18 The following sentence has been split into four segments. Identify the segment that contains a grammatical/spelling error.
According to Mr. Sharma / the news have come / as another blow / to the family members.

Ans
- ✗ 1. as another blow
- ✗ 2. to the family members
- ✗ 3. According to Mr. Sharma
- ✓ 4. the news have come

Q.19 Select the most appropriate synonym of the underlined word.

The speaker delivered an <u>engaging</u> speech that inspired the audience.

Ans
- ✗ 1. dreary
- ✗ 2. important
- ✓ 3. captivating
- ✗ 4. unnecessary

Q.20 Select the most appropriate option that can substitute the underlined segment in the given sentence.

The teacher <u>called up the class</u> due to the sudden snowstorm.

Ans
- ✗ 1. called on the class
- ✗ 2. called out the class
- ✗ 3. called in the class
- ✓ 4. called off the class

Adda247 GET IT ON Google Play

Comprehension:

In the following passage, some words have been deleted. Read the passage carefully and select the most appropriate option to fill in each blank.

Despite her background role in the past, Ms Navalnaya has always been a crucial supporter of (1)..... husband and was instrumental in getting him out of Russia for (2)..... treatment when he was poisoned with Novichok nerve agent in 2020. She has been (3)..... as the 'First Lady' of the Russian opposition. And Alexei said himself that he could not continue his increasingly desperate and one-sided fight against the Kremlin without her. Their very public love story and family life - they have two children - (4)..... seen as an inspiration for their supporters. Yulia Ambrosimova was born in Moscow in 1976, daughter of the respected scientist Boris Ambrosimov. As economics graduate, she had a career in banking but (5)..... her job to bring up their two children when Alexei rose to prominence as an opposition politician.

SubQuestion No : 21

Q.21 Select the most appropriate option to fill in blank number 1.

Ans

✗ 1. their

✗ 2. them

✗ 3. hers

✓ 4. her

Comprehension:

In the following passage, some words have been deleted. Read the passage carefully and select the most appropriate option to fill in each blank.

Despite her background role in the past, Ms Navalnaya has always been a crucial supporter of (1)..... husband and was instrumental in getting him out of Russia for (2)..... treatment when he was poisoned with Novichok nerve agent in 2020. She has been (3)..... as the 'First Lady' of the Russian opposition. And Alexei said himself that he could not continue his increasingly desperate and one-sided fight against the Kremlin without her. Their very public love story and family life - they have two children - (4)..... seen as an inspiration for their supporters. Yulia Ambrosimova was born in Moscow in 1976, daughter of the respected scientist Boris Ambrosimov. As economics graduate, she had a career in banking but (5)..... her job to bring up their two children when Alexei rose to prominence as an opposition politician.

SubQuestion No : 22

Q.22 Select the most appropriate option to fill in blank number 2.

Ans

✓ 1. urgent

✗ 2. slow

✗ 3. crazy

✗ 4. interesting

Comprehension:

In the following passage, some words have been deleted. Read the passage carefully and select the most appropriate option to fill in each blank.

Despite her background role in the past, Ms Navalnaya has always been a crucial supporter of (1)..... husband and was instrumental in getting him out of Russia for (2)..... treatment when he was poisoned with Novichok nerve agent in 2020. She has been (3)..... as the 'First Lady' of the Russian opposition. And Alexei said himself that he could not continue his increasingly desperate and one-sided fight against the Kremlin without her. Their very public love story and family life - they have two children - (4)..... seen as an inspiration for their supporters. Yulia Ambrosimova was born in Moscow in 1976, daughter of the respected scientist Boris Ambrosimov. As economics graduate, she had a career in banking but (5)..... her job to bring up their two children when Alexei rose to prominence as an opposition politician.

SubQuestion No : 23

Q.23 Select the most appropriate option to fill in blank number 3.

Ans

✗ 1. detected

✓ 2. described

✗ 3. deleted

✗ 4. changed

Adda247 GET IT ON Google Play

Comprehension:

In the following passage, some words have been deleted. Read the passage carefully and select the most appropriate option to fill in each blank.

Despite her background role in the past, Ms Navalnaya has always been a crucial supporter of (1)..... husband and was instrumental in getting him out of Russia for (2)..... treatment when he was poisoned with Novichok nerve agent in 2020. She has been (3)..... as the 'First Lady' of the Russian opposition. And Alexei said himself that he could not continue his increasingly desperate and one-sided fight against the Kremlin without her. Their very public love story and family life - they have two children - (4)..... seen as an inspiration for their supporters. Yulia Ambrosimova was born in Moscow in 1976, daughter of the respected scientist Boris Ambrosimov. As economics graduate, she had a career in banking but (5)..... her job to bring up their two children when Alexei rose to prominence as an opposition politician.

SubQuestion No : 24

Q.24 Select the most appropriate option to fill in blank number 4.

Ans

✔ 1. has been

✘ 2. will been

✘ 3. was being

✘ 4. is been

Comprehension:

In the following passage, some words have been deleted. Read the passage carefully and select the most appropriate option to fill in each blank.

Despite her background role in the past, Ms Navalnaya has always been a crucial supporter of (1)..... husband and was instrumental in getting him out of Russia for (2)..... treatment when he was poisoned with Novichok nerve agent in 2020. She has been (3)..... as the 'First Lady' of the Russian opposition. And Alexei said himself that he could not continue his increasingly desperate and one-sided fight against the Kremlin without her. Their very public love story and family life - they have two children - (4)..... seen as an inspiration for their supporters. Yulia Ambrosimova was born in Moscow in 1976, daughter of the respected scientist Boris Ambrosimov. As economics graduate, she had a career in banking but (5)..... her job to bring up their two children when Alexei rose to prominence as an opposition politician.

SubQuestion No : 25

Q.25 Select the most appropriate option to fill in blank number 5.

Ans

✔ 1. gave up

✘ 2. brought about

✘ 3. broke down

✘ 4. keep back

Adda247