Adda247 GET IT ON Google Play

Multi Tasking Non Technical Staff and Havaldar CBIC and CBN Examination 2024

Exam Date	11/11/2024
Exam Time	4:00 PM - 5:30 PM
Subject	MTS Non Tech Havaldar CBIC and CBN Examination 2024

Section : **Numerical and Mathematical Ability**

Q.1 **A sum was deposited at a certain rate of simple interest for 4 years. If it had been a 5% higher rate of interest, then it would have amounted to ₹5,200 more. The sum deposited is:**

Ans
- ✗ 1. ₹25,000
- ✗ 2. ₹13,000
- ✗ 3. ₹10,400
- ✓ 4. ₹26,000

Q.2 **Find the simple interest (in ₹) on ₹2000 as a sum borrowed at 8% per year rate of interest for 5 years.**

Ans
- ✗ 1. 740
- ✗ 2. 840
- ✓ 3. 800
- ✗ 4. 760

Q.3 **Amar buys a wall clock for ₹300 and sells it for ₹200. Find his percentage loss.**

Ans
- ✗ 1. 32.33% gain
- ✗ 2. 31.33% gain
- ✗ 3. 30.33% loss
- ✓ 4. 33.33% loss

Q.4 The total surface area of a solid cylinder of radius 8 cm, is 704 cm². Find the volume of the cylinder.

(Use $\pi = \frac{22}{7}$)

Ans
- ✗ 1. $1602\frac{6}{7}\ cm^3$
- ✗ 2. $1026\frac{6}{7}\ cm^3$
- ✓ 3. $1206\frac{6}{7}\ cm^3$
- ✗ 4. $1106\ \frac{6}{7}\ cm^3$

Test Prime

ALL EXAMS, ONE SUBSCRIPTION

40,000+ Mock Tests

Personalised Report Card

Unlimited Re-Attempt

500+ Exam Covered

Previous Year Papers

500% Refund

DOWNLOAD NOW

Adda247 GET IT ON Google Play

Q.5 **A man travels a certain distance at 10 km/h and returns to the starting point at 8 km/h. The total time taken by him for the entire journey is one and a half hours. The total distance (in km) covered by him is:**

Ans

✗ 1. $14\frac{2}{5}$

✗ 2. $11\frac{1}{3}$

✗ 3. $12\frac{2}{3}$

✓ 4. $13\frac{1}{3}$

Q.6 The table below shows the number of people who responded to a survey about their favourite style of music.

Age	18-35	36-50	51+
Classical	75	51	54
Pop	54	67	65
Hip-Hop	60	82	78
Rock	72	78	49
Total	261	278	246

What percentage of the total sample indicated that Classical is their favourite style of music? (Rounded off to 2 decimal places)

Ans

✗ 1. 26.32%

✓ 2. 22.93%

✗ 3. 21.15%

✗ 4. 19.25%

Q.7 **In an examination, the average marks of the student in class were 85.4. If the student had got 8 more marks in History, 12 more marks in Science, 10 more marks in Computer Science, 15 less marks in Hindi and retained the same marks in other subjects, then the average would have been 87.9. How many subjects were there in the examination?**

Ans

✗ 1. 7

✗ 2. 8

✗ 3. 5

✓ 4. 6

Q.8 **The greatest number which exactly divides the numbers 38, 95 and 171 is:**

Ans

✗ 1. 9

✗ 2. 13

✗ 3. 21

✓ 4. 19

Adda247 GET IT ON Google Play

Q.9 The marked price of an article is ₹1,680 and it is sold at a discount of 19%. If there is a gain of 8%, then by what percentage above the cost price was the article marked?

Ans

✗ 1. $35\frac{1}{3}$ %

✗ 2. $31\frac{1}{3}$ %

✓ 3. $33\frac{1}{3}$ %

✗ 4. $32\frac{1}{3}$ %

Q.10 There are five baskets- A, B, C, D and E. Each basket has rings in it and the average number of rings in all five baskets is 42. If basket D is removed, the average number of rings in the remaining baskets is 38. How many rings are there in basket D?

Ans

✗ 1. 38

✗ 2. 64

✓ 3. 58

✗ 4. 42

Q.11

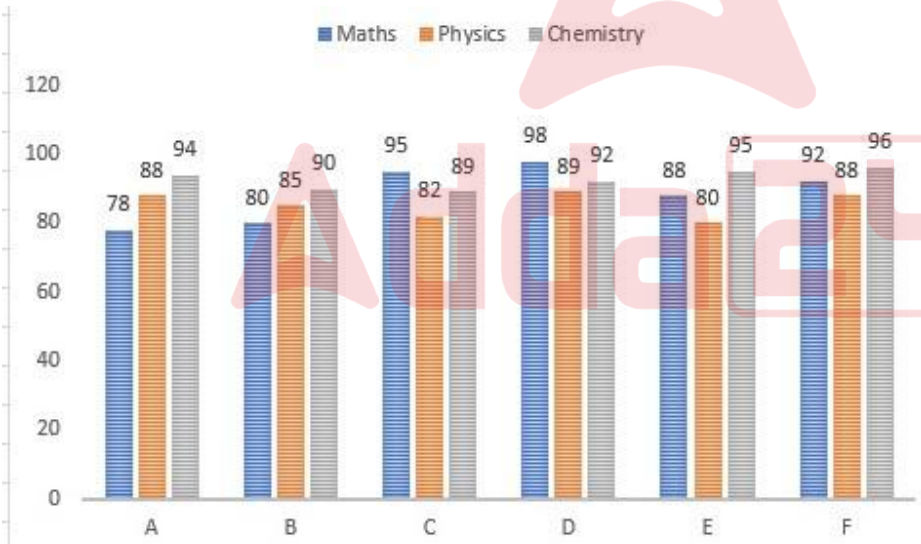

Study the given bar graph and answer the question that follows.
The bar-graph given below shows the average marks scored by six students (A, B, C, D, E and F) in Mathematics, Physics and Chemistry. The maximum marks of each subject is 100.

Find the difference between the total marks scored by B in Mathematics, Physics and Chemistry to the total marks scored by F in Mathematics, Physics and Chemistry.

Ans

✗ 1. 24

✗ 2. 12

✓ 3. 21

✗ 4. 42

Q.12 What is the height of a solid right circular cylinder of radius 21 cm if its total surface area is 3828 cm^2 $\left(\text{use } \pi = \frac{22}{7}\right)$?

Ans

✗ 1. 10 cm

✗ 2. 6 cm

✓ 3. 8 cm

✗ 4. 12 cm

Adda247 GET IT ON Google Play

Q.13 A solid sphere of radius 9 cm is melted to form a hollow, right circular cylindrical tube of length 12 cm and external radius 15 cm. The thickness (in cm) of the tube is:

Ans
- ✗ 1. 2
- ✗ 2. 4
- ✗ 3. 1
- ✓ 4. 3

Q.14 The sum of three consecutive odd numbers is 58 more than the average of these numbers. Find the largest number.

Ans
- ✓ 1. 31
- ✗ 2. 27
- ✗ 3. 37
- ✗ 4. 33

Q.15 The average marks of 60 students was found to be 48. Later on, it was discovered that a score of 68 was misread as 56. Find the correct average corresponding to the correct score.

Ans
- ✗ 1. 40.8
- ✗ 2. 54.2
- ✓ 3. 48.2
- ✗ 4. 44.2

Q.16 A dishonest shopkeeper promises to sell his goods at cost price. However, he uses a weight that actually weighs 33% less than what is written on it. Find his profit percentage.

Ans
- ✗ 1. $51\frac{34}{67}\%$
- ✗ 2. $50\frac{18}{67}\%$
- ✓ 3. $49\frac{17}{67}\%$
- ✗ 4. $48\frac{17}{67}\%$

Q.17 How long (in years) will it take for a sum of money invested at 4% per annum on simple interest to increase its value by 30%?

Ans
- ✗ 1. $4\frac{1}{2}$
- ✗ 2. $8\frac{1}{2}$
- ✗ 3. $5\frac{1}{2}$
- ✓ 4. $7\frac{1}{2}$

Q.18 Two trains start at the same time from two stations and travel towards each other with speeds of 72 km/h and 84 km/h, respectively. When they cross each other, it is found that one train has covered 108 km more than the other. What is the distance (in km) between the two stations, and after how many hours will they meet, respectively?

Ans
- ✗ 1. 1084; 7
- ✗ 2. 1244; 8
- ✓ 3. 1404; 9
- ✗ 4. 1440; 10

Adda247 GET IT ON Google Play

Q.19 The ratio between the monthly incomes of P and Q is 7 : 6 and the ratio between their expenditures is 6 : 5. If they save ₹480 each, then find P's monthly income.

Ans
✗ 1. ₹6,240
✗ 2. ₹2,880
✓ 3. ₹3,360
✗ 4. ₹2,400

Q.20 The salary of a person was reduced by 20%. By what percentage should his reduced salary be raised so as to bring it at par with his original salary?

Ans
✗ 1. 22%
✓ 2. 25%
✗ 3. 30%
✗ 4. 20%

Section : **Reasoning Ability and Problem Solving**

Q.1 OM 13 is related to RP 17 in a certain way. In the same way, WU 19 is related to ZX 23. To which of the following is IG 14 related, following the same logic?

Ans
✓ 1. LJ 18
✗ 2. KJ 18
✗ 3. KJ 17
✗ 4. LJ 17

Q.2 In a certain code language, 'KNOW' is coded as '2846' and 'WIDE' is coded as '5729'.What is the code for 'W' in the given code language?

Ans
✗ 1. 5
✗ 2. 9
✗ 3. 6
✓ 4. 2

Q.3 What will come in place of the question mark (?) in the following equation, if '+' and '−' are interchanged and '×' and '÷' are interchanged?

234 × 6 − 6 ÷ 66 + 60 = ?

Ans
✗ 1. 329
✓ 2. 375
✗ 3. 322
✗ 4. 365

Q.4 Read the given statement(s) and conclusions carefully. Assuming that the information given in the statements is true, even if it appears to be at variance with commonly known facts, decide which of the given conclusions logically follow(s) from the statement(s).

Statements:
Some babies are humans.
All babies are animals.

Conclusions:
(I) At least some animals are humans.
(II) All animals are babies.

Ans
✗ 1. Only conclusion (II) follows.
✓ 2. Only conclusion (I) follows.
✗ 3. Both conclusions (I) and (II) follow.
✗ 4. Neither conclusion (I) nor (II) follows.

Adda247 GET IT ON Google Play

Q.5 **AI10 is related to YG12 in a certain way. In the same way, BJ20 is related to ZH22. To which of the following is CK30 related, following the same logic?**

Ans
- ✗ 1. BC22
- ✗ 2. AB32
- ✗ 3. BI22
- ✓ 4. AI32

Q.6 **Read the given statement(s) and conclusions carefully. Assuming that the information given in the statements is true, even if it appears to be at variance with commonly known facts, decide which of the given conclusions logically follow(s) from the statement(s).**

Statements:
All belts are wallets.
Some wallets are glasses.

Conclusions:
(I) Some belts are glasses.
(II) Some glasses are not wallets.

Ans
- ✗ 1. Both conclusions I and II follow.
- ✗ 2. Only conclusion I follows.
- ✓ 3. Neither conclusion I nor II follows.
- ✗ 4. Only conclusion II follows.

Q.7 **In a code language, 'MBXL' is coded as 'OXZH' and 'FKRG' is coded as 'HGTC'. How will 'LUGS' be coded in that language?**

Ans
- ✗ 1. NPIN
- ✗ 2. OPJN
- ✗ 3. OQJP
- ✓ 4. NQIO

Adda247

Adda247 GET IT ON Google Play

Q.8 Select the option that is related to the third figure in the same way as the second figure is related to the first figure. Follow the analogy-

Figure 1 : Figure 2 :: Figure 3 : ?

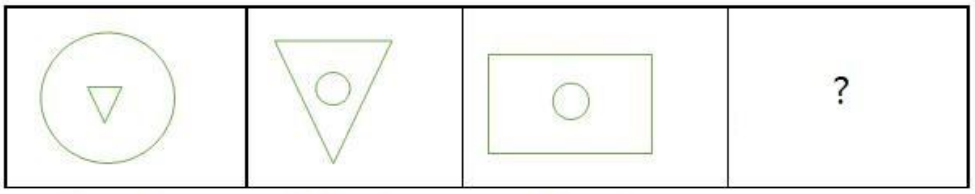

Figure 1 Figure 2 Figure 3

Ans

✗ 1.
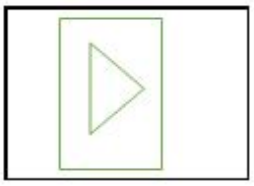

✓ 2.
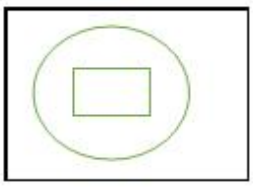

✗ 3.
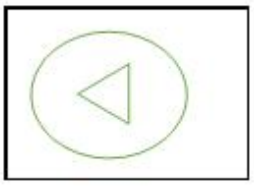

✗ 4.
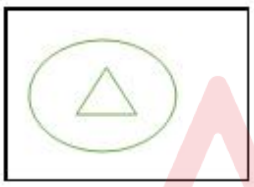

Q.9 **In the following number-pairs, the second number is obtained by applying certain mathematical operations to the first number. Select the set in which the numbers are related in the same way as are the numbers of the following sets.**

(NOTE: Operations should be performed on the whole numbers, without breaking down the numbers into its constituent digits. E.g. 13 – Operations on 13 such as adding/subtracting/multiplying etc. to 13 can be performed. Breaking down 13 into 1 and 3 and then performing mathematical operations on 1 and 3 is not allowed.)

12, 108
20, 180

Ans

✗ 1. 14, 125

✗ 2. 30, 290

✗ 3. 18, 156

✓ 4. 25, 225

Q.10 **What should come in place of the question mark (?) in the given series based on the English alphabetical order?**

FOM, ILJ, LIG, OFD, ?

Ans

✗ 1. SCB

✗ 2. SCA

✓ 3. RCA

✗ 4. RCB

Adda247 GET IT ON Google Play

Q.11 **In a certain code language, 'BEND' is written as 'ADMC' and 'FISH' is written as 'EHRG'. How will 'EVIL' be written in that language?**

Ans
- ✗ 1. DWHK
- ✗ 2. DUJM
- ✗ 3. FWJM
- ✓ 4. DUHK

Q.12

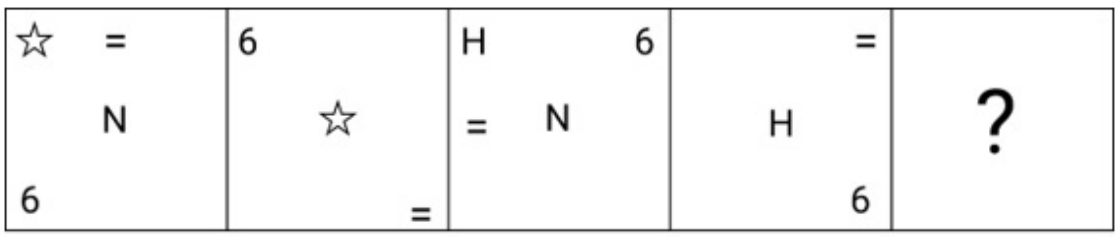

Which figure should replace the question mark (?) in the following series if it were to be continued?

Ans

✗ 1.
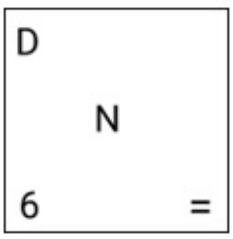

✓ 2.
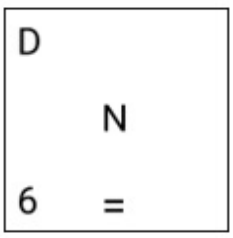

✗ 3.
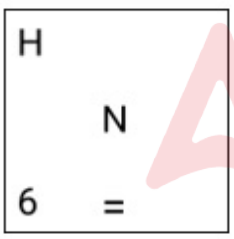

✗ 4.
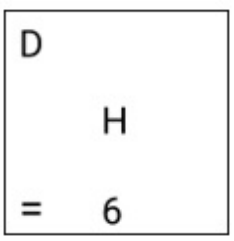

Q.13 **E, F, G, H, I, J and K are sitting around a circular table facing the centre (but not necessarily in the same order). I sits third to the left of J. E is an immediate neighbour of both G and H. G sits third to the right of J. F sits second to the right of I. What is the position of K with respect to H?**

Ans
- ✗ 1. Third to the right
- ✗ 2. Immediate right
- ✓ 3. Third to the left
- ✗ 4. Second to the left

Q.14 **Which of the following interchanges of signs would make the given equation correct?**
8 − 4 + 144 ÷ 16 × 27 = 14

Ans
- ✗ 1. − and +
- ✗ 2. + and ×
- ✗ 3. ÷ and −

Adda247 GET IT ON Google Play

Q.15 In a certain code language, 'FITS' is coded as 'ULID' and 'GIFT' is coded as 'IUZD'.
What is the code for 'G' in the given code language?

Ans
- ✗ 1. D
- ✗ 2. I
- ✓ 3. Z
- ✗ 4. U

Q.16 Select the number from among the given options that can replace the question mark (?) in the following series.
86, 91, 101, 116, ?

Ans
- ✗ 1. 126
- ✗ 2. 159
- ✓ 3. 136
- ✗ 4. 134

Q.17 A, B, L, N, S, T and Z are seven candidates sitting around a circular table, facing the centre (but not necessarily in the same order), for a group discussion. L is sitting third to the left of N. N is sitting exactly between T and B. Z is an immediate neighbour of B and is sitting third to the left of S. Z is also an immediate neighbour of A. Who is sitting second to the left of N?

Ans
- ✗ 1. Z
- ✗ 2. L
- ✗ 3. A
- ✓ 4. S

Q.18 6 is related to 77 following a certain logic. Following the same logic, 9 is related to 116. To which of the following is 11 related, following the same logic?
(NOTE: Operations should be performed on the whole numbers, without breaking down the numbers into its constituent digits. E.g. 13 – Operations on 13 such as adding/subtracting/multiplying etc. to 13 can be performed. Breaking down 13 into 1 and 3 and then performing mathematical operations on 1 and 3 is not allowed.)

Ans
- ✗ 1. 141
- ✗ 2. 132
- ✓ 3. 142
- ✗ 4. 143

Adda247

Adda247 GET IT ON Google Play

Q.19

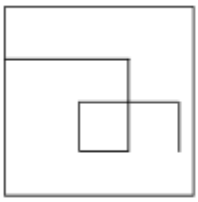

Select the option figure in which the given figure (X) is embedded as its part (rotation is NOT allowed).

(x)

Ans

✔ 1. 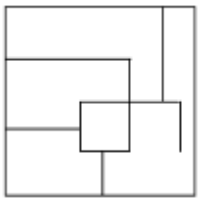

✘ 2. 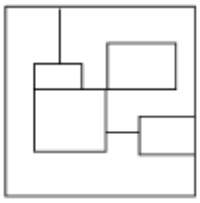

✘ 3. 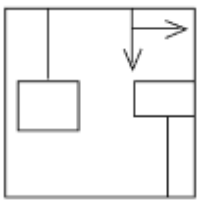

✘ 4. 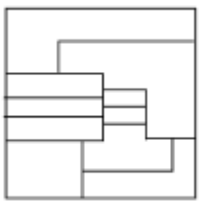

Q.20

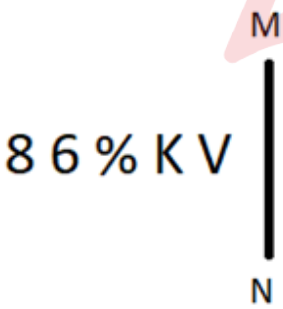

Select the correct mirror image of the given figure when the mirror is placed at MN as shown below.

Ans

✔ 1. 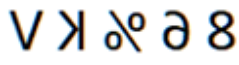

✘ 2. 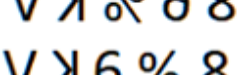

✘ 3. 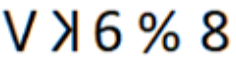

✘ 4. 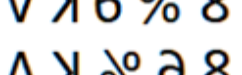

Section : **General Awareness**

Q.1 **Which team won the first edition of the Women's Premier League (WPL) event in the year 2023?**

Ans

✘ 1. Delhi Capitals

✘ 2. Gujarat Giants

✔ 3. Mumbai Indians

✘ 4. Royal Challengers Bangalore

Adda247 GET IT ON Google Play

Q.2 Which of the following statements is/are correct temples of Khajuraho?
a) Equal importance is given to human experience and spiritual pursuit.
b) Jain and Hindu temples are also found at Khajuraho.
c) Chausanth Yogini temple is one of the important temples here.

Ans
- ✔ 1. All a, b and c
- ✘ 2. Only c and a
- ✘ 3. Only b and c
- ✘ 4. Only a and b

Q.3 The Indian Ministry of Environment, Forest and Climate Change maintains a log of all the endangered species of India along with their conservation status. What is the name of this book?

Ans
- ✘ 1. The Book of Endangered Species
- ✘ 2. The Black Book
- ✘ 3. Indian Life Catalogue
- ✔ 4. Red Data Book

Q.4 The famous folk dance 'Dholacha Nach' is performed in which state?

Ans
- ✔ 1. Maharashtra
- ✘ 2. Rajasthan
- ✘ 3. Madhya Pradesh
- ✘ 4. Bihar

Q.5 Which of the following festivals is celebrated in the month of Chaitra?

Ans
- ✘ 1. Diwali
- ✘ 2. Janmashtami
- ✔ 3. Ramnavami
- ✘ 4. Dussehra

Q.6 On 11th December 2022, who among the following took over as the Deputy Chief Minister of Himachal Pradesh?

Ans
- ✔ 1. Mukesh Agnihotri
- ✘ 2. Shiv Pratap Shukla
- ✘ 3. Vikramaditya Singh
- ✘ 4. Jairam Thakur

Q.7 Which of the following is an example of a physical change? In this example, there is no change in chemical composition of matter.
A: Coal changing into coal ash on burning
B: Preparing a sweet drink by mixing sugar in water
C: White washing walls using a solution of lime and water
D: Mixing salt and lemon juice in a beaker

Ans
- ✘ 1. Only C
- ✔ 2. Only B
- ✘ 3. Only D
- ✘ 4. Only A

Q.8 Who was the Prime Minister when the 11th Fundamental Duty was incorporated into the Indian Constitution?

Ans
- ✘ 1. Indira Gandhi
- ✘ 2. Gulzari Lal Nanda
- ✔ 3. Atal Bihari Vajpayee
- ✘ 4. Lal Bahadur Shastri

Adda247 GET IT ON Google Play

Q.9 Which of the following is/are an example of a non-tax revenue receipt?

Ans
- ✗ 1. External commercial borrowings
- ✗ 2. Income tax
- ✓ 3. Interest income
- ✗ 4. Disinvestment

Q.10 The village servants or functionaries, who constituted of groups of families in Vijayanagar empire, were called _____.

Ans
- ✓ 1. ayagars
- ✗ 2. vellalars
- ✗ 3. amaranayakas
- ✗ 4. nayakas

Q.11 The position of the President in the Indian Political system is that of a _____.

Ans
- ✓ 1. Nominal Executive
- ✗ 2. Real Executive
- ✗ 3. Dictator
- ✗ 4. King

Q.12 In which season of the Ultimate Kho-Kho League tournament was Ramji Kashyap awarded the Player of the tournament?

Ans
- ✓ 1. Season 2
- ✗ 2. Season 3
- ✗ 3. Season 4
- ✗ 4. Season 1

Q.13 Where is the headquarters of the West Central Railway Zone?

Ans
- ✓ 1. Jabalpur
- ✗ 2. Maligaon
- ✗ 3. Hubli
- ✗ 4. Bilaspur

Q.14 Which of the following national leaders of India inaugurated the first Akhil Bhartiya Kalidas Samman Samaroh held in Ujjain in 1958?

Ans
- ✗ 1. Jawaharlal Nehru
- ✗ 2. Sardar Patel
- ✗ 3. Lal Bahadur Shastri
- ✓ 4. Rajendra Prasad

Q.15 In rat-hole mining, which of the following minerals is mined?

Ans
- ✗ 1. Gold
- ✗ 2. Nickel
- ✓ 3. Coal
- ✗ 4. Bauxite

Q.16 What approach did Dadabhai Naoroji use to calculate the Poverty Line?

Ans
- ✗ 1. Industrial output
- ✓ 2. Prisoner menu
- ✗ 3. Agricultural productivity
- ✗ 4. Export-import data

Adda247

Adda247 GET IT ON Google Play

Q.17 Literal meaning of 'megalith' is _____.

Ans
- ✗ 1. a huge shelter
- ✗ 2. a cave
- ✗ 3. a mortuary
- ✓ 4. a big stone

Q.18 Gluten formation is observed in various foods like pasta, noodles, pizzas, and bread. Gluten occurs when two specific proteins are mixed with water. Name the two proteins responsible for gluten formation.

Ans
- ✗ 1. Glutenin and Glycine
- ✓ 2. Glutenin and Gliadin
- ✗ 3. Glutenin and Casein
- ✗ 4. Glutenin and Albumin

Q.19 At which of the following places was the first Singh Sabha founded in 1873?

Ans
- ✗ 1. Lahore
- ✗ 2. Jullundur
- ✓ 3. Amritsar
- ✗ 4. Multan

Q.20 The National Apprenticeship Promotion Scheme (NAPS) was launched by the Government of India in the year _____.

Ans
- ✗ 1. 2022
- ✗ 2. 2005
- ✗ 3. 2012
- ✓ 4. 2016

Q.21 Which of the following Hindi novels is written by Vishnu Prabhakar?

Ans
- ✗ 1. Vinayak
- ✗ 2. Kyapa
- ✓ 3. Ardhnarishwar
- ✗ 4. Mujhe Chand Chahiye

Q.22 Which state lies in the rain shadow region of the Arabian Sea branch of the southwest monsoon?

Ans
- ✗ 1. Gujarat
- ✓ 2. Tamil Nadu
- ✗ 3. Kerala
- ✗ 4. Goa

Q.23 The Fourth Anglo-Mysore War was fought in the year _____.

Ans
- ✓ 1. 1799
- ✗ 2. 1800
- ✗ 3. 1796
- ✗ 4. 1797

Q.24 In 2023, the philanthropic organisation Carnegie Corporation of New York placed Ajay Banga, the President of _____, on its annual 'Great Immigrants' list. This list consists of honourees who have enriched and strengthened America and its democracy through their contributions and actions.

Ans
- ✓ 1. World Bank
- ✗ 2. Asian Development Bank
- ✗ 3. European Union
- ✗ 4. African Union

Adda247

Adda247 GET IT ON Google Play

Q.25 For which song did Tanvi Shah become the first Indian woman to win a Grammy Award in 2010?

Ans
- ✔ 1. Jai Ho
- ✘ 2. Bharat Ki Beti
- ✘ 3. Ae Watan
- ✘ 4. Vande Mataram

Section : English Language and Comprehension

Q.1 Select the most appropriate synonym of the given word.

Collapse

Ans
- ✔ 1. Fall
- ✘ 2. Surprise
- ✘ 3. Jump
- ✘ 4. Side

Q.2 The following sentence has been split into four segments. Identify the segment that contains a grammatical error.

If I wrote an email / to my boss now, / he will react / by yelling at me tomorrow in the morning.

Ans
- ✘ 1. he will react
- ✘ 2. to my boss now,
- ✘ 3. by yelling at me tomorrow in the morning.
- ✔ 4. If I wrote an email

Q.3 The following sentence has been divided into parts. One of them may contain an error. Select the part that contains the error from the given options. If you don't find any error, mark 'No error' as your answer.

If the players don't wear sunscreen, / their faces will / get reddest.

Ans
- ✔ 1. get reddest
- ✘ 2. their faces will
- ✘ 3. If the players don't wear sunscreen,
- ✘ 4. No error

Q.4 Select the most appropriate option that can substitute the underlined words in the given sentence.

I have <u>never had</u> and never will be dependent on him.

Ans
- ✔ 1. never been
- ✘ 2. was never being
- ✘ 3. never has
- ✘ 4. has never been

Q.5 Select the most appropriate synonym of the underlined word.
I did not like his <u>bossy</u> attitude.

Ans
- ✘ 1. benevolent
- ✘ 2. idiosyncratic
- ✔ 3. controlling
- ✘ 4. sensible

Adda247 GET IT ON Google Play

Q.6 Select the INCORRECTLY spelt word from the given sentence.

The kitten's playful behaivor brought joy to the entire family.

Ans
1. Joy
2. Kitten's
3. Playful
4. Behaivor ✔

Q.7 Select the most appropriate ANTONYM of the given word.

compassionate

Ans
1. hardworking
2. disciplined
3. confident
4. cruel ✔

Q.8 Select the most appropriate option to fill in the blank .

The company's decision to relocate had a negative _____ on its employees.

Ans
1. conclusion
2. effect ✔
3. establish
4. accommodation

Q.9 Select the most appropriate option that can substitute the underlined segment in the given sentence.

Always keep in mind leaner bodies need more calories than <u>fattest</u> ones.

Ans
1. fatter ✔
2. more fatter
3. fat
4. the fattest

Q.10 Select the most appropriate ANTONYM of the given word.

Brave

Ans
1. Dim
2. Boundless
3. Cowardly ✔
4. Earthly

Q.11 Select the option that can be used as a one-word substitute for highlighted group of words in the given sentence.

He devoted his entire life to the study of the human mind.

Ans
1. philology
2. psychology ✔
3. physiology
4. physics

Adda247

Adda247 GET IT ON Google Play

Q.12 **Select the most appropriate idiom that can substitute the underlined segment in the given sentence.**

We often go camping, but I have never been to that particular part of town or country before.

Ans
- ✔ 1. neck of the woods
- ✘ 2. get it in the neck
- ✘ 3. knock on wood
- ✘ 4. risk one's neck

Q.13 **Select the most appropriate meaning of the underlined idiom from the alternatives.**

Rajiv will understand some day that all his friends are fair weather friends.

Ans
- ✘ 1. True friends help you when you need them
- ✘ 2. Friends generally have similar characteristics
- ✔ 3. A friend who stays only when times are convenient
- ✘ 4. A friend who meets you only during pleasant weather

Q.14 **Select the option that can be used as a one-word substitute for the underlined word.**
The old library had a musty smell from years of neglect.

Ans
- ✘ 1. foggy
- ✘ 2. fresh
- ✔ 3. stale
- ✘ 4. casual

Q.15 **Select the most appropriate option that can substitute the underlined segment in the given sentence.**

Rahul was angry of his brother as he broke his pen.

Ans
- ✔ 1. at
- ✘ 2. on
- ✘ 3. of
- ✘ 4. from

Q.16 **Select the sentence that has a grammatical error.**

Ans
- ✘ 1. She is an artist at a local gallery.
- ✘ 2. The cat is sleeping on a mat.
- ✔ 3. They have an information about the event.
- ✘ 4. Can you bring me the keys to the car?

Q.17 **Select the most appropriate option to fill in the blank.**
When we _____ ourselves, we activate a variety of psychological processes that help us achieve our objectives and improve our overall well-being.

Ans
- ✘ 1. doubt
- ✔ 2. believe in
- ✘ 3. demolish
- ✘ 4. linger

Adda247

Adda247 GET IT ON Google Play

Q.18 **Select the correct spelling from the given options to fill in the blank.**
We _____ to keep you informed of any delay to your expected delivery date.

Ans
- ✗ 1. endevor
- ✓ 2. endeavour
- ✗ 3. endevour
- ✗ 4. endavour

Q.19 **Select the most appropriate option that can substitute the underlined segment in the given sentence.**

Effective <u>responses of climate change</u> are imperative to protect the world's children and fulfil their rights.

Ans
- ✓ 1. responses to climate change
- ✗ 2. responses at climate change
- ✗ 3. responses from climate change
- ✗ 4. responses with climate change

Q.20 **Select the option that rectifies the INCORRECT spelling in the given sentence.**
If you try to conwince people that money is not very important, then you are barking up the wrong tree.

Ans
- ✓ 1. convince
- ✗ 2. convincee
- ✗ 3. canvince
- ✗ 4. conveence

Comprehension:

In the following passage, some words have been deleted. Read the passage carefully and select the most appropriate option to fill in each blank.

In the contemporary times, sports and games are emerging as one of the brightest careers. It expects to ___1___ at a very high moral plane. It demands honesty and transparency. Sports further demand continuous practice, hard work and ___2___ training. One must understand that sport not only has physical benefits but also ___3___ concentration and inner strength. Not only this, one who plays feels that ____4___ overall personality has undergone a change for better. Besides, social connectivity or networking, games develop ___5___ spirit in players.

SubQuestion No : 21

Q.21 **Select the most appropriate option to fill in blank number 1.**

Ans
- ✓ 1. operate
- ✗ 2. dwell
- ✗ 3. desynchronise
- ✗ 4. decide

Comprehension:

In the following passage, some words have been deleted. Read the passage carefully and select the most appropriate option to fill in each blank.

In the contemporary times, sports and games are emerging as one of the brightest careers. It expects to ___1___ at a very high moral plane. It demands honesty and transparency. Sports further demand continuous practice, hard work and ___2___ training. One must understand that sport not only has physical benefits but also ___3___ concentration and inner strength. Not only this, one who plays feels that ____4___ overall personality has undergone a change for better. Besides, social connectivity or networking, games develop ___5___ spirit in players.

SubQuestion No : 22

Q.22 **Select the most appropriate option to fill in blank number 2.**

Ans
- ✗ 1. abated
- ✗ 2. paltry
- ✓ 3. relentless
- ✗ 4. faltering

Adda247 GET IT ON Google Play

Comprehension:

In the following passage, some words have been deleted. Read the passage carefully and select the most appropriate option to fill in each blank.

In the contemporary times, sports and games are emerging as one of the brightest careers. It expects to ___1___ at a very high moral plane. It demands honesty and transparency. Sports further demand continuous practice, hard work and ___2___ training. One must understand that sport not only has physical benefits but also ___3___ concentration and inner strength. Not only this, one who plays feels that ____4___ overall personality has undergone a change for better. Besides, social connectivity or networking, games develop ___5___ spirit in players.

SubQuestion No : 23

Q.23 Select the most appropriate option to fill in blank number 3.

Ans

✗ 1. underlines

✗ 2. deteriorates

✗ 3. controls

✓ 4. boosts

Comprehension:

In the following passage, some words have been deleted. Read the passage carefully and select the most appropriate option to fill in each blank.

In the contemporary times, sports and games are emerging as one of the brightest careers. It expects to ___1___ at a very high moral plane. It demands honesty and transparency. Sports further demand continuous practice, hard work and ___2___ training. One must understand that sport not only has physical benefits but also ___3___ concentration and inner strength. Not only this, one who plays feels that ____4___ overall personality has undergone a change for better. Besides, social connectivity or networking, games develop ___5___ spirit in players.

SubQuestion No : 24

Q.24 Select the most appropriate option to fill in blank number 4.

Ans

✗ 1. his

✗ 2. it's

✓ 3. one's

✗ 4. their

Comprehension:

In the following passage, some words have been deleted. Read the passage carefully and select the most appropriate option to fill in each blank.

In the contemporary times, sports and games are emerging as one of the brightest careers. It expects to ___1___ at a very high moral plane. It demands honesty and transparency. Sports further demand continuous practice, hard work and ___2___ training. One must understand that sport not only has physical benefits but also ___3___ concentration and inner strength. Not only this, one who plays feels that ____4___ overall personality has undergone a change for better. Besides, social connectivity or networking, games develop ___5___ spirit in players.

SubQuestion No : 25

Q.25 Select the most appropriate option to fill in blank number 5.

Ans

✓ 1. sportsmanship

✗ 2. captaincy

✗ 3. companionship

✗ 4. leadership