Adda247 GET IT ON Google Play

Multi Tasking Non Technical Staff and Havaldar CBIC and CBN Examination 2024

Exam Date	12/11/2024
Exam Time	4:00 PM - 5:30 PM
Subject	MTS Non Tech Havaldar CBIC and CBN Examination 2024

Section : **Numerical and Mathematical Ability**

Q.1 **In an election there were only two candidates, Geeta and Shyama. Geeta received 15% of the total votes and Shyama received 8700 votes. 60% of the voters did not cast their vote to either of the two candidates. Find the total percentage of votes that Shyama received, assuming that all the votes cast were valid.**

Ans
- ✗ 1. 24%
- ✗ 2. 23%
- ✗ 3. 22%
- ✓ 4. 25%

Q.2 The height of a cylindrical pillar is 20 m. The diameter of its base is 350 cm. What will be the cost of painting the curved surface of the pillar at 40/m^2? $\left(\pi = \frac{22}{7}\right)$

Ans
- ✓ 1. ₹8,800
- ✗ 2. ₹8,600
- ✗ 3. ₹8,400
- ✗ 4. ₹8,000

Q.3 **Harsha obtained 72, 63 and 81 marks (out of 100) in Maths, Physics and Chemistry, respectively. What is the average of his marks?**

Ans
- ✓ 1. 72
- ✗ 2. 63
- ✗ 3. 81
- ✗ 4. 84

Q.4 **The average salary of all 50 employees including 5 officers of a company is₹855. If the average salary of the officers is₹2,550, find the average salary of the remaining staff of the company.**
(Rounded to the nearest integer.)

Ans
- ✗ 1. ₹637
- ✓ 2. ₹667
- ✗ 3. ₹657
- ✗ 4. ₹677

Q.5 **Find the simple interest (in ₹) on ₹3500 as a sum borrowed at 6% per year rate of interest for 6 years.**

Ans
- ✗ 1. 1220
- ✗ 2. 1200
- ✓ 3. 1260
- ✗ 4. 1300

Test Prime

ALL EXAMS, ONE SUBSCRIPTION

40,000+ Mock Tests

Personalised Report Card

Unlimited Re-Attempt

500+ Exam Covered

Previous Year Papers

500% Refund

DOWNLOAD NOW

Adda247 GET IT ON Google Play

Q.6 **The marked price of a speaker is ₹520 and the shopkeeper offers a discount of 10% and still he gains 17%. If no discount is allowed, then find the gain percentage.**

Ans

✗ 1. 25%

✗ 2. 27%

✗ 3. 20%

✓ 4. 30%

Q.7 **In a hospital, 60% of the patients are men, 25% of the patients are women, and 15% of the patients are children. If the average age of the men is 40 years, that of the women is 36 years, and that of the children is 8 years. What is the average age of all the patients?**

Ans

✗ 1. 24.3 years

✓ 2. 34.2 years

✗ 3. 32.4 years

✗ 4. 23.4 years

Q.8 **A sum of money at simple interest amounts to ₹2,500 in three years and ₹3,000 in five years. What is the rate of interest (correct up to two decimal places)?**

Ans

✓ 1. 14.29%

✗ 2. 14.25%

✗ 3. 15%

✗ 4. 13.56%

Q.9 The given table shows the number of pastries sold by four different bakeries in four different months.

Month / Bakery	April	May	June	July
X	640	665	962	748
Y	584	782	456	698
Z	612	498	729	621
T	771	630	568	777

What is the difference between the total number of pastries sold by bakeries X and T together in June, and the total number of pastries sold by bakeries Y and Z together in April?

Ans

✓ 1. 334

✗ 2. 374

✗ 3. 314

✗ 4. 354

Adda247 GET IT ON Google Play

Q.10

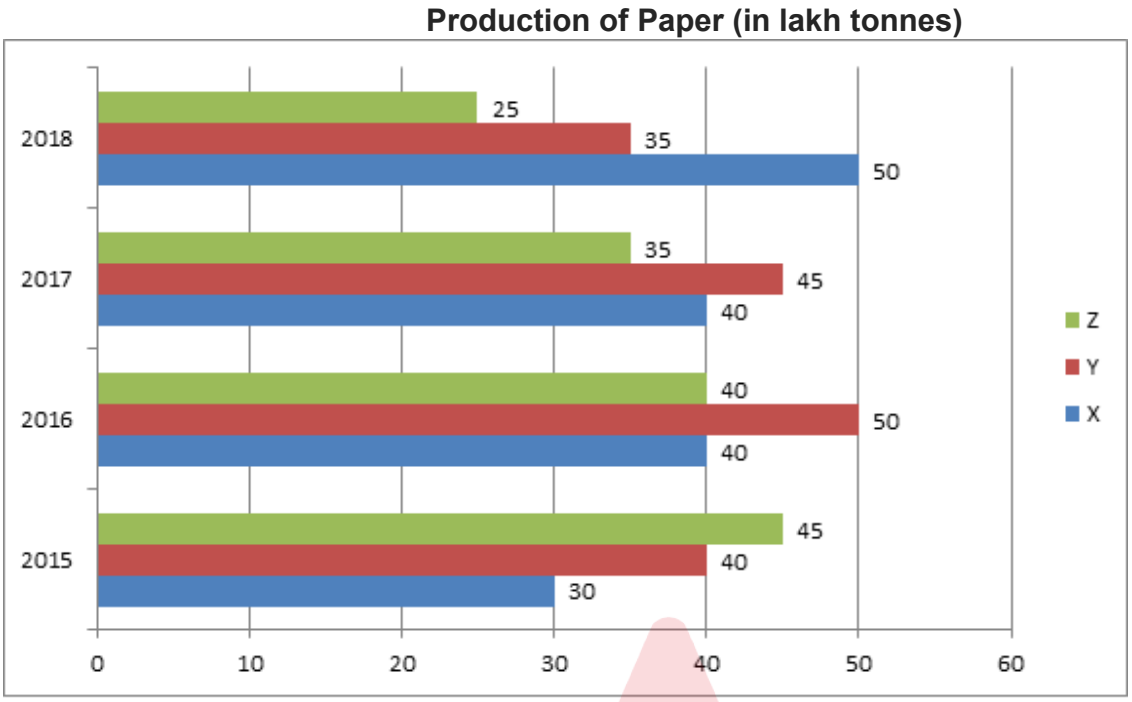

Study the given bar graph carefully and answer the question that follows.

The bar graph given below gives the data of production of paper (in lakh tonnes) by 3 different companies X, Y and Z over the years 2015 to 2018.

In which year was the percentage of production of company Y to the production of company Z the maximum?

Ans
- ✗ 1. 2017
- ✓ 2. 2018
- ✗ 3. 2015
- ✗ 4. 2016

Q.11 **Using the factor method of HCF, which of the following is the HCF of 160 and 256?**

Ans
- ✗ 1. 40
- ✓ 2. 32
- ✗ 3. 64
- ✗ 4. 16

Q.12 **Mihir buys a toy for ₹70 and sells it for ₹90. What is his gain percentage?**

Ans
- ✗ 1. 35.62%
- ✗ 2. 25.25%
- ✓ 3. 28.57%
- ✗ 4. 20%

Q.13 **The average score of 30 students (boys and girls only) in a class test was 16.2 and that of 18 boys in the same test was 16. The average score of girls in the same test was:**

Ans
- ✗ 1. 16.1
- ✗ 2. 16.7
- ✓ 3. 16.5
- ✗ 4. 16.3

Adda247 GET IT ON Google Play

Q.14 **Two trains start at the same time from two stations and proceed towards each other at speeds of 120 km/hr and 80 km/hr, respectively. When they meet, it is found that one train has travelled 60 km more than the other. What is the distance (in km) between the two stations?**

Ans
- ✗ 1. 387
- ✓ 2. 300
- ✗ 3. 268
- ✗ 4. 452

Q.15 What is the mean proportional between $(6-2\sqrt{2})$ and $(9+3\sqrt{2})$?

Ans
- ✗ 1. $\sqrt{54}$
- ✗ 2. $\sqrt{66}$
- ✓ 3. $\sqrt{42}$
- ✗ 4. $\sqrt{52}$

Q.16 **Find the simple interest (in ₹) on ₹2500 as a sum borrowed at 3% per year rate of interest for 3 years.**

Ans
- ✗ 1. 165
- ✗ 2. 265
- ✓ 3. 225
- ✗ 4. 185

Q.17 The radius of the base of a right circular cone is 28 cm and its slant height is 13 cm. Find its lateral surface area. $\left(\text{Use } \pi = \frac{22}{7}.\right)$

Ans
- ✗ 1. $1044\ cm^2$
- ✗ 2. $1122\ cm^2$
- ✗ 3. $1140\ cm^2$
- ✓ 4. $1144\ cm^2$

Q.18 **The marked price of a mobile phone at a showroom is ₹25,000 and is sold at successive discounts of 20%, 15% and 10%. Find its selling price.**

Ans
- ✗ 1. ₹15,000
- ✗ 2. ₹14,960
- ✗ 3. ₹14,000
- ✓ 4. ₹15,300

Q.19 The curved surface of a right circular cylinder is to be coloured at the rate of ₹1.50 per sq. cm. If the radius of the circular base is 21 cm and height is 10 cm, then what will be the cost (in ₹) of colouring? (Take $\pi = \frac{22}{7}$)

Ans
- ✓ 1. 1980
- ✗ 2. 1960
- ✗ 3. 2000
- ✗ 4. 1940

Adda247

Adda247 GET IT ON Google Play

Q.20 **A policeman travelling at a speed of 120 km/h chases a thief 5000 m away from him, and travelling at a speed of 100 km/h. What is the time taken by the policeman to catch the thief?**

Ans
- ✗ 1. 10 min
- ✗ 2. 13.5 min
- ✗ 3. 20 min
- ✓ 4. 15 min

Section : **Reasoning Ability and Problem Solving**

Q.1 **What will come in place of the question mark (?) in the following equation, if '−' and ' + ' are interchanged and '÷' and '×' are interchanged?**
15 − 4 + 9 × 3 ÷ 6 = ?

Ans
- ✗ 1. 12
- ✗ 2. 18
- ✗ 3. 10
- ✓ 4. 1

Q.2

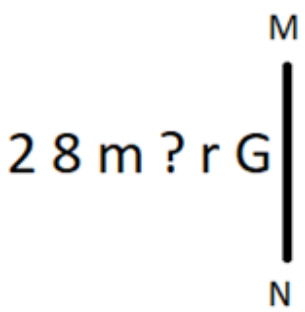

Select the correct mirror image of the given figure when the mirror is placed at MN as shown below.

Ans
- ✓ 1. 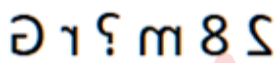
- ✗ 2. 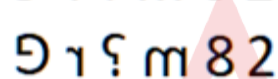
- ✗ 3.
- ✗ 4. 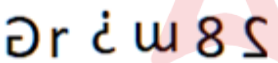

Q.3 **In a code language, 'KITE' is written as 'PRGV' and 'MARBLE' is written as 'NZIYOV'. How will 'DOLPHIN' be written in the same language?**

Ans
- ✗ 1. XMOKSRM
- ✗ 2. WMOKSRM
- ✗ 3. XLOKSRM
- ✓ 4. WLOKSRM

Q.4 **In a code language, 'VGAL' is coded as 'BEGJ' and 'XQEB' is coded as 'DOKZ'. How will 'HTSO' be coded in that language?**

Ans
- ✗ 1. MRZL
- ✗ 2. MSZK
- ✓ 3. NRYM
- ✗ 4. NQYL

Adda247 GET IT ON Google Play

Q.5

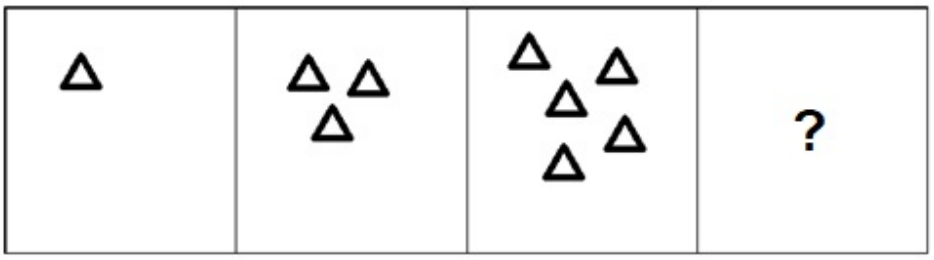

Select the option that will replace the question mark (?) and complete the given figure series.

Ans

✔ 1.

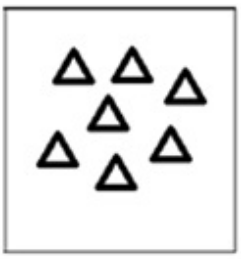

✘ 2.

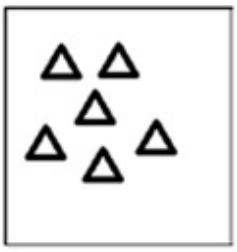

✘ 3.

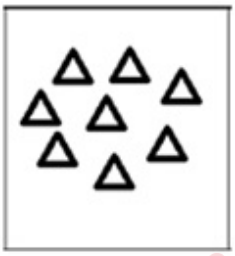

✘ 4.

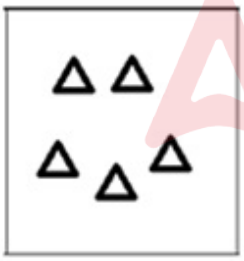

Q.6 **In a certain code language, 'let us go' is coded as 'ck ru tb' and 'please go away' is coded as 'tb mg du'. How is 'go' coded in that code language?**

Ans

✘ 1. ru

✘ 2. mg

✔ 3. tb

✘ 4. du

Adda247 GET IT ON Google Play

Q.7

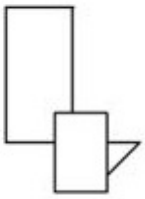

Select the option in which the given figure is embedded (rotation is NOT allowed).

Ans

✗ 1.

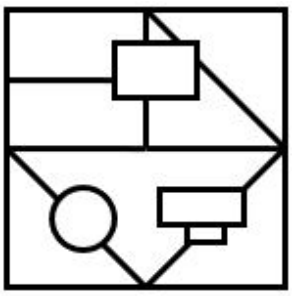

✗ 2.

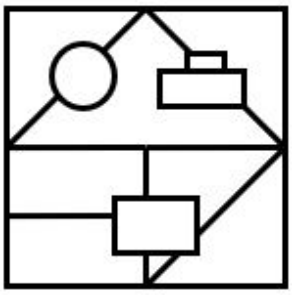

✓ 3.

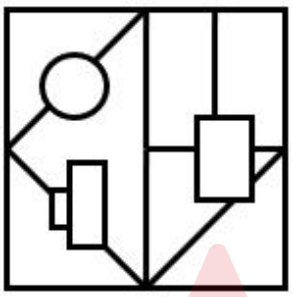

✗ 4.

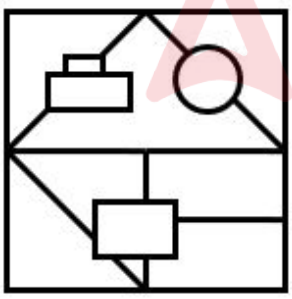

Q.8 BZ7 is related to GE15 in a certain way. In the same way, PN13 is related to US21. To which of the following is IG12 related following the same logic?

Ans

✗ 1. NL21

✓ 2. NL20

✗ 3. PM20

✗ 4. PN21

Q.9 What will come in place of the question mark (?) of the following equation, if '+' and '−' are interchanged and '×' and '÷' are interchanged?

7 + 8 – 24 × 6 ÷ 3 = ?

Ans

✗ 1. 16

✓ 2. 11

✗ 3. 8

✗ 4. 15

Adda247 GET IT ON Google Play

Q.10 What should come in place of the question mark (?) in the given series based on the English alphabetical order?

TCU, UFP ,VIK, WLF ,?

Ans
✗ 1. XPA
✗ 2. XOC
✓ 3. XOA
✗ 4. XOB

Q.11 E, F, G, H, P, S, and T are sitting around a circular table, facing the centre (but not necessarily in the same order). F sits second to the right of T. P sits to the immediate left of S. Only one person sits between P and G when counted from the left of P. H sits third to the right of E.How many people are sitting between H and P when counted from the right of H?

Ans
✓ 1. None
✗ 2. Three
✗ 3. Two
✗ 4. One

Q.12 11 is related to 78 following a certain logic. Following the same logic, 6 is related to 43. To which of the following is 31 related, following the same logic?

(NOTE : Operations should be performed on the whole numbers, without breaking down the numbers into its constituent digits. E.g. 13 – Operations on 13 such as adding / subtracting / multiplying, etc., to 13 can be performed. Breaking down 13 into 1 and 3 and then performing mathematical operations on 1 and 3 is not allowed.)

Ans
✗ 1. 159
✓ 2. 218
✗ 3. 145
✗ 4. 249

Q.13 What should come in place of the question mark (?) in the given series?

6 16 27 39 52 ?

Ans
✓ 1. 66
✗ 2. 64
✗ 3. 65
✗ 4. 67

Q.14 In a certain code language, 'gre pul sep' means 'eat the sofa', 'pul pra sem' means 'clear my sofa' and 'gre boi nad' means 'the great river'. What is the code for 'the' in the same code language?

Ans
✗ 1. nad
✗ 2. pul
✗ 3. sep
✓ 4. gre

Q.15 TW21 is related to ZC66 in a certain way. In the same way, UX33 is related to AD78. To which of the following is MP45 related, following the same logic?

Ans
✗ 1. VS90
✗ 2. VS80
✗ 3. SV80
✓ 4. SV90

Adda247

Adda247 GET IT ON Google Play

Q.16 Seven executives of a law firm (P, Q, R, S, T, U and V) are sitting at a circular table for a meeting, everyone facing towards the center(but not necessarily in the same order)

- P is an immediate neighbor of both U and S
- Q is sitting to the immediate right of S, and is one of the immediate neighbors of T
- V is sitting second to the right of T.

Who is sitting second to the left of U?

Ans

✗ 1. V

✓ 2. R

✗ 3. Q

✗ 4. T

Q.17 Select the set in which the numbers are related in the same way as are the numbers of the following sets.
(NOTE : Operations should be performed on the whole numbers, without breaking down the numbers into its constituent digits. E.g. 13 – Operations on 13 such as adding /deleting /multiplying etc. to 13 can be performed. Breaking down 13 into 1 and 3 and then performing mathematical operations on 1 and 3 is not allowed)
(18, 108, 12)
(33, 198, 22)

Ans

✓ 1. (42, 252, 28)

✗ 2. (42, 254, 28)

✗ 3. (40, 252, 28)

✗ 4. (42, 252, 26)

Q.18 Read the given statements and conclusions carefully. Assuming that the information given in the statements is true, even if it appears to be at variance with commonly known facts, decide which of the given conclusions logically follow(s) from the statements.

Statements:
No sunflower is a lily.
No lily is a rose.

Conclusions:
(I) No sunflower is a rose.
(II) No rose is a lily.

Ans

✓ 1. Only conclusion II follows

✗ 2. Only conclusion I follows

✗ 3. Neither conclusion I nor II follows

✗ 4. Both conclusion I and II follow

Adda247

Adda247 GET IT ON Google Play

Q.19

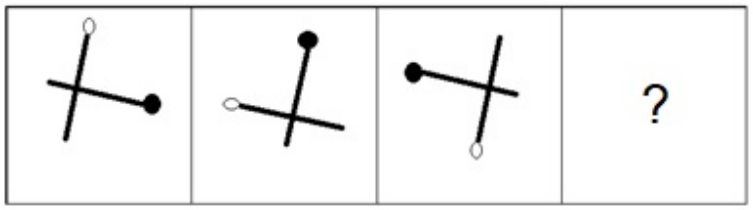

Select the figure from among the given options that can replace the question mark (?) and complete the given series.

Ans

✗ 1.
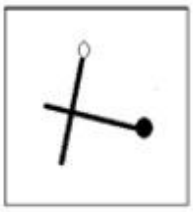

✗ 2.
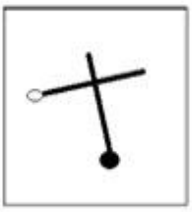

✓ 3.
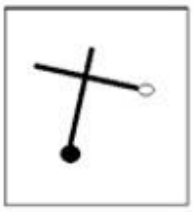

✗ 4.
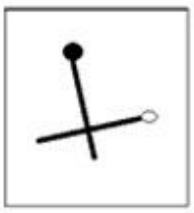

Q.20 **Read the given statements and conclusions carefully. Assuming that the information given in the statements is true, even if it appears to be at variance with commonly known facts, decide which of the given conclusions logically follow(s) from the statements.**
Statements:
All schools are colleges. No college is a university.
Conclusions:
(I): No school is a university.
(II): All colleges are schools.

Ans
✓ 1. Only conclusion I follows.
✗ 2. Neither conclusion I nor II follows.
✗ 3. Both conclusions I and II follow.
✗ 4. Only conclusion II follows.

Section : **General Awareness**

Q.1 **At the time of its adoption, the Constitution contained 395 Articles and _____ Schedules.**

Ans
✗ 1. 11
✗ 2. 9
✗ 3. 7
✓ 4. 8

Adda247 GET IT ON Google Play

Q.2 Vani Jairam, who won Padma Bhushan 2023, belongs to which state?

Ans
- ✗ 1. Gujarat
- ✗ 2. Maharashtra
- ✓ 3. Tamil Nadu
- ✗ 4. Madhya Pradesh

Q.3 Who among the following is the author of the book, 'A History of British India'?

Ans
- ✗ 1. Grenville Austin
- ✗ 2. Renley
- ✗ 3. Bentham
- ✓ 4. James Mill

Q.4 At the _____, Neeraj Chopra became the first Indian to win a gold medal in javelin throw.

Ans
- ✗ 1. Asian Games, 2022
- ✗ 2. Asian Games, 2010
- ✓ 3. Asian Games, 2018
- ✗ 4. Asian Games, 2014

Q.5 How many Pillar Edicts or Major Pillar Edicts (PEs) of Ashoka are found?

Ans
- ✗ 1. Two
- ✓ 2. Seven
- ✗ 3. Nine
- ✗ 4. Fourteen

Q.6 Lokrang, a five-day festival organised by the Madhya Pradesh Adivasi Lok Kala Academy, begins on _____ every year.

Ans
- ✗ 1. 24th July
- ✗ 2. 26th September
- ✓ 3. 26th January
- ✗ 4. 22nd March

Q.7 Bharatanatyam dancer _____ received the Natya Kala Sarathy award from Sri Parthasarathy Swami Sabha in 2023 at Chennai.

Ans
- ✗ 1. Sreedevi Unni
- ✗ 2. Hema Rajagopalan
- ✓ 3. Srekala Bharath
- ✗ 4. Vidhya Subramanian

Q.8 Which of the following types of volcanic eruptions of Earth's volcanoes are most explosive?

Ans
- ✓ 1. Caldera
- ✗ 2. Flood basalt provinces
- ✗ 3. Dykes
- ✗ 4. Lapolith

Q.9 Oak and chestnut trees are found in which type of forest in India?

Ans
- ✗ 1. Thorn forests
- ✗ 2. Tropical deciduous forests
- ✓ 3. Montane forests
- ✗ 4. Mangrove forests

Adda247

Adda247 GET IT ON Google Play

Q.10 In which of the following sessions of Congress did the Party issue a call to celebrate 26th January as 'Purna Swaraj Day'?

Ans
✔ 1. Lahore 1929
✘ 2. Delhi 1923
✘ 3. Madras 1927
✘ 4. Karachi 1931

Q.11 Which book has been authored by Shovana Narayan and Geetika Kalha?

Ans
✘ 1. Cultural Rhythms in Emotions
✘ 2. Dance Gestures: Mirror of Expressions
✘ 3. Dancing in the Family
✔ 4. Indian Mythology through Classical Dance

Q.12 The rock-cut caves in Karnataka, mainly at Badami and Aihole, were built under the patronage of the _____.

Ans
✘ 1. Cholas
✔ 2. Chalukyas
✘ 3. Guptas
✘ 4. Mauryas

Q.13 According to Article 280 of the Indian Constitution, the Finance Commission needs to be appointed for every _____.

Ans
✘ 1. one year
✘ 2. three years
✔ 3. five years
✘ 4. two years

Q.14 A factory set up in my area is causing huge deforestation. Which of the following can we expect to see in the near future?

A) Lowering of ground water
B) Lower temperatures
C) Frequent rain
D) Arrival of new animals

Ans
✘ 1. C
✔ 2. A
✘ 3. B
✘ 4. D

Q.15 Which of the following statements about the Ozone layer are true?

Statement A: It is found in the stratosphere.
Statement B: Chlorofluorocarbons (CFCs) are responsible for ozone hole.
Statement C: Ozone layer is found around 15–30 km above the earth's surface.
Statement D: Ozone layer is expected not to recover anymore now.

Ans
✘ 1. Only statements A and D
✘ 2. Only statement B, C and D
✘ 3. Only statements A and B
✔ 4. Only statements A, B and C

Q.16 In which year was the first Socio Economic and Caste Census (SECC) conducted in India?

Ans
✘ 1. 2001
✘ 2. 1901
✔ 3. 2011
✘ 4. 1911

Adda247

Adda247 GET IT ON Google Play

Q.17 A four-carbon chain with a triple bond is called _____.

Ans
- ✗ 1. butanol
- ✗ 2. butene
- ✓ 3. butyne
- ✗ 4. butanal

Q.18 What is the term 'ace' commonly associated within sports?

Ans
- ✗ 1. A high jump technique in athletics
- ✗ 2. Scoring a goal in soccer
- ✓ 3. A fast serve in tennis
- ✗ 4. A perfect shot in golf

Q.19 The Kakrapar Atomic Power Plant is located in which state?

Ans
- ✗ 1. Rajasthan
- ✓ 2. Gujarat
- ✗ 3. Maharashtra
- ✗ 4. Tamil Nadu

Q.20 In May 2023, who was sworn in as Central Vigilance Commissioner?

Ans
- ✗ 1. Samuel Joseph
- ✗ 2. Dayal Yadav
- ✗ 3. Ram Manohar Singh
- ✓ 4. Praveen Kumar Srivastava

Q.21 Which Article of the Constitution of India directs the State to provide public assistance to its citizens in case of unemployment, old age, sickness and disablement, within the limits of its economic capacity and development?

Ans
- ✗ 1. Article 12
- ✓ 2. Article 41
- ✗ 3. Article 20
- ✗ 4. Article 32

Q.22 The last Mughal emperor of India was:

Ans
- ✓ 1. Bahadur Shah II
- ✗ 2. Shah Jahan
- ✗ 3. Akbar II
- ✗ 4. Aurangzeb

Q.23 In 2023, Government of India has announced to set up a/an _____ DigiLocker for use by MSMEs, large businesses and charitable trusts to store and share documents online securely.

Ans
- ✗ 1. Bond
- ✗ 2. Company
- ✗ 3. Macro
- ✓ 4. Entity

Q.24 A famous organisation Self-Employed Women's Association (SEWA) is related with which of the following states?

Ans
- ✓ 1. Gujarat
- ✗ 2. Uttar Pradesh
- ✗ 3. Haryana
- ✗ 4. Madhya Pradesh

Adda247

Adda247 GET IT ON Google Play

Q.25 **Padma Subrahmanyam is associated with which dance form?**

Ans
✔ 1. Bharatanatyam
✘ 2. Chhau
✘ 3. Kathak
✘ 4. Manipuri

Section : **English Language and Comprehension**

Q.1 **Select the most appropriate meaning of the underlined word.**
The Prime Minister will <u>address</u> the nation tomorrow.

Ans
✘ 1. To greet people
✘ 2. A landmark
✘ 3. A postal code for sending letters
✔ 4. To deliver a speech

Q.2 **Select the most appropriate idiom that can substitute the highlighted text in the given sentence.**

The minister was in partnership with the queen in poisoning the King.

Ans
✔ 1. in cahoots
✘ 2. in the blues
✘ 3. at one's beck and call
✘ 4. run amok

Q.3 **Select the INCORRECTLY spelt word from the given sentence.**

The teacher's encouragment motivated the students to excel in their studies.

Ans
✔ 1. Encouragment
✘ 2. Teacher's
✘ 3. Motivated
✘ 4. Excel

Q.4 **Select the grammatically correct sentence from the given options.**

Ans
✘ 1. She was not allow to enter the hotel as her clothes were dirty.
✘ 2. She was not allowed to enter the hotel as her clothes were dirtier.
✘ 3. She was not allowed to enter the hotel as her clothes was dirtier.
✔ 4. She was not allowed to enter the hotel as her clothes were dirty.

Q.5 **In the following sentence the underlined part contains as error. Alternatives to the underlined part are given as options. Select the correct alternative.**
Their chance of winning is <u>slimmest</u>.

Ans
✘ 1. slimmer
✔ 2. slim
✘ 3. slimly
✘ 4. most slim

Q.6 **Select the grammatically correct sentence.**

Ans
✘ 1. A secondary section of the school is located at an end of the street.
✔ 2. The secondary section of the school is located at the end of the street.
✘ 3. The secondary section of a school is located at the end of a street.
✘ 4. The secondary section of a school is located at an end of the street.

Adda247

Adda247 GET IT ON Google Play

Q.7 Select the most appropriate meaning of the idiom from the options given below.
To accept the gauntlet

Ans
- ✗ 1. To accept failure
- ✓ 2. To accept a challenge
- ✗ 3. To suffer financial loss
- ✗ 4. To suffer a great insult

Q.8 Select the most appropriate option to fill in the blank.
You need to rest the _____ before baking the bread.

Ans
- ✗ 1. paste
- ✗ 2. lard
- ✗ 3. doe
- ✓ 4. dough

Q.9 Select the most appropriate option to fill in the blanks.
The teacher asked the students to remain ____, but the noise continued to ____. She finally had to raise her voice to gain control.

Ans
- ✗ 1. calm; escalate
- ✓ 2. quit; rise
- ✗ 3. silent; ascend
- ✗ 4. still; elevate

Q.10 Choose the correctly spelt word to fill in the blank meaningfully.
The citizens of Iraq wanted _____ after years of war.

Ans
- ✗ 1. piece
- ✗ 2. pease
- ✗ 3. peice
- ✓ 4. peace

Q.11 In the following sentence the underlined part contains as error. Alternatives to the underlined part are given as options. Select the correct alternative.
Pankaj is a <u>better</u> cook.

Ans
- ✗ 1. goodest
- ✗ 2. best
- ✓ 3. good
- ✗ 4. more good

Q.12 The following sentence has been split into four segments. Identify the segment that contains a grammatical error.

I still / do not understand / why he did not / reply my email.

Ans
- ✗ 1. I still
- ✗ 2. why he did not
- ✓ 3. reply my email
- ✗ 4. do not understand

Q.13 Select the correct spelling of the underlined word in the given sentence.

Is he ready to risk his <u>acredation</u> for the greater good?

Ans
- ✗ 1. accraditation
- ✗ 2. accredation
- ✗ 3. acreditation
- ✓ 4. accreditation

Adda247

Adda247 GET IT ON Google Play

Q.14 **Select the most appropriate option to substitute the underlined segment in the given sentence.**

Shirin <u>came off with a brilliant idea</u> to solve the problem.

Ans
- ✗ 1. came off on a brilliant idea
- ✗ 2. came up in a brilliant idea
- ✓ 3. came up with a brilliant idea
- ✗ 4. came off to a brilliant idea

Q.15 **Select the most appropriate synonym of the given word.**

Hire

Ans
- ✗ 1. Endure
- ✓ 2. Engage
- ✗ 3. Enhance
- ✗ 4. Engross

Q.16 **Select the most appropriate ANTONYM of the given word.**

Inferior

Ans
- ✓ 1. Superior
- ✗ 2. Substandard
- ✗ 3. Beautiful
- ✗ 4. Mediocre

Q.17 **Read the following sentence and select its future tense form from the options given below:**
Rachel and Rahul joined forces on a project and successfully completed it within a month.

Ans
- ✓ 1. Rachel and Rahul will join forces on a project and successfully complete it within a month.
- ✗ 2. Rachel and Rahul have joined forces on a project and successfully completed it within a month.
- ✗ 3. Rachel and Rahul are joining forces on a project and successfully completing it within a month.
- ✗ 4. Rachel and Rahul should join forces on a project and successfully complete it within a month.

Q.18 **In the following passage, some words have been deleted. Read the passage carefully and select the most appropriate option to fill in the blanks.**
Martin Luther King Jr. started a crusade for discrimination _____ African Americans. He relied on peaceful demonstrations and demonstrators. His most famous march was a powerful rally of about 250,000 people in Washington in 1963, where he _____ one of the most famous speeches in history.

Ans
- ✓ 1. against; delivered
- ✗ 2. opposed; dropped
- ✗ 3. versus; brought
- ✗ 4. counter; dispatched

Q.19 **Select the most appropriate option to fill in the blank.**

The professor's _____ lecture was filled with complex concepts.

Ans
- ✗ 1. lucyd
- ✓ 2. lucid
- ✗ 3. lucide
- ✗ 4. lucied

Adda247 GET IT ON Google Play

Q.20 **Select the most appropriate option to fill in the blank.**

The team captain inquired of his teammates _____ they preferred to choose batting as their initial option.

Ans
✗ 1. whither
✗ 2. weather
✗ 3. wither
✓ 4. whether

Comprehension:

In the following passage, some words have been deleted. Read the passage carefully and select the most appropriate option to fill in each blank.

Employers, nowadays, are (1)_____ on team-building as it proves to be useful in being more productive. So, they create occasions for the employees to spend time together. Some employees are sick (2) _____ office festival parties with mandatory dress codes and fun competitions. Some others (3)____ of having to forcibly bond with colleagues during after-work happy hours when they would rather be at home. A French court (4)____ recently that one very much has the right to be boring at the workplace. Seven years after Mr. T was fired from his company for not participating in fun activities, which included going out for drinks after work once a week, the court said that Mr. T was merely exercising his 'freedom of expression'. It added that the company's culture of fun (5)_____ Mr. T 's fundamental right to 'dignity and respect of private life'. However, employers and HR personnel insist that team-bonding initiatives are crucial to the workplace and the employees too feel the same if they want promotions.

SubQuestion No : 21

Q.21 **Select the most appropriate option to fill in blank number 1.**

Ans
✓ 1. focusing
✗ 2. focus
✗ 3. has focused
✗ 4. focuses

Comprehension:

In the following passage, some words have been deleted. Read the passage carefully and select the most appropriate option to fill in each blank.

Employers, nowadays, are (1)_____ on team-building as it proves to be useful in being more productive. So, they create occasions for the employees to spend time together. Some employees are sick (2) _____ office festival parties with mandatory dress codes and fun competitions. Some others (3)____ of having to forcibly bond with colleagues during after-work happy hours when they would rather be at home. A French court (4)____ recently that one very much has the right to be boring at the workplace. Seven years after Mr. T was fired from his company for not participating in fun activities, which included going out for drinks after work once a week, the court said that Mr. T was merely exercising his 'freedom of expression'. It added that the company's culture of fun (5)_____ Mr. T 's fundamental right to 'dignity and respect of private life'. However, employers and HR personnel insist that team-bonding initiatives are crucial to the workplace and the employees too feel the same if they want promotions.

SubQuestion No : 22

Q.22 **Select the most appropriate option to fill in blank number 2.**

Ans
✗ 1. with
✗ 2. for
✗ 3. from
✓ 4. of

Adda247 GET IT ON Google Play

Comprehension:

In the following passage, some words have been deleted. Read the passage carefully and select the most appropriate option to fill in each blank.

Employers, nowadays, are (1)_____ on team-building as it proves to be useful in being more productive. So, they create occasions for the employees to spend time together. Some employees are sick (2) _____ office festival parties with mandatory dress codes and fun competitions. Some others (3)____ of having to forcibly bond with colleagues during after-work happy hours when they would rather be at home. A French court (4)____ recently that one very much has the right to be boring at the workplace. Seven years after Mr. T was fired from his company for not participating in fun activities, which included going out for drinks after work once a week, the court said that Mr. T was merely exercising his 'freedom of expression'. It added that the company's culture of fun (5)_____ Mr. T 's fundamental right to 'dignity and respect of private life'. However, employers and HR personnel insist that team-bonding initiatives are crucial to the workplace and the employees too feel the same if they want promotions.

SubQuestion No : 23

Q.23 Select the most appropriate option to fill in blank number 3.

Ans

✔ 1. are tired

✘ 2. has tired

✘ 3. have tired

✘ 4. tired

Comprehension:

In the following passage, some words have been deleted. Read the passage carefully and select the most appropriate option to fill in each blank.

Employers, nowadays, are (1)_____ on team-building as it proves to be useful in being more productive. So, they create occasions for the employees to spend time together. Some employees are sick (2) _____ office festival parties with mandatory dress codes and fun competitions. Some others (3)____ of having to forcibly bond with colleagues during after-work happy hours when they would rather be at home. A French court (4)____ recently that one very much has the right to be boring at the workplace. Seven years after Mr. T was fired from his company for not participating in fun activities, which included going out for drinks after work once a week, the court said that Mr. T was merely exercising his 'freedom of expression'. It added that the company's culture of fun (5)_____ Mr. T 's fundamental right to 'dignity and respect of private life'. However, employers and HR personnel insist that team-bonding initiatives are crucial to the workplace and the employees too feel the same if they want promotions.

SubQuestion No : 24

Q.24 Select the most appropriate option to fill in blank number 4.

Ans

✔ 1. has ruled

✘ 2. was ruled

✘ 3. is ruled

✘ 4. have ruled

Comprehension:

In the following passage, some words have been deleted. Read the passage carefully and select the most appropriate option to fill in each blank.

Employers, nowadays, are (1)_____ on team-building as it proves to be useful in being more productive. So, they create occasions for the employees to spend time together. Some employees are sick (2) _____ office festival parties with mandatory dress codes and fun competitions. Some others (3)____ of having to forcibly bond with colleagues during after-work happy hours when they would rather be at home. A French court (4)____ recently that one very much has the right to be boring at the workplace. Seven years after Mr. T was fired from his company for not participating in fun activities, which included going out for drinks after work once a week, the court said that Mr. T was merely exercising his 'freedom of expression'. It added that the company's culture of fun (5)_____ Mr. T 's fundamental right to 'dignity and respect of private life'. However, employers and HR personnel insist that team-bonding initiatives are crucial to the workplace and the employees too feel the same if they want promotions.

SubQuestion No : 25

Q.25 Select the most appropriate option to fill in blank number 5.

Ans

✘ 1. is violated

✔ 2. violated

✘ 3. will violate

✘ 4. violate