Combined Graduate Level Examination 2024 Tier I

Roll Number	
Candidate Name	
Venue Name	
Exam Date	10/09/2024
Exam Time	12:30 PM - 1:30 PM
Subject	Combined Graduate Level Examination Tier I

Section : **General Intelligence and Reasoning**

Q.1 Which of the following letter-clusters will replace the question mark (?) in the given series to make it logically complete?
ICT, FES, CGR, ZIQ, ?

Ans
✗ 1. WJP
✗ 2. XKP
✓ 3. WKP
✗ 4. XLO

Question ID : **630680416609**
Option 1 ID : **6306801625201**
Option 2 ID : **6306801625202**
Option 3 ID : **6306801625200**
Option 4 ID : **6306801625199**
Status : **Answered**
Chosen Option : **3**

Q.2 Select the pair in which the numbers are related to each other in the same way as are the numbers in the given pairs.
(NOTE: Operations should be performed on the whole numbers, without breaking down the numbers into its constituent digits. E.g. 13 – Operations on 13 such as adding /deleting/multiplying etc. to 13 can be performed. Breaking down 13 into 1 and 3 and then performing mathematical operations on 1 and 3 is not allowed.)
12 : 25
11 : 23

Ans
✗ 1. 15 : 29
✗ 2. 18 : 35
✗ 3. 25 : 49
✓ 4. 21 : 43

Question ID : **630680313728**
Option 1 ID : **6306801220761**
Option 2 ID : **6306801220762**
Option 3 ID : **6306801220764**
Option 4 ID : **6306801220763**
Status : **Answered**
Chosen Option : **4**

Test Prime

ALL EXAMS, ONE SUBSCRIPTION

70,000+ Mock Tests

Personalised Report Card

Unlimited Re-Attempt

600+ Exam Covered

Previous Year Papers

500% Refund

IBPS

NABARD

INDIAN RAILWAYS

ATTEMPT FREE MOCK NOW

Adda247 GET IT ON Google Play

Q.3 **Select the option that is related to the fifth letter-cluster in the same way as the second letter-cluster is related to the first letter-cluster and the fourth letter-cluster is related to the third letter-cluster.**
DOY:PAK ::BQM:NCY :: ILU:?

Ans
✗ 1. UYG
✗ 2. TYG
✓ 3. UXG
✗ 4. TXG

Question ID : **630680416750**
Option 1 ID : **6306801625763**
Option 2 ID : **6306801625766**
Option 3 ID : **6306801625765**
Option 4 ID : **6306801625764**
Status : **Answered**
Chosen Option : **3**

Q.4 **In a certain code language, 'TIZZ' is written as 'VKBB' and 'QOPH' is written as 'SQRJ'. How will 'CKAU' be written in that language?**

Ans
✗ 1. ENCV
✗ 2. DNBV
✓ 3. EMCW
✗ 4. DMBW

Question ID : **630680172753**
Option 1 ID : **630680669412**
Option 2 ID : **630680669414**
Option 3 ID : **630680669413**
Option 4 ID : **630680669415**
Status : **Answered**
Chosen Option : **3**

Q.5 **104 is related to 13 following a certain logic. Following the same logic, 136 is related to 17. To which of the following is 232 related, following the same logic?**

(NOTE: Operations should be performed on the whole numbers, without breaking down the numbers into its constituent digits. E.g. 13 – Operations on 13 such as adding /deleting /multiplying etc. to 13 can be performed. Breaking down 13 into 1 and 3 and then performing mathematical operations on 1 and 3 is not allowed)

Ans
✗ 1. 31
✗ 2. 27
✓ 3. 29
✗ 4. 33

Question ID : **630680344661**
Option 1 ID : **6306801340954**
Option 2 ID : **6306801340953**
Option 3 ID : **6306801340955**
Option 4 ID : **6306801340956**
Status : **Answered**
Chosen Option : **3**

Q.6 **Each vowel in the word 'SIMILAR' is changed to the following letter in the English alphabetical order and each consonant is changed to the preceding letter in the English alphabetical order. How many letters are there in the English alphabetical order between the letter which is the second from the left end and the third from the left end in the group of letters thus formed?**

Ans

✗ 1. Two

✓ 2. One

✗ 3. Four

✗ 4. Three

Question ID : **630680313411**
Option 1 ID : **6306801219512**
Option 2 ID : **6306801219511**
Option 3 ID : **6306801219509**
Option 4 ID : **6306801219510**
Status : **Answered**
Chosen Option : **2**

Q.7 **Three of the following number-pairs are alike in some manner and hence form a group. Which number-pair does not belong to that group?**
(NOTE: Operations should be performed on the whole numbers, without breaking down the numbers into its constituent digits. E.g. 13 – Operations on 13 such as adding/subtracting/multiplying etc. to 13 can be performed. Breaking down 13 into 1 and 3 and then performing mathematical operations on 1 and 3 is not allowed.)

Ans

✓ 1. 15 – 240

✗ 2. 18 – 306

✗ 3. 22 – 462

✗ 4. 21 – 420

Question ID : **630680349005**
Option 1 ID : **6306801358311**
Option 2 ID : **6306801358309**
Option 3 ID : **6306801358312**
Option 4 ID : **6306801358310**
Status : **Answered**
Chosen Option : **1**

Q.8

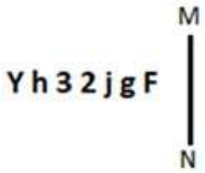

Select the correct mirror image of the given figure when the mirror is placed at MN.

Ans

✗ 1. 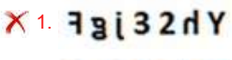

✗ 2. 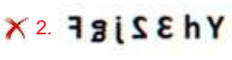

✓ 3. 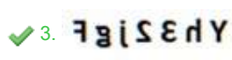

✗ 4. 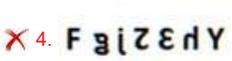

Question ID : **630680325838**
Option 1 ID : **6306801267547**
Option 2 ID : **6306801267546**
Option 3 ID : **6306801267548**
Option 4 ID : **6306801267545**
Status : **Answered**
Chosen Option : **3**

Q.9 Select the option that represents the letters that when placed from left to right in the blanks below will complete the given letter series.
D F _ I J O D _ H I J O _ F H I J O D F _ I J O D _

Ans
1. FHDHF
2. HFHDF
3. HFDHF
4. HFFDH

Question ID : **630680416266**
Option 1 ID : **6306801623830**
Option 2 ID : **6306801623828**
Option 3 ID : **6306801623829**
Option 4 ID : **6306801623827**
Status : **Answered**
Chosen Option : **3**

Q.10 Which two numbers (not digits) should be interchanged to make the given equation correct?
116 - 92 ÷ 4 + 25 × 2 - 20 = 150

Ans
1. 2 and 4
2. 25 and 20
3. 116 and 92
4. 20 and 92

Question ID : **630680319374**
Option 1 ID : **6306801242401**
Option 2 ID : **6306801242402**
Option 3 ID : **6306801242404**
Option 4 ID : **6306801242403**
Status : **Answered**
Chosen Option : **1**

Adda247 GET IT ON Google Play

Q.11

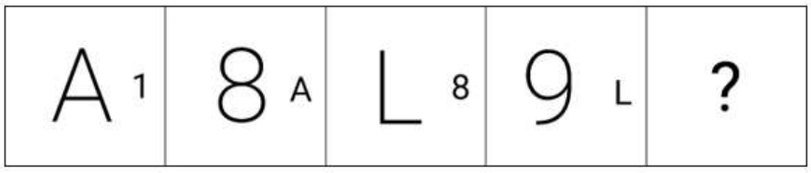

Identify the figure given in the options which when put in place of ? will logically complete the series.

Ans

✗ 1.

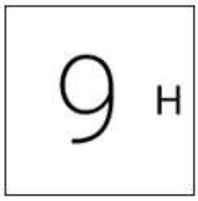

✗ 2.

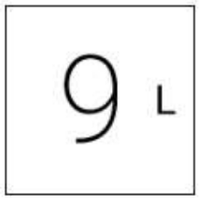

✓ 3.

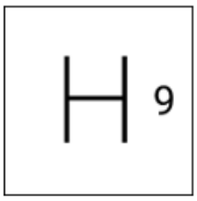

✗ 4.

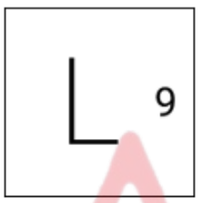

Adda247

Question ID : **630680524400**
Option 1 ID : **6306802049700**
Option 2 ID : **6306802049702**
Option 3 ID : **6306802049699**
Option 4 ID : **6306802049701**
Status : **Not Answered**
Chosen Option : **--**

Q.12 Select the set in which the numbers are related in the same way as are the numbers of the following sets.
(NOTE: Operations should be performed on the whole numbers, without breaking down the numbers into its constituent digits. E.g. 13 – Operations on 13 such as adding /deleting /multiplying etc. to 13 can be performed. Breaking down 13 into 1 and 3 and then performing mathematical operations on 1 and 3 is not allowed.)
(25, 300, 6)
(19, 342, 9)

Ans
1. (24, 600, 5)
2. (14, 364, 7)
3. (17, 476, 7)
4. (18, 288, 8)

Question ID : **630680336441**
Option 1 ID : **6306801308487**
Option 2 ID : **6306801308486**
Option 3 ID : **6306801308488**
Option 4 ID : **6306801308485**
Status : **Answered**
Chosen Option : **4**

Q.13 Select the option that is related to the fifth letter-cluster in the same way as the second letter-cluster is related to the first letter-cluster and the fourth letter-cluster is related to the third letter-cluster.
BACK : CCBI : : TEST : UGRR : : WORK : ?

Ans
1. YQQJ
2. XQQI
3. XQSI
4. YQPI

Question ID : **630680416282**
Option 1 ID : **6306801623891**
Option 2 ID : **6306801623892**
Option 3 ID : **6306801623893**
Option 4 ID : **6306801623894**
Status : **Answered**
Chosen Option : **2**

Q.14

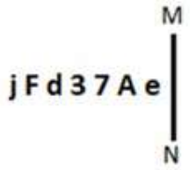

Select the correct mirror image of the given figure when the mirror is placed at MN.

Ans
1. 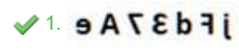
2. 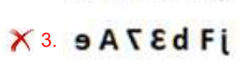
3. 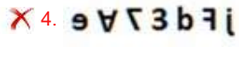
4.

Question ID : **630680325835**
Option 1 ID : **6306801267534**
Option 2 ID : **6306801267536**
Option 3 ID : **6306801267535**
Option 4 ID : **6306801267533**
Status : **Answered**
Chosen Option : **1**

Adda247 GET IT ON Google Play

Q.15 **Select the number from among the given options that can replace the question mark (?) in the following series.**
543, 518, 495, 474, 455, ?

Ans
✗ 1. 444
✓ 2. 438
✗ 3. 440
✗ 4. 442

Question ID : **630680411896**
Option 1 ID : **6306801606422**
Option 2 ID : **6306801606419**
Option 3 ID : **6306801606420**
Option 4 ID : **6306801606421**
Status : **Answered**
Chosen Option : **2**

Q.16 **In a certain code language, 'COWS' is coded as '7935' and 'OILY' is coded as '2568'. What is the code for 'O' in that language?**

Ans
✗ 1. 8
✗ 2. 9
✓ 3. 5
✗ 4. 2

Question ID : **630680360216**
Option 1 ID : **6306801402783**
Option 2 ID : **6306801402781**
Option 3 ID : **6306801402784**
Option 4 ID : **6306801402782**
Status : **Answered**
Chosen Option : **3**

Q.17 **Read the given statements and conclusions carefully. Assuming that the information given in the statements is true, even if it appears to be at variance with commonly known facts, decide which of the given conclusions logically follow(s) from the statements.**
Statements:
Some bags are purses.
All purses are wallets.
All wallets are sacks.
Conclusions:
(I) All purses are sacks.
(II) Some wallets are bags.

Ans
✗ 1. Only conclusion (I) is follow
✗ 2. Neither conclusion (I) nor (II) is follow
✓ 3. Both conclusions (I) and (II) are follow
✗ 4. Only conclusion (II) is follow

Question ID : **630680397740**
Option 1 ID : **6306801550974**
Option 2 ID : **6306801550976**
Option 3 ID : **6306801550977**
Option 4 ID : **6306801550975**
Status : **Answered**
Chosen Option : **3**

Adda247 GET IT ON Google Play

Q.18

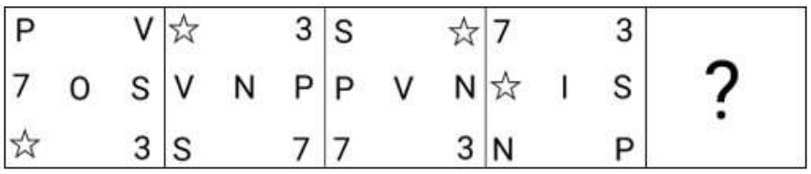

Which figure should replace the question mark (?) if the following series were to be continued?

Ans

✗ 1.

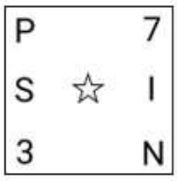

✓ 2.

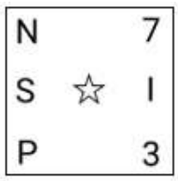

✗ 3.

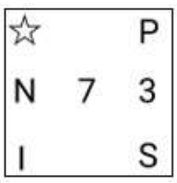

✗ 4.

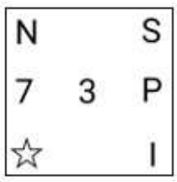

Question ID : **630680214464**
Option 1 ID : **630680831889**
Option 2 ID : **630680831888**
Option 3 ID : **630680831887**
Option 4 ID : **630680831890**
Status : **Not Answered**
Chosen Option : **--**

Q.19

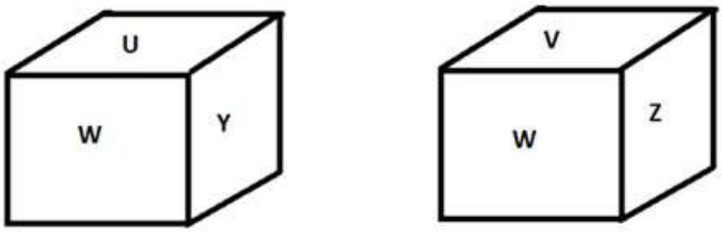

Six letters U, V, W, X, Y and Z are written on different faces of a dice. Two positions of this dice are shown in the figure below. Find the letter on the face opposite to Z.

Ans
1. W
2. Y
3. U
4. X

Question ID : **630680189138**
Option 1 ID : **630680733362**
Option 2 ID : **630680733361**
Option 3 ID : **630680733363**
Option 4 ID : **630680733364**
Status : **Answered**
Chosen Option : **2**

Q.20 Which two numbers (not digits) should be interchanged to make the given equation correct?
72 – 6 + (18 ÷ 4) + 17 – (22 × 2) = 44

Ans
1. 22 and 18
2. 6 and 4
3. 6 and 22
4. 2 and 4

Question ID : **630680411681**
Option 1 ID : **6306801605561**
Option 2 ID : **6306801605559**
Option 3 ID : **6306801605562**
Option 4 ID : **6306801605560**
Status : **Answered**
Chosen Option : **2**

Q.21 In a certain code language,
A + B means 'A is the brother of B'.
A − B means 'A is the father of B'.
A × B means 'A is the mother of B'.
A ÷ B means 'A is the wife of B'.
Based on the above, how is P related to T if 'P × Q + R ÷ S − T'?

Ans
1. Mother's mother
2. Mother
3. Sister
4. Wife

Question ID : **630680313754**
Option 1 ID : **6306801220857**
Option 2 ID : **6306801220858**
Option 3 ID : **6306801220859**
Option 4 ID : **6306801220860**
Status : **Answered**
Chosen Option : **1**

Q.22

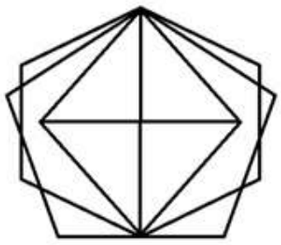

How many triangles are there in the given figure?

Ans
1. 17
2. 16
3. 14
4. 15

Question ID : **630680189145**
Option 1 ID : **630680733391**
Option 2 ID : **630680733389**
Option 3 ID : **630680733392**
Option 4 ID : **630680733390**
Status : **Not Answered**
Chosen Option : **--**

Q.23 Three of the following four are alike in a certain way and thus form a group. Which is the one that does NOT belong to that group? The odd one out is not based on the number of consonants/vowels or their position in the letter cluster

Ans
1. DHK
2. BFJ
3. EIM
4. IMQ

Question ID : **63068075414**
Option 1 ID : **630680291810**
Option 2 ID : **630680291807**
Option 3 ID : **630680291808**
Option 4 ID : **630680291809**
Status : **Answered**
Chosen Option : **1**

Q.24 Three statements are given, followed by three conclusions numbered I, II and III. Assuming the statements to be true, even if they seem to be at variance with commonly known facts, decide which of the conclusions logically follow(s) from the statements.

Statements:
No bench is chair.
All sofas are benches.
All tables are sofas.

Conclusions:
I. No table is a chair.
II. Some sofas are chairs.
III. All tables are benches.

Ans
1. Only conclusion II follows
2. Only conclusions I and II follow
3. Only conclusions I and III follow
4. Only conclusion I follows

Question ID : **630680416382**
Option 1 ID : **6306801624292**
Option 2 ID : **6306801624293**
Option 3 ID : **6306801624294**
Option 4 ID : **6306801624291**
Status : **Answered**
Chosen Option : **3**

Q.25

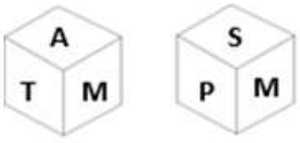

Six letters A, T, M, P, S and R are written on different faces of a dice. Two positions of this dice are shown in the figure below. Find the letter on the face opposite to the one having R.

Ans
1. M
2. T
3. A
4. S

Question ID : **630680382715**
Option 1 ID : **6306801491775**
Option 2 ID : **6306801491777**
Option 3 ID : **6306801491776**
Option 4 ID : **6306801491778**
Status : **Answered**
Chosen Option : **1**

Section : **General Awareness**

Q.1 Which of the following has the highest salinity?

Ans
1. Great salt lake
2. Dead sea
3. Red sea
4. Lake Van

Question ID : **63068098925**
Option 1 ID : **630680384406**
Option 2 ID : **630680384405**
Option 3 ID : **630680384404**
Option 4 ID : **630680384407**
Status : **Answered**
Chosen Option : **1**

Q.2 Which of the following social reformers of 19th century India was the author of 'Stree Purush Tulana'?

Ans
1. Pandita Ramabai
2. Tarabai Shinde
3. Usha Mehta
4. Swarnakumari Devi

Question ID : **630680412368**
Option 1 ID : **6306801608298**
Option 2 ID : **6306801608297**
Option 3 ID : **6306801608296**
Option 4 ID : **6306801608295**
Status : **Answered**
Chosen Option : **4**

Q.3 Harela is a festival of greenery, peace, prosperity, and environmental conservation, primarily celebrated in which of the following states?

Ans
1. Madhya Pradesh
2. Assam
3. Uttarakhand
4. Haryana

Question ID : **630680305970**
Option 1 ID : **6306801190235**
Option 2 ID : **6306801190233**
Option 3 ID : **6306801190234**
Option 4 ID : **6306801190236**
Status : **Answered**
Chosen Option : **1**

Q.4 Which state initiated the implementation of the Mid-day Meal scheme in elementary schools?

Ans
1. Uttar Pradesh
2. Tamil Nadu
3. Madhya Pradesh
4. Karnataka

Question ID : **6306801048060**
Option 1 ID : **6306804114287**
Option 2 ID : **6306804114289**
Option 3 ID : **6306804114288**
Option 4 ID : **6306804114286**
Status : **Not Answered**
Chosen Option : **--**

Q.5 In which of the following games is one player known as the Wicketkeeper?

Ans
✔ 1. Cricket
✘ 2. Basketball
✘ 3. Hockey
✘ 4. Football

Question ID : **630680510768**
Option 1 ID : **6306801996204**
Option 2 ID : **6306801996205**
Option 3 ID : **6306801996203**
Option 4 ID : **6306801996202**
Status : **Answered**
Chosen Option : **1**

Q.6 'Au' is the symbol for which of the following elements?

Ans
✔ 1. Gold
✘ 2. Aluminium
✘ 3. Argon
✘ 4. Silver

Question ID : **63068091171**
Option 1 ID : **630680353440**
Option 2 ID : **630680353438**
Option 3 ID : **630680353439**
Option 4 ID : **630680353441**
Status : **Answered**
Chosen Option : **1**

Q.7 Who among the following freedom fighters of India is the author of the book, 'The Indian Struggle'?

Ans
✘ 1. Vallabhbhai Patel
✘ 2. Motilal Nehru
✘ 3. Mahatma Gandhi
✔ 4. Subhas Chandra Bose

Question ID : **630680511501**
Option 1 ID : **6306801999128**
Option 2 ID : **6306801999129**
Option 3 ID : **6306801999126**
Option 4 ID : **6306801999127**
Status : **Answered**
Chosen Option : **3**

Q.8 Which Article of the Constitution of India grants power to the President to appoint Judges of the Supreme Court?

Ans
✔ 1. Article 124(2)
✘ 2. Article 123(1)
✘ 3. Article 128(4)
✘ 4. Article 127(3)

Question ID : **630680303640**
Option 1 ID : **6306801181130**
Option 2 ID : **6306801181129**
Option 3 ID : **6306801181132**
Option 4 ID : **6306801181131**
Status : **Answered**
Chosen Option : **1**

Q.9 Mohiniyattam is associated with which of the following traditional dance styles?

Ans
✔ 1. Lasya style
✘ 2. Samapadam
✘ 3. Tribhanga
✘ 4. Chowk

Question ID : **630680402016**
Option 1 ID : **6306801567778**
Option 2 ID : **6306801567781**
Option 3 ID : **6306801567780**
Option 4 ID : **6306801567779**
Status : **Answered**
Chosen Option : **3**

Q.10 As of March 2023, how many High Courts are there in India?

Ans
✘ 1. 20
✘ 2. 35
✔ 3. 25
✘ 4. 30

Question ID : **630680413057**
Option 1 ID : **6306801611052**
Option 2 ID : **6306801611051**
Option 3 ID : **6306801611054**
Option 4 ID : **6306801611053**
Status : **Not Answered**
Chosen Option : **--**

Q.11 In which year was the International Olympic Committee formed?

Ans
✘ 1. 1898
✘ 2. 1892
✘ 3. 1896
✔ 4. 1894

Question ID : **630680309502**
Option 1 ID : **6306801204164**
Option 2 ID : **6306801204161**
Option 3 ID : **6306801204163**
Option 4 ID : **6306801204162**
Status : **Answered**
Chosen Option : **3**

Q.12 Ustad Vilayat Ali Khan is a maestro in _____.

Ans
✘ 1. Tabla
✘ 2. Flute
✔ 3. Sitar
✘ 4. Mridangam

Question ID : **630680216238**
Option 1 ID : **630680838927**
Option 2 ID : **630680838928**
Option 3 ID : **630680838930**
Option 4 ID : **630680838929**
Status : **Not Answered**
Chosen Option : **--**

Adda247 GET IT ON Google Play

Q.13 Which physical feature of India prevents the cold winds from central Asia from entering the Indian subcontinents?

Ans
✔ 1. Himalayas
✘ 2. Indian plains
✘ 3. Coastal area
✘ 4. Indian desert

Question ID : **630680328139**
Option 1 ID : **6306801276525**
Option 2 ID : **6306801276528**
Option 3 ID : **6306801276527**
Option 4 ID : **6306801276526**
Status : **Answered**
Chosen Option : **1**

Q.14 Which of the following is the transboundary river between India and Pakistan?

Ans
✘ 1. Beas
✘ 2. Indus
✔ 3. Ravi
✘ 4. Jhelum

Question ID : **630680134800**
Option 1 ID : **630680522020**
Option 2 ID : **630680522019**
Option 3 ID : **630680522021**
Option 4 ID : **630680522018**
Status : **Answered**
Chosen Option : **4**

Q.15 To which group do the alkaline earth metals such as radium, barium and strontium belong?

Ans
✘ 1. Group 3A
✘ 2. Group 1A
✔ 3. Group 2A
✘ 4. Group 5A

Question ID : **63068076944**
Option 1 ID : **630680297875**
Option 2 ID : **630680297874**
Option 3 ID : **630680297873**
Option 4 ID : **630680297876**
Status : **Answered**
Chosen Option : **3**

Q.16 According to the Agricultural and Processed food products Export Development Authority (APEDA) 2020-2021, which state of India has the first rank in grapes production?

Ans
1. Bihar
2. Uttar Pradesh
3. Karnataka
4. Maharashtra

Question ID : **630680327611**
Option 1 ID : **6306801274443**
Option 2 ID : **6306801274442**
Option 3 ID : **6306801274444**
Option 4 ID : **6306801274441**
Status : **Not Answered**
Chosen Option : **--**

Q.17 Which of the following Articles of the Indian Constitution mentions about the organisation of 'Village Panchayats'?

Ans
1. Article 38
2. Article 31
3. Article 40
4. Article 36

Question ID : **630680408255**
Option 1 ID : **6306801591915**
Option 2 ID : **6306801591917**
Option 3 ID : **6306801591918**
Option 4 ID : **6306801591916**
Status : **Answered**
Chosen Option : **1**

Q.18 Which of the following Articles of the Indian Constitution contains Fundamental Duties?

Ans
1. 45A
2. 32A
3. 51A
4. 62B

Question ID : **630680413117**
Option 1 ID : **6306801611292**
Option 2 ID : **6306801611294**
Option 3 ID : **6306801611293**
Option 4 ID : **6306801611291**
Status : **Answered**
Chosen Option : **3**

Q.19 How many medals did India win in International Shooting Sport Federation (ISSF) World Cup 2022, which was held in Cairo, Egypt?

Ans
1. 9
2. 7
3. 6
4. 8

Question ID : **630680310838**
Option 1 ID : **6306801209484**
Option 2 ID : **6306801209482**
Option 3 ID : **6306801209481**
Option 4 ID : **6306801209483**
Status : **Not Answered**
Chosen Option : **--**

Q.20 Which species is known as black lipped pearl oyster found in the Indo-Pacific, within tropical coral reefs?

Ans
1. Aplysia dactylomela
2. Chaetopleura apiculata
3. Dentalium neohexagonum
4. Pinctada margaritifera

Question ID : **630680407473**
Option 1 ID : **6306801588830**
Option 2 ID : **6306801588833**
Option 3 ID : **6306801588831**
Option 4 ID : **6306801588832**
Status : **Not Answered**
Chosen Option : **--**

Q.21 In the 7th Century AD, a new religion called Islam was born in _____.

Ans
1. South Africa
2. Indonesia
3. Malaysia
4. Arabia

Question ID : **630680412431**
Option 1 ID : **6306801608547**
Option 2 ID : **6306801608549**
Option 3 ID : **6306801608550**
Option 4 ID : **6306801608548**
Status : **Answered**
Chosen Option : **4**

Q.22 Sitar maestro, Pandit Ravi Shankar was awarded which of the following awards by the Government of India in 1999?

Ans
1. Padma Shri
2. Bharat Ratna
3. Padma Vibhushan
4. Padma Bhushan

Question ID : **630680415799**
Option 1 ID : **6306801621966**
Option 2 ID : **6306801621963**
Option 3 ID : **6306801621964**
Option 4 ID : **6306801621965**
Status : **Answered**
Chosen Option : **2**

Q.23 Gautamiputra Satakarni titled Rajaraja and Maharaja is related to which of the following dynasties?

Ans
✔ 1. Satavahana
✘ 2. Shaka
✘ 3. Shunga
✘ 4. Pandya

Question ID : **630680412472**
Option 1 ID : **6306801608714**
Option 2 ID : **6306801608711**
Option 3 ID : **6306801608713**
Option 4 ID : **6306801608712**
Status : **Answered**
Chosen Option : **2**

Q.24 Which of the following options is associated with the class of cold-blooded animals?

Ans
✘ 1. Pavo
✔ 2. Chameleon
✘ 3. Macropus
✘ 4. Psittacula

Question ID : **630680311581**
Option 1 ID : **6306801212419**
Option 2 ID : **6306801212420**
Option 3 ID : **6306801212417**
Option 4 ID : **6306801212418**
Status : **Not Answered**
Chosen Option : **--**

Q.25 The CSO adopted the concept of Gross Value Added in _____.

Ans
✘ 1. January 2012
✘ 2. January 2017
✘ 3. January 2013
✔ 4. January 2015

Question ID : **63068051014**
Option 1 ID : **630680196322**
Option 2 ID : **630680196325**
Option 3 ID : **630680196323**
Option 4 ID : **630680196324**
Status : **Not Answered**
Chosen Option : **--**

Section : **Quantitative Aptitude**

Q.1 Akshay purchased pens and notebooks from a shop for a total sum of ₹180. From the following data, what is the value of 'X'?

Items	Price per unit (in ₹)	Quantity
Pens	10	X
Notebooks	20	6

Ans
✔ 1. 6
✘ 2. 4
✘ 3. 5
✘ 4. 7

Question ID : **630680428087**
Option 1 ID : **6306801670394**
Option 2 ID : **6306801670392**
Option 3 ID : **6306801670393**
Option 4 ID : **6306801670395**
Status : **Answered**
Chosen Option : **1**

Q.2 The concentrations of three acids, A, B, and C, are specified as 20%, 30%, and 40%, respectively. They are blended in a ratio of 3 : 5 : a, yielding a solution with a concentration of 30%. What is the value of 'a'?

Ans
✘ 1. 4
✘ 2. 1
✔ 3. 3
✘ 4. 2

Question ID : **6306801047988**
Option 1 ID : **6306804113997**
Option 2 ID : **6306804113994**
Option 3 ID : **6306804113996**
Option 4 ID : **6306804113995**
Status : **Answered**
Chosen Option : **3**

Q.3 Find the values of x, y and z, so as to satisfy the equations given below:
$x + y + z = 12$; $x + y - z = 6$; $x - y + z = 4$

Ans
✘ 1. $x = 5, y = 4, z = -3$
✘ 2. $x = 5, y = -4, z = 3$
✘ 3. $x = 5, y = -4, z = -3$
✔ 4. $x = 5, y = 4, z = 3$

Question ID : **630680295368**
Option 1 ID : **6306801149199**
Option 2 ID : **6306801149196**
Option 3 ID : **6306801149198**
Option 4 ID : **6306801149197**
Status : **Answered**
Chosen Option : **4**

Adda247 GET IT ON Google Play

Q.4 **A policeman noticed a thief at a distance of 500 metres. The policeman started running and the thief also started running at the same time. The thief is running at a speed of 15 km/h. It took 15 minutes for the policeman to catch the thief. Find the speed of the policeman (in km/h).**

Ans
✗ 1. 10
✓ 2. 17
✗ 3. 11
✗ 4. 12

Question ID : **630680428498**
Option 1 ID : **6306801672037**
Option 2 ID : **6306801672039**
Option 3 ID : **6306801672036**
Option 4 ID : **6306801672038**
Status : **Answered**
Chosen Option : **2**

Q.5 **ΔEFG and ΔHIJ are similar. Also, ∠E = ∠H and ∠F = ∠I. If 3EF = HI and FG = 9 cm, then IJ is equal to ____.**

Ans
✓ 1. 27 cm
✗ 2. 9 cm
✗ 3. 18 cm
✗ 4. 3 cm

Question ID : **630680526523**
Option 1 ID : **6306802058161**
Option 2 ID : **6306802058159**
Option 3 ID : **6306802058160**
Option 4 ID : **6306802058158**
Status : **Answered**
Chosen Option : **1**

Q.6 Simplify $\frac{0.58 \times 0.58 \times 0.58 - 0.001}{0.58 \times 0.58 + 0.058 + 0.01}$.

Ans
✗ 1. 0.37
✗ 2. 0.28
✓ 3. 0.48
✗ 4. 0.42

Question ID : **630680413498**
Option 1 ID : **6306801612817**
Option 2 ID : **6306801612816**
Option 3 ID : **6306801612819**
Option 4 ID : **6306801612818**
Status : **Answered**
Chosen Option : **3**

Q.7 Pipe L can fill a pool in 30 hours and pipe M in 45 hours. If both the pipes are opened in an empty pool, how much time will they take to fill it?

Ans
1. 17 hours
2. 18 hours
3. 24 hours
4. 20 hours

Question ID : **630680403295**
Option 1 ID : **6306801572680**
Option 2 ID : **6306801572681**
Option 3 ID : **6306801572679**
Option 4 ID : **6306801572678**
Status : **Answered**
Chosen Option : **2**

Q.8 If A:B = 6 : 8 and B:C = 5 : 12, then A:B:C is:

Ans
1. 10:23:14
2. 11:32:44
3. 14:31:28
4. 15:20:48

Question ID : **630680915059**
Option 1 ID : **6306803585281**
Option 2 ID : **6306803585282**
Option 3 ID : **6306803585283**
Option 4 ID : **6306803585280**
Status : **Answered**
Chosen Option : **4**

Q.9 The given table shows the number of books on different subjects.

Subjects	Number of books
B1	120
B2	150
B3	150
B4	120
B5	120

What is the ratio of the number of books for subject B1 to the average number of books per subject?

Ans
1. 3 : 5
2. 2 : 5
3. 10 : 11
4. 4 : 5

Question ID : **630680428136**
Option 1 ID : **6306801670591**
Option 2 ID : **6306801670589**
Option 3 ID : **6306801670588**
Option 4 ID : **6306801670590**
Status : **Answered**
Chosen Option : **3**

Q.10 If $2\tan\theta = 3$, then $\frac{3\sin\theta - 2\cos\theta}{3\sin\theta + 2\cos\theta}$ is equal to:

Ans
1. $\frac{6}{13}$
2. $\frac{5}{13}$
3. $\frac{6}{7}$
4. $\frac{5}{7}$

Question ID : **630680518878**
Option 1 ID : **6306802027986**
Option 2 ID : **6306802027987**
Option 3 ID : **6306802027984**
Option 4 ID : **6306802027985**
Status : **Answered**
Chosen Option : **2**

Q.11 If $\cot\theta = 4/3$, then evaluate $(\sec\theta(1+\cot^2\theta)(\text{cosec}^2\theta - \cot^2\theta))/\text{cosec}^3\theta$.

Ans
1. $4/5$
2. $3/5$
3. $3/4$
4. $4/3$

Question ID : **630680403306**
Option 1 ID : **6306801572722**
Option 2 ID : **6306801572723**
Option 3 ID : **6306801572724**
Option 4 ID : **6306801572725**
Status : **Answered**
Chosen Option : **3**

Q.12 A right triangle with sides 3 cm, 4 cm and 5 cm is rotated about the sides of 3 cm to form a cone. The volume of the cone so formed is:

Ans
1. 25π cm^3
2. 28π cm^3
3. 20π cm^3
4. 16π cm^3

Question ID : **630680421519**
Option 1 ID : **6306801644541**
Option 2 ID : **6306801644542**
Option 3 ID : **6306801644540**
Option 4 ID : **6306801644539**
Status : **Answered**
Chosen Option : **3**

Q.13 If $\sqrt{x} + \frac{1}{\sqrt{x}} = 7$, then the value of $x + \frac{1}{x}$ is equal to:

Ans
✔ 1. 47
✘ 2. 51
✘ 3. 45
✘ 4. 49

Question ID : **630680413553**
Option 1 ID : **6306801613038**
Option 2 ID : **6306801613036**
Option 3 ID : **6306801613039**
Option 4 ID : **6306801613037**
Status : **Answered**
Chosen Option : **1**

Q.14 Two successive discounts of 40% and 30% are equal to a single discount of:

Ans
✘ 1. 60%
✘ 2. 70%
✘ 3. 35%
✔ 4. 58%

Question ID : **630680217285**
Option 1 ID : **630680843078**
Option 2 ID : **630680843075**
Option 3 ID : **630680843076**
Option 4 ID : **630680843077**
Status : **Answered**
Chosen Option : **4**

Q.15 Ravi's salary was increased by 50%. After some time, his new salary was also increased by 50%. Find his gain percentage of salary.

Ans
✘ 1. 200%
✘ 2. 150%
✔ 3. 125%
✘ 4. 100%

Question ID : **630680388630**
Option 1 ID : **6306801514985**
Option 2 ID : **6306801514982**
Option 3 ID : **6306801514984**
Option 4 ID : **6306801514983**
Status : **Answered**
Chosen Option : **3**

Adda247 GET IT ON Google Play

Q.16 **If 45° and 65° are the angles of a triangle, then find the exterior angle of the third angle (remaining angle).**

Ans
✗ 1. 120°
✗ 2. 100°
✓ 3. 110°
✗ 4. 70°

Question ID : **630680421381**
Option 1 ID : **6306801643988**
Option 2 ID : **6306801643990**
Option 3 ID : **6306801643989**
Option 4 ID : **6306801643987**
Status : **Answered**
Chosen Option : **3**

Q.17 **A merchant has 1000 kg of sugar, part of which he sells at a 10% profit and the rest at a 40% profit. He gains 20% on the whole. The quantity sold at 40% profit is:**

Ans
✗ 1. $383\frac{1}{3}$ kg
✗ 2. $443\frac{1}{3}$ kg
✗ 3. $543\frac{1}{3}$ kg
✓ 4. $333\frac{1}{3}$ kg

Question ID : **630680429000**
Option 1 ID : **6306801674044**
Option 2 ID : **6306801674047**
Option 3 ID : **6306801674045**
Option 4 ID : **6306801674046**
Status : **Answered**
Chosen Option : **4**

Q.18 **If (77^{77}+77) is divided by 78, then the remainder will be:**

Ans
✗ 1. 78
✗ 2. 77
✓ 3. 76
✗ 4. 1

Question ID : **630680138107**
Option 1 ID : **630680534682**
Option 2 ID : **630680534683**
Option 3 ID : **630680534684**
Option 4 ID : **630680534685**
Status : **Answered**
Chosen Option : **3**

Q.19 **What annual instalment will discharge a debt of ₹26,160 due in 4 years at 6% simple interest p.a.?**

Ans
✗ 1. ₹5,800
✗ 2. ₹5,500
✗ 3. ₹4,500
✓ 4. ₹6,000

Question ID : **63068071031**
Option 1 ID : **630680274736**
Option 2 ID : **630680274735**
Option 3 ID : **630680274734**
Option 4 ID : **630680274737**
Status : **Not Answered**
Chosen Option : **--**

Q.20 If $p \cos A = 2q \sin A$ and $2p \operatorname{cosec} A - q \sec A = 3$, then the value of $p^2 + 4q^2$ is:

Ans
✓ 1. 4
✗ 2. 2
✗ 3. 3
✗ 4. 1

Question ID : **630680379674**
Option 1 ID : **6306801479742**
Option 2 ID : **6306801479740**
Option 3 ID : **6306801479741**
Option 4 ID : **6306801479739**
Status : **Answered**
Chosen Option : **1**

Q.21

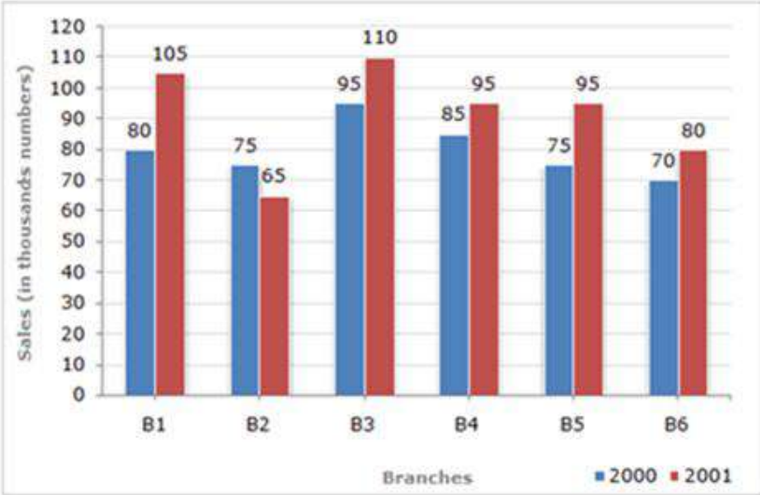

Study the given bar-graph and answer the question that follows.
The bar-graph shows the sales of books (in thousands) from six branches (B1, B2, B3, B4, B5 and B6) of a publishing company during two consecutive years 2000 and 2001.

The total sales of branch B6 for both the years is what percentage of the total sales of branch B3 for both the years (correct up to two decimal places)?

Ans
1. 69.25%
2. 73.17%
3. 70.69%
4. 82.26%

Question ID : **630680428212**
Option 1 ID : **6306801670892**
Option 2 ID : **6306801670894**
Option 3 ID : **6306801670893**
Option 4 ID : **6306801670895**
Status : **Answered**
Chosen Option : **2**

Q.22

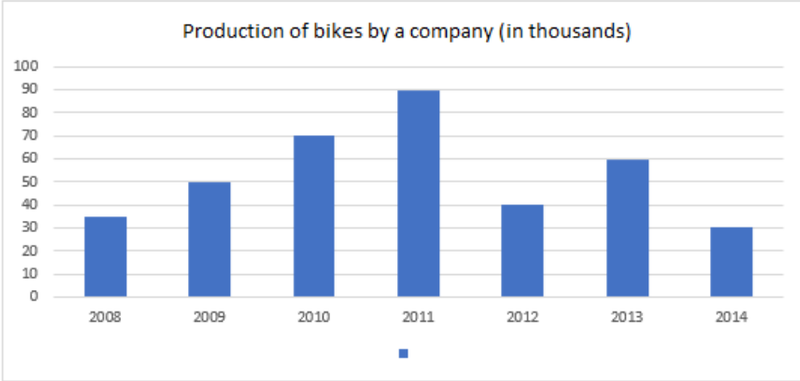

The given bar graph shows the production of bikes by a company (in thousands) over the years.

In how many of the given years was the production of bikes more than the average production of bikes over the years?.

Ans
1. 2 years
2. 1 year
3. 4 years
4. 3 years

Question ID : **630680428231**
Option 1 ID : **6306801670969**
Option 2 ID : **6306801670968**
Option 3 ID : **6306801670971**
Option 4 ID : **6306801670970**
Status : **Not Answered**
Chosen Option : **--**

Q.23 In a circle of radius 5√13 cm, a chord is at a distance of 10 cm from the centre of the circle. Find the length (in cm) of the chord.

Ans
1. 36
2. 15
3. 28
4. 30

Question ID : **630680404007**
Option 1 ID : **6306801575517**
Option 2 ID : **6306801575514**
Option 3 ID : **6306801575516**
Option 4 ID : **6306801575515**
Status : **Answered**
Chosen Option : **4**

Q.24 Places A and B are 20 km apart on the highway. A car starts from A and another from B at the same time. If the cars travel in the same direction at different speeds, they meet in one hour. If they travelled towards each other, they met in 12 minutes. What are the speeds (in km/h) of two cars?

Ans
1. 51, 49
2. 60, 40
3. 55, 45
4. 52, 48

Question ID : **630680379690**
Option 1 ID : **6306801479806**
Option 2 ID : **6306801479803**
Option 3 ID : **6306801479804**
Option 4 ID : **6306801479805**
Status : **Not Answered**
Chosen Option : **--**

Q.25 **Simplify**
21 -[6 + 7 - {3.22 - (1.1 × 0.2)}].

Ans
1. 11
2. 13
3. 12
4. 10

Question ID : **630680426287**
Option 1 ID : **6306801663248**
Option 2 ID : **6306801663250**
Option 3 ID : **6306801663249**
Option 4 ID : **6306801663247**
Status : **Answered**
Chosen Option : **1**

Section : **English Comprehension**

Q.1 Select the most appropriate ANTONYM of the underlined word.
Their sporting achievements at the highest level are being utterly ignored.

Ans
1. Minimally
2. Correctly
3. Totally
4. Extremely

Question ID : **630680402903**
Option 1 ID : **6306801571206**
Option 2 ID : **6306801571208**
Option 3 ID : **6306801571207**
Option 4 ID : **6306801571205**
Status : **Answered**
Chosen Option : **1**

Adda247 GET IT ON Google Play

Q.2 Select the most appropriate meaning of the phrase in bold.
Your so-called friend has cooked your goose.

Ans
✔ 1. To interfere with, disrupt or ruin something for someone
✘ 2. When something develops completely and reaches maturity; when a child becomes an adult
✘ 3. To complete a lot of work or a wide range of things
✘ 4. To spend a lot of time and energy but achieve nothing

Question ID : **630680319147**
Option 1 ID : **6306801241494**
Option 2 ID : **6306801241495**
Option 3 ID : **6306801241496**
Option 4 ID : **6306801241493**
Status : **Answered**
Chosen Option : **4**

Q.3 The following sentence has been split into four segments. Identify the segment that contains a grammatical error.
Our family is planning / a trip to Europe next summer / where we should visit several famous / landmarks and enjoy local cuisine.

Ans
✘ 1. Our family is planning
✘ 2. a trip to Europe next summer
✘ 3. landmarks and enjoy local cuisine
✔ 4. where we should visit several famous

Question ID : **630680512940**
Option 1 ID : **6306802004706**
Option 2 ID : **6306802004707**
Option 3 ID : **6306802004709**
Option 4 ID : **6306802004708**
Status : **Answered**
Chosen Option : **4**

Q.4 Select the correctly spelt word.

Ans
✔ 1. Privilege
✘ 2. Privilej
✘ 3. Priviledge
✘ 4. Privelege

Question ID : **630680374413**
Option 1 ID : **6306801458835**
Option 2 ID : **6306801458838**
Option 3 ID : **6306801458836**
Option 4 ID : **6306801458837**
Status : **Answered**
Chosen Option : **1**

Q.5 Select the most appropriate ANTONYM of the given word.

Risible

Ans
1. Curious
2. Giddy
3. Serious
4. Droll

Question ID : **630680517416**
Option 1 ID : **6306802022062**
Option 2 ID : **6306802022061**
Option 3 ID : **6306802022060**
Option 4 ID : **6306802022063**
Status : **Not Answered**
Chosen Option : **--**

Q.6 In the given question, a statement divided into different segments is given. Rearrange all the segments to form a coherent statement.
O: its first constitution
P: and soon got himself elected
Q: the administration of the country
R: general Ayub Khan took over
S: after Pakistan framed

Ans
1. POSRQ
2. ROPQS
3. SORQP
4. SPORQ

Question ID : **630680383219**
Option 1 ID : **6306801493784**
Option 2 ID : **6306801493783**
Option 3 ID : **6306801493786**
Option 4 ID : **6306801493785**
Status : **Answered**
Chosen Option : **3**

Q.7 Select the option that expresses the following sentence in active voice.
The letter will be delivered by the postman tomorrow.

Ans
1. The postman delivered the letter tomorrow
2. The postman will deliver the letter tomorrow.
3. The postman will have delivered the letter tomorrow.
4. The postman will be delivering the letter tomorrow.

Question ID : **630680415302**
Option 1 ID : **6306801619958**
Option 2 ID : **6306801619955**
Option 3 ID : **6306801619956**
Option 4 ID : **6306801619957**
Status : **Answered**
Chosen Option : **2**

Q.8 Select the most appropriate option that can substitute the underlined words in the given sentence.
He was an irresponsible person <u>to the matter of taking up</u> responsibilities.

Ans
✔ 1. in the matter of taking up
✘ 2. at the matter of taking up
✘ 3. by the matter of taking up
✘ 4. along the matter of taking up

Question ID : **630680182089**
Option 1 ID : **630680705581**
Option 2 ID : **630680705580**
Option 3 ID : **630680705579**
Option 4 ID : **630680705578**
Status : **Answered**
Chosen Option : **2**

Q.9 Select the most appropriate synonym of the given word.
Pugnacious

Ans
✘ 1. Sly
✘ 2. Dogmatic
✔ 3. Belligerent
✘ 4. Ally

Question ID : **630680129860**
Option 1 ID : **630680503031**
Option 2 ID : **630680503030**
Option 3 ID : **630680503032**
Option 4 ID : **630680503033**
Status : **Answered**
Chosen Option : **3**

Q.10 Select the most appropriate synonym of the given word.
Stationary

Ans
✘ 1. Portable
✘ 2. Swindle
✔ 3. Still
✘ 4. Motile

Question ID : **630680295220**
Option 1 ID : **6306801148604**
Option 2 ID : **6306801148607**
Option 3 ID : **6306801148606**
Option 4 ID : **6306801148605**
Status : **Answered**
Chosen Option : **1**

Adda247 GET IT ON Google Play

Q.11 **Select the option that can be used as a one word substitute for the given group of words.**
An often-imaginary place or state of utter perfection and happiness

Ans
✗ 1. Dystopia
✗ 2. Euphoria
✗ 3. Inferno
✓ 4. Utopia

Question ID : **630680158564**
Option 1 ID : **630680613766**
Option 2 ID : **630680613765**
Option 3 ID : **630680613764**
Option 4 ID : **630680613767**
Status : **Answered**
Chosen Option : **4**

Q.12 **Sentences of a paragraph are given below in jumbled order. Arrange the sentences in the correct order to form a meaningful and coherent paragraph.**
A. It is also called a nuclear family.
B. It is good to be in a small family because there is better management of resources.
C. A small family is one with parents and a maximum of two children.
D. The advantages of a small family are numerous.

Ans
✓ 1. CADB
✗ 2. ACBD
✗ 3. CBDA
✗ 4. BACD

Question ID : **630680514947**
Option 1 ID : **6306802012395**
Option 2 ID : **6306802012396**
Option 3 ID : **6306802012394**
Option 4 ID : **6306802012393**
Status : **Answered**
Chosen Option : **1**

Q.13 **Select the most appropriate ANTONYM of the underlined word in the following sentence to fill in the blank.**
Most of the land near the town is <u>barren</u>, but the efforts of the farmers have turned it _____.

Ans
✗ 1. sterile
✗ 2. unfruitful
✗ 3. infertile
✓ 4. fertile

Question ID : **630680316709**
Option 1 ID : **6306801232013**
Option 2 ID : **6306801232014**
Option 3 ID : **6306801232016**
Option 4 ID : **6306801232015**
Status : **Answered**
Chosen Option : **4**

Adda247 GET IT ON Google Play

Q.14 Select the correct spelling to fill in the blank.

Subir's long absence is likely to have _____ for employees in the office.

Ans
1. reperrcussions
2. rapercussions
3. repercussions ✔
4. repercusions

Question ID : **630680409975**
Option 1 ID : **6306801598729**
Option 2 ID : **6306801598730**
Option 3 ID : **6306801598732**
Option 4 ID : **6306801598731**
Status : **Answered**
Chosen Option : **3**

Q.15 Parts of a sentence are given below in jumbled order. Arrange the parts in the correct order to form a meaningful sentence.

O. delicious
R. she
Q. a
P. baked
S. chocolate cake

Ans
1. SRPQO
2. QOSRP
3. RPQOS ✔
4. OPQRS

Question ID : **630680374395**
Option 1 ID : **6306801458765**
Option 2 ID : **6306801458766**
Option 3 ID : **6306801458763**
Option 4 ID : **6306801458764**
Status : **Answered**
Chosen Option : **3**

Q.16 Select the most appropriate ANTONYM of the underlined word in the following sentence to fill in the blank.
Most of the flowers <u>bloom</u> in the spring season but they start to _____ during summer.

Ans
1. flush
2. flourish
3. blossom
4. wither ✔

Question ID : **630680316708**
Option 1 ID : **6306801232012**
Option 2 ID : **6306801232011**
Option 3 ID : **6306801232009**
Option 4 ID : **6306801232010**
Status : **Answered**
Chosen Option : **2**

Adda247 GET IT ON Google Play

Q.17 Select the option that correctly expresses the given sentence in passive voice.

The shareholders will elect him a director.

Ans
1. The shareholders have elected him a director.
2. He will be elected as director by the shareholders.
3. The shareholders elected him a director.
4. He will be elected a director.

Question ID : **630680310902**
Option 1 ID : **6306801209734**
Option 2 ID : **6306801209736**
Option 3 ID : **6306801209735**
Option 4 ID : **6306801209733**
Status : **Answered**
Chosen Option : **2**

Q.18 Parts of the following sentence have been given as options. Select the option that contains an error.
No other place in this country is so better as Gulmarg, Kashmir.

Ans
1. No other place
2. in this country is
3. so better as
4. Gulmarg, Kashmir

Question ID : **630680514371**
Option 1 ID : **6306802010109**
Option 2 ID : **6306802010110**
Option 3 ID : **6306802010111**
Option 4 ID : **6306802010112**
Status : **Answered**
Chosen Option : **3**

Q.19 Select the most appropriate option that can substitute the underlined words in the given sentence.
Rare species <u>of frogs were very quicker</u> identified by Stella.

Ans
1. of frogs were very quickly
2. to frogs were very quickly
3. of frogs were very quicklier
4. in frogs were very quicker

Question ID : **630680182091**
Option 1 ID : **630680705586**
Option 2 ID : **630680705587**
Option 3 ID : **630680705588**
Option 4 ID : **630680705589**
Status : **Answered**
Chosen Option : **1**

Q.20 What does the idiom 'Bite the bullet' mean?

Ans
✗ 1. Enjoy a delicious meal
✗ 2. Give someone a piece of advice
✗ 3. Avoid confrontation
✓ 4. Face a difficult situation with courage

Question ID : **630680377261**
Option 1 ID : **6306801470107**
Option 2 ID : **6306801470109**
Option 3 ID : **6306801470110**
Option 4 ID : **6306801470108**
Status : **Answered**
Chosen Option : **4**

Comprehension:

In the following passage, some words have been deleted. Read the passage carefully and select the most appropriate option to fill in each blank.

Americans have been arguing about pandemic (1) _____ for two years, and the debate is particularly fraught among parents of small children, for good reasons. While (2) _____ such as masking and isolation mean temporary discomfort or inconvenience for most people, their (3) _____ for still-developing young children are more mysterious, and possibly more significant and lasting.
Children with speech or language disorders offer perhaps the (4) _____ example of these murky trade-offs. Pandemic restrictions vary by state, county and school district, but I spoke with parents in California, New York, Massachusetts, Washington, New Jersey, Iowa and Maryland, who said their children's speech therapy has been (5) _____: first by the loss of in-person therapy and then by masking requirements, in places that have them.

SubQuestion No : 21

Q.21 Select the most appropriate option to fill in blank no. 1

Ans
✗ 1. advantages
✗ 2. intemperance
✗ 3. handicap
✓ 4. restrictions

Question ID : **630680147456**
Option 1 ID : **630680570603**
Option 2 ID : **630680570604**
Option 3 ID : **630680570605**
Option 4 ID : **630680570602**
Status : **Answered**
Chosen Option : **4**

Adda247 GET IT ON Google Play

Comprehension:

In the following passage, some words have been deleted. Read the passage carefully and select the most appropriate option to fill in each blank.

Americans have been arguing about pandemic (1) _____ for two years, and the debate is particularly fraught among parents of small children, for good reasons. While (2) _____ such as masking and isolation mean temporary discomfort or inconvenience for most people, their (3) _____ for still-developing young children are more mysterious, and possibly more significant and lasting.
Children with speech or language disorders offer perhaps the (4) _____ example of these murky trade-offs. Pandemic restrictions vary by state, county and school district, but I spoke with parents in California, New York, Massachusetts, Washington, New Jersey, Iowa and Maryland, who said their children's speech therapy has been (5) _____: first by the loss of in-person therapy and then by masking requirements, in places that have them.

SubQuestion No : 22

Q.22 Select the most appropriate option to fill in blank no. 2

Ans
✔ 1. measures
✘ 2. brandings
✘ 3. models
✘ 4. sluggishness

Question ID : **630680147457**
Option 1 ID : **630680570607**
Option 2 ID : **630680570606**
Option 3 ID : **630680570608**
Option 4 ID : **630680570609**
Status : **Answered**
Chosen Option : **1**

Comprehension:

In the following passage, some words have been deleted. Read the passage carefully and select the most appropriate option to fill in each blank.

Americans have been arguing about pandemic (1) _____ for two years, and the debate is particularly fraught among parents of small children, for good reasons. While (2) _____ such as masking and isolation mean temporary discomfort or inconvenience for most people, their (3) _____ for still-developing young children are more mysterious, and possibly more significant and lasting.
Children with speech or language disorders offer perhaps the (4) _____ example of these murky trade-offs. Pandemic restrictions vary by state, county and school district, but I spoke with parents in California, New York, Massachusetts, Washington, New Jersey, Iowa and Maryland, who said their children's speech therapy has been (5) _____: first by the loss of in-person therapy and then by masking requirements, in places that have them.

SubQuestion No : 23

Q.23 Select the most appropriate option to fill in blank no. 3

Ans
✘ 1. marginalisation
✘ 2. disapproval
✔ 3. consequences
✘ 4. foundations

Question ID : **630680147458**
Option 1 ID : **630680570611**
Option 2 ID : **630680570612**
Option 3 ID : **630680570613**
Option 4 ID : **630680570610**
Status : **Answered**
Chosen Option : **3**

Adda247 GET IT ON Google Play

Comprehension:

In the following passage, some words have been deleted. Read the passage carefully and select the most appropriate option to fill in each blank.

Americans have been arguing about pandemic (1) _____ for two years, and the debate is particularly fraught among parents of small children, for good reasons. While (2) _____ such as masking and isolation mean temporary discomfort or inconvenience for most people, their (3) _____ for still-developing young children are more mysterious, and possibly more significant and lasting.
Children with speech or language disorders offer perhaps the (4) _____ example of these murky trade-offs. Pandemic restrictions vary by state, county and school district, but I spoke with parents in California, New York, Massachusetts, Washington, New Jersey, Iowa and Maryland, who said their children's speech therapy has been (5) _____: first by the loss of in-person therapy and then by masking requirements, in places that have them.

SubQuestion No : 24

Q.24 Select the most appropriate option to fill in blank no. 4.

Ans
✗ 1. indistinct
✗ 2. nebulous
✓ 3. clearest
✗ 4. vague

Question ID : **630680147459**
Option 1 ID : **630680570615**
Option 2 ID : **630680570617**
Option 3 ID : **630680570616**
Option 4 ID : **630680570614**
Status : **Answered**
Chosen Option : **3**

Comprehension:

In the following passage, some words have been deleted. Read the passage carefully and select the most appropriate option to fill in each blank.

Americans have been arguing about pandemic (1) _____ for two years, and the debate is particularly fraught among parents of small children, for good reasons. While (2) _____ such as masking and isolation mean temporary discomfort or inconvenience for most people, their (3) _____ for still-developing young children are more mysterious, and possibly more significant and lasting.
Children with speech or language disorders offer perhaps the (4) _____ example of these murky trade-offs. Pandemic restrictions vary by state, county and school district, but I spoke with parents in California, New York, Massachusetts, Washington, New Jersey, Iowa and Maryland, who said their children's speech therapy has been (5) _____: first by the loss of in-person therapy and then by masking requirements, in places that have them.

SubQuestion No : 25

Q.25 Select the most appropriate option to fill in blank no. 5.

Ans
✗ 1. normalised
✓ 2. disrupted
✗ 3. measured
✗ 4. regulated

Question ID : **630680147460**
Option 1 ID : **630680570619**
Option 2 ID : **630680570621**
Option 3 ID : **630680570620**
Option 4 ID : **630680570618**
Status : **Answered**
Chosen Option : **2**