Combined Graduate Level Examination-2019 (Tier-I)

Roll Number	
Candidate Name	
Venue Name	
Exam Date	04/03/2020
Exam Time	1:00 PM - 2:00 PM
Subject	CGLE Tier I

Section : **General Intelligence and Reasoning**

Q.1

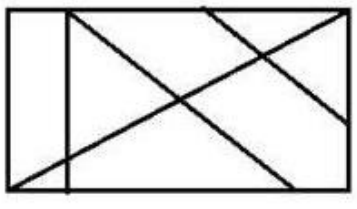

How many triangles are there in the given figure?

Ans
1. 9 ✗
2. 10 ✗
3. 11 ✓
4. 12 ✗

Question ID : **816161132**
Status : **Answered**
Chosen Option : **1**

Q.2 A + B means 'B is the sister of A';

A – B means 'A is the father of B';

A × B means 'B is the son of A';

A ÷ B means 'B is the husband of A'.

If, E ÷ F - H + J × G + D, then how is D related to H?

Ans
1. Uncle ✗
2. Father ✗
3. Niece ✓
4. Aunt ✗

Question ID : **816161122**
Status : **Answered**
Chosen Option : **3**

Test Prime

ALL EXAMS, ONE SUBSCRIPTION

70,000+ Mock Tests

Personalised Report Card

Unlimited Re-Attempt

600+ Exam Covered

Previous Year Papers

500% Refund

IBPS

NABARD

INDIAN RAILWAYS

ATTEMPT FREE MOCK NOW

Q.3 'Grapes' is related to 'Fruit' in the same way as 'Pepper' is related to '_____'.

Ans
1. Pulses
2. Dry Fruits
3. Spices
4. Cereals

Question ID : **816161117**
Status : **Answered**
Chosen Option : **3**

Q.4

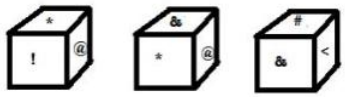

Three different positions of the same dice are shown. Select the symbol that will be on the face opposite to the one showing ' @ '.

Ans
1. !
2. &
3. <
4. #

Question ID : **816161133**
Status : **Answered**
Chosen Option : **4**

Adda247 GET IT ON Google Play

Q.5

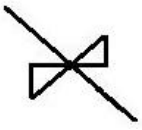

Select the option in which the given figure is embedded (rotation is not allowed).

Ans

✗ 1. 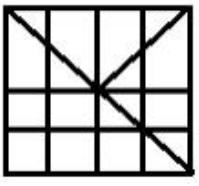

✓ 2. 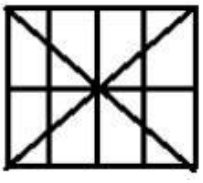

✗ 3. 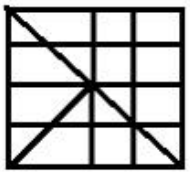

✗ 4. 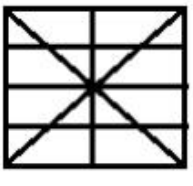

Question ID : **816161134**
Status : **Answered**
Chosen Option : **2**

Q.6 Select the letter-cluster that can replace the question mark (?) in the following series.

AOS, CQU, ? , GUY, IWA

Ans

✗ 1. FSX

✗ 2. DRV

✓ 3. ESW

✗ 4. GSW

Question ID : **816161121**
Status : **Answered**
Chosen Option : **3**

Adda247 GET IT ON Google Play

Q.7

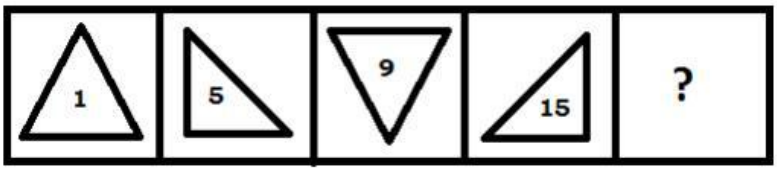

Select the figure that can replace the question mark (?) in the following series.

Ans

✗ 1. 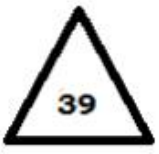

✗ 2. 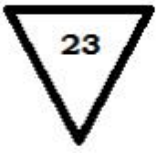

✗ 3. 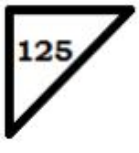

✓ 4. 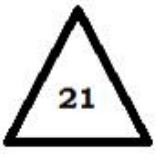

Question ID : **816161131**
Status : **Answered**
Chosen Option : **4**

Q.8 Select the number that can replace the question mark (?) in the following series.

4, 25, 121, ? , 529, 961

Ans

✗ 1. 361

✗ 2. 256

✗ 3. 324

✓ 4. 289

Question ID : **816161124**
Status : **Marked For Review**
Chosen Option : **4**

Adda247 GET IT ON Google Play

Q.9 Four number-pairs have been given, out of which three are alike in some manner and one is different. Select the number-pair that is different from the rest.

Ans
✔ 1. 8-138
✘ 2. 11-143
✘ 3. 6-174
✘ 4. 5-155

Question ID : **816161126**
Status : **Answered**
Chosen Option : **1**

Q.10 Select the option in which the words share the same relationship as that shared by the given pair of words.

Turmeric : Spices

Ans
✘ 1. Fig : Cashew Nuts
✔ 2. Dates : Dry Fruits
✘ 3. Nutmeg : Chilli Flakes
✘ 4. Apricot : Pear

Question ID : **816161118**
Status : **Answered**
Chosen Option : **2**

Q.11 Select the option that is related to the third number in the same way as the second number is related to the first number.

6 : 252 :: 5 : ?

Ans
✘ 1. 175
✔ 2. 150
✘ 3. 125
✘ 4. 225

Question ID : **816161125**
Status : **Answered**
Chosen Option : **2**

Adda247

Adda247 GET IT ON Google Play

Q.12 Read the given statements and conclusions carefully. Assuming that the information given in the statements is true, even if it appears to be at variance with commonly known facts, decide which of the given conclusions logically follow(s) from the statements.

Statements:

1. All cars are trucks.

2. Some buses are cars.

Conclusions:

I. All cars are buses.

II. Some buses are trucks.

III. All trucks are buses.

Ans

✗ 1. Only conclusions II and III follow.

✗ 2. Only conclusion I follows.

✓ 3. Only conclusion II follows.

✗ 4. Only conclusions I and III follow.

Question ID : **816161123**
Status : **Answered**
Chosen Option : **3**

Q.13

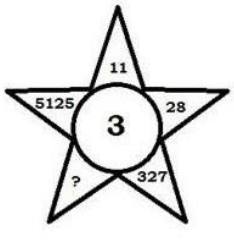

Study the given pattern carefully and select the number that can replace the question mark (?) in it

Ans

✗ 1. 446

✓ 2. 464

✗ 3. 4126

✗ 4. 444

Question ID : **816161128**
Status : **Not Attempted and Marked For Review**
Chosen Option : **--**

Q.14 Four letter-clusters have been given, out of which three are alike in some manner and one is different. Select the odd letter-cluster.

Ans

✓ 1. HFE

✗ 2. GMF

✗ 3. DVR

✗ 4. OVG

Question ID : **816161115**
Status : **Marked For Review**
Chosen Option : **1**

Adda247 GET IT ON Google Play

Q.15 Product A is costlier than product B by ₹2. If the price of product A is increased by two times the price of product B, the new price of product A becomes ₹17. What is the price of product B?

Ans
✔ 1. ₹5
✘ 2. ₹6
✘ 3. ₹3
✘ 4. ₹7

Question ID : **816161130**
Status : **Not Answered**
Chosen Option : **--**

Q.16 Select the letter that can replace the question mark (?) in the following series.

W, Q, ? , H, E, C

Ans
✘ 1. K
✘ 2. N
✔ 3. L
✘ 4. M

Question ID : **816161113**
Status : **Answered**
Chosen Option : **3**

Q.17 In a certain code language, 'GUM' is coded as '49441169'. How will 'WAX' be coded as in that language?

Ans
✔ 1. 5291576
✘ 2. 2891400
✘ 3. 3611121
✘ 4. 8412525

Question ID : **816161120**
Status : **Answered**
Chosen Option : **1**

Q.18 Study the given pattern carefully and select the number that can replace the question mark (?) in it.

10	3	14
49	15	68
33	19	?

Ans
✔ 1. 28
✘ 2. 29
✘ 3. 25
✘ 4. 27

Question ID : **816161127**
Status : **Answered**
Chosen Option : **1**

Adda247 GET IT ON Google Play

Q.19

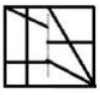

Select the option that depicts how the given transparent sheet of paper would appear if it is folded at the dotted line.

Ans

✗ 1. 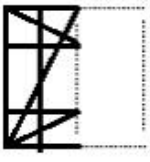

✗ 2. 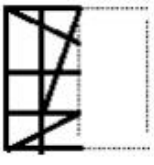

✗ 3. 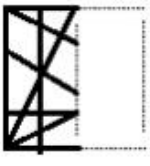

✓ 4. 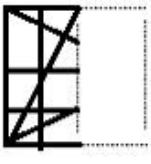

Question ID : **816161136**
Status : **Answered**
Chosen Option : **4**

Q.20 Which two digits should be interchanged to make the given equation correct?

$32 \div 6 + 26 - 13 \times 6 = 54$

Ans

✗ 1. 2 and 3

✓ 2. 6 and 2

✗ 3. 3 and 1

✗ 4. 3 and 6

Question ID : **816161129**
Status : **Not Answered**
Chosen Option : **--**

Q.21 Four words have been given, out of which three are alike in some manner and one is different. Select the odd word.

Ans

✗ 1. Ahmedabad

✗ 2. Surat

✓ 3. Jhalrapatan

✗ 4. Rajkot

Question ID : **816161116**
Status : **Answered**
Chosen Option : **3**

Adda247 GET IT ON Google Play

Q.22 In a certain code language, PYTHON' is written as 'LMFRWN'. How will 'RHYTHM' be written as in that language?

Ans
✔ 1. KFRWFP
✘ 2. NFRWFS
✘ 3. MFRWFT
✘ 4. MFRWFX

Question ID : **816161119**
Status : **Answered**
Chosen Option : **2**

Q.23 Arrange the following words in a logical and meaningful order.

1. Micron
2. Metre
3. Mile
4. Millimetre
5. Kilometre
6. Centimetre

Ans
✘ 1. 4-6-2-5-3-1
✘ 2. 4-6-2-5-1-3
✔ 3. 1-4-6-2-5-3
✘ 4. 1-4-6-2-3-5

Question ID : **816161114**
Status : **Answered**
Chosen Option : **3**

Q.24

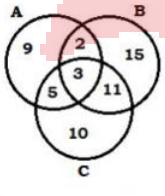

In the given Venn diagram, 'Group A' represents those who can speak 'English', 'Group B' represents those who can speak 'Hindi', and 'Group C' represents those who can speak 'Marathi'. The numbers given in the diagram represent the number of persons in that particular category.

How many persons can speak exactly two languages?

Ans
✔ 1. 18
✘ 2. 3
✘ 3. 21
✘ 4. 12

Question ID : **816161137**
Status : **Answered**
Chosen Option : **1**

Adda247 GET IT ON Google Play

Q.25

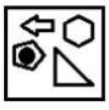

Select the correct mirror image of the given figure when a mirror is placed on the right of the figure.

Ans

✔ 1. 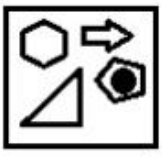

✘ 2. 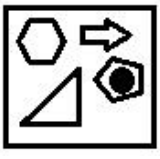

✘ 3. 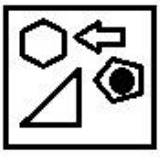

✘ 4. 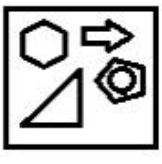

Question ID : **816161135**
Status : **Answered**
Chosen Option : **1**

Section : **General Awareness**

Q.1 The development of a fruit without fertilization is called _____.

Ans

✘ 1. Gametogamy

✔ 2. Parthenocarpy

✘ 3. Hybridogenesis

✘ 4. Apomixis

Adda247 www.exammix.com

Question ID : **816161142**
Status : **Marked For Review**
Chosen Option : **3**

Q.2 Which of the following is NOT a nationalised bank?

Ans

✘ 1. United Bank of India

✔ 2. State Bank of India

✘ 3. Punjab National Bank

✘ 4. Punjab and Sind Bank

Question ID : **816161141**
Status : **Answered**
Chosen Option : **4**

Adda247 GET IT ON Google Play

Q.3 **In the sequence of planets in the solar system, which planet comes in between Mars and Saturn?**

Ans
- ✗ 1. Venus
- ✗ 2. Mercury
- ✗ 3. Uranus
- ✓ 4. Jupiter

Question ID : **816161147**
Status : **Answered**
Chosen Option : **4**

Q.4 **Which Tennis star will have a Swiss coin minted in his/her honour?**

Ans
- ✗ 1. Novak Djokovic
- ✓ 2. Roger Federer
- ✗ 3. Serena Williams
- ✗ 4. Rafael Nadal

Question ID : **816161159**
Status : **Marked For Review**
Chosen Option : **2**

Q.5 **Who is the first Indian to bag two International hat-tricks in cricket?**

Ans
- ✗ 1. Virat Kohli
- ✓ 2. Kuldeep Yadav
- ✗ 3. Kedar Jadhav
- ✗ 4. Rohit Sharma

Question ID : **816161158**
Status : **Marked For Review**
Chosen Option : **2**

Q.6 **In which city was the Jhanda Satyagraha or Flag Satyagraha of 1923 held?**

Ans
- ✗ 1. Bombay
- ✓ 2. Nagpur
- ✗ 3. Calcutta
- ✗ 4. Ahmedabad

Question ID : **816161153**
Status : **Answered**
Chosen Option : **2**

Adda247 GET IT ON Google Play

Q.7 **Which pillar inscriptions has recorded the achievements of Samudra Gupta, who was known as the 'Napoleon of India' for his conquests?**

Ans
- ✗ 1. Iron Pillar
- ✗ 2. Sun Pillar
- ✗ 3. Vijaya Stambha
- ✓ 4. Allahabad Pillar

Question ID : **816161150**
Status : **Answered**
Chosen Option : **3**

Q.8 **John Maynard Keynes, best known for his economic theories (Keynesian economics), hailed from which country?**

Ans
- ✗ 1. Sweden
- ✗ 2. Denmark
- ✗ 3. Australia
- ✓ 4. England

Question ID : **816161140**
Status : **Not Answered**
Chosen Option : **--**

Q.9 **Which part of the body is responsible for the manufacture of red blood cells?**

Ans
- ✗ 1. Lungs
- ✗ 2. Heart
- ✗ 3. Brain
- ✓ 4. Bone marrow

Question ID : **816161143**
Status : **Answered**
Chosen Option : **2**

Q.10 **Which of the following is NOT a twin city of India?**

Ans
- ✗ 1. Ahmedabad and Gandhinagar
- ✗ 2. Hubli and Dharwad
- ✓ 3. Thrissur and Thiruvalla
- ✗ 4. Cuttack and Bhubaneswar

Question ID : **816161149**
Status : **Answered**
Chosen Option : **3**

Adda247

Adda247 GET IT ON Google Play

Q.11 Which city of India is known as 'The Athens of the East'?

Ans
1. Allahabad
2. Patna
3. Madurai
4. Kochi

Question ID : **816161148**
Status : **Answered**
Chosen Option : **2**

Q.12 Which US based Indian topped the Forbes India's '20 people to watch in the 2020s' list?

Ans
1. Hasan Minhaj
2. Dushyant Chautala
3. Prashant Kishor
4. Mahua Moitra

Question ID : **816161161**
Status : **Answered**
Chosen Option : **4**

Q.13 Jellyfish are an example of which type of phylum?

Ans
1. Phylum -Ctenophora
2. Phylum -Porifera
3. Phylum - Cnidaria
4. Phylum -Protozoa

Question ID : **816161146**
Status : **Answered**
Chosen Option : **4**

Q.14 Who chaired the sixth meeting of the Island Development Agency in New Delhi in January 2020?

Ans
1. Narendra Modi
2. Amit Shah
3. Nirmala Sitharaman
4. Nitin Gadkari

Question ID : **816161162**
Status : **Not Answered**
Chosen Option : **--**

Adda247 GET IT ON Google Play

Q.15 Who was appointed as Managing Director of the International Monetary Fund in October, 2019?

Ans
1. Rodrigo Rato
2. Dominique Strauss-Kahn
3. Kristalina Georgieva
4. Christine Lagarde

Question ID : **816161154**
Status : **Answered**
Chosen Option : **4**

Q.16 Methane is a colourless, odourless, non-toxic but flammable gas. What is its common name?

Ans
1. Blue vitriol
2. Laughing gas
3. Heating gas
4. Marsh gas

Question ID : **816161145**
Status : **Answered**
Chosen Option : **4**

Q.17 Freedom fighter Sucheta Kripalani, became the first woman chief minister of which state?

Ans
1. Rajasthan
2. Andhra Pradesh
3. Gujarat
4. Uttar Pradesh

Question ID : **816161157**
Status : **Answered**
Chosen Option : **4**

Q.18 In which period was the legendary Victoria Terminus station (currently Chhatrapati Shivaji Maharaj Terminus), Mumbai built?

Ans
1. 1878 to 1888
2. 1843 to 1853
3. 1933 to 1943
4. 1911 to 1921

Question ID : **816161152**
Status : **Answered**
Chosen Option : **2**

Adda247 GET IT ON Google Play

Q.19 Who was the first Governor of Madhya Pradesh?

Ans
1. BD Sharma
2. Dr. Sitaramayya
3. GP Singh
4. NN Wanchu

Question ID : **816161151**
Status : **Answered**
Chosen Option : **1**

Q.20 In which state has the Jawara Dance, a dance form to celebrate wealth, originated?

Ans
1. Rajasthan
2. Gujarat
3. Madhya Pradesh
4. Kerala

Question ID : **816161139**
Status : **Not Answered**
Chosen Option : **--**

Q.21 In which state did the second phase of Intensified Mission Indradhanush (IMI) 2.0 begin in January 2020?

Ans
1. Uttar Pradesh
2. Punjab
3. Kerala
4. Bihar

Question ID : **816161160**
Status : **Answered**
Chosen Option : **3**

Q.22 Who was chosen as foreign secretary of India in January 2020?

Ans
1. Vijay Keshav Gokhale
2. Nirupama Rao
3. Ranjan Mathai
4. Harsh Vardhan Shringla

Question ID : **816161156**
Status : **Answered**
Chosen Option : **1**

Adda247 GET IT ON Google Play

Q.23 **Which Union Minister of Home Affairs released a book titled Karmayodha Granth in New Delhi?**

Ans
1. Rajnath Singh
2. P Chidambaram
3. Amit Shah
4. Sushilkumar Shinde

Question ID : **816161155**
Status : **Answered**
Chosen Option : **3**

Q.24 **Georg Simon Ohm in whose honour we have the famous Ohm's Law, hailed from which country?**

Ans
1. Germany
2. Spain
3. Poland
4. Russia

Question ID : **816161144**
Status : **Not Answered**
Chosen Option : **--**

Q.25 **Which city in India is world renowned for one of the most traditional embroidery styles, Chikankari?**

Ans
1. Ahmedabad
2. Lucknow
3. Hyderabad
4. Udaipur

Question ID : **816161138**
Status : **Answered**
Chosen Option : **3**

Section : **Quantitative Aptitude**

Q.1 If the 6-digit numbers $x35624$ and $1257y4$ are divisible by 11 and 72, respectively, then what is the value of $(5x - 2y)$?

Ans
1. 14
2. 12
3. 10
4. 13

Question ID : **816161163**
Status : **Answered**
Chosen Option : **1**

Adda247 GET IT ON Google Play

Q.2 The given table represents the revenue (in ₹ crores) of a company from the sale of four products A, B, C and D in 6 years. Study the table carefully and answer the question that follows.

Product ↓ / Years →	2012	2013	2014	2015	2016	2017
A	98	94	80	95	110	115
B	74	96	92	84	98	86
C	82	98	96	88	93	103
D	74	102	92	93	97	102

What is the ratio of the total revenue of the company in 2014 from the sale of all the four products to the total revenue from the sale of product C in 2014 to 2017?

Ans

✗ 1. 14 : 23

✓ 2. 18 : 19

✗ 3. 7 : 10

✗ 4. 7 : 9

Question ID : **816161184**
Status : **Answered**
Chosen Option : **2**

Q.3 If $P = \frac{x^4 - 8x}{x^3 - x^2 - 2x}$, $Q = \frac{x^2 + 2x + 1}{x^2 - 4x - 5}$ and $R = \frac{2x^2 + 4x + 8}{x - 5}$, then $(P \times Q) \div R$ is equal to:

Ans

✓ 1. $\frac{1}{2}$

✗ 2. 1

✗ 3. 2

✗ 4. 4

Question ID : **816161174**
Status : **Answered**
Chosen Option : **1**

Q.4 The value of $\frac{5\frac{1}{2} \div 3\frac{2}{3} of \frac{1}{4} + \left(5\frac{1}{9} - 7\frac{7}{8} \div 9\frac{9}{20}\right) \times \frac{9}{11}}{5 \div 5 of \frac{1}{10} - 10 \times 10 \div 20}$ is:

Ans

✗ 1. $1\frac{4}{5}$

✓ 2. $1\frac{9}{10}$

✗ 3. $3\frac{4}{5}$

✗ 4. $9\frac{1}{2}$

Question ID : **816161164**
Status : **Answered**
Chosen Option : **2**

Adda247 GET IT ON Google Play

Q.5 PRT is a tangent to a circle with centre O, at the point R on it. Diameter SQ of the circle is produced to meet the tangent at P and QR is joined. If ∠QRP = 28°, then the measure of ∠SPR is:

Ans
1. 29°
2. 34° ✔
3. 62°
4. 32°

Question ID : **816161177**
Status : **Answered**
Chosen Option : **3**

Q.6 In ΔPQR, $\angle Q = 85°$ and $\angle R = 65°$. Points S and T are on the sides PQ and PR, respectively such that $\angle STR = 95°$, and the ratio of the QR and ST is 9 : 5. If PQ = 21.6 cm, then the length of PT is:

Ans
1. 10.5 cm
2. 9.6 cm
3. 12 cm ✔
4. 9 cm

Question ID : **816161180**
Status : **Not Answered**
Chosen Option : **--**

Q.7 The income of A is 60% less than that of B, and the expenditure of A is equal to 60% of B's expenditure. If A's income is equal to 70% of B's expenditure, then what is the ratio of the savings of A and B?

Ans
1. 3 : 8
2. 5 : 9
3. 4 : 7
4. 2 : 15 ✔

Question ID : **816161167**
Status : **Answered**
Chosen Option : **4**

Q.8 If $a + b + c = 7$ and $ab + bc + ca = -6$, then the value of $a^3 + b^3 + c^3 - 3abc$ is:

Ans
1. 469 ✔
2. 472
3. 463
4. 479

Question ID : **816161176**
Status : **Marked For Review**
Chosen Option : **1**

Adda247 GET IT ON Google Play

Q.9 The marked price of an article is ₹740. After two successive discounts of 15% and x %, it is sold for ₹566.10. What is the value of x ?

Ans
1. 12
2. 5
3. 10 ✔
4. 20

Question ID : **816161166**
Status : **Answered**
Chosen Option : **3**

Q.10 The given table represents the revenue (in ₹ crores) of a company from the sale of four products A, B, C and D in 6 years. Study the table carefully and answer the question that follows.

Product ↓ / Years →	2012	2013	2014	2015	2016	2017
A	98	94	80	95	110	115
B	74	96	92	84	98	86
C	82	98	96	88	93	103
D	74	102	92	93	97	102

By what percentage is the total revenue of the company from the sale of products A, B and D in 2012 and 2013 more than the total revenue from the sale of product B in 2013 to 2016?(Correct to one decimal place)

Ans
1. 44.5
2. 31.2
3. 43.6
4. 45.4 ✔

Question ID : **816161187**
Status : **Not Answered**
Chosen Option : **--**

Q.11 The difference in compound interest on a certain sum at 10% p.a. for one year, when the interest is compounded half yearly and yearly, is ₹88.80. What is the simple interest on the same sum for $1\frac{2}{3}$ years at the same rate?

Ans
1. ₹5,916
2. ₹5,986
3. ₹5,980
4. ₹5,920 ✔

Question ID : **816161170**
Status : **Not Answered**
Chosen Option : **--**

Adda247 GET IT ON Google Play

Q.12 If $30x^2 - 15x + 1 = 0$, then what is the value of $25x^2 + (36x^2)^{-1}$?

Ans

✗ 1. $\frac{9}{2}$

✗ 2. $6\frac{1}{4}$

✗ 3. $\frac{65}{12}$

✓ 4. $\frac{55}{12}$

Question ID : **816161175**
Status : **Answered**
Chosen Option : **4**

Q.13 The ratio of boys and girls in a group is 7 : 6. If 4 more boys join the group and 3 girls leave the group, then the ratio of boys to girls becomes 4 : 3. What is the total number of boys and girls initially in the group?

Ans

✗ 1. 117

✗ 2. 78

✗ 3. 91

✓ 4. 104

Question ID : **816161169**
Status : **Answered**
Chosen Option : **4**

Q.14 In ΔABC, D and E are the points on sides AC and BC, respectively such that DE ∥ AB. F is a point on CE such that DF ∥ AE. If CE = 6 cm, and CF = 2.5 cm, then BC is equal to:

Ans

✓ 1. 14.4 cm

✗ 2. 15.6 cm

✗ 3. 14 cm

✗ 4. 12 cm

Question ID : **816161179**
Status : **Answered**
Chosen Option : **1**

Q.15 Two chords AB and CD of a circle are produced to intersect each other at a point P outside the circle. If AB = 7 cm, BP = 4.2 cm and PD = 2.8 cm, then the length of CD is:

Ans

✗ 1. 12 cm

✗ 2. 14.6 cm

✗ 3. 15.8 cm

✓ 4. 14 cm

Question ID : **816161178**
Status : **Not Answered**
Chosen Option : **--**

Adda247 GET IT ON Google Play

Q.16 One-third of goods are sold at a 15% profit, 25% of the goods are sold at a 20% profit and the rest at a 20% loss. If the total profit of ₹138.50 is earned on the whole transaction, then the value (in ₹) of the goods is:

Ans

✗ 1. ₹8,587

✗ 2. ₹8,030

✗ 3. ₹7,756

✓ 4. ₹8,310

Question ID : **816161168**
Status : **Not Answered**
Chosen Option : **--**

Q.17 The given table represents the revenue (in ₹ crores) of a company from the sale of four products A, B, C and D in 6 years. Study the table carefully and answer the question that follows.

Product ↓ / Years →	2012	2013	2014	2015	2016	2017
A	98	94	80	95	110	115
B	74	96	92	84	98	86
C	82	98	96	88	93	103
D	74	102	92	93	97	102

The number of years in which the revenue of the company from the sale of product D is more than the average revenue from the sale of product A over six years, is:

Ans

✗ 1. 4

✗ 2. 1

✗ 3. 3

✓ 4. 2

Question ID : **816161185**
Status : **Not Answered**
Chosen Option : **--**

Q.18 If $7\sin^2\theta - \cos^2\theta + 2\sin\theta = 2, 0° < \theta < 90°$, then the value of $\frac{\sec 2\theta + \cot 2\theta}{\operatorname{cosec} 2\theta + \tan 2\theta}$ is:

Ans

✗ 1. $\frac{2\sqrt{3}+1}{3}$

✗ 2. 1

✓ 3. $\frac{1}{5}(1 + 2\sqrt{3})$

✗ 4. $\frac{2}{5}(1 + \sqrt{3})$

Question ID : **816161181**
Status : **Not Answered**
Chosen Option : **--**

Adda247 GET IT ON Google Play

Q.19 A and B, working together, can complete a work in d days. Working alone, A takes (8 + d) days and B takes (18 + d) days to complete the same work. A works for 4 days. The remaining work will be completed by B alone, in:

Ans
✔ 1. 24 days
✘ 2. 16 days
✘ 3. 18 days
✘ 4. 20 days

Question ID : **816161171**
Status : **Not Answered**
Chosen Option : **--**

Q.20 The average weight of some students in a class was 58.4 kg. When 5 students having the average weight 62.8 kg joined the class, the average weight of all students in the class increased by 0.55 kg. The number of students initially in the class, were:

Ans
✘ 1. 30
✔ 2. 35
✘ 3. 25
✘ 4. 40

Question ID : **816161165**
Status : **Not Answered**
Chosen Option : **--**

Q.21 The expression $3sec^2\theta\ tan^2\theta + tan^6\theta - sec^6\theta$ is equal to:

Ans
✘ 1. -2
✘ 2. 1
✘ 3. 2
✔ 4. -1

Question ID : **816161183**
Status : **Answered**
Chosen Option : **4**

Q.22 The time taken by a boat to travel 13 km downstream is the same as time taken by it to travel 7 km upstream. If the speed of the stream is 3 km/h, then how much time (in hours) will it take to travel a distance of 44.8 km in still water?

Ans
✔ 1. $4\frac{12}{25}$
✘ 2. $5\frac{3}{5}$
✘ 3. $5\frac{2}{5}$
✘ 4. $4\frac{13}{25}$

Question ID : **816161172**
Status : **Not Answered**
Chosen Option : **--**

Adda247 GET IT ON Google Play

Q.23 A cylindrical vessel of radius 30 cm and height 42 cm is full of water. Its contents are emptied into a rectangular tub of length 75 cm and breadth 44 cm. The height (in cm) to which the water rises in the tub is: (Take $\pi = \frac{22}{7}$)

Ans
✔ 1. 36
✘ 2. 30
✘ 3. 40
✘ 4. 45

Question ID : **816161173**
Status : **Not Answered**
Chosen Option : **--**

Q.24 The value of $\frac{tan^2\theta - sin^2\theta}{2 + tan^2\theta + cot^2\theta}$ is:

Ans
✘ 1. $cosec^6\theta$
✘ 2. $cos^4\theta$
✔ 3. $sin^6\theta$
✘ 4. $sec^4\theta$

Question ID : **816161182**
Status : **Answered**
Chosen Option : **2**

Q.25 The given table represents the revenue (in ₹ crores) of a company from the sale of four products A, B, C and D in 6 years. Study the table carefully and answer the question that follows.

Years → / Product ↓	2012	2013	2014	2015	2016	2017
A	98	94	80	95	110	115
B	74	96	92	84	98	86
C	82	98	96	88	93	103
D	74	102	92	93	97	102

The total revenue of the company from the sale of products B, C and D in 2014 is what percentage of the total revenue from the sale of products C and D in 6 years?

Ans
✘ 1. 18
✔ 2. 25
✘ 3. 28
✘ 4. 20

Question ID : **816161186**
Status : **Not Answered**
Chosen Option : **--**

Section : **English Comprehension**

Adda247 GET IT ON Google Play

Q.1 Select the most appropriate ANTONYM of the given word.

Obsolete

Ans
1. Remote
2. Recent ✔
3. Outdated
4. Rigid

Question ID : **816161204**
Status : **Answered**
Chosen Option : **2**

Q.2 Select the correctly spelt word.

Ans
1. Encouragement ✔
2. Embarasment
3. Conscinteous
4. Comotion

Question ID : **816161211**
Status : **Answered**
Chosen Option : **1**

Q.3 Select the most appropriate meaning of the given Idiom.

The bee's knees

Ans
1. Observant
2. Foolish
3. Problematic
4. Extraordinary ✔

Question ID : **816161207**
Status : **Answered**
Chosen Option : **3**

Q.4 Select the word which means the same as the given group of words.

One who loads and unloads ships.

Ans
1. Spinster
2. Stevedore ✔
3. Captain
4. Rustic

Question ID : **816161209**
Status : **Answered**
Chosen Option : **2**

Adda247 GET IT ON Google Play

Q.5 Select the word which means the same as the given group of words.

A sudden rush of a large number of frightened people or animals.

Ans
- ✗ 1. Scapegoat
- ✗ 2. Recluse
- ✓ 3. Stampede
- ✗ 4. Lunacy

Question ID : **816161208**
Status : **Answered**
Chosen Option : **3**

Q.6 Select the most appropriate word to fill in the blank.

A reward is a _____ which motivates a person to achieve excellence in his field.

Ans
- ✗ 1. monument
- ✗ 2. collection
- ✓ 3. recognition
- ✗ 4. memorial

Question ID : **816161212**
Status : **Answered**
Chosen Option : **3**

Comprehension:

In the following passage some words have been deleted. Fill in the blanks with the help of the alternatives given. Select the most appropriate option for each blank.

Discipline is doing any work with rules and regulations. It is (1)_____ misunderstood as a restriction to freedom but it makes our life organized. Discipline is a (2)_____ for students and people in different professions. A disciplined person always (3)_____ in each and every field of life. Disciplined people (4)_____ a disciplined society and a powerful nation. Discipline should not be (5)_____ upon the people, rather it should come from within.

SubQuestion No : 7

Q.7 Select the most appropriate option for blank number (1)

Ans
- ✗ 1. happily
- ✓ 2. usually
- ✗ 3. slowly
- ✗ 4. proudly

Question ID : **816161195**
Status : **Answered**
Chosen Option : **2**

Adda247 GET IT ON Google Play

Comprehension:

In the following passage some words have been deleted. Fill in the blanks with the help of the alternatives given. Select the most appropriate option for each blank.

Discipline is doing any work with rules and regulations. It is (1)_____ misunderstood as a restriction to freedom but it makes our life organized. Discipline is a (2)_____ for students and people in different professions. A disciplined person always (3)_____ in each and every field of life. Disciplined people (4)_____ a disciplined society and a powerful nation. Discipline should not be (5)_____ upon the people, rather it should come from within.

SubQuestion No : 8

Q.8 Select the most appropriate option for blank number (2)

Ans

✗ 1. disadvantage

✓ 2. virtue

✗ 3. dream

✗ 4. curse

Question ID : **816161196**
Status : **Answered**
Chosen Option : **2**

Comprehension:

In the following passage some words have been deleted. Fill in the blanks with the help of the alternatives given. Select the most appropriate option for each blank.

Discipline is doing any work with rules and regulations. It is (1)_____ misunderstood as a restriction to freedom but it makes our life organized. Discipline is a (2)_____ for students and people in different professions. A disciplined person always (3)_____ in each and every field of life. Disciplined people (4)_____ a disciplined society and a powerful nation. Discipline should not be (5)_____ upon the people, rather it should come from within.

SubQuestion No : 9

Q.9 Select the most appropriate option for blank number (3)

Ans

✗ 1. succeed

✓ 2. succeeds

✗ 3. successful

✗ 4. success

Question ID : **816161197**
Status : **Answered**
Chosen Option : **2**

Adda247 GET IT ON Google Play

Comprehension:

In the following passage some words have been deleted. Fill in the blanks with the help of the alternatives given. Select the most appropriate option for each blank.

Discipline is doing any work with rules and regulations. It is (1)_____ misunderstood as a restriction to freedom but it makes our life organized. Discipline is a (2)_____ for students and people in different professions. A disciplined person always (3)_____ in each and every field of life. Disciplined people (4)_____ a disciplined society and a powerful nation. Discipline should not be (5)_____ upon the people, rather it should come from within.

SubQuestion No : 10

Q.10 Select the most appropriate option for blank number (4)

Ans

✗ 1. makes

✓ 2. make

✗ 3. had made

✗ 4. made

Question ID : **816161198**
Status : **Answered**
Chosen Option : **2**

Comprehension:

In the following passage some words have been deleted. Fill in the blanks with the help of the alternatives given. Select the most appropriate option for each blank.

Discipline is doing any work with rules and regulations. It is (1)_____ misunderstood as a restriction to freedom but it makes our life organized. Discipline is a (2)_____ for students and people in different professions. A disciplined person always (3)_____ in each and every field of life. Disciplined people (4)_____ a disciplined society and a powerful nation. Discipline should not be (5)_____ upon the people, rather it should come from within.

SubQuestion No : 11

Q.11 Select the most appropriate option for blank number (5)

Ans

✗ 1. curbed

✗ 2. adorned

✓ 3. imposed

✗ 4. reposed

Question ID : **816161199**
Status : **Answered**
Chosen Option : **3**

Adda247 GET IT ON Google Play

Q.12 Given below are four jumbled sentences. Out of the given options pick the one that gives their correct order.

A. They can then purchase them on subsidized rates with additional loan facilities.
B. It will import technologically advanced medical instruments and provide them to entrepreneurs.
C. The Indian Government has announced certain facilities in the budget session.
D. This will help in strengthening the economic condition of entrepreneurs.

Ans
1. BDCA
2. CADB
3. CBAD
4. DCAB

Question ID : **816161201**
Status : **Not Answered**
Chosen Option : **--**

Q.13 Select the most appropriate meaning of the given idiom.

To throw a fit

Ans
1. Become unconscious
2. Caution someone about fitness
3. Express extreme anger
4. Faint and fall down

Question ID : **816161206**
Status : **Answered**
Chosen Option : **3**

Q.14 Select the most appropriate ANTONYM of the given word.

Derogatory

Ans
1. Depreciating
2. Complimentary
3. Intricate
4. Insulting

Question ID : **816161205**
Status : **Answered**
Chosen Option : **2**

Q.15 Select the most appropriate synonym of the given word.

Acknowledgement

Ans
1. Confusion
2. Elimination
3. Compensation
4. Confirmation

Question ID : **816161202**
Status : **Answered**
Chosen Option : **3**

Adda247 GET IT ON Google Play

Q.16 **In the sentence identify the segment which contains the grammatical error.**

Those who follow a healthy routine is likely enjoying good health.

Ans
- ✗ 1. good health
- ✗ 2. a healthy routine
- ✓ 3. is likely enjoying
- ✗ 4. Those who follow

Question ID : **816161189**
Status : **Answered**
Chosen Option : **3**

Q.17 **Select the most appropriate word to fill in the blank.**

The government should take stringent steps against terrorists and foil their _____ designs.

Ans
- ✗ 1. exemplary
- ✗ 2. benevolent
- ✗ 3. conducive
- ✓ 4. malicious

Question ID : **816161213**
Status : **Answered**
Chosen Option : **4**

Q.18 **Select the most appropriate synonym of the given word.**

Prodigal

Ans
- ✗ 1. Trivial
- ✗ 2. Humble
- ✓ 3. Extravagant
- ✗ 4. Arrogant

Question ID : **816161203**
Status : **Answered**
Chosen Option : **3**

Q.19 **In the sentence identify the segment which contains the grammatical error.**

When I reached the cinema hall, the movie had already began.

Ans
- ✓ 1. already began
- ✗ 2. the movie had
- ✗ 3. When I reached
- ✗ 4. the cinema hall

Question ID : **816161188**
Status : **Answered**
Chosen Option : **1**

Adda247 GET IT ON Google Play

Q.20 Select the correct passive form of the given sentence.

His elder sister taught him English.

Ans
1. He is being taught English by his elder sister.
2. His elder sister is taught English by him.
3. He has been taught English by his elder sister.
4. He was taught English by his elder sister. ✔

Question ID : **816161190**
Status : **Answered**
Chosen Option : **4**

Q.21 Select the most appropriate option to substitute the underlined segment in the given sentence. If there is no need to substitute it, select No improvement.

The mathematical calculation of this problem is <u>easy than a</u> previous one.

Ans
1. easy than the
2. easier than the ✔
3. easiest than the
4. No Improvement

Question ID : **816161192**
Status : **Answered**
Chosen Option : **2**

Q.22 Select the correct indirect form of the given sentence.

The teacher said to me, "You have not submitted the assignment."

Ans
1. The teacher said me that I had not submitted the assignment.
2. The teacher told to me that I have not submitted that assignment.
3. The teacher told me that I had not submitted the assignment. ✔
4. The teacher said to me that I have not submitted the assignment.

Question ID : **816161191**
Status : **Answered**
Chosen Option : **4**

Q.23 Select the most appropriate option to substitute the underlined segment in the given sentence.

No effort has been made by the Indian cricket team <u>to cash off on</u> its vibrant image in the World Cup.

Ans
1. for cash through in
2. for cashing off on
3. to cash in on ✔
4. to cash up on

Question ID : **816161193**
Status : **Answered**
Chosen Option : **4**

Adda247 GET IT ON Google Play

Q.24 Select the correctly spelt word.

Ans
✔ 1. Veterinary
✘ 2. Rehersal
✘ 3. Employeed
✘ 4. Seperable

Question ID : **816161210**
Status : **Answered**
Chosen Option : **1**

Q.25 Given below are four jumbled sentences. Out of the given options pick the one that gives their correct order.

A. This is because of its aroma, flavour and variety in the market.
B. Thus, it leads to poor health and mental disorders among children.
C. Children as well as teenagers are tempted towards junk food.
D. It has no or negligible nutritional value and high content of sugar and salt.

Ans
✘ 1. BCDA
✘ 2. ACDB
✔ 3. CADB
✘ 4. CDAB

Question ID : **816161200**
Status : **Not Answered**
Chosen Option : **--**

Adda247