Combined Graduate Level Examination-2019 (Tier-I)

Roll Number	
Venue Name	
Exam Date	07/03/2020
Exam Time	10:00 AM - 11:00 AM
Subject	CGLE Tier I

Section : **General Intelligence and Reasoning**

Q.1

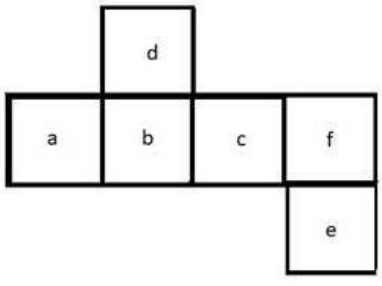

Select the box that CANNOT be formed by folding the given unfolded box.

Ans

✗ 1.
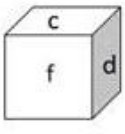

✗ 2.
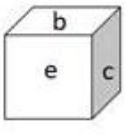

✗ 3.
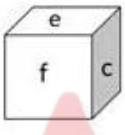

✓ 4.
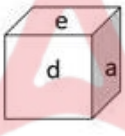

Question ID : **816161548**
Status : **Answered**
Chosen Option : **4**

Q.2 A private taxi company charges a fixed charge along with a per kilometer charge based on the distance covered. For a journey of 24 km, the charges paid are ₹368 and for a journey of 32 km, the charges paid are ₹464. How much will a person have to pay for travelling a distance of 15 km?

Ans

✗ 1. ₹180

✗ 2. ₹280

✗ 3. ₹290

✓ 4. ₹260

Question ID : **816161545**
Status : **Answered**
Chosen Option : **4**

Test Prime

ALL EXAMS, ONE SUBSCRIPTION

70,000+ Mock Tests

Personalised Report Card

Unlimited Re-Attempt

600+ Exam Covered

Previous Year Papers

500% Refund

IBPS

NABARD

INDIAN RAILWAYS

ATTEMPT FREE MOCK NOW

Adda247 GET IT ON Google Play

Q.3 Select the correct combination of mathematical signs to sequentially replace the * signs, to balance the following equation.

(14 * 9 * 6) * 15 * 8

Ans

✗ 1. −, ÷, ×, =

✗ 2. ÷, −, =, ×

✓ 3. ×, −, ÷, =

✗ 4. ×, =, ÷, −

Question ID : **816161544**
Status : **Answered**
Chosen Option : **3**

Q.4

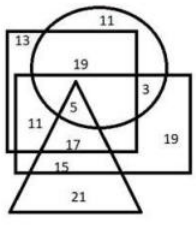

The given Venn diagram represents results of a class of students:

The triangle represents students who scored 85% and above in Maths, the circle represents students who scored 85% and above in English, the rectangle represents students who scored 85% and above in Science, and the square represents students who scored 85% and above in Social Sciences. The numbers given in the diagram represent the number of students in that particular category.

How many students scored 85% and above in all the subjects?

Ans

✗ 1. 15

✗ 2. 11

✓ 3. 5

✗ 4. 17

Question ID : **816161552**
Status : **Answered**
Chosen Option : **3**

Q.5 Which of the option figures is the exact mirror image of the given figure when the mirror is held at the right side?

BRWOQWRB

Ans

✗ 1. 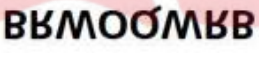

✓ 2. 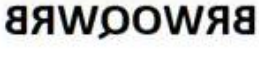

✗ 3. 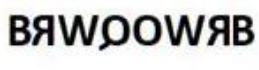

✗ 4. 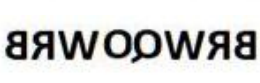

Question ID : **816161550**
Status : **Answered**
Chosen Option : **2**

Adda247 GET IT ON Google Play

Q.6

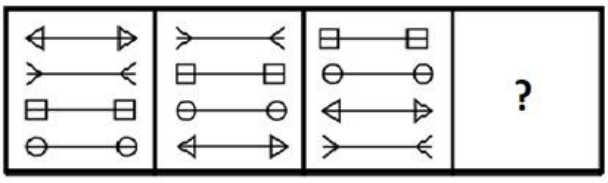

Select the figure that can replace the question mark (?) in the following series.

Ans

✗ 1.
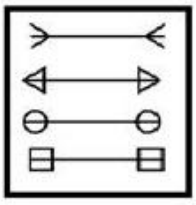

✗ 2.
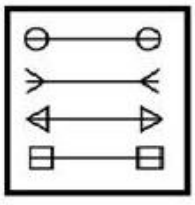

✗ 3.
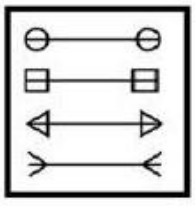

✓ 4.
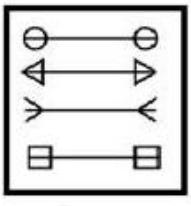

Question ID : **816161546**
Status : **Answered**
Chosen Option : **4**

Q.7 Read the given statements and conclusions carefully. Assuming that the information given in the statements is true, even if it appears to be at variance with commonly known facts, decide which of the given conclusions logically follow(s) from the statements.

Statements:

1. Some cars are buses.
2. Some buses are trucks.
3. Some trucks are scooters

Conclusions:

I. Some cars are scooters.
II. Some trucks are buses.
III. Some scooters are buses
IV. All scooters are trucks.

Ans

✗ 1. All the conclusions follow.

✗ 2. Only conclusions II and IV follow.

✗ 3. Only conclusions I and II follow.

✓ 4. Only conclusion II follows.

Question ID : **816161538**
Status : **Answered**
Chosen Option : **4**

Adda247 GET IT ON Google Play

Q.8 Select the set of letters that when sequentially placed in the blanks of the given letter series will complete the series.

p_rsqrps_pqs_qr_qrps_p_s

Ans
1. q, r, p, p, r, q
2. q, r, p, s, r, q
3. r, p, q, s, r, q
4. p, r, p, s, r, p

Question ID : **816161536**
Status : **Answered**
Chosen Option : **2**

Q.9 Four number-pairs have been given, out of which three are alike in some manner and one is different. Select the number-pair that is different.

Ans
1. 25/41 : 8
2. 16/20 : 6
3. 30/51 : 9
4. 4/5 : 3

Question ID : **816161541**
Status : **Answered**
Chosen Option : **1**

Q.10 In a certain code language, CIRCULAR is coded as 24-3-9-24-1-15-5-9. How will VERTICAL be coded as in that language?

Ans
1. 22-4-9-7-3-23-1-15
2. 5-4-9-7-3-24-5-15
3. 22-4-9-7-9-24-5-15
4. 5-2-9-7-3-24-5-15

Question ID : **816161535**
Status : **Answered**
Chosen Option : **4**

Q.11 In a certain code language, 'CREATION' is written as RCAEITNO. How will 'SEQUENCE' be written as in that language?

Ans
1. ESUQNEEC
2. ESUQENEC
3. QESEUENC
4. QESEUCNE

Question ID : **816161534**
Status : **Answered**
Chosen Option : **1**

Adda247 GET IT ON Google Play

Q.12

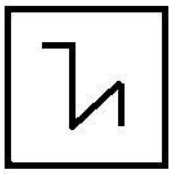

Select the option figure in which the given figure is embedded (rotation is NOT allowed).

Ans

✗ 1.

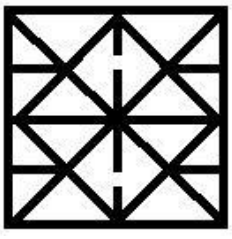

✗ 2.

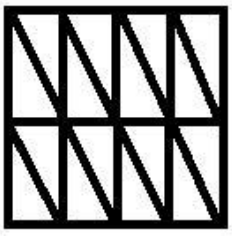

✓ 3.

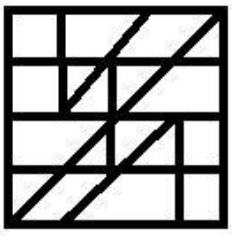

✗ 4.

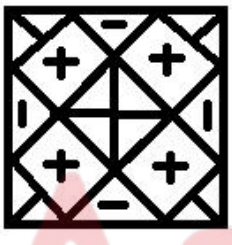

Question ID : **816161549**
Status : **Answered**
Chosen Option : **3**

Adda247 GET IT ON Google Play

Q.13

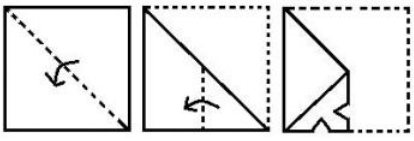

The sequence of folding a piece of paper and the manner in which the folded paper has been cut is shown in the following figures. How would this paper look when unfolded?

Ans

✔ 1.
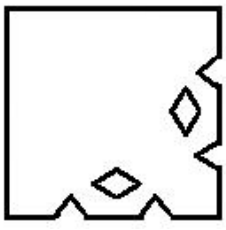

✘ 2.
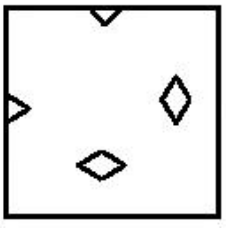

✘ 3.
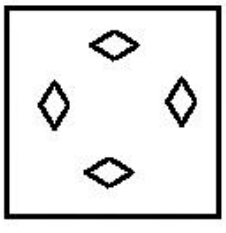

✘ 4.
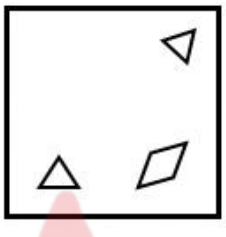

Question ID : **816161551**
Status : **Answered**
Chosen Option : **1**

Q.14 Four letter-clusters have been given, out of which three are alike in some manner, while one is different. Select the odd letter-cluster.

Ans

✘ 1. NQT

✘ 2. SVY

✘ 3. XAD

✔ 4. FIK

Question ID : **816161530**
Status : **Answered**
Chosen Option : **4**

Adda247 GET IT ON Google Play

Q.15 Select the number that can replace the question mark (?) in the following series.

17, 19, 22, 27, 34, 45, 58, ?

Ans
1. 67
2. 73
3. 75 ✔
4. 78

Question ID : **816161539**
Status : **Answered**
Chosen Option : **3**

Q.16 Study the given pattern carefully and select the number that can replace the question mark (?) in it.

29	71	67
8	11	14
4	7	?
3	6	3

Ans
1. 3
2. 5 ✔
3. 4
4. 6

Question ID : **816161543**
Status : **Answered**
Chosen Option : **2**

Q.17

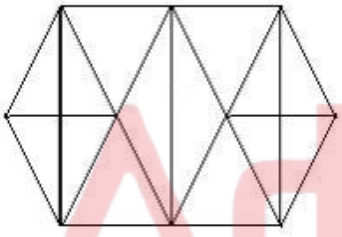

How many triangles are present in the given figure?

Ans
1. 26
2. 22
3. 28
4. 30 ✔

Question ID : **816161547**
Status : **Answered**
Chosen Option : **4**

Adda247 GET IT ON Google Play

Q.18 Select the option that is related to the third number in the same way as the second number is related to the first number and the sixth number is related to the fifth number.

6 : 16 :: 20 : ? :: 11 : 81

Ans
1. 91
2. 324 ✔
3. 361
4. 120

Question ID : **816161540**
Status : **Answered**
Chosen Option : **2**

Q.19 Select the option in which the numbers are related in the same way as are the numbers in the given set.

17 : 102 : 153

Ans
1. 13 : 78 : 108
2. 16 : 96 : 144 ✔
3. 18 : 104 : 171
4. 23 : 162 : 207

Question ID : **816161542**
Status : **Answered**
Chosen Option : **2**

Q.20 Select the letter-cluster that can replace the question mark (?) in the following series.

eBd, hXi, kTn, nPs, ?

Ans
1. Qlv
2. qKx
3. pLw
4. qLx ✔

Question ID : **816161528**
Status : **Answered**
Chosen Option : **4**

Q.21 A + B means 'A is the mother of B';

A – B means 'A is the husband of B';

A × B means 'A is son of B';

A ÷ B means 'A is the daughter of B'.

If, W × Z + Y ÷ X, then how is X related to Z?

Ans
1. Daughter
2. Wife
3. Husband ✔
4. Son

Question ID : **816161537**
Status : **Answered**
Chosen Option : **3**

Adda247 GET IT ON Google Play

Q.22 Select the option that is related to the third word in the same way as the second word is related to the first word.

Amusing : Hilarious :: Moisten : ?

Ans
✔ 1. Soak
✘ 2. Humid
✘ 3. Water
✘ 4. Dry

Question ID : **816161532**
Status : **Answered**
Chosen Option : **2**

Q.23 Arrange the following words in the order in which they appear in an English dictionary.

1. Decipher
2. Decide
3. Decline
4. Deceive
5. Decimal
6. Decision

Ans
✘ 1. 4, 3, 2, 1, 5, 6
✘ 2. 3, 5, 4, 1, 6, 2
✘ 3. 4, 5, 2, 1, 6, 3
✔ 4. 4, 2, 5, 1, 6, 3

Question ID : **816161529**
Status : **Answered**
Chosen Option : **4**

Q.24 Select the option in which the words share the same relationship as that shared by the given pair of words.

Bacteria : Illness

Ans
✘ 1. Appraisal : Performance
✔ 2. Carelessness : Errors
✘ 3. Disease : Doctor
✘ 4. Painting : Painter

Question ID : **816161533**
Status : **Answered**
Chosen Option : **2**

Q.25 Four words have been given, out of which three are alike in some manner, while one is different. Select the odd word.

Ans
✘ 1. Roar
✘ 2. Shout
✘ 3. Scream
✔ 4. Mumble

Question ID : **816161531**
Status : **Answered**
Chosen Option : **4**

Section : **General Awareness**

Adda247 GET IT ON Google Play

Q.1 Pradhan Mantri Jeevan Jyoti Bima Yojana offers a protection term insurance cover of _____ to the insurer.

Ans
✔ 1. ₹2 Lakh
✘ 2. ₹5 Lakh
✘ 3. ₹8 Lakh
✘ 4. ₹4 Lakh

www.exammix.com

Question ID : **816161556**
Status : **Answered**
Chosen Option : **2**

Q.2 Which among the following is NOT an insulator?

Ans
✔ 1. Mercury
✘ 2. Dry Paper
✘ 3. Glass
✘ 4. Ebonite

Question ID : **816161560**
Status : **Answered**
Chosen Option : **3**

Q.3 Which Indian male cricketer won the BCCI CK Nayudu Lifetime Achievement Award for the year 2019?

Ans
✔ 1. K Srikanth
✘ 2. Sachin Tendulkar
✘ 3. Rahul Dravid
✘ 4. Sunil Gavaskar

Question ID : **816161573**
Status : **Answered**
Chosen Option : **4**

Q.4 With reference to the Vedangas, which of the following terms denotes 'Ritual'?

Ans
✘ 1. Chanda
✔ 2. Kalpa
✘ 3. Vyakarana
✘ 4. Shiksha

Question ID : **816161565**
Status : **Answered**
Chosen Option : **2**

Q.5 Where is the Dharmraja Ratha monument located?

Ans
✘ 1. Suchindram
✘ 2. Kanchipuram
✔ 3. Mahabalipuram
✘ 4. Khajuraho

Question ID : **816161566**
Status : **Answered**
Chosen Option : **4**

Adda247 GET IT ON Google Play

Q.6 Who was appointed as brand ambassador of Visa - the payment technology company in 2019?

Ans
1. PT Usha
2. P.V. Sindhu
3. Dutee Chand
4. Sania Mirza

Question ID : **816161575**
Status : **Answered**
Chosen Option : **2**

Q.7 Who is the author of the book 'Wise and Otherwise: A Salute to Life'?

Ans
1. Zoya Hasan
2. Amrita Pritam
3. Sudha Murthy
4. Kiran Desai

Question ID : **816161570**
Status : **Not Answered**
Chosen Option : **--**

Q.8 Which of the following states does NOT share its boundary with Bangladesh?

Ans
1. Meghalaya
2. Tripura
3. Assam
4. Manipur

Question ID : **816161562**
Status : **Answered**
Chosen Option : **2**

Q.9 Pravasi Bharatiya Divas is celebrated on:

Ans
1. 2nd January
2. 8th January
3. 9th January
4. 1st January

Question ID : **816161576**
Status : **Answered**
Chosen Option : **2**

Q.10 The Pritzker prize is an international award given to recognise contribution in the field of _____.

Ans
1. medicine
2. literature
3. mathematics
4. architecture

Question ID : **816161569**
Status : **Answered**
Chosen Option : **2**

Adda247 GET IT ON Google Play

Q.11 Which of the following rivers forms the Dhuandhar waterfall near Jabalpur?

Ans
1. Tapi
2. Luni
3. Narmada
4. Tungabhadra

Question ID : **816161563**
Status : **Answered**
Chosen Option : **1**

Q.12 The power of a lens is –2.0 D. Here 'D' stands for:

Ans
1. dilation
2. distance
3. dioptre
4. degree

Question ID : **816161561**
Status : **Answered**
Chosen Option : **3**

Q.13 Select the correct pair of dance form and its state.

Ans
1. Padayani – Kerala
2. Dalkhai – Karnataka
3. Thang Ta – Bihar
4. Kalbelia – Himachal Pradesh

Question ID : **816161554**
Status : **Answered**
Chosen Option : **1**

Q.14 Which among the following has its refractive index closest to that of crown glass?

Ans
1. Sapphire
2. Ruby
3. Diamond
4. Canada balsam

Question ID : **816161559**
Status : **Answered**
Chosen Option : **3**

Q.15 The Indian National Congress session of September 1920 was held at _____.

Ans
1. Calcutta
2. Madras
3. Nagpur
4. Lucknow

Question ID : **816161568**
Status : **Answered**
Chosen Option : **4**

Adda247 GET IT ON Google Play

Q.16 For which game has the Father of Leander Paes been a member of the Indian National Team?

Ans
✔ 1. Hockey
✘ 2. Basketball
✘ 3. Tennis
✘ 4. Badminton

Question ID : **816161574**
Status : **Answered**
Chosen Option : **1**

Q.17 What does 'T' stand for in ATM?

Ans
✘ 1. Transfer
✘ 2. Trunk
✔ 3. Teller
✘ 4. Transaction

Question ID : **816161555**
Status : **Answered**
Chosen Option : **3**

Q.18 Which of the following pairs is CORRECT with reference to mountain passes?

Ans
✘ 1. Rohtang - Sikkim
✔ 2. Lipulekh - Uttarakhand
✘ 3. Bomdila - Himachal Pradesh
✘ 4. Nathula - Arunachal Pradesh

Question ID : **816161564**
Status : **Answered**
Chosen Option : **4**

Q.19 In which year was the first amendment to the Constitution of India made?

Ans
✘ 1. 1950
✘ 2. 1953
✔ 3. 1951
✘ 4. 1952

Question ID : **816161572**
Status : **Answered**
Chosen Option : **3**

Q.20 Which among the following is a cation?

Ans
✔ 1. Ammonium
✘ 2. Iodide
✘ 3. Fluoride
✘ 4. Chloride

Question ID : **816161557**
Status : **Answered**
Chosen Option : **1**

Adda247 GET IT ON Google Play

Q.21 Which of the following monasteries is located in Sikkim?

Ans
✔ 1. Rumtek
✘ 2. Kye
✘ 3. Hemis
✘ 4. Tabo

Question ID : **816161553**
Status : **Not Answered**
Chosen Option : **--**

Q.22 The scientific study of a cell is called:

Ans
✘ 1. taxonomy
✘ 2. physiology
✘ 3. histology
✔ 4. cytology

Question ID : **816161558**
Status : **Answered**
Chosen Option : **1**

Q.23 Which of the following Articles of the Constitution of India guarantees the Right to Freedom of Religion?

Ans
✘ 1. Articles 19-22
✘ 2. Articles 23-24
✘ 3. Articles 14-18
✔ 4. Articles 25-28

Question ID : **816161571**
Status : **Not Answered**
Chosen Option : **--**

Q.24 In December 2019, the Rohtang passageway in Himachal Pradesh was renamed as:

Ans
✔ 1. Atal Tunnel
✘ 2. Mukherjee Tunnel
✘ 3. Swaraj Tunnel
✘ 4. Bose Tunnel

Question ID : **816161577**
Status : **Answered**
Chosen Option : **1**

Q.25 The Council of Ministers during the time of Shivaji Maharaj was known as:

Ans
✔ 1. Ashta Pradhan
✘ 2. Navaratnas
✘ 3. Agraharam
✘ 4. Ashta Diggajas

Question ID : **816161567**
Status : **Answered**
Chosen Option : **1**

Section : **Quantitative Aptitude**

Adda247 GET IT ON Google Play

Q.1 The value of $\frac{1-2\sin^2\theta\cos^2\theta}{\sin^4\theta+\cos^4\theta} - 1$ is :

Ans
✗ 1. -1
✗ 2. 1
✗ 3. $-2\sin^2\theta\cos^2\theta$
✓ 4. 0

Question ID : **816161596**
Status : **Answered**
Chosen Option : **4**

Q.2 From the given table, what is the percentage of students scoring 40 or more, but less than 70.

Scores	less than 20	less than 30	less than 40	less than 50	less than 60	less than 70	less than 80
No. of students	12	19	22	31	38	46	50

Ans
✓ 1. 48%
✗ 2. 8%
✗ 3. 96%
✗ 4. 56%

Question ID : **816161601**
Status : **Answered**
Chosen Option : **1**

Q.3 The Value of $3-(9-3\times8\div2)$ is

Ans
✗ 1. -21
✓ 2. 6
✗ 3. 0
✗ 4. $\frac{21}{2}$

Question ID : **816161579**
Status : **Answered**
Chosen Option : **2**

Q.4 The coefficient of y in the expansion of $(2y-5)^3$, is:

Ans
✓ 1. 150
✗ 2. 50
✗ 3. -30
✗ 4. -150

Question ID : **816161590**
Status : **Answered**
Chosen Option : **1**

Adda247 GET IT ON Google Play

Q.5 In a school, the distribution of teachers is as follows:

Age (years)	20-25	25-30	30-35	35-40	40-45	45-50	50-55
No. of Teachers	2	3	5	2	6	7	5

The total number of teachers of age less than 40 years is:

Ans
✔ 1. 12
✘ 2. 10
✘ 3. 39
✘ 4. 18

Question ID : **816161600**
Status : **Answered**
Chosen Option : **1**

Q.6 Ten men or twelve women can finish the same work in 10 days. If 5 men and 2 women undertake the work together, how many days will they take to complete the work?

Ans
✔ 1. 15
✘ 2. 40
✘ 3. 20
✘ 4. 60

Question ID : **816161586**
Status : **Answered**
Chosen Option : **1**

Q.7 In an examination, Anita scored 31% marks and failed by 16 marks. Sunita scored 40% marks and obtained 56 marks more than those required to pass. Find the minimum marks required to pass.

Ans
✘ 1. 3116
✔ 2. 264
✘ 3. 3944
✘ 4. 7100

Question ID : **816161582**
Status : **Answered**
Chosen Option : **2**

Q.8 If the given number $925x85$ is divisible by 11, then the smallest value of x is:

Ans
✘ 1. 1
✘ 2. 2
✘ 3. 3
✔ 4. 4

Question ID : **816161578**
Status : **Answered**
Chosen Option : **4**

Adda247 GET IT ON Google Play

Q.9 Two cars A and B leave Delhi at 8:30 a.m. and at 9 a.m. for Shimla, respectively. They travel at the speeds of 40km/h and 50 km/h respectively. How many kilometres away from Delhi will the two cars be together?

Ans
1. 45 km
2. 100 km ✔
3. 200 km
4. 5 km

Question ID : **816161587**
Status : **Answered**
Chosen Option : **2**

Q.10 What is the value of $\sin 30° + \cos 30° - tan45°$?

Ans
1. $\frac{\sqrt{3}-1}{2}$ ✔
2. $\frac{\sqrt{2}+1}{\sqrt{2}}$
3. $\frac{\sqrt{3}+1}{2}$
4. $\frac{1-\sqrt{3}}{2}$

Question ID : **816161598**
Status : **Answered**
Chosen Option : **1**

Q.11 While selling an article of marked price ₹5,040 at a discount of 40%, if a trader gains 20%, then the profit in ₹ is:

Ans
1. ₹642
2. ₹504 ✔
3. ₹720
4. ₹2,520

Question ID : **816161581**
Status : **Answered**
Chosen Option : **2**

Q.12 By selling 18 table fans for ₹11,664 a man incurs a loss of 10%. How many fans should he sell for ₹17,424 to earn 10% profit?

Ans
1. 18
2. 22 ✔
3. 20
4. 23

Question ID : **816161583**
Status : **Answered**
Chosen Option : **2**

Q.13

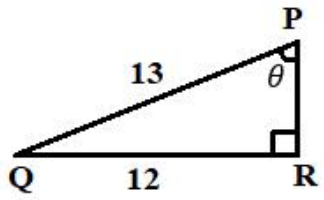

In the given figure, $\cos\theta$ is equal to:

Ans

✔ 1. $\frac{5}{13}$

✘ 2. $\frac{12}{13}$

✘ 3. $\frac{5}{12}$

✘ 4. $\frac{12}{5}$

Question ID : **816161597**
Status : **Answered**
Chosen Option : **1**

Q.14

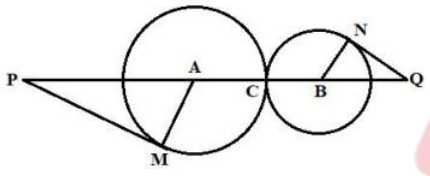

In the given figure, MP is tangent to a circle with centre A and NQ is a tangent to a circle with centre B. If MP = 15 cm, NQ = 8 cm, PA = 17 cm and BQ = 10 cm, then AB is:

Ans

✘ 1. 28 cm

✔ 2. 14 cm

✘ 3. 13.5 cm

✘ 4. 23 cm

Question ID : **816161593**
Status : **Answered**
Chosen Option : **2**

Q.15

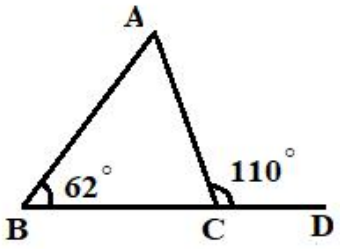

In the given figure, the measure of $\angle BAC$ is:

Ans
1. 56°
2. 62°
3. 58°
4. 48°

Question ID : **816161594**
Status : **Answered**
Chosen Option : **4**

Q.16 The simple interest on a sum of ₹50,000 at the end of two years is ₹4,000. What would be the compound interest on the same sum at the same rate for the same period?

Ans
1. ₹4,040
2. ₹4,080
3. ₹4,008
4. ₹8,000

Question ID : **816161585**
Status : **Answered**
Chosen Option : **2**

Q.17 If $1-64x^3-12x+px^2=(1-4x)^3$, then the value of p is:

Ans
1. 48
2. -12
3. -48
4. 16

Question ID : **816161591**
Status : **Answered**
Chosen Option : **1**

Q.18

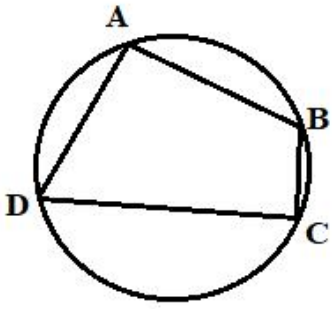

In the figure, if $\angle A = 100°$ then $\angle C = ?$

Ans
1. 50°
2. 90°
3. 80°
4. 100°

Question ID : **816161592**
Status : **Answered**
Chosen Option : **3**

Q.19 The value of $151^2 - 149^2$ is:

Ans
1. 600
2. 300
3. 2^2
4. 400

Question ID : **816161589**
Status : **Answered**
Chosen Option : **1**

Q.20

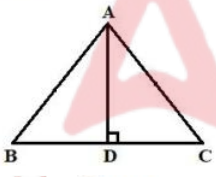

In the given figure, ΔABC is an isosceles triangle, in which AB = AC, AD ⊥ BC, BC = 6 cm and AD = 4 cm. The length of AB is:

Ans
1. 7 cm
2. 6 cm
3. 5 cm
4. 4 cm

Question ID : **816161595**
Status : **Answered**
Chosen Option : **3**

Adda247 GET IT ON Google Play

Q.21 The area of the four walls of a room having length 6 m, breadth 4 m and height 4 m, is:

Ans
1. $50\ m^2$
2. $60\ m^2$
3. $40\ m^2$
4. $80\ m^2$ ✔

Question ID : **816161588**
Status : **Answered**
Chosen Option : **4**

Q.22 If A : B = 3 : 5, and B : C = 2 : 3, then A : B : C is equal to:

Ans
1. 3 : 8 : 6
2. 3 : 7 : 3
3. 6 : 10 : 15 ✔
4. 6 : 15 : 10

Question ID : **816161584**
Status : **Answered**
Chosen Option : **3**

Q.23 Study the given table carefully and answer the question that follows.

Year	2010	2011	2012	2013	2014
Number of students that appeared for an examination	600	750	840	960	1020
Number of students passed	420	510	525	620	810
Number of students passed with distinction	120	165	210	324	450

The percentage of students who have passed with distinction in the year 2012, is:

Ans
1. 25% ✔
2. 20%
3. 22%
4. 27%

Question ID : **816161599**
Status : **Answered**
Chosen Option : **1**

Q.24 The average of five consecutive odd numbers is m. If the next three odd numbers are also included, then what is the increase in the average?

Ans
1. 3 ✔
2. 0
3. 17
4. 8

Question ID : **816161580**
Status : **Answered**
Chosen Option : **1**

Adda247 GET IT ON Google Play

Q.25 In a particular year, the number of students enrolled in different streams in a College is as follows:

Science		Arts		Commerce		Vocational	
Boys	Girls	Boys	Girls	Boys	Girls	Boys	Girls
32	18	28	45	42	42	13	30

The percentage of girl students is:

Ans
✗ 1. 46%
✗ 2. 50%
✗ 3. 135%
✓ 4. 54%

Question ID : **816161602**
Status : **Answered**
Chosen Option : **4**

Section : **English Comprehension**

Q.1 Select the most appropriate synonym of the given word.

Sacred

Ans
✓ 1. Holy
✗ 2. Scarce
✗ 3. Precious
✗ 4. Valued

Question ID : **816161617**
Status : **Answered**
Chosen Option : **1**

Q.2 Select the option that can be used as a one word substitute for the given group of words.

A game in which neither party wins

Ans
✗ 1. Quit
✓ 2. Draw
✗ 3. Flop
✗ 4. Equal

Question ID : **816161623**
Status : **Answered**
Chosen Option : **2**

Q.3 Select the correct passive form of the given sentence.

The children sang the National Anthem with great enthusiasm.

Ans
✓ 1. The National Anthem was sung with great enthusiasm by the children.
✗ 2. The National Anthem has been sung with great enthusiasm by the children.
✗ 3. The National Anthem is sung with great enthusiasm by the children.
✗ 4. The National Anthem was being sung with great enthusiasm by the children.

Question ID : **816161605**
Status : **Answered**
Chosen Option : **1**

Adda247 GET IT ON Google Play

Q.4 Select the INCORRECTLY spelt word.

Ans
1. Alien
2. Awful
3. Already
4. Accross ✔

Question ID : **816161625**
Status : **Answered**
Chosen Option : **4**

Q.5 Select the most appropriate ANTONYM of the given word.

Native

Ans
1. Urban
2. Foreign ✔
3. Rustic
4. Rural

Question ID : **816161619**
Status : **Answered**
Chosen Option : **2**

Q.6 Select the most appropriate meaning of the given idiom.

Look down upon

Ans
1. To look for something underground
2. To be full of guilt
3. To look down from a height
4. To consider someone inferior ✔

Question ID : **816161621**
Status : **Answered**
Chosen Option : **2**

Comprehension:

In the following passage some words have been deleted. Fill in the blanks with the help of the alternatives given. Select the most appropriate option for each blank.

Advertising is the promotion of goods and services. It provides an (1)_____ to the manufacturing companies to sell their (2)_____ better than their competitors. Every time we switch (3)_____ the television we find some product or the other (4)_____ pushed towards us. It cannot be denied that the (5)_____ behind commercial advertising is to increase sales and earn more profit.

SubQuestion No : 7

Q.7 Select the most appropriate option to fill in blank number (1).

Ans
1. occasion
2. excuse
3. event
4. opportunity ✔

Question ID : **816161610**
Status : **Answered**
Chosen Option : **4**

Adda247 GET IT ON Google Play

Comprehension:

In the following passage some words have been deleted. Fill in the blanks with the help of the alternatives given. Select the most appropriate option for each blank.

Advertising is the promotion of goods and services. It provides an (1)_____ to the manufacturing companies to sell their (2)_____ better than their competitors. Every time we switch (3)_____ the television we find some product or the other (4)_____ pushed towards us. It cannot be denied that the (5)_____ behind commercial advertising is to increase sales and earn more profit.

SubQuestion No : 8

Q.8 Select the most appropriate option to fill in blank number (2).

Ans

✗ 1. outcome

✓ 2. products

✗ 3. compounds

✗ 4. creation

Question ID : **816161611**
Status : **Answered**
Chosen Option : **2**

Comprehension:

In the following passage some words have been deleted. Fill in the blanks with the help of the alternatives given. Select the most appropriate option for each blank.

Advertising is the promotion of goods and services. It provides an (1)_____ to the manufacturing companies to sell their (2)_____ better than their competitors. Every time we switch (3)_____ the television we find some product or the other (4)_____ pushed towards us. It cannot be denied that the (5)_____ behind commercial advertising is to increase sales and earn more profit.

SubQuestion No : 9

Q.9 Select the most appropriate option to fill in blank number (3).

Ans

✗ 1. at

✗ 2. in

✓ 3. on

✗ 4. off

Question ID : **816161612**
Status : **Answered**
Chosen Option : **3**

Comprehension:

In the following passage some words have been deleted. Fill in the blanks with the help of the alternatives given. Select the most appropriate option for each blank.

Advertising is the promotion of goods and services. It provides an (1)_____ to the manufacturing companies to sell their (2)_____ better than their competitors. Every time we switch (3)_____ the television we find some product or the other (4)_____ pushed towards us. It cannot be denied that the (5)_____ behind commercial advertising is to increase sales and earn more profit.

SubQuestion No : 10

Q.10 Select the most appropriate option to fill in blank number (4).

Ans

✗ 1. to be

✗ 2. be

✗ 3. been

✓ 4. being

Question ID : **816161613**
Status : **Answered**
Chosen Option : **3**

Comprehension:

In the following passage some words have been deleted. Fill in the blanks with the help of the alternatives given. Select the most appropriate option for each blank.

Advertising is the promotion of goods and services. It provides an (1)_____ to the manufacturing companies to sell their (2)_____ better than their competitors. Every time we switch (3)_____ the television we find some product or the other (4)_____ pushed towards us. It cannot be denied that the (5)_____ behind commercial advertising is to increase sales and earn more profit.

SubQuestion No : 11

Q.11 Select the most appropriate option to fill in blank number (5).

Ans

✗ 1. influence

✗ 2. emotion

✓ 3. motive

✗ 4. feeling

Question ID : **816161614**
Status : **Answered**
Chosen Option : **3**

Q.12 Identify the segment in the sentence which contains the grammatical error. If there is no error, select 'No error'

He married with a rich heiress last year.

Ans

✗ 1. last year

✗ 2. He married

✓ 3. with a rich heiress

✗ 4. No error

Question ID : **816161603**
Status : **Answered**
Chosen Option : **3**

Q.13 Select the most appropriate synonym of the given word.
Weary

Ans

✗ 1. Restless

✗ 2. Lively

✗ 3. Touchy

✓ 4. Exhausted

Question ID : **816161618**
Status : **Answered**
Chosen Option : **1**

Adda247 GET IT ON Google Play

Q.14 Given below are four jumbled sentences. Out of the given options pick the one that gives their correct order.

A. While he was doing this, he missed seeing a velvet purse full of gold coins lying on the road.
B. Ramesh always worried about how he would become sick and weak in old age.
C. To try how he would cope with blindness, Ramesh started walking with his eyes closed.
D. He feared that he might even lose his sight and go blind.

Ans
1. DBAC
2. BCAD
3. BDCA
4. CABD

Question ID : **816161615**
Status : **Answered**
Chosen Option : **3**

Q.15 Select the INCORRECTLY spelt word.

Ans
1. Guidance
2. Guilty
3. Guardian
4. Guarranty

Question ID : **816161626**
Status : **Answered**
Chosen Option : **4**

Q.16 Select the most appropriate meaning of the given idiom.

Keep abreast of

Ans
1. Keep up the good work
2. Keep ahead of
3. Keep oneself updated
4. Keep a watch on

Question ID : **816161622**
Status : **Answered**
Chosen Option : **3**

Q.17 Given below are four jumbled sentences. Out of the given options pick the one that gives their correct order.

A. When a calf is born under water, the mother must get it to the surface before it drowns.
B. The young ones remain with their parents for up to fifteen years or more.
C. Often another whale assists the mother nudging the baby gently and encouraging it to swim.
D. Whales have highly developed maternal instincts.

Ans
1. DBCA
2. CBDA
3. BCAD
4. DACB

Question ID : **816161616**
Status : **Answered**
Chosen Option : **4**

Adda247 GET IT ON Google Play

Q.18 **Select the most appropriate option to substitute the underlined segment in the given sentence. If there is no need to substitute it, select No improvement.**

Mother was watching a movie when the lights <u>were going off.</u>

Ans
- ✗ 1. have gone off
- ✓ 2. went off
- ✗ 3. No improvement
- ✗ 4. going off

Question ID : **816161607**
Status : **Answered**
Chosen Option : **2**

Q.19 **Select the correct indirect form of the given sentence.**

The traveller said to a passerby, "Can you help me find my way, please?"

Ans
- ✗ 1. The traveller asked the passerby that he can kindly help him find his way.
- ✗ 2. The traveller requested to the passerby if he can help him find his way.
- ✗ 3. The traveller asked the passerby could you kindly help me find my way?
- ✓ 4. The traveller asked the passerby if he could kindly help him find his way.

Question ID : **816161606**
Status : **Answered**
Chosen Option : **4**

Q.20 **Fill in the blank with the most appropriate word.**

The minister gave an _____ that strict action would be taken against the culprits.

Ans
- ✗ 1. insurance
- ✗ 2. ambition
- ✓ 3. assurance
- ✗ 4. admission

Question ID : **816161627**
Status : **Answered**
Chosen Option : **3**

Q.21 **Fill in the blank with the most appropriate word.**

She was loved by her employees for her _____.

Ans
- ✗ 1. insolence
- ✓ 2. benevolence
- ✗ 3. condolence
- ✗ 4. malevolence

Question ID : **816161628**
Status : **Answered**
Chosen Option : **2**

Adda247 GET IT ON Google Play

Q.22 **Identify the segment in the sentence which contains the grammatical error. If there is no error, select 'No error'**

The famous author and actor are being honoured at a function today

Ans
- ✗ 1. The famous author and actor
- ✓ 2. are being honoured
- ✗ 3. at a function today
- ✗ 4. No error

Question ID : **816161604**
Status : **Answered**
Chosen Option : **2**

Q.23 **Select the most appropriate ANTONYM of the given word.**

Repulsive

Ans
- ✗ 1. Revolting
- ✗ 2. Brilliant
- ✗ 3. Hideous
- ✓ 4. Attractive

Question ID : **816161620**
Status : **Answered**
Chosen Option : **4**

Q.24 **Select the most appropriate option to substitute the underlined segment in the given sentence. If there is no need to substitute it, select No improvement.**

Scarcely had the passengers boarded the plane <u>when the captain welcomed them.</u>

Ans
- ✗ 1. than the captain welcomes them
- ✗ 2. when the captain had welcomed them
- ✗ 3. that the captain welcomed them
- ✓ 4. No improvement

Question ID : **816161608**
Status : **Answered**
Chosen Option : **4**

Q.25 **Select the option that can be used as a one word substitute for the given group of words**

That which cannot be satisfied

Ans
- ✗ 1. Insane
- ✗ 2. Ingenuous
- ✗ 3. Inapt
- ✓ 4. Insatiable

Question ID : **816161624**
Status : **Answered**
Chosen Option : **4**