Adda247 GET IT ON Google Play

CGLE- Combined Graduate Level Tier-I, 2018 Examination

Roll No.	
Registration No.	
Name	
Test Venue	
Test Time	10:00 AM - 11:00 AM
Test Date	11/06/2019

Section : **General Intelligence and Reasoning**

Q.1 Priyank is Akshay's brother. Sonia is Saksham's sister. Akshay is Sonia's son. How is Priyank related to Sonia?

Ans
✗ 1. Nephew
✗ 2. Father
✓ 3. Son
✗ 4. Brother

Question ID : **98958013833**
Status : **Answered**
Chosen Option : **3**

Q.2 At a party, the number of girls is half the number of boys. After an hour, five boys leave the party and three girls join the party. How many people were present at the party an hour before?

Ans
✗ 1. 16
✗ 2. 8
✓ 3. 24
✗ 4. 22

Question ID : **98958013841**
Status : **Not Attempted and Marked For Review**
Chosen Option : **--**

Q.3 Three of the following four words are alike in a certain way and one is different. Pick the odd word out.

Ans
✗ 1. Thorium
✗ 2. Uranium
✗ 3. Radium
✓ 4. Sodium

Question ID : **98958013827**
Status : **Answered**
Chosen Option : **4**

Q.4 Select the word pair in which the two words are related in the same way as the two words in the following word-pair.

Brass : Copper

Ans
✗ 1. Chromium : Silver
✗ 2. Bronze : Gold
✗ 3. Nickle : Iron

Test Prime

ALL EXAMS, ONE SUBSCRIPTION

70,000+ Mock Tests

Personalised Report Card

Unlimited Re-Attempt

600+ Exam Covered

Previous Year Papers

500% Refund

IBPS

NABARD

INDIAN RAILWAYS

ATTEMPT FREE MOCK NOW

Adda247 GET IT ON Google Play

✔ 4. Solder : Tin

Question ID : **98958013829**
Status : **Answered**
Chosen Option : **1**

Q.5 Find the missing number from the below options.

17	22	37
23	28	43
16	?	36

Ans
✘ 1. 12
✘ 2. 32
✔ 3. 21
✘ 4. 34

Question ID : **98958013838**
Status : **Not Answered**
Chosen Option : **--**

Q.6 **Select the terms that will replace the ? in the following series.**

Z, X, V, ?, R, P, ?

Ans
✘ 1. S, N
✘ 2. S, O
✘ 3. T, O
✔ 4. T, N

Question ID : **98958013832**
Status : **Answered**
Chosen Option : **4**

Q.7 Arrange the following words in a logical and meaningful order.

1) Write
2) Publish
3) Author
4) Reader
5) Sale

Ans
✔ 1. 3, 1, 2, 5, 4
✘ 2. 4, 3, 1, 2, 5
✘ 3. 3, 2, 1, 5, 4
✘ 4. 1, 3, 2, 5, 4

Adda247 GET IT ON Google Play

Question ID : **98958013825**
Status : **Answered**
Chosen Option : **1**

Q.8 Select the term that will come next in the following series.

OBE, PDH, QFK, RHN, ?

Ans
✗ 1. SKQ
✗ 2. RJQ
✓ 3. SJQ
✗ 4. SJP

Question ID : **98958013824**
Status : **Answered**
Chosen Option : **3**

Q.9

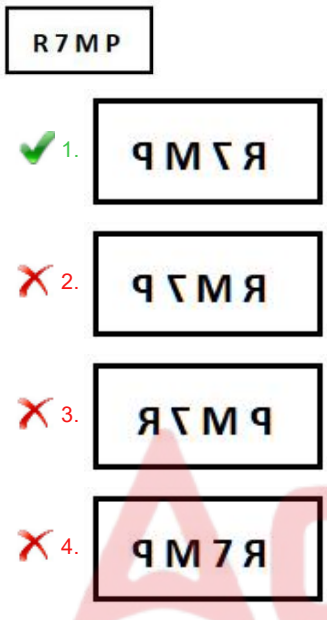

Select the correct mirror image of the given figure when the mirror is placed to the right of the figure.

Ans
✓ 1.
✗ 2.
✗ 3.
✗ 4.

Question ID : **98958013846**
Status : **Answered**
Chosen Option : **1**

Q.10 Which two signs should be interchanged in the following equation to make it correct?

$24 \div 8 - 5 \times 5 + 3 = 13$

Ans
✗ 1. × and –
✓ 2. × and +
✗ 3. ÷ and ×
✗ 4. ÷ and +

Question ID : **98958013840**
Status : **Answered**
Chosen Option : **1**

Adda247 GET IT ON Google Play

Q.11

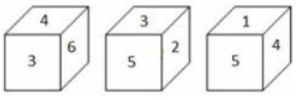

Three different positions of a dice are shown below. Which number appears on the face opposite the number 6?

Ans

✗ 1. 1

✗ 2. 2

✗ 3. 4

✓ 4. 5

Question ID : **98958013844**
Status : **Answered**
Chosen Option : **4**

Q.12 If AU = 21 and EGG = 245, then how will you code BAKE?

Ans

✗ 1. 19

✗ 2. 75

✓ 3. 110

✗ 4. 155

Question ID : **98958013831**
Status : **Answered**
Chosen Option : **3**

Q.13 'Cheerful' is related to 'Sad' in the same way as 'Generous' is related to _____.

Ans

✗ 1. Gloomy

✗ 2. Kind

✓ 3. Selfish

✗ 4. Intelligent

Question ID : **98958013828**
Status : **Answered**
Chosen Option : **3**

Q.14

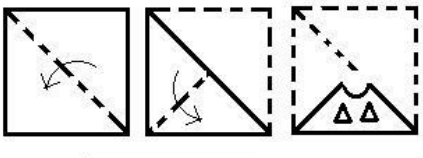

A square paper is folded and cut as shown below. How will it appear when unfolded?

Ans

✗ 1. 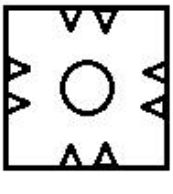

Adda247 GET IT ON Google Play

✔ 2. 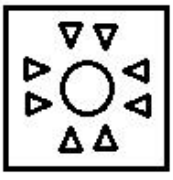

✘ 3. 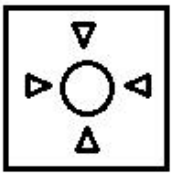

✘ 4. 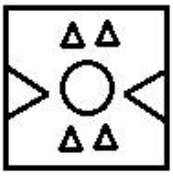

Question ID : **98958013847**
Status : **Answered**
Chosen Option : **2**

Q.15 Choose the Venn diagram from the given options which best represents the relationship amongst the following classes:

Wheat, Mustard, Cabbage

Ans

✘ 1. 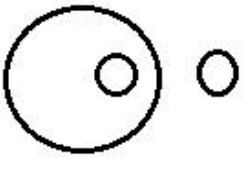

✘ 2. 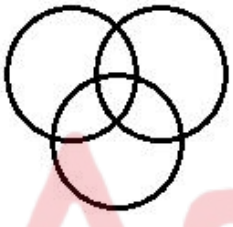

✘ 3. 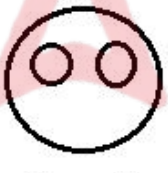

✔ 4. 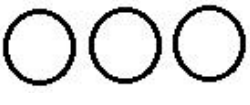

Question ID : **98958013848**
Status : **Answered**
Chosen Option : **4**

Q.16 In a code language, NEEDLE is written as MFDEKF. How will HAMMER be written in the same language?

Ans

✘ 1. GBLNFT

✘ 2. IBLNDS

✘ 3. GALNDS

✔ 4. GBLNDS

Adda247 GET IT ON Google Play

Question ID : **98958013830**
Status : **Answered**
Chosen Option : **4**

Q.17 Find the missing number from the below options.

4	3	19
6	4	40
9	9	?

Ans
✔ 1. 90
✘ 2. 80
✘ 3. 72
✘ 4. 100

Question ID : **98958013839**
Status : **Answered**
Chosen Option : **1**

Q.18 Three of the following four number-pairs are alike in a certain way and one is different. Pick the odd one out.

Ans
✘ 1. 65-101
✘ 2. 26-50
✘ 3. 17-37
✔ 4. 49-82

Question ID : **98958013837**
Status : **Not Attempted and Marked For Review**
Chosen Option : **--**

Q.19 Two statements are given, followed by two conclusions numbered I and II. Assuming the statements to be true, even if they seem to be at variance with commonly known facts, decide which of the conclusions logically follow(s) from the statements.

Statements:
All teachers are painters.
Some painters are rich.

Conclusions:
I. All painters are teachers.
II. Some rich are not painters.

Ans
✘ 1. Only conclusion II follows
✔ 2. Neither conclusion I nor II follows
✘ 3. Only conclusion I follows
✘ 4. Either conclusion I or II follows

Question ID : **98958013834**
Status : **Answered**
Chosen Option : **2**

Q.20

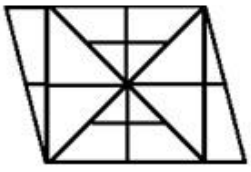

How many triangles are there in the following figure?

Ans
1. 16
2. 30
3. 32
4. 22

Question ID : **98958013843**
Status : **Not Answered**
Chosen Option : **--**

Q.21 Select the option that is related to the third number in the same way as the second number is related to the first number.

2139 : 3246 :: 4262 : _____.

Ans
1. 1461
2. 2471
3. 2371
4. 2483

Question ID : **98958013836**
Status : **Answered**
Chosen Option : **2**

Q.22 Select the term that will come next in the following series.

57, 62, 31, 36, 18, ?

Ans
1. 34
2. 23
3. 19
4. 36

Question ID : **98958013835**
Status : **Answered**
Chosen Option : **2**

Q.23 Three of the following four letter-clusters are alike in a certain way and one is different. Pick the odd one out.

Ans
1. FGE
2. NOR
3. KLJ
4. YZX

Question ID : **98958013826**
Status : **Answered**
Chosen Option : **2**

Adda247 GET IT ON Google Play

Q.24

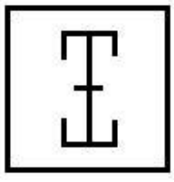

Select the figure in which the given figure is embedded.

Ans

✔ 1. 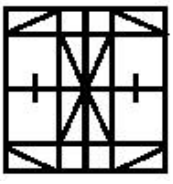

✘ 2. 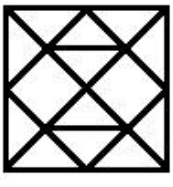

✘ 3. 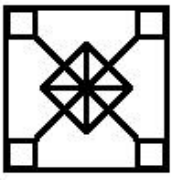

✘ 4. 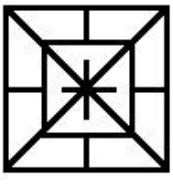

Question ID : **98958013845**
Status : **Answered**
Chosen Option : **1**

Q.25

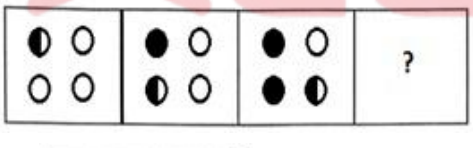

Select the figure that will come next in the following figure series.

Ans

✔ 1. 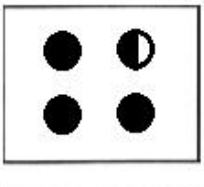

✘ 2. 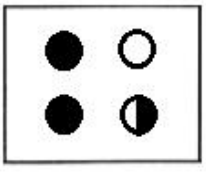

Adda247 GET IT ON Google Play

3. 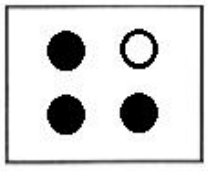

4. 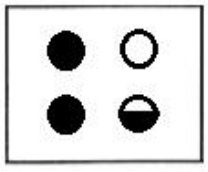

Question ID : **98958013842**
Status : **Answered**
Chosen Option : **1**

Section : **General Awareness**

Q.1 The Sepoy Mutiny in India started from _____.

Ans
1. Rajkot
2. Meerut
3. Bareilly
4. Champaran

Question ID : **98958014438**
Status : **Not Answered**
Chosen Option : **--**

Q.2 What is the term of the elected representatives of a Gram Panchayat?

Ans
1. 5 years
2. 3 years
3. 2 years
4. 4 years

Question ID : **98958014442**
Status : **Answered**
Chosen Option : **1**

Q.3 Marfati' songs are traditional folk songs of _____.

Ans
1. Afghanistan
2. Bangladesh
3. Pakistan
4. Nepal

Question ID : **98958014424**
Status : **Not Answered**
Chosen Option : **--**

Q.4 Which scientist discovered the 'Penicillin'?

Ans
1. Louis Pasteur
2. Alexander Fleming

Adda247 GET IT ON Google Play

3. Robert Koch

4. Ernst Chain

Question ID : **98958014431**
Status : **Answered**
Chosen Option : **2**

Q.5 Which of the following stars is nearest to the sun?

Ans

1. Proxima Centauri

2. Deneb

3. Sirius

4. Betelgeuse

Question ID : **98958014429**
Status : **Answered**
Chosen Option : **1**

Q.6 Name the national bird of Bhutan.

Ans

1. Magpai

2. Peacock

3. Parrot

4. Raven

Question ID : **98958014425**
Status : **Not Answered**
Chosen Option : **--**

Q.7 The term 'cherry picking' is used in which sport?

Ans

1. Table Tennis

2. Swimming

3. Basketball

4. Cricket

Question ID : **98958014444**
Status : **Answered**
Chosen Option : **1**

Q.8 Which of the following creatures is oviparous?

Ans

1. Frog

2. Rabbit

3. Mouse

4. Squirrel

Question ID : **98958014430**
Status : **Not Answered**
Chosen Option : **--**

Q.9 The summer solstice 2019 in the Northern Hemisphere will occur on _____.

Ans

1. 24th June

Adda247 GET IT ON Google Play

✔ 2. 21st June

✘ 3. 26th June

✘ 4. 20th June

Question ID : **98958014434**
Status : **Answered**
Chosen Option : **2**

Q.10 Jorwe culture' was a Chalcolithic archaeological site located in the present day Indian state of _____.

Ans

✘ 1. Assam

✔ 2. Maharashtra

✘ 3. Gujarat

✘ 4. Bihar

Question ID : **98958014436**
Status : **Not Answered**
Chosen Option : **--**

Q.11 Which of the following acids is present in ant bites?

Ans

✔ 1. Formic acid

✘ 2. Malic acid

✘ 3. Perchloric acid

✘ 4. Nitric acid

Question ID : **98958014432**
Status : **Answered**
Chosen Option : **1**

Q.12 Which of the following authors received the Jnanpith Award in 2018?

Ans

✘ 1. Arundhati Roy

✘ 2. Vikram Seth

✘ 3. Kiran Desai

✔ 4. Amitav Ghosh

Question ID : **98958014441**
Status : **Answered**
Chosen Option : **4**

Q.13 In India, 24th January is observed as which one of the following days?

Ans

✘ 1. National Farmer's Day

✔ 2. National Girl Child Day

✘ 3. National Agricultural Day

✘ 4. National Day of Elderly

Question ID : **98958014446**
Status : **Answered**
Chosen Option : **2**

Adda247 GET IT ON Google Play

Q.14 Which of the following is the smallest bird in the world?

Ans
1. Finch
2. Diamond Firetail
3. Bee Hummingbird
4. Robin

Question ID : **98958014428**
Status : **Answered**
Chosen Option : **3**

Q.15 Who among the following was named as the Chief Executive Officer of International Cricket Council (ICC) in January 2019?

Ans
1. Saurav Ganguly
2. Anurag Thakur
3. Manu Sawhney
4. N G Khaitan

Question ID : **98958014448**
Status : **Answered**
Chosen Option : **3**

Q.16 Who was the Indian Army Chief at the time of Bangladesh Liberation War?

Ans
1. Roy Bucher
2. Rob Lockhart
3. K M Cariappa
4. Sam Manekshaw

Question ID : **98958014439**
Status : **Answered**
Chosen Option : **4**

Q.17 The demand for a commodity or service which is a consequence of the demand for something else is called _____.

Ans
1. Income Demand
2. Direct Demand
3. Composite Demand
4. Derived Demand

Question ID : **98958014427**
Status : **Not Answered**
Chosen Option : **--**

Q.18 In which year was the East India Company incorporated for the exploitation of trade with East and Southeast Asia and India?

Ans
1. 1612
2. 1605
3. 1600
4. 1596

Adda247 GET IT ON Google Play

Question ID : **98958014437**
Status : **Not Answered**
Chosen Option : **--**

Q.19 Which economist gave the theory of Opportunity Cost?

Ans
✗ 1. Milton Friedman
✗ 2. Adam Smith
✗ 3. John Keynes
✓ 4. Gottfried Haberler

Question ID : **98958014426**
Status : **Not Answered**
Chosen Option : **--**

Q.20 Who among the following wrote the book 'A History of the Sikhs'?

Ans
✗ 1. Bhai Vir Singh
✓ 2. Khushwant Singh
✗ 3. Amrita Pritam
✗ 4. Gurbachan Singh Talib

Question ID : **98958014440**
Status : **Not Answered**
Chosen Option : **--**

Q.21 Vijay Hazare was a famous Indian player associated with the sport of _____.

Ans
✗ 1. Football
✓ 2. Cricket
✗ 3. Rifle Shooting
✗ 4. Boxing

Question ID : **98958014445**
Status : **Answered**
Chosen Option : **2**

Q.22 Fertile riverine alluvial soil is best suited for producing _____.

Ans
✓ 1. rice
✗ 2. tea
✗ 3. cotton
✗ 4. Corn

Question ID : **98958014433**
Status : **Answered**
Chosen Option : **3**

Q.23 The energy derived from the heat of Earth is called _____.

Ans
✓ 1. Geothermal Energy
✗ 2. Solar Energy
✗ 3. Biogas

Adda247 GET IT ON Google Play

✗ 4. Tidal Energy

Question ID : **98958014435**
Status : **Answered**
Chosen Option : **1**

Q.24 Which article of the Constitution of India talks about the provisions for impeachment of the President of India?

Ans
✗ 1. Article 51
✓ 2. Article 61
✗ 3. Article 54
✗ 4. Article 63

Question ID : **98958014443**
Status : **Answered**
Chosen Option : **2**

Q.25 Identify the foreigner who has been conferred the second highest civilian award in India, Padma Vibhushan for 'exceptional and distinguished service' in 2019.

Ans
✗ 1. John Chambers
✓ 2. Ismail Omar Guelleh
✗ 3. Pravin Gordhan
✗ 4. Kader Khan

Question ID : **98958014447**
Status : **Not Answered**
Chosen Option : **--**

Section : **Quantitative Aptitude**

Q.1 The difference between the compound interest and simple interest on ₹ x at 8.5% per annum for 2 years is ₹28.90. The value of x is:

Ans
✗ 1. 3500
✗ 2. 3800
✓ 3. 4000
✗ 4. 4500

Question ID : **98958013431**
Status : **Answered**
Chosen Option : **3**

Q.2 If $\cot\theta = \frac{3}{4}$, then $\sin\theta + \cos\theta - \tan\theta$ is equal to:

Ans
✗ 1. $-\frac{1}{20}$
✗ 2. $\frac{2}{15}$
✗ 3. $\frac{1}{20}$
✓ 4. $\frac{1}{15}$

Question ID : **98958013443**
Status : **Answered**
Chosen Option : **4**

Q.3 The following table indicates the number of students studying in three disciplines in five colleges:

Disciplines	Colleges				
	A	B	C	D	E
Science	300	350	275	400	275
Commerce	250	400	325	275	250
Economics	400	450	250	300	500

What is the ratio of the total number of students studying in the science stream to that of studying in commerce stream in all five colleges taken together?

Ans
✔ 1. 16 : 15
✘ 2. 16 : 19
✘ 3. 14 : 15
✘ 4. 19 : 15

Question ID : **98958013445**
Status : **Answered**
Chosen Option : **1**

Q.4 The following table indicates the number of students studying in three disciplines in five colleges:

Disciplines	Colleges				
	A	B	C	D	E
Science	300	350	275	400	275
Commerce	250	400	325	275	250
Economics	400	450	250	300	500

What percentage of total students are studying in the commerce stream in all five colleges together?

Ans
✘ 1. 28%
✔ 2. 30%
✘ 3. 32%
✘ 4. 33%

Question ID : **98958013447**
Status : **Answered**
Chosen Option : **2**

Q.5 If $a:b = 5:3$, then $(8a-5b):(8a+5b)$ is equal to:

Ans
✘ 1. 3 : 13
✘ 2. 2 : 5
✘ 3. 3 : 11
✔ 4. 5 : 11

Question ID : **98958013430**
Status : **Answered**
Chosen Option : **4**

Q.6 The average marks of 45 students was found to be 66. If the marks of two students were incorrectly entered as 28 and 64 instead of 82 and 46 respectively, then what is the correct average?

Ans
✘ 1. 67.2

Adda247 GET IT ON Google Play

✔ 2. 66.8
✘ 3. 66.4
✘ 4. 66.6

Question ID : **98958013426**
Status : **Answered**
Chosen Option : **2**

Q.7 If $\sqrt{x} + \frac{1}{\sqrt{x}} = \sqrt{6}$, then $x^2 + \frac{1}{x^2}$ is equal to:

Ans
✘ 1. 62
✔ 2. 14
✘ 3. 16
✘ 4. 36

Question ID : **98958013436**
Status : **Answered**
Chosen Option : **2**

Q.8 The price of sugar is increased by 22 % . A person wants to increase his expenditure by 12 % only. By what percent should he decrease his consumption, nearest to one decimal place?

Ans
✘ 1. 10%
✘ 2. 7.8%
✔ 3. 8.2%
✘ 4. 8.6%

Question ID : **98958013428**
Status : **Answered**
Chosen Option : **3**

Q.9 An article is sold for ₹657.90 after successive discounts of 15 % and 10 % . What is the marked price of the article?

Ans
✘ 1. ₹920
✔ 2. ₹860
✘ 3. ₹900
✘ 4. ₹880

Question ID : **98958013427**
Status : **Answered**
Chosen Option : **2**

Q.10 The radii of two circular faces of the frustum of a cone of height 21 cm are 3 cm and 2 cm respectively. What is the volume of the frustum of the cone in cm^3 ($\pi = \frac{22}{7}$)?

Ans
✘ 1. 154
✘ 2. 286
✘ 3. 345
✔ 4. 418

Question ID : **98958013434**

Status : **Answered**
Chosen Option : **4**

Q.11 The value of:

$$2.8 + (5.2 \div 1.3 \times 2) - 6 \times 3 \div 8 + 2$$

Ans
1. 6.45
2. 4.55
3. 8.45
4. 10.55 ✔

Question ID : **98958013425**
Status : **Answered**
Chosen Option : **4**

Q.12 The value of $\sec^2 28° - \cot^2 62° + \sin^2 60° + \text{cosec}^2 30°$ is equal to:

Ans
1. $\frac{7}{2}$
2. 3
3. $\frac{19}{4}$
4. $\frac{23}{4}$ ✔

Question ID : **98958013444**
Status : **Answered**
Chosen Option : **4**

Q.13 Two articles are sold for ₹10,005 each. On one, the seller gains 15% and on the other, he loses 13%. What is his overall gain or loss percent, correct to two decimal places?

Ans
1. 1.42% gain
2. 1.42% loss
3. 0.94% loss ✔
4. 0.94% gain

Question ID : **98958013429**
Status : **Not Answered**
Chosen Option : **--**

Q.14 In ΔABC, AD is a median and P is a point on AD such that AP : PD = 3 : 4. Then $ar(\Delta APB) : ar(\Delta ABC)$ is equal to:

Ans
1. 2 : 7
2. 3 : 4
3. 3 : 7
4. 3 : 14 ✔

Question ID : **98958013440**
Status : **Not Answered**
Chosen Option : **--**

Adda247 GET IT ON Google Play

Q.15 If $a+b+c=8$ and $ab+bc+ca=12$, then $a^3+b^3+c^3-3abc$ is equal to:

Ans
1. 192
2. 224 ✔
3. 144
4. 400

Question ID : **98958013437**
Status : **Answered**
Chosen Option : **2**

Q.16 The following table indicates the number of students studying in three disciplines in five colleges:

Disciplines	Colleges				
	A	B	C	D	E
Science	300	350	275	400	275
Commerce	250	400	325	275	250
Economics	400	450	250	300	500

If a pie-chart is drawn representing the number of students in all five colleges, what is the central angle (correct to the nearest whole number) of the sector representing the students of college B?

Ans
1. 80°
2. 82°
3. 84°
4. 86° ✔

Question ID : **98958013448**
Status : **Answered**
Chosen Option : **4**

Q.17 Chords AB and CD of a circle, when produced, meet at a point P outside the circle. If AB = 6 cm, CD = 3 cm and PD = 5 cm, then PB is equal to:

Ans
1. 6 cm
2. 6.25 cm
3. 5 cm
4. 4 cm ✔

Question ID : **98958013438**
Status : **Answered**
Chosen Option : **4**

Q.18 A is 40% more efficient than B and C is 20% less efficient than B. Working together, they can finish a task in 15 days. In how many days, will B alone complete 75% of the task?

Ans
1. 36 ✔
2. 48
3. 32
4. 44

Question ID : **98958013432**
Status : **Answered**
Chosen Option : **1**

Q.19 In a circle with centre O, AB is the diameter and CD is a chord such that ABCD is a trapezium. If $\angle BAC = 25°$, then $\angle CAD$ is equal to:

Adda247 GET IT ON Google Play

Ans
1. 45°
2. 65°
3. 40°
4. 25°

Question ID : **98958013439**
Status : **Answered**
Chosen Option : **3**

Q.20 If $\tan 4\theta = \cot(2\theta + 30°)$, then θ is equal to:

Ans
1. 15°
2. 10°
3. 20°
4. 25°

Question ID : **98958013442**
Status : **Answered**
Chosen Option : **2**

Q.21 If $a + b = 5$ and $ab = 3$, then $(a^3 + b^3)$ is equal to:

Ans
1. 70
2. 75
3. 80
4. 65

Question ID : **98958013435**
Status : **Answered**
Chosen Option : **3**

Q.22 What is the least value of x such that $517x324$ is divisible by 12?

Ans
1. 3
2. 1
3. 0
4. 2

Question ID : **98958013424**
Status : **Answered**
Chosen Option : **4**

Q.23 A train without stoppage travels with an average speed of 65 km/h and with stoppage, it travels with an average speed of 52 km/h. For how many minutes does the train stop on an average per hour?

Ans
1. 13
2. 15
3. 12
4. 14

Question ID : **98958013433**

Status : **Answered**
Chosen Option : **3**

Q.24 The following table indicates the number of students studying in three disciplines in five colleges:

Disciplines	Colleges				
	A	B	C	D	E
Science	300	350	275	400	275
Commerce	250	400	325	275	250
Economics	400	450	250	300	500

What percentage of students in college B is studying in the science stream, (correct to one decimal place)?

Ans
✗ 1. 29.4%
✓ 2. 29.2%
✗ 3. 29.6%
✗ 4. 29.8%

Question ID : **98958013446**
Status : **Answered**
Chosen Option : **2**

Q.25 $\Delta ABC \sim \Delta QRP$ and PQ = 6 cm, QR = 8 cm and PR = 10 cm. If $ar(\Delta ABC) : ar(\Delta PQR) = 1:4$, then AB is equal to:

Ans
✗ 1. 2 cm
✗ 2. 5 cm
✗ 3. 3 cm
✓ 4. 4 cm

Question ID : **98958013441**
Status : **Answered**
Chosen Option : **4**

Section : **English Comprehension**

Q.1 Select the correctly spelt word.

Ans
✓ 1. tuition
✗ 2. tution
✗ 3. tuetion
✗ 4. tuttion

Question ID : **98958012742**
Status : **Answered**
Chosen Option : **1**

Q.2 Select the most appropriate option to substitute the underlined segment in the given sentence. If no substitution is required, select No improvement.

Your coming home to dinner on time <u>should be a rule rather the exception.</u>

Ans
✗ 1. shall be a rule rather than a exception
✗ 2. No improvement
✗ 3. should be a rule rather being the exception
✓ 4. should be the rule rather than the exception

Question ID : **98958012724**
Status : **Marked For Review**
Chosen Option : **1**

Q.3 Select the correctly spelt word.

Ans
✗ 1. previledge
✗ 2. peivailege
✓ 3. privilege
✗ 4. previllage

Question ID : **98958012743**
Status : **Answered**
Chosen Option : **3**

Q.4 Select the most appropriate option to fill in the blank.

She got a lucrative job of a translator because she was _____ in French.

Ans
✗ 1. sufficient
✗ 2. efficient
✗ 3. deficient
✓ 4. proficient

Question ID : **98958012745**
Status : **Answered**
Chosen Option : **4**

Q.5 Select the most appropriate meaning of the underlined idiom in the given sentence.

True friends stay by our side <u>through thick and thin</u>.

Ans
✓ 1. under all circumstances
✗ 2. in happy moments
✗ 3. in difficult times
✗ 4. in different weathers

Question ID : **98958012738**
Status : **Answered**
Chosen Option : **1**

Q.6 Select the word which means the same as the group of words given.

One who is a great lover of books

Ans
✓ 1. bibliophile
✗ 2. xenophile
✗ 3. hemophile
✗ 4. pedophile

Question ID : **98958012741**
Status : **Answered**
Chosen Option : **1**

Q.7 Select the word which means the same as the group of words given.

A fictitious name used by an author

Ans
1. pesudonym ✔
2. homonym ✘
3. alibi ✘
4. anonymous ✘

Question ID : **98958012740**
Status : **Answered**
Chosen Option : **1**

Q.8 Select the most appropriate antonym of the given word.

ARROGANCE

Ans
1. sweetness ✘
2. humility ✔
3. superiority ✘
4. vanity ✘

Question ID : **98958012736**
Status : **Answered**
Chosen Option : **1**

Q.9 Given below are four jumbled sentences. Select the option that gives their correct order.

A. The brain is active too during sleep, sending messages for the heart to beat regularly.
B. However, the body utilizes the sleeping time effectively.
C. We spend about one third of our time sleeping.
D. It produces energy and releases hormones for repair and growth during the night.

Ans
1. CBDA ✔
2. BADC ✘
3. ABDC ✘
4. CABD ✘

Question ID : **98958012732**
Status : **Marked For Review**
Chosen Option : **4**

Q.10 Select the most appropriate option to substitute the underlined segment in the given sentence. If no substitution is required, select No improvement.

Knowing the particular things that motivate each person <u>help you add power</u> to their motivation.

Ans
1. No improvement ✘
2. help you to add power ✘
3. helps you add power ✔
4. help you adding power ✘

Question ID : **98958012725**
Status : **Answered**
Chosen Option : **2**

Q.11 Select the most appropriate option to fill in the blank.

Adda247 GET IT ON Google Play

The committee reached _____ decision regarding the appointment of the chairman.

Ans
1. a compatible
2. a unanimous
3. an exemplary
4. an agreeable

Question ID : **98958012744**
Status : **Answered**
Chosen Option : **2**

Q.12 In the sentence identify the segment which contains the grammatical error.

There isn't many rice left in the house so we must replenish our stock soon.

Ans
1. our stock soon
2. so we must replenish
3. There isn't many rice
4. left in the house

Question ID : **98958012720**
Status : **Answered**
Chosen Option : **3**

Q.13 Select the most appropriate antonym of the given word.

MEAGRE

Ans
1. plentiful
2. inadequate
3. scanty
4. premium

Question ID : **98958012737**
Status : **Answered**
Chosen Option : **1**

Q.14 Select the correct active form of the given sentence.

We will all be greatly benefitted by this scheme.

Ans
1. This scheme has greatly benefitted us all.
2. This scheme would greatly benefit we all.
3. This scheme will greatly benefit us all.
4. This scheme is going to greatly benefit us all.

Question ID : **98958012723**
Status : **Answered**
Chosen Option : **3**

Q.15 In the sentence identify the segment which contains the grammatical error.

Ten kilometres are a long distance to cover on foot for a child.

Ans
1. Ten kilometres are

Adda247 GET IT ON Google Play

2. to cover on foot
3. a long distance
4. for a child

Question ID : **98958012721**
Status : **Answered**
Chosen Option : **1**

Q.16 Select the most appropriate synonym of the given word.

PERPLEX

Ans
1. surprise
2. bewilder
3. complex
4. deceive

Question ID : **98958012735**
Status : **Not Attempted and Marked For Review**
Chosen Option : **--**

Comprehension:

In the following passage some words have been deleted. Fill in the blanks with the help of the alternatives given. Select the most appropriate option for each blank.

Leaving his car with the valet, he (1)_____ the hotel and joined the large crowd milling (2)_____ He found a badge waiting for him (3)_____ the receptionist's table and took his (4)_____ in the rear of the hall. When the place was (5)_____ the moderator welcomed the crowd.

SubQuestion No : 17

Q.17 Select the most appropriate option to fill in blank No.1.

Ans
1. accessed
2. entered
3. admitted
4. invaded

Question ID : **98958012727**
Status : **Answered**
Chosen Option : **2**

Comprehension:

In the following passage some words have been deleted. Fill in the blanks with the help of the alternatives given. Select the most appropriate option for each blank.

Leaving his car with the valet, he (1)_____ the hotel and joined the large crowd milling (2)_____ He found a badge waiting for him (3)_____ the receptionist's table and took his (4)_____ in the rear of the hall. When the place was (5)_____ the moderator welcomed the crowd.

SubQuestion No : 18

Q.18 Select the most appropriate option to fill in blank No.2.

Ans
1. about
2. aside
3. into
4. out

Adda247 GET IT ON Google Play

Question ID : **98958012728**
Status : **Not Answered**
Chosen Option : **--**

Comprehension:

In the following passage some words have been deleted. Fill in the blanks with the help of the alternatives given. Select the most appropriate option for each blank.

Leaving his car with the valet, he (1)_____ the hotel and joined the large crowd milling (2)_____ He found a badge waiting for him (3)_____ the receptionist's table and took his (4)_____ in the rear of the hall. When the place was (5)_____ the moderator welcomed the crowd.

SubQuestion No : 19

Q.19 Select the most appropriate option to fill in blank No.3.

Ans
✗ 1. over
✓ 2. at
✗ 3. in
✗ 4. by

Question ID : **98958012729**
Status : **Answered**
Chosen Option : **2**

Comprehension:

In the following passage some words have been deleted. Fill in the blanks with the help of the alternatives given. Select the most appropriate option for each blank.

Leaving his car with the valet, he (1)_____ the hotel and joined the large crowd milling (2)_____ He found a badge waiting for him (3)_____ the receptionist's table and took his (4)_____ in the rear of the hall. When the place was (5)_____ the moderator welcomed the crowd.

SubQuestion No : 20

Q.20 Select the most appropriate option to fill in blank No.4.

Ans
✗ 1. stand
✗ 2. lounge
✗ 3. couch
✓ 4. seat

Question ID : **98958012730**
Status : **Answered**
Chosen Option : **4**

Comprehension:

In the following passage some words have been deleted. Fill in the blanks with the help of the alternatives given. Select the most appropriate option for each blank.

Leaving his car with the valet, he (1)_____ the hotel and joined the large crowd milling (2)_____ He found a badge waiting for him (3)_____ the receptionist's table and took his (4)_____ in the rear of the hall. When the place was (5)_____ the moderator welcomed the crowd.

SubQuestion No : 21

Q.21 Select the most appropriate option to fill in blank No.5.

Ans
✓ 1. filled
✗ 2. completed

Adda247 GET IT ON Google Play

3. stuffed

4. empty

Question ID : **98958012731**
Status : **Answered**
Chosen Option : **1**

Q.22 Given below are four jumbled sentences. Select the option that gives their correct order.

A. But they faced grave danger if they tried to criticize these decisions.
B. The nationalists now began to openly criticize the policies of the British.
C. The freedom movement changed this situation.
D. Under colonial rule, the people had lived in fear of the British government and did not agree with many of the decisions that they took.

Ans
1. CBAD
2. DBAC
3. BADC
4. DACB ✔

Question ID : **98958012733**
Status : **Answered**
Chosen Option : **4**

Q.23 Select the most appropriate synonym of the given word.

DEFER

Ans
1. dread
2. despair
3. dictate
4. delay ✔

Question ID : **98958012734**
Status : **Answered**
Chosen Option : **4**

Q.24 Select the correct passive form of the given sentence.

The sailors had never encountered such a rough sea.

Ans
1. Such a rough sea was never encountered by the sailors.
2. Such a rough sea had never been encountered by the sailors. ✔
3. Such a rough sea has never been encountered by the sailors.
4. Such a rough sea is never encountered by the sailors.

Question ID : **98958012722**
Status : **Answered**
Chosen Option : **2**

Q.25 Select the most appropriate meaning of the underlined idiom in the given sentence.

Due to increased number of lay offs in the industry, <u>the sword of Damocles</u> is always hanging over the employees.

Ans
1. strict rules and regulations
2. an ill omen of death

Adda247 GET IT ON Google Play

3. a constant threat

4. threat of physical harm

Question ID : **98958012739**
Status : **Answered**
Chosen Option : **3**

Adda247