CGLE- Combined Graduate Level Tier-I, 2018 Examination

Roll No.	
Registration No.	
Name	
Test Venue	
Test Time	4:00 PM - 5:00 PM
Test Date	11/06/2019

Section : **General Intelligence and Reasoning**

Q.1

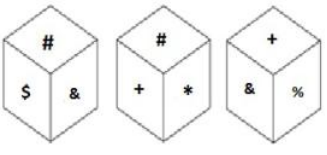

Three different positions of the same dice are shown below. Which symbol is on the face opposite the face showing'*'?

Ans

✔ 1. &

✘ 2. +

✘ 3. %

✘ 4. #

Question ID : **98958013894**
Status : **Answered**
Chosen Option : **1**

Q.2 Find the missing number from the below options.

9 25 49

6 11 13

9 16 ?

Ans

✘ 1. 18

✔ 2. 20

✘ 3. 19

✘ 4. 21

Question ID : **98958013888**
Status : **Not Answered**
Chosen Option : **--**

Q.3

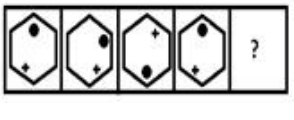

Select the figure that will come next in the following figure series.

Ans

Test Prime

ALL EXAMS, ONE SUBSCRIPTION

70,000+ Mock Tests

Personalised Report Card

Unlimited Re-Attempt

600+ Exam Covered

Previous Year Papers

500% Refund

IBPS

NABARD

INDIAN RAILWAYS

ATTEMPT FREE MOCK NOW

Adda247 GET IT ON Google Play

✗ 1. 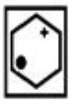

✗ 2. 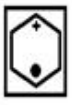

✗ 3. 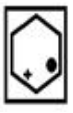

✓ 4. 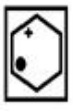

Question ID : **98958013892**
Status : **Not Answered**
Chosen Option : **--**

Q.4 'Insulin' is related to 'Hormone' in the same way as 'Pepsin' is related to '_____'.

Ans

✓ 1. Enzymes

✗ 2. Digestion

✗ 3. Stomach

✗ 4. Vitamins

Question ID : **98958013878**
Status : **Answered**
Chosen Option : **1**

Q.5 The sum of the current ages of Natasha and Krishna is 50 years. 10 years ago, Krishna was twice as old as Natasha. What is Krishna's current age?

Ans

✗ 1. 10 years

✗ 2. 20 years

✓ 3. 30 years

✗ 4. 15 years

Question ID : **98958013891**
Status : **Answered**
Chosen Option : **3**

Q.6 Three of the following four letter-clusters are alike in a certain way and one is different. Pick the odd one out.

Ans

✗ 1. PUYBD

✗ 2. JOSVX

✗ 3. EJNQS

✓ 4. TYBEG

Question ID : **98958013876**
Status : **Answered**
Chosen Option : **4**

Adda247 GET IT ON Google Play

Q.7 Find the missing number from the below options.

4	6	7
5	3	?
41	45	58

Ans
✔ 1. 3
✘ 2. 51
✘ 3. 9
✘ 4. 12

Question ID : **98958013889**
Status : **Not Answered**
Chosen Option : **--**

Q.8 **Select the number that will replace ? in the following series.**

120, 128, 144, 168, ?, 240

Ans
✔ 1. 200
✘ 2. 216
✘ 3. 208
✘ 4. 202

Question ID : **98958013885**
Status : **Answered**
Chosen Option : **1**

Q.9 Which two signs should be interchanged to make the given equation correct?

$27 \div 3 - 18 + 3 \times 2 = 18$

Ans
✔ 1. + and ÷
✘ 2. + and –
✘ 3. × and +
✘ 4. ÷ and ×

Question ID : **98958013890**
Status : **Marked For Review**
Chosen Option : **1**

Q.10 Select the word-pair in which the two words are related in the same way as the two words in the following word-pair.

Walnut : Fig

Ans
✔ 1. Raisin : Apricot
✘ 2. Turmeric : Spices
✘ 3. Almond : Dry fruits
✘ 4. Asafoetida : Cashew nuts

Adda247 GET IT ON Google Play

Question ID : **98958013879**
Status : **Marked For Review**
Chosen Option : **4**

Q.11

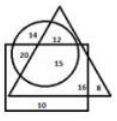

In the Venn diagram given below, the circle represents 'Ladies', the triangle represents 'Constables' and the square represents 'Married persons'. The numbers given in the diagram represents number of persons of that particular category.

How many lady constables are NOT married?

Ans
1. 15
2. 8
3. 12 ✔
4. 14

Question ID : **98958013898**
Status : **Answered**
Chosen Option : **3**

Q.12

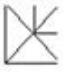

Select the figure in which the given figure is embedded. (Rotation is not allowed)

Ans
1. 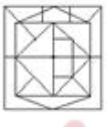
2. 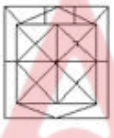
3. 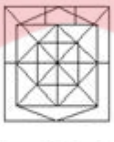 ✔
4. 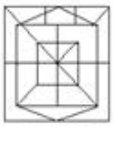

Question ID : **98958013895**
Status : **Answered**
Chosen Option : **3**

Q.13 Three of the following four number-pairs are alike in a certain way and one is different. Pick the odd one out.

Ans
1. 4 : 16
2. 14 : 196
3. 12 : 244 ✔

Adda247 GET IT ON Google Play

✗ 4. 2 : 4

Question ID : **98958013887**
Status : **Answered**
Chosen Option : **3**

Q.14

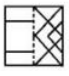

Given below is a transparent sheet of paper with a pattern on the left and right side. How will the pattern appear when the transparent sheet is folded on the dotted line?

Ans

✗ 1. 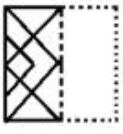

✗ 2. 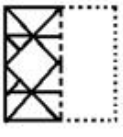

✓ 3. 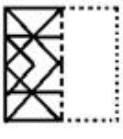

✗ 4. 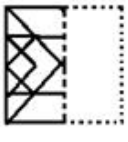

Question ID : **98958013897**
Status : **Answered**
Chosen Option : **3**

Q.15 Two statements are given, followed by three conclusions numbered I, II and III. Assuming the statements to be true, even if they seem to be at variance with commonly known facts, decide which of the conclusions logically follow(s) from the statements.

Statements:
All squirrels are lizards.
All lizards are goose.

Conclusions:
I. Some squirrels are not goose.
II. Some lizards are squirrels.
III. Some goose are squirrels.

Ans

✗ 1. Conclusions I and III follow

✗ 2. Conclusions I and II follow

✓ 3. Conclusions II and III follow

✗ 4. Conclusions I, II and III follow

Question ID : **98958013884**
Status : **Answered**
Chosen Option : **3**

Q.16 Three of the following four words are alike in a certain way and one is different. Pick the odd word out.

Ans

✗ 1. Honesty

✗ 2. Integrity

Adda247 GET IT ON Google Play

✔ 3. Hypocrisy

✘ 4. Truthfulness

Question ID : **98958013877**
Status : **Answered**
Chosen Option : **3**

Q.17 A + B means 'A is the mother of B'
A – B means 'A is the father of B'
A × B means 'A is the sister of B'
A ÷ B means 'A is the daughter of B'

If P + R × T – Q ÷ S + U, then how is S related to T?

Ans

✘ 1. Daughter

✘ 2. Mother

✘ 3. Sister

✔ 4. Wife

Question ID : **98958013883**
Status : **Answered**
Chosen Option : **4**

Q.18 In a code language, if PICTURE is coded as 16932021185 then how will FUNCTION be coded in the same language?

Ans

✘ 1. 6211432091413

✘ 2. 6211432081514

✔ 3. 6211432091514

✘ 4. 6211332091513

Question ID : **98958013881**
Status : **Marked For Review**
Chosen Option : **3**

Q.19 Select the letter cluster that will come next in the following series.
ADH, XAE, UXB, RUY, ?

Ans

✘ 1. OSV

✘ 2. PRV

✔ 3. ORV

✘ 4. ORU

Question ID : **98958013882**
Status : **Answered**
Chosen Option : **3**

Q.20 Select the term that will replace the question mark (?) in the following series.
A, G, L, ?, S, U, V

Ans

✔ 1. P

✘ 2. O

Adda247 GET IT ON Google Play

3. N

4. Q

Question ID : **98958013874**
Status : **Answered**
Chosen Option : **1**

Q.21

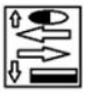

Select the correct mirror image of the given figure when a vertical mirror is placed on the right of the figure.

Ans

1. 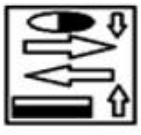

2. 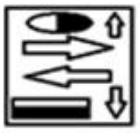

3. 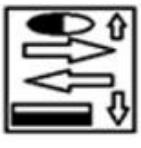

4. 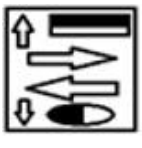

Question ID : **98958013896**
Status : **Answered**
Chosen Option : **2**

Q.22 In a code language, SELECTION is written as ESELDITNO. How will NOSTALGIA be written in the same language?

Ans

1. ONSTBGLAI
2. ONTSBGLAI
3. NOTSBLGAI
4. ONTSZGLAI

Question ID : **98958013880**
Status : **Answered**
Chosen Option : **2**

Q.23

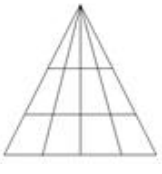

How many triangles are there in the figure given below?

Ans

1. 30
2. 24

Adda247 GET IT ON Google Play

3. 32
4. 36

Question ID : **98958013893**
Status : **Not Attempted and Marked For Review**
Chosen Option : **--**

Q.24 Select the option that is related to the third number in the same way as the second number is related to the first number.

16 : 240 :: 6 : ?

Ans
1. 25
2. 35
3. 40
4. 30 ✔

Question ID : **98958013886**
Status : **Answered**
Chosen Option : **4**

Q.25 Arrange the following words in a logical and meaningful order.

1. Kidney
2. Heart
3. Brain
4. Thyroid gland
5. Liver

Ans
1. 3, 4, 2, 1, 5
2. 3, 4, 2, 5, 1 ✔
3. 3, 2, 4, 5, 1
4. 3, 2, 4, 1, 5

Question ID : **98958013875**
Status : **Answered**
Chosen Option : **2**

Section : **General Awareness**

Q.1 The Constitution of India was amended for the first time in which year?

Ans
1. 1951 ✔
2. 1954
3. 1961
4. 1960

Question ID : **98958014492**
Status : **Marked For Review**
Chosen Option : **1**

Q.2 Which Indian author wrote the book 'The English Teacher'?

Ans
1. Ruskin Bond

Adda247 GET IT ON Google Play

2. Khushwant Singh
3. R K Narayan
4. Vikram Seth

Question ID : **98958014490**
Status : **Not Attempted and Marked For Review**
Chosen Option : **--**

Q.3 In which province of China is the Huangguoshu National Park located which houses the world's largest waterfall cluster.

Ans
1. Jiangsu
2. Shandon
3. Guizhou
4. Yunnan

Question ID : **98958014484**
Status : **Not Answered**
Chosen Option : **--**

Q.4 World Water Day' is annually celebrated on _____.

Ans
1. 22nd March
2. 2nd June
3. 13th August
4. 15th January

Question ID : **98958014496**
Status : **Answered**
Chosen Option : **1**

Q.5 In 2019, Harsh Vardhan, the union minister for Environment, Forest and Climate Change launched the India Cooling Action Plan (ICAP). On which day was ICAP released?

Ans
1. 15th February
2. 26th January
3. 27th February
4. 8th March

Question ID : **98958014497**
Status : **Not Answered**
Chosen Option : **--**

Q.6 In which part of the female flower does fertilisation take place?

Ans
1. Ovary
2. Stigma
3. Filament
4. Style

Question ID : **98958014479**
Status : **Marked For Review**

Adda247 GET IT ON Google Play

Chosen Option : **2**

Q.7 The 'Tanakh' is the sacred text of which religion/sect?

Ans
✔ 1. Judaism
✘ 2. Taoism
✘ 3. Zen Buddhism
✘ 4. Confucianism

Question ID : **98958014475**
Status : **Not Answered**
Chosen Option : **--**

Q.8 _____ became the most successful doubles player in the history of Davis Cup as on 2018.

Ans
✔ 1. Leander Paes
✘ 2. Leon Smith
✘ 3. Henri Leconte
✘ 4. Mark Woodforde

Question ID : **98958014495**
Status : **Not Answered**
Chosen Option : **--**

Q.9 Which of the following was a port city of the Indus Valley Civilization?

Ans
✘ 1. Kalibangan
✔ 2. Lothal
✘ 3. Rakhigarhi
✘ 4. Dholavira

Question ID : **98958014486**
Status : **Marked For Review**
Chosen Option : **2**

Q.10 The interest rate charged by banks on short-term loans to their largest, most secure and most creditworthy customers is called _____.

Ans
✔ 1. Prime Lending Rate
✘ 2. Amortised Rate
✘ 3. Discount Rate
✘ 4. Variable Rate

Question ID : **98958014476**
Status : **Answered**
Chosen Option : **1**

Q.11 The phrase 'Survival of the fittest' as a way of describing the mechanism of natural selection was coined by _____.

Ans
✘ 1. Louis Pasteur
✘ 2. Charles Babbage
✔ 3. Herbert Spencer

Adda247 GET IT ON Google Play

✗ 4. Marie Curie

Question ID : **98958014480**
Status : **Marked For Review**
Chosen Option : **1**

Q.12 Night Blindness is caused by the deficiency of Vitamin _____.

Ans
✗ 1. K
✓ 2. A
✗ 3. C
✗ 4. B12

Question ID : **98958014482**
Status : **Answered**
Chosen Option : **2**

Q.13 The Indus Water Treaty was signed between India and _____.

Ans
✓ 1. Pakistan
✗ 2. China
✗ 3. Afghanistan
✗ 4. Bangladesh

Question ID : **98958014498**
Status : **Marked For Review**
Chosen Option : **1**

Q.14 About 70% of the sun is made up of _____.

Ans
✓ 1. Hydrogen
✗ 2. Oxygen
✗ 3. Carbon
✗ 4. Helium

Question ID : **98958014481**
Status : **Marked For Review**
Chosen Option : **1**

Q.15 Which of the following Indian authors is one of the four screenplay writers of the movie 'Kai Po Che'?

Ans
✗ 1. Amish Tripathi
✓ 2. Chetan Bhagat
✗ 3. Ravinder Singh
✗ 4. Durjoy Datta

Question ID : **98958014491**
Status : **Answered**
Chosen Option : **2**

Q.16 When was the Constitution of Pakistan enforced?

Ans
✓ 1. 1973

Adda247 GET IT ON Google Play

2. 1947

3. 1965

4. 1952

Question ID : **98958014493**
Status : **Marked For Review**
Chosen Option : **4**

Q.17 Which one of the following is the highest altitude lake of Pakistan?

Ans

1. Rush Lake
2. Paristan Lake
3. Satpara Lake
4. Attabad Lake

Question ID : **98958014485**
Status : **Marked For Review**
Chosen Option : **3**

Q.18 Cash Reserve Ratio (CRR) is calculated as a percentage of each bank's _____.

Ans

1. rate of inflation
2. net demand and time liabilities
3. credit growth
4. savings of customers

Question ID : **98958014477**
Status : **Answered**
Chosen Option : **2**

Q.19 The former princely state of Tripura in the north-eastern part of India was ruled by _____Dynasty.

Ans

1. Haihaya
2. Manikya
3. Nagvanshi
4. Ahom

Question ID : **98958014488**
Status : **Not Answered**
Chosen Option : **--**

Q.20 _____assumed the title of 'Gangaikondachola' or the conqueror of the river Ganga.

Ans

1. Rajadhiraja Chola
2. Rajaraja Chola I
3. Rajendra Chola I
4. Vijjayalay Chola

Question ID : **98958014489**
Status : **Not Answered**
Chosen Option : **--**

Adda247 GET IT ON Google Play

Q.21 Bhavai' is a traditional dance form of _____.

Ans
✔ 1. Gujarat
✘ 2. Bihar
✘ 3. Punjab
✘ 4. Maharashtra

Question ID : **98958014474**
Status : **Marked For Review**
Chosen Option : **1**

Q.22 DNA is stored majorly in _____ of the cell.

Ans
✘ 1. golgi body
✘ 2. cytoplasm
✘ 3. plasma membrane
✔ 4. nucleus

Question ID : **98958014478**
Status : **Answered**
Chosen Option : **4**

Q.23 Who among the following is the only Indian to have won the Amateur World title in both, snooker and billiards?

Ans
✘ 1. Geet Sethi
✘ 2. Michael Ferreira
✘ 3. Subhash Agarwal
✔ 4. Pankaj Advani

Question ID : **98958014494**
Status : **Answered**
Chosen Option : **4**

Q.24 The 'Friendship Highway' is a road that connects China to _____.

Ans
✘ 1. India
✔ 2. Nepal
✘ 3. Pakistan
✘ 4. Myanmar

Question ID : **98958014483**
Status : **Answered**
Chosen Option : **3**

Q.25 In which year was the 'Battle of Goa' fought?

Ans
✔ 1. 1510
✘ 2. 1524
✘ 3. 1502
✘ 4. 1514

Question ID : **98958014487**
Status : **Not Answered**

Adda247 GET IT ON Google Play

Chosen Option : --

Section : **Quantitative Aptitude**

Q.1 The value of $\sin^2 48° + \sin^2 42° - \sec^2 30° + \tan^2 60°$ is equal to:

Ans
✔ 1. $\frac{8}{3}$
✘ 2. 2
✘ 3. $\frac{7}{3}$
✘ 4. $\frac{5}{3}$

Question ID : **98958013494**
Status : **Answered**
Chosen Option : **1**

Q.2 If a : b = 5 : 8 and c : b = 4 : 3, then a : b : c is equal to:

Ans
✘ 1. 15 : 24 : 28
✘ 2. 5 : 6 : 8
✔ 3. 15 : 24 : 32
✘ 4. 5 : 8 : 6

Question ID : **98958013480**
Status : **Answered**
Chosen Option : **3**

Q.3 The value of:

$$5.8 + (7.4 \div 3.7 \times 5) - 6 \times 2 \div 2.5$$

Ans
✘ 1. 12
✔ 2. 11
✘ 3. 10
✘ 4. 9

Question ID : **98958013475**
Status : **Answered**
Chosen Option : **2**

Q.4 A train without stoppage travels with an average speed of 80 km/h and with stoppage, it travels with an average speed of 72 km/h. For how many minutes does the train stop on an average per hour?

Ans
✘ 1. 8
✔ 2. 6
✘ 3. 7
✘ 4. 9

Adda247 GET IT ON Google Play

Question ID : **98958013483**
Status : **Not Attempted and Marked For Review**
Chosen Option : **--**

Q.5 The difference between the compound interest and simple interest on ₹x at 12% per annum for 2 years is ₹18. What is the value of x?

Ans
✔ 1. 1,250
✘ 2. 1,280
✘ 3. 1,340
✘ 4. 1,300

Question ID : **98958013481**
Status : **Answered**
Chosen Option : **1**

Q.6 The price of sugar is increased by 21%. A person wants to increase his expenditure by 12% only. By what percent, correct to one decimal place, should he reduce his consumption?

Ans
✔ 1. 7.4%
✘ 2. 7.2%
✘ 3. 7.6%
✘ 4. 7.8%

Question ID : **98958013478**
Status : **Marked For Review**
Chosen Option : **3**

Q.7 $\Delta ABC \sim \Delta QPR$ and AB = 8 cm, BC = 12 cm and AC = 6 cm. If ar(ΔABC) : ar(ΔPQR) = 16 : 25, then RQ is equal to:

Ans
✘ 1. 12.5 cm
✘ 2. 10 cm
✘ 3. 15 cm
✔ 4. 7.5 cm

Question ID : **98958013491**
Status : **Not Answered**
Chosen Option : **--**

Q.8 This table shows the number of students studying in various streams in different colleges.

Streams	College				
	A	B	C	D	E
Arts	580	460	320	470	370
Science	620	680	540	360	400
Commerce	480	520	350	520	330

The number of students in the science stream of college C is approximately what percentage of students studying in that college?

Ans
✘ 1. 42%
✘ 2. 43%
✘ 3. 44%
✔ 4. 45%

Question ID : **98958013497**
Status : **Answered**

Adda247 GET IT ON Google Play

Chosen Option : **4**

Q.9 In a class of 50 students, 46% are girls and the remaining are boys. The average of the boys' marks is 58 and that of the girls is 62. What are the average marks of the whole class?

Ans
✔ 1. 59.84
✘ 2. 60.65
✘ 3. 60.38
✘ 4. 60.12

Question ID : **98958013476**
Status : **Answered**
Chosen Option : **1**

Q.10 In ΔABC, P is a point on BC such that BP : PC = 1 : 2 and Q is the mid point of BP. Then, ar(ΔABQ) : ar(ΔABC) is equal to:

Ans
✘ 1. 1 : 3
✔ 2. 1 : 6
✘ 3. 1 : 4
✘ 4. 1 : 5

Question ID : **98958013490**
Status : **Not Answered**
Chosen Option : **--**

Q.11 If $\sec\theta = \frac{13}{5}$, then $\tan\theta - \sin\theta + \cos\theta$ is equal to:

Ans
✔ 1. $\frac{121}{65}$
✘ 2. $\frac{118}{65}$
✘ 3. $\frac{23}{13}$
✘ 4. $\frac{124}{65}$

Question ID : **98958013493**
Status : **Answered**
Chosen Option : **1**

Q.12 The radii of the two circular faces of the frustum of a cone of height 14 cm are 5 cm and 2 cm. What is its volume in cm^3? $\left(\pi = \frac{22}{7}\right)$

Ans
✔ 1. 572
✘ 2. 560
✘ 3. 520
✘ 4. 540

Question ID : **98958013484**
Status : **Answered**
Chosen Option : **1**

Adda247 GET IT ON Google Play

Q.13 A is 50% more efficient than B and C is 40% less efficient than B. Working together, they can complete a task in 10 days. In how many days will A alone complete 150% of that task?

Ans
✗ 1. 33
✗ 2. 35
✗ 3. 28
✓ 4. 31

Question ID : **98958013482**
Status : **Marked For Review**
Chosen Option : **1**

Q.14 If $a + b = 8$ and $ab = \frac{32}{3}$, then $(a^3 + b^3)$ is equal to:

Ans
✓ 1. 256
✗ 2. 128
✗ 3. 320
✗ 4. 384

Question ID : **98958013485**
Status : **Answered**
Chosen Option : **1**

Q.15 Two articles are sold for ₹2508 each. On one, there is a gain of 14% and on the other, there is a loss of 12%. What is the overall gain or loss percent to nearest one decimal place?

Ans
✗ 1. 0.7% gain
✓ 2. 0.7% loss
✗ 3. 0.5% gain
✗ 4. 0.5% loss

Question ID : **98958013479**
Status : **Marked For Review**
Chosen Option : **3**

Q.16 If $\sin 5\theta = \cos(50^\circ - 3\theta)$, then θ is equal to:

Ans
✓ 1. 20°
✗ 2. 25°
✗ 3. 30°
✗ 4. 15°

Question ID : **98958013492**
Status : **Marked For Review**
Chosen Option : **1**

Q.17 If $\sqrt{x} + \frac{1}{\sqrt{x}} = \sqrt{7}$, then $x^3 + \frac{1}{x^3}$ is equal to:

Ans
✗ 1. 140
✗ 2. 130
✗ 3. 120

Adda247 GET IT ON Google Play

✔ 4. 110

Question ID : **98958013486**
Status : **Answered**
Chosen Option : **4**

Q.18 If $a + b + c = 4$ and $ab + bc + ca = 2$, then $a^3 + b^3 + c^3 - 3abc$ is equal to:

Ans
✘ 1. 36
✘ 2. 32
✘ 3. 48
✔ 4. 40

Question ID : **98958013487**
Status : **Not Answered**
Chosen Option : **--**

Q.19 This table shows the number of students studying in various streams in different colleges.

Streams	College				
	A	B	C	D	E
Arts	580	460	320	470	370
Science	620	680	540	360	400
Commerce	480	520	350	520	330

What is the ratio of the number of students studying science in colleges A and B together to the number of students studying commerce in colleges D and E together?

Ans
✘ 1. 21 : 17
✘ 2. 23 : 15
✘ 3. 13 : 8
✔ 4. 26 : 17

Question ID : **98958013495**
Status : **Not Answered**
Chosen Option : **--**

Q.20 Two chords AB and CD of a circle intersect at a point P inside the circle. If AB = 7 cm, PC = 2 cm and AP = 4 cm, then CD is equal to:

Ans
✘ 1. 6 cm
✔ 2. 8 cm
✘ 3. 4 cm
✘ 4. 5 cm

Question ID : **98958013488**
Status : **Not Answered**
Chosen Option : **--**

Q.21

This table shows the number of students studying in various streams in different colleges.

Streams	College				
	A	B	C	D	E
Arts	580	460	320	470	370
Science	620	680	540	360	400
Commerce	480	520	350	520	330

What is the average of the number of students in the arts stream in all the colleges taken together?

Ans

✗ 1. 450

✗ 2. 470

✓ 3. 440

✗ 4. 460

Question ID : **98958013496**
Status : **Answered**
Chosen Option : **3**

Q.22 In a circle with centre O, AB is the diameter and CD is a chord such that ABCD is a trapezium. If $\angle BAC = 24°$, then $\angle CAD$ is equal to:

Ans

✗ 1. 24

✓ 2. 42

✗ 3. 36

✗ 4. 48

Question ID : **98958013489**
Status : **Not Answered**
Chosen Option : **--**

Q.23 This table shows the number of students studying in various streams in different colleges.

Streams	College				
	A	B	C	D	E
Arts	580	460	320	470	370
Science	620	680	540	360	400
Commerce	480	520	350	520	330

If the data about students of the commerce stream in all colleges is represented by a pie-chart, what is the central angle of the sector representing college D, to the nearest degree?

Ans

✗ 1. 80°

✗ 2. 82°

✗ 3. 88°

✓ 4. 85°

Question ID : **98958013498**
Status : **Answered**
Chosen Option : **2**

Q.24 For what value of x is the seven digit number $46393x8$ divisible by 11?

Ans

✗ 1. 5

✓ 2. 3

✗ 3. 2

✗ 4. 7

Adda247 GET IT ON Google Play

Question ID : **98958013474**
Status : **Answered**
Chosen Option : **2**

Q.25 An article is sold for ₹535.50 after two successive discounts of 25% and 15%. What is the marked price of the article?

Ans
✗ 1. ₹800
✗ 2. ₹830
✗ 3. ₹820
✓ 4. ₹840

Question ID : **98958013477**
Status : **Answered**
Chosen Option : **4**

Section : **English Comprehension**

Q.1 Select the most appropriate synonym of the given word.

EXALT

Ans
✗ 1. challenge
✓ 2. praise
✗ 3. condemn
✗ 4. extract

Question ID : **98958012787**
Status : **Not Answered**
Chosen Option : **--**

Q.2 Select the correct active form of the given sentence.

Superstitions are still believed in by people.

Ans
✗ 1. People have still believed in superstitions.
✗ 2. People are still believing in superstitions.
✓ 3. People still believe in superstitions.
✗ 4. People still believed in superstitions.

Question ID : **98958012775**
Status : **Answered**
Chosen Option : **3**

Q.3 Select the most appropriate meaning of the underlined idiom in the given sentence.

One must learn to prioritize in life. It never pays to <u>put the cart before the horse.</u>

Ans
✗ 1. perform many tasks simultaneously
✗ 2. postpone till the last moment
✗ 3. do things spontaneously
✓ 4. do last things first

Question ID : **98958012791**
Status : **Answered**
Chosen Option : **4**

Adda247 GET IT ON Google Play

Q.4 Select the correct passive form of the given sentence

It is time to serve dinner.

Ans
1. It is time so dinner should be served.
2. It is dinner serving time.
3. It is time for dinner to be served.
4. It is time that dinner is serve.

Question ID : **98958012774**
Status : **Answered**
Chosen Option : **3**

Q.5 Select the most appropriate meaning of the underlined idiom in the given sentence.

His success at such a young age <u>speaks volumes</u> for his talent.

Ans
1. gives enough proof
2. boasts a lot
3. publically announces
4. showers praise

Question ID : **98958012790**
Status : **Answered**
Chosen Option : **1**

Q.6 Select the most appropriate option to fill in the blank.

We should never _____ with the rules of driving.

Ans
1. trifle
2. temper
3. reckon
4. tamper

Question ID : **98958012796**
Status : **Answered**
Chosen Option : **2**

Comprehension:

In the following passage some words have been deleted. Fill in the blanks with the help of the alternatives given. Select the most appropriate option for each blank.

The Bhopal gas tragedy has been described as the world's (1)_____ industrial disaster. Forty two tonnes of methyl isocyanate (2)_____ from the steel containers (3)_____ the Union Carbide factory and released a cloud of (4)_____ gas.It left a legacy of instant and (5)_____ death.

SubQuestion No : 7

Q.7 Select the most appropriate option to fill in blank No.1

Ans
1. bad
2. worst
3. worse
4. best

Question ID : **98958012779**

Adda247 GET IT ON Google Play

Status : **Answered**
Chosen Option : **2**

Comprehension:

In the following passage some words have been deleted. Fill in the blanks with the help of the alternatives given. Select the most appropriate option for each blank.

The Bhopal gas tragedy has been described as the world's (1)_____ industrial disaster. Forty two tonnes of methyl isocyanate (2)_____ from the steel containers (3)_____ the Union Carbide factory and released a cloud of (4)_____ gas.It left a legacy of instant and (5)_____ death.

SubQuestion No : 8

Q.8 Select the most appropriate option to fill in blank No.2

Ans
✗ 1. flowed
✗ 2. released
✗ 3. emitted
✓ 4. leaked

Question ID : **98958012780**
Status : **Answered**
Chosen Option : **4**

Comprehension:

In the following passage some words have been deleted. Fill in the blanks with the help of the alternatives given. Select the most appropriate option for each blank.

The Bhopal gas tragedy has been described as the world's (1)_____ industrial disaster. Forty two tonnes of methyl isocyanate (2)_____ from the steel containers (3)_____ the Union Carbide factory and released a cloud of (4)_____ gas.It left a legacy of instant and (5)_____ death.

SubQuestion No : 9

Q.9 Select the most appropriate option to fill in blank No.3

Ans
✗ 1. across
✓ 2. at
✗ 3. beside
✗ 4. along

Question ID : **98958012781**
Status : **Marked For Review**
Chosen Option : **2**

Comprehension:

In the following passage some words have been deleted. Fill in the blanks with the help of the alternatives given. Select the most appropriate option for each blank.

The Bhopal gas tragedy has been described as the world's (1)_____ industrial disaster. Forty two tonnes of methyl isocyanate (2)_____ from the steel containers (3)_____ the Union Carbide factory and released a cloud of (4)_____ gas.It left a legacy of instant and (5)_____ death.

SubQuestion No : 10

Q.10 Select the most appropriate option to fill in blank No.4

Ans
✗ 1. merciless
✓ 2. deathly
✗ 3. incurable
✗ 4. abominable

Adda247 GET IT ON Google Play

Question ID : **98958012782**
Status : **Answered**
Chosen Option : **2**

Comprehension:

In the following passage some words have been deleted. Fill in the blanks with the help of the alternatives given. Select the most appropriate option for each blank.

The Bhopal gas tragedy has been described as the world's (1)_____ industrial disaster. Forty two tonnes of methyl isocyanate (2)_____ from the steel containers (3)_____ the Union Carbide factory and released a cloud of (4)_____ gas.It left a legacy of instant and (5)_____ death.

SubQuestion No : 11

Q.11 Select the most appropriate option to fill in blank No.5

Ans
✗ 1. averted
✗ 2. detained
✗ 3. momentary
✓ 4. deferred

Question ID : **98958012783**
Status : **Answered**
Chosen Option : **3**

Q.12 Given below are four jumbled sentences. Select the option that gives their correct order.

A. The first of these states that the only way to have a friend is to be one.
B. Like all relationships, it is also governed by some well-defined principles.
C. Friendship is one of the most coveted relationships on earth.
D. Thus, one must be reliable as a friend to expect reliability in others.

Ans
✗ 1. ACBD
✓ 2. CBAD
✗ 3. BDAC
✗ 4. CDBA

Question ID : **98958012784**
Status : **Answered**
Chosen Option : **2**

Q.13 Select the most appropriate option to substitute the underlined segment in the given sentence. If no substitution is required, select No improvement.

She was <u>so tired to work</u> any longer.

Ans
✓ 1. too tired to work
✗ 2. so tiring to work
✗ 3. No improvement
✗ 4. so tired to not work

Question ID : **98958012776**
Status : **Answered**
Chosen Option : **1**

Q.14 Select the word which means the same as the group of words given.

That which cannot be satisfied

Adda247 GET IT ON Google Play

Ans
1. incredible
2. improbable
3. impossible
4. insatiable

Question ID : **98958012792**
Status : **Answered**
Chosen Option : **4**

Q.15 In the sentence identify the segment which contains the grammatical error.

The child along with his parents were waiting for the programme to begin.

Ans
1. along with his parents
2. were waiting for the
3. The child
4. programme to begin

Question ID : **98958012773**
Status : **Marked For Review**
Chosen Option : **2**

Q.16 Given below are four jumbled sentences. Select the option that gives their correct order.

A. But that is for an emotional reason.
B. Learning our mother tongue is important and everyone should start there.
C. This is because proficiency in the language can lead to better opportunities.
D. Learning English, however, is important for practical reasons.

Ans
1. DBAC
2. DACB
3. BDCA
4. BADC

Question ID : **98958012785**
Status : **Not Answered**
Chosen Option : **--**

Q.17 Select the most appropriate antonym of the given word.

EXTRAVAGANT

Ans
1. generous
2. deficit
3. pauper
4. thrifty

Question ID : **98958012789**
Status : **Answered**
Chosen Option : **2**

Q.18 Select the most appropriate option to substitute the underlined segment in the given sentence. If no substitution is required, select No improvement.

He made a desperate <u>but also partial successful effort</u> to change the ghastly topic.

Ans

Adda247 GET IT ON Google Play

1. yet also partial successful effort
2. but partially successful effort
3. No improvement
4. though part successful effort

Question ID : **98958012777**
Status : **Answered**
Chosen Option : **2**

Q.19 Select the word which means the same as the group of words given.

The act of looking back on past time

Ans
1. retrospection
2. inspection
3. circumspection
4. introspection

Question ID : **98958012793**
Status : **Answered**
Chosen Option : **1**

Q.20 Select the most appropriate option to fill in the blank.

The accident victim _____ to his injuries before he could be taken to the hospital.

Ans
1. surrendered
2. submitted
3. succumbed
4. subscribed

Question ID : **98958012797**
Status : **Answered**
Chosen Option : **3**

Q.21 In the sentence identify the segment which contains the grammatical error.

He is more smarter than his brother though he does not earn much money.

Ans
1. than his brother
2. He is more smarter
3. much money
4. though he does not earn

Question ID : **98958012772**
Status : **Answered**
Chosen Option : **2**

Q.22 Select the most appropriate synonym of the given word.

CONCISE

Ans
1. brief
2. detailed
3. complex

Adda247 GET IT ON Google Play

4. lengthy

Question ID : **98958012786**
Status : **Answered**
Chosen Option : **1**

Q.23 Select the correctly spelt word.

Ans
1. manipulete
2. manipulate
3. menipulate
4. manepulate

Question ID : **98958012795**
Status : **Answered**
Chosen Option : **2**

Q.24 Select the correctly spelt word.

Ans
1. argeument
2. argument
3. arguemant
4. arguement

Question ID : **98958012794**
Status : **Answered**
Chosen Option : **2**

Q.25 Select the most appropriate antonym of the given word.

VIGILANT

Ans
1. careful
2. careless
3. visible
4. elusive

Question ID : **98958012788**
Status : **Answered**
Chosen Option : **2**