CGLE- Combined Graduate Level Tier-I, 2018 Examination

Roll No.	
Registration No.	
Name	
Test Venue	
Test Time	1:00 PM - 2:00 PM
Test Date	13/06/2019

Section : **General Intelligence and Reasoning**

Q.1 Select the missing number from the given options.

36	52	86
28	40	12
32	46	?

Ans
1. 43
2. 53
3. 49 ✔
4. 51

Question ID : **98958014013**
Status : **Not Answered**
Chosen Option : **--**

Q.2 'A + B' means 'A is the sister of B'
'A – B' means 'A is the daughter of B'
'A × B' means 'A is the brother of B'
'A ÷ B' means 'A is the husband of B'

If V + U × Q – T ÷ R + P × S, then how is P related to V?

Ans
1. Paternal uncle
2. Maternal aunt
3. Maternal uncle ✔
4. Paternal aunt

Question ID : **98958014008**
Status : **Answered**
Chosen Option : **3**

Q.3

Test Prime

ALL EXAMS, ONE SUBSCRIPTION

70,000+ Mock Tests

Personalised Report Card

Unlimited Re-Attempt

600+ Exam Covered

Previous Year Papers

500% Refund

IBPS

NABARD

INDIAN RAILWAYS

ATTEMPT FREE MOCK NOW

Two statements are given followed by three conclusions numbered I, II and III. Assuming the statements to be true, even if they seem to be at variance with commonly known facts, decide which of the conclusions logically follow(s) from the statements.

Statements:
All utensils are spoons.
All bowls are spoons.

Conclusions:
I. No utensil is a bowl.
II. Some utensils are bowls.
III. No spoon is a utensil.

Ans

✗ 1. Only conclusions I follows

✗ 2. Conclusions I and III follow

✓ 3. Either conclusion I or II follows

✗ 4. Only conclusion III follows

Question ID : **98958014009**
Status : **Answered**
Chosen Option : **3**

Q.4

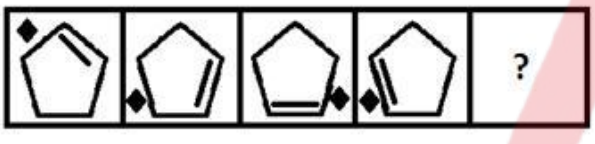

Select the figure that will come next in the following figure series.

Ans

✓ 1. 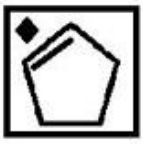

✗ 2. 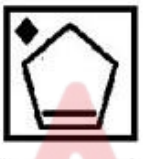

✗ 3. 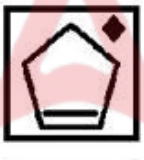

✗ 4. 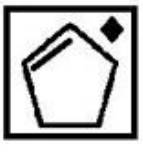

Question ID : **98958014017**
Status : **Answered**
Chosen Option : **1**

Q.5

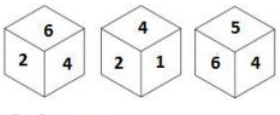

Three different positions of the same dice are shown here. Which number is on the face opposite the face showing '5'?

Ans

✗ 1. 1

✗ 2. 3

Adda247 GET IT ON Google Play

✔ 3. 2

✘ 4. 6

Question ID : **98958014019**
Status : **Answered**
Chosen Option : **2**

Q.6

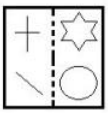

Given below is a transparent sheet of paper with some patterns drawn on it. How would the transparent sheet look when it is folded on the dotted line?

Ans

✘ 1. 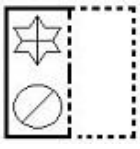

✘ 2. 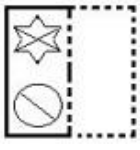

✔ 3. 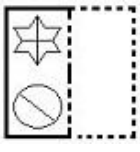

✘ 4. 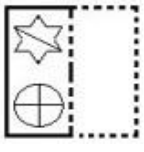

Question ID : **98958014022**
Status : **Answered**
Chosen Option : **3**

Q.7 Select the option that is related to the third number in the same way as the second number is related to the first number.

12 : 192 :: 15 : ?

Ans

✘ 1. 245

✔ 2. 240

✘ 3. 225

✘ 4. 250

Question ID : **98958014011**
Status : **Answered**
Chosen Option : **2**

Q.8 The sum of the current ages of Shipra and Malini is 65 years. After 5 years, Shipra's age will be 15 years more than Malini's age. What is Malini's current age?

Ans

✔ 1. 25 years

✘ 2. 30 years

✘ 3. 15 years

✘ 4. 20 years

Question ID : **98958014016**
Status : **Answered**
Chosen Option : **1**

Q.9 Select the term that will come next in the following series.

114, 127, 153, 192, 244, ?

Ans
✔ 1. 309
✘ 2. 361
✘ 3. 344
✘ 4. 284

Question ID : **98958014010**
Status : **Answered**
Chosen Option : **1**

Q.10

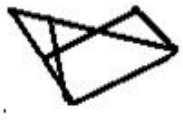

Select the figure in which the given figure is embedded.
(Rotation is not allowed)

Ans

✘ 1.
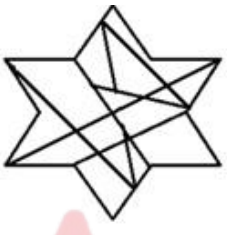

✘ 2.
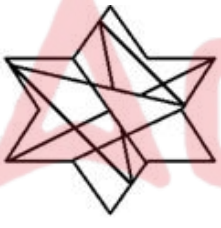

✘ 3.
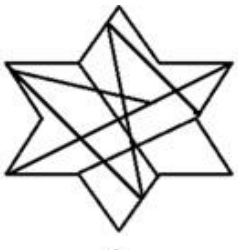

✔ 4.
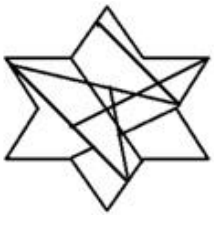

Question ID : **98958014020**
Status : **Answered**

Adda247 GET IT ON Google Play

Chosen Option : **4**

Q.11 Arrange the following words in a logical and meaningful order.

1. Wrist
2. Nails
3. Shoulder
4. Elbow
5. Palm
6. Fingers

Ans
✗ 1. 3, 5, 1, 4, 6, 2
✓ 2. 3, 4, 1, 5, 6, 2
✗ 3. 3, 4, 1, 2, 5, 6
✗ 4. 3, 1, 4, 2, 5, 6

Question ID : **98958014000**
Status : **Answered**
Chosen Option : **2**

Q.12 Select the word-pair in which the two words are related in the same way as the two words in the following word-pair.

Dirty : Filthy

Ans
✗ 1. Perfect : Unique
✓ 2. Shy : Timid
✗ 3. Cute : Child
✗ 4. Bright : Sunlight

Question ID : **98958014004**
Status : **Answered**
Chosen Option : **4**

Q.13 In a code language, TROPICAL is written as PORTLACI. How will DISTANCE be written in that language?

Ans
✗ 1. ISTSNAEF
✓ 2. TSIDECNA
✗ 3. TSIDECAN
✗ 4. STIDECNA

Question ID : **98958014005**
Status : **Answered**
Chosen Option : **2**

Q.14 Select the term that will come next in the following series.

DGJ, BDN, ZAR, XXV, ?

Ans
✓ 1. VUZ
✗ 2. UUZ
✗ 3. VUY
✗ 4. VTZ

Question ID : **98958014007**
Status : **Answered**
Chosen Option : **3**

Q.15 Three of the following four number-pairs are alike in a certain way and one is different. Pick the odd pair out.

Ans
✗ 1. 4 : 27
✓ 2. 49 : 218
✗ 3. 16 : 125
✗ 4. 9 : 64

Question ID : **98958014012**
Status : **Answered**
Chosen Option : **2**

Q.16 'Heart' is related to 'Circulation' in the same way as 'Kidney' is related to '_____'.

Ans
✗ 1. Reproduction
✗ 2. Respiration
✗ 3. Energy Production
✓ 4. Excretion

Question ID : **98958014003**
Status : **Answered**
Chosen Option : **4**

Q.17 Select the term that will come next in the following series.

M, E, P, H, S, ?, V, N

Ans
✗ 1. U
✓ 2. K
✗ 3. M
✗ 4. J

Question ID : **98958013999**
Status : **Answered**
Chosen Option : **1**

Q.18

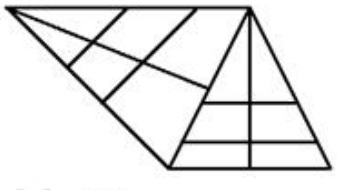

How many triangles are there in the following figure?

Ans
✗ 1. 20
✓ 2. 18
✗ 3. 16

Adda247 GET IT ON Google Play

✗ 4. 22

Question ID : **98958014018**
Status : **Answered**
Chosen Option : **2**

Q.19 Which two signs should be interchanged to make the following equation correct?

$5 + 16 - 4 \times 14 \div 2 = 59$

Ans
✗ 1. × and +
✗ 2. ÷ and ×
✗ 3. + and –
✓ 4. ÷ and –

Question ID : **98958014015**
Status : **Answered**
Chosen Option : **4**

Q.20 In a code language, if LAMINATE is coded as 121139141205, then how will SYSTEMIC be coded in the same language?

Ans
✓ 1. 1925192051393
✗ 2. 1925192051493
✗ 3. 1825182051393
✗ 4. 1925192051383

Question ID : **98958014006**
Status : **Answered**
Chosen Option : **1**

Q.21

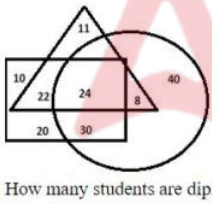

In the Venn diagram shown here, the triangle represents 'students', the circle represents 'diploma holders' and the quadrilateral represents 'graduates'. The numbers given in the diagram represents number of persons of that particular category.

How many students are diploma holders but NOT graduates?

Ans
✓ 1. 8
✗ 2. 11
✗ 3. 40
✗ 4. 30

Question ID : **98958014023**
Status : **Answered**
Chosen Option : **1**

Q.22 Three of the following four letter-clusters are alike in a certain way and one is different. Pick the odd one out.

Ans
✓ 1. RVZDG
✗ 2. DHLPT

Adda247 GET IT ON Google Play

3. UYCGK

4. AEIMQ

Question ID : **98958014001**
Status : **Answered**
Chosen Option : **1**

Q.23

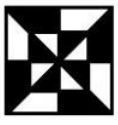

Select the correct mirror image of the given figure when the mirror is placed to the right of the figure.

Ans

1. 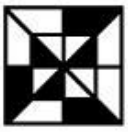

2. 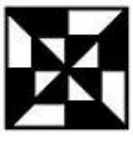

3. 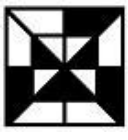

4. 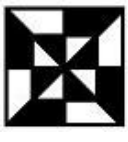

Question ID : **98958014021**
Status : **Answered**
Chosen Option : **4**

Q.24 Three of the following four words are alike in a certain way and one is different. Pick the odd word out.

Ans

1. Indigo
2. Silver
3. Orange
4. Violet

Question ID : **98958014002**
Status : **Answered**
Chosen Option : **2**

Q.25 Select the missing number from the given options.

2	3	5
125	343	216
3	4	?

Ans
1. 2
2. 1
3. 4
4. 3

Question ID : **98958014014**
Status : **Answered**
Chosen Option : **2**

Section : **General Awareness**

Q.1 Chepu is a unique cultural symbol of _____.

Ans
1. Bhutan
2. Myanmar (Burma)
3. China
4. Nepal

Question ID : **98958014599**
Status : **Not Answered**
Chosen Option : **--**

Q.2 Who among the following is/was the longest serving governor of an Indian state?

Ans
1. Lakshmi Kant Jha
2. Padmaja Naidu
3. N D Tiwari
4. Sarojini Naidu

Question ID : **98958014618**
Status : **Not Answered**
Chosen Option : **--**

Q.3 In which part of the body is blood produced?

Ans
1. Bone Marrow
2. Lungs
3. Brain
4. Heart

Question ID : **98958014604**
Status : **Answered**
Chosen Option : **1**

Q.4 In which year was the Battle of Saragarhi fought?

Ans
1. 1867
2. 1897
3. 1854
4. 1878

Question ID : **98958014612**
Status : **Not Answered**

Adda247 GET IT ON Google Play

Chosen Option : --

Q.5 As of April 2019 who is longest serving chief minister of an Indian state?

Ans
1. Jyoti Basu ✗
2. Sheila Dixit ✗
3. Jayalalitha ✗
4. Pawan Chamling ✓

Question ID : **98958014615**
Status : **Answered**
Chosen Option : **4**

Q.6 Byopa is a traditional headgear of tribes belonging to _____.

Ans
1. Jharkhand ✗
2. Arunachal Pradesh ✓
3. Kerala ✗
4. Goa ✗

Question ID : **98958014600**
Status : **Not Answered**
Chosen Option : **--**

Q.7 Identify the part of brain that controls the maintenance of posture, balance and equilibrium.

Ans
1. Diencephalon ✗
2. Brainstem ✗
3. Cerebrum ✗
4. Cerebellum ✓

Question ID : **98958014603**
Status : **Answered**
Chosen Option : **4**

Q.8 In December 2018, Havelock Island was renamed as _____.

Ans
1. Swaheed Dweep ✗
2. Swaraj Dweep ✓
3. Netaji Subhash Bose Island ✗
4. Veer Savarkar Island ✗

Question ID : **98958014623**
Status : **Not Answered**
Chosen Option : **--**

Q.9 Which of the following is the national sport of Bangladesh?

Ans
1. Kabaddi ✓
2. Kho Kho ✗
3. Cricket ✗
4. Boxing ✗

Adda247 GET IT ON Google Play

Question ID : **98958014619**
Status : **Marked For Review**
Chosen Option : **3**

Q.10 Wind turbines convert _____ energy into mechanical power.

Ans
✗ 1. chemical
✗ 2. nuclear
✗ 3. gravitational
✓ 4. kinetic

Question ID : **98958014605**
Status : **Answered**
Chosen Option : **4**

Q.11 Which of the following is the largest container port of India?

Ans
✓ 1. Jawaharlal Nehru Port
✗ 2. Ennore Port
✗ 3. Chhatrapati Shivaji Port
✗ 4. Paradip Port

Question ID : **98958014609**
Status : **Not Attempted and Marked For Review**
Chosen Option : **--**

Q.12 Which theory in economics proposes that countries export what they can most efficiently and plentifully produce?

Ans
✗ 1. Solow-Swan Model
✓ 2. Heckscher-Ohlin Model
✗ 3. Input-Output Model
✗ 4. Cournot Competition

Question ID : **98958014601**
Status : **Not Answered**
Chosen Option : **--**

Q.13 Who is the author of the book The Buddha and His Dhamma?

Ans
✗ 1. Jawaharlal Nehru
✓ 2. B R Ambedkar
✗ 3. Rajmohan Gandhi
✗ 4. Sarojini Naidu

Question ID : **98958014616**
Status : **Not Answered**
Chosen Option : **--**

Q.14 Name the comprehensive pension management system developed by the Department of Telecom in December 2018.

Ans
✗ 1. ACHARAN
✓ 2. SAMPANN

Adda247 GET IT ON Google Play

3. SAMADHAN

4. VIGYAN

Question ID : **98958014621**
Status : **Not Answered**
Chosen Option : **--**

Q.15 With which sport is the term bleeder associated?

Ans
1. Swimming
2. Volleyball
3. Cricket
4. Boxing ✔

Question ID : **98958014620**
Status : **Answered**
Chosen Option : **4**

Q.16 What was the theme of World AIDS Day 2018?

Ans
1. Check Yourself
2. Save Yourself
3. Know your Status ✔
4. We Shall Overcome

Question ID : **98958014622**
Status : **Not Answered**
Chosen Option : **--**

Q.17 Which theory is used to make long-run predictions about exchange rates in a flexible exchange rate system?

Ans
1. Purchasing Power Parity Theory ✔
2. Balance of Payment Theory
3. Interest Rate Approach
4. Portfolio Balance Approach

Question ID : **98958014602**
Status : **Not Answered**
Chosen Option : **--**

Q.18 The study of insects is called _____.

Ans
1. Ornithology
2. Anthropology
3. Geology
4. Entomology ✔

Question ID : **98958014606**
Status : **Answered**
Chosen Option : **4**

Q.19 In which medical condition is the eye's optic nerve damaged and the condition worsens over time?

Ans
1. Cataract
2. Dry Eye
3. Age-related Macular Degeneration (AMD)
4. Glaucoma

Question ID : **98958014607**
Status : **Not Answered**
Chosen Option : **--**

Q.20 Who was the first Russian prime minister to visit independent India?

Ans
1. Nikolai Bulganin
2. Mikhail Gorbachev
3. Boris Yeltsin
4. Vladimir Putin

Question ID : **98958014614**
Status : **Not Answered**
Chosen Option : **--**

Q.21 How many sessions of the Lok Sabha are normally held in a year?

Ans
1. 7
2. 5
3. 3
4. 2

Question ID : **98958014617**
Status : **Not Answered**
Chosen Option : **--**

Q.22 Which state of India was ruled by the Ahom Dynasty?

Ans
1. Karnataka
2. Assam
3. Rajasthan
4. Odisha

Question ID : **98958014611**
Status : **Not Answered**
Chosen Option : **--**

Q.23 Which was the wettest place in India in 2018 as per the India Meteorological Department (IMD)?

Ans
1. Cherrapunji
2. Mawsynram
3. Mahabaleshwar
4. Ooty

Question ID : **98958014610**
Status : **Answered**
Chosen Option : **2**

Adda247 GET IT ON Google Play

Q.24 Which of the following is the highest peak in Sri Lanka?

Ans
1. Kirigalpotta
2. Hakgala
3. Mount Pedro
4. Bible Rock

Question ID : **98958014608**
Status : **Not Answered**
Chosen Option : **--**

Q.25 Who among the following was the last Nawab of Awadh?

Ans
1. Amjad Ali Khan
2. Muhammad Mukim
3. Wajid Ali Shah
4. Saadat Ali Khan

Question ID : **98958014613**
Status : **Not Answered**
Chosen Option : **--**

Section : **Quantitative Aptitude**

Q.1 In ΔABC, P is a point on BC such that BP : PC = 4 : 11. If Q is the midpoint of BP, then ar(ΔABQ) : ar(ΔABC) is equal to:

Ans
1. 2 : 11
2. 2 : 15
3. 3 : 13
4. 2 : 13

Question ID : **98958013615**
Status : **Answered**
Chosen Option : **2**

Q.2 If $\sqrt{x}+\frac{1}{\sqrt{x}}=\sqrt{6}$, then $x^2+\frac{1}{x^2}$ is equal to:

Ans
1. 18
2. 14
3. 16
4. 12

Question ID : **98958013611**
Status : **Answered**
Chosen Option : **2**

Q.3 An article is sold for ₹288 after successive discounts of 25% and x%. If the marked price of the article is ₹480, what is the value of x?

Ans
1. 20
2. 16
3. 15

Adda247 GET IT ON Google Play

✗ 4. 18

Question ID : **98958013602**
Status : **Not Answered**
Chosen Option : **--**

Q.4 In a class of 50 students, 40% are girls. The average marks of the whole class are 64.4 and the average of the boys' marks is 62. What is the average marks of the girls?

Ans
✗ 1. 67
✗ 2. 66.8
✗ 3. 66.4
✓ 4. 68

Question ID : **98958013601**
Status : **Not Answered**
Chosen Option : **--**

Q.5 If $2\sin\theta = 5\cos\theta$, then $\frac{\sin\theta+\cos\theta}{\sin\theta-\cos\theta}$ is equal to:

Ans
✗ 1. $\frac{5}{3}$
✗ 2. $\frac{9}{5}$
✗ 3. $\frac{2}{3}$
✓ 4. $\frac{7}{3}$

Question ID : **98958013618**
Status : **Answered**
Chosen Option : **4**

Q.6 The efficiencies of A, B and C are in the ratio of 5 : 3 : 2. Working together, they can complete a task in 21 hours. In how many hours will B alone complete 40% of that task?

Ans
✓ 1. 28
✗ 2. 24
✗ 3. 35
✗ 4. 21

Question ID : **98958013607**
Status : **Answered**
Chosen Option : **1**

Q.7 The value of $\sin^2 32° + \sin^2 58° - \sin 30° + \sec^2 60°$ is equal to:

Ans
✗ 1. 5.5
✗ 2. 3.5
✓ 3. 4.5
✗ 4. 4

Question ID : **98958013619**

Status : **Not Answered**
Chosen Option : **--**

Q.8 If $a+b+c=10$ and $ab+bc+ca=32$ then $a^3+b^3+c^3-3abc$ is equal to:

Ans
✗ 1. 50
✓ 2. 40
✗ 3. 60
✗ 4. 70

Question ID : **98958013612**
Status : **Answered**
Chosen Option : **2**

Q.9 If $a-b=5$ and $ab=6$, then (a^3-b^3) is equal to:

Ans
✗ 1. 225
✗ 2. 155
✗ 3. 90
✓ 4. 215

Question ID : **98958013610**
Status : **Not Answered**
Chosen Option : **--**

Q.10 In a circle with centre O, an arc ABC subtends an angle of 110° at the centre of the circle. The chord AB is produced to a point P. Then $\angle CBP$ is equal to:

Ans
✗ 1. 60°
✓ 2. 55°
✗ 3. 65°
✗ 4. 70°

Question ID : **98958013614**
Status : **Answered**
Chosen Option : **4**

Q.11 In a circle of radius 17 cm, a chord is at a distance of 8 cm from the centre of the circle. What is the length of the chord?

Ans
✗ 1. 20 cm
✗ 2. 15 cm
✗ 3. 25 cm
✓ 4. 30 cm

Question ID : **98958013613**
Status : **Answered**
Chosen Option : **4**

Q.12

The Table shows the number of cars sold by three showrooms over a period of six years.

Showroom	Year					
	2011	2012	2013	2014	2015	2016
A	500	480	520	620	650	630
B	450	420	530	480	520	400
C	400	450	460	520	540	430

If the total number of cars sold by all three showrooms over the years is represented as a pie-chart, what is the central angle of the sector representing the total number of cars sold in the year 2013 (to the nearest whole number)?

Ans

✗ 1. 58°

✗ 2. 62°

✓ 3. 60°

✗ 4. 56°

Question ID : **98958013623**
Status : **Not Answered**
Chosen Option : **--**

Q.13 The price of sugar is increased by 17%. A person wants to increase his expenditure by 5% only. By approximately what percent should he decrease his consumption?

Ans

✓ 1. 10.3

✗ 2. 10.7

✗ 3. 10.9

✗ 4. 9.9

Question ID : **98958013603**
Status : **Not Answered**
Chosen Option : **--**

Q.14 The Table shows the number of cars sold by three showrooms over a period of six years.

Showroom	Year					
	2011	2012	2013	2014	2015	2016
A	500	480	520	620	650	630
B	450	420	530	480	520	400
C	400	450	460	520	540	430

What is the ratio of the total cars sold by showroom B during the years 2014 and 2016 and the total cars sold by showroom C during 2015 and 2016?

Ans

✗ 1. 86 : 97

✓ 2. 88 : 97

✗ 3. 85 : 97

✗ 4. 88 : 95

Question ID : **98958013621**
Status : **Not Answered**
Chosen Option : **--**

Q.15 The Table shows the number of cars sold by three showrooms over a period of six years.

Showroom	Year					
	2011	2012	2013	2014	2015	2016
A	500	480	520	620	650	630
B	450	420	530	480	520	400
C	400	450	460	520	540	430

By what percent did the total number of cars sold by all three showrooms decrease during the year 2016, as compared to that in the year 2015 (nearest to one decimal place)?

Ans

✓ 1. 14.6%

✗ 2. 14.8%

Adda247 GET IT ON Google Play

3. 14.4%
4. 14.9%

Question ID : **98958013622**
Status : **Not Answered**
Chosen Option : **--**

Q.16 If $\operatorname{cosec} 2\theta = \sec(3\theta - 15°)$, then θ is equal to:

Ans
1. 22°
2. 20°
3. 25°
4. 21° ✔

Question ID : **98958013617**
Status : **Not Answered**
Chosen Option : **--**

Q.17 If $(5a - 3b) : (4a - 2b) = 2 : 3$, then $a : b$ is equal to:

Ans
1. 3 : 4
2. 2 : 3
3. 5 : 8
4. 5 : 7 ✔

Question ID : **98958013605**
Status : **Not Answered**
Chosen Option : **--**

Q.18 $\Delta ABC \sim \Delta NLM$ and ar(ΔABC) : ar(ΔLMN) = 4 : 9. If AB = 6 cm, BC = 8 cm and AC = 12 cm, then ML is equal to:

Ans
1. 18 cm
2. 9 cm
3. 6 cm
4. 12 cm ✔

Question ID : **98958013616**
Status : **Not Answered**
Chosen Option : **--**

Q.19 Two articles are sold for ₹962 each. On one, the seller gains 30% and on the other he loses 26%. What is his overall gain or loss percentage, nearest to one decimal place?

Ans
1. 6.0% gain
2. 5.7% loss ✔
3. 5.7% gain
4. 6.0% loss

Question ID : **98958013604**
Status : **Not Answered**
Chosen Option : **--**

Adda247 GET IT ON Google Play

Q.20 The Table shows the number of cars sold by three showrooms over a period of six years.

Showroom	Year					
	2011	2012	2013	2014	2015	2016
A	500	480	520	620	650	630
B	450	420	530	480	520	400
C	400	450	460	520	540	430

What is the average number of cars sold by showroom A over the given six years (nearest to one decimal place)?

Ans
1. 586.7
2. 566.7 ✔
3. 594.7
4. 592.7

Question ID : **98958013620**
Status : **Not Answered**
Chosen Option : **--**

Q.21 What is the value of x so that the seven digit number $8439x53$ is divisible by 99?

Ans
1. 9
2. 4 ✔
3. 3
4. 6

Question ID : **98958013599**
Status : **Not Answered**
Chosen Option : **--**

Q.22 The difference between compound interest and simple interest on ₹x at 15% per annum for 2 years is ₹9. What is the value of x?

Ans
1. 600
2. 400 ✔
3. 450
4. 500

Question ID : **98958013606**
Status : **Not Answered**
Chosen Option : **--**

Q.23 Walking at $\frac{7}{9}$ of his usual speed, a person reaches his office 10 minutes later than the usual time. His usual time in minutes is:

Ans
1. 35 ✔
2. 27
3. 42
4. 30

Question ID : **98958013608**
Status : **Not Answered**
Chosen Option : **--**

Q.24 Five cubes, each of edge 3 cm are joined end to end. What is the total surface area of the resulting cuboid, in cm^2?

Ans
1. 244

Adda247 GET IT ON Google Play

✗ 2. 280
✗ 3. 270
✓ 4. 198

Question ID : **98958013609**
Status : **Not Answered**
Chosen Option : **--**

Q.25 The value of $15.2 + 5.8 \div 2.9 \times 2 - 3.5 \times 2 \div 0.5$ is equal to:

Ans
✗ 1. 4.8
✗ 2. 3.2
✓ 3. 5.2
✗ 4. 5.4

Question ID : **98958013600**
Status : **Not Answered**
Chosen Option : **--**

Section : **English Comprehension**

Q.1 Select the most appropriate option to substitute the underlined segment in the given sentence.

If no substitution is required, select No improvement.

How long <u>you are living</u> in this city?

Ans
✗ 1. are you live
✗ 2. are you been living
✗ 3. No improvement
✓ 4. have you lived

Question ID : **98958012906**
Status : **Answered**
Chosen Option : **3**

Q.2 Select the correct passive form of the given sentence.

They will put away their woollens after the festival of Holi.

Ans
✗ 1. Their woollens are being put away after the festival of Holi.
✗ 2. Their woollens have been put away after the festival of Holi.
✓ 3. Their woollens will be put away after the festival of Holi.
✗ 4. Their woollens are put away after the festival of Holi.

Question ID : **98958012904**
Status : **Answered**
Chosen Option : **3**

Q.3 Select the word which means the same as the group of words given.

liable to break easily

Ans
✓ 1. brittle

Adda247 GET IT ON Google Play

✗ 2. soft

✗ 3. bent

✗ 4. thin

Question ID : **98958012922**
Status : **Answered**
Chosen Option : **1**

Q.4 Select the most appropriate synonym of the given word.

INSULT

Ans

✗ 1. remove

✗ 2. apply

✗ 3. offer

✓ 4. offend

Question ID : **98958012917**
Status : **Answered**
Chosen Option : **4**

Q.5 Select the most appropriate option to fill in the blank.

I am quite satisfied that I have not been _____ in doing whatever was needful for building up their character.

Ans

✓ 1. negligent

✗ 2. devoted

✗ 3. caring

✗ 4. affectionate

Question ID : **98958012927**
Status : **Answered**
Chosen Option : **1**

Q.6 Given below are four jumbled sentences. Select the option that gives their correct order.

A. He would sit at the edge of her mother's bed and stare into her crib.
B. Arvind bumbled down the interminable corridor, suddenly reminded of his daughter in the days after she was born.
C. As a proportion to the fragment of life his daughter had seen, an hour was a vast sprawling space.
D. Some days he would imagine the world through her eyes and he would feel in his heart how long an hour actually was.

Ans

✗ 1. BCDA

✓ 2. BADC

✗ 3. DACB

✗ 4. ABCD

Question ID : **98958012915**
Status : **Answered**
Chosen Option : **4**

Q.7 Select the correctly spelt word.

Ans

✗ 1. mentoin

Adda247 GET IT ON Google Play

✔ 2. mention

✘ 3. mantion

✘ 4. mension

Question ID : **98958012924**
Status : **Answered**
Chosen Option : **2**

Q.8 Select the most appropriate option to substitute the underlined segment in the given sentence.

If no substitution is required, select No improvement.

The female ostrich guards the nest at night and the male guard it in the day.

Ans

✘ 1. guard it during the day.

✘ 2. guarding it during day.

✔ 3. guards it during the day.

✘ 4. No improvement

Question ID : **98958012907**
Status : **Answered**
Chosen Option : **3**

Q.9 Select the most appropriate antonym of the given word.

PROGRESSIVE

Ans

✔ 1. conservative

✘ 2. repeated

✘ 3. aristocratic

✘ 4. moving

Question ID : **98958012919**
Status : **Answered**
Chosen Option : **1**

Q.10 Select the word which means the same as the group of words given.

impossible to satisfy

Ans

✘ 1. satisfactory

✘ 2. satisfiable

✘ 3. contented

✔ 4. insatiable

Question ID : **98958012923**
Status : **Answered**
Chosen Option : **3**

Q.11 Select the correct active form of the given sentence.

Rudra was laughed at by all his friends when he wore his socks inside- out.

Ans

✘ 1. If Rudra wears his socks inside-out all his friends will laugh at him.

✘ 2. When Rudra wore his socks inside-out all his friends were laughing at him.

Adda247 GET IT ON Google Play

3. All his friends will be laughing at Rudra for wearing his socks inside-out.

4. All his friends laughed at Rudra when he wore his socks inside-out.

Question ID : **98958012905**
Status : **Answered**
Chosen Option : **4**

Q.12 Select the most appropriate option to fill in the blank.

Today, _____ society is literally poisoning the earth with acid rain.

Ans

1. cosmopolitan
2. developing
3. growing
4. industrialised

Question ID : **98958012926**
Status : **Answered**
Chosen Option : **4**

Q.13 Select the most appropriate meaning of the underlined idiom in the given sentence.

Let us have all the regulations in black and white.

Ans

1. painted in colour
2. printed in coloured ink
3. written on the black- board
4. in writing

Question ID : **98958012920**
Status : **Answered**
Chosen Option : **4**

Q.14 In the sentence identify the segment which contains the grammatical error.

Although there are more than a hundred known elements, they rarely occur at a pure state.

Ans

1. more than a hundred
2. Although there are
3. at a pure state
4. they rarely occur

Question ID : **98958012903**
Status : **Answered**
Chosen Option : **4**

Q.15 In the sentence identify the segment which contains the grammatical error.

You may left the class when you have completed the test.

Ans

1. the class
2. when you have
3. completed the test
4. You may left

Question ID : **98958012902**

Status : **Answered**
Chosen Option : **4**

Q.16 Given below are four jumbled sentences. Select the option that gives their correct order.

A. It is a popular tourist spot for watching the sunset and sunrise over the ocean.
B. Kanyakumari is a coastal town in the State of Tamil Nadu on India's southern tip.
C. It is also a noted pilgrimage site, thanks to its Bagvathi Amman Temple and Our Lady of Ransom Church, a centre of Indian Catholicism.
D. Jutting out into the Laccadive sea, the town was known as Cape Comorin during the British rule.

Ans
✗ 1. ACDB
✗ 2. DCAB
✓ 3. BDAC
✗ 4. BCDA

Question ID : **98958012914**
Status : **Answered**
Chosen Option : **3**

Q.17 Select the most appropriate meaning of the underlined idiom in the given sentence.

The invigilator did not know that the two boys were exchanging notes <u>under his nose.</u>

Ans
✗ 1. written in small letters
✗ 2. rolled into small pellets
✗ 3. wrapped in handkerchiefs
✓ 4. right in front of him

Question ID : **98958012921**
Status : **Answered**
Chosen Option : **4**

Q.18 Select the most appropriate synonym of the given word.

HOSTILITY

Ans
✓ 1. enmity
✗ 2. sympathy
✗ 3. goodwill
✗ 4. friendship

Question ID : **98958012916**
Status : **Answered**
Chosen Option : **1**

Q.19 Select the most appropriate antonym of the given word.

PUBLIC

Ans
✗ 1. common
✗ 2. ready
✓ 3. private
✗ 4. resticted

Question ID : **98958012918**

Adda247 GET IT ON Google Play

Status : **Answered**
Chosen Option : **3**

Q.20 Select the correctly spelt word.

Ans
1. sweatter
2. scissors ✔
3. clettering
4. teribble

Question ID : **98958012925**
Status : **Answered**
Chosen Option : **3**

Comprehension:

In the following passage some words have been deleted. Fill in the blanks with the help of the alternatives given. Select the most appropriate option for each blank.

Marine Conservation Society is hosting the Anjarle Turtle festival 2019, aiming to make more people aware about Olive Ridley turtles. The sea (1) _____ get their names from their olive-coloured (2)_____ They grow to about two feet in (3)_____ and reportedly mate at around 1000 kilometers from the Anjarle (4)_____ These turtles come to the beach to lay (5)_____.

SubQuestion No : 21

Q.21 Select the most appropriate option to fill in blank No.(1)

Ans
1. snakes
2. fish
3. animal
4. turtles ✔

Question ID : **98958012909**
Status : **Answered**
Chosen Option : **4**

Comprehension:

In the following passage some words have been deleted. Fill in the blanks with the help of the alternatives given. Select the most appropriate option for each blank.

Marine Conservation Society is hosting the Anjarle Turtle festival 2019, aiming to make more people aware about Olive Ridley turtles. The sea (1) _____ get their names from their olive-coloured (2)_____ They grow to about two feet in (3)_____ and reportedly mate at around 1000 kilometers from the Anjarle (4)_____ These turtles come to the beach to lay (5)_____.

SubQuestion No : 22

Q.22 Select the most appropriate option to fill in blank No.(2)

Ans
1. wings
2. shells ✔
3. feathers
4. beaks

Question ID : **98958012910**
Status : **Answered**
Chosen Option : **2**

Comprehension:

In the following passage some words have been deleted. Fill in the blanks with the help of the alternatives given. Select the most appropriate option for each blank.

Marine Conservation Society is hosting the Anjarle Turtle festival 2019, aiming to make more people aware about Olive Ridley turtles. The sea (1) _____ get their names from their olive-coloured (2)_____ They grow to about two feet in (3)_____ and reportedly mate at around 1000 kilometers from the Anjarle (4)_____ These turtles come to the beach to lay (5)_____.

SubQuestion No : 23

Q.23 Select the most appropriate option to fill in blank No.(3)

Ans

✔ 1. length

✘ 2. growth

✘ 3. weight

✘ 4. depth

Question ID : **98958012911**
Status : **Answered**
Chosen Option : **1**

Comprehension:

In the following passage some words have been deleted. Fill in the blanks with the help of the alternatives given. Select the most appropriate option for each blank.

Marine Conservation Society is hosting the Anjarle Turtle festival 2019, aiming to make more people aware about Olive Ridley turtles. The sea (1) _____ get their names from their olive-coloured (2)_____ They grow to about two feet in (3)_____ and reportedly mate at around 1000 kilometers from the Anjarle (4)_____ These turtles come to the beach to lay (5)_____.

SubQuestion No : 24

Q.24 Select the most appropriate option to fill in blank No.(4)

Ans

✘ 1. festival

✔ 2. beach

✘ 3. sea

✘ 4. sand

Question ID : **98958012912**
Status : **Answered**
Chosen Option : **2**

Comprehension:

In the following passage some words have been deleted. Fill in the blanks with the help of the alternatives given. Select the most appropriate option for each blank.

Marine Conservation Society is hosting the Anjarle Turtle festival 2019, aiming to make more people aware about Olive Ridley turtles. The sea (1) _____ get their names from their olive-coloured (2)_____ They grow to about two feet in (3)_____ and reportedly mate at around 1000 kilometers from the Anjarle (4)_____ These turtles come to the beach to lay (5)_____.

SubQuestion No : 25

Q.25 Select the most appropriate option to fill in blank No.(5)

Ans

✘ 1. young ones

✔ 2. eggs

✘ 3. pebbles

✘ 4. shells

Question ID : **98958012913**
Status : **Answered**
Chosen Option : **2**

Adda247
GET IT ON Google Play
Adda247