Sub Inspector in Delhi Police and Central Armed Police Forces Examination 2023 Paper I

Roll Number	
Candidate Name	
Venue Name	
Exam Date	03/10/2023
Exam Time	12:30 PM - 2:30 PM
Subject	SICPO Paper I 2023

Section : **General Intelligence and Reasoning**

Q.1 Which of the following numbers will replace the question mark (?) in the given series?
91, 111, 133, ?, 183, 211

Ans
✗ 1. 149
✗ 2. 156
✗ 3. 167
✓ 4. 157

Question ID : **26433067631**
Option 1 ID : **264330265039**
Option 2 ID : **264330265037**
Option 3 ID : **264330265036**
Option 4 ID : **264330265038**
Status : **Answered**
Chosen Option : **4**

Q.2 Three Statements are given followed by Three conclusions numbered I, II and III. Assuming the statements to be true, even if they seem to be at variance with commonly known facts, decide which of the conclusions logically follow(s) from the statements.

Statements:
All valleys are mountains.
No sea is a mountain.
Some plains are seas.

Conclusions:
I. Some valleys are plains.
II. No plain is a mountain.
III. No sea is a valley.

Ans
✗ 1. Only conclusion II follows.
✓ 2. Only conclusion III follows.
✗ 3. Only conclusion I follows.
✗ 4. Both conclusions I and II follow.

Question ID : **264330145341**
Option 1 ID : **264330569621**
Option 2 ID : **264330569620**
Option 3 ID : **264330569622**
Option 4 ID : **264330569619**
Status : **Answered**
Chosen Option : **2**

Q.3 Select the set in which the numbers are related in the same way as are the numbers of the following set.

(NOTE : Operations should be performed on the whole numbers, without breaking down the numbers into its constituent digits. E.g. 13 – Operations on 13 such as adding /subtracting /multiplying etc. to 13 can be performed. Breaking down 13 into 1 and 3 and then performing mathematical operations on 1 and 3 is NOT allowed)

(25, 3, 150)
(13, 7, 182)

Ans
1. (5,8,184)
2. (6,13,234)
3. (10,5,100)
4. (3,4,45)

Question ID : **264330145327**
Option 1 ID : **264330569564**
Option 2 ID : **264330569566**
Option 3 ID : **264330569565**
Option 4 ID : **264330569563**
Status : **Answered**
Chosen Option : **3**

Q.4

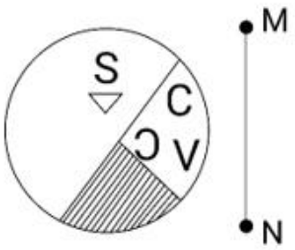

Select the correct mirror image of the given figure, when the mirror is placed at line MN as shown.

Ans

✔ 1. 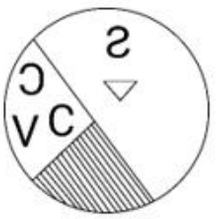

✘ 2. 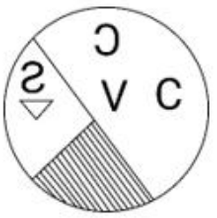

✘ 3. 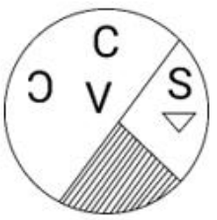

✘ 4. 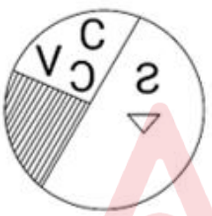

Question ID : **264330170163**
Option 1 ID : **264330667329**
Option 2 ID : **264330667328**
Option 3 ID : **264330667327**
Option 4 ID : **264330667330**
Status : **Answered**
Chosen Option : **1**

Adda247 GET IT ON Google Play

Q.5 **In a certain code language, 'COUNTY' is written as 'ULCYGN' and 'FOREST' is written as 'RLFTHE'. How will 'MARGIN' be written in that language?**

Ans
✗ 1. RJMDSZ
✗ 2. ZMTPRH
✗ 3. ZMMRGI
✓ 4. RZMNRG

Question ID : **26433074765**
Option 1 ID : **264330293149**
Option 2 ID : **264330293150**
Option 3 ID : **264330293151**
Option 4 ID : **264330293148**
Status : **Not Attempted and Marked For Review**
Chosen Option : **--**

Q.6 **Six students Meera, Jigyasa, Tarun, Naina, Shambhavi and Avni are sitting around a circular table facing the centre (not necessarily in the same order). Shambhavi is an immediate neighbour of both Jigyasa and Avni. Tarun is sitting third to the left of Jigyasa. Meera is sitting second to the right of Avni.**
Who is sitting third to the right of Meera?

Ans
✗ 1. Avni
✗ 2. Naina
✗ 3. Jigyasa
✓ 4. Shambhavi

Question ID : **26433082280**
Option 1 ID : **264330322953**
Option 2 ID : **264330322956**
Option 3 ID : **264330322955**
Option 4 ID : **264330322954**
Status : **Not Attempted and Marked For Review**
Chosen Option : **--**

Q.7 **Shilpa goes to a park every day for walking. One morning, she started walking from her home and walked 40 km towards the north. Then she turned to the right and walked 60 km. Again, she turned right and walked 40 km. Lastly, she took a left turn and walked 30 km. How far is she from her home?**

Ans
✗ 1. 140 km
✓ 2. 90 km
✗ 3. 100 km
✗ 4. 60 km

Question ID : **26433097222**
Option 1 ID : **264330381588**
Option 2 ID : **264330381587**
Option 3 ID : **264330381585**
Option 4 ID : **264330381586**
Status : **Answered**
Chosen Option : **2**

Adda247 GET IT ON Google Play

Q.8 **Which two mathematical signs should be interchanged to make the given equation correct?**

(75 + 15) × 27 × 1 – 9 ÷ 7 × (135 + 3) – 10 ÷ (189 + 63) = 434

Ans

✔ 1. + and ÷

✘ 2. + and –

✘ 3. × and +

✘ 4. ÷ and –

Question ID : **264330145311**
Option 1 ID : **264330569501**
Option 2 ID : **264330569500**
Option 3 ID : **264330569499**
Option 4 ID : **264330569502**
Status : **Not Attempted and Marked For Review**
Chosen Option : **--**

Q.9 **Select the Venn diagram that best illustrates the relationship between the following classes.**
Animals, Cats, Dogs

Ans

✘ 1. 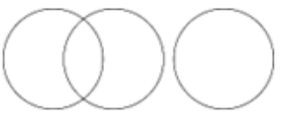

✘ 2. 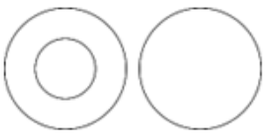

✔ 3. 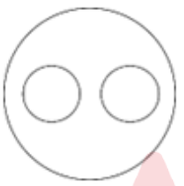

✘ 4. 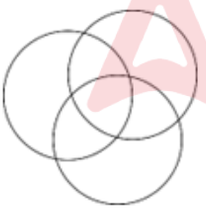

Question ID : **264330132028**
Option 1 ID : **264330517210**
Option 2 ID : **264330517208**
Option 3 ID : **264330517209**
Option 4 ID : **264330517207**
Status : **Answered**
Chosen Option : **4**

Adda247 GET IT ON Google Play

Q.10

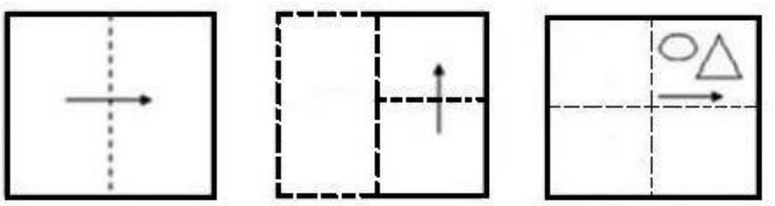

A paper is folded and cut as shown below. How will it appear when unfolded?

Ans

✗ 1.

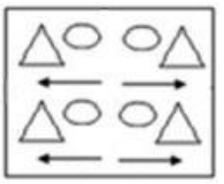

✓ 2.

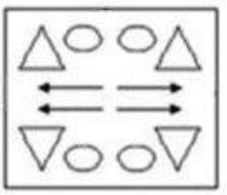

✗ 3.

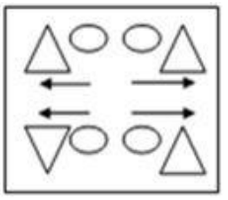

✗ 4.

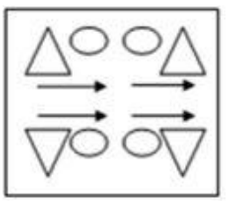

Question ID : **26433091687**
Option 1 ID : **264330360114**
Option 2 ID : **264330360113**
Option 3 ID : **264330360116**
Option 4 ID : **264330360115**
Status : **Answered**
Chosen Option : **2**

Adda247

Q.11

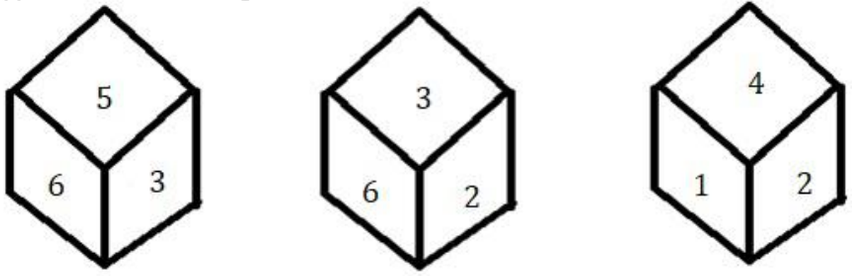

Three different positions of the same dice are shown. Find the number on the face opposite the face showing '5'.

Ans
✔ 1. 2
✘ 2. 3
✘ 3. 4
✘ 4. 1

Question ID : **264330108970**
Option 1 ID : **264330428158**
Option 2 ID : **264330428159**
Option 3 ID : **264330428160**
Option 4 ID : **264330428157**
Status : **Answered**
Chosen Option : **1**

Q.12 In a certain code language, 'DOING' is written as 'BQTOV' and 'ZEBRA' is written as 'FAAKB'. How will 'STORM' be written in that language?

Ans
✘ 1. PETBK
✘ 2. MKYTS
✘ 3. PRYSK
✔ 4. MLNKP

Question ID : **26433074759**
Option 1 ID : **264330293127**
Option 2 ID : **264330293125**
Option 3 ID : **264330293124**
Option 4 ID : **264330293126**
Status : **Not Attempted and Marked For Review**
Chosen Option : **--**

Q.13 Two statements are given followed by two conclusions numbered I and II. Assuming the statements to be true, even if they seem to be at variance with commonly known facts, decide which of the conclusions logically follow(s) from the statements.
Statements:
Some shells are pebbles.
All pebbles are rocks.
Conclusions:
I. No shell is a rock.
II. Some shells are rocks.

Ans
✘ 1. Only conclusion I follows
✘ 2. Neither conclusion I nor II follows
✘ 3. Both conclusions I and II follow
✔ 4. Only conclusion II follows

Question ID : **26433058040**
Option 1 ID : **264330227144**
Option 2 ID : **264330227147**
Option 3 ID : **264330227146**
Option 4 ID : **264330227145**
Status : **Answered**
Chosen Option : **4**

Adda247 GET IT ON Google Play

Q.14

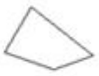

Select the option figure in which the given figure is embedded (rotation is NOT allowed).

Ans

✗ 1.

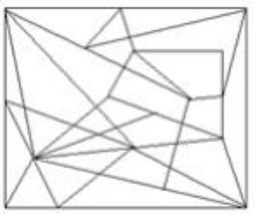

✗ 2.

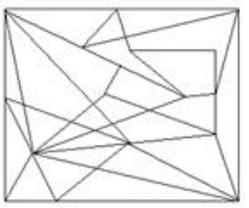

✓ 3.

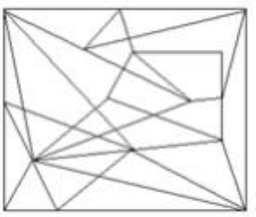

✗ 4.

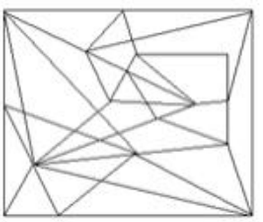

Question ID : **264330145475**
Option 1 ID : **264330570156**
Option 2 ID : **264330570155**
Option 3 ID : **264330570157**
Option 4 ID : **264330570158**
Status : **Not Attempted and Marked For Review**
Chosen Option : **--**

Adda247

Adda247 GET IT ON Google Play

Q.15

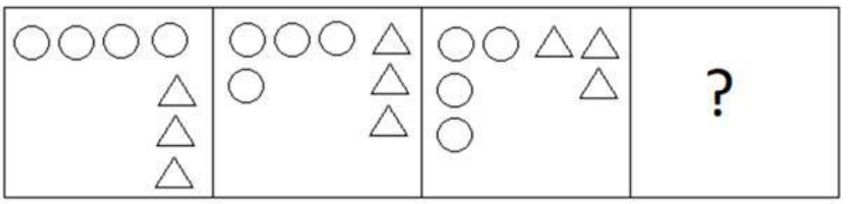

Select the figure that will come next in the following figure series.

Ans

✗ 1.

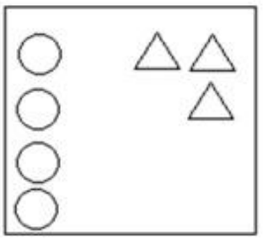

✗ 2.

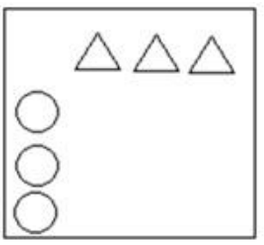

✗ 3.

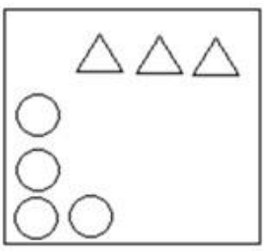

✓ 4.

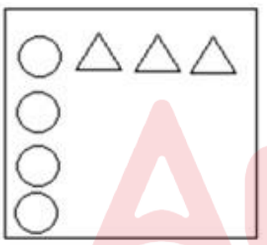

Adda247

Question ID : **26433087072**
Option 1 ID : **264330341931**
Option 2 ID : **264330341930**
Option 3 ID : **264330341929**
Option 4 ID : **264330341932**
Status : **Answered**
Chosen Option : **4**

Adda247 GET IT ON Google Play

Q.16 **Select the correct option that indicates the arrangement of the given words in the order in which they appear in an English dictionary.**

1. Formal
2. Foreign
3. Forest
4. Forgotten
5. Forge
6. Forlorn

Ans
✔ 1. 2, 3, 5, 4, 6, 1
✘ 2. 2, 3, 6, 1, 5, 4
✘ 3. 2, 3, 4, 5, 6, 1
✘ 4. 2, 3, 5, 6, 4, 1

Question ID : **264330145376**
Option 1 ID : **264330569760**
Option 2 ID : **264330569762**
Option 3 ID : **264330569759**
Option 4 ID : **264330569761**
Status : **Answered**
Chosen Option : **3**

Q.17 **If A denotes '+', B denotes '×', C denotes '−', and D denotes '÷', then what will be the value of the following equation?**
13 B 7 A 64 D 4 C 23 = ?

Ans
✘ 1. 82
✔ 2. 84
✘ 3. 86
✘ 4. 76

Question ID : **264330129784**
Option 1 ID : **264330508367**
Option 2 ID : **264330508369**
Option 3 ID : **264330508368**
Option 4 ID : **264330508370**
Status : **Answered**
Chosen Option : **2**

Q.18 **Select the option that represents the letters which, when sequentially placed from left to right in the blanks below, will complete the letter series.**
A _ _ D F _ K _ _ F A _ L _ _

Ans
✘ 1. D L K L F A L D
✘ 2. L A L K D F D K
✔ 3. K L A L D K D F
✘ 4. F D L A K F D L

Question ID : **26433086951**
Option 1 ID : **264330341445**
Option 2 ID : **264330341447**
Option 3 ID : **264330341446**
Option 4 ID : **264330341448**
Status : **Answered**
Chosen Option : **3**

Q.19

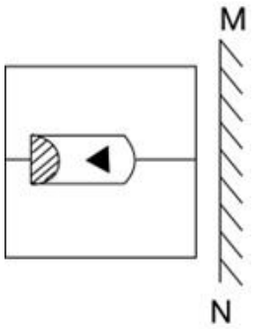

Select the correct mirror image of the given combination when the mirror is placed at 'MN' as shown below.

Ans

✔ 1. 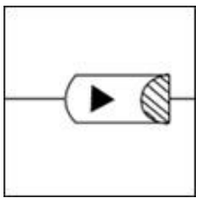

✘ 2. 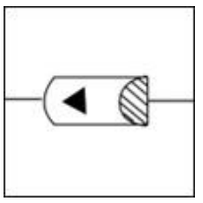

✘ 3. 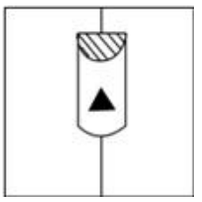

✘ 4. 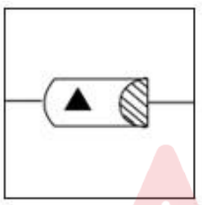

Question ID : **264330130773**
Option 1 ID : **264330512204**
Option 2 ID : **264330512205**
Option 3 ID : **264330512203**
Option 4 ID : **264330512206**
Status : **Answered**
Chosen Option : **1**

Q.20 Town Q is to the north of Town P. Town R is to the west of Town Q. Town S is to the north of Town R. Town T is to the east of Town S. What is the position of Town T with respect to Town R? (All positions are arranged in GRID pattern).

Ans
✘ 1. East
✘ 2. South
✔ 3. North-east
✘ 4. South-east

Question ID : **26433091638**
Option 1 ID : **264330359919**
Option 2 ID : **264330359918**
Option 3 ID : **264330359917**
Option 4 ID : **264330359920**
Status : **Answered**
Chosen Option : **4**

Adda247 GET IT ON Google Play

Q.21 **In a certain code language, 'FRIGHT' is written as 'FOCQED' and 'SHREDS' is written as 'OEPPAB'. How will 'UPSETS' be written in that language?**

Ans

✗ 1. PMRSQB

✗ 2. PMROQB

✓ 3. PMRPQB

✗ 4. PMSPQB

Question ID : **264330180764**
Option 1 ID : **264330709026**
Option 2 ID : **264330709023**
Option 3 ID : **264330709025**
Option 4 ID : **264330709024**
Status : **Answered**
Chosen Option : **4**

Q.22

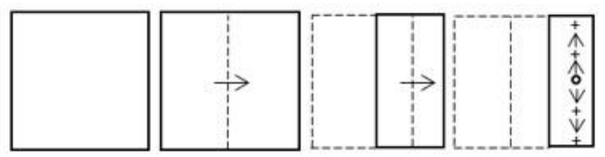

A paper is folded and cut as shown. How will it appear when unfolded?

Ans

✗ 1.
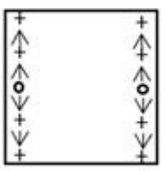

✗ 2.
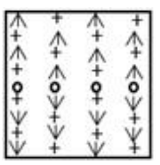

✓ 3.
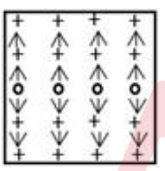

✗ 4.
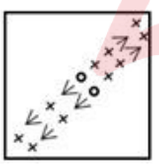

Question ID : **26433068428**
Option 1 ID : **264330268224**
Option 2 ID : **264330268227**
Option 3 ID : **264330268225**
Option 4 ID : **264330268226**
Status : **Not Attempted and Marked For Review**
Chosen Option : **--**

Adda247 GET IT ON Google Play

Q.23 Select the set in which the numbers are related in the same way as are the numbers of the following sets.

(NOTE : Operations should be performed on the whole numbers, without breaking down the numbers into its constituent digits. E.g. 13 – Operations on 13 such as adding /subtracting /multiplying etc. to 13 can be performed. Breaking down 13 into 1 and 3 and then performing mathematical operations on 1 and 3 is NOT allowed)

(11, 33, 17), (18, 44, 21)

Ans
1. (7, 32, 9)
2. (12, 40, 18)
3. (16, 43, 22)
4. (15, 34, 19)

Question ID : **264330145304**
Option 1 ID : **264330569473**
Option 2 ID : **264330569474**
Option 3 ID : **264330569471**
Option 4 ID : **264330569472**
Status : **Answered**
Chosen Option : **3**

Q.24 Which of the following numbers will replace the question mark (?) in the given series?

90, 110, 132, ? , 182

Ans
1. 156
2. 169
3. 148
4. 146

Question ID : **264330145335**
Option 1 ID : **264330569598**
Option 2 ID : **264330569597**
Option 3 ID : **264330569595**
Option 4 ID : **264330569596**
Status : **Answered**
Chosen Option : **1**

Q.25 Select the set in which the numbers are related in the same way as are the numbers of the following sets.

(NOTE : Operations should be performed on the whole numbers, without breaking down the numbers into its constituent digits. E.g. 13 – Operations on 13 such as adding /subtracting /multiplying etc. to 13 can be performed. Breaking down 13 into 1 and 3 and then performing mathematical operations on 1 and 3 is NOT allowed)

(13, 104, 16), (9, 63, 14)

Ans
1. (23, 204, 26)
2. (8, 60, 15)
3. (12, 85, 15)
4. (10, 92, 17)

Question ID : **264330145299**
Option 1 ID : **264330569451**
Option 2 ID : **264330569453**
Option 3 ID : **264330569454**
Option 4 ID : **264330569452**
Status : **Not Attempted and Marked For Review**
Chosen Option : **--**

Adda247 GET IT ON Google Play

Q.26 Which of the following numbers will replace the question mark (?) in the given series?
18, 27, 31, 43, 44, 59, 57, ?

Ans
✗ 1. 82
✗ 2. 74
✗ 3. 83
✓ 4. 75

Question ID : **26433067869**
Option 1 ID : **264330265989**
Option 2 ID : **264330265990**
Option 3 ID : **264330265991**
Option 4 ID : **264330265988**
Status : **Answered**
Chosen Option : **4**

Q.27 Which letter-cluster will complete the given series?
BHERZ, DGHTX, FFKVV, _____

Ans
✗ 1. HENWT
✗ 2. GGNXU
✗ 3. HGMWU
✓ 4. HENXT

Question ID : **264330106616**
Option 1 ID : **264330418766**
Option 2 ID : **264330418768**
Option 3 ID : **264330418765**
Option 4 ID : **264330418767**
Status : **Not Attempted and Marked For Review**
Chosen Option : **--**

Q.28 Select the option that is related to the third word in the same way as the second word is related to the first word. (The words must be considered as meaningful words and must not be related to each other based on the number of letters/number of consonants/vowels in the word.)
Nun : Convent :: King : ?

Ans
✓ 1. Palace
✗ 2. Cottage
✗ 3. Prison
✗ 4. Monastery

Question ID : **26433091603**
Option 1 ID : **264330359778**
Option 2 ID : **264330359777**
Option 3 ID : **264330359780**
Option 4 ID : **264330359779**
Status : **Answered**
Chosen Option : **1**

Adda247 GET IT ON Google Play

Q.29 **Select the option that represents the correct order of the given words as they would appear in an English dictionary?**
1.Authority
2.Automate
3.Authentic
4.Auspicious
5.Aureole

Ans
✗ 1. 4, 5, 3, 1, 2
✗ 2. 5, 3, 4, 1, 2
✓ 3. 5, 4, 3, 1, 2
✗ 4. 3, 4, 5, 1, 2

Question ID : **26433067246**
Option 1 ID : **264330263499**
Option 2 ID : **264330263497**
Option 3 ID : **264330263498**
Option 4 ID : **264330263496**
Status : **Answered**
Chosen Option : **3**

Q.30 **Seven friends, A, B, C, D, E, F and G, are sitting around a circular table facing the centre (not necessarily in the same order). D is an immediate neighbour of B and C. A is sitting third to the right of C. E is an immediate neighbour of A and F. G is sitting immediate left of C. B is sitting third to the right of G. What is the position of G with respect to A when counted from the right side of A?**

Ans
✓ 1. Third to the right
✗ 2. Second to the right
✗ 3. Third to the left
✗ 4. Second to the left

Question ID : **26433056907**
Option 1 ID : **264330222613**
Option 2 ID : **264330222614**
Option 3 ID : **264330222612**
Option 4 ID : **264330222615**
Status : **Not Attempted and Marked For Review**
Chosen Option : **--**

Q.31 **Four letter-clusters have been given, out of which three are alike in some manner and one is different. Select the odd letter-cluster.**

Ans
✗ 1. KNJZ
✗ 2. FIEU
✓ 3. MJLO
✗ 4. SVRH

Question ID : **264330180753**
Option 1 ID : **264330708981**
Option 2 ID : **264330708979**
Option 3 ID : **264330708980**
Option 4 ID : **264330708982**
Status : **Not Attempted and Marked For Review**
Chosen Option : **--**

Adda247 GET IT ON Google Play

Q.32 **Three of the following letter-clusters are alike in some manner and one is different. Select the one that is different.**

Ans
✗ 1. MRVY
✗ 2. GLPS
✗ 3. NSWZ
✓ 4. TGQJ

Question ID : **264330145344**
Option 1 ID : **264330569631**
Option 2 ID : **264330569632**
Option 3 ID : **264330569634**
Option 4 ID : **264330569633**
Status : **Not Attempted and Marked For Review**
Chosen Option : **--**

Q.33 **Which two numbers (not digits) should be interchanged to make the given equation correct?**

(18 × 2) – 24 + 10 × 160 ÷ 16 + (10 × 4) = 170

Ans
✗ 1. 2 and 24
✗ 2. 2 and 4
✓ 3. 24 and 18
✗ 4. 16 and 18

Question ID : **264330145307**
Option 1 ID : **264330569486**
Option 2 ID : **264330569483**
Option 3 ID : **264330569485**
Option 4 ID : **264330569484**
Status : **Answered**
Chosen Option : **3**

Q.34 **Select the set in which the numbers are related in the same way as are the numbers of the following sets.**
(NOTE : Operations should be performed on the whole numbers, without breaking down the numbers into its constituent digits. E.g. 13- Operations on 13 such as adding/subtracting/multiplying etc. to 13 can be performed. Breaking down 13 into 1 and 3 and then performing mathematical operations on 1 and 3 is not allowed.)
(15, 21, 66)
(9, 17, 44)

Ans
✗ 1. (2, 4, 12)
✓ 2. (5, 37, 52)
✗ 3. (7, 9, 86)
✗ 4. (11, 13, 35)

Question ID : **26433057456**
Option 1 ID : **264330224809**
Option 2 ID : **264330224810**
Option 3 ID : **264330224808**
Option 4 ID : **264330224811**
Status : **Not Attempted and Marked For Review**
Chosen Option : **--**

Q.35 Which two signs should be interchanged to make the given equation correct?
13 + 145 ÷ 29 × 52 – 11 = 106

Ans
1. – and ×
2. x and +
3. ÷ and –
4. ÷ and +

Question ID : **264330129525**
Option 1 ID : **264330507469**
Option 2 ID : **264330507468**
Option 3 ID : **264330507466**
Option 4 ID : **264330507467**
Status : **Answered**
Chosen Option : **2**

Adda247 GET IT ON Google Play

Q.36

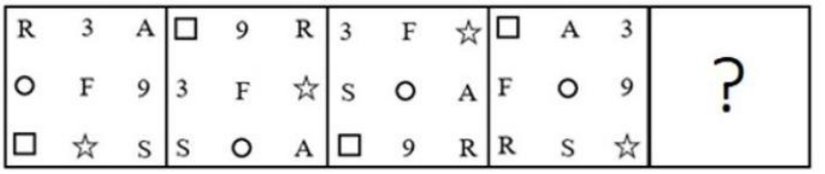

Which figure from the given options would replace the question mark (?) if the following figure series were to be continued?

Ans

✗ 1.
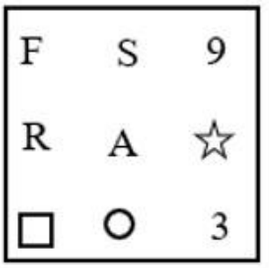

✗ 2.
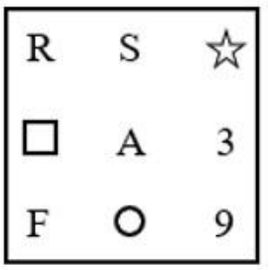

✓ 3.
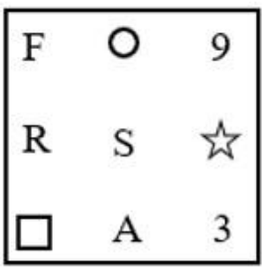

✗ 4.
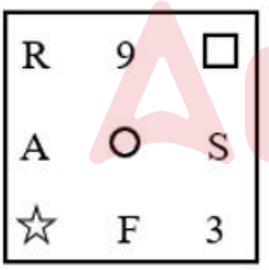

Question ID : **264330145478**
Option 1 ID : **264330570170**
Option 2 ID : **264330570167**
Option 3 ID : **264330570168**
Option 4 ID : **264330570169**
Status : **Not Attempted and Marked For Review**
Chosen Option : **--**

Q.37 If M denotes '-', N denotes '÷', O denotes '×', and P denotes '+', then what will come in place of '?' in the following equation?
255 N 5 O 4 P 16 O 3 M 29 = ?

Ans
✔ 1. 223
✘ 2. 216
✘ 3. 211
✘ 4. 230

Question ID : **26433057631**
Option 1 ID : **264330225508**
Option 2 ID : **264330225509**
Option 3 ID : **264330225511**
Option 4 ID : **264330225510**
Status : **Answered**
Chosen Option : **1**

Q.38 PRO 5' is related to 'OSQ 15' in a certain way. In the same way, 'OPO 10' is related to 'NQQ 30'. Which of the following is related to 'MAC 9' using the same logic?

Ans
✔ 1. NZA 3
✘ 2. OZA 3
✘ 3. NZB 3
✘ 4. NZA 27

Question ID : **264330145384**
Option 1 ID : **264330569792**
Option 2 ID : **264330569791**
Option 3 ID : **264330569794**
Option 4 ID : **264330569793**
Status : **Answered**
Chosen Option : **4**

Q.39 'M $ K' means 'M is the mother of K'.
'M # K' means 'M is the father of K'.
'M @ K' means 'M is the husband of K'.
'M% K' means 'M is the daughter of K'.
If A $ C @ R, then how is R related to A?

Ans
✘ 1. Husband's father
✘ 2. Mother
✔ 3. Son's wife
✘ 4. Daughter

Question ID : **264330145391**
Option 1 ID : **264330569822**
Option 2 ID : **264330569821**
Option 3 ID : **264330569819**
Option 4 ID : **264330569820**
Status : **Answered**
Chosen Option : **3**

Q.40 If '+' means 'divided by', '–' means 'added to', '×' means 'subtracted from' and '÷' means 'multiplied by', then what will be the value of the following expression?

[{(25 × 13) - (3 ÷ 3)} + (3 - 4)] ÷ 5

Ans
1. 20
2. 10
3. 15
4. 5

Question ID : **264330130377**
Option 1 ID : **264330510622**
Option 2 ID : **264330510620**
Option 3 ID : **264330510621**
Option 4 ID : **264330510619**
Status : **Not Attempted and Marked For Review**
Chosen Option : **--**

Q.41 Which of the following numbers will replace the question mark (?) and complete the given number series?
15, 19 , 21, 25 , 27, ?

Ans
1. 31
2. 32
3. 29
4. 30

Question ID : **26433067479**
Option 1 ID : **264330264429**
Option 2 ID : **264330264431**
Option 3 ID : **264330264430**
Option 4 ID : **264330264428**
Status : **Answered**
Chosen Option : **1**

Q.42 Which letter-cluster will replace the question mark (?) to complete the given series?
MMNO, OKPM, ?, SGTI, UEVG

Ans
1. POKI
2. QRIL
3. QIRK
4. PQIJ

Question ID : **264330180763**
Option 1 ID : **264330709022**
Option 2 ID : **264330709020**
Option 3 ID : **264330709021**
Option 4 ID : **264330709019**
Status : **Not Attempted and Marked For Review**
Chosen Option : **--**

Adda247 GET IT ON Google Play

Q.43 **In a certain code language, 'OIL' is coded as 27 and 'CREAM' is coded as 125. How will 'POWDER' be coded in the same language?**

Ans
✗ 1. 225
✓ 2. 216
✗ 3. 198
✗ 4. 169

Question ID : **264330132210**
Option 1 ID : **264330517938**
Option 2 ID : **264330517937**
Option 3 ID : **264330517936**
Option 4 ID : **264330517935**
Status : **Not Attempted and Marked For Review**
Chosen Option : **--**

Q.44 **Given below are two statements and two conclusions. Take the statements to be true even if they are at variance with commonly known facts, and decide whether the conclusion(s) follow(s) the given statements.**
Statements:
Some cakes are biscuits.
Some biscuits are chocolates.
Conclusions:
I. Some biscuits are cakes.
II. Some cakes are chocolates.

Ans
✗ 1. Both the conclusions follow
✗ 2. Only conclusion II follows
✗ 3. Neither conclusion I nor II follows
✓ 4. Only conclusion I follows

Question ID : **26433056639**
Option 1 ID : **264330221542**
Option 2 ID : **264330221541**
Option 3 ID : **264330221543**
Option 4 ID : **264330221540**
Status : **Answered**
Chosen Option : **1**

Q.45 **If I denotes '÷', J denotes 'x', K denotes '−' and L denotes '+', then what will come in place of '?' in the following equation?**

(35 I 5) J 9 K 23 L 39 K (3 J 8) = ?

Ans
✗ 1. 60
✗ 2. 59
✗ 3. 51
✓ 4. 55

Question ID : **264330145339**
Option 1 ID : **264330569612**
Option 2 ID : **264330569614**
Option 3 ID : **264330569613**
Option 4 ID : **264330569611**
Status : **Answered**
Chosen Option : **4**

Adda247 GET IT ON Google Play

Q.46

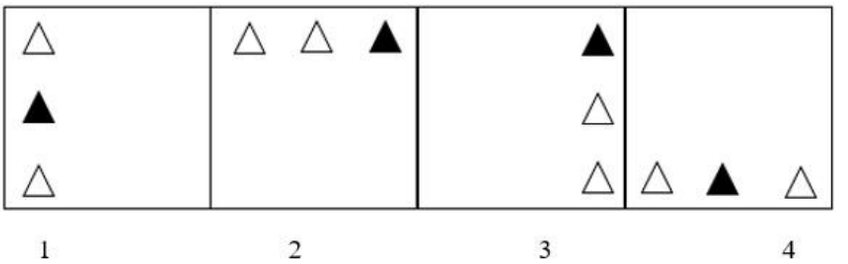

Which of the given figures when placed in the 5th position would continue the series that is established by the first four figures?

Ans

✗ 1.

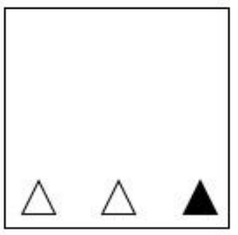

✗ 2.

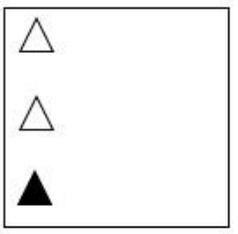

✓ 3.

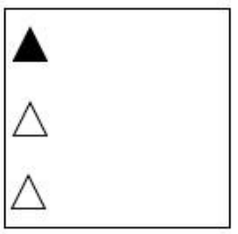

✗ 4.

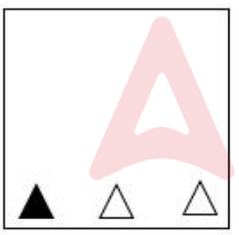

Adda247

Question ID : **26433087307**
Option 1 ID : **264330342867**
Option 2 ID : **264330342866**
Option 3 ID : **264330342865**
Option 4 ID : **264330342868**
Status : **Not Attempted and Marked For Review**
Chosen Option : **--**

Adda247 GET IT ON Google Play

Q.47 **A @ B means 'A is the husband of B'**
A & B means 'A is the mother of B'
A # B means 'A is the daughter of B'
If Q @ M & Y @ J # R & Z, then how is Y related to Z?

Ans
✗ 1. Brother's wife
✗ 2. Father's sister
✓ 3. Sister's husband
✗ 4. Father

Question ID : **264330126024**
Option 1 ID : **264330493768**
Option 2 ID : **264330493769**
Option 3 ID : **264330493771**
Option 4 ID : **264330493770**
Status : **Not Attempted and Marked For Review**
Chosen Option : **--**

Q.48

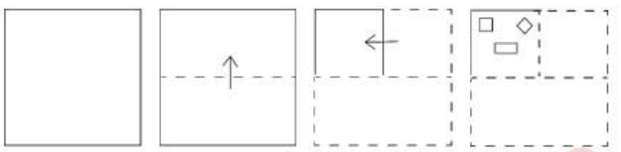

A paper is folded and cut as shown below. How will it appear when unfolded?

Ans
✓ 1.
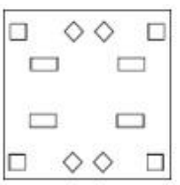
✗ 2.
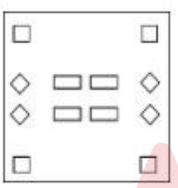
✗ 3.
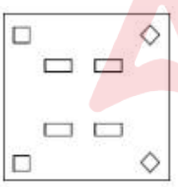
✗ 4.
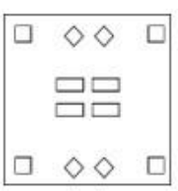

Question ID : **264330103002**
Option 1 ID : **264330404399**
Option 2 ID : **264330404398**
Option 3 ID : **264330404397**
Option 4 ID : **264330404400**
Status : **Not Attempted and Marked For Review**
Chosen Option : **--**

Q.49

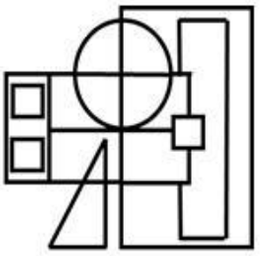

Select the option figure which is embedded in the given figure as its part (rotation is NOT allowed).

Ans

✗ 1. 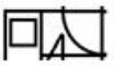

✗ 2. 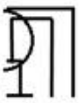

✗ 3. 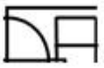

✓ 4. 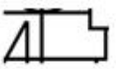

Question ID : **264330145465**
Option 1 ID : **264330570117**
Option 2 ID : **264330570118**
Option 3 ID : **264330570116**
Option 4 ID : **264330570115**
Status : **Not Attempted and Marked For Review**
Chosen Option : **--**

Q.50 In a certain code language, 'HIGHLY' is written as 'GRHYOH' and 'CLEVER' is written as 'EOCRVV'. How will 'HORROR' be written in that language?

Ans
✗ 1. JRLPDB
✓ 2. RLHRLR
✗ 3. JPRDER
✗ 4. RKJPED

Question ID : **26433074763**
Option 1 ID : **264330293142**
Option 2 ID : **264330293141**
Option 3 ID : **264330293143**
Option 4 ID : **264330293140**
Status : **Not Answered**
Chosen Option : **--**

Section : **General Knowledge and General Awareness**

Adda247 GET IT ON Google Play

Q.1 **In India, which of the following modes of transportation reduces trans-shipment losses and delays in supply of petroleum and gas?**

Ans
✔ 1. Pipeline
✘ 2. Roadways
✘ 3. Railways
✘ 4. Waterways

Question ID : **264330132720**
Option 1 ID : **264330519978**
Option 2 ID : **264330519977**
Option 3 ID : **264330519975**
Option 4 ID : **264330519976**
Status : **Answered**
Chosen Option : **1**

Q.2 **From which country has the concept of Martial Law, which restricts Fundamental rights, borrowed?**

Ans
✔ 1. The UK
✘ 2. The USSR
✘ 3. China
✘ 4. Japan

Question ID : **264330113392**
Option 1 ID : **264330445654**
Option 2 ID : **264330445656**
Option 3 ID : **264330445655**
Option 4 ID : **264330445653**
Status : **Answered**
Chosen Option : **4**

Q.3 **Copacabana beach is situated in _____.**

Ans
✘ 1. Peru
✘ 2. Australia
✘ 3. Mexico
✔ 4. Brazil

Question ID : **26433054947**
Option 1 ID : **264330214774**
Option 2 ID : **264330214772**
Option 3 ID : **264330214775**
Option 4 ID : **264330214773**
Status : **Not Attempted and Marked For Review**
Chosen Option : **--**

Q.4 **Which of the following is the most widely used method for refining impure metals?**

Ans
✘ 1. Vapour-Phase Refining
✘ 2. Poling Refining
✔ 3. Electrolytic Refining
✘ 4. Liquidation Refining

Question ID : **264330131684**
Option 1 ID : **264330515835**
Option 2 ID : **264330515838**
Option 3 ID : **264330515836**
Option 4 ID : **264330515837**
Status : **Answered**
Chosen Option : **3**

Adda247 GET IT ON Google Play

Q.5 Which of the following is the correct statement?

Ans
✔ 1. Joule is the unit of work
✘ 2. The unit of energy is the watt.
✘ 3. Joule/ second is also a unit of energy.
✘ 4. The unit of power is joule/newton.

Question ID : **264330111860**
Option 1 ID : **264330439527**
Option 2 ID : **264330439526**
Option 3 ID : **264330439528**
Option 4 ID : **264330439525**
Status : **Answered**
Chosen Option : **1**

Q.6 Which of the following microfinance institutions was established in India at the time of independence?

Ans
✘ 1. Joint Liability Group
✔ 2. Rural Cooperatives
✘ 3. Self Help Group
✘ 4. Grameen Model Bank

Question ID : **264330145234**
Option 1 ID : **264330569192**
Option 2 ID : **264330569191**
Option 3 ID : **264330569193**
Option 4 ID : **264330569194**
Status : **Not Attempted and Marked For Review**
Chosen Option : **--**

Q.7 'The Race of my Life' is the autobiography of which of the following sportsmen?

Ans
✘ 1. PT Usha
✘ 2. Mary Kom
✔ 3. Milkha Singh
✘ 4. Saurav Ganguly

Question ID : **26433071672**
Option 1 ID : **264330281115**
Option 2 ID : **264330281114**
Option 3 ID : **264330281113**
Option 4 ID : **264330281112**
Status : **Answered**
Chosen Option : **3**

Q.8 Which of the following has been INCORRECTLY listed as a condition for becoming a citizen of India?

Ans
✘ 1. Citizenship by birth
✘ 2. Citizenship by naturalisation
✔ 3. Citizenship through acquisition of property
✘ 4. Citizenship by descent

Question ID : **264330130475**
Option 1 ID : **264330511011**
Option 2 ID : **264330511014**
Option 3 ID : **264330511013**
Option 4 ID : **264330511012**
Status : **Answered**
Chosen Option : **3**

Adda247 GET IT ON Google Play

Q.9 Which British scientist is known for developing the principle of holography in 1947 to improve the resolution of the electron microscope?

Ans
✗ 1. Werner Heisenberg
✗ 2. Lloyd Cross
✓ 3. Dennis Gabor
✗ 4. Charles Towns

Question ID : **264330141668**
Option 1 ID : **264330554994**
Option 2 ID : **264330554993**
Option 3 ID : **264330554992**
Option 4 ID : **264330554991**
Status : **Answered**
Chosen Option : **3**

Q.10 The 'Tripartite struggle' was between Gurjara Pratiharas in North India, Palas in Eastern India and _____ in South India.

Ans
✗ 1. Marathas
✓ 2. Rashtrakutas
✗ 3. Cholas
✗ 4. Cheras

Question ID : **264330165356**
Option 1 ID : **264330648506**
Option 2 ID : **264330648505**
Option 3 ID : **264330648504**
Option 4 ID : **264330648503**
Status : **Answered**
Chosen Option : **2**

Q.11 Who is the author of the novel 'The Moor's Last Sigh'?

Ans
✗ 1. VS Naipaul
✗ 2. John Keay
✗ 3. Kiran Doshi
✓ 4. Salman Rushdie

Question ID : **264330145174**
Option 1 ID : **264330568951**
Option 2 ID : **264330568953**
Option 3 ID : **264330568954**
Option 4 ID : **264330568952**
Status : **Answered**
Chosen Option : **4**

Q.12 Which of the following dances is based on Rasleela themes of Radha and Krishna?

Ans
✓ 1. Manipuri dance
✗ 2. Sattriya dance
✗ 3. Mohiniyattam
✗ 4. Kathak

Question ID : **264330164790**
Option 1 ID : **264330646287**
Option 2 ID : **264330646289**
Option 3 ID : **264330646290**
Option 4 ID : **264330646288**
Status : **Answered**
Chosen Option : **3**

Adda247 GET IT ON Google Play

Q.13 Who among the following was the last Mauryan ruler and was killed by his commander-in-chief?

Ans
✗ 1. Shatadhanvan
✗ 2. Bindusara
✓ 3. Brihadratha
✗ 4. Dashratha

Question ID : **264330165558**
Option 1 ID : **264330649314**
Option 2 ID : **264330649312**
Option 3 ID : **264330649313**
Option 4 ID : **264330649311**
Status : **Not Attempted and Marked For Review**
Chosen Option : **--**

Q.14 Which writ is issued when the court finds that there is unlawful arrest of a person?

Ans
✗ 1. Prohibition
✗ 2. Mandamus
✗ 3. Quo warranto
✓ 4. Habeas corpus

Question ID : **264330116397**
Option 1 ID : **264330457675**
Option 2 ID : **264330457674**
Option 3 ID : **264330457676**
Option 4 ID : **264330457673**
Status : **Answered**
Chosen Option : **4**

Q.15 Who among the following founded an expatriate Communist Party of India at Tashkent in 1920?

Ans
✗ 1. PC Joshi
✗ 2. Shripad Amrut Dange
✗ 3. Jolly Kaul
✓ 4. MN Roy

Question ID : **264330106615**
Option 1 ID : **264330418762**
Option 2 ID : **264330418761**
Option 3 ID : **264330418763**
Option 4 ID : **264330418764**
Status : **Answered**
Chosen Option : **4**

Adda247 GET IT ON Google Play

Q.16 Which of the following statements is correct?

Ans
✗ 1. The transport of male gametes in Gymnosperms occurs through water.
✓ 2. The transport of male gametes in bryophytes and pteridophytes occurs through water.
✗ 3. The transport of male gametes in bryophytes and pteridophytes occurs through air.
✗ 4. The transport of male gametes in angiosperms occurs through water.

Question ID : **26433089668**
Option 1 ID : **264330352173**
Option 2 ID : **264330352176**
Option 3 ID : **264330352175**
Option 4 ID : **264330352174**
Status : **Not Attempted and Marked For Review**
Chosen Option : **--**

Q.17 Which Union Territory recorded the highest male literacy rate, according to the 2011 Census?

Ans
✗ 1. Daman and Diu
✗ 2. Delhi
✗ 3. Andaman and Nicobar Islands
✓ 4. Lakshadweep

Question ID : **264330110659**
Option 1 ID : **264330434916**
Option 2 ID : **264330434913**
Option 3 ID : **264330434915**
Option 4 ID : **264330434914**
Status : **Answered**
Chosen Option : **2**

Q.18 Pandit Ravi Shankar popularised which instrument in particular all over the world?

Ans
✓ 1. Sitar
✗ 2. Tabla
✗ 3. Veena
✗ 4. Harmonium

Question ID : **26433074853**
Option 1 ID : **264330293503**
Option 2 ID : **264330293500**
Option 3 ID : **264330293501**
Option 4 ID : **264330293502**
Status : **Answered**
Chosen Option : **1**

Adda247

Adda247 GET IT ON Google Play

Q.19 According to the Census of India 2011, which metropolitan city has the highest population?

Ans
✔ 1. Mumbai
✘ 2. Kolkata
✘ 3. Chennai
✘ 4. Patna

Question ID : **264330166806**
Option 1 ID : **264330654259**
Option 2 ID : **264330654261**
Option 3 ID : **264330654260**
Option 4 ID : **264330654262**
Status : **Answered**
Chosen Option : **1**

Q.20 Ker and Garia Puja are traditional tribal festivals of which state?

Ans
✘ 1. Jharkhand
✘ 2. Manipur
✘ 3. Odisha
✔ 4. Tripura

Question ID : **264330164806**
Option 1 ID : **264330646351**
Option 2 ID : **264330646354**
Option 3 ID : **264330646352**
Option 4 ID : **264330646353**
Status : **Not Attempted and Marked For Review**
Chosen Option : **--**

Q.21 Which company has been given the responsibility of construction, operation and maintenance of the Hazira-Vijaipur-Jagdishpur (HVJ) pipeline project?

Ans
✘ 1. TATA Petrodyne Limited (TPL)
✘ 2. Oil and Natural Gas Corporation (ONGC)
✔ 3. Gas Authority of India (GAIL)
✘ 4. Reliance Industries Limited (RIL)

Question ID : **264330111326**
Option 1 ID : **264330437390**
Option 2 ID : **264330437389**
Option 3 ID : **264330437392**
Option 4 ID : **264330437391**
Status : **Not Attempted and Marked For Review**
Chosen Option : **--**

Adda247 GET IT ON Google Play

Q.22 **Mawsynram, the place that receives the highest rainfall in the world, is situated in which hills?**

Ans
✗ 1. Patkai Hills
✗ 2. Mishmi Hills
✗ 3. Rajmahal Hills
✓ 4. Khasi Hills

Question ID : **264330119785**
Option 1 ID : **264330469418**
Option 2 ID : **264330469415**
Option 3 ID : **264330469416**
Option 4 ID : **264330469417**
Status : **Answered**
Chosen Option : **4**

Q.23 **Which of the following organisations was founded in Poona, Satara and other towns of Maharashtra that worked against Brahmanical orthodoxy and tried to reform Hinduism?**

Ans
✗ 1. Brahmo Samaj
✓ 2. Paramahansa Mandali
✗ 3. Ramakrishna Mission
✗ 4. Arya Samaj

Question ID : **264330165399**
Option 1 ID : **264330648678**
Option 2 ID : **264330648675**
Option 3 ID : **264330648676**
Option 4 ID : **264330648677**
Status : **Answered**
Chosen Option : **4**

Q.24 **In 1784, who discovered the composition of water through his experiment with hydrogen and oxygen?**

Ans
✓ 1. Henry Cavendish
✗ 2. Herbert C Brown
✗ 3. Joseph Priestley
✗ 4. John Dalton

Question ID : **264330145222**
Option 1 ID : **264330569146**
Option 2 ID : **264330569143**
Option 3 ID : **264330569145**
Option 4 ID : **264330569144**
Status : **Answered**
Chosen Option : **1**

Adda247 GET IT ON Google Play

Q.25 Under which strata do trees fall?

Ans
1. Second vertical
2. Top vertical
3. Middle vertical
4. Bottom vertical

Question ID : **264330145214**
Option 1 ID : **264330569112**
Option 2 ID : **264330569111**
Option 3 ID : **264330569113**
Option 4 ID : **264330569114**
Status : **Not Attempted and Marked For Review**
Chosen Option : **--**

Q.26 The fundamental duties were added in the Indian Constitution on the recommendation of the:

Ans
1. Balwant Rai Mehta Committee
2. Bibek Debroy Committee
3. LM Singhvi Committee
4. Sardar Swaran Singh Committee

Question ID : **264330111511**
Option 1 ID : **264330438129**
Option 2 ID : **264330438132**
Option 3 ID : **264330438131**
Option 4 ID : **264330438130**
Status : **Answered**
Chosen Option : **4**

Q.27 Which of the following is the correct formula for moment of inertia?

Ans
1. $I = mr^2$
2. $I = rm^2$
3. $I = m/ r^2$
4. $I = 2mr$

Question ID : **264330111862**
Option 1 ID : **264330439534**
Option 2 ID : **264330439536**
Option 3 ID : **264330439533**
Option 4 ID : **264330439535**
Status : **Answered**
Chosen Option : **1**

Q.28 Which of the following Articles of the Indian Constitution deals with the relationship between the Prime Minister and the President?

Ans
1. Article 45
2. Article 25
3. Article 35
4. Article 75

Question ID : **264330113416**
Option 1 ID : **264330445749**
Option 2 ID : **264330445751**
Option 3 ID : **264330445752**
Option 4 ID : **264330445750**
Status : **Answered**
Chosen Option : **4**

Adda247 GET IT ON Google Play

Q.29 India's rank in Tokyo Olympic 2020 is:

Ans
✗ 1. 49
✓ 2. 48
✗ 3. 47
✗ 4. 46

Question ID : **264330109684**
Option 1 ID : **264330431016**
Option 2 ID : **264330431015**
Option 3 ID : **264330431014**
Option 4 ID : **264330431013**
Status : **Not Attempted and Marked For Review**
Chosen Option : **--**

Q.30 In which of the following years was the Muslim League formed?

Ans
✗ 1. 1915
✗ 2. 1909
✓ 3. 1906
✗ 4. 1912

Question ID : **264330112345**
Option 1 ID : **264330441465**
Option 2 ID : **264330441467**
Option 3 ID : **264330441468**
Option 4 ID : **264330441466**
Status : **Answered**
Chosen Option : **2**

Q.31 The Chambal, Hindon and Tons rivers are tributaries of the river:

Ans
✓ 1. Yamuna
✗ 2. Mahanadi
✗ 3. Kaveri
✗ 4. Tapi

Question ID : **264330169992**
Option 1 ID : **264330666643**
Option 2 ID : **264330666645**
Option 3 ID : **264330666644**
Option 4 ID : **264330666646**
Status : **Not Attempted and Marked For Review**
Chosen Option : **--**

Adda247

Adda247 GET IT ON Google Play

Q.32 Prabhat Sarma, a recipient of Sangeet Natak Akademi Award, was a _____ player from Assam.

Ans
1. Ghatam ✗
2. Flute ✓
3. Tabla ✗
4. sarangi ✗

Question ID : **264330145158**
Option 1 ID : **264330568890**
Option 2 ID : **264330568887**
Option 3 ID : **264330568889**
Option 4 ID : **264330568888**
Status : **Not Attempted and Marked For Review**
Chosen Option : **--**

Q.33 Mehrangarh fort is located in which of the following cities?

Ans
1. Jaipur ✗
2. Kota ✗
3. Jodhpur ✓
4. Bikaner ✗

Question ID : **264330164850**
Option 1 ID : **264330646528**
Option 2 ID : **264330646529**
Option 3 ID : **264330646530**
Option 4 ID : **264330646527**
Status : **Not Attempted and Marked For Review**
Chosen Option : **--**

Q.34 During a game of hockey, following an offence, if a player is shown a yellow card then he will be sent off the pitch for _____.

Ans
1. 5 minutes ✓
2. 6 minutes ✗
3. 4 minutes ✗
4. 3 minutes ✗

Question ID : **264330109854**
Option 1 ID : **264330431695**
Option 2 ID : **264330431696**
Option 3 ID : **264330431694**
Option 4 ID : **264330431693**
Status : **Answered**
Chosen Option : **1**

Adda247

Adda247 GET IT ON Google Play

Q.35 Trade liberalisation has helped India improve its _____ in industries with medium-to-high technology content.

Ans
1. imports
2. fuel efficiency
3. labour intensity
4. comparative advantage

Question ID : **26433064580**
Option 1 ID : **264330252912**
Option 2 ID : **264330252915**
Option 3 ID : **264330252913**
Option 4 ID : **264330252914**
Status : **Answered**
Chosen Option : **1**

Q.36 Which of the following five-year plan addressed the issue of removal of poverty as a chief objective for the first time?

Ans
1. Fourth Five-year Plan
2. Third Five-year Plan
3. Sixth Five-year Plan
4. Fifth Five-year Plan

Question ID : **264330145228**
Option 1 ID : **264330569168**
Option 2 ID : **264330569167**
Option 3 ID : **264330569170**
Option 4 ID : **264330569169**
Status : **Answered**
Chosen Option : **4**

Q.37 Which of the following was the first B vitamin discovered in 1897 that is essential in amino acid and carbohydrate metabolism and is active in energy production reactions?

Ans
1. Biotin
2. Riboflavin
3. Thiamine
4. Folate

Question ID : **264330145202**
Option 1 ID : **264330569065**
Option 2 ID : **264330569064**
Option 3 ID : **264330569063**
Option 4 ID : **264330569066**
Status : **Not Attempted and Marked For Review**
Chosen Option : **--**

Adda247 GET IT ON Google Play

Q.38 **Identify the cultural festival on the basis of given clues:**
i) This festival brings together craftsmen like potters, embroiderers, weavers, wood carvers, metal workers, stone smiths and painters from all over India on one platform in Haryana.
ii) This crafts mela is held in February every year and provides a glimpse of the state's cultural heritage and recent achievements.

Ans
✗ 1. Kapil Muni Fair
✗ 2. Shamlaji Fair
✗ 3. Chitra Vichitra Fair
✓ 4. Surajkund Mela

Question ID : **26433054217**
Option 1 ID : **264330211853**
Option 2 ID : **264330211852**
Option 3 ID : **264330211855**
Option 4 ID : **264330211854**
Status : **Not Attempted and Marked For Review**
Chosen Option : **--**

Q.39 **The duration of the 12th five year plan was from _____ to _____.**

Ans
✓ 1. 2012 - 2017
✗ 2. 1987 - 1992
✗ 3. 2007 - 2012
✗ 4. 1990 - 1995

Question ID : **264330145251**
Option 1 ID : **264330569259**
Option 2 ID : **264330569262**
Option 3 ID : **264330569260**
Option 4 ID : **264330569261**
Status : **Answered**
Chosen Option : **1**

Q.40 **Manisha Kalyan is associated with which of the following sports events?**

Ans
✓ 1. Football
✗ 2. Hockey
✗ 3. Cricket
✗ 4. Chess

Question ID : **264330109689**
Option 1 ID : **264330431033**
Option 2 ID : **264330431034**
Option 3 ID : **264330431035**
Option 4 ID : **264330431036**
Status : **Not Attempted and Marked For Review**
Chosen Option : **--**

Adda247 GET IT ON Google Play

Q.41 A Governor shall, notwithstanding the expiration of his term, continue to hold office until _____.

Ans
✗ 1. the President's consent
✗ 2. the Legislative Secretary takes charge
✓ 3. his/her successor enters his/her office
✗ 4. he/she has aid and advice of the Chief Minister

Question ID : **264330145265**
Option 1 ID : **264330569316**
Option 2 ID : **264330569315**
Option 3 ID : **264330569318**
Option 4 ID : **264330569317**
Status : **Answered**
Chosen Option : **1**

Q.42 A government budget shows a primary deficit of ₹6,900 crore. The revenue expenditure on interest payment is ₹400 crore. Fiscal deficit is equal to:

Ans
✗ 1. ₹6,500 crore
✓ 2. ₹7,300 crore
✗ 3. ₹7,100 crore
✗ 4. ₹6,900 crore

Question ID : **264330145254**
Option 1 ID : **264330569272**
Option 2 ID : **264330569271**
Option 3 ID : **264330569274**
Option 4 ID : **264330569273**
Status : **Answered**
Chosen Option : **2**

Q.43 The office of Diwan-i-Insha dealt with which affair in administration?

Ans
✓ 1. State correspondence
✗ 2. Military
✗ 3. Finance
✗ 4. Religious affairs

Question ID : **264330109006**
Option 1 ID : **264330428301**
Option 2 ID : **264330428303**
Option 3 ID : **264330428304**
Option 4 ID : **264330428302**
Status : **Not Attempted and Marked For Review**
Chosen Option : **--**

Q.44 The earth's perihelion occurs in:

Ans
✗ 1. July
✗ 2. October
✓ 3. January
✗ 4. September

Question ID : **264330131737**
Option 1 ID : **264330516048**
Option 2 ID : **264330516050**
Option 3 ID : **264330516047**
Option 4 ID : **264330516049**
Status : **Answered**
Chosen Option : **4**

Adda247 GET IT ON Google Play

Q.45 **Guru Bipin Singh, who received the honour of Sangeet Natak Akademi Award in 1966 and the Kalidas Samman by Madhya Pradesh Government, was an exponent of which of the following Indian classical dance forms?**

Ans
✗ 1. Odissi
✓ 2. Manipuri
✗ 3. Kuchipudi
✗ 4. Kathak

Question ID : **264330145153**
Option 1 ID : **264330568867**
Option 2 ID : **264330568870**
Option 3 ID : **264330568869**
Option 4 ID : **264330568868**
Status : **Answered**
Chosen Option : **2**

Q.46 **Who among the following was the youngest recipient of the Padma Vibhushan award in dance in 1984?**

Ans
✓ 1. Birju Maharaj
✗ 2. Rajendra Gangani
✗ 3. Abhimanyu Lal
✗ 4. Ehshan Hilal

Question ID : **26433054504**
Option 1 ID : **264330213002**
Option 2 ID : **264330213000**
Option 3 ID : **264330213003**
Option 4 ID : **264330213001**
Status : **Not Attempted and Marked For Review**
Chosen Option : **--**

Q.47 **When was the Indian Meteorological Department,Which collects data on temperature, rainfall, wind, etc., and makes weather forecasts, established by the Government of India?**

Ans
✗ 1. 1879
✗ 2. 1876
✓ 3. 1875
✗ 4. 1873

Question ID : **264330145191**
Option 1 ID : **264330569022**
Option 2 ID : **264330569021**
Option 3 ID : **264330569020**
Option 4 ID : **264330569019**
Status : **Not Attempted and Marked For Review**
Chosen Option : **--**

Adda247 GET IT ON Google Play

Q.48 What is the percentage of proteins in the cell membrane?

Ans
✗ 1. 60-80%
✗ 2. 80-100%
✗ 3. 20-40%
✓ 4. 40-60%

Question ID : **26433086610**
Option 1 ID : **264330340083**
Option 2 ID : **264330340084**
Option 3 ID : **264330340081**
Option 4 ID : **264330340082**
Status : **Answered**
Chosen Option : **4**

Q.49 Syed Modi India International is organised in which sporting event?

Ans
✗ 1. Kabaddi
✗ 2. Volleyball
✗ 3. Chess
✓ 4. Badminton

Question ID : **264330119247**
Option 1 ID : **264330467278**
Option 2 ID : **264330467275**
Option 3 ID : **264330467277**
Option 4 ID : **264330467276**
Status : **Not Attempted and Marked For Review**
Chosen Option : **--**

Q.50 Which dance form of Goa is also known as the 'Warrior Dance'?

Ans
✗ 1. Bihu
✗ 2. Lavani
✓ 3. Ghode Modni
✗ 4. Rauf

Question ID : **26433092388**
Option 1 ID : **264330362841**
Option 2 ID : **264330362844**
Option 3 ID : **264330362842**
Option 4 ID : **264330362843**
Status : **Answered**
Chosen Option : **3**

Section : **Quantitative Aptitude**

Adda247 GET IT ON Google Play

Q.1 **Sukhvir purchased some perishable items for sale but 30% of those items could not be sold and went bad. However, Sukhvir managed to sell the rest of the items at a price that helped him earn an overall profit of 19%. At what percentage above the cost price of each item purchased by Sukhvir did he sell each of the items that did not go bad?**

Ans
✗ 1. 49%
✓ 2. 70%
✗ 3. 63%
✗ 4. 75%

Question ID : **264330103260**
Option 1 ID : **264330405346**
Option 2 ID : **264330405347**
Option 3 ID : **264330405345**
Option 4 ID : **264330405348**
Status : **Not Attempted and Marked For Review**
Chosen Option : **--**

Q.2 **An item with a marked price of ₹1,940 was sold at a discount of 15%. At what price (in ₹) was the item sold?**

Ans
✗ 1. 1659
✗ 2. 1639
✓ 3. 1649
✗ 4. 1654

Question ID : **264330131157**
Option 1 ID : **264330513739**
Option 2 ID : **264330513741**
Option 3 ID : **264330513740**
Option 4 ID : **264330513742**
Status : **Answered**
Chosen Option : **3**

Q.3 **A hostel mess requires 217 eggs for a week. How many eggs will it require in total for the months of July, August and September?**

Ans
✗ 1. 2821
✗ 2. 2883
✓ 3. 2852
✗ 4. 2790

Question ID : **264330103974**
Option 1 ID : **264330408197**
Option 2 ID : **264330408200**
Option 3 ID : **264330408198**
Option 4 ID : **264330408199**
Status : **Answered**
Chosen Option : **1**

Adda247 GET IT ON Google Play

Q.4 **Find the greatest number which when divides 261, 853 and 1221, leaves a remainder of 5 in each case.**

Ans
✗ 1. 19
✗ 2. 18
✗ 3. 17
✓ 4. 16

Question ID : **26433073062**
Option 1 ID : **264330286443**
Option 2 ID : **264330286442**
Option 3 ID : **264330286441**
Option 4 ID : **264330286440**
Status : **Not Attempted and Marked For Review**
Chosen Option : **--**

Q.5

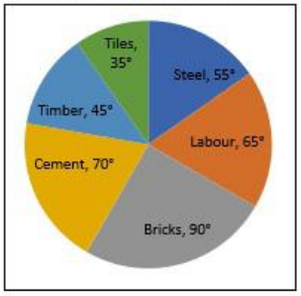

Study the given pie-chart and answer the question that follows.
The pie-chart shows total expenditure of ₹3,00,00,000 on different items for constructing a flat in a town.

The percentage of the total expenditure on Labour and Timber is:

Ans
✓ 1. $30\frac{5}{9}\%$
✗ 2. $30\frac{1}{3}\%$
✗ 3. $30\frac{1}{9}\%$
✗ 4. $30\frac{7}{9}\%$

Question ID : **264330158282**
Option 1 ID : **264330620488**
Option 2 ID : **264330620490**
Option 3 ID : **264330620487**
Option 4 ID : **264330620489**
Status : **Not Attempted and Marked For Review**
Chosen Option : **--**

Adda247 GET IT ON Google Play

Q.6 What is the number of valid votes cast in favour of a candidate in an election, if the candidate received 75% of the total valid votes, and 5% of the total votes were declared invalid, given that the total number of voters was 1,46,000?

Ans
✗ 1. 1,06,650
✗ 2. 1,10,250
✓ 3. 1,04,025
✗ 4. 1,08,850

Question ID : **264330157711**
Option 1 ID : **264330618205**
Option 2 ID : **264330618203**
Option 3 ID : **264330618206**
Option 4 ID : **264330618204**
Status : **Not Attempted and Marked For Review**
Chosen Option : **--**

Q.7 A conical shape vessel has a radius of 21 cm and has a slant height of 25 cm. If the curved part of the vessel is to be painted white, find the cost (in ₹) of painting at the rate of ₹1.5 per cm^2.

Ans
✓ 1. 2475
✗ 2. 1650
✗ 3. 825
✗ 4. 1250

Question ID : **264330145104**
Option 1 ID : **264330568674**
Option 2 ID : **264330568671**
Option 3 ID : **264330568672**
Option 4 ID : **264330568673**
Status : **Not Attempted and Marked For Review**
Chosen Option : **--**

Q.8 P and Q can do a work together in 30 days. Q and R can do the same work together in 24 days and R and P together in 20 days. They started the work together, but Q and R left after 10 days. How many more days will P take to finish the remaining work?

Ans
✗ 1. 23
✗ 2. 21
✓ 3. 18
✗ 4. 19

Question ID : **264330122719**
Option 1 ID : **264330480974**
Option 2 ID : **264330480973**
Option 3 ID : **264330480971**
Option 4 ID : **264330480972**
Status : **Not Attempted and Marked For Review**
Chosen Option : **--**

Adda247 GET IT ON Google Play

Q.9 **Find the greatest possible length (in metres) that can be used to exactly measure the lengths 6 m, 5 m 25 cm and 12 m 50 cm.**

Ans
✔ 1. 0.25 m
✘ 2. 0.75 m
✘ 3. 0.90 m
✘ 4. 0.35 m

Question ID : **26433073063**
Option 1 ID : **264330286447**
Option 2 ID : **264330286445**
Option 3 ID : **264330286444**
Option 4 ID : **264330286446**
Status : **Not Attempted and Marked For Review**
Chosen Option : **--**

Q.10 **In a village election, Sharuk got 80% of the total valid votes. 10% of the votes were invalid. If the total number of votes was 4500, then find the number of valid votes the other candidate got.**

Ans
✘ 1. 620
✘ 2. 450
✘ 3. 530
✔ 4. 810

Question ID : **264330145071**
Option 1 ID : **264330568540**
Option 2 ID : **264330568539**
Option 3 ID : **264330568541**
Option 4 ID : **264330568542**
Status : **Not Attempted and Marked For Review**
Chosen Option : **--**

Q.11 **What will be the difference between the total surface area and the curved surface area of a hemisphere having 4 cm diameter?**

Ans
✘ 1. 5π cm^2
✘ 2. 8π cm^2
✔ 3. 4π cm^2
✘ 4. 4.4π cm^2

Question ID : **264330104374**
Option 1 ID : **264330409800**
Option 2 ID : **264330409798**
Option 3 ID : **264330409797**
Option 4 ID : **264330409799**
Status : **Not Attempted and Marked For Review**
Chosen Option : **--**

Adda247 GET IT ON Google Play

Q.12 **A can do a piece of work in 8 days, while B can do it in 7 days. If they work at it alternately beginning with A, then in how many days will the work be completed?**

Ans

✗ 1. 8

✗ 2. $8\frac{1}{2}$

✓ 3. $7\frac{1}{2}$

✗ 4. 7

Question ID : **26433082414**
Option 1 ID : **264330323491**
Option 2 ID : **264330323492**
Option 3 ID : **264330323490**
Option 4 ID : **264330323489**
Status : **Answered**
Chosen Option : **3**

Q.13 The cost of painting the total surface area of a 30 m high solid right circular cylinder at the rate of ₹25 per m^2 is ₹18,425. What is the volume (in m^3) of this cylinder [use $\pi = \frac{22}{7}$]?

Ans

✗ 1. 1145

✗ 2. 1210

✓ 3. 1155

✗ 4. 1122

Question ID : **264330122876**
Option 1 ID : **264330481571**
Option 2 ID : **264330481574**
Option 3 ID : **264330481573**
Option 4 ID : **264330481572**
Status : **Not Attempted and Marked For Review**
Chosen Option : **--**

Q.14 **What is the length (in cm) of the transverse common tangent between two circles with radii 6 cm and 4 cm, given that the distance between their centres is 14 cm?**

Ans

✗ 1. $2\sqrt{6}$

✓ 2. $4\sqrt{6}$

✗ 3. $5\sqrt{6}$

✗ 4. $3\sqrt{6}$

Question ID : **264330163486**
Option 1 ID : **264330641203**
Option 2 ID : **264330641205**
Option 3 ID : **264330641206**
Option 4 ID : **264330641204**
Status : **Not Attempted and Marked For Review**
Chosen Option : **--**

Adda247 GET IT ON Google Play

Q.15 The value of $(1+\sin^4 A - \cos^4 A)\,\text{cosec}^2 A$ is:

Ans
✗ 1. −2
✓ 2. 2
✗ 3. 1
✗ 4. −1

Question ID : **264330157758**
Option 1 ID : **264330618394**
Option 2 ID : **264330618393**
Option 3 ID : **264330618391**
Option 4 ID : **264330618392**
Status : **Not Attempted and Marked For Review**
Chosen Option : **--**

Q.16 The table given below shows the number of products sold by 4 shopkeepers A, B, C and D on four different days.

Days \ person	A	B	C	D
Monday	1000	800	-	750
Tuesday	500	-	900	650
Wednesday	800	1000	700	-
Thursday	-	1200	800	900

If the total products sold by A and B, including all four days, is 3000 and 3500, respectively, the products sold by B on Tuesday is how many more or less than the products sold by A on Thursday?

Ans
✗ 1. 300 more
✓ 2. 200 less
✗ 3. 200 more
✗ 4. 300 less

Question ID : **264330167246**
Option 1 ID : **264330655982**
Option 2 ID : **264330655979**
Option 3 ID : **264330655980**
Option 4 ID : **264330655981**
Status : **Not Attempted and Marked For Review**
Chosen Option : **--**

Q.17 If an amount of ₹80 becomes ₹96 in 2 years in a bank account which gives simple annual interest, then an amount of ₹62,000 will become _____ in the same account after 5 years.

Ans
✗ 1. ₹88,200
✗ 2. ₹84,600
✗ 3. ₹82,400
✓ 4. ₹93,000

Question ID : **264330117926**
Option 1 ID : **264330463522**
Option 2 ID : **264330463520**
Option 3 ID : **264330463519**
Option 4 ID : **264330463521**
Status : **Not Attempted and Marked For Review**
Chosen Option : **--**

Adda247 GET IT ON Google Play

Q.18 If $a \propto b$, $b \propto \frac{1}{c}$ and $c \propto d$, then the relation between a and d is:

Ans

✔ 1. $a \propto \frac{1}{d}$

✘ 2. $a \propto d$

✘ 3. $a \propto d^2$

✘ 4. $a \propto \sqrt{d}$

Question ID : **264330145072**
Option 1 ID : **264330568544**
Option 2 ID : **264330568543**
Option 3 ID : **264330568545**
Option 4 ID : **264330568546**
Status : **Answered**
Chosen Option : **1**

Q.19 **Study the given table and answer the question that follows.**
The table shows the production of five types of cars P, Q, R, S and T by a company from the year 1989 to 1994.

Type of Car	1989	1990	1991	1992	1993	1994	Total
P	8	20	16	17	21	6	88
Q	16	10	14	12	12	14	78
R	21	17	16	15	13	8	90
S	4	6	10	16	20	31	87
T	25	18	19	30	14	27	133
Total	74	71	75	90	80	86	476

During the period 1989-94, which type of car featured a continuous increase in production?

Ans

✔ 1. S

✘ 2. Q

✘ 3. R

✘ 4. P

Question ID : **264330165465**
Option 1 ID : **264330648942**
Option 2 ID : **264330648940**
Option 3 ID : **264330648941**
Option 4 ID : **264330648939**
Status : **Answered**
Chosen Option : **4**

Q.20 Evaluate $6.9 - [8.6 - \{6.5 - (5.4 - \overline{4.3 - 2})\}]$.

Ans

✘ 1. 1.8

✘ 2. 1.9

✘ 3. 1.6

✔ 4. 1.7

Question ID : **26433063983**
Option 1 ID : **264330250526**
Option 2 ID : **264330250527**
Option 3 ID : **264330250525**
Option 4 ID : **264330250524**
Status : **Not Attempted and Marked For Review**
Chosen Option : **--**

Adda247 GET IT ON Google Play

Q.21 **A thief is noticed by a policeman from a distance of 300 m. The thief starts running and the policeman starts chasing him. The thief and policeman run at the rate of 11 km/h and 13 km/h, respectively. After running for how many kilometres will the policeman be able to catch the thief?**

Ans
✗ 1. 1.65
✗ 2. 1.85
✗ 3. 1.75
✓ 4. 1.95

Question ID : **26433082987**
Option 1 ID : **264330325781**
Option 2 ID : **264330325783**
Option 3 ID : **264330325782**
Option 4 ID : **264330325784**
Status : **Not Attempted and Marked For Review**
Chosen Option : **--**

Q.22 **A sum of ₹1,00,000 was taken from a bank at the rate of 7% p.a to be compounded annually for 5 years. Calculate the compound interest. (Closest to a ₹)**

Ans
✗ 1. ₹40,000
✗ 2. ₹20,963
✗ 3. ₹40,567
✓ 4. ₹40,255

Question ID : **264330145083**
Option 1 ID : **264330568587**
Option 2 ID : **264330568590**
Option 3 ID : **264330568589**
Option 4 ID : **264330568588**
Status : **Not Attempted and Marked For Review**
Chosen Option : **--**

Q.23 **The curved surface area of a cone whose base radius is 7 cm and slant height is 10 cm is:**

Ans
✗ 1. 280 cm^2
✗ 2. 250 cm^2
✗ 3. 300 cm^2
✓ 4. 220 cm^2

Question ID : **264330103753**
Option 1 ID : **264330407319**
Option 2 ID : **264330407318**
Option 3 ID : **264330407320**
Option 4 ID : **264330407317**
Status : **Not Attempted and Marked For Review**
Chosen Option : **--**

Adda247 GET IT ON Google Play

Q.24 A sector of a circle has a central angle of 45° and an arc length of 22 cm. Find the radius of the circle. (Use $\pi = \frac{22}{7}$.)

Ans
- ✗ 1. 32 cm
- ✗ 2. 35 cm
- ✓ 3. 28 cm
- ✗ 4. 36 cm

Question ID : **264330163481**
Option 1 ID : **264330641185**
Option 2 ID : **264330641183**
Option 3 ID : **264330641184**
Option 4 ID : **264330641186**
Status : **Not Attempted and Marked For Review**
Chosen Option : **--**

Q.25 The least common multiple of 210, 336 and 504 is :

Ans
- ✓ 1. 5040
- ✗ 2. 3360
- ✗ 3. 2100
- ✗ 4. 4560

Question ID : **26433066160**
Option 1 ID : **264330259173**
Option 2 ID : **264330259172**
Option 3 ID : **264330259174**
Option 4 ID : **264330259175**
Status : **Not Attempted and Marked For Review**
Chosen Option : **--**

Q.26 The LCM of $\frac{1}{3}, \frac{3}{5}, \frac{4}{7}$ and $\frac{9}{16}$ is:

Ans
- ✓ 1. 36
- ✗ 2. 49
- ✗ 3. 38
- ✗ 4. 81

Question ID : **264330145041**
Option 1 ID : **264330568419**
Option 2 ID : **264330568421**
Option 3 ID : **264330568420**
Option 4 ID : **264330568422**
Status : **Not Attempted and Marked For Review**
Chosen Option : **--**

Adda247 GET IT ON Google Play

Q.27 Study the given table and answer the question that follows.

The table shows the number of students doing various courses in various cities.

City	MBA	MCA	M.Sc.	M.Com.	M.A.	Total
Ahmedabad	1234	1384	1440	1289	1332	6679
Bengaluru	1156	1783	1874	1003	1340	7156
Bhopal	1187	1347	1532	1321	1486	6873
Chennai	1342	1473	1129	1765	1666	7375
New Delhi	1230	1098	1128	1865	1777	7098
Hyderabad	1456	1234	1556	1653	1789	7688
Kolkata	1239	1785	1865	1504	1762	8155

In Chennai, the number of students in MBA is nearly what percentage of students in M.A? (rounded off to 2 digits after decimal)

Ans
✗ 1. 76.25%
✓ 2. 80.55%
✗ 3. 92.12%
✗ 4. 99.23%

Question ID : **264330145102**
Option 1 ID : **264330568663**
Option 2 ID : **264330568664**
Option 3 ID : **264330568665**
Option 4 ID : **264330568666**
Status : **Not Attempted and Marked For Review**
Chosen Option : **--**

Q.28 If $\cos A = \frac{15}{17}, 0 \le A \le 90^\circ$, then the value of $\cot(90^\circ - A)$ is:

Ans
✓ 1. $\frac{8}{15}$
✗ 2. $\frac{2\sqrt{2}}{15}$
✗ 3. $\frac{\sqrt{2}}{15}$
✗ 4. $\frac{7}{15}$

Question ID : **264330157751**
Option 1 ID : **264330618364**
Option 2 ID : **264330618366**
Option 3 ID : **264330618365**
Option 4 ID : **264330618363**
Status : **Answered**
Chosen Option : **1**

Adda247 GET IT ON Google Play

Q.29 Study the given table and answer the question that follows.

The table shows the number of cakes sold by four different bakeries in 4 different months.

Bakery \ Month	August	September	October	November
P	250	241	213	168
Q	175	189	201	122
R	164	145	129	168
S	224	154	184	209

What is the difference between the total number of cakes sold by bakeries Q and S together in September and the total number of cakes sold by bakeries P and R together in November?

Ans
✔ 1. 7
✘ 2. 9
✘ 3. 10
✘ 4. 8

Question ID : **264330158259**
Option 1 ID : **264330620398**
Option 2 ID : **264330620396**
Option 3 ID : **264330620395**
Option 4 ID : **264330620397**
Status : **Not Attempted and Marked For Review**
Chosen Option : **--**

Q.30 **The volume of a right circular cone having a base diameter of 14 cm is 196π cm^3.Find the perpendicular height of this cone**

Ans
✘ 1. 10 cm
✔ 2. 12 cm
✘ 3. 14 cm
✘ 4. 8 cm

Question ID : **264330145117**
Option 1 ID : **264330568724**
Option 2 ID : **264330568725**
Option 3 ID : **264330568726**
Option 4 ID : **264330568723**
Status : **Not Attempted and Marked For Review**
Chosen Option : **--**

Q.31 Find the LCM of $\frac{3}{2}, \frac{81}{16}$ and $\frac{9}{8}$.

Ans
1. $\frac{91}{2}$
2. $\frac{81}{2}$
3. $\frac{111}{2}$
4. $\frac{101}{2}$

Question ID : **26433080080**
Option 1 ID : **264330314269**
Option 2 ID : **264330314268**
Option 3 ID : **264330314271**
Option 4 ID : **264330314270**
Status : **Not Attempted and Marked For Review**
Chosen Option : **--**

Q.32 If $\frac{A}{L}+\frac{M}{B}=1$ and $\frac{B}{M}+\frac{N}{C}=1$, then the value of $\frac{L}{A}+\frac{C}{N}$ is:

Ans
1. $\frac{B}{M}$
2. 0
3. 1
4. $\frac{M}{B}$

Question ID : **264330157777**
Option 1 ID : **264330618470**
Option 2 ID : **264330618468**
Option 3 ID : **264330618467**
Option 4 ID : **264330618469**
Status : **Not Attempted and Marked For Review**
Chosen Option : **--**

Q.33 The perimeter of a sector of a circle is 24 cm and the radius is 3 cm. Calculate the area (in cm^2) of the sector.

Ans
1. 24
2. 33
3. 27
4. 30

Question ID : **264330163482**
Option 1 ID : **264330641187**
Option 2 ID : **264330641190**
Option 3 ID : **264330641188**
Option 4 ID : **264330641189**
Status : **Not Attempted and Marked For Review**
Chosen Option : **--**

Adda247 GET IT ON Google Play

Q.34 **Study the given table and answer the question that follows.**
The table shows the production of five types of cars P, Q, R, S and T by a company from the year 1989 to 1994.

Type of Car	1989	1990	1991	1992	1993	1994	Total
P	8	20	16	17	21	6	88
Q	16	10	14	12	12	14	78
R	21	17	16	15	13	8	90
S	4	6	10	16	20	31	87
T	25	18	19	30	14	27	133
Total	74	71	75	90	80	86	476

During the period 1989-94, which type of car featured a continuous decrease in production?

Ans
✗ 1. S
✗ 2. Q
✓ 3. R
✗ 4. T

Question ID : **264330165466**
Option 1 ID : **264330648945**
Option 2 ID : **264330648943**
Option 3 ID : **264330648944**
Option 4 ID : **264330648946**
Status : **Not Attempted and Marked For Review**
Chosen Option : **--**

Q.35 Find the value of $\frac{\cos 65^\circ}{\sin 25^\circ} + \frac{5\sin 19^\circ}{\cos 71^\circ} - \frac{3\cos 28^\circ}{\sin 62^\circ}$.

Ans
✗ 1. 2
✗ 2. 0
✗ 3. 1
✓ 4. 3

Question ID : **264330158292**
Option 1 ID : **264330620529**
Option 2 ID : **264330620527**
Option 3 ID : **264330620528**
Option 4 ID : **264330620530**
Status : **Not Attempted and Marked For Review**
Chosen Option : **--**

Q.36 **Swastik saves 20% of his income while spends the remaining amount on food, rent, education and shopping. 15% of the income is spent on food, while ₹12,800 is spent on rent, ₹32,000 on education and ₹7,200 on shopping. The amount spent on shopping is 11.25% of the total expenditure. How much money (in ₹) is spent on food?**

Ans
✗ 1. 9600
✗ 2. 10800
✓ 3. 12000
✗ 4. 15000

Question ID : **264330103315**
Option 1 ID : **264330405567**
Option 2 ID : **264330405568**
Option 3 ID : **264330405565**
Option 4 ID : **264330405566**
Status : **Not Attempted and Marked For Review**
Chosen Option : **--**

Adda247 GET IT ON Google Play

Q.37 Simplify the given expression.

$$\frac{a^2 - b^2 - 2bc - c^2}{a^2 + b^2 + 2ab - c^2}$$

Ans

✗ 1. $\frac{a + b + c}{a - b - c}$

✓ 2. $\frac{a - b - c}{a + b - c}$

✗ 3. $\frac{a + b - c}{a - b - c}$

✗ 4. $\frac{a - b + c}{a + b - c}$

Question ID : **264330157767**
Option 1 ID : **264330618430**
Option 2 ID : **264330618429**
Option 3 ID : **264330618428**
Option 4 ID : **264330618427**
Status : **Not Attempted and Marked For Review**
Chosen Option : **--**

Q.38 If the marked price is 75% more than the cost price and a discount of 40% is allowed on the marked price, then the percentage profit is:

Ans

✗ 1. 6%

✗ 2. 7%

✗ 3. 8%

✓ 4. 5%

Question ID : **264330104505**
Option 1 ID : **264330410324**
Option 2 ID : **264330410321**
Option 3 ID : **264330410322**
Option 4 ID : **264330410323**
Status : **Not Attempted and Marked For Review**
Chosen Option : **--**

Q.39 In what ratio must a shopkeeper mix two types of rice worth ₹55 per kg and ₹70 per kg, so that the average cost of the mixture is ₹65 per kg?

Ans

✓ 1. 1 : 2

✗ 2. 2 : 3

✗ 3. 3 : 2

✗ 4. 1 : 3

Question ID : **264330105977**
Option 1 ID : **264330416212**
Option 2 ID : **264330416209**
Option 3 ID : **264330416210**
Option 4 ID : **264330416211**
Status : **Not Attempted and Marked For Review**
Chosen Option : **--**

Adda247 GET IT ON Google Play

Q.40 What is the value of the given expression?

$\frac{1}{12}+\frac{1}{16}+\frac{1}{8}$

Ans

✔ 1. $\frac{13}{48}$

✘ 2. $\frac{10}{72}$

✘ 3. $\frac{3}{48}$

✘ 4. $\frac{13}{18}$

Question ID : **26433063280**
Option 1 ID : **264330247773**
Option 2 ID : **264330247775**
Option 3 ID : **264330247772**
Option 4 ID : **264330247774**
Status : **Answered**
Chosen Option : **1**

Q.41 For a triangle ABC, D and E are two points on AB and AC such that AD $=\frac{1}{6}$AB, AE $=\frac{1}{6}$AC. If BC = 22 cm, then DE is _____. (Consider up to two decimals)

Ans

✘ 1. 1.33 cm

✘ 2. 1.67 cm

✔ 3. 3.67 cm

✘ 4. 3.33 cm

Question ID : **264330145114**
Option 1 ID : **264330568714**
Option 2 ID : **264330568711**
Option 3 ID : **264330568713**
Option 4 ID : **264330568712**
Status : **Not Attempted and Marked For Review**
Chosen Option : **--**

Q.42 Reema runs $\frac{5}{4}$ times as fast as Rekha. In view of this Reema allows Rekha a lead of 50 metres to Rekha in a friendly race competition. What is the distance from the starting point where both Reema and Rekha meet?

Ans

✔ 1. 250 m

✘ 2. 225 m

✘ 3. 200 m

✘ 4. 240 m

Question ID : **264330145027**
Option 1 ID : **264330568363**
Option 2 ID : **264330568364**
Option 3 ID : **264330568365**
Option 4 ID : **264330568366**
Status : **Not Attempted and Marked For Review**
Chosen Option : **--**

Adda247 GET IT ON Google Play

Q.43 The given table shows marks obtained by four students in four subjects.

Subjects / Student	Maths (100)	English (100)	Science (100)	Hindi (100)
A	75	80	75	85
B	80	70	70	80
C	70	85	85	75
D	85	75	80	70

The average percentage of marks obtained by all students in Hindi is:

Ans
✗ 1. 77.0%
✗ 2. 77.6%
✗ 3. 77.8%
✓ 4. 77.5%

Question ID : **264330165488**
Option 1 ID : **264330649032**
Option 2 ID : **264330649031**
Option 3 ID : **264330649034**
Option 4 ID : **264330649033**
Status : **Not Attempted and Marked For Review**
Chosen Option : **--**

Q.44 If $\cot\theta = \frac{4}{3}$, $0 < \theta < \frac{\pi}{2}$, and $5p\cos^2\theta\ \sin\theta = \cot^2\theta$, then the value of p is:

Ans
✗ 1. $\frac{7}{27}$
✗ 2. $\frac{125}{27}$
✗ 3. $\frac{5}{27}$
✓ 4. $\frac{25}{27}$

Question ID : **264330145122**
Option 1 ID : **264330568746**
Option 2 ID : **264330568745**
Option 3 ID : **264330568744**
Option 4 ID : **264330568743**
Status : **Answered**
Chosen Option : **4**

Adda247 GET IT ON Google Play

Q.45 **Train 'A' requires 15 seconds to cross train 'B' of length 300 m moving in the opposite direction at a speed of 36 km/h. Further, train 'A' requires 30 seconds to cross a 500 m long stationary train 'C'. Find the length (in m) of train 'A'.**

Ans
✔ 1. 200
✘ 2. 300
✘ 3. 250
✘ 4. 275

Question ID : **264330103990**
Option 1 ID : **264330408264**
Option 2 ID : **264330408261**
Option 3 ID : **264330408263**
Option 4 ID : **264330408262**
Status : **Not Attempted and Marked For Review**
Chosen Option : **--**

Q.46 **If the difference between the selling prices of an article at profits of 10% and 7% is ₹6, then the cost price (in ₹) of the article is:**

Ans
✘ 1. 175
✘ 2. 150
✔ 3. 200
✘ 4. 100

Question ID : **264330102344**
Option 1 ID : **264330401843**
Option 2 ID : **264330401842**
Option 3 ID : **264330401844**
Option 4 ID : **264330401841**
Status : **Not Attempted and Marked For Review**
Chosen Option : **--**

Adda247

Q.47

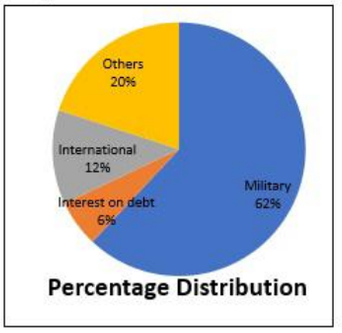

Study the given pie-chart and answer the question that follows.
The pie-chart shows the National Budget Expenditure in the year 2019.

If ₹850 billion were spent in year 2019 for interest on debt and military, then what would have been the total expenditure for that year (in ₹ billion)?

Ans
1. 1,700
2. 1,300
3. 1,250
4. 4. 1,450

Question ID : **264330158281**
Option 1 ID : **264330620483**
Option 2 ID : **264330620485**
Option 3 ID : **264330620486**
Option 4 ID : **264330620484**
Status : **Not Attempted and Marked For Review**
Chosen Option : **--**

Q.48 **John can do a piece of work alone in 20 days, while Ravi can do the same piece of work alone in 28 days. In how many days can the duo complete the same work if they work together?**

Ans
1. $11\frac{1}{3}$
2. $12\frac{2}{3}$
3. $11\frac{2}{3}$
4. $12\frac{1}{3}$

Question ID : **264330103284**
Option 1 ID : **264330405442**
Option 2 ID : **264330405444**
Option 3 ID : **264330405441**
Option 4 ID : **264330405443**
Status : **Not Attempted and Marked For Review**
Chosen Option : **--**

Q.49 At a courier shop, the weights of 8 parcels were found to be 1.5 kg, 1.25 kg, 1.35 kg, 750 gm, 950 gm, 0.7 kg, 0.4 kg, and 0.5 kg.
Find their average weight.

Ans
1. 875gm
2. 900gm
3. 925gm
4. 700gm

Question ID : **264330109236**
Option 1 ID : **264330429221**
Option 2 ID : **264330429223**
Option 3 ID : **264330429224**
Option 4 ID : **264330429222**
Status : **Answered**
Chosen Option : **3**

Q.50

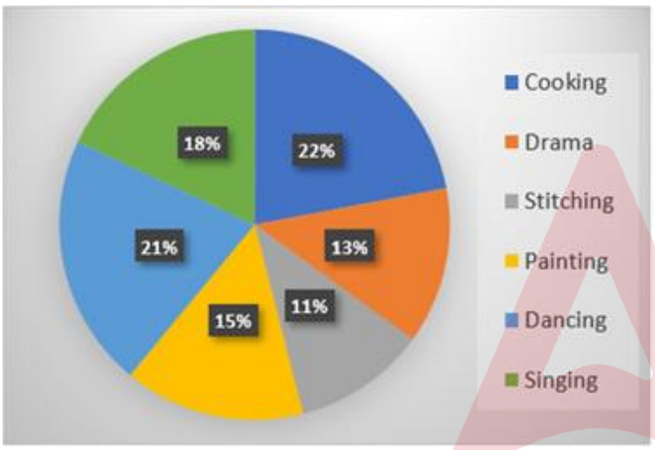

Study the given pie-chart and answer the question that follows.
The pie-chart shows the percentage of 3600 students enrolled in different hobby classes in a school.

The number of students enrolled in Painting classes is approximately what percentage of those enrolled in Singing classes?

Ans
1. 108%
2. 83%
3. 98%
4. 78%

Question ID : **264330157735**
Option 1 ID : **264330618302**
Option 2 ID : **264330618300**
Option 3 ID : **264330618301**
Option 4 ID : **264330618299**
Status : **Answered**
Chosen Option : **1**

Section : **English Comprehension**

Adda247 GET IT ON Google Play

Q.1 **Select the option that can be used as a one-word substitute for the given group of words.**

Study of science of insects

Ans
✔ 1. Entomology
✘ 2. Anthropology
✘ 3. Microbiology
✘ 4. Ecology

Question ID : **26433088991**
Option 1 ID : **264330349501**
Option 2 ID : **264330349502**
Option 3 ID : **264330349504**
Option 4 ID : **264330349503**
Status : **Answered**
Chosen Option : **1**

Q.2 **Select the most appropriate ANTONYM of the given word.**

Apathy

Ans
✘ 1. Interruption
✘ 2. Ignorance
✔ 3. Interest
✘ 4. Sincerity

Question ID : **26433099134**
Option 1 ID : **264330389149**
Option 2 ID : **264330389152**
Option 3 ID : **264330389150**
Option 4 ID : **264330389151**
Status : **Not Attempted and Marked For Review**
Chosen Option : **--**

Q.3 **Select the option that can be used as a one-word substitute for the given group of words.**

One who settles in another country

Ans
✘ 1. Resident
✔ 2. Immigrant
✘ 3. Traveller
✘ 4. Refugee

Question ID : **26433088532**
Option 1 ID : **264330347704**
Option 2 ID : **264330347701**
Option 3 ID : **264330347703**
Option 4 ID : **264330347702**
Status : **Answered**
Chosen Option : **2**

Adda247 GET IT ON Google Play

Q.4 **Select the most appropriate option that can substitute the underlined segment in the given sentence. If there is no need to substitute it, select 'No substitution required'.**
The Taj Mahal is one of the <u>much</u> popular seven wonders of the world.

Ans
✗ 1. No substitution required
✗ 2. more
✗ 3. much more
✓ 4. most

Question ID : **26433070768**
Option 1 ID : **264330277531**
Option 2 ID : **264330277529**
Option 3 ID : **264330277528**
Option 4 ID : **264330277530**
Status : **Answered**
Chosen Option : **4**

Q.5 **Select the INCORRECTLY spelt word from the given sentence.**
Gandhiji considared untouchability to be one of India's major social ills.

Ans
✗ 1. social
✗ 2. major
✓ 3. considared
✗ 4. untouchability

Question ID : **264330164526**
Option 1 ID : **264330645298**
Option 2 ID : **264330645297**
Option 3 ID : **264330645295**
Option 4 ID : **264330645296**
Status : **Answered**
Chosen Option : **3**

Q.6 **Select the most appropriate meaning of the given idiom.**

Crack someone up

Ans
✗ 1. To criticise someone
✗ 2. To force someone to commit a mistake
✗ 3. To make someone angry
✓ 4. To make someone laugh

Question ID : **264330163404**
Option 1 ID : **264330640896**
Option 2 ID : **264330640898**
Option 3 ID : **264330640895**
Option 4 ID : **264330640897**
Status : **Answered**
Chosen Option : **1**

Adda247 GET IT ON Google Play

Q.7 **Select the most appropriate synonym of the given word.**
Captivate

Ans
✗ 1. Study
✓ 2. Allure
✗ 3. Envelope
✗ 4. Arrest

Question ID : **264330102432**
Option 1 ID : **264330402176**
Option 2 ID : **264330402174**
Option 3 ID : **264330402175**
Option 4 ID : **264330402173**
Status : **Not Attempted and Marked For Review**
Chosen Option : **--**

Q.8 **Select the option that can be used as a one-word substitute for the given group of words.**

The capacity for being useful for some purpose.

Ans
✗ 1. Gain
✓ 2. Utility
✗ 3. Desirability
✗ 4. Aid

Question ID : **26433090451**
Option 1 ID : **264330355265**
Option 2 ID : **264330355266**
Option 3 ID : **264330355268**
Option 4 ID : **264330355267**
Status : **Answered**
Chosen Option : **2**

Q.9 **Select the most appropriate ANTONYM of the given word.**

Rejoinder

Ans
✗ 1. Expedite
✗ 2. Reply
✗ 3. Ordinary
✓ 4. Request

Question ID : **264330163379**
Option 1 ID : **264330640806**
Option 2 ID : **264330640803**
Option 3 ID : **264330640804**
Option 4 ID : **264330640805**
Status : **Not Attempted and Marked For Review**
Chosen Option : **--**

Adda247 GET IT ON Google Play

Q.10 Select the sentence that has a spelling error.

A- The art of living is learnt easily by those who are positive and optimistic.
B- We can learn a lot about the art of living by having a peep into the lives of great men.
C- The daily routines of these great men dissiminate that they are different.
D- Their unique lifestyles help us learn certain habits and practices that they followed.

Ans
✔ 1. The daily routines of these great men dissiminate that they are different.
✘ 2. Their unique lifestyles help us learn certain habits and practices that they followed.
✘ 3. We can learn a lot about the art of living by having a peep into the lives of great men.
✘ 4. The art of living is learnt easily by those who are positive and optimistic.

Question ID : **264330141561**
Option 1 ID : **264330554581**
Option 2 ID : **264330554582**
Option 3 ID : **264330554580**
Option 4 ID : **264330554579**
Status : **Answered**
Chosen Option : **2**

Q.11 Select the correct idiom to replace the underlined segment in the given sentence.

We should ask Emily to join our team. She is <u>as keen as butter</u>.

Ans
✘ 1. as keen as a bee
✔ 2. as keen as mustard
✘ 3. as keen as salt
✘ 4. as keen as sugar

Question ID : **26433092313**
Option 1 ID : **264330362550**
Option 2 ID : **264330362551**
Option 3 ID : **264330362549**
Option 4 ID : **264330362552**
Status : **Answered**
Chosen Option : **1**

Q.12 Choose the correct spelling of the underlined word in the given sentence.
He has won the medal for the <u>twelth</u> time.

Ans
✘ 1. Twellth
✘ 2. Twwelfth
✔ 3. Twelfth
✘ 4. Twelltth

Question ID : **264330117377**
Option 1 ID : **264330461549**
Option 2 ID : **264330461551**
Option 3 ID : **264330461550**
Option 4 ID : **264330461552**
Status : **Answered**
Chosen Option : **1**

Adda247 GET IT ON Google Play

Q.13 Select the most appropriate meaning of the given idiom.

What a small world!

Ans
1. The world is great.
2. What a beautiful place!
3. The world is a village.
4. What a coincidence! ✔

Question ID : **26433099940**
Option 1 ID : **264330392334**
Option 2 ID : **264330392336**
Option 3 ID : **264330392333**
Option 4 ID : **264330392335**
Status : **Answered**
Chosen Option : **4**

Q.14 Select the most appropriate option that can substitute the underlined segment in the given sentence.

Payal's father was seen desperately searching for the <u>medicine that can counteract the effect</u> of a venomous snakebite in Parul's left hand.

Ans
1. antiseptic
2. anti-serum
3. remedy
4. antidote ✔

Question ID : **26433070594**
Option 1 ID : **264330276840**
Option 2 ID : **264330276842**
Option 3 ID : **264330276843**
Option 4 ID : **264330276841**
Status : **Answered**
Chosen Option : **4**

Q.15 Select the most appropriate ANTONYM of the given word.
Asset

Ans
1. Mole
2. Liability ✔
3. Wealth
4. Refuge

Question ID : **264330167909**
Option 1 ID : **264330658555**
Option 2 ID : **264330658558**
Option 3 ID : **264330658557**
Option 4 ID : **264330658556**
Status : **Answered**
Chosen Option : **2**

Adda247 GET IT ON Google Play

Q.16 Select the INCORRECTLY spelt word.

Ans
1. Merriment
2. Yearn
3. Zenith
4. Miniture

Question ID : **26433091838**
Option 1 ID : **264330360690**
Option 2 ID : **264330360692**
Option 3 ID : **264330360691**
Option 4 ID : **264330360689**
Status : **Answered**
Chosen Option : **4**

Q.17 Select the most appropriate ANTONYM of the given word.
Placid

Ans
1. Turbulent
2. Pensive
3. Pristine
4. Destined

Question ID : **26433097020**
Option 1 ID : **264330380815**
Option 2 ID : **264330380816**
Option 3 ID : **264330380813**
Option 4 ID : **264330380814**
Status : **Not Attempted and Marked For Review**
Chosen Option : **--**

Q.18 Choose the most suitable idiom for the given situation.
Ravi has a strong desire to be in college hockey team this year and he is working hard to gain such skills to fulfill his goal of life. He has clearly made up his mind to achieve his target.

Ans
1. To rise to the occasion
2. To make the cut
3. Set sights on
4. To move the goal posts

Question ID : **264330137462**
Option 1 ID : **264330538474**
Option 2 ID : **264330538472**
Option 3 ID : **264330538473**
Option 4 ID : **264330538471**
Status : **Not Attempted and Marked For Review**
Chosen Option : **--**

Adda247 GET IT ON Google Play

Q.19 Select the INCORRECTLY spelt word.

Ans
1. Bread
2. Pasta
3. Noodle
4. Pitza

Question ID : **26433089012**
Option 1 ID : **264330349588**
Option 2 ID : **264330349586**
Option 3 ID : **264330349585**
Option 4 ID : **264330349587**
Status : **Answered**
Chosen Option : **4**

Q.20 Identify the sentence that correctly uses the indefinite article.

Ans
1. There are three cars parked outside: a Mercedes, an Jaguar and a Fiat.
2. There are three cars parked outside: an Mercedes, a Jaguar and a Fiat.
3. There are three cars parked outside: a Mercedes, a Jaguar and a Fiat.
4. There are three cars parked outside: a Mercedes, an Jaguar and an Fiat.

Question ID : **26433059561**
Option 1 ID : **264330233094**
Option 2 ID : **264330233093**
Option 3 ID : **264330233092**
Option 4 ID : **264330233095**
Status : **Answered**
Chosen Option : **3**

Q.21 You are preparing a speech for an upcoming function. Select a synonym for the highlighted word to make it better.

Effective public transportation networks may greatly alleviate traffic congestion and enhance inhabitants' quality of life in general.

Ans
1. Amplification
2. Diversion
3. Gridlock
4. Laxity

Question ID : **264330121904**
Option 1 ID : **264330477774**
Option 2 ID : **264330477772**
Option 3 ID : **264330477771**
Option 4 ID : **264330477773**
Status : **Answered**
Chosen Option : **3**

Adda247 GET IT ON Google Play

Q.22 **Select the option that can be used as a one-word substitute for the given group of words.**

Happening repeatedly

Ans
✗ 1. Recuperate
✓ 2. Recurrent
✗ 3. Rapport
✗ 4. Regression

Question ID : **26433073674**
Option 1 ID : **264330288837**
Option 2 ID : **264330288836**
Option 3 ID : **264330288839**
Option 4 ID : **264330288838**
Status : **Answered**
Chosen Option : **2**

Q.23 **Select the correct idiom that can substitute the italicised group of words in the given sentence.**

He really stinks and *smells foul* after a hard session at the gym.

Ans
✗ 1. an old flame
✗ 2. an iron will
✓ 3. pen and ink
✗ 4. lame excuse

Question ID : **26433094782**
Option 1 ID : **264330371953**
Option 2 ID : **264330371955**
Option 3 ID : **264330371956**
Option 4 ID : **264330371954**
Status : **Not Attempted and Marked For Review**
Chosen Option : **--**

Q.24 **The following sentence has been divided into parts. One of them may contain an error. Select the part that contains the error from the given options. If you don't find any error, mark 'No error' as your answer.**
I wanted to buy a candle holder, / but the store didn't have one. / So, I got a cake.

Ans
✓ 1. No error
✗ 2. but the store didn't have one
✗ 3. I wanted to buy a candle holder
✗ 4. So, I got a cake

Question ID : **26433059551**
Option 1 ID : **264330233055**
Option 2 ID : **264330233053**
Option 3 ID : **264330233052**
Option 4 ID : **264330233054**
Status : **Answered**
Chosen Option : **2**

Adda247 GET IT ON Google Play

Q.25 **Select the most appropriate idiom to fill in the blank.**
All my efforts went in vain. The project on which I was working for the last two months has failed and we are _____ .

Ans
✗ 1. all in the seventh heaven
✓ 2. back to square one
✗ 3. on the fly
✗ 4. around the bend

Question ID : **264330134221**
Option 1 ID : **264330525880**
Option 2 ID : **264330525879**
Option 3 ID : **264330525881**
Option 4 ID : **264330525882**
Status : **Answered**
Chosen Option : **2**

Q.26 **Select the most appropriate idiom to fill in the blank.**
Choosing not to pursue a degree in computer engineering was _____, as the market for them is extremely limited nowadays.

Ans
✗ 1. airy fairy
✗ 2. a cut above
✗ 3. an elevator pitch
✓ 4. a blessing in disguise

Question ID : **264330134219**
Option 1 ID : **264330525871**
Option 2 ID : **264330525873**
Option 3 ID : **264330525874**
Option 4 ID : **264330525872**
Status : **Not Attempted and Marked For Review**
Chosen Option : **--**

Q.27 **Select the option that can be used as a one-word substitute for the given group of words.**

A person who believes that God does not exist

Ans
✓ 1. Atheist
✗ 2. Fanatic
✗ 3. Epicurean
✗ 4. Hedonistic

Question ID : **26433088195**
Option 1 ID : **264330346375**
Option 2 ID : **264330346374**
Option 3 ID : **264330346376**
Option 4 ID : **264330346373**
Status : **Answered**
Chosen Option : **1**

Adda247 GET IT ON Google Play

Q.28 **Select the most appropriate ANTONYM of the word 'discordant' in the given sentence and choose the correct option.**

The sweet melodious symphony of the piano filled the room, transporting the listeners to a world of beauty and emotion.

Ans
1. Filled
2. Melodious ✔
3. Transporting
4. Emotion

Question ID : **264330163538**
Option 1 ID : **264330641408**
Option 2 ID : **264330641407**
Option 3 ID : **264330641409**
Option 4 ID : **264330641410**
Status : **Not Attempted and Marked For Review**
Chosen Option : **--**

Q.29 **Select the correct option to substitute the underlined segment in the given sentence. If no substitution is required, select 'No substitution'.**

He is <u>faster than smarter</u>.

Ans
1. more fast than smart ✔
2. fast than smart
3. faster than being smart
4. No substitution

Question ID : **26433090823**
Option 1 ID : **264330356713**
Option 2 ID : **264330356715**
Option 3 ID : **264330356714**
Option 4 ID : **264330356716**
Status : **Not Attempted and Marked For Review**
Chosen Option : **--**

Q.30 **Parts of the following sentence have been given as options. One of them may contain an error. Select the part that contains the error from the given options. If you don't find any error, mark 'No error' as your answer.**

You arrived two days ago. By the time you leave, you will have spent nine days here.

Ans
1. You arrived two days ago
2. No error ✔
3. By the time you leave
4. you will have spent nine days here

Question ID : **26433090496**
Option 1 ID : **264330355433**
Option 2 ID : **264330355436**
Option 3 ID : **264330355434**
Option 4 ID : **264330355435**
Status : **Not Attempted and Marked For Review**
Chosen Option : **--**

Adda247 GET IT ON Google Play

Q.31 **Select the option that can be used as a one-word substitute for the given group of words.**

The study of the human mind

Ans
✔ 1. Psychology
✘ 2. Microbiology
✘ 3. Epidemiology
✘ 4. Anthropology

Question ID : **26433088754**
Option 1 ID : **264330348572**
Option 2 ID : **264330348571**
Option 3 ID : **264330348570**
Option 4 ID : **264330348569**
Status : **Answered**
Chosen Option : **1**

Q.32 **Select the most appropriate option to substitute the underlined segment in the given sentence.**

Any sort of <u>unfair conduct</u> is not tolerated in international sports tournaments as it can completely ruin an athlete's career.

Ans
✘ 1. straw in the eye
✘ 2. hand in the mud
✔ 3. foul play
✘ 4. red handed

Question ID : **26433092923**
Option 1 ID : **264330364961**
Option 2 ID : **264330364963**
Option 3 ID : **264330364964**
Option 4 ID : **264330364962**
Status : **Answered**
Chosen Option : **3**

Q.33 **Select the most appropriate ANTONYM of the given word.**
Denounce

Ans
✔ 1. Praise
✘ 2. Relieve
✘ 3. Criticise
✘ 4. Dainty

Question ID : **264330165246**
Option 1 ID : **264330648084**
Option 2 ID : **264330648085**
Option 3 ID : **264330648083**
Option 4 ID : **264330648086**
Status : **Not Attempted and Marked For Review**
Chosen Option : **--**

Adda247 GET IT ON Google Play

Q.34 Select the most appropriate ANTONYM of the given word.

Leniency

Ans
- ✗ 1. Penalty
- ✗ 2. Favour
- ✓ 3. Sternness
- ✗ 4. Discard

Question ID : **264330163374**
Option 1 ID : **264330640786**
Option 2 ID : **264330640783**
Option 3 ID : **264330640785**
Option 4 ID : **264330640784**
Status : **Not Attempted and Marked For Review**
Chosen Option : **--**

Q.35 Select the most appropriate synonym of the word 'viable' in the given sentence and choose the correct option.

The engineer's design was optimised for efficiency and scalability, with a focus on sustainability.

Ans
- ✗ 1. Efficiency
- ✗ 2. Optimised
- ✗ 3. Scalability
- ✓ 4. Sustainability

Question ID : **264330163534**
Option 1 ID : **264330641392**
Option 2 ID : **264330641391**
Option 3 ID : **264330641393**
Option 4 ID : **264330641394**
Status : **Answered**
Chosen Option : **2**

Q.36 The following sentence has been split into four segments. Identify the segment that contains a grammatical error.

A Prime Minister of India / will address / the nation today / on the occasion of Independence Day.

Ans
- ✓ 1. A Prime Minister of India
- ✗ 2. the nation today
- ✗ 3. on the occasion of Independence Day
- ✗ 4. will address

Question ID : **264330120604**
Option 1 ID : **264330472655**
Option 2 ID : **264330472657**
Option 3 ID : **264330472658**
Option 4 ID : **264330472656**
Status : **Answered**
Chosen Option : **1**

Adda247 GET IT ON Google Play

Q.37 Select the most appropriate idiom to fill in the blank.

I think we should _____ before buying this car.

Ans
✗ 1. eat like a horse
✓ 2. hold our horses
✗ 3. stop to change horses
✗ 4. get off our high horse

Question ID : **264330163337**
Option 1 ID : **264330640647**
Option 2 ID : **264330640650**
Option 3 ID : **264330640648**
Option 4 ID : **264330640649**
Status : **Answered**
Chosen Option : **2**

Q.38 Select the correct idiom to substitute the underlined word segment in the following sentence.
She trusted her husband but he <u>stabbed her in the neck</u> when he usurped her inheritance.

Ans
✓ 1. stabbed her in the back
✗ 2. stabbed her prospects
✗ 3. stabbed her with a fork
✗ 4. snapped her in the neck

Question ID : **264330101448**
Option 1 ID : **264330398303**
Option 2 ID : **264330398302**
Option 3 ID : **264330398301**
Option 4 ID : **264330398304**
Status : **Answered**
Chosen Option : **2**

Q.39 Select the option that can be used as a one-word substitute for the given group of words.
A keeper or custodian of a museum or other collection

Ans
✗ 1. Cartographer
✗ 2. Calligrapher
✓ 3. Curator
✗ 4. Chauffeur

Question ID : **264330164300**
Option 1 ID : **264330644415**
Option 2 ID : **264330644418**
Option 3 ID : **264330644417**
Option 4 ID : **264330644416**
Status : **Answered**
Chosen Option : **3**

Adda247 GET IT ON Google Play

Q.40 Parts of the following sentence have been given as options. Select the option that contains an error.
Raman ate the cake and exclaimed that it tasted sweetly.

Ans
✗ 1. the cake
✗ 2. and exclaimed that
✓ 3. it tasted sweetly
✗ 4. Raman ate

Question ID : **264330134121**
Option 1 ID : **264330525508**
Option 2 ID : **264330525509**
Option 3 ID : **264330525510**
Option 4 ID : **264330525507**
Status : **Answered**
Chosen Option : **3**

Comprehension:

In the following passage, some words have been deleted. Read the passage carefully and select the most appropriate option to fill in each blank.

South Korea is the most cosmetically (1)_____ country on Earth. Beauty editors estimate that it is because of the government's heavy investment (2)_____ industry. It is ahead of its competitors, and its citizens (3)_____ twice as much on skincare products as consumers in the United States, the UK, and France. Korean shoppers are (4)_____ the world's most discerning. Eight out of 10 Korean women in their 20s and 30s use an app that (5)_____ like a cosmetics-specific, to debate the merits of various common ingredients.

SubQuestion No : 41

Q.41 Select the most appropriate option to fill in blank number 1.

Ans
✗ 1. ancient
✗ 2. primitive
✓ 3. advanced
✗ 4. early

Question ID : **264330164225**
Option 1 ID : **264330644135**
Option 2 ID : **264330644137**
Option 3 ID : **264330644136**
Option 4 ID : **264330644138**
Status : **Answered**
Chosen Option : **3**

Adda247 GET IT ON Google Play

Comprehension:

In the following passage, some words have been deleted. Read the passage carefully and select the most appropriate option to fill in each blank.

South Korea is the most cosmetically (1)_____ country on Earth. Beauty editors estimate that it is because of the government's heavy investment (2)_____ industry. It is ahead of its competitors, and its citizens (3)_____ twice as much on skincare products as consumers in the United States, the UK, and France. Korean shoppers are (4)_____ the world's most discerning. Eight out of 10 Korean women in their 20s and 30s use an app that (5)_____ like a cosmetics-specific, to debate the merits of various common ingredients.

SubQuestion No : 42

Q.42 Select the most appropriate option to fill in blank number 2.

Ans

✗ 1. of the

✗ 2. by the

✓ 3. in the

✗ 4. from the

Question ID : **264330164226**
Option 1 ID : **264330644139**
Option 2 ID : **264330644140**
Option 3 ID : **264330644141**
Option 4 ID : **264330644142**
Status : **Answered**
Chosen Option : **3**

Comprehension:

In the following passage, some words have been deleted. Read the passage carefully and select the most appropriate option to fill in each blank.

South Korea is the most cosmetically (1)_____ country on Earth. Beauty editors estimate that it is because of the government's heavy investment (2)_____ industry. It is ahead of its competitors, and its citizens (3)_____ twice as much on skincare products as consumers in the United States, the UK, and France. Korean shoppers are (4)_____ the world's most discerning. Eight out of 10 Korean women in their 20s and 30s use an app that (5)_____ like a cosmetics-specific, to debate the merits of various common ingredients.

SubQuestion No : 43

Q.43 Select the most appropriate option to fill in blank number 3.

Ans

✓ 1. spend

✗ 2. cherish

✗ 3. comply

✗ 4. propagate

Question ID : **264330164227**
Option 1 ID : **264330644146**
Option 2 ID : **264330644144**
Option 3 ID : **264330644143**
Option 4 ID : **264330644145**
Status : **Answered**
Chosen Option : **1**

Adda247 GET IT ON Google Play

Comprehension:

In the following passage, some words have been deleted. Read the passage carefully and select the most appropriate option to fill in each blank.

South Korea is the most cosmetically (1)_____ country on Earth. Beauty editors estimate that it is because of the government's heavy investment (2)_____ industry. It is ahead of its competitors, and its citizens (3)_____ twice as much on skincare products as consumers in the United States, the UK, and France. Korean shoppers are (4)_____ the world's most discerning. Eight out of 10 Korean women in their 20s and 30s use an app that (5)_____ like a cosmetics-specific, to debate the merits of various common ingredients.

SubQuestion No : 44

Q.44 Select the most appropriate option to fill in blank number 4.

Ans
✔ 1. perhaps
✘ 2. although
✘ 3. maybe
✘ 4. though

Question ID : **264330164228**
Option 1 ID : **264330644147**
Option 2 ID : **264330644148**
Option 3 ID : **264330644150**
Option 4 ID : **264330644149**
Status : **Answered**
Chosen Option : **3**

Comprehension:

In the following passage, some words have been deleted. Read the passage carefully and select the most appropriate option to fill in each blank.

South Korea is the most cosmetically (1)_____ country on Earth. Beauty editors estimate that it is because of the government's heavy investment (2)_____ industry. It is ahead of its competitors, and its citizens (3)_____ twice as much on skincare products as consumers in the United States, the UK, and France. Korean shoppers are (4)_____ the world's most discerning. Eight out of 10 Korean women in their 20s and 30s use an app that (5)_____ like a cosmetics-specific, to debate the merits of various common ingredients.

SubQuestion No : 45

Q.45 Select the most appropriate option to fill in blank number 5.

Ans
✘ 1. dissolves
✘ 2. stops
✘ 3. malfunctions
✔ 4. functions

Question ID : **264330164229**
Option 1 ID : **264330644153**
Option 2 ID : **264330644151**
Option 3 ID : **264330644152**
Option 4 ID : **264330644154**
Status : **Answered**
Chosen Option : **4**

Adda247 GET IT ON Google Play

Comprehension:

Read the given passage carefully and answer the questions that follow.
Throughout history, the intricacies of the human mind have been the subject of fascination and inquiry. From ancient philosophers to modern-day neuroscientists, the workings of the brain have been studied and analysed in an attempt to unravel its mysteries. However, despite centuries of research, much remains unknown about the complexities of human cognition and consciousness.
One of the most fascinating aspects of the human mind is its ability to create and imagine. The human mind has the capacity to conceptualise and bring into being ideas that were previously unknown or unimaginable, from artistic expression to scientific discovery. The process of creativity has captured the attention of scholars and laypeople alike and is both enigmatic and awe-inspiring.
There have been many theories proposed to explain the process of creativity. Some suggest that it is a purely subconscious process, while others argue that creativity is a result of conscious effort and intentional problem-solving. Still others suggest that creativity arises from a combination of conscious and subconscious processes.
Despite the ongoing debate over the nature of creativity, one thing is clear: it is a multifaceted and complex phenomenon. Creativity can manifest in a wide range of human activities, from the creation of art and literature to the development of scientific theories and inventions. It can occur in both individual and collective contexts and can be driven by a variety of factors such as curiosity, passion, or the desire for recognition.
Creativity also has the potential to bring about positive change in the world. Throughout history, creative individuals and groups have used their talents to address social, political, and environmental challenges, often inspiring others to take action and make a difference. From the abolitionist movement to the civil rights movement to the environmental movement, creativity has played a crucial role in promoting social justice and positive change.
Despite the many benefits of creativity, it is not without its challenges. The process of creative expression can be fraught with obstacles, from self-doubt and insecurity to external pressures and constraints. Moreover, not all creative ideas are successful or well-received, and many artists and innovators face rejection and criticism as they seek to bring their ideas to fruition. Despite these challenges, however, the human drive to create and imagine persists. Individuals and groups continue to harness the power of creativity to make a difference in the world. From the humblest amateur artist to the most celebrated innovator, the human capacity for creativity remains one of our greatest strengths and sources of inspiration.

SubQuestion No : 46

Q.46 Select an appropriate title for the passage.

Ans
✔ 1. The Power of Creativity
✘ 2. The Complexities of Human Cognition
✘ 3. The History of the Human Mind
✘ 4. The Role of the Human Mind in Promoting Positive Change

Question ID : **264330165133**
Option 1 ID : **264330647640**
Option 2 ID : **264330647642**
Option 3 ID : **264330647639**
Option 4 ID : **264330647641**
Status : **Answered**
Chosen Option : **1**

Adda247 GET IT ON Google Play

Comprehension:

Read the given passage carefully and answer the questions that follow.
Throughout history, the intricacies of the human mind have been the subject of fascination and inquiry. From ancient philosophers to modern-day neuroscientists, the workings of the brain have been studied and analysed in an attempt to unravel its mysteries. However, despite centuries of research, much remains unknown about the complexities of human cognition and consciousness.
One of the most fascinating aspects of the human mind is its ability to create and imagine. The human mind has the capacity to conceptualise and bring into being ideas that were previously unknown or unimaginable, from artistic expression to scientific discovery. The process of creativity has captured the attention of scholars and laypeople alike and is both enigmatic and awe-inspiring.
There have been many theories proposed to explain the process of creativity. Some suggest that it is a purely subconscious process, while others argue that creativity is a result of conscious effort and intentional problem-solving. Still others suggest that creativity arises from a combination of conscious and subconscious processes.
Despite the ongoing debate over the nature of creativity, one thing is clear: it is a multifaceted and complex phenomenon. Creativity can manifest in a wide range of human activities, from the creation of art and literature to the development of scientific theories and inventions. It can occur in both individual and collective contexts and can be driven by a variety of factors such as curiosity, passion, or the desire for recognition.
Creativity also has the potential to bring about positive change in the world. Throughout history, creative individuals and groups have used their talents to address social, political, and environmental challenges, often inspiring others to take action and make a difference. From the abolitionist movement to the civil rights movement to the environmental movement, creativity has played a crucial role in promoting social justice and positive change.
Despite the many benefits of creativity, it is not without its challenges. The process of creative expression can be fraught with obstacles, from self-doubt and insecurity to external pressures and constraints. Moreover, not all creative ideas are successful or well-received, and many artists and innovators face rejection and criticism as they seek to bring their ideas to fruition. Despite these challenges, however, the human drive to create and imagine persists. Individuals and groups continue to harness the power of creativity to make a difference in the world. From the humblest amateur artist to the most celebrated innovator, the human capacity for creativity remains one of our greatest strengths and sources of inspiration.

SubQuestion No : 47

Q.47 What is the main focus of the passage?

Ans

✗ 1. The complexities and challenges of cognitive processes.

✗ 2. The mysteries of the human mind.

✓ 3. The nature of creativity, its benefits and challenges.

✗ 4. The nature of fancy and imagination.

Question ID : **264330165134**
Option 1 ID : **264330647644**
Option 2 ID : **264330647643**
Option 3 ID : **264330647646**
Option 4 ID : **264330647645**
Status : **Answered**
Chosen Option : **3**

Adda247 GET IT ON Google Play

Comprehension:

Read the given passage carefully and answer the questions that follow.
Throughout history, the intricacies of the human mind have been the subject of fascination and inquiry. From ancient philosophers to modern-day neuroscientists, the workings of the brain have been studied and analysed in an attempt to unravel its mysteries. However, despite centuries of research, much remains unknown about the complexities of human cognition and consciousness.
One of the most fascinating aspects of the human mind is its ability to create and imagine. The human mind has the capacity to conceptualise and bring into being ideas that were previously unknown or unimaginable, from artistic expression to scientific discovery. The process of creativity has captured the attention of scholars and laypeople alike and is both enigmatic and awe-inspiring.
There have been many theories proposed to explain the process of creativity. Some suggest that it is a purely subconscious process, while others argue that creativity is a result of conscious effort and intentional problem-solving. Still others suggest that creativity arises from a combination of conscious and subconscious processes.
Despite the ongoing debate over the nature of creativity, one thing is clear: it is a multifaceted and complex phenomenon. Creativity can manifest in a wide range of human activities, from the creation of art and literature to the development of scientific theories and inventions. It can occur in both individual and collective contexts and can be driven by a variety of factors such as curiosity, passion, or the desire for recognition.
Creativity also has the potential to bring about positive change in the world. Throughout history, creative individuals and groups have used their talents to address social, political, and environmental challenges, often inspiring others to take action and make a difference. From the abolitionist movement to the civil rights movement to the environmental movement, creativity has played a crucial role in promoting social justice and positive change.
Despite the many benefits of creativity, it is not without its challenges. The process of creative expression can be fraught with obstacles, from self-doubt and insecurity to external pressures and constraints. Moreover, not all creative ideas are successful or well-received, and many artists and innovators face rejection and criticism as they seek to bring their ideas to fruition. Despite these challenges, however, the human drive to create and imagine persists. Individuals and groups continue to harness the power of creativity to make a difference in the world. From the humblest amateur artist to the most celebrated innovator, the human capacity for creativity remains one of our greatest strengths and sources of inspiration.

SubQuestion No : 48

Q.48 Which of the following factors can drive creativity?

Ans
✗ 1. Self-doubt and insecurity
✓ 2. Curiosity and passion
✗ 3. Fancy and imagination
✗ 4. External pressures and constraints

Question ID : **264330165135**
Option 1 ID : **264330647647**
Option 2 ID : **264330647649**
Option 3 ID : **264330647650**
Option 4 ID : **264330647648**
Status : **Not Answered**
Chosen Option : **--**

Adda247 GET IT ON Google Play

Comprehension:

Read the given passage carefully and answer the questions that follow.
Throughout history, the intricacies of the human mind have been the subject of fascination and inquiry. From ancient philosophers to modern-day neuroscientists, the workings of the brain have been studied and analysed in an attempt to unravel its mysteries. However, despite centuries of research, much remains unknown about the complexities of human cognition and consciousness.
One of the most fascinating aspects of the human mind is its ability to create and imagine. The human mind has the capacity to conceptualise and bring into being ideas that were previously unknown or unimaginable, from artistic expression to scientific discovery. The process of creativity has captured the attention of scholars and laypeople alike and is both enigmatic and awe-inspiring.
There have been many theories proposed to explain the process of creativity. Some suggest that it is a purely subconscious process, while others argue that creativity is a result of conscious effort and intentional problem-solving. Still others suggest that creativity arises from a combination of conscious and subconscious processes.
Despite the ongoing debate over the nature of creativity, one thing is clear: it is a multifaceted and complex phenomenon. Creativity can manifest in a wide range of human activities, from the creation of art and literature to the development of scientific theories and inventions. It can occur in both individual and collective contexts and can be driven by a variety of factors such as curiosity, passion, or the desire for recognition.
Creativity also has the potential to bring about positive change in the world. Throughout history, creative individuals and groups have used their talents to address social, political, and environmental challenges, often inspiring others to take action and make a difference. From the abolitionist movement to the civil rights movement to the environmental movement, creativity has played a crucial role in promoting social justice and positive change.
Despite the many benefits of creativity, it is not without its challenges. The process of creative expression can be fraught with obstacles, from self-doubt and insecurity to external pressures and constraints. Moreover, not all creative ideas are successful or well-received, and many artists and innovators face rejection and criticism as they seek to bring their ideas to fruition. Despite these challenges, however, the human drive to create and imagine persists. Individuals and groups continue to harness the power of creativity to make a difference in the world. From the humblest amateur artist to the most celebrated innovator, the human capacity for creativity remains one of our greatest strengths and sources of inspiration.

SubQuestion No : 49

Q.49 According to the passage, what is one of the challenges of creative expression?

Ans
✗ 1. The absence of external pressures and constraints.
✗ 2. The limited capacity of the human mind.
✓ 3. The lack of appreciation for creative ideas.
✗ 4. The overemphasis on conscious problem-solving.

Question ID : **264330165136**
Option 1 ID : **264330647654**
Option 2 ID : **264330647652**
Option 3 ID : **264330647651**
Option 4 ID : **264330647653**
Status : **Not Answered**
Chosen Option : **--**

Adda247 GET IT ON Google Play

Comprehension:

Read the given passage carefully and answer the questions that follow.
Throughout history, the intricacies of the human mind have been the subject of fascination and inquiry. From ancient philosophers to modern-day neuroscientists, the workings of the brain have been studied and analysed in an attempt to unravel its mysteries. However, despite centuries of research, much remains unknown about the complexities of human cognition and consciousness.
One of the most fascinating aspects of the human mind is its ability to create and imagine. The human mind has the capacity to conceptualise and bring into being ideas that were previously unknown or unimaginable, from artistic expression to scientific discovery. The process of creativity has captured the attention of scholars and laypeople alike and is both enigmatic and awe-inspiring.
There have been many theories proposed to explain the process of creativity. Some suggest that it is a purely subconscious process, while others argue that creativity is a result of conscious effort and intentional problem-solving. Still others suggest that creativity arises from a combination of conscious and subconscious processes.
Despite the ongoing debate over the nature of creativity, one thing is clear: it is a multifaceted and complex phenomenon. Creativity can manifest in a wide range of human activities, from the creation of art and literature to the development of scientific theories and inventions. It can occur in both individual and collective contexts and can be driven by a variety of factors such as curiosity, passion, or the desire for recognition.
Creativity also has the potential to bring about positive change in the world. Throughout history, creative individuals and groups have used their talents to address social, political, and environmental challenges, often inspiring others to take action and make a difference. From the abolitionist movement to the civil rights movement to the environmental movement, creativity has played a crucial role in promoting social justice and positive change.
Despite the many benefits of creativity, it is not without its challenges. The process of creative expression can be fraught with obstacles, from self-doubt and insecurity to external pressures and constraints. Moreover, not all creative ideas are successful or well-received, and many artists and innovators face rejection and criticism as they seek to bring their ideas to fruition. Despite these challenges, however, the human drive to create and imagine persists. Individuals and groups continue to harness the power of creativity to make a difference in the world. From the humblest amateur artist to the most celebrated innovator, the human capacity for creativity remains one of our greatest strengths and sources of inspiration.

SubQuestion No : 50

Q.50 Select the most appropriate ANTONYM for the word 'fraught'.

Ans

✗ 1. Tranquil

✗ 2. Calm

✗ 3. Beset

✓ 4. Devoid

Question ID : **264330165137**
Option 1 ID : **264330647656**
Option 2 ID : **264330647658**
Option 3 ID : **264330647655**
Option 4 ID : **264330647657**
Status : **Not Answered**
Chosen Option : **--**