Sub Inspector in Delhi Police and Central Armed Police Forces Examination 2023 Paper I

Roll Number	
Candidate Name	
Venue Name	
Exam Date	04/10/2023
Exam Time	4:00 PM - 6:00 PM
Subject	SICPO Paper I 2023

Section : **General Intelligence and Reasoning**

Q.1 In a certain code language, 'ACTION' is written as 'TXANLI' and 'DEBATE' is written as 'BVDEGA'. How will 'CHANGE' be written in that language?

Ans
✗ 1. ATHFN
✗ 2. HRPEIU
✗ 3. BJDLER
✓ 4. ASCETN

Question ID : **26433074764**
Option 1 ID : **264330293144**
Option 2 ID : **264330293145**
Option 3 ID : **264330293147**
Option 4 ID : **264330293146**
Status : **Answered**
Chosen Option : **4**

Q.2 Which of the following numbers will replace the question mark (?) in the given series?

38, 57, 40, 59, 42, ?

Ans
✗ 1. 59
✗ 2. 62
✗ 3. 60
✓ 4. 61

Question ID : **26433057339**
Option 1 ID : **264330224340**
Option 2 ID : **264330224343**
Option 3 ID : **264330224341**
Option 4 ID : **264330224342**
Status : **Answered**
Chosen Option : **4**

Q.3 Which of the following numbers will replace the question mark (?) in the given series?
112, 129, 150, 175, 204, ?

Ans
✗ 1. 240
✗ 2. 234
✓ 3. 237
✗ 4. 245

Question ID : **26433067867**
Option 1 ID : **264330265980**
Option 2 ID : **264330265981**
Option 3 ID : **264330265982**
Option 4 ID : **264330265983**
Status : **Answered**
Chosen Option : **3**

Adda247 GET IT ON Google Play

Q.4 **In a certain code language, 'COACH' is coded as XAOHC and 'BERTH' is coded as WREHT. How will 'TRAIN' be coded in the same language?**

Ans
✔ 1. OARNI
✘ 2. PARNI
✘ 3. PARIN
✘ 4. ONIAR

Question ID : **264330132209**
Option 1 ID : **264330517934**
Option 2 ID : **264330517931**
Option 3 ID : **264330517933**
Option 4 ID : **264330517932**
Status : **Answered**
Chosen Option : **1**

Q.5 **If '+' means '–', '–' means '×', '×' means '÷' and '÷' means '+', what will come in place of '?' in the following equation?**
121 × 11 ÷ 28 - 3 + 46 = ?

Ans
✔ 1. 49
✘ 2. 43
✘ 3. 65
✘ 4. 71

Question ID : **264330101148**
Option 1 ID : **264330397140**
Option 2 ID : **264330397137**
Option 3 ID : **264330397138**
Option 4 ID : **264330397139**
Status : **Answered**
Chosen Option : **1**

Q.6 Which of the following terms will replace the question mark (?) in the given series?

LDEA NGIF ? RMQP TPUU

Ans
✘ 1. PMJK
✘ 2. PIMK
✘ 3. PMIK
✔ 4. PJMK

Question ID : **26433085319**
Option 1 ID : **264330334980**
Option 2 ID : **264330334977**
Option 3 ID : **264330334979**
Option 4 ID : **264330334978**
Status : **Answered**
Chosen Option : **4**

Adda247 GET IT ON Google Play

Q.7 **If '+' means '–' , '–' means 'x' , 'x' means '÷' and '÷' means '+', then what will come in place of (?) in the given equation?**
30 + 5 – 2 x 10 ÷ 2 = ?

Ans
✗ 1. 50
✓ 2. 31
✗ 3. 80
✗ 4. 60

Question ID : **264330106671**
Option 1 ID : **264330418985**
Option 2 ID : **264330418986**
Option 3 ID : **264330418988**
Option 4 ID : **264330418987**
Status : **Answered**
Chosen Option : **2**

Q.8

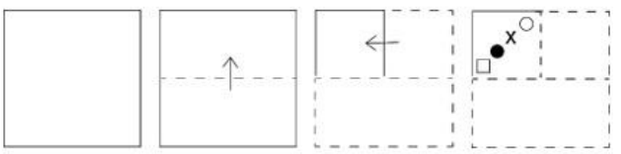

A paper is folded and cut as shown below. How will it appear when unfolded?

Ans
✗ 1. 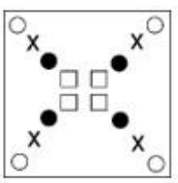
✓ 2. 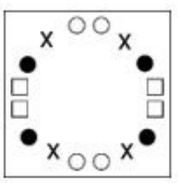
✗ 3. 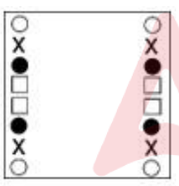
✗ 4. 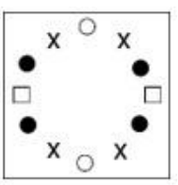

Question ID : **264330103007**
Option 1 ID : **264330404418**
Option 2 ID : **264330404417**
Option 3 ID : **264330404419**
Option 4 ID : **264330404420**
Status : **Answered**
Chosen Option : **2**

Adda247 GET IT ON Google Play

Q.9 **In a certain code language, 'HORSE' is coded as 75 and 'MOVE' is coded as 63. How will 'RACE' be coded in that language?**

Ans
- ✗ 1. 46
- ✗ 2. 32
- ✗ 3. 48
- ✓ 4. 35

Question ID : **26433074708**
Option 1 ID : **264330292922**
Option 2 ID : **264330292920**
Option 3 ID : **264330292923**
Option 4 ID : **264330292921**
Status : **Answered**
Chosen Option : **4**

Q.10 **उस विकल्प का चयन कीजिए, जो तीसरे शब्द से उसी प्रकार संबंधित है, जिस प्रकार दूसरा शब्द पहले शब्द से संबंधित है। (शब्दों को अर्थपूर्ण शब्दों के रूप में माना जाना चाहिए, और वह शब्द में अक्षरों की संख्या/व्यंजनों/स्वरों की संख्या के आधार पर एक-दूसरे से संबंधित नहीं होना चाहिए।)**

आह (Alas) : शोक (woe) :: सुंदरता (Beauty) : ?

Ans
- ✗ 1. मिटाना (Expunge)
- ✗ 2. असुरूपता (Inelegance)
- ✗ 3. असभ्यता (Crudeness)
- ✓ 4. आकर्षण (Charm)

Question ID : **264330145403**
Option 1 ID : **264330569870**
Option 2 ID : **264330569867**
Option 3 ID : **264330569869**
Option 4 ID : **264330569868**
Status : **Answered**
Chosen Option : **4**

Q.11 **Sona goes to a park every day for walking. One morning, she started walking from her home and walked 40 km towards the north. Then she turned to the right and walked 60 km. Again, she turned right and walked 40 km. Lastly, she took a left turn and walked 60 km. In which direction and how far is she from her home?**

Ans
- ✗ 1. East, 90 km
- ✗ 2. West, 120 km
- ✗ 3. West, 60 km
- ✓ 4. East, 120 km

Question ID : **26433097223**
Option 1 ID : **264330381590**
Option 2 ID : **264330381591**
Option 3 ID : **264330381589**
Option 4 ID : **264330381592**
Status : **Answered**
Chosen Option : **4**

Adda247 GET IT ON Google Play

Q.12 Which of the following numbers will replace the question mark (?) in the given series?

3, 5, 7, 12, 37, 69, 357, ?

Ans
✔ 1. 656
✘ 2. 645
✘ 3. 665
✘ 4. 654

Question ID : **264330145294**
Option 1 ID : **264330569432**
Option 2 ID : **264330569433**
Option 3 ID : **264330569431**
Option 4 ID : **264330569434**
Status : **Not Attempted and Marked For Review**
Chosen Option : **--**

Q.13 Three Statements are given followed by Three conclusions numbered I, II and III. Assuming the statements to be true, even if they seem to be at variance with commonly known facts, decide which of the conclusions logically follow(s) from the statements.

Statements:
All plains are mountains.
No sea is a mountain.
Some valleys are seas.

Conclusions:
I. Some valleys are plains.
II. No valley is a mountain.
III. No sea is a plain.

Ans
✔ 1. Only conclusion III follows.
✘ 2. Only conclusion II follows.
✘ 3. Both conclusions I and II follow.
✘ 4. Only conclusion I follows.

Question ID : **264330145340**
Option 1 ID : **264330569616**
Option 2 ID : **264330569617**
Option 3 ID : **264330569615**
Option 4 ID : **264330569618**
Status : **Answered**
Chosen Option : **1**

Q.14 Select the option that represents the letters that, when placed from left to right in the blanks below, will complete the letter series.

P _ R R _ P Q _ _ S _ Q R _ S P _ R R S

Ans
✘ 1. R Q P Q R S Q
✘ 2. S Q R R Q P R
✘ 3. S Q Q R R P Q
✔ 4. Q S R R P R Q

Question ID : **264330180746**
Option 1 ID : **264330708954**
Option 2 ID : **264330708951**
Option 3 ID : **264330708953**
Option 4 ID : **264330708952**
Status : **Answered**
Chosen Option : **4**

Adda247 GET IT ON Google Play

Q.15 **If A denotes '+', B denotes '×', C denotes '−', and D denotes '÷', then what will be the value of the following equation?**
16 B 5 A 112 D 8 C 32 = ?

Ans
✗ 1. 65
✗ 2. 72
✓ 3. 62
✗ 4. 57

Question ID : **264330129783**
Option 1 ID : **264330508364**
Option 2 ID : **264330508365**
Option 3 ID : **264330508366**
Option 4 ID : **264330508363**
Status : **Answered**
Chosen Option : **3**

Q.16 **Six students Shree, Dayal, Sharda, Tripti, Shrishti and Manju are sitting around a circular table facing the centre (not necessarily in the same order). Shree is an immediate neighbour of both Dayal and Tripti. Manju is sitting second to the right of Dayal. Shrishti is an immediate neighbour of both Manju and Tripti.**
Who is an immediate neighbour of Sharda?

Ans
✓ 1. Dayal
✗ 2. Shree
✗ 3. Tripti
✗ 4. Shrishti

Question ID : **26433082278**
Option 1 ID : **264330322946**
Option 2 ID : **264330322945**
Option 3 ID : **264330322947**
Option 4 ID : **264330322948**
Status : **Answered**
Chosen Option : **1**

Q.17 **Select the option that is related to the fourth term in the same way as the first term is related to the second term and the fifth term is related to the sixth term.**
2 : 26 :: ? : 152 :: 27 : 1026

Ans
✗ 1. 6
✓ 2. 8
✗ 3. 24
✗ 4. 13

Question ID : **26433079358**
Option 1 ID : **264330311421**
Option 2 ID : **264330311422**
Option 3 ID : **264330311423**
Option 4 ID : **264330311420**
Status : **Answered**
Chosen Option : **2**

Adda247 GET IT ON Google Play

Q.18

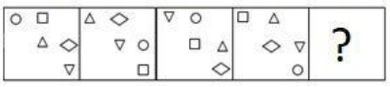

Select the figure that will replace the question mark (?) in the following figure series.

Ans

✔ 1. 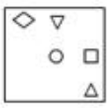

✘ 2. 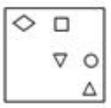

✘ 3. 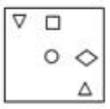

✘ 4. 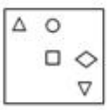

Question ID : **264330145491**
Option 1 ID : **264330570220**
Option 2 ID : **264330570219**
Option 3 ID : **264330570222**
Option 4 ID : **264330570221**
Status : **Answered**
Chosen Option : **1**

Adda247

Adda247 GET IT ON Google Play

Q.19

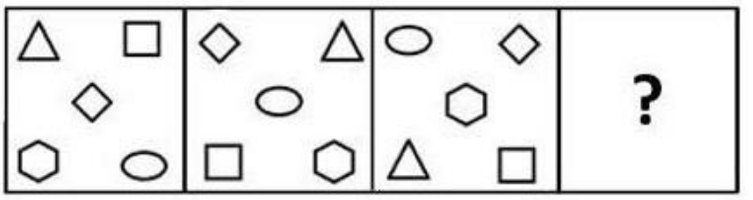

Select a suitable figure from the answer figures which would replace the question mark (?).

Ans

✗ 1.

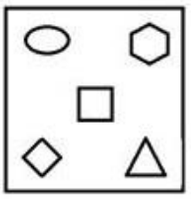

✓ 2.

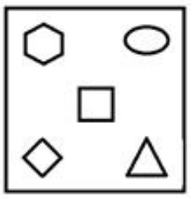

✗ 3.

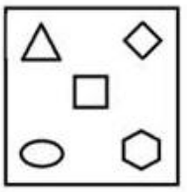

✗ 4.

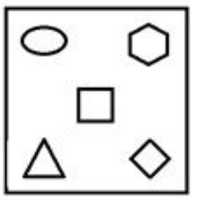

Question ID : **26433066046**
Option 1 ID : **264330258728**
Option 2 ID : **264330258729**
Option 3 ID : **264330258731**
Option 4 ID : **264330258730**
Status : **Answered**
Chosen Option : **2**

Q.20 **If '+' means '−', '−' means '×', '×' means '÷' and '÷' means '+', what will come in place of '?' in the following equation?**
83 ÷ 12 - 65 × 13 + 47 = ?

Ans

✗ 1. 92

✓ 2. 96

✗ 3. 79

✗ 4. 108

Question ID : **264330101151**
Option 1 ID : **264330397149**
Option 2 ID : **264330397151**
Option 3 ID : **264330397152**
Option 4 ID : **264330397150**
Status : **Answered**
Chosen Option : **2**

Adda247 GET IT ON Google Play

Q.21 **In a certain code language, "GBTA" is coded as "24" and "ZWQVI" is coded as "30". How will "DLUCPR" be coded in that language?**

Ans
✗ 1. 30
✗ 2. 28
✗ 3. 24
✓ 4. 36

Question ID : **264330132245**
Option 1 ID : **264330518077**
Option 2 ID : **264330518075**
Option 3 ID : **264330518076**
Option 4 ID : **264330518078**
Status : **Answered**
Chosen Option : **4**

Q.22 **In this question, three statements are given, followed by two conclusions numbered I and II. Assuming the statements to be true, even if they seem to be at variance with commonly known facts, decide which of the conclusions logically follows/follow from the statements.**
Statements:
I. Some rooms are cages.
II. Some cages are enclosures.
III. All enclosures are houses.
Conclusions:
I. Some houses are cages.
II. All rooms are enclosures.

Ans
✗ 1. Both conclusions I and II follow
✓ 2. Only conclusion I follows
✗ 3. Neither conclusion I nor II follows
✗ 4. Only conclusion II follows

Question ID : **264330104077**
Option 1 ID : **264330408611**
Option 2 ID : **264330408609**
Option 3 ID : **264330408612**
Option 4 ID : **264330408610**
Status : **Answered**
Chosen Option : **2**

Adda247

Adda247 GET IT ON Google Play

Q.23

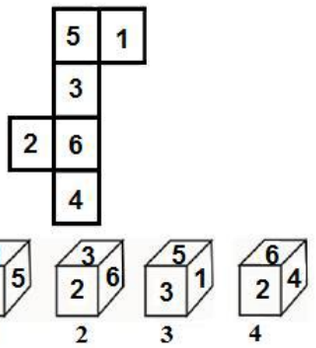

If the given sheet is folded to form a cube, which of the given figures are possible?
(The numbers are shown to indicate the sides only.)

Ans
✗ 1. All 1, 2, 3 and 4
✗ 2. Only 2 and 3
✗ 3. Only 1, 2 and 3
✓ 4. Only 2, 3 and 4

Question ID : **26433065673**
Option 1 ID : **264330257252**
Option 2 ID : **264330257254**
Option 3 ID : **264330257253**
Option 4 ID : **264330257255**
Status : **Answered**
Chosen Option : **4**

Q.24 If '+' means '–', '–' means '×', '×' means '÷', '÷' means '+', then what will come in place of the question mark (?) in the following equation?
14 – 7 ÷ 42 × 6 + 33 = ?

Ans
✓ 1. 72
✗ 2. 84
✗ 3. 68
✗ 4. 56

Question ID : **264330126056**
Option 1 ID : **264330493899**
Option 2 ID : **264330493896**
Option 3 ID : **264330493898**
Option 4 ID : **264330493897**
Status : **Answered**
Chosen Option : **1**

Adda247 GET IT ON Google Play

Q.25

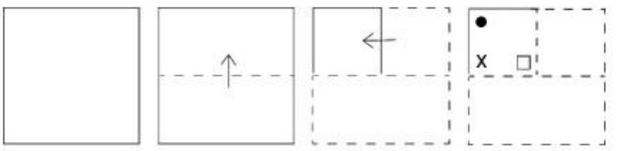

A paper is folded and cut as shown below. How will it appear when unfolded?

Ans

✗ 1.
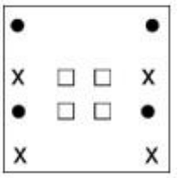

✗ 2.
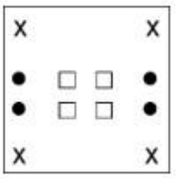

✓ 3.
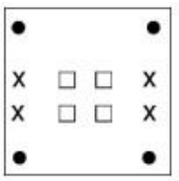

✗ 4.
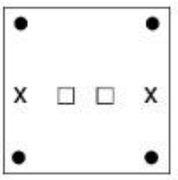

Question ID : **264330103005**
Option 1 ID : **264330404411**
Option 2 ID : **264330404410**
Option 3 ID : **264330404412**
Option 4 ID : **264330404409**
Status : **Answered**
Chosen Option : **3**

Q.26 Two statements are given, followed by two conclusions numbered I and II. Assuming the statements to be true, even if they seem to be at variance with commonly known facts, decide which of the conclusions logically follow(s) from the statements.
Statements:
All kids are small.
Some funny are kids.
Conclusions:
I) Some funny are small.
II) Some small are kids.

Ans
✗ 1. Only Conclusion I follows
✓ 2. Both Conclusions I and II follow.
✗ 3. Only Conclusion II follows.
✗ 4. Neither Conclusion I nor II follows.

Question ID : **26433067703**
Option 1 ID : **264330265324**
Option 2 ID : **264330265326**
Option 3 ID : **264330265325**
Option 4 ID : **264330265327**
Status : **Answered**
Chosen Option : **2**

Adda247 GET IT ON Google Play

Q.27 Select the option that represents the correct order of the given words as they would appear in an English dictionary?
1.Puritan
2.Purpose
3.Purge
4.Purgatory
5.Purify

Ans
✗ 1. 3, 4, 5, 1, 2
✗ 2. 5, 4, 3, 1, 2
✗ 3. 4, 5, 3, 1, 2
✓ 4. 4, 3, 5, 1, 2

Question ID : **26433067242**
Option 1 ID : **264330263483**
Option 2 ID : **264330263480**
Option 3 ID : **264330263482**
Option 4 ID : **264330263481**
Status : **Answered**
Chosen Option : **4**

Adda247

Adda247 GET IT ON Google Play

Q.28

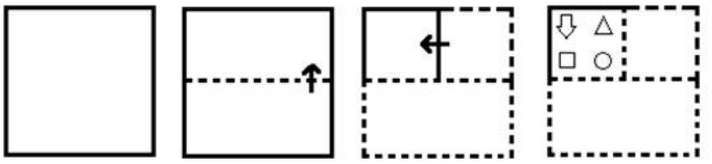

The sequence of folding a piece of paper and the manner in which the folded paper is cut is shown in the following figures. How would this paper look when unfolded?

Ans

✗ 1.

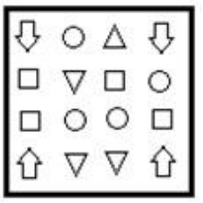

✓ 2.

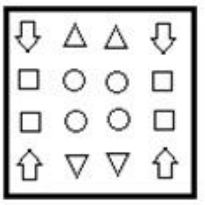

✗ 3.

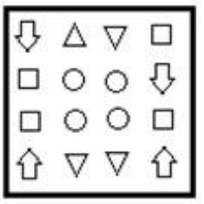

✗ 4.

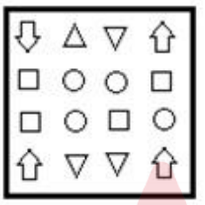

Question ID : **26433074794**
Option 1 ID : **264330293264**
Option 2 ID : **264330293266**
Option 3 ID : **264330293267**
Option 4 ID : **264330293265**
Status : **Answered**
Chosen Option : **2**

Adda247 GET IT ON Google Play

Q.29

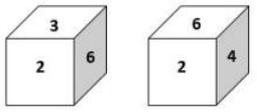

Two different positions of the same dice are shown, the six faces of which are numbered from 1 to 6. Select the number that will be on the face opposite to the one showing '4'.

Ans
- ✗ 1. 5
- ✗ 2. 1
- ✓ 3. 3
- ✗ 4. 6

Question ID : **26433058065**
Option 1 ID : **264330227244**
Option 2 ID : **264330227245**
Option 3 ID : **264330227246**
Option 4 ID : **264330227247**
Status : **Answered**
Chosen Option : **3**

Q.30 उस विकल्प का चयन करें, जो तीसरे शब्द से उसी प्रकार संबंधित है, जिस प्रकार दूसरा शब्द पहले शब्द से संबंधित है। (शब्दों को अर्थपूर्ण शब्दों के रूप में माना जाना चाहिए, और इनको शब्द में अक्षरों की संख्या/व्यंजनों/स्वरों की संख्या के आधार पर एक-दूसरे से संबंधित नहीं किया जाना चाहिए।)
व्हेल (Whale) : स्तनपायी (Mammal) :: मगरमच्छ (Crocodile) : ?

Ans
- ✗ 1. कृंतक (Rodent)
- ✗ 2. उभयचर (Amphibian)
- ✗ 3. समुद्र (Sea)
- ✓ 4. सरीसृप (Reptile)

Question ID : **26433091600**
Option 1 ID : **264330359766**
Option 2 ID : **264330359765**
Option 3 ID : **264330359768**
Option 4 ID : **264330359767**
Status : **Answered**
Chosen Option : **4**

Q.31 X, from his house, ran 200 steps towards the east and then ran 30 steps after turning to his right to reach a monastery. He then ran 30 steps towards his right and reached a point W. He then turned again towards his right and ran 30 steps. From there, turning towards his right he ran 130 steps. He then turned towards his left and ran 10 steps to reach a bakery. In which direction is the bakery with respect to X's house?

Ans
- ✗ 1. East
- ✗ 2. South-East
- ✓ 3. North-East
- ✗ 4. North

Question ID : **26433057309**
Option 1 ID : **264330224221**
Option 2 ID : **264330224223**
Option 3 ID : **264330224222**
Option 4 ID : **264330224220**
Status : **Answered**
Chosen Option : **3**

Adda247 GET IT ON Google Play

Q.32 **Four letter-clusters have been given, out of which three are alike in some manner and one is different. Select the odd letter-cluster.**

Ans
✔ 1. NJPM
✘ 2. EAFD
✘ 3. VRWU
✘ 4. LHMK

Question ID : **264330180755**
Option 1 ID : **264330708990**
Option 2 ID : **264330708987**
Option 3 ID : **264330708989**
Option 4 ID : **264330708988**
Status : **Answered**
Chosen Option : **1**

Q.33 **Select the option that is related to the fourth term in the same way as the first term is related to the second term and the fifth term is related to the sixth term.**
5 : 24 :: ? : 143 :: 4 : 15

Ans
✘ 1. 7
✔ 2. 12
✘ 3. 8
✘ 4. 11

Question ID : **26433079355**
Option 1 ID : **264330311408**
Option 2 ID : **264330311410**
Option 3 ID : **264330311409**
Option 4 ID : **264330311411**
Status : **Answered**
Chosen Option : **2**

Q.34 **If '+' means 'divided by', '–' means 'added to', '×' means 'subtracted from' and '÷' means 'multiplied by', then what will be the value of the following expression?**

[{(23 × 15) - (2 ÷ 2)} + (2 - 4)] ÷ 2

Ans
✘ 1. 8
✘ 2. 2
✘ 3. 6
✔ 4. 4

Question ID : **264330130376**
Option 1 ID : **264330510618**
Option 2 ID : **264330510615**
Option 3 ID : **264330510617**
Option 4 ID : **264330510616**
Status : **Answered**
Chosen Option : **4**

Adda247 GET IT ON Google Play

Q.35 Which of the following numbers will replace the question mark (?) in the given series?
261, 232, 203, ?, 145, 116

Ans
✔ 1. 174
✘ 2. 188
✘ 3. 192
✘ 4. 186

Question ID : **26433067625**
Option 1 ID : **264330265013**
Option 2 ID : **264330265015**
Option 3 ID : **264330265014**
Option 4 ID : **264330265012**
Status : **Answered**
Chosen Option : **1**

Q.36 In a certain code language, 'HUSTLE' is written as 'SFHEOT' and 'BRIGHT' is written as 'IIBTSG'. How will 'TUNNEL' be written in that language?

Ans
✘ 1. NRTPEN
✘ 2. NGTYPN
✔ 3. NFTLVN
✘ 4. RNLPED

Question ID : **26433074761**
Option 1 ID : **264330293134**
Option 2 ID : **264330293132**
Option 3 ID : **264330293133**
Option 4 ID : **264330293135**
Status : **Answered**
Chosen Option : **3**

Q.37 Select the Venn diagram that best illustrates the relationship between the following classes.

Spoon, Soup, Rice

Ans
✔ 1. 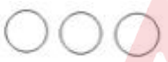
✘ 2. 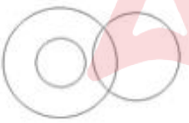
✘ 3. 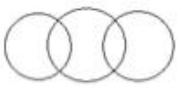
✘ 4. 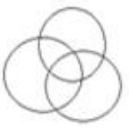

Question ID : **264330145360**
Option 1 ID : **264330569697**
Option 2 ID : **264330569698**
Option 3 ID : **264330569695**
Option 4 ID : **264330569696**
Status : **Answered**
Chosen Option : **1**

Q.38

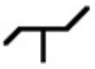

Select the option figure in which the given figure is embedded as its part (rotation is NOT allowed).

Ans

✗ 1. 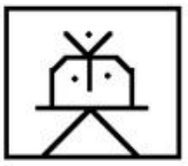

✗ 2. 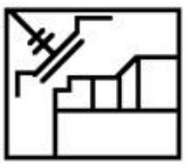

✗ 3. 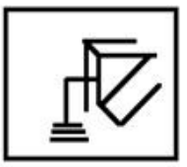

✓ 4. 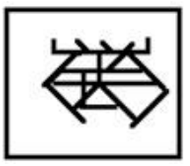

Question ID : **264330117423**
Option 1 ID : **264330461734**
Option 2 ID : **264330461736**
Option 3 ID : **264330461735**
Option 4 ID : **264330461733**
Status : **Answered**
Chosen Option : **4**

Q.39 'P $ Q' means 'P is the daughter of Q'
'P ? Q' means 'P is the son of Q'
'P * Q' means 'P is the sister of Q '
'P = Q' means 'P is the father of Q '
If 'D $ G * U ? F', how is G related to F?

Ans
✗ 1. Father's sister
✗ 2. Mother's sister
✗ 3. Brother
✓ 4. Daughter

Question ID : **26433090231**
Option 1 ID : **264330354402**
Option 2 ID : **264330354401**
Option 3 ID : **264330354404**
Option 4 ID : **264330354403**
Status : **Answered**
Chosen Option : **4**

Adda247 GET IT ON Google Play

Q.40 **Select the set in which the numbers are related in the same way as are the numbers of the following sets.**
(NOTE : Operations should be performed on the whole numbers, without breaking down the numbers into its constituent digits. E.g. 13- Operations on 13 such as adding /subtracting /multiplying etc. to 13 can be performed. Breaking down 13 into 1 and 3 and then performing mathematical operations on 1 and 3 is not allowed.)

(13, 18, 21)
(11, 25, 8)

Ans
✗ 1. (6, 10, 12)
✗ 2. (4, 12, 24)
✗ 3. (8, 16, 23)
✓ 4. (14, 33, 9)

Question ID : **264330057438**
Option 1 ID : **264330224739**
Option 2 ID : **264330224737**
Option 3 ID : **264330224738**
Option 4 ID : **264330224736**
Status : **Answered**
Chosen Option : **4**

Q.41 **Which two signs should be interchanged to make the given equation correct?**
31 ÷ 48 × 7 – 322 + 23 = 353

Ans
✗ 1. ÷ and –
✗ 2. – and ×
✗ 3. × and +
✓ 4. ÷ and +

Question ID : **264330129527**
Option 1 ID : **264330507474**
Option 2 ID : **264330507477**
Option 3 ID : **264330507476**
Option 4 ID : **264330507475**
Status : **Answered**
Chosen Option : **4**

Q.42 **Seven students A, B, C, D, E, F and G are sitting around a circular table facing the centre. C is an immediate neighbour of both E and F. D is sitting third to the left of C and to the immediate right of A. A is sitting second to the right of E. B is an immediate neighbour of both E and A. G is to the immediate left of F. Who is the immediate neigbour of both C and G?**

Ans
✗ 1. E
✓ 2. F
✗ 3. A
✗ 4. D

Question ID : **264330145421**
Option 1 ID : **264330569941**
Option 2 ID : **264330569939**
Option 3 ID : **264330569940**
Option 4 ID : **264330569942**
Status : **Answered**
Chosen Option : **2**

Adda247 GET IT ON Google Play

Q.43 **Select the correct option that indicates the arrangement of the given words in the order in which they appear in an English dictionary.**

1. Stoop
2. Stoke
3. Storage
4. Stock
5. Storey
6. Stomach

Ans
✗ 1. 2, 4, 6, 3, 1, 5
✗ 2. 2, 4, 6, 1, 3, 5
✗ 3. 4, 2, 6, 3, 1, 5
✓ 4. 4, 2, 6, 1, 3, 5

Question ID : **264330145380**
Option 1 ID : **264330569775**
Option 2 ID : **264330569778**
Option 3 ID : **264330569776**
Option 4 ID : **264330569777**
Status : **Answered**
Chosen Option : **4**

Q.44 **Three of the following letter-clusters are alike in some manner and one is different. Select the one that is different.**

Ans
✗ 1. JEAX
✗ 2. DYUR
✓ 3. WDXC
✗ 4. QLHE

Question ID : **264330145346**
Option 1 ID : **264330569641**
Option 2 ID : **264330569640**
Option 3 ID : **264330569639**
Option 4 ID : **264330569642**
Status : **Answered**
Chosen Option : **3**

Adda247

Adda247 GET IT ON Google Play

Q.45

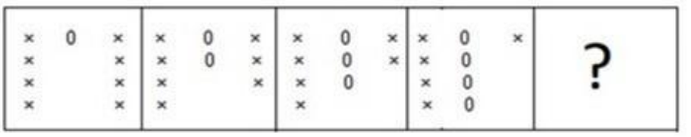

Select the figure from among the given options that can replace the question mark (?) in the following series.

Ans

✔ 1.

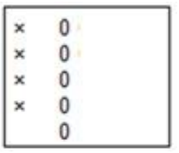

✘ 2.

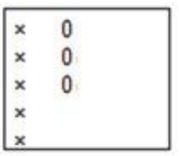

✘ 3.

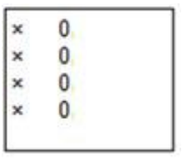

✘ 4.

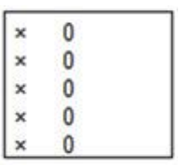

Question ID : **26433087153**
Option 1 ID : **264330342252**
Option 2 ID : **264330342250**
Option 3 ID : **264330342251**
Option 4 ID : **264330342249**
Status : **Answered**
Chosen Option : **1**

Adda247

Adda247 GET IT ON Google Play

Q.46

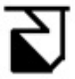

Select the option figure in which the given figure is embedded as its part (rotation is NOT allowed).

Ans

✔ 1. 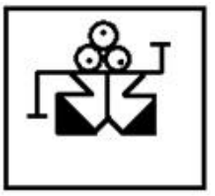

✘ 2. 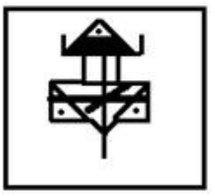

✘ 3. 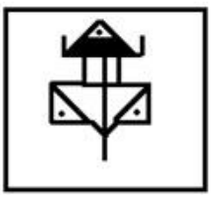

✘ 4. 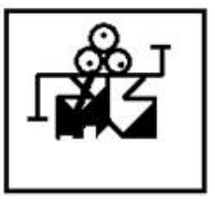

Question ID : **264330117426**
Option 1 ID : **264330461746**
Option 2 ID : **264330461748**
Option 3 ID : **264330461747**
Option 4 ID : **264330461745**
Status : **Answered**
Chosen Option : **1**

Q.47 Select the set in which the numbers are related in the same way as are the numbers of the following set.

(NOTE : Operations should be performed on the whole numbers, without breaking down the numbers into its constituent digits. E.g. 13 – Operations on 13 such as adding /subtracting /multiplying etc. to 13 can be performed. Breaking down 13 into 1 and 3 and then performing mathematical operations on 1 and 3 is NOT allowed)

(1, 16 , 3)
(21, 529, 2)

Ans
✘ 1. (5, 189, 8)
✘ 2. (7, 364, 12)
✘ 3. (11, 429, 2)
✔ 4. (8, 100, 2)

Question ID : **264330145317**
Option 1 ID : **264330569524**
Option 2 ID : **264330569525**
Option 3 ID : **264330569526**
Option 4 ID : **264330569523**
Status : **Answered**
Chosen Option : **4**

Adda247 GET IT ON Google Play

Q.48

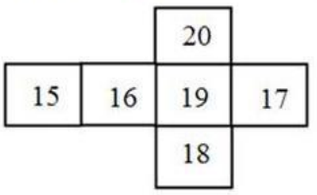

If the given sheet is folded to form a cube, which of the following figures is possible?

Ans

✗ 1.
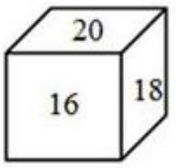

✗ 2.
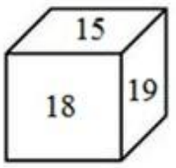

✗ 3.
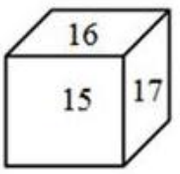

✓ 4.
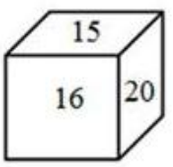

Question ID : **26433059913**
Option 1 ID : **264330234484**
Option 2 ID : **264330234487**
Option 3 ID : **264330234485**
Option 4 ID : **264330234486**
Status : **Answered**
Chosen Option : **4**

Q.49 **Select the option that represents the letters that, when sequentially placed from left to right in the blanks below, will complete the letter series.**
P _ _ O N _ L B _ N P L _ O _ P L _ _ N

Ans
✓ 1. L B P O B N B O
✗ 2. L B P B O N B O
✗ 3. L P B O B N N O
✗ 4. L B P O B B N O

Question ID : **26433068924**
Option 1 ID : **264330270210**
Option 2 ID : **264330270211**
Option 3 ID : **264330270209**
Option 4 ID : **264330270208**
Status : **Answered**
Chosen Option : **1**

Adda247 GET IT ON Google Play

Q.50 **A @ B means 'A is the husband of B'**
A & B means 'A is the mother of B'
A # B means 'A is the daughter of B'
If L @ M & K @ J # P, then how is J related to L?

Ans
✔ 1. Son's wife
✘ 2. Daughter's husband
✘ 3. Mother
✘ 4. Son

Question ID : **264330126022**
Option 1 ID : **264330493762**
Option 2 ID : **264330493760**
Option 3 ID : **264330493763**
Option 4 ID : **264330493761**
Status : **Answered**
Chosen Option : **1**

Section : **General Knowledge and General Awareness**

Q.1 **Choose the INCORRECT statement out of the following.**

Ans
✘ 1. Most parts of the country receive rainfall from June to September.
✘ 2. The annual precipitation in Meghalaya is over 400 cm.
✘ 3. Some parts like the Tamil Nadu's coast gets a large portion of its rains during October and November.
✔ 4. There is increase in rainfall generally from east to west in the Northern Plains.

Question ID : **264330169313**
Option 1 ID : **264330664032**
Option 2 ID : **264330664031**
Option 3 ID : **264330664033**
Option 4 ID : **264330664034**
Status : **Answered**
Chosen Option : **4**

Q.2 **How many cities are covered under the Atal Mission for Rejuvenation and Urban Transformation (AMRUT) scheme?**

Ans
✘ 1. 200
✘ 2. 300
✘ 3. 400
✔ 4. 500

Question ID : **26433064567**
Option 1 ID : **264330252863**
Option 2 ID : **264330252862**
Option 3 ID : **264330252861**
Option 4 ID : **264330252860**
Status : **Not Answered**
Chosen Option : **--**

Adda247 GET IT ON Google Play

Q.3 Select the correct combination of the temple and the state in which it is located.

Ans
1. Mahakaleshwar Jyotirlinga–Uttarakhand
2. Kamakhya Temple–Assam
3. Jagannath Temple–West Bengal
4. Somnath Jyotirlinga Temple–Maharashtra

Question ID : **264330141822**
Option 1 ID : **264330555608**
Option 2 ID : **264330555607**
Option 3 ID : **264330555609**
Option 4 ID : **264330555610**
Status : **Answered**
Chosen Option : **2**

Q.4 The liability to pay the tax and the actual burden of which of the following taxes lie on two different persons?

Ans
1. Corporation Tax
2. Income Tax
3. Capital Gains Tax
4. Goods and Services Tax

Question ID : **264330145240**
Option 1 ID : **264330569215**
Option 2 ID : **264330569218**
Option 3 ID : **264330569216**
Option 4 ID : **264330569217**
Status : **Answered**
Chosen Option : **4**

Q.5 Which of the following CANNOT be grouped under physiographic divisions of India?

Ans
1. The Himalayas
2. Appalachian Mountains
3. The Indian Desert
4. The Island

Question ID : **264330163235**
Option 1 ID : **264330640252**
Option 2 ID : **264330640251**
Option 3 ID : **264330640254**
Option 4 ID : **264330640253**
Status : **Not Answered**
Chosen Option : **--**

Q.6 Why do pickles last longer?

Ans
1. Only beneficial bacteria can grow in the pickle.
2. The water content of the pickle protect the pickle from spoilage.
3. Pickle is prepared in a vacuum so that no harmful bacteria can grow on it.
4. Bacterial and fungal cells get plasmolysed in high salt concentration of pickle.

Question ID : **26433089677**
Option 1 ID : **264330352209**
Option 2 ID : **264330352210**
Option 3 ID : **264330352211**
Option 4 ID : **264330352212**
Status : **Answered**
Chosen Option : **4**

Adda247 GET IT ON Google Play

Q.7 When was the Prime Minister's Employment Generation Programme (PMEGP) launched?

Ans
1. 2006 ✗
2. 2008 ✓
3. 2012 ✗
4. 2009 ✗

Question ID : **264330157101**
Option 1 ID : **264330615776**
Option 2 ID : **264330615777**
Option 3 ID : **264330615778**
Option 4 ID : **264330615775**
Status : **Not Answered**
Chosen Option : **--**

Q.8 Which state among the following started the Hornbill Festival to encourage interaction among the tribes and to promote the cultural heritage of the state?

Ans
1. Chhattisgarh ✗
2. West Bengal ✗
3. Assam ✗
4. Nagaland ✓

Question ID : **26433054216**
Option 1 ID : **264330211848**
Option 2 ID : **264330211851**
Option 3 ID : **264330211850**
Option 4 ID : **264330211849**
Status : **Answered**
Chosen Option : **4**

Q.9 The agricultural land below the main canal water level forms the _____.

Ans
1. flow system ✗
2. lift system ✗
3. command area ✓
4. warebandi ✗

Question ID : **264330163192**
Option 1 ID : **264330640081**
Option 2 ID : **264330640082**
Option 3 ID : **264330640079**
Option 4 ID : **264330640080**
Status : **Answered**
Chosen Option : **1**

Q.10 Identify the pigment that gives blood its colour.

Ans
1. Ferritin ✗
2. Chlorophyll ✗
3. Xanthophyll ✗
4. Haemoglobin ✓

Question ID : **26433064753**
Option 1 ID : **264330253606**
Option 2 ID : **264330253605**
Option 3 ID : **264330253604**
Option 4 ID : **264330253607**
Status : **Answered**
Chosen Option : **1**

Adda247 GET IT ON Google Play

Q.11 Who was the teacher of the famous musician Tansen?

Ans
✗ 1. Ravidas
✓ 2. Swami Haridas
✗ 3. Kalidas
✗ 4. Surdas

Question ID : **26433074861**
Option 1 ID : **264330293533**
Option 2 ID : **264330293535**
Option 3 ID : **264330293534**
Option 4 ID : **264330293532**
Status : **Answered**
Chosen Option : **4**

Q.12 Pandit Ram Narayan a famous instrumentalist, is known for playing which of the following instruments?

Ans
✗ 1. Ghatam
✗ 2. Veena
✗ 3. Sarod
✓ 4. Sarangi

Question ID : **264330145168**
Option 1 ID : **264330568930**
Option 2 ID : **264330568929**
Option 3 ID : **264330568927**
Option 4 ID : **264330568928**
Status : **Not Answered**
Chosen Option : **--**

Q.13 Which scientist synthesised an organic compound, urea, from an inorganic compound, ammonium cyanate?

Ans
✓ 1. F Wohler
✗ 2. Kolbe
✗ 3. Berthelot
✗ 4. Berzelius

Question ID : **264330145224**
Option 1 ID : **264330569152**
Option 2 ID : **264330569153**
Option 3 ID : **264330569151**
Option 4 ID : **264330569154**
Status : **Answered**
Chosen Option : **1**

Q.14 Which of the following is an autobiography of the international tennis player Andre Agassi?

Ans
✓ 1. Open: An Autobiography
✗ 2. Becoming
✗ 3. Too Many Reasons to Live
✗ 4. Me

Question ID : **264330145178**
Option 1 ID : **264330568969**
Option 2 ID : **264330568967**
Option 3 ID : **264330568968**
Option 4 ID : **264330568970**
Status : **Not Answered**
Chosen Option : **--**

Adda247 GET IT ON Google Play

Q.15 The Bishnu Rabha Award 2019 went to the noted _____ dance exponent Kumari Laitjonam Ebampisok Devi.

Ans
1. Odissi
2. Manipuri
3. Kuchipudi
4. Kathakali

Question ID : **26433054503**
Option 1 ID : **264330212999**
Option 2 ID : **264330212996**
Option 3 ID : **264330212998**
Option 4 ID : **264330212997**
Status : **Not Answered**
Chosen Option : **--**

Q.16 Which of the following rights was deleted from the list of fundamental rights by the 44th Constitutional Amendment Act?

Ans
1. Right to freedom of religion
2. Right to property
3. Right to freedom
4. Right to equality

Question ID : **264330111521**
Option 1 ID : **264330438171**
Option 2 ID : **264330438172**
Option 3 ID : **264330438170**
Option 4 ID : **264330438169**
Status : **Answered**
Chosen Option : **2**

Q.17 Which Manipuri dance expert founded Govindji Nartanalaya dance school for women in Imphal ?

Ans
1. Guru Bipin Singh
2. Rajkumar Singhajit Singh
3. Guru Amubi
4. Phanjoubam Iboton Singh

Question ID : **26433054508**
Option 1 ID : **264330213016**
Option 2 ID : **264330213017**
Option 3 ID : **264330213018**
Option 4 ID : **264330213019**
Status : **Not Answered**
Chosen Option : **--**

Q.18 Who was the eldest of four sons of Babur?

Ans
1. Hindal
2. Askari
3. Kamran
4. Humayun

Question ID : **264330109024**
Option 1 ID : **264330428375**
Option 2 ID : **264330428374**
Option 3 ID : **264330428373**
Option 4 ID : **264330428376**
Status : **Not Answered**
Chosen Option : **--**

Adda247 GET IT ON Google Play

Q.19 **As per Article 361 of the Constitution of India, who among the following shall NOT be answerable to any court for the exercise and performance of the powers and duties of his/her office?**

Ans
✗ 1. Chief Minister
✗ 2. Secretary
✗ 3. Prime Minister
✓ 4. Governor

Question ID : **264330145271**
Option 1 ID : **264330569340**
Option 2 ID : **264330569342**
Option 3 ID : **264330569339**
Option 4 ID : **264330569341**
Status : **Answered**
Chosen Option : **4**

Q.20 **What is the chemical formula for the aldehyde group?**

Ans
✗ 1. –COOH
✗ 2. –OH
✗ 3. $–CH_2O$
✓ 4. –CHO

Question ID : **264330145223**
Option 1 ID : **264330569149**
Option 2 ID : **264330569148**
Option 3 ID : **264330569150**
Option 4 ID : **264330569147**
Status : **Answered**
Chosen Option : **4**

Q.21 **How many balls are there in an over in cricket?**

Ans
✗ 1. 4
✓ 2. 6
✗ 3. 7
✗ 4. 5

Question ID : **264330118905**
Option 1 ID : **264330466275**
Option 2 ID : **264330466277**
Option 3 ID : **264330466278**
Option 4 ID : **264330466276**
Status : **Answered**
Chosen Option : **2**

Q.22 **In Which year did Ernst Haeckel introduced the term 'ecology' to describe the economies of living forms?**

Ans
✗ 1. 1888
✗ 2. 1884
✗ 3. 1887
✓ 4. 1866

Question ID : **264330145194**
Option 1 ID : **264330569034**
Option 2 ID : **264330569031**
Option 3 ID : **264330569033**
Option 4 ID : **264330569032**
Status : **Answered**
Chosen Option : **4**

Adda247 GET IT ON Google Play

Q.23 Which schedule of the Constitution of India contains provisions for disqualification of legislator on the ground of defection?

Ans
✔ 1. Schedule-X
✘ 2. Schedule-IX
✘ 3. Schedule-XI
✘ 4. Schedule-VIII

Question ID : **264330130474**
Option 1 ID : **264330511008**
Option 2 ID : **264330511007**
Option 3 ID : **264330511009**
Option 4 ID : **264330511010**
Status : **Answered**
Chosen Option : **1**

Q.24 When was the first World Weightlifting Championship organized by the World Weightlifting Federation in London, UK?

Ans
✔ 1. March 1891
✘ 2. March 1991
✘ 3. March 2000
✘ 4. March 1895

Question ID : **26433059423**
Option 1 ID : **264330232563**
Option 2 ID : **264330232560**
Option 3 ID : **264330232561**
Option 4 ID : **264330232562**
Status : **Not Answered**
Chosen Option : **--**

Q.25 Which of the following years was declared as the international year of micro credit by the UN?

Ans
✘ 1. 2008
✘ 2. 2004
✘ 3. 2002
✔ 4. 2005

Question ID : **264330141450**
Option 1 ID : **264330554138**
Option 2 ID : **264330554136**
Option 3 ID : **264330554135**
Option 4 ID : **264330554137**
Status : **Not Answered**
Chosen Option : **--**

Q.26 Chapchar Kut festival is predominantly celebrated in _____.

Ans
✘ 1. Nagaland
✔ 2. Mizoram
✘ 3. Manipur
✘ 4. Meghalaya

Question ID : **264330164807**
Option 1 ID : **264330646357**
Option 2 ID : **264330646356**
Option 3 ID : **264330646358**
Option 4 ID : **264330646355**
Status : **Answered**
Chosen Option : **2**

Adda247 GET IT ON Google Play

Q.27 The age of the Earth is currently thought to be:

Ans
✔ 1. 4.5 billion years
✘ 2. 4 billion years
✘ 3. 3.5 billion years
✘ 4. 5 billion years

Question ID : **26433064466**
Option 1 ID : **264330252457**
Option 2 ID : **264330252458**
Option 3 ID : **264330252459**
Option 4 ID : **264330252456**
Status : **Not Answered**
Chosen Option : **--**

Q.28 When did the first Five-Year Plan end?

Ans
✔ 1. March 1956
✘ 2. January 1956
✘ 3. December 1955
✘ 4. February 1956

Question ID : **264330145250**
Option 1 ID : **264330569258**
Option 2 ID : **264330569256**
Option 3 ID : **264330569255**
Option 4 ID : **264330569257**
Status : **Not Answered**
Chosen Option : **--**

Q.29 Which Article of the Constitution clarifies that policies like 'reservation' is not a violation of right to equality?

Ans
✔ 1. Article 16 (4)
✘ 2. Article 14 (1)
✘ 3. Article 21
✘ 4. Article 15 (2)

Question ID : **264330116396**
Option 1 ID : **264330457671**
Option 2 ID : **264330457669**
Option 3 ID : **264330457672**
Option 4 ID : **264330457670**
Status : **Answered**
Chosen Option : **1**

Q.30 Which of the following is NOT a correct match?

Ans
✘ 1. Voltage - Volts
✘ 2. Resistance - Ohm
✘ 3. Conductance - Siemens
✔ 4. Capacitance - Dyne

Question ID : **264330111864**
Option 1 ID : **264330439543**
Option 2 ID : **264330439541**
Option 3 ID : **264330439542**
Option 4 ID : **264330439544**
Status : **Answered**
Chosen Option : **4**

Adda247 GET IT ON Google Play

Q.31 Who first observed ribosomes in the mid-1950s and described them as small particles in the cytoplasm that were preferentially attached to the endoplasmic reticulum membrane?

Ans
1. Ernst Abbe ✗
2. Albert Kolliker ✗
3. Carl Zeiss ✗
4. George E Palade ✓

Question ID : **264330145198**
Option 1 ID : **264330569047**
Option 2 ID : **264330569050**
Option 3 ID : **264330569048**
Option 4 ID : **264330569049**
Status : **Not Answered**
Chosen Option : **--**

Q.32 Who among the following was the successor of Muhammad-Bin Tughlaq to the throne?

Ans
1. Nais-ud-Din Mahmud Shah Tughlaq ✗
2. Firuz Shah Tughlaq ✓
3. Abu Bakr Shah Tughlaq ✗
4. Ghiyath-ud-din Tughlaq Shah II ✗

Question ID : **26433071394**
Option 1 ID : **264330280003**
Option 2 ID : **264330280001**
Option 3 ID : **264330280000**
Option 4 ID : **264330280002**
Status : **Not Answered**
Chosen Option : **--**

Q.33 According to the 2011 Census, any person aged _____ and above and has the ability to read and write is considered literate.

Ans
1. twelve ✗
2. six ✗
3. seven ✓
4. ten ✗

Question ID : **264330110656**
Option 1 ID : **264330434904**
Option 2 ID : **264330434903**
Option 3 ID : **264330434902**
Option 4 ID : **264330434901**
Status : **Answered**
Chosen Option : **1**

Adda247 GET IT ON Google Play

Q.34 Kuchipudi originated in which of the following states?

Ans
✗ 1. Kerala
✗ 2. Tamil Nadu
✗ 3. Gujarat
✓ 4. Andhra Pradesh

Question ID : **264330164791**
Option 1 ID : **264330646294**
Option 2 ID : **264330646293**
Option 3 ID : **264330646291**
Option 4 ID : **264330646292**
Status : **Answered**
Chosen Option : **1**

Q.35 Padma Bhushan awardee Kumudini Lakhia is renowned for which of the following dance forms?

Ans
✗ 1. Bharatanatyam
✓ 2. Kathak
✗ 3. Kuchipudi
✗ 4. Odissi

Question ID : **264330145166**
Option 1 ID : **264330568919**
Option 2 ID : **264330568920**
Option 3 ID : **264330568921**
Option 4 ID : **264330568922**
Status : **Not Answered**
Chosen Option : **--**

Q.36 The black soil of the Deccan Plateau lacks which of the following minerals?

Ans
✓ 1. Phosphorous
✗ 2. Potash
✗ 3. Iron
✗ 4. Lime

Question ID : **264330119790**
Option 1 ID : **264330469435**
Option 2 ID : **264330469436**
Option 3 ID : **264330469437**
Option 4 ID : **264330469438**
Status : **Not Answered**
Chosen Option : **--**

Q.37 Which Article of the Constitution of India prohibits forced labour?

Ans
✓ 1. Article 23
✗ 2. Article 21
✗ 3. Article 22
✗ 4. Article 20

Question ID : **264330130680**
Option 1 ID : **264330511834**
Option 2 ID : **264330511832**
Option 3 ID : **264330511833**
Option 4 ID : **264330511831**
Status : **Answered**
Chosen Option : **1**

Adda247 GET IT ON Google Play

Q.38 **Consider the following statements regarding the Indo Greeks.**
1. The most celebrated Indo-Greek ruler was Menander.
2. Menander has been identified with King Milinda mentioned in the famous Buddhist text Milindapanho.
3. Milindapanho contains philosophical questions that Milinda asked Amrapali.
4. Impressed by the answers, King Milinda accepted Buddhism as his religion.
Which among the above statements are correct.

Ans
✗ 1. Only 1, 2 and 3
✗ 2. Only 1, 3 and 4
✓ 3. Only 1, 2 and 4
✗ 4. Only 3, 2 and 4

Question ID : **264330123784**
Option 1 ID : **264330485074**
Option 2 ID : **264330485075**
Option 3 ID : **264330485072**
Option 4 ID : **264330485073**
Status : **Not Answered**
Chosen Option : **--**

Q.39 **Which of the following options are homogeneous mixtures?**

Ans
✗ 1. Solution, colloid, suspension, milk, toothpaste, salt water, brass
✓ 2. Solution, salt water, brass
✗ 3. Solution, colloid, milk, toothpaste, salt water, brass
✗ 4. Colloid, suspension, milk, toothpaste

Question ID : **264330169308**
Option 1 ID : **264330664011**
Option 2 ID : **264330664013**
Option 3 ID : **264330664012**
Option 4 ID : **264330664014**
Status : **Not Answered**
Chosen Option : **--**

Q.40 Match list I to list II.

List I	List II
a) Second Five-year plan	i) 1974-1979
b) Fifth Five-year plan	ii) 1956-1961
c) Eight Five-year plan	iii) 1992-1997

Ans
✗ 1. a-iii, b-i, c-ii
✗ 2. a-i, b-ii, c-iii
✗ 3. a-i, b-iii, c-ii
✓ 4. a-ii, b-i, c-iii

Question ID : **264330141495**
Option 1 ID : **264330554317**
Option 2 ID : **264330554315**
Option 3 ID : **264330554318**
Option 4 ID : **264330554316**
Status : **Answered**
Chosen Option : **4**

Adda247 GET IT ON Google Play

Q.41 Which Article of the Indian Constitution lays the condition that the President, once elected, shall NOT be a member of the either House of Parliament or state legislature?

Ans
1. Article 62
2. Article 59
3. Article 80
4. Article 79

Question ID : **264330114495**
Option 1 ID : **264330450066**
Option 2 ID : **264330450065**
Option 3 ID : **264330450068**
Option 4 ID : **264330450067**
Status : **Answered**
Chosen Option : **2**

Q.42 Which of the following books has been written by the Booker Prize winner Kiran Desai?

Ans
1. A Fine Balance
2. The Year of Runaways
3. The Inheritance of Loss
4. Shantaram

Question ID : **26433071482**
Option 1 ID : **264330280353**
Option 2 ID : **264330280352**
Option 3 ID : **264330280355**
Option 4 ID : **264330280354**
Status : **Not Answered**
Chosen Option : **--**

Q.43 Who among the following was NOT associated with 'Prarthana Sabha'?

Ans
1. Govind Ranade
2. Atmaram Pandurang
3. RG Bhandarkar
4. Motilal Nehru

Question ID : **264330165393**
Option 1 ID : **264330648651**
Option 2 ID : **264330648653**
Option 3 ID : **264330648654**
Option 4 ID : **264330648652**
Status : **Answered**
Chosen Option : **4**

Q.44 Identify the group of major Jute producing states of India.

Ans
1. Kerala, Tamil Nadu, Telangana, Madhya Pradesh
2. West Bengal, Bihar, Assam, Odisha
3. Punjab, Haryana, Uttarakhand, Himachal Pradesh
4. Rajasthan, Maharashtra, Karnataka, Gujarat

Question ID : **264330113263**
Option 1 ID : **264330445140**
Option 2 ID : **264330445137**
Option 3 ID : **264330445139**
Option 4 ID : **264330445138**
Status : **Answered**
Chosen Option : **2**

Adda247 GET IT ON Google Play

Q.45 Which trend is found about the distance between the galaxies?

Ans
1. Constant
2. Increasing
3. Unpredictable
4. Decreasing

Question ID : **264330113349**
Option 1 ID : **264330445483**
Option 2 ID : **264330445481**
Option 3 ID : **264330445484**
Option 4 ID : **264330445482**
Status : **Not Answered**
Chosen Option : **--**

Q.46 Under the Regulating Act of 1773, the King-in-Council created a Supreme Court in which of the following places?

Ans
1. Calcutta
2. Delhi
3. Madras
4. Bombay

Question ID : **26433099166**
Option 1 ID : **264330389279**
Option 2 ID : **264330389277**
Option 3 ID : **264330389280**
Option 4 ID : **264330389278**
Status : **Answered**
Chosen Option : **1**

Q.47 The Landholder's Society was founded to look after the interests of which class?

Ans
1. Landlords
2. Labour
3. Farmers
4. Traders

Question ID : **264330112182**
Option 1 ID : **264330440814**
Option 2 ID : **264330440813**
Option 3 ID : **264330440815**
Option 4 ID : **264330440816**
Status : **Not Answered**
Chosen Option : **--**

Q.48 Which of the following is a primary arylamine in which an amino functional group is substituted for one of the benzene hydrogens?

Ans
1. Quinoline
2. Aniline
3. Pyridine
4. Toluidine

Question ID : **264330110055**
Option 1 ID : **264330432498**
Option 2 ID : **264330432500**
Option 3 ID : **264330432497**
Option 4 ID : **264330432499**
Status : **Not Answered**
Chosen Option : **--**

Adda247 GET IT ON Google Play

Q.49 Which of the following states will host 2023 Men's Hockey World Cup?

Ans
1. Chhattisgarh
2. Jharkhand
3. Maharashtra
4. Odisha

Question ID : **264330109848**
Option 1 ID : **264330431672**
Option 2 ID : **264330431671**
Option 3 ID : **264330431670**
Option 4 ID : **264330431669**
Status : **Answered**
Chosen Option : **4**

Q.50 In football, a kick is awarded to the opposition player when a player has committed a foul. What is the kick called?

Ans
1. Bicycle kick
2. Free kick
3. Wide kick
4. Goal kick

Question ID : **26433092339**
Option 1 ID : **264330362656**
Option 2 ID : **264330362655**
Option 3 ID : **264330362653**
Option 4 ID : **264330362654**
Status : **Answered**
Chosen Option : **2**

Section : **Quantitative Aptitude**

Q.1 Two mixtures A and B have the following compositions:
Mixture A has copper and tin in a ratio of 1:2
Mixture B has copper and tin in a ratio of 1:3
If equal quantities of mixtures A and B are used for producing mixture C, then find the ratio of copper and tin in mixture C.

Ans
1. 2:5
2. 1:5
3. 7:17
4. 7:12

Question ID : **264330104187**
Option 1 ID : **264330409050**
Option 2 ID : **264330409049**
Option 3 ID : **264330409052**
Option 4 ID : **264330409051**
Status : **Answered**
Chosen Option : **4**

Adda247 GET IT ON Google Play

Q.2 **If the volume of a sphere is 38808 cm^3, then its surface area is:**

Ans
1. 5554 cm^2
2. 5574 cm^2
3. 5564 cm^2
4. 5544 cm^2 ✔

Question ID : **264330145135**
Option 1 ID : **264330568796**
Option 2 ID : **264330568798**
Option 3 ID : **264330568797**
Option 4 ID : **264330568795**
Status : **Answered**
Chosen Option : **4**

Q.3 **The area of a rhombus having one side measuring 17 cm and one diagonal measuring 16 cm is:**

Ans
1. 280 cm^2
2. 180 cm^2
3. 240 cm^2 ✔
4. 210 cm^2

Question ID : **264330106083**
Option 1 ID : **264330416634**
Option 2 ID : **264330416633**
Option 3 ID : **264330416635**
Option 4 ID : **264330416636**
Status : **Answered**
Chosen Option : **3**

Q.4 **By selling 42 m of cloth, Vijay gains the selling price of 7 m of cloth. Find the profit percentage.**

Ans
1. 15%
2. 30%
3. 20% ✔
4. 25%

Question ID : **264330131518**
Option 1 ID : **264330515175**
Option 2 ID : **264330515178**
Option 3 ID : **264330515176**
Option 4 ID : **264330515177**
Status : **Answered**
Chosen Option : **3**

Adda247 GET IT ON Google Play

Q.5 **Ramesh gives fifteen per cent additional discount along with a discount of 25% on the marked price of a sofa set. If the selling price of the sofa set is ₹12,750, then find the marked price of the sofa set.**

Ans
✔ 1. ₹20,000
✘ 2. ₹23,000
✘ 3. ₹22,000
✘ 4. ₹24,000

Question ID : **264330165522**
Option 1 ID : **264330649167**
Option 2 ID : **264330649169**
Option 3 ID : **264330649168**
Option 4 ID : **264330649170**
Status : **Answered**
Chosen Option : **1**

Q.6 **Two pipes can fill a cistern in 12 hours and 16 hours, respectively. The pipes are opened simultaneously and it is found that due to leakage at the bottom, it takes 90 minutes more to fill the cistern. How much time will the leakage take to empty the completely filled tank?**

Ans
✘ 1. $36\frac{29}{49}$h
✔ 2. $38\frac{10}{49}$h
✘ 3. $39\frac{13}{49}$h
✘ 4. $37\frac{15}{49}$h

Question ID : **264330122993**
Option 1 ID : **264330482038**
Option 2 ID : **264330482036**
Option 3 ID : **264330482037**
Option 4 ID : **264330482035**
Status : **Not Attempted and Marked For Review**
Chosen Option : **--**

Q.7 **A sum of money amounts to ₹1,200 in 2 years and becomes ₹1,260 in 3 years at compound interest, when interest is compounded annually. What is the rate of compound interest per annum?**

Ans
✔ 1. 5%
✘ 2. 3%
✘ 3. 4%
✘ 4. 6%

Question ID : **264330145059**
Option 1 ID : **264330568493**
Option 2 ID : **264330568491**
Option 3 ID : **264330568492**
Option 4 ID : **264330568494**
Status : **Answered**
Chosen Option : **1**

Adda247 GET IT ON Google Play

Q.8 **Find the least value of $16\text{cosec}^2\theta + 25\sin^2\theta$.**

Ans
✔ 1. 40
✘ 2. 42
✘ 3. 35
✘ 4. 38

Question ID : **264330145125**
Option 1 ID : **264330568757**
Option 2 ID : **264330568758**
Option 3 ID : **264330568755**
Option 4 ID : **264330568756**
Status : **Not Answered**
Chosen Option : **--**

Q.9 In a megastore, the following data reveals the units purchased during the years.
What is the percentage growth in total units purchased (of all the three products) from 2015 to 2020?

Year	Tea	Coffee	Cold drink
2015	650	450	1008
2016	730	402	1092
2017	710	354	770
2018	570	438	812
2019	820	390	1043
2020	830	501	1330

Ans
✘ 1. 21.68 percent
✘ 2. 22.75 percent
✔ 3. 26.23 percent
✘ 4. 25.76 percent

Question ID : **26433081647**
Option 1 ID : **264330320423**
Option 2 ID : **264330320424**
Option 3 ID : **264330320421**
Option 4 ID : **264330320422**
Status : **Answered**
Chosen Option : **3**

Adda247 GET IT ON Google Play

Q.10 If $\cos A = \frac{1}{11}$, then find the value of $\cot A$.

Ans

✗ 1. $\frac{2\sqrt{30}}{11}$

✗ 2. $2\sqrt{30}$

✓ 3. $\frac{1}{2\sqrt{30}}$

✗ 4. $\frac{11}{2\sqrt{30}}$

Question ID : **264330158291**
Option 1 ID : **264330620526**
Option 2 ID : **264330620525**
Option 3 ID : **264330620524**
Option 4 ID : **264330620523**
Status : **Answered**
Chosen Option : **3**

Q.11

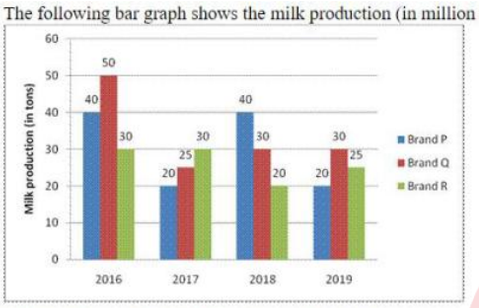

The following bar graph shows the milk production (in million tons) details for 4 years for three brands (P, Q, R):

What was the average production of milk (in million tons) per year over the period of 4 years?

Ans

✓ 1. 90

✗ 2. 50

✗ 3. 30

✗ 4. 70

Question ID : **264330158396**
Option 1 ID : **264330620946**
Option 2 ID : **264330620944**
Option 3 ID : **264330620943**
Option 4 ID : **264330620945**
Status : **Answered**
Chosen Option : **1**

Adda247 GET IT ON Google Play

Q.12 If cosec A + cot A = 3, $0 \le A \le 90^0$, then find the value of cosA.

Ans

✗ 1. $\frac{3}{4}$

✗ 2. $\frac{2}{5}$

✗ 3. $\frac{3}{5}$

✓ 4. $\frac{4}{5}$

Question ID : **264330157759**
Option 1 ID : **264330618397**
Option 2 ID : **264330618398**
Option 3 ID : **264330618395**
Option 4 ID : **264330618396**
Status : **Answered**
Chosen Option : **4**

Q.13 36 equally efficient workers can paint 25 identical walls in 48 days. In how many days can 45 such workers paint 60 such walls?

Ans

✗ 1. 92.36

✓ 2. 92.16

✗ 3. 91.96

✗ 4. 91.16

Question ID : **264330103289**
Option 1 ID : **264330405463**
Option 2 ID : **264330405464**
Option 3 ID : **264330405461**
Option 4 ID : **264330405462**
Status : **Answered**
Chosen Option : **2**

Q.14 Which of the following numbers leaves the remainder equal to the highest common factor of 6, 8 and 9, when divided by 6, 8 and 9?

Ans

✗ 1. 291

✗ 2. 575

✗ 3. 506

✓ 4. 433

Question ID : **26433066165**
Option 1 ID : **264330259195**
Option 2 ID : **264330259194**
Option 3 ID : **264330259193**
Option 4 ID : **264330259192**
Status : **Answered**
Chosen Option : **4**

Adda247 GET IT ON Google Play

Q.15 Simplify the given expression.

$$(1+x)^3+(1-x)^3+(-2)^3$$

Ans

✗ 1. $6(1-x^2)$

✗ 2. $-3(1-x^2)$

✓ 3. $-6(1-x^2)$

✗ 4. $3(1-x^2)$

Question ID : **264330157763**
Option 1 ID : **264330618411**
Option 2 ID : **264330618414**
Option 3 ID : **264330618412**
Option 4 ID : **264330618413**
Status : **Answered**
Chosen Option : **3**

Q.16 If $1\frac{1}{3}\div\frac{2}{5}\times\frac{x}{5}=1\frac{1}{4}\times\frac{2}{3}\div\frac{1}{6}$, then the value of x is:

Ans

✗ 1. 5.5

✓ 2. 7.5

✗ 3. 7.0

✗ 4. 15

Question ID : **26433063986**
Option 1 ID : **264330250538**
Option 2 ID : **264330250536**
Option 3 ID : **264330250539**
Option 4 ID : **264330250537**
Status : **Answered**
Chosen Option : **2**

Q.17 The average weight of 49 students is 53 kg. When a new student is admitted to the class, the average decreases by 500 g. Find the weight of the new student.

Ans

✗ 1. 48 kg

✗ 2. 18 kg

✓ 3. 28 kg

✗ 4. 38 kg

Question ID : **264330104284**
Option 1 ID : **264330409440**
Option 2 ID : **264330409437**
Option 3 ID : **264330409438**
Option 4 ID : **264330409439**
Status : **Answered**
Chosen Option : **3**

Adda247 GET IT ON Google Play

Q.18 **In an election between two candidates, the difference between the candidates who won and lost was 2,500 votes. The candidate who won got 75% of the votes, and there were no invalid votes. The total number of votes polled of the losing candidate was:**

Ans
✗ 1. 1875
✗ 2. 5000
✓ 3. 1250
✗ 4. 3750

Question ID : **264330145061**
Option 1 ID : **264330568500**
Option 2 ID : **264330568502**
Option 3 ID : **264330568499**
Option 4 ID : **264330568501**
Status : **Answered**
Chosen Option : **3**

Q.19 **In an election between two candidates,30% of the electorate did not cast their votes. 20% of the votes polled were found invalid. The winning candidate got 64% of the valid votes and won by a majority of 3136 votes. Find the number of voters enrolled in the voter list.**

Ans
✓ 1. 20000
✗ 2. 25000
✗ 3. 24000
✗ 4. 30000

Question ID : **264330103392**
Option 1 ID : **264330405873**
Option 2 ID : **264330405874**
Option 3 ID : **264330405875**
Option 4 ID : **264330405876**
Status : **Answered**
Chosen Option : **1**

Q.20 **Find the mean proportion of x^3y and xy^3.**

Ans
✓ 1. x^2y^2
✗ 2. x^3y^3
✗ 3. xy
✗ 4. x^4y^4

Question ID : **264330145074**
Option 1 ID : **264330568552**
Option 2 ID : **264330568553**
Option 3 ID : **264330568551**
Option 4 ID : **264330568554**
Status : **Answered**
Chosen Option : **1**

Adda247 GET IT ON Google Play

Q.21 The least common multiple of 12, 18 and 27 is :

Ans
✗ 1. 54
✗ 2. 216
✗ 3. 27
✓ 4. 108

Question ID : **26433066158**
Option 1 ID : **264330259164**
Option 2 ID : **264330259167**
Option 3 ID : **264330259165**
Option 4 ID : **264330259166**
Status : **Answered**
Chosen Option : **4**

Q.22 Jimmy has to cover a distance of 88 km in 16 hours. If she covers half of the journey in $\frac{3}{4}$ time, then what should be her speed to cover the remaining distance in the time left?

Ans
✗ 1. 12 km/h
✗ 2. 10 km/h
✓ 3. 11 km/h
✗ 4. 13 km/h

Question ID : **26433082849**
Option 1 ID : **264330325231**
Option 2 ID : **264330325230**
Option 3 ID : **264330325229**
Option 4 ID : **264330325232**
Status : **Answered**
Chosen Option : **3**

Q.23 What is the smallest perfect square number which is completely divisible by 4, 6, 9, 12 and 15?

Ans
✗ 1. 784
✓ 2. 900
✗ 3. 961
✗ 4. 841

Question ID : **26433073067**
Option 1 ID : **264330286463**
Option 2 ID : **264330286461**
Option 3 ID : **264330286462**
Option 4 ID : **264330286460**
Status : **Answered**
Chosen Option : **2**

Adda247 GET IT ON Google Play

Q.24 **A vehicle is going at one-fourth of its usual speed and it takes an extra 45 minutes to reach its destination. Its usual time to cover the same distance is:**

Ans
✔ 1. 15 minutes
✘ 2. 10 minutes
✘ 3. 30 minutes
✘ 4. 20 minutes

Question ID : **264330103740**
Option 1 ID : **264330407266**
Option 2 ID : **264330407265**
Option 3 ID : **264330407268**
Option 4 ID : **264330407267**
Status : **Answered**
Chosen Option : **1**

Q.25 **Kanchan lent ₹10,000 for 2 years and ₹5,000 for 4 years at the same rate of simple interest. If the total interest received by Kanchan is ₹2,000, then what was the rate of interest?**

Ans
✔ 1. 5%
✘ 2. 2%
✘ 3. 3%
✘ 4. 4%

Question ID : **264330165672**
Option 1 ID : **264330649770**
Option 2 ID : **264330649767**
Option 3 ID : **264330649768**
Option 4 ID : **264330649769**
Status : **Answered**
Chosen Option : **1**

Q.26 **The average weight of A, B and C is 77 kg. If the average weight of A and B is 68 kg and that of B and C is 83 kg, then the weight (in kg) of B is:**

Ans
✘ 1. 74
✔ 2. 71
✘ 3. 73
✘ 4. 67

Question ID : **264330170130**
Option 1 ID : **264330667198**
Option 2 ID : **264330667197**
Option 3 ID : **264330667196**
Option 4 ID : **264330667195**
Status : **Answered**
Chosen Option : **2**

Adda247 GET IT ON Google Play

Q.27 **The diameter of a hemisphere is equal to the diagonal of a rectangle of length 4 cm and breadth 3 cm. Find the total surface area (in cm^2) of the hemisphere.**

Ans

✗ 1. 25π

✓ 2. $\frac{75\pi}{4}$

✗ 3. $\frac{50\pi}{4}$

✗ 4. $\frac{25\pi}{4}$

Question ID : **264330145108**
Option 1 ID : **264330568690**
Option 2 ID : **264330568688**
Option 3 ID : **264330568689**
Option 4 ID : **264330568687**
Status : **Answered**
Chosen Option : **2**

Q.28 **A cylindrical metallic rod of diameter 2 cm and length 45 cm is melted and converted into wire of uniform thickness and length 5 m. The diameter of the wire is:**

Ans

✗ 1. 3 mm

✗ 2. 2 mm

✓ 3. 6 mm

✗ 4. 5 mm

Question ID : **264330123006**
Option 1 ID : **264330482087**
Option 2 ID : **264330482090**
Option 3 ID : **264330482089**
Option 4 ID : **264330482088**
Status : **Answered**
Chosen Option : **1**

Q.29 **If the base radius and the height of a right circular cone are increased by 10%, then the percentage increase in the volume is:**

Ans

✗ 1. 30.2%

✗ 2. 22.1%

✓ 3. 33.1%

✗ 4. 20.2%

Question ID : **264330103640**
Option 1 ID : **264330406867**
Option 2 ID : **264330406866**
Option 3 ID : **264330406868**
Option 4 ID : **264330406865**
Status : **Answered**
Chosen Option : **3**

Q.30

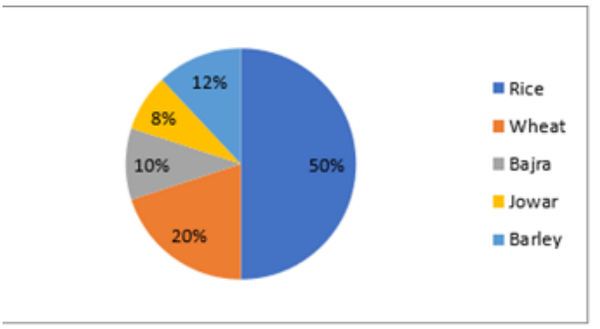

The given pie chart shows the distribution of land under various food crops. The expenditure invested on these food crops is ₹25,000 per annum. Study the pie chart carefully and answer the question that follows.

The expenditure invested in Rice and Barley is what percentage (correct to 2 decimal places) of the expenditure invested in Wheat and Bajra?

Ans
1. 206.55%
2. 206.66%
3. 260.66%
4. 260.55%

Question ID : **264330165410**
Option 1 ID : **264330648720**
Option 2 ID : **264330648722**
Option 3 ID : **264330648721**
Option 4 ID : **264330648719**
Status : **Answered**
Chosen Option : **2**

Q.31 If perimeter of the circle is 13.2 cm, then the radius of the circle is ____.

(Take $\pi = \frac{22}{7}$)

Ans
1. 6.6 cm
2. 4.2 cm
3. 2.1 cm
4. 3.3 cm

Question ID : **264330165443**
Option 1 ID : **264330648853**
Option 2 ID : **264330648851**
Option 3 ID : **264330648852**
Option 4 ID : **264330648854**
Status : **Answered**
Chosen Option : **3**

Q.32 A goods train 350 m long passes through a tunnel of 1250m in 80 seconds. What is the speed of the train?

Ans
1. 72 km/h
2. 64 km/h
3. 78 km/h
4. 56 km/h

Question ID : **264330145068**
Option 1 ID : **264330568528**
Option 2 ID : **264330568529**
Option 3 ID : **264330568530**
Option 4 ID : **264330568527**
Status : **Answered**
Chosen Option : **1**

Adda247 GET IT ON Google Play

Q.33 **Study the given table and answer the question that follows.**
The table shows the number of employees in five different organisations A, B, C, D and E in different departments.

Dept ↓ Org→	A	B	C	D	E
HR	1050	1015	976	888	1004
Finance	1017	960	786	1025	963
Marketing	1382	1384	1275	1300	1290
Production	1542	1545	4550	1570	1580
Accounts	786	745	801	800	735
Legal	48	54	36	30	53
Total	5825	5703	5424	5613	5625

Which department has a minimum number of employees in each organisation?

Ans
✗ 1. Marketing
✗ 2. Production
✗ 3. Accounts
✓ 4. Legal

Question ID : **264330157722**
Option 1 ID : **264330618247**
Option 2 ID : **264330618248**
Option 3 ID : **264330618249**
Option 4 ID : **264330618250**
Status : **Answered**
Chosen Option : **4**

Q.34 The value of $\frac{a^2-(b-c)^2}{(a+c)^2-b^2}+\frac{b^2-(a-c)^2}{(a+b)^2-c^2}+\frac{c^2-(a-b)^2}{(b+c)^2-a^2}$ is:

Ans
✓ 1. 1
✗ 2. 2
✗ 3. −1
✗ 4. 3

Question ID : **264330157772**
Option 1 ID : **264330618448**
Option 2 ID : **264330618449**
Option 3 ID : **264330618447**
Option 4 ID : **264330618450**
Status : **Not Answered**
Chosen Option : **--**

Q.35 **In a triangle LMN, OP is a line segment drawn parallel to the side MN. OP intersects the sides LM and LN at O and P, respectively. If LM = 15 cm, OM = 4 cm, and PN = 5 cm, then what is the length (in cm) of the side LN?**

Ans
✗ 1. 16.25
✓ 2. 18.75
✗ 3. 20.25
✗ 4. 22.75

Question ID : **264330165690**
Option 1 ID : **264330649839**
Option 2 ID : **264330649840**
Option 3 ID : **264330649841**
Option 4 ID : **264330649842**
Status : **Answered**
Chosen Option : **2**

Q.36

The value of $\sqrt{\frac{1+\sin A}{1-\sin A}}$ is:

Ans
1. sec A - tanA
2. cosec A + cotA
3. sec A + tanA
4. cosec A - cotA

Question ID : **264330157754**
Option 1 ID : **264330618376**
Option 2 ID : **264330618377**
Option 3 ID : **264330618375**
Option 4 ID : **264330618378**
Status : **Answered**
Chosen Option : **3**

Q.37 **Determine the LCM of two numbers if their HCF is 12 and their ratio is 13 : 15.**

Ans
1. 1780
2. 2450
3. 1890
4. 2340

Question ID : **26433071295**
Option 1 ID : **264330279604**
Option 2 ID : **264330279607**
Option 3 ID : **264330279606**
Option 4 ID : **264330279605**
Status : **Answered**
Chosen Option : **4**

Adda247 GET IT ON Google Play

Q.38

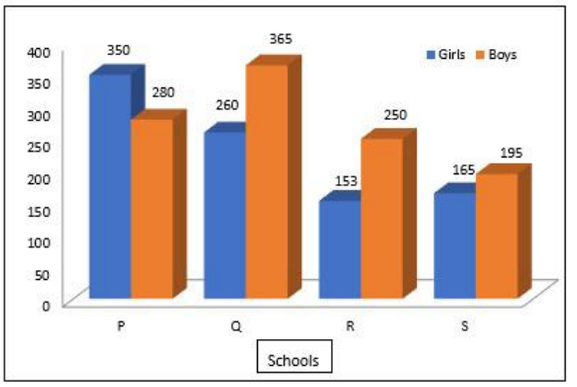

Study the given graph and answer the question that follows.
The graph shows data regarding number of boys and girls studying in class 5 in four different schools.

What is the difference between total number of boys studying in school P and Q together and the total number of girls in the same schools together?

Ans
✗ 1. 38
✗ 2. 45
✗ 3. 40
✓ 4. 35

Question ID : **264330158275**
Option 1 ID : **264330620460**
Option 2 ID : **264330620462**
Option 3 ID : **264330620461**
Option 4 ID : **264330620459**
Status : **Answered**
Chosen Option : **4**

Q.39

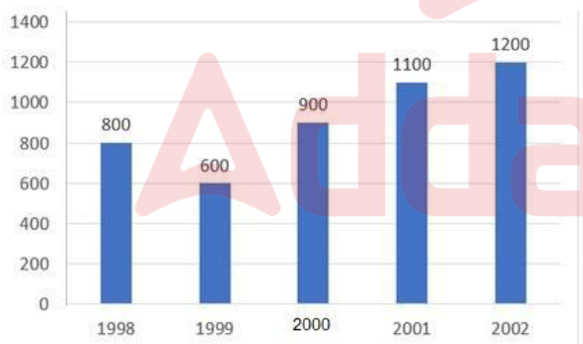

Study the given bar-graph and answer the question that follows.
The bar-graph displays the number of bicycles produced at a factory from 1998 to 2002.

What was the average number of bicycles produced at the factory per year from 1998-2002?

Ans
✗ 1. 940
✗ 2. 960
✓ 3. 920
✗ 4. 880

Question ID : **264330157734**
Option 1 ID : **264330618296**
Option 2 ID : **264330618295**
Option 3 ID : **264330618297**
Option 4 ID : **264330618298**
Status : **Answered**
Chosen Option : **3**

Adda247 GET IT ON Google Play

Q.40 **Find the least number which when divided by 4, 9, 12 and 15, leaves the remainder 3 in each case.**

Ans
✗ 1. 360
✓ 2. 183
✗ 3. 193
✗ 4. 180

Question ID : **26433063994**
Option 1 ID : **264330250569**
Option 2 ID : **264330250570**
Option 3 ID : **264330250568**
Option 4 ID : **264330250571**
Status : **Answered**
Chosen Option : **2**

Q.41 The table below shows the number of trees planted by the government in 4 different years.

Year	Neem	Oak	Birch
2019	2000	3000	4000
2020	3000	4000	5000
2021	5000	6000	7000
2022	7000	8000	9000

Find the ratio between the number of neem trees planted in the year 2021 and the number of birch trees planted in the year 2022.

Ans
✓ 1. 5:9
✗ 2. 3:7
✗ 3. 5:8
✗ 4. 3:8

Question ID : **264330158385**
Option 1 ID : **264330620902**
Option 2 ID : **264330620901**
Option 3 ID : **264330620899**
Option 4 ID : **264330620900**
Status : **Answered**
Chosen Option : **1**

Q.42 **On an item, there is an 18% discount on the marked price of ₹26,000. After giving an additional season's discount, the item is sold at ₹16,000. How much was the season's discount correct upto two places of decimal?**

Ans
✗ 1. 22.45%
✓ 2. 24.95%
✗ 3. 24.65%
✗ 4. 35.25%

Question ID : **264330104407**
Option 1 ID : **264330409929**
Option 2 ID : **264330409931**
Option 3 ID : **264330409930**
Option 4 ID : **264330409932**
Status : **Answered**
Chosen Option : **2**

Q.43 In a ΔPQR,∠P=90°,∠R=47° and PS⊥QR. Find the value of ∠QPS.

Ans
1. 43°
2. 47°
3. 45°
4. 40°

Question ID : **264330158285**
Option 1 ID : **264330620500**
Option 2 ID : **264330620502**
Option 3 ID : **264330620501**
Option 4 ID : **264330620499**
Status : **Answered**
Chosen Option : **1**

Q.44 Sanjay and Rohan can complete a work in 8 days and 12 days, respectively. Starting with Sanjay, they work on alternate days. In how many days will the work be completed?

Ans
1. $8\frac{1}{2}$
2. $9\frac{1}{2}$
3. $9\frac{2}{3}$
4. $9\frac{1}{3}$

Question ID : **26433087393**
Option 1 ID : **264330343212**
Option 2 ID : **264330343209**
Option 3 ID : **264330343211**
Option 4 ID : **264330343210**
Status : **Answered**
Chosen Option : **2**

Adda247 GET IT ON Google Play

Q.45 Study the given table and answer the question that follows.

The table shows the percentage population of four states below poverty line and proportion of male to female.

State	Percentage of population below poverty line	Proportion of male to female	
		Below poverty line	Above poverty line
		Male : Female	Male : Female
P	28	3 : 2	7 : 3
Q	15	4 : 7	6 : 5
R	24	5 : 3	3 : 3
S	13	2 : 5	1 : 3

If the total population of state R is 26,000, then what is the number of females above poverty line in state R?

Ans
✗ 1. 9,780
✓ 2. 9,880
✗ 3. 9,560
✗ 4. 9,950

Question ID : **264330158261**
Option 1 ID : **264330620404**
Option 2 ID : **264330620405**
Option 3 ID : **264330620403**
Option 4 ID : **264330620406**
Status : **Answered**
Chosen Option : **2**

Q.46 AB is a chord of a circle having radius 1.7 cm. If the distance of this chord AB from the centre of the circle is 0.8 cm, then what is the length (in cm) of the chord AB?

Ans
✗ 1. 4
✗ 2. 1
✓ 3. 3
✗ 4. 2

Question ID : **264330165692**
Option 1 ID : **264330649850**
Option 2 ID : **264330649847**
Option 3 ID : **264330649849**
Option 4 ID : **264330649848**
Status : **Answered**
Chosen Option : **3**

Adda247 GET IT ON Google Play

Q.47 The monthly budget of an average household is given in the following table.

Category	Food	Clothing	Rent	Savings
Amount	8000	2000	6000	4000

The percentage of the monthly budget spent on clothing is:

Ans
✔ 1. 10%
✘ 2. 12%
✘ 3. 8%
✘ 4. 4%

Question ID : **264330167239**
Option 1 ID : **264330655952**
Option 2 ID : **264330655954**
Option 3 ID : **264330655953**
Option 4 ID : **264330655951**
Status : **Answered**
Chosen Option : **1**

Q.48 If the HCF of 45 and 55 is expressible in the form of 55 × 5 + 45m, then what is the value of m?

Ans
✔ 1. –6
✘ 2. 5
✘ 3. 6
✘ 4. –5

Question ID : **26433074253**
Option 1 ID : **264330291134**
Option 2 ID : **264330291133**
Option 3 ID : **264330291135**
Option 4 ID : **264330291132**
Status : **Not Answered**
Chosen Option : **--**

Q.49 The monthly salary of a person is ₹50,000. He spends 40% of his salary on household expenses, 25% on rent, and 15% on transportation, and saves the remaining amount. What is his yearly savings?

Ans
✘ 1. ₹1,00,000
✘ 2. ₹1,10,000
✔ 3. ₹1,20,000
✘ 4. ₹90,000

Question ID : **264330157713**
Option 1 ID : **264330618212**
Option 2 ID : **264330618213**
Option 3 ID : **264330618214**
Option 4 ID : **264330618211**
Status : **Answered**
Chosen Option : **3**

Adda247 GET IT ON Google Play

Q.50 **The cost price of pulses is 12% less than the selling price. Using a faulty weighing machine, shopkeeper is able to earn 25% profit. How much per cent of the faulty machine shows more weight as compared to the actual weight (Rounded off to the nearest integer)?**

Ans
✗ 1. 13%
✗ 2. 15%
✓ 3. 10%
✗ 4. 14%

Question ID : **264330102068**
Option 1 ID : **264330400779**
Option 2 ID : **264330400780**
Option 3 ID : **264330400777**
Option 4 ID : **264330400778**
Status : **Answered**
Chosen Option : **3**

Section : **English Comprehension**

Q.1 **Select the option that can be used as a one-word substitute for the given group of words.**
A collection of historical documents or records providing information about a place, institution, or group of people

Ans
✗ 1. Museum
✗ 2. Apostate
✗ 3. Asylum
✓ 4. Archive

Question ID : **264330164298**
Option 1 ID : **264330644410**
Option 2 ID : **264330644409**
Option 3 ID : **264330644408**
Option 4 ID : **264330644407**
Status : **Answered**
Chosen Option : **1**

Q.2 **Select the most appropriate idiom for the given situation focusing on the underlined segment.**

The modern era statistics data <u>provides useful advantage</u> to the players at competent level.

Ans
✗ 1. Cost an arm and a leg
✓ 2. Grist to the mill
✗ 3. Put something on ice
✗ 4. Play it by ear

Question ID : **264330163409**
Option 1 ID : **264330640917**
Option 2 ID : **264330640915**
Option 3 ID : **264330640916**
Option 4 ID : **264330640918**
Status : **Answered**
Chosen Option : **2**

Adda247 GET IT ON Google Play

Q.3 **The following sentence has been divided into parts. One of them may contain an error. Select the part that contains the error from the given options. If you don't find any error, mark 'No error' as your answer.**
We should / not make an noise / in the class.

Ans
✗ 1. in the class
✗ 2. We should
✗ 3. No error
✓ 4. not make an noise

Question ID : **264330117174**
Option 1 ID : **264330460763**
Option 2 ID : **264330460761**
Option 3 ID : **264330460764**
Option 4 ID : **264330460762**
Status : **Answered**
Chosen Option : **4**

Q.4 **Identify the ANTONYM of the following word in the given sentence.**
Languid
The animated infantry was marching forward for another rehearsal.

Ans
✗ 1. infantry
✗ 2. rehearsal
✗ 3. forward
✓ 4. animated

Question ID : **264330167910**
Option 1 ID : **264330658561**
Option 2 ID : **264330658562**
Option 3 ID : **264330658560**
Option 4 ID : **264330658559**
Status : **Answered**
Chosen Option : **4**

Q.5 **Select the most appropriate meaning of the given idiom.**
Steer clear of

Ans
✗ 1. Loose temper and react furiously to someone
✓ 2. Avoid someone or something because it is dangerous for you
✗ 3. Show someone how to do a job or activity
✗ 4. Be kind and empathetic to someone

Question ID : **264330135998**
Option 1 ID : **264330532833**
Option 2 ID : **264330532832**
Option 3 ID : **264330532831**
Option 4 ID : **264330532834**
Status : **Answered**
Chosen Option : **2**

Adda247 GET IT ON Google Play

Q.6 **Select the most appropriate ANTONYM for the highlighted word.**
The malice he developed for all caused a lot of damage.

Ans
✗ 1. avarice
✗ 2. grace
✗ 3. oppression
✓ 4. sympathy

Question ID : **264330120741**
Option 1 ID : **264330473179**
Option 2 ID : **264330473181**
Option 3 ID : **264330473182**
Option 4 ID : **264330473180**
Status : **Answered**
Chosen Option : **4**

Q.7 **The following sentence has been divided into parts. One of them may contain an error. Select the part that contains the error from the given options. If you don't find any error, mark 'No error' as your answer.**

I was wish / to meet her / on her birthday.

Ans
✓ 1. I was wish
✗ 2. No error
✗ 3. to meet her
✗ 4. on her birthday

Question ID : **26433073521**
Option 1 ID : **264330288232**
Option 2 ID : **264330288235**
Option 3 ID : **264330288233**
Option 4 ID : **264330288234**
Status : **Answered**
Chosen Option : **1**

Q.8 **The following sentence has been split into four segments. Identify the segment that contains a grammatical error.**

It is take / a couple of minutes / for the computer / to boot up.

Ans
✗ 1. for the computer
✗ 2. to boot up
✗ 3. a couple of minutes
✓ 4. It is take

Question ID : **264330145277**
Option 1 ID : **264330569365**
Option 2 ID : **264330569366**
Option 3 ID : **264330569364**
Option 4 ID : **264330569363**
Status : **Answered**
Chosen Option : **4**

Adda247 GET IT ON Google Play

Q.9 **You are preparing a speech for an upcoming function. Select a synonym for the highlighted word to make it better.**

Sexual assault is a severe and pervasive issue that can have a significant impact on a victim's life.

Ans
1. Retrospective
2. Longitudinal
3. Widespread
4. Equatorial

Question ID : **264330121905**
Option 1 ID : **264330477776**
Option 2 ID : **264330477777**
Option 3 ID : **264330477775**
Option 4 ID : **264330477778**
Status : **Answered**
Chosen Option : **3**

Q.10 **Select the INCORRECTLY spelt word.**

Ans
1. Adjourn
2. Addict
3. Abdact
4. Advise

Question ID : **26433089398**
Option 1 ID : **264330351095**
Option 2 ID : **264330351094**
Option 3 ID : **264330351093**
Option 4 ID : **264330351096**
Status : **Answered**
Chosen Option : **3**

Q.11 **Choose the option which means the same as the underlined segment.**
The boss wanted to <u>finish</u> the case before the arrival of the Inspection team.

Ans
1. be over and done with
2. be over one's head
3. be over and over
4. be over a barrel

Question ID : **264330120535**
Option 1 ID : **264330472389**
Option 2 ID : **264330472388**
Option 3 ID : **264330472387**
Option 4 ID : **264330472390**
Status : **Answered**
Chosen Option : **1**

Adda247 GET IT ON Google Play

Q.12 Select the most appropriate synonym of the given word.

Cruise

Ans
1. Bounce
2. Fall
3. Distance
4. Voyage ✔

Question ID : **264330163369**
Option 1 ID : **264330640764**
Option 2 ID : **264330640765**
Option 3 ID : **264330640763**
Option 4 ID : **264330640766**
Status : **Not Answered**
Chosen Option : **--**

Q.13 Select the most appropriate meaning of the highlighted idiom in the given sentence.

Nancy held a grudge against her teacher for a long time, but she finally decided to let bygones be bygones.

Ans
1. Change the past
2. Take revenge
3. Flatter someone
4. Ignore the past ✔

Question ID : **264330108899**
Option 1 ID : **264330427875**
Option 2 ID : **264330427873**
Option 3 ID : **264330427876**
Option 4 ID : **264330427874**
Status : **Answered**
Chosen Option : **4**

Q.14 Select the option that will improve the underlined part of the given sentence.
Farmers have harvested wheat <u>by using whatever labour</u> that was available to them.

Ans
1. by using amalgamated labour
2. by using limited labour ✔
3. by using dispersed labour
4. by using united labour

Question ID : **264330145291**
Option 1 ID : **264330569420**
Option 2 ID : **264330569421**
Option 3 ID : **264330569422**
Option 4 ID : **264330569419**
Status : **Answered**
Chosen Option : **2**

Adda247 GET IT ON Google Play

Q.15 **Select the most appropriate meaning of the underlined idiom in the following sentence.**

Rahim had to eat a humble pie in starting a row with his neighbour over a trifle.

Ans
✗ 1. To remain without food
✗ 2. To be punished for doing something wrong
✗ 3. To take simple food
✓ 4. To feel sorry and apologise for a mistake

Question ID : **264330157063**
Option 1 ID : **264330615625**
Option 2 ID : **264330615626**
Option 3 ID : **264330615624**
Option 4 ID : **264330615623**
Status : **Answered**
Chosen Option : **4**

Q.16 **Select the most appropriate option that can substitute the underlined segment in the given sentence.**
Malati has a difficult job, but she does it good.

Ans
✗ 1. better
✓ 2. well
✗ 3. best
✗ 4. nice

Question ID : **264330120553**
Option 1 ID : **264330472457**
Option 2 ID : **264330472456**
Option 3 ID : **264330472458**
Option 4 ID : **264330472455**
Status : **Answered**
Chosen Option : **2**

Q.17 **Select the most appropriate synonym of the given word.**
Fierce

Ans
✗ 1. Lame
✗ 2. Lavish
✗ 3. Strange
✓ 4. Furious

Question ID : **264330117153**
Option 1 ID : **264330460677**
Option 2 ID : **264330460680**
Option 3 ID : **264330460679**
Option 4 ID : **264330460678**
Status : **Answered**
Chosen Option : **4**

Adda247 GET IT ON Google Play

Q.18 Select the most appropriate synonym of the given word.
Faithful

Ans
✗ 1. Daring
✗ 2. Unfaithful
✗ 3. Cheerful
✓ 4. Loyal

Question ID : **264330164163**
Option 1 ID : **264330643903**
Option 2 ID : **264330643904**
Option 3 ID : **264330643906**
Option 4 ID : **264330643905**
Status : **Marked For Review**
Chosen Option : **4**

Q.19 Select the most appropriate meaning of the underlined idiom.
Yamini is a great singer. She will make it big one day.

Ans
✓ 1. Succeed and become famous
✗ 2. Become financially sound
✗ 3. Educated and rich
✗ 4. Migrate and settle

Question ID : **264330132897**
Option 1 ID : **264330520649**
Option 2 ID : **264330520648**
Option 3 ID : **264330520647**
Option 4 ID : **264330520650**
Status : **Answered**
Chosen Option : **1**

Q.20 Select the most appropriate ANTONYM of the given word.
Malice

Ans
✗ 1. Torsion
✗ 2. Haughtiness
✓ 3. Kindness
✗ 4. Tremor

Question ID : **26433097019**
Option 1 ID : **264330380812**
Option 2 ID : **264330380809**
Option 3 ID : **264330380810**
Option 4 ID : **264330380811**
Status : **Answered**
Chosen Option : **3**

Adda247 GET IT ON Google Play

Q.21 **Select the most appropriate option that can substitute the underlined segment in the given sentence. If there is no need to substitute it, select 'No substitution required'.**
He travelled the whole world, but found piece at home.

Ans
✗ 1. peach
✗ 2. No substitution required
✗ 3. prize
✓ 4. peace

Question ID : **26433070773**
Option 1 ID : **264330277550**
Option 2 ID : **264330277551**
Option 3 ID : **264330277548**
Option 4 ID : **264330277549**
Status : **Answered**
Chosen Option : **4**

Q.22 **Select the most appropriate meaning of the given word.**

Trousseau

Ans
✗ 1. Being true to oneself
✓ 2. The clothes, linen, and other belongings collected by a bride for her marriage
✗ 3. A large cabinet full of expensive clothes
✗ 4. Single leg side of a trouser

Question ID : **26433073743**
Option 1 ID : **264330289112**
Option 2 ID : **264330289114**
Option 3 ID : **264330289115**
Option 4 ID : **264330289113**
Status : **Answered**
Chosen Option : **2**

Q.23 **Select the option that can be used as a one-word substitute for the underlined group of words.**

Since God is an all-powerful creator, he has absolute control over those whom he has created.

Ans
✗ 1. Voracious
✓ 2. Omnipotent
✗ 3. Incorrigible
✗ 4. Omniscient

Question ID : **26433088835**
Option 1 ID : **264330348895**
Option 2 ID : **264330348893**
Option 3 ID : **264330348894**
Option 4 ID : **264330348896**
Status : **Answered**
Chosen Option : **2**

Adda247 GET IT ON Google Play

Q.24 **Select the most appropriate option to substitute the underlined segment in the given sentence.**

At some point in the past, there were rows of temporary shops that used to display various cooking utensils.

Ans
- ✗ 1. One upon a time
- ✗ 2. Before now
- ✗ 3. In the past few years
- ✓ 4. Long ago

Question ID : **26433070646**
Option 1 ID : **264330277046**
Option 2 ID : **264330277044**
Option 3 ID : **264330277045**
Option 4 ID : **264330277047**
Status : **Answered**
Chosen Option : **1**

Q.25 **Select the option that can be used as a one-word substitute for the given group of words.**

A structure in the garden where climbing plants can grow and people can walk under

Ans
- ✗ 1. Tomb
- ✗ 2. Outhouse
- ✓ 3. Pergola
- ✗ 4. Treehouse

Question ID : **26433088896**
Option 1 ID : **264330349132**
Option 2 ID : **264330349130**
Option 3 ID : **264330349129**
Option 4 ID : **264330349131**
Status : **Answered**
Chosen Option : **3**

Q.26 **Select the most appropriate option that can substitute the underlined segment in the given sentence.**

She was yearning for a trip to the mountains.

Ans
- ✗ 1. leaving for
- ✗ 2. deeply repenting
- ✓ 3. keenly desiring
- ✗ 4. saving money for

Question ID : **26433099881**
Option 1 ID : **264330392113**
Option 2 ID : **264330392115**
Option 3 ID : **264330392114**
Option 4 ID : **264330392116**
Status : **Answered**
Chosen Option : **4**

Adda247 GET IT ON Google Play

Q.27 Select the most appropriate idiom for the given situation.
You wanted to speak but you controlled yourself and became patient. What have you done?

Ans
✗ 1. Pin drop silence
✗ 2. Dragged your feet
✗ 3. Herculean task
✓ 4. Held your horses

Question ID : **264330100296**
Option 1 ID : **264330393749**
Option 2 ID : **264330393752**
Option 3 ID : **264330393751**
Option 4 ID : **264330393750**
Status : **Answered**
Chosen Option : **4**

Q.28 Select the most appropriate meaning of the given idiom.

Step up to the plate

Ans
✗ 1. Think about a crisis
✗ 2. Plan for better performance
✗ 3. Implement a plan
✓ 4. Take control of a situation

Question ID : **26433099939**
Option 1 ID : **264330392331**
Option 2 ID : **264330392330**
Option 3 ID : **264330392329**
Option 4 ID : **264330392332**
Status : **Not Answered**
Chosen Option : **--**

Q.29 Select the most appropriate meaning of the underlined idiom.
He ate the whole bunch of grapes <u>under the nose</u> of all of us.

Ans
✗ 1. After much persuasion
✓ 2. In full view of somebody
✗ 3. Sharing equally
✗ 4. Secretly

Question ID : **264330122978**
Option 1 ID : **264330481978**
Option 2 ID : **264330481977**
Option 3 ID : **264330481976**
Option 4 ID : **264330481975**
Status : **Answered**
Chosen Option : **2**

Adda247 GET IT ON Google Play

Q.30 Select the INCORRECTLY spelt word.

Ans
✔ 1. Prefered
✘ 2. Revered
✘ 3. Answered
✘ 4. Reference

Question ID : **264330163412**
Option 1 ID : **264330640928**
Option 2 ID : **264330640929**
Option 3 ID : **264330640930**
Option 4 ID : **264330640927**
Status : **Answered**
Chosen Option : **1**

Q.31 Select the option that can be used as a one-word substitute for the given group of words.

Extremely beautiful, elaborate or impressive

Ans
✘ 1. Proficient
✔ 2. Magnificent
✘ 3. Transient
✘ 4. Deficient

Question ID : **26433089338**
Option 1 ID : **264330350854**
Option 2 ID : **264330350855**
Option 3 ID : **264330350856**
Option 4 ID : **264330350853**
Status : **Answered**
Chosen Option : **2**

Q.32 Select the most appropriate meaning of the given idiom.
To burn the midnight oil

Ans
✘ 1. To waste time
✔ 2. To stay up late working or studying
✘ 3. To overthink
✘ 4. To be relaxed and calm

Question ID : **264330139773**
Option 1 ID : **264330547509**
Option 2 ID : **264330547508**
Option 3 ID : **264330547510**
Option 4 ID : **264330547507**
Status : **Answered**
Chosen Option : **2**

Adda247 GET IT ON Google Play

Q.33 **Select the most appropriate synonym of the underlined word.**
It was <u>inevitable</u> that the team management would sack him after his rude behaviour.

Ans
✗ 1. impassionate
✗ 2. amiable
✗ 3. measurable
✓ 4. unavoidable

Question ID : **264330120616**
Option 1 ID : **264330472706**
Option 2 ID : **264330472703**
Option 3 ID : **264330472704**
Option 4 ID : **264330472705**
Status : **Answered**
Chosen Option : **4**

Q.34 **Select the INCORRECTLY spelt word from the underlined words in the following sentence.**
As <u>affidevit</u> is a statement or declaration in writing an oath or <u>affirmation</u>, sworn before a person having <u>authority</u> to <u>administer</u> oath.

Ans
✓ 1. affidevit
✗ 2. administer
✗ 3. authority
✗ 4. affirmation

Question ID : **264330141155**
Option 1 ID : **264330552963**
Option 2 ID : **264330552966**
Option 3 ID : **264330552965**
Option 4 ID : **264330552964**
Status : **Answered**
Chosen Option : **1**

Q.35 **The following sentence has been split into four segments. Identify the segment that contains a grammatical error.**

We have being / arranged the stay / for the guests at / a hillside resort.

Ans
✗ 1. a hillside resort
✓ 2. We have being
✗ 3. arranged the stay
✗ 4. for the guests at

Question ID : **26433091957**
Option 1 ID : **264330361168**
Option 2 ID : **264330361165**
Option 3 ID : **264330361166**
Option 4 ID : **264330361167**
Status : **Answered**
Chosen Option : **2**

Adda247 GET IT ON Google Play

Q.36 Select the most appropriate synonym of the given word.

Extravagance

Ans
1. Simplicity
2. Love
3. Fortune
4. Self- indulgence

Question ID : **264330163371**
Option 1 ID : **264330640773**
Option 2 ID : **264330640774**
Option 3 ID : **264330640772**
Option 4 ID : **264330640771**
Status : **Answered**
Chosen Option : **4**

Q.37 Select the most appropriate synonym of the given word.

Antique

Ans
1. Ancient
2. New
3. Gothic
4. Modern

Question ID : **264330163355**
Option 1 ID : **264330640713**
Option 2 ID : **264330640714**
Option 3 ID : **264330640712**
Option 4 ID : **264330640711**
Status : **Not Answered**
Chosen Option : **--**

Q.38 Select the INCORRECTLY spelt word in the given sentence.

The Egyptian Pharohs were the Kings of ancient Egypt and were considered as the literal embodiment of God himself.

Ans
1. literal
2. ancient
3. pharohs
4. embodiment

Question ID : **26433089738**
Option 1 ID : **264330352446**
Option 2 ID : **264330352448**
Option 3 ID : **264330352447**
Option 4 ID : **264330352445**
Status : **Answered**
Chosen Option : **4**

Adda247 GET IT ON Google Play

Q.39 Select the INCORRECTLY spelt word.

Ans
✗ 1. Isle
✓ 2. Braed
✗ 3. Achieve
✗ 4. Amicable

Question ID : **264330163410**
Option 1 ID : **264330640921**
Option 2 ID : **264330640922**
Option 3 ID : **264330640920**
Option 4 ID : **264330640919**
Status : **Answered**
Chosen Option : **2**

Q.40 Select the most appropriate option that can substitute the underlined segment in the given sentence.

Naina is leaving and I am <u>think to apply</u> for her job.

Ans
✗ 1. thinking in applying
✓ 2. thinking about applying
✗ 3. thinking about apply
✗ 4. thinking on applying

Question ID : **264330108915**
Option 1 ID : **264330427938**
Option 2 ID : **264330427940**
Option 3 ID : **264330427937**
Option 4 ID : **264330427939**
Status : **Answered**
Chosen Option : **2**

Comprehension:

In the following passage, some words have been deleted. Read the passage carefully and select the most appropriate option to fill in each blank.

Discrimination refers to the inequitable or (1)_____ treatment of individuals or collectives on the basis of attributes such as ethnicity, sex, age and sexual orientation. Studies have indicated that the perception of discrimination can (2)_____ a series of stress-induced alterations in an individual's mental, physiological and behavioural responses. The experience of stress is known to elicit unfavourable emotional reactions, including but not limited to (3)_____, despair and resentment. Furthermore, anxiety has been linked to a rise in health-compromising behaviours such as smoking, drinking and (4)_____ drug use, while simultaneously causing a (5)_____ in health-promoting activities such as quality sleep and vigorous exercise.

SubQuestion No : 41

Q.41 Select the most appropriate option to fill in blank no. 1.

Ans
✗ 1. systematic
✓ 2. biased
✗ 3. pathetic
✗ 4. tragic

Question ID : **264330163437**
Option 1 ID : **264330641021**
Option 2 ID : **264330641020**
Option 3 ID : **264330641019**
Option 4 ID : **264330641022**
Status : **Answered**
Chosen Option : **3**

Adda247 GET IT ON Google Play

Comprehension:

In the following passage, some words have been deleted. Read the passage carefully and select the most appropriate option to fill in each blank.

Discrimination refers to the inequitable or (1)_____ treatment of individuals or collectives on the basis of attributes such as ethnicity, sex, age and sexual orientation. Studies have indicated that the perception of discrimination can (2)_____ a series of stress-induced alterations in an individual's mental, physiological and behavioural responses. The experience of stress is known to elicit unfavourable emotional reactions, including but not limited to (3)_____, despair and resentment. Furthermore, anxiety has been linked to a rise in health-compromising behaviours such as smoking, drinking and (4)_____ drug use, while simultaneously causing a (5)_____ in health-promoting activities such as quality sleep and vigorous exercise.

SubQuestion No : 42

Q.42 Select the most appropriate option to fill in blank no. 2.

Ans
✗ 1. support
✗ 2. inspire
✓ 3. trigger
✗ 4. motivate

Question ID : **264330163438**
Option 1 ID : **264330641026**
Option 2 ID : **264330641025**
Option 3 ID : **264330641023**
Option 4 ID : **264330641024**
Status : **Answered**
Chosen Option : **3**

Comprehension:

In the following passage, some words have been deleted. Read the passage carefully and select the most appropriate option to fill in each blank.

Discrimination refers to the inequitable or (1)_____ treatment of individuals or collectives on the basis of attributes such as ethnicity, sex, age and sexual orientation. Studies have indicated that the perception of discrimination can (2)_____ a series of stress-induced alterations in an individual's mental, physiological and behavioural responses. The experience of stress is known to elicit unfavourable emotional reactions, including but not limited to (3)_____, despair and resentment. Furthermore, anxiety has been linked to a rise in health-compromising behaviours such as smoking, drinking and (4)_____ drug use, while simultaneously causing a (5)_____ in health-promoting activities such as quality sleep and vigorous exercise.

SubQuestion No : 43

Q.43 Select the most appropriate option to fill in blank no. 3.

Ans
✗ 1. death
✓ 2. anxiety
✗ 3. deafness
✗ 4. impairment

Question ID : **264330163439**
Option 1 ID : **264330641029**
Option 2 ID : **264330641030**
Option 3 ID : **264330641027**
Option 4 ID : **264330641028**
Status : **Answered**
Chosen Option : **2**

Adda247 GET IT ON Google Play

Comprehension:

In the following passage, some words have been deleted. Read the passage carefully and select the most appropriate option to fill in each blank.

Discrimination refers to the inequitable or (1)_____ treatment of individuals or collectives on the basis of attributes such as ethnicity, sex, age and sexual orientation. Studies have indicated that the perception of discrimination can (2)_____ a series of stress-induced alterations in an individual's mental, physiological and behavioural responses. The experience of stress is known to elicit unfavourable emotional reactions, including but not limited to (3)_____, despair and resentment. Furthermore, anxiety has been linked to a rise in health-compromising behaviours such as smoking, drinking and (4)_____ drug use, while simultaneously causing a (5)_____ in health-promoting activities such as quality sleep and vigorous exercise.

SubQuestion No : 44

Q.44 Select the most appropriate option to fill in blank no. 4.

Ans
✗ 1. prescribed
✗ 2. mandatory
✓ 3. illicit
✗ 4. legitimate

Question ID : **264330163440**
Option 1 ID : **264330641033**
Option 2 ID : **264330641034**
Option 3 ID : **264330641032**
Option 4 ID : **264330641031**
Status : **Answered**
Chosen Option : **3**

Comprehension:

In the following passage, some words have been deleted. Read the passage carefully and select the most appropriate option to fill in each blank.

Discrimination refers to the inequitable or (1)_____ treatment of individuals or collectives on the basis of attributes such as ethnicity, sex, age and sexual orientation. Studies have indicated that the perception of discrimination can (2)_____ a series of stress-induced alterations in an individual's mental, physiological and behavioural responses. The experience of stress is known to elicit unfavourable emotional reactions, including but not limited to (3)_____, despair and resentment. Furthermore, anxiety has been linked to a rise in health-compromising behaviours such as smoking, drinking and (4)_____ drug use, while simultaneously causing a (5)_____ in health-promoting activities such as quality sleep and vigorous exercise.

SubQuestion No : 45

Q.45 Select the most appropriate option to fill in blank no. 5.

Ans
✗ 1. rise
✗ 2. unfruitful
✓ 3. decline
✗ 4. upheaval

Question ID : **264330163441**
Option 1 ID : **264330641035**
Option 2 ID : **264330641038**
Option 3 ID : **264330641036**
Option 4 ID : **264330641037**
Status : **Answered**
Chosen Option : **3**

Comprehension:

Read the given passage carefully and answer the questions that follow.
The world of social media is a strange and wondrous place. It's a world where you can connect with people from all over the globe, share your thoughts and opinions, and maybe even go viral if you're lucky. But let's be real, it's also a world filled with endless cat videos, oversharing, and drama.
One of the most interesting things about social media is the way it's changed the way we communicate. We've gone from long, thoughtful emails to quick, abbreviated messages with emojis and acronyms. And don't even get me started on the whole hashtag phenomenon. It's like we're all speaking a different language now.
But there are also some downsides to this constant connection. It's easy to get sucked into the world of social media and forget about the real world around us. We're so busy scrolling through our feeds that we forget to enjoy the little moments in life. And let's not forget about the pressure to present the perfect life online. It's like we're all in a competition to see who can be the most popular, the most successful, the most enviable.
Despite all of this, I have to admit, I'm still a fan of social media. It's a great way to stay connected with friends and family, and I've even made some new friends through various online communities. Plus, let's face it, sometimes you just need a good laugh at a ridiculous meme.

SubQuestion No : 46

Q.46 What is the ANTONYM of the word 'perfect', as used in the passage?

Ans

✗ 1. Troublesome

✗ 2. Limited

✓ 3. Unsatisfactory

✗ 4. Laughable

Question ID : **264330165131**
Option 1 ID : **264330647636**
Option 2 ID : **264330647635**
Option 3 ID : **264330647637**
Option 4 ID : **264330647638**
Status : **Answered**
Chosen Option : **3**

Adda247 GET IT ON Google Play

Comprehension:

Read the given passage carefully and answer the questions that follow.
The world of social media is a strange and wondrous place. It's a world where you can connect with people from all over the globe, share your thoughts and opinions, and maybe even go viral if you're lucky. But let's be real, it's also a world filled with endless cat videos, oversharing, and drama.
One of the most interesting things about social media is the way it's changed the way we communicate. We've gone from long, thoughtful emails to quick, abbreviated messages with emojis and acronyms. And don't even get me started on the whole hashtag phenomenon. It's like we're all speaking a different language now.
But there are also some downsides to this constant connection. It's easy to get sucked into the world of social media and forget about the real world around us. We're so busy scrolling through our feeds that we forget to enjoy the little moments in life. And let's not forget about the pressure to present the perfect life online. It's like we're all in a competition to see who can be the most popular, the most successful, the most enviable.
Despite all of this, I have to admit, I'm still a fan of social media. It's a great way to stay connected with friends and family, and I've even made some new friends through various online communities. Plus, let's face it, sometimes you just need a good laugh at a ridiculous meme.

SubQuestion No : 47

Q.47 Which of the following is NOT mentioned as a way social media has changed the way we communicate?

Ans
✗ 1. Quick, abbreviated messages with emojis and acronyms.
✓ 2. Video conferencing for more meaningful conversations.
✗ 3. Connecting with people from all over the world.
✗ 4. The use of hashtags.

Question ID : **264330165130**
Option 1 ID : **264330647631**
Option 2 ID : **264330647633**
Option 3 ID : **264330647634**
Option 4 ID : **264330647632**
Status : **Answered**
Chosen Option : **2**

Adda247

Adda247 GET IT ON Google Play

Comprehension:

Read the given passage carefully and answer the questions that follow.
The world of social media is a strange and wondrous place. It's a world where you can connect with people from all over the globe, share your thoughts and opinions, and maybe even go viral if you're lucky. But let's be real, it's also a world filled with endless cat videos, oversharing, and drama.
One of the most interesting things about social media is the way it's changed the way we communicate. We've gone from long, thoughtful emails to quick, abbreviated messages with emojis and acronyms. And don't even get me started on the whole hashtag phenomenon. It's like we're all speaking a different language now.
But there are also some downsides to this constant connection. It's easy to get sucked into the world of social media and forget about the real world around us. We're so busy scrolling through our feeds that we forget to enjoy the little moments in life. And let's not forget about the pressure to present the perfect life online. It's like we're all in a competition to see who can be the most popular, the most successful, the most enviable.
Despite all of this, I have to admit, I'm still a fan of social media. It's a great way to stay connected with friends and family, and I've even made some new friends through various online communities. Plus, let's face it, sometimes you just need a good laugh at a ridiculous meme.

SubQuestion No : 48

Q.48 Which of the following would be the most appropriate title for this passage?

Ans
✔ 1. The Joys and Sorrows of Social Media
✘ 2. The Benefits of Social Media
✘ 3. The Dark Side of Social Media
✘ 4. Mastering the Art of Social Media

Question ID : **264330165127**
Option 1 ID : **264330647622**
Option 2 ID : **264330647619**
Option 3 ID : **264330647620**
Option 4 ID : **264330647621**
Status : **Answered**
Chosen Option : **1**

Comprehension:

Read the given passage carefully and answer the questions that follow.
The world of social media is a strange and wondrous place. It's a world where you can connect with people from all over the globe, share your thoughts and opinions, and maybe even go viral if you're lucky. But let's be real, it's also a world filled with endless cat videos, oversharing, and drama.
One of the most interesting things about social media is the way it's changed the way we communicate. We've gone from long, thoughtful emails to quick, abbreviated messages with emojis and acronyms. And don't even get me started on the whole hashtag phenomenon. It's like we're all speaking a different language now.
But there are also some downsides to this constant connection. It's easy to get sucked into the world of social media and forget about the real world around us. We're so busy scrolling through our feeds that we forget to enjoy the little moments in life. And let's not forget about the pressure to present the perfect life online. It's like we're all in a competition to see who can be the most popular, the most successful, the most enviable.
Despite all of this, I have to admit, I'm still a fan of social media. It's a great way to stay connected with friends and family, and I've even made some new friends through various online communities. Plus, let's face it, sometimes you just need a good laugh at a ridiculous meme.

SubQuestion No : 49

Q.49 What is one of the downsides of social media mentioned in the passage?

Ans
✘ 1. It can help connect with people all over the globe.
✘ 2. It's a great way to stay connected with friends and family.
✘ 3. It encourages people to enjoy the little moments in life.
✔ 4. It can lead to pressure to present a perfect life online.

Question ID : **264330165128**
Option 1 ID : **264330647624**
Option 2 ID : **264330647623**
Option 3 ID : **264330647626**
Option 4 ID : **264330647625**
Status : **Answered**
Chosen Option : **4**

Adda247 GET IT ON Google Play

Comprehension:

Read the given passage carefully and answer the questions that follow.
The world of social media is a strange and wondrous place. It's a world where you can connect with people from all over the globe, share your thoughts and opinions, and maybe even go viral if you're lucky. But let's be real, it's also a world filled with endless cat videos, oversharing, and drama.
One of the most interesting things about social media is the way it's changed the way we communicate. We've gone from long, thoughtful emails to quick, abbreviated messages with emojis and acronyms. And don't even get me started on the whole hashtag phenomenon. It's like we're all speaking a different language now.
But there are also some downsides to this constant connection. It's easy to get sucked into the world of social media and forget about the real world around us. We're so busy scrolling through our feeds that we forget to enjoy the little moments in life. And let's not forget about the pressure to present the perfect life online. It's like we're all in a competition to see who can be the most popular, the most successful, the most enviable.
Despite all of this, I have to admit, I'm still a fan of social media. It's a great way to stay connected with friends and family, and I've even made some new friends through various online communities. Plus, let's face it, sometimes you just need a good laugh at a ridiculous meme.

SubQuestion No : 50

Q.50 What is the theme of the passage?

Ans

✗ 1. The dangers of spending too much time online.

✗ 2. The importance of social media for businesses.

✓ 3. The positive and negative effects of social media.

✗ 4. The history of social media.

Question ID : **264330165129**
Option 1 ID : **264330647629**
Option 2 ID : **264330647628**
Option 3 ID : **264330647627**
Option 4 ID : **264330647630**
Status : **Answered**
Chosen Option : **3**

Adda247