Sub Inspector in Delhi Police and Central Armed Police Forces Examination 2023 Paper I

Roll Number	
Candidate Name	
Venue Name	
Exam Date	04/10/2023
Exam Time	9:00 AM - 11:00 AM
Subject	SICPO Paper I 2023

Section : **General Intelligence and Reasoning**

Q.1 Three of the following letter-clusters are alike in some manner and one is different. Select the one that is different.

Ans
✗ 1. NQST
✓ 2. GTHS
✗ 3. PSUV
✗ 4. SVXY

Question ID : **264330145349**
Option 1 ID : **264330569653**
Option 2 ID : **264330569654**
Option 3 ID : **264330569652**
Option 4 ID : **264330569651**
Status : **Answered**
Chosen Option : **2**

Q.2 Three statements are given followed by three conclusions numbered I, II and III. Assuming the statements to be true, even if they seem to be at variance with commonly known facts, decide which of the conclusions logically follow(s) from the statements.

Statements:
Some elephants are fishes.
No fish is a tiger.
All deer are tigers.

Conclusions:
I. Some elephants are deer.
II. No elephant is a tiger.
III. No deer is a fish.

Ans
✓ 1. Only conclusion III follows.
✗ 2. Both conclusions I and III follow.
✗ 3. Both conclusions I and II follow.
✗ 4. Only conclusion II follows.

Question ID : **264330145343**
Option 1 ID : **264330569630**
Option 2 ID : **264330569628**
Option 3 ID : **264330569627**
Option 4 ID : **264330569629**
Status : **Answered**
Chosen Option : **1**

Adda247 GET IT ON Google Play

Q.3

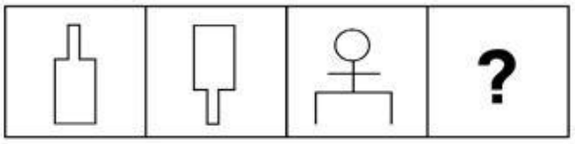

Select the figure that will come next (?) in the following series.

Ans

✗ 1.

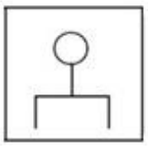

✗ 2.

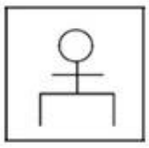

✗ 3.

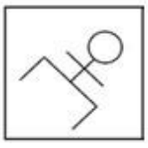

✓ 4.

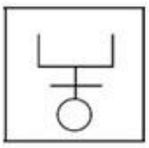

Question ID : **26433082667**
Option 1 ID : **264330324504**
Option 2 ID : **264330324503**
Option 3 ID : **264330324501**
Option 4 ID : **264330324502**
Status : **Answered**
Chosen Option : **4**

Q.4 **Six friends are sitting in a circle. All of them are facing the centre. Kanak sits third to the right of Sona. Kapil is an immediate neighbour of Mani. Goldy sits second to the right of Mani. Sona is an immediate neighbour of Kapil and Suresh. Who sits second to the left of Kanak?**

Ans

✗ 1. Suresh

✓ 2. Kapil

✗ 3. Goldy

✗ 4. Mani

Question ID : **264330145406**
Option 1 ID : **264330569879**
Option 2 ID : **264330569880**
Option 3 ID : **264330569882**
Option 4 ID : **264330569881**
Status : **Answered**
Chosen Option : **2**

Adda247 GET IT ON Google Play

Q.5 **In this question, three statements are given, followed by two conclusions numbered I and II. Assuming the statements to be true, even if they seem to be at variance with commonly known facts, decide which of the conclusions logically follows/follow from the statements.**
Statements:
I. All buildings are towers.
II. No tower is a shop.
III. Some shops are offices.
Conclusions:
I. Some offices are towers.
II. No building is a shop.

Ans
✗ 1. Both conclusions I and II follow
✗ 2. Only conclusion I follows
✓ 3. Only conclusion II follows
✗ 4. Neither conclusion I nor II follows

Question ID : **264330104078**
Option 1 ID : **264330408615**
Option 2 ID : **264330408613**
Option 3 ID : **264330408614**
Option 4 ID : **264330408616**
Status : **Answered**
Chosen Option : **3**

Q.6 **Which of the following numbers will replace the question mark (?) in the given series?**
239, 274, 309, 354, 399, 454, ?

Ans
✗ 1. 499
✗ 2. 474
✗ 3. 539
✓ 4. 509

Question ID : **26433067874**
Option 1 ID : **264330266011**
Option 2 ID : **264330266009**
Option 3 ID : **264330266008**
Option 4 ID : **264330266010**
Status : **Answered**
Chosen Option : **1**

Q.7 **If '+' means '−', '−' means '×', '×' means '÷' and '÷' means '+', what will come in place of '?' in the following equation?**
36 - 5 ÷ 240 × 6 + 17 = ?

Ans
✗ 1. 218
✗ 2. 221
✓ 3. 203
✗ 4. 237

Question ID : **264330101144**
Option 1 ID : **264330397122**
Option 2 ID : **264330397121**
Option 3 ID : **264330397124**
Option 4 ID : **264330397123**
Status : **Answered**
Chosen Option : **3**

Adda247 GET IT ON Google Play

Q.8 **If A, B, C, D and E denote +,–, ×, ÷ and =, respectively, then which of the following options is correct?**

Ans
✗ 1. 4A9C6D2E40A9
✗ 2. 4A9C6D2B40E9
✓ 3. 4A9C6D2E40B9
✗ 4. 4A9E6D2C40B9

Question ID : **26433057353**
Option 1 ID : **264330224396**
Option 2 ID : **264330224397**
Option 3 ID : **264330224399**
Option 4 ID : **264330224398**
Status : **Answered**
Chosen Option : **2**

Q.9 **Which of the following numbers will replace the question mark (?) in the given series?**
25, 26, 28, 32, 40, ?

Ans
✗ 1. 50
✓ 2. 56
✗ 3. 58
✗ 4. 52

Question ID : **26433057326**
Option 1 ID : **264330224289**
Option 2 ID : **264330224290**
Option 3 ID : **264330224291**
Option 4 ID : **264330224288**
Status : **Answered**
Chosen Option : **2**

Q.10 **Which letter-cluster will replace the question mark (?) to complete the given series?**
VQSN, ?, ROOL, PNMK, NMKJ

Ans
✗ 1. PQMN
✓ 2. TPQM
✗ 3. PTMQ
✗ 4. TQRN

Question ID : **264330180760**
Option 1 ID : **264330709010**
Option 2 ID : **264330709009**
Option 3 ID : **264330709008**
Option 4 ID : **264330709007**
Status : **Answered**
Chosen Option : **2**

Adda247

Adda247 GET IT ON Google Play

Q.11 **If '+' means '×', '×' means '–', '–' means '÷' and '÷' means '+', then what will come in place of the (?) in the following equation?**
9 + 3 ÷ 2 × 135 – 15 = ?

Ans
✗ 1. 22
✗ 2. 25
✗ 3. 18.5
✓ 4. 20

Question ID : **264330114255**
Option 1 ID : **264330449107**
Option 2 ID : **264330449108**
Option 3 ID : **264330449106**
Option 4 ID : **264330449105**
Status : **Answered**
Chosen Option : **4**

Q.12 **Select the correct option that indicates the arrangement of the given words in the order in which they appear in an English dictionary.**

1. Realistic
2. Readily
3. Reach
4. Really
5. Reactor
6. Realize

Ans
✗ 1. 3, 5, 1, 2, 6, 4
✓ 2. 3, 5, 2, 1, 6, 4
✗ 3. 3, 2, 6, 1, 5, 4
✗ 4. 3, 5, 6, 1, 2, 4

Question ID : **264330145383**
Option 1 ID : **264330569790**
Option 2 ID : **264330569787**
Option 3 ID : **264330569789**
Option 4 ID : **264330569788**
Status : **Answered**
Chosen Option : **2**

Q.13 **Select the option that is related to the third word in the same way as the second word is related to the first word.**
(The words must be considered as meaningful words and must not be related to each other based on the number of letters/number of consonants/vowels in the word.)

Derive : Infer :: Urge : ?

Ans
✗ 1. Protest
✗ 2. Hinder
✗ 3. Censure
✓ 4. Exhort

Question ID : **264330145398**
Option 1 ID : **264330569848**
Option 2 ID : **264330569850**
Option 3 ID : **264330569847**
Option 4 ID : **264330569849**
Status : **Answered**
Chosen Option : **4**

Adda247 GET IT ON Google Play

Q.14

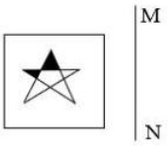

Select the correct mirror image of the given figure when the mirror is placed at line MN as shown.

Ans

✗ 1. 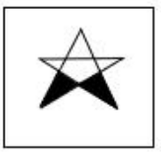

✗ 2. 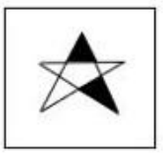

✓ 3. 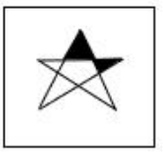

✗ 4. 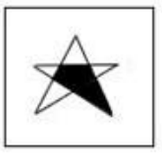

Question ID : **26433056625**
Option 1 ID : **264330221485**
Option 2 ID : **264330221484**
Option 3 ID : **264330221486**
Option 4 ID : **264330221487**
Status : **Answered**
Chosen Option : **3**

Q.15 'D @ G' means 'D is the father of G',
'D # G' means 'D is the daughter of G',
'D * G' means 'D is the mother of G', and
'D – G' means 'D is the husband of G'.
If A – Q * B @ R, how is A related to R?

Ans

✗ 1. Father

✗ 2. Husband

✗ 3. Son

✓ 4. Father's father

Question ID : **264330126661**
Option 1 ID : **264330496319**
Option 2 ID : **264330496316**
Option 3 ID : **264330496317**
Option 4 ID : **264330496318**
Status : **Answered**
Chosen Option : **4**

Adda247 GET IT ON Google Play

Q.16 **If A denotes '+', B denotes '×', C denotes '−', and D denotes '÷', then what will come in place of '?' in the following equation?**
145 A 27 D 3 B ? = 163

Ans
1. 1
2. 2 ✔
3. 3
4. 6

Question ID : **26433067673**
Option 1 ID : **264330265204**
Option 2 ID : **264330265206**
Option 3 ID : **264330265207**
Option 4 ID : **264330265205**
Status : **Answered**
Chosen Option : **2**

Q.17 **In a certain code language, 'LIFE' is coded as '9351' and 'NEAR' is coded as '4692'. What is the code for 'E' in the given code language?**

Ans
1. 3
2. 4
3. 1
4. 9 ✔

Question ID : **264330169657**
Option 1 ID : **264330665329**
Option 2 ID : **264330665328**
Option 3 ID : **264330665330**
Option 4 ID : **264330665327**
Status : **Answered**
Chosen Option : **4**

Q.18 **If '+' means '–', '–' means '×', '×' means '÷', '÷' means '+', then what will come in place of the question mark (?) in the following equation?**
124 × 4 ÷ 13 – 3 + 36 = ?

Ans
1. 31
2. 34 ✔
3. 45
4. 42

Question ID : **264330126059**
Option 1 ID : **264330493909**
Option 2 ID : **264330493911**
Option 3 ID : **264330493908**
Option 4 ID : **264330493910**
Status : **Answered**
Chosen Option : **2**

Adda247 GET IT ON Google Play

Q.19

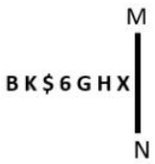

Select the correct mirror image of the given figure when the mirror is placed at MN as shown below

Ans

✗ 1. 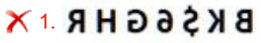

✗ 2. 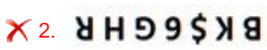

✓ 3. 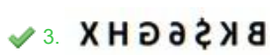

✗ 4. 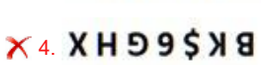

Question ID : **26433085400**
Option 1 ID : **264330335302**
Option 2 ID : **264330335304**
Option 3 ID : **264330335303**
Option 4 ID : **264330335301**
Status : **Answered**
Chosen Option : **3**

Q.20 **In a certain code language, 'FIRE' is coded as '7391' and 'AGED' is coded as '8247'. What is the code for 'E' in the given code language?**

Ans

✗ 1. 2

✓ 2. 7

✗ 3. 4

✗ 4. 3

Question ID : **264330169658**
Option 1 ID : **264330665333**
Option 2 ID : **264330665332**
Option 3 ID : **264330665334**
Option 4 ID : **264330665331**
Status : **Answered**
Chosen Option : **2**

Q.21 A man is standing in the park facing North. He turns to 90° towards the left and walks 40 km. He again takes a 90° turn towards the right and walks 50 km. He takes the next 90° turn towards the right and walks 60 km. Lastly, he takes 90° turn towards the right and walks 50 km. How much distance is he from the starting point?

Ans

✗ 1. 40 km

✗ 2. 60 km

✗ 3. 50 km

✓ 4. 20 km

Question ID : **26433093124**
Option 1 ID : **264330365749**
Option 2 ID : **264330365752**
Option 3 ID : **264330365750**
Option 4 ID : **264330365751**
Status : **Answered**
Chosen Option : **4**

Adda247 GET IT ON Google Play

Q.22

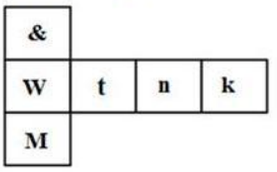

If the given sheet is folded to form a cube, which of the following figures is NOT possible?

Ans

✗ 1.

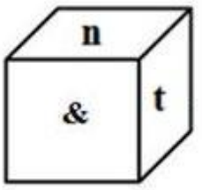

✗ 2.

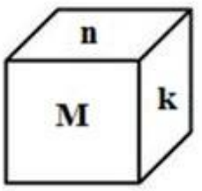

✗ 3.

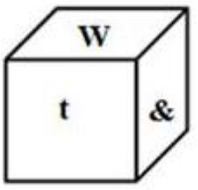

✓ 4.

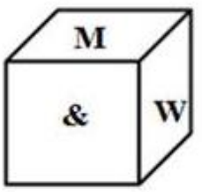

Question ID : **26433059914**
Option 1 ID : **264330234491**
Option 2 ID : **264330234490**
Option 3 ID : **264330234489**
Option 4 ID : **264330234488**
Status : **Answered**
Chosen Option : **4**

Q.23 Two statements are given, followed by two conclusions numbered I and II. Assuming the statements to be true, even if they seem to be at variance with commonly known facts, decide which of the conclusions logically follow(s) from the statements.
Statements:
All cars are vehicles.
All vehicles are trucks.
Conclusions:
I) All cars are trucks.
II) All trucks are vehicles.

Ans

✗ 1. Neither Conclusion I nor II follows.

✓ 2. Only Conclusion I follows.

✗ 3. Only Conclusion II follows.

✗ 4. Both Conclusions I and II follow

Question ID : **26433067701**
Option 1 ID : **264330265319**
Option 2 ID : **264330265316**
Option 3 ID : **264330265317**
Option 4 ID : **264330265318**
Status : **Answered**
Chosen Option : **2**

Adda247 GET IT ON Google Play

Q.24 **Select the option that represents the letters which, when sequentially placed from left to right in the blanks below, will complete the letter series.**
P _ _ H _ _ C E _ Z P _ E H _

Ans
✗ 1. H Z C Z P E C
✓ 2. C E Z P H C Z
✗ 3. Z C H P Z C E
✗ 4. E P Z C H E C

Question ID : **26433086954**
Option 1 ID : **264330341459**
Option 2 ID : **264330341458**
Option 3 ID : **264330341457**
Option 4 ID : **264330341460**
Status : **Answered**
Chosen Option : **2**

Q.25

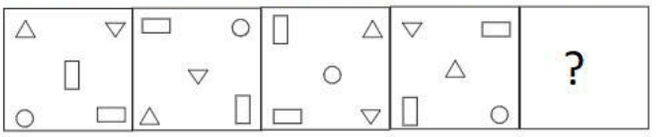

Select the figure that will replace the question mark (?) in the following figure series.

Ans
✗ 1. 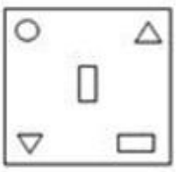
✗ 2. 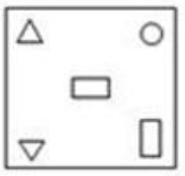
✓ 3. 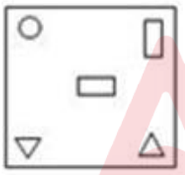
✗ 4. 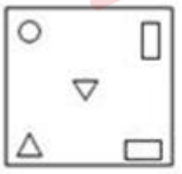

Question ID : **264330145493**
Option 1 ID : **264330570228**
Option 2 ID : **264330570229**
Option 3 ID : **264330570227**
Option 4 ID : **264330570230**
Status : **Answered**
Chosen Option : **3**

Adda247 GET IT ON Google Play

Q.26 **Select the set in which the number are related in the same way as the numbers of the given sets. (NOTE : Operations should be performed on the whole numbers, without breaking down the numbers into its constituent digits. E.g. 13 – Operations on 13 such as adding /subtracting /multiplying etc. to 13 can be performed. Breaking down 13 into 1 and 3 and then performing mathematical operations on 1 and 3 is not allowed.)**
(13, 14, 54)
(15, 18, 66)

Ans
✗ 1. (11, 13, 52)
✗ 2. (15, 17, 66)
✓ 3. (13, 19, 64)
✗ 4. (12, 34, 90)

Question ID : **26433069109**
Option 1 ID : **264330270951**
Option 2 ID : **264330270950**
Option 3 ID : **264330270948**
Option 4 ID : **264330270949**
Status : **Answered**
Chosen Option : **3**

Q.27 **Select the number from among the given options that can replace the question mark (?) in the following series.**
61, 95, 138, 197, 279, ?

Ans
✗ 1. 397
✗ 2. 389
✓ 3. 391
✗ 4. 395

Question ID : **26433057050**
Option 1 ID : **264330223186**
Option 2 ID : **264330223185**
Option 3 ID : **264330223184**
Option 4 ID : **264330223187**
Status : **Answered**
Chosen Option : **3**

Q.28 **Which letter-cluster will replace the question mark (?) to complete the given series?**
GOWB, MVEK, SCMT, ?, EQCL

Ans
✓ 1. YJUC
✗ 2. YJCU
✗ 3. YKUC
✗ 4. YKCU

Question ID : **26433040788**
Option 1 ID : **264330159629**
Option 2 ID : **264330159627**
Option 3 ID : **264330159630**
Option 4 ID : **264330159628**
Status : **Answered**
Chosen Option : **1**

Adda247 GET IT ON Google Play

Q.29 **Select the set in which the numbers are related in the same way as are the numbers of the following set.**

(NOTE : Operations should be performed on the whole numbers, without breaking down the numbers into its constituent digits. E.g. 13 – Operations on 13 such as adding /subtracting /multiplying etc. to 13 can be performed. Breaking down 13 into 1 and 3 and then performing mathematical operations on 1 and 3 is NOT allowed)

(21, 5, 120)
(2, 7, 8)

Ans
✔ 1. (3,4,10)
✘ 2. (3,4,16)
✘ 3. (2,6,21)
✘ 4. (4,7,34)

Question ID : **264330145329**
Option 1 ID : **264330569573**
Option 2 ID : **264330569571**
Option 3 ID : **264330569574**
Option 4 ID : **264330569572**
Status : **Answered**
Chosen Option : **4**

Q.30 **Select the option that is related to the third term in the same way as the second term is related to the first term and the sixth term is related to the fifth term.**
142 : 108 :: 185 : ? :: 169 : 135

Ans
✘ 1. 157
✘ 2. 148
✔ 3. 151
✘ 4. 162

Question ID : **26433079157**
Option 1 ID : **264330310635**
Option 2 ID : **264330310632**
Option 3 ID : **264330310633**
Option 4 ID : **264330310634**
Status : **Answered**
Chosen Option : **3**

Q.31 **In a certain code language, 'TRAUMA' is coded as '36' and 'STIL' is coded as '24'. How will 'OBEIDEINT' be coded in that language?**

Ans
✔ 1. 54
✘ 2. 84
✘ 3. 44
✘ 4. 72

Question ID : **26433079049**
Option 1 ID : **264330310201**
Option 2 ID : **264330310203**
Option 3 ID : **264330310200**
Option 4 ID : **264330310202**
Status : **Answered**
Chosen Option : **1**

Adda247 GET IT ON Google Play

Q.32 Which of the following numbers will replace the question mark (?) in the given series?
352, 326, 284, 225, 148, ?

Ans
✗ 1. 71
✗ 2. 54
✓ 3. 52
✗ 4. 50

Question ID : **26433069399**
Option 1 ID : **264330272109**
Option 2 ID : **264330272110**
Option 3 ID : **264330272108**
Option 4 ID : **264330272111**
Status : **Answered**
Chosen Option : **3**

Q.33

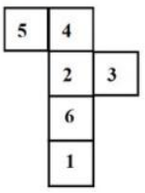

A cube is made by folding the given sheet. In the cube so formed, what would be the number on the opposite side of the number '1'?

Ans
✓ 1. 2
✗ 2. 5
✗ 3. 3
✗ 4. 4

Question ID : **26433065676**
Option 1 ID : **264330257266**
Option 2 ID : **264330257264**
Option 3 ID : **264330257267**
Option 4 ID : **264330257265**
Status : **Answered**
Chosen Option : **1**

Q.34 Four letter-clusters have been given, out of which three are alike in some manner and one is different. Select the odd letter-cluster.

Ans
✗ 1. ZSNK
✗ 2. VOJG
✓ 3. WNDD
✗ 4. TMHE

Question ID : **264330180757**
Option 1 ID : **264330708995**
Option 2 ID : **264330708998**
Option 3 ID : **264330708997**
Option 4 ID : **264330708996**
Status : **Answered**
Chosen Option : **3**

Adda247 GET IT ON Google Play

Q.35

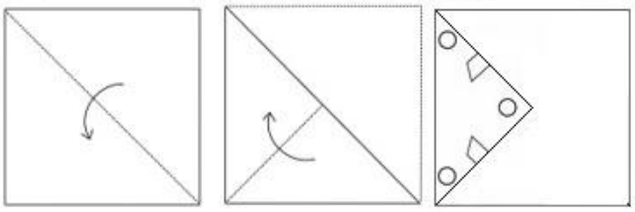

A paper is folded and cut as shown. How will it appear when unfolded?

Ans

✔ 1.

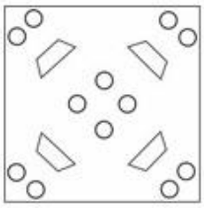

✘ 2.

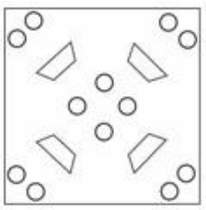

✘ 3.

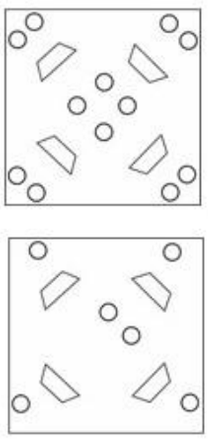

✘ 4.

Question ID : **26433040795**
Option 1 ID : **264330159655**
Option 2 ID : **264330159656**
Option 3 ID : **264330159657**
Option 4 ID : **264330159658**
Status : **Answered**
Chosen Option : **1**

Q.36 Select the set in which the numbers are related in the same way as are the numbers of the following sets.

(NOTE : Operations should be performed on the whole numbers, without breaking down the numbers into its constituent digits. E.g. 13 – Operations on 13 such as adding /subtracting /multiplying etc. to 13 can be performed. Breaking down 13 into 1 and 3 and then performing mathematical operations on 1 and 3 is NOT allowed)

(329, 145, 184), (567, 221, 346)

Ans
1. (308, 205, 192)
2. (506, 302, 224)
3. (676, 225, 451)
4. (464, 264, 206)

Question ID : **264330145297**
Option 1 ID : **264330569446**
Option 2 ID : **264330569445**
Option 3 ID : **264330569443**
Option 4 ID : **264330569444**
Status : **Answered**
Chosen Option : **3**

Q.37

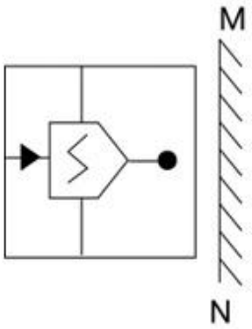

Select the correct mirror image of the given combination when the mirror is placed at 'MN' as shown below.

Ans

1. 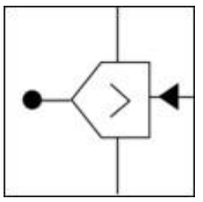

2. 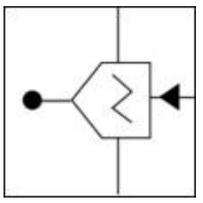

3. 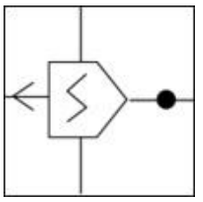

4. 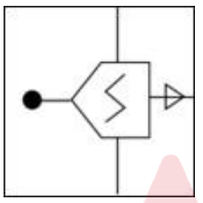

Question ID : **264330130776**
Option 1 ID : **264330512218**
Option 2 ID : **264330512217**
Option 3 ID : **264330512216**
Option 4 ID : **264330512215**
Status : **Answered**
Chosen Option : **2**

Adda247 GET IT ON Google Play

Q.38 **Seven people, A, B, C, D, E, F and G, are sitting in a straight row, facing north (not necessarily in the same order). Only 2 people sit to the right of D. G is an immediate neighbour of D. Only 3 people sit between A and G. Only 2 people sit between B and C. E is not an immediate neighbour of C. F sits to the immediate right of G. How many people sit between E and D?**

Ans

✗ 1. 0

✓ 2. 1

✗ 3. 3

✗ 4. 2

Question ID : **264330145409**
Option 1 ID : **264330569891**
Option 2 ID : **264330569892**
Option 3 ID : **264330569894**
Option 4 ID : **264330569893**
Status : **Answered**
Chosen Option : **2**

Q.39

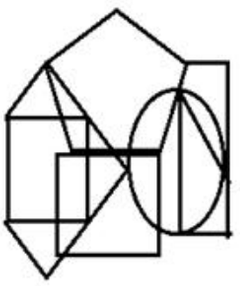

Select the option figure which is embedded in the given figure as its part (rotation is NOT allowed).

Ans

✗ 1. 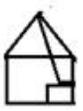

✗ 2. 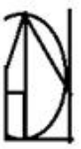

✗ 3. 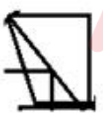

✓ 4. 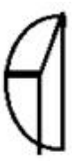

Question ID : **264330145463**
Option 1 ID : **264330570110**
Option 2 ID : **264330570108**
Option 3 ID : **264330570107**
Option 4 ID : **264330570109**
Status : **Answered**
Chosen Option : **4**

Adda247 GET IT ON Google Play

Q.40 **B is west of E. A is north-west of B. F is north-east of B. D is south-east of F, such that F is north-west of E and D is south-east of E as well. If C is south-west of E, what is the position of A with respect to E? (All positions are arranged in GRID pattern)**

Ans

✗ 1. South-east

✗ 2. North-east

✗ 3. South-west

✓ 4. North-west

Question ID : **26433068364**
Option 1 ID : **264330267968**
Option 2 ID : **264330267971**
Option 3 ID : **264330267970**
Option 4 ID : **264330267969**
Status : **Answered**
Chosen Option : **4**

Q.41

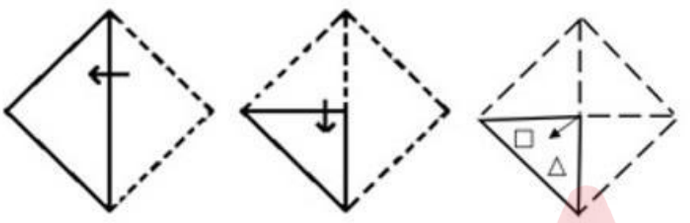

A paper is folded and cut as shown. How will it appear when unfolded?

Ans

✗ 1.

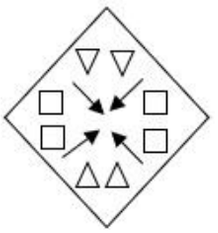

✗ 2.

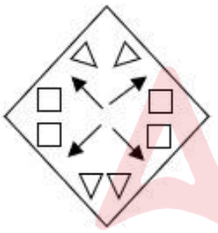

✗ 3.

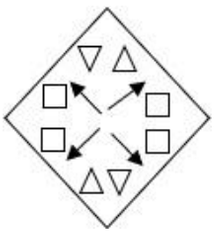

✓ 4.

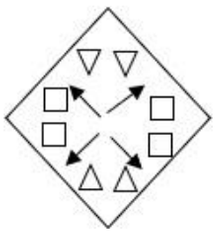

Question ID : **26433068732**
Option 1 ID : **264330269443**
Option 2 ID : **264330269440**
Option 3 ID : **264330269441**
Option 4 ID : **264330269442**
Status : **Answered**
Chosen Option : **4**

Adda247 GET IT ON Google Play

Q.42 **In a certain code language, 'ASIA' is written as 'ZHRZ' and 'IRELAND' is written as 'RIVOZMW'. How will 'NORWAY' be written in that language?**

Ans
✗ 1. NLISZB
✓ 2. MLIDZB
✗ 3. NJIDZB
✗ 4. MJIDZB

Question ID : **26433079050**
Option 1 ID : **264330310207**
Option 2 ID : **264330310205**
Option 3 ID : **264330310204**
Option 4 ID : **264330310206**
Status : **Answered**
Chosen Option : **2**

Q.43 **If '+' means '–', '–' means '×', '×' means '÷', '÷' means '+', then what will come in place of the question mark (?) in the following equation?**
61 ÷ 9 × 3 – 8 + 5 = ?

Ans
✓ 1. 80
✗ 2. 75
✗ 3. 89
✗ 4. 72

Question ID : **264330126055**
Option 1 ID : **264330493894**
Option 2 ID : **264330493895**
Option 3 ID : **264330493893**
Option 4 ID : **264330493892**
Status : **Answered**
Chosen Option : **1**

Q.44 **Given below are two statements and two conclusions. Take the statements to be true even if they are at variance with commonly known facts, and decide whether the conclusion(s) follow(s) the given statements.**
Statements:
Some rats are mats.
All mats are ants.
Conclusions:
I. Some rats are ants.
II. Some ants are mats.

Ans
✓ 1. Both the conclusions follow
✗ 2. Neither conclusion I nor II follows
✗ 3. Only conclusion II follows
✗ 4. Only conclusion I follows

Question ID : **26433056645**
Option 1 ID : **264330221566**
Option 2 ID : **264330221567**
Option 3 ID : **264330221565**
Option 4 ID : **264330221564**
Status : **Answered**
Chosen Option : **1**

Adda247 GET IT ON Google Play

Q.45

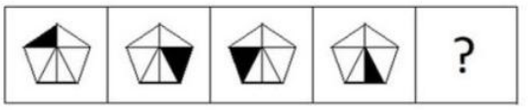

Select the figure from among the given options that can replace the question mark (?) in the following series.

Ans

✗ 1.
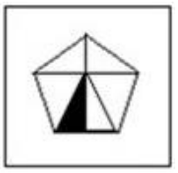

✓ 2.
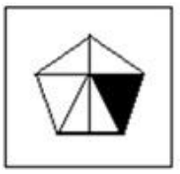

✗ 3.
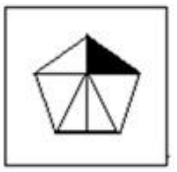

✗ 4.
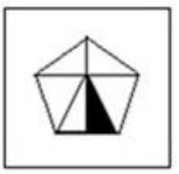

Question ID : **26433087166**
Option 1 ID : **264330342303**
Option 2 ID : **264330342304**
Option 3 ID : **264330342301**
Option 4 ID : **264330342302**
Status : **Answered**
Chosen Option : **2**

Q.46 Which two signs should be interchanged to make the given equation correct?
114 ÷ 85 + 5 × 4 – 33 = 149

Ans
✓ 1. ÷ and +
✗ 2. ÷ and –
✗ 3. + and ×
✗ 4. – and +

Question ID : **264330129523**
Option 1 ID : **264330507459**
Option 2 ID : **264330507458**
Option 3 ID : **264330507461**
Option 4 ID : **264330507460**
Status : **Answered**
Chosen Option : **1**

Adda247 GET IT ON Google Play

Q.47 **In a certain code language, 'good morning' is coded as 'mu du', 'early morning tea' is coded as 'du tu se', 'tea is early' is coded as 'se re tu'. What is the code for the word 'is'?**

Ans
- ✗ 1. mu
- ✗ 2. tu
- ✗ 3. du
- ✓ 4. re

Question ID : **26433074766**
Option 1 ID : **264330293154**
Option 2 ID : **264330293155**
Option 3 ID : **264330293152**
Option 4 ID : **264330293153**
Status : **Answered**
Chosen Option : **4**

Q.48 **Select the option that represents the correct order of the given words as they would appear in an English dictionary?**
1.Voice
2.Vocalist
3.Vivisection
4.Void
5.Vogue

Ans
- ✓ 1. 3, 2, 5, 1, 4
- ✗ 2. 5, 2, 3, 1, 4
- ✗ 3. 2, 3, 5, 1, 4
- ✗ 4. 4, 2, 3, 1, 5

Question ID : **26433067244**
Option 1 ID : **264330263489**
Option 2 ID : **264330263488**
Option 3 ID : **264330263490**
Option 4 ID : **264330263491**
Status : **Answered**
Chosen Option : **1**

Q.49 **'A ? B' means 'A is the son of B'.**
'A $ B' means 'A is the daughter of B'.
'A * B' means 'A is the brother of B'.
'A = B' means 'A is the father of B'.
If H $ Q * Y * N, then how is Y related to H?

Ans
- ✗ 1. Father
- ✗ 2. Brother
- ✓ 3. Father's brother
- ✗ 4. Father's father

Question ID : **264330145388**
Option 1 ID : **264330569807**
Option 2 ID : **264330569809**
Option 3 ID : **264330569810**
Option 4 ID : **264330569808**
Status : **Answered**
Chosen Option : **3**

Adda247 GET IT ON Google Play

Q.50 **Select the option that is related to the third word in the same way as the second word is related to the first word. (The words must be considered as meaningful words and must not be related to each other based on the number of letters/number of consonants/vowels in the word.)**
Wrestling : Arena :: Ice-Skating : ?

Ans
✗ 1. Track
✓ 2. Rink
✗ 3. Stadium
✗ 4. Ground

Question ID : **26433091601**
Option 1 ID : **264330359771**
Option 2 ID : **264330359770**
Option 3 ID : **264330359772**
Option 4 ID : **264330359769**
Status : **Answered**
Chosen Option : **2**

Section : **General Knowledge and General Awareness**

Q.1 **The Karewa formations are found in the _____.**

Ans
✗ 1. North Eastern Hills
✗ 2. Terai Region
✗ 3. Uttaranchal Himalayas
✓ 4. Kashmir Himalayas

Question ID : **264330119795**
Option 1 ID : **264330469458**
Option 2 ID : **264330469457**
Option 3 ID : **264330469456**
Option 4 ID : **264330469455**
Status : **Not Answered**
Chosen Option : **--**

Q.2 **In which part of the Constitution are fundamental duties added?**

Ans
✗ 1. Part III-B
✗ 2. Part II-B
✗ 3. Part I-A
✓ 4. Part IV-A

Question ID : **264330116390**
Option 1 ID : **264330457647**
Option 2 ID : **264330457646**
Option 3 ID : **264330457645**
Option 4 ID : **264330457648**
Status : **Answered**
Chosen Option : **4**

Adda247 GET IT ON Google Play

Q.3 **Who among the following applied European theatrical techniques to Indian Classical dance with folk and tribal dance?**

Ans
- ✗ 1. Guru Bipin Singh
- ✓ 2. Uday Shankar
- ✗ 3. Birju Maharaj
- ✗ 4. Kelucharan Mohapatra

Question ID : **264330145163**
Option 1 ID : **264330568910**
Option 2 ID : **264330568909**
Option 3 ID : **264330568908**
Option 4 ID : **264330568907**
Status : **Answered**
Chosen Option : **2**

Q.4 **Ravana Phadi cave and Durga Temple at Aihole portray the architectural style of which dynasty?**

Ans
- ✓ 1. Chalukya
- ✗ 2. Pallava
- ✗ 3. Hoysala
- ✗ 4. Vijaynagara

Question ID : **264330141826**
Option 1 ID : **264330555623**
Option 2 ID : **264330555625**
Option 3 ID : **264330555624**
Option 4 ID : **264330555626**
Status : **Not Answered**
Chosen Option : **--**

Q.5 **Read the given statements and select the correct option.**
i) The Governor is the real head of the State Government.
ii) The Chief Minister plays a key role in framing the laws and policies of the state government.
iii) Governor of a State is appointed by the President.

Ans
- ✗ 1. Both i and ii
- ✗ 2. Only ii
- ✓ 3. Both ii and iii
- ✗ 4. Only i

Question ID : **264330158695**
Option 1 ID : **264330622141**
Option 2 ID : **264330622140**
Option 3 ID : **264330622142**
Option 4 ID : **264330622139**
Status : **Answered**
Chosen Option : **3**

Adda247 GET IT ON Google Play

Q.6 **What do you call the drugs that bind to the receptor site and inhibit its natural function?**

Ans
✔ 1. Antagonists
✘ 2. Depressants
✘ 3. Antidepressants
✘ 4. Agonist

Question ID : **264330145208**
Option 1 ID : **264330569088**
Option 2 ID : **264330569087**
Option 3 ID : **264330569090**
Option 4 ID : **264330569089**
Status : **Not Answered**
Chosen Option : **--**

Q.7 **What is the dimension of the kabaddi play field for men?**

Ans
✘ 1. 14 m × 10 m
✘ 2. 14 m × 8 m
✘ 3. 12.50 m × 10 m
✔ 4. 13 m × 10 m

Question ID : **264330118471**
Option 1 ID : **264330465288**
Option 2 ID : **264330465287**
Option 3 ID : **264330465285**
Option 4 ID : **264330465286**
Status : **Answered**
Chosen Option : **2**

Q.8 **In Which year did the Ministry of Health and Family Welfare of India launch the Weekly Iron and Folic Acid Supplementation (WIFS) program to meet the challenge of high prevalence and incidence of anaemia among adolescent girls and boys (56% girls and 30% boys)?**

Ans
✘ 1. 2013
✘ 2. 2011
✘ 3. 2014
✔ 4. 2012

Question ID : **264330145199**
Option 1 ID : **264330569053**
Option 2 ID : **264330569051**
Option 3 ID : **264330569054**
Option 4 ID : **264330569052**
Status : **Not Answered**
Chosen Option : **--**

Adda247

Adda247 GET IT ON Google Play

Q.9 Who among the following was the successor of Mughal emperor Shahjahan to the throne?

Ans
✗ 1. Shah Shuja
✓ 2. Aurangzeb
✗ 3. Murad Bakhsh
✗ 4. Dara Shikoh

Question ID : **26433054201**
Option 1 ID : **264330211789**
Option 2 ID : **264330211791**
Option 3 ID : **264330211788**
Option 4 ID : **264330211790**
Status : **Answered**
Chosen Option : **4**

Q.10 Who is the ex-officio Chairman of the Rajya Sabha?

Ans
✓ 1. Vice President
✗ 2. Prime Minister
✗ 3. President
✗ 4. Attorney General of India

Question ID : **264330113417**
Option 1 ID : **264330445755**
Option 2 ID : **264330445754**
Option 3 ID : **264330445753**
Option 4 ID : **264330445756**
Status : **Answered**
Chosen Option : **1**

Q.11 What is the full form of RIDF?

Ans
✗ 1. Rural Infrastructure Development Forum
✗ 2. Road Infrastructure Development Fund
✓ 3. Rural Infrastructure Development Fund
✗ 4. Rural Industries Development Fund

Question ID : **264330112515**
Option 1 ID : **264330442146**
Option 2 ID : **264330442145**
Option 3 ID : **264330442148**
Option 4 ID : **264330442147**
Status : **Answered**
Chosen Option : **3**

Q.12 Tansen, the music legend was a courtier in which of the following courts before coming to Akbar?

Ans
✗ 1. Benaras
✗ 2. Gandhara
✓ 3. Rewa
✗ 4. Maghad

Question ID : **264330145170**
Option 1 ID : **264330568937**
Option 2 ID : **264330568938**
Option 3 ID : **264330568936**
Option 4 ID : **264330568935**
Status : **Not Answered**
Chosen Option : **--**

Adda247 GET IT ON Google Play

Q.13 How many fundamental rights were provided originally by the Indian Constitution in 1950?

Ans
✔ 1. Seven
✘ 2. Six
✘ 3. Nine
✘ 4. Five

Question ID : **264330113393**
Option 1 ID : **264330445658**
Option 2 ID : **264330445657**
Option 3 ID : **264330445659**
Option 4 ID : **264330445660**
Status : **Answered**
Chosen Option : **1**

Q.14 The five-year plans in India laid down not only specific objectives to be attained in the five years of a plan, but also what was to be achieved over a period of 20 years. This long-term plan is called a _____.

Ans
✔ 1. perspective plan
✘ 2. twenty-year plan
✘ 3. two-decade plan
✘ 4. perpetual plan

Question ID : **264330168853**
Option 1 ID : **264330662225**
Option 2 ID : **264330662223**
Option 3 ID : **264330662224**
Option 4 ID : **264330662226**
Status : **Answered**
Chosen Option : **3**

Q.15 Who among the following is the author of the book 'On Writing: A Memoir of the Craft'?

Ans
✘ 1. F Scott Fitzgerald
✘ 2. Ernest Hemingway
✔ 3. Stephen King
✘ 4. Clive Staples Lewis

Question ID : **26433071470**
Option 1 ID : **264330280307**
Option 2 ID : **264330280306**
Option 3 ID : **264330280305**
Option 4 ID : **264330280304**
Status : **Not Answered**
Chosen Option : **--**

Adda247 GET IT ON Google Play

Q.16 What was the target growth rate of the Indian economy in the second five-year plan?

Ans
1. 6.7%
2. 2.8%
3. 5.4%
4. 4.5% ✔

Question ID : **264330145230**
Option 1 ID : **264330569176**
Option 2 ID : **264330569175**
Option 3 ID : **264330569178**
Option 4 ID : **264330569177**
Status : **Answered**
Chosen Option : **3**

Q.17 Who among the following was the first president of IOC?

Ans
1. Lord Killanin
2. Pierre, Baron de Coubertin
3. Demetrius Vikelas ✔
4. Avery Brundage

Question ID : **26433059387**
Option 1 ID : **264330232417**
Option 2 ID : **264330232416**
Option 3 ID : **264330232418**
Option 4 ID : **264330232419**
Status : **Not Answered**
Chosen Option : **--**

Q.18 In which process is a solid substance volatilised by heating and the vapour is condensed back to the solid at a cold surface?

Ans
1. Chromatography
2. Filtration
3. Distillation
4. Sublimation ✔

Question ID : **264330145220**
Option 1 ID : **264330569137**
Option 2 ID : **264330569138**
Option 3 ID : **264330569136**
Option 4 ID : **264330569135**
Status : **Answered**
Chosen Option : **4**

Q.19 The Olympic Winter Games 2026 would be played in_____.

Ans
1. Brisbane
2. Los Angeles
3. Milano Cortina ✔
4. Paris

Question ID : **264330109850**
Option 1 ID : **264330431680**
Option 2 ID : **264330431679**
Option 3 ID : **264330431678**
Option 4 ID : **264330431677**
Status : **Answered**
Chosen Option : **3**

Adda247 GET IT ON Google Play

Q.20 Which ports belong to the western coast of India?

Ans
✗ 1. Kandla port, Mormugao port, Kolkata port
✓ 2. Kandla port, Mormugao port, Kochi port
✗ 3. Kandla port, Mormugao port, Chennai port
✗ 4. Kandla port, Haldia port, Kochi port

Question ID : **264330132716**
Option 1 ID : **264330519961**
Option 2 ID : **264330519959**
Option 3 ID : **264330519962**
Option 4 ID : **264330519960**
Status : **Answered**
Chosen Option : **2**

Q.21 Who among the following was the Vice President of the Interim Government formed by Congress in 1946?

Ans
✗ 1. Vallabhbhai Patel
✗ 2. Baldev Singh
✗ 3. John Matthai
✓ 4. Jawaharlal Nehru

Question ID : **264330112356**
Option 1 ID : **264330441509**
Option 2 ID : **264330441511**
Option 3 ID : **264330441512**
Option 4 ID : **264330441510**
Status : **Answered**
Chosen Option : **2**

Q.22 Which east-flowing river basin covers the states of Jharkhand, Chhattisgarh and Orissa and has a Drainage area of 39,033 sq km?

Ans
✗ 1. Baitarni
✓ 2. Brahmani
✗ 3. Nagavali
✗ 4. Sarada

Question ID : **264330131027**
Option 1 ID : **264330513222**
Option 2 ID : **264330513220**
Option 3 ID : **264330513219**
Option 4 ID : **264330513221**
Status : **Not Answered**
Chosen Option : **--**

Q.23 Which of the following statements is NOT true for Indian monsoons?

Ans
✗ 1. Monsoonal rainfall is affected by jet streams
✗ 2. Monsoonal rainfall is the lifeline of Indian agriculture
✗ 3. Himalayas play an important role in monsoonal rainfall
✓ 4. Monsoonal rainfall is not affected by the relief features of the country

Question ID : **264330169989**
Option 1 ID : **264330666632**
Option 2 ID : **264330666631**
Option 3 ID : **264330666634**
Option 4 ID : **264330666633**
Status : **Answered**
Chosen Option : **4**

Adda247 GET IT ON Google Play

Q.24 Who among the following has written the biography of Buddha, Buddhacharita?

Ans
✗ 1. Vasumitra
✗ 2. Charaka
✓ 3. Ashvaghosha
✗ 4. Nagarjuna

Question ID : **264330165578**
Option 1 ID : **264330649391**
Option 2 ID : **264330649394**
Option 3 ID : **264330649393**
Option 4 ID : **264330649392**
Status : **Answered**
Chosen Option : **4**

Q.25 How many fundamental rights were there at the time of adoption of the Indian Constitution?

Ans
✓ 1. Seven
✗ 2. Five
✗ 3. Six
✗ 4. Eight

Question ID : **264330111502**
Option 1 ID : **264330438095**
Option 2 ID : **264330438093**
Option 3 ID : **264330438094**
Option 4 ID : **264330438096**
Status : **Answered**
Chosen Option : **1**

Q.26 Linthoi Chanambam is associated with which of the following sports events?

Ans
✗ 1. Cricket
✗ 2. Chess
✗ 3. Badminton
✓ 4. Judo

Question ID : **264330109688**
Option 1 ID : **264330431030**
Option 2 ID : **264330431032**
Option 3 ID : **264330431031**
Option 4 ID : **264330431029**
Status : **Answered**
Chosen Option : **4**

Q.27 In 1957, who redefined a model that predicted the shape of individual molecules based on the extent of electron-pair electrostatic repulsion?

Ans
✓ 1. Nyholm and Gillespie
✗ 2. Heitler and London
✗ 3. Staudinger and Perey
✗ 4. Marcet and Pauling

Question ID : **264330165460**
Option 1 ID : **264330648922**
Option 2 ID : **264330648920**
Option 3 ID : **264330648919**
Option 4 ID : **264330648921**
Status : **Not Answered**
Chosen Option : **--**

Adda247 GET IT ON Google Play

Q.28 In which of the following states is Bonalu festival celebrated?

Ans
1. Jharkhand ✗
2. Gujarat ✗
3. Telangana ✓
4. Uttar Pradesh ✗

Question ID : **26433064691**
Option 1 ID : **264330253356**
Option 2 ID : **264330253359**
Option 3 ID : **264330253357**
Option 4 ID : **264330253358**
Status : **Answered**
Chosen Option : **1**

Q.29 Who among the following designed a campaign that came to be known as the 'Rowlatt Satyagraha'?

Ans
1. Mahatma Gandhi ✓
2. Feroze Shah Mehta ✗
3. Mahadev Govind Ranade ✗
4. Bal Gangadhar Tilak ✗

Question ID : **264330106610**
Option 1 ID : **264330418743**
Option 2 ID : **264330418744**
Option 3 ID : **264330418742**
Option 4 ID : **264330418741**
Status : **Answered**
Chosen Option : **4**

Q.30 Asad Ali Khan was known for playing which of the following Indian instruments?

Ans
1. Sitar ✗
2. Tabla ✗
3. Rudra Veena ✓
4. Violin ✗

Question ID : **26433074819**
Option 1 ID : **264330293366**
Option 2 ID : **264330293364**
Option 3 ID : **264330293367**
Option 4 ID : **264330293365**
Status : **Answered**
Chosen Option : **1**

Q.31 Recoveries of loans and advances, borrowings, are an example of _____.

Ans
1. non-tax receipts ✗
2. capital receipts ✓
3. revenue receipts ✗
4. tax receipts ✗

Question ID : **264330141433**
Option 1 ID : **264330554070**
Option 2 ID : **264330554068**
Option 3 ID : **264330554067**
Option 4 ID : **264330554069**
Status : **Answered**
Chosen Option : **2**

Adda247 GET IT ON Google Play

Q.32 Thullal dance originated in which of the following states?

Ans
✗ 1. Uttarakhand
✓ 2. Kerala
✗ 3. Manipur
✗ 4. Gujrat

Question ID : **264330164795**
Option 1 ID : **264330646307**
Option 2 ID : **264330646308**
Option 3 ID : **264330646310**
Option 4 ID : **264330646309**
Status : **Answered**
Chosen Option : **2**

Q.33 Which winds blow across the Asian continent at latitudes north of the Himalayas roughly parallel to the Tibetan highlands?

Ans
✗ 1. Trade winds
✗ 2. Southwest winds
✓ 3. Jet streams
✗ 4. Northwest winds

Question ID : **26433064771**
Option 1 ID : **264330253679**
Option 2 ID : **264330253678**
Option 3 ID : **264330253677**
Option 4 ID : **264330253676**
Status : **Answered**
Chosen Option : **1**

Q.34 What is the name of the Comprehensive Household Survey providing labour force statistics in India, which was first conducted in 1955?

Ans
✗ 1. Periodic Labour Force Survey (PLFS)
✓ 2. Employment-Unemployment Survey (EUS)
✗ 3. Quarterly Employment Survey (QES)
✗ 4. Area Frame Establishment Survey (AFES)

Question ID : **264330111360**
Option 1 ID : **264330437526**
Option 2 ID : **264330437528**
Option 3 ID : **264330437527**
Option 4 ID : **264330437525**
Status : **Answered**
Chosen Option : **1**

Q.35 During the British rule in India, which of the following Governor Generals devised the 'Doctrine of Lapse', a policy of annexation?

Ans
✗ 1. Lord Cornwallis
✗ 2. Lord Canning
✗ 3. Warren Hastings
✓ 4. Lord Dalhousie

Question ID : **264330165380**
Option 1 ID : **264330648602**
Option 2 ID : **264330648601**
Option 3 ID : **264330648599**
Option 4 ID : **264330648600**
Status : **Answered**
Chosen Option : **4**

Adda247 GET IT ON Google Play

Q.36 Which compound structure includes a saturated short-chain fatty acid with 4-carbon molecules, commonly found in esterified form in animal fats and plant oils?

Ans
✔ 1. Butyric acid
✘ 2. Propionic acid
✘ 3. Succinic acid
✘ 4. Lactic acid

Question ID : **264330110056**
Option 1 ID : **264330432503**
Option 2 ID : **264330432502**
Option 3 ID : **264330432501**
Option 4 ID : **264330432504**
Status : **Not Answered**
Chosen Option : **--**

Q.37 In June _____, the Reserve Bank of India published a 'Consultative Document on Regulation of Microfinance'.

Ans
✔ 1. 2021
✘ 2. 2019
✘ 3. 2022
✘ 4. 2020

Question ID : **264330145233**
Option 1 ID : **264330569189**
Option 2 ID : **264330569187**
Option 3 ID : **264330569190**
Option 4 ID : **264330569188**
Status : **Not Answered**
Chosen Option : **--**

Q.38 What amount of 'Seed Capital' is provided as support to a Self-Help Group under the Pradhan Mantri Formalisation of Micro Food Processing Enterprises Scheme?

Ans
✘ 1. ₹20,000
✘ 2. ₹30,000
✘ 3. ₹50,000
✔ 4. ₹40,000

Question ID : **26433064563**
Option 1 ID : **264330252844**
Option 2 ID : **264330252845**
Option 3 ID : **264330252847**
Option 4 ID : **264330252846**
Status : **Not Answered**
Chosen Option : **--**

Q.39 The Beating Retreat ceremony is held at which of the following places?

Ans
✘ 1. Chandni Chowk
✘ 2. Connaught Place
✘ 3. India Gate
✔ 4. Vijay Chowk

Question ID : **264330164811**
Option 1 ID : **264330646374**
Option 2 ID : **264330646373**
Option 3 ID : **264330646371**
Option 4 ID : **264330646372**
Status : **Answered**
Chosen Option : **4**

Adda247 GET IT ON Google Play

Q.40 **Soparrkar and the logo of his worldwide initiative 'Dance for a Cause' are being printed on an official postage stamp issued by the _____ government.**

Ans
✗ 1. Bangladesh
✗ 2. Sri Lanka
✓ 3. Bhutan
✗ 4. Nepal

Question ID : **26433054506**
Option 1 ID : **264330213010**
Option 2 ID : **264330213011**
Option 3 ID : **264330213009**
Option 4 ID : **264330213008**
Status : **Not Answered**
Chosen Option : **--**

Q.41 **Who among the following Bahmani sultans transferred his capital from Gulbarga to Bidar?**

Ans
✗ 1. Humayun
✗ 2. Mujahid Shah
✓ 3. Ahmad Shah
✗ 4. Firuz Shah

Question ID : **264330109015**
Option 1 ID : **264330428340**
Option 2 ID : **264330428338**
Option 3 ID : **264330428339**
Option 4 ID : **264330428337**
Status : **Not Answered**
Chosen Option : **--**

Q.42 **In which of the following cases the Supreme Court, while laying out the 'basic structure' of the Constitution held that the democratic character of the polity was an essential component of the 'basic structure'?**

Ans
✗ 1. Sajjan Singh vs State of Rajasthan
✓ 2. Kesavananda Bharati vs State of Kerala
✗ 3. Romesh Thappar vs State of Madras
✗ 4. A K Gopalan vs State of Madras

Question ID : **264330145273**
Option 1 ID : **264330569350**
Option 2 ID : **264330569347**
Option 3 ID : **264330569349**
Option 4 ID : **264330569348**
Status : **Answered**
Chosen Option : **2**

Adda247 GET IT ON Google Play

Q.43 **In 2015, the eminent danseuse and _____ exponent, Padma Subrahmanyam was selected for Kerala's prestigious choreography award 'Nishagandhi Puraskaram' instituted by the state tourism department.**

Ans
✗ 1. Kathakali
✗ 2. Sattriya
✓ 3. Bharatanatyam
✗ 4. Kuchipudi

Question ID : **26433054509**
Option 1 ID : **264330213021**
Option 2 ID : **264330213023**
Option 3 ID : **264330213022**
Option 4 ID : **264330213020**
Status : **Answered**
Chosen Option : **1**

Q.44 **What do you call the fluid matrix filling in the cell?**

Ans
✗ 1. Ribosome
✗ 2. Plasmid
✓ 3. Cytoplasm
✗ 4. Golgi bodies

Question ID : **26433064758**
Option 1 ID : **264330253624**
Option 2 ID : **264330253627**
Option 3 ID : **264330253626**
Option 4 ID : **264330253625**
Status : **Answered**
Chosen Option : **1**

Q.45 **'A Grain Of Sand In The Hourglass of Time' is an autobiography of which Indian politician?**

Ans
✗ 1. IK Gujral
✓ 2. Arjun Singh
✗ 3. Manmohan Singh
✗ 4. LK Advani

Question ID : **264330145177**
Option 1 ID : **264330568965**
Option 2 ID : **264330568964**
Option 3 ID : **264330568966**
Option 4 ID : **264330568963**
Status : **Answered**
Chosen Option : **2**

Adda247 GET IT ON Google Play

Q.46 Which odourless, colourless, tasteless and chemically unreactive gas was invented by Daniel Rutherford in 1772 and was independently isolated at the same time by CW Scheele and H Cavendish?

Ans
✔ 1. Nitrogen
✘ 2. Argon
✘ 3. Fluorine
✘ 4. Oxygen

Question ID : **264330110057**
Option 1 ID : **264330432505**
Option 2 ID : **264330432508**
Option 3 ID : **264330432506**
Option 4 ID : **264330432507**
Status : **Answered**
Chosen Option : **2**

Q.47 _____ 2005 is referred to as the 'Right to Work' as it guaranteed 100 days of employment in a year by the Indian Government to people who are in need of and who are able to do work.

Ans
✘ 1. Mahatma Gandhi Regional Employment Guarantee Act
✘ 2. Mahatma Gandhi Rural Employment Act
✔ 3. Mahatma Gandhi National Rural Employment Guarantee Act
✘ 4. Mohan Gandhi Regional Guarantee Act

Question ID : **264330163259**
Option 1 ID : **264330640350**
Option 2 ID : **264330640349**
Option 3 ID : **264330640347**
Option 4 ID : **264330640348**
Status : **Answered**
Chosen Option : **3**

Q.48 In which year did Albert Einstein predict a new state of matter, the Bose-Einstein condensate (BEC), based on a quantum formulation by the Indian physicist Satyendra Nath Bose?

Ans
✘ 1. 1919
✘ 2. 1935
✔ 3. 1924
✘ 4. 1930

Question ID : **264330145219**
Option 1 ID : **264330569131**
Option 2 ID : **264330569134**
Option 3 ID : **264330569132**
Option 4 ID : **264330569133**
Status : **Answered**
Chosen Option : **3**

Adda247 GET IT ON Google Play

Q.49 The main function of centriole is:

Ans
1. to help plant cell for multiplication
2. to help cell division in animal cell
3. to maintain rigidity in plant cell
4. to maintain mineral composition in bacterial cell

Question ID : **26433082209**
Option 1 ID : **264330322672**
Option 2 ID : **264330322669**
Option 3 ID : **264330322671**
Option 4 ID : **264330322670**
Status : **Not Answered**
Chosen Option : **--**

Q.50 How many planets are terrestrial planets?

Ans
1. 3
2. 6
3. 4
4. 5

Question ID : **264330113351**
Option 1 ID : **264330445489**
Option 2 ID : **264330445492**
Option 3 ID : **264330445490**
Option 4 ID : **264330445491**
Status : **Answered**
Chosen Option : **3**

Section : **Quantitative Aptitude**

Q.1 The total surface area of a square-based right pyramid is 1536 m^2, of which 37.5% is the area of the base of the pyramid. What is the volume (in m^3) of this pyramid?

Ans
1. 3048
2. 3072
3. 3144
4. 3108

Question ID : **264330122882**
Option 1 ID : **264330481596**
Option 2 ID : **264330481598**
Option 3 ID : **264330481597**
Option 4 ID : **264330481595**
Status : **Not Answered**
Chosen Option : **--**

Adda247 GET IT ON Google Play

Q.2 If $\sin A + \sin^2 A = 1$, then the value of $\cos^4 A + \cos^6 A$ is:

Ans
- ✗ 1. cos A
- ✓ 2. sin A
- ✗ 3. 1
- ✗ 4. 0

Question ID : **264330157757**
Option 1 ID : **264330618388**
Option 2 ID : **264330618387**
Option 3 ID : **264330618389**
Option 4 ID : **264330618390**
Status : **Not Answered**
Chosen Option : **--**

Q.3 The radius of a circle is 1.75 cm. What is the circumference of the circle?

$(\text{Take } \pi = \frac{22}{7})$

Ans
- ✗ 1. 5.5 cm
- ✓ 2. 11 cm
- ✗ 3. 9.63 cm
- ✗ 4. 22 cm

Question ID : **264330165442**
Option 1 ID : **264330648848**
Option 2 ID : **264330648847**
Option 3 ID : **264330648850**
Option 4 ID : **264330648849**
Status : **Answered**
Chosen Option : **2**

Q.4 Let the HCF of m and n be 'a' and let n = ab, LCM of m and n is given by:

Ans
- ✓ 1. bm
- ✗ 2. am
- ✗ 3. ab
- ✗ 4. mn

Question ID : **264330145031**
Option 1 ID : **264330568380**
Option 2 ID : **264330568379**
Option 3 ID : **264330568381**
Option 4 ID : **264330568382**
Status : **Answered**
Chosen Option : **2**

Adda247 GET IT ON Google Play

Q.5

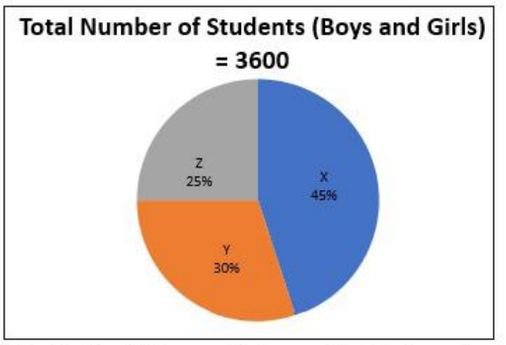

Study the given pie-chart and answer the question that follows.
The pie-chart shows the number of students (boys and girls) studying in standard 10 of various schools (X, Y, Z in the year 2022).

What is the difference between the total number of students (boys and girls) in school Y and Z together and the total number of students (boys and girls) in school X and Y together?

Ans
✔ 1. 720
✘ 2. 840
✘ 3. 780
✘ 4. 820

Question ID : **264330158277**
Option 1 ID : **264330620470**
Option 2 ID : **264330620467**
Option 3 ID : **264330620469**
Option 4 ID : **264330620468**
Status : **Answered**
Chosen Option : **1**

Q.6 The radius of the base of a right circular cone is 5 cm. Its slant height is 13 cm.
What is its volume (in cm^3, rounded off to 1 decimal place)? (Take $\pi = \frac{22}{7}$)

Ans
✘ 1. 328.6
✘ 2. 323.4
✔ 3. 314.3
✘ 4. 340.5

Question ID : **264330145116**
Option 1 ID : **264330568720**
Option 2 ID : **264330568721**
Option 3 ID : **264330568722**
Option 4 ID : **264330568719**
Status : **Answered**
Chosen Option : **3**

Adda247 GET IT ON Google Play

Q.7 **A sum of money was invested at 10% interest per year, compounded half-yearly, for 18 months. If the amount payable on maturity was ₹64,827, what was the sum invested?**

Ans
1. ₹55,600
2. ₹56,000 ✔
3. ₹56,800
4. ₹56,500

Question ID : **264330145055**
Option 1 ID : **264330568476**
Option 2 ID : **264330568475**
Option 3 ID : **264330568478**
Option 4 ID : **264330568477**
Status : **Answered**
Chosen Option : **2**

Q.8 **Let C be a circle with centre O and radius 5 cm. Let PQ be a tangent to the circle and A be the point of tangency. Let B be a point on PQ such that the length of AB is 12 cm. If the line joining O and B intersects the circle at R, find the length of BR (in cm).**

Ans
1. 2
2. 13
3. 6
4. 8 ✔

Question ID : **264330165413**
Option 1 ID : **264330648731**
Option 2 ID : **264330648732**
Option 3 ID : **264330648734**
Option 4 ID : **264330648733**
Status : **Answered**
Chosen Option : **4**

Q.9 The value of $1\frac{2}{5} - \left[3\frac{3}{4} \div \left\{1\frac{1}{4} \div \frac{1}{2}\left(1\frac{1}{2} \times 3\frac{1}{3} \div 1\frac{1}{3}\right)\right\}\right]$ is:

Ans
1. 3
2. 0
3. 2
4. 1 ✔

Question ID : **264330165154**
Option 1 ID : **264330647718**
Option 2 ID : **264330647717**
Option 3 ID : **264330647715**
Option 4 ID : **264330647716**
Status : **Answered**
Chosen Option : **4**

Q.10 When A alone does a piece of work, he takes 25 days more than the time taken by A and B to do the work together. On the other hand, B alone takes 16 days more than the time taken by A and B to do the work together. How many days will A and B, working together, take to do the work?

Ans
1. 24
2. 20
3. 23
4. 22

Question ID : **264330131527**
Option 1 ID : **264330515211**
Option 2 ID : **264330515214**
Option 3 ID : **264330515212**
Option 4 ID : **264330515213**
Status : **Answered**
Chosen Option : **2**

Q.11 In what proportion should a grocer mix wheat at ₹12 per kg and ₹25 per kg so as to make a mixture of worth ₹20 per kg?

Ans
1. 8 : 3
2. 3 : 5
3. 5 : 8
4. 5 : 7

Question ID : **264330104488**
Option 1 ID : **264330410255**
Option 2 ID : **264330410253**
Option 3 ID : **264330410254**
Option 4 ID : **264330410256**
Status : **Answered**
Chosen Option : **3**

Q.12 Find the mean proportional between 32 and 162.

Ans
1. 99
2. 65
3. 72
4. 97

Question ID : **264330103970**
Option 1 ID : **264330408184**
Option 2 ID : **264330408182**
Option 3 ID : **264330408183**
Option 4 ID : **264330408181**
Status : **Answered**
Chosen Option : **3**

Adda247 GET IT ON Google Play

Q.13 Rakhi purchased a basket, a wallet and a belt. She got discounts of 5%, 8% and 10% on the basket, the wallet and the belt, respectively, on their respective marked prices of ₹80, ₹150 and ₹350. How much amount (in ₹) did she pay in total?

Ans
✔ 1. 529
✘ 2. 51
✘ 3. 580
✘ 4. 519

Question ID : **264330105972**
Option 1 ID : **264330416192**
Option 2 ID : **264330416190**
Option 3 ID : **264330416189**
Option 4 ID : **264330416191**
Status : **Answered**
Chosen Option : **1**

Q.14 In ΔABC, ∠B = 90° and AB : BC = 1 : 2. The value of cos A + tan C is:

Ans
✘ 1. $\frac{5+\sqrt{5}}{2\sqrt{5}}$
✘ 2. $\frac{1+\sqrt{5}}{2\sqrt{5}}$
✘ 3. $\frac{2\sqrt{5}}{2+\sqrt{5}}$
✔ 4. $\frac{2+\sqrt{5}}{2\sqrt{5}}$

Question ID : **264330145131**
Option 1 ID : **264330568780**
Option 2 ID : **264330568781**
Option 3 ID : **264330568779**
Option 4 ID : **264330568782**
Status : **Not Answered**
Chosen Option : **--**

Q.15 The product of two numbers is 20000. If their LCM is 800, then what is their HCF?

Ans
✔ 1. 25
✘ 2. 30
✘ 3. 35
✘ 4. 20

Question ID : **26433073069**
Option 1 ID : **264330286470**
Option 2 ID : **264330286469**
Option 3 ID : **264330286471**
Option 4 ID : **264330286468**
Status : **Answered**
Chosen Option : **4**

Q.16 If $a + \frac{1}{a} = 3$, then the value of $a^4 + \frac{1}{a^4}$ is:

Ans
1. 48
2. 81
3. 27
4. 47 ✔

Question ID : **264330157776**
Option 1 ID : **264330618464**
Option 2 ID : **264330618463**
Option 3 ID : **264330618466**
Option 4 ID : **264330618465**
Status : **Answered**
Chosen Option : **4**

Q.17

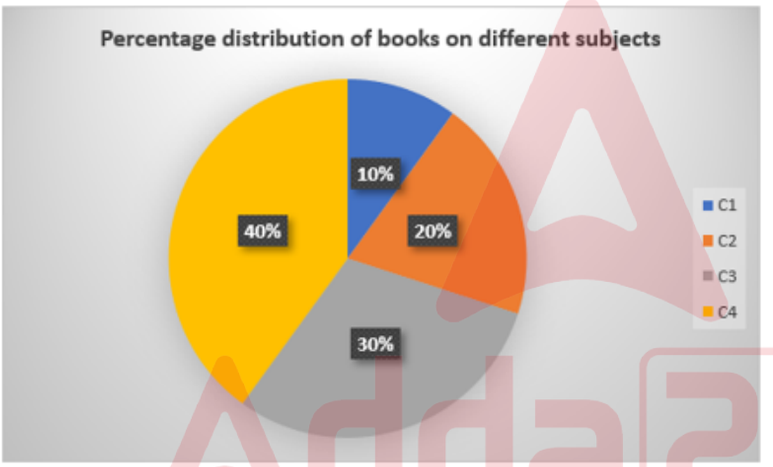

Study the given graph and answer the question that follows.
The given graph represents the percentage of books on different subjects that a person has in his library.

If the total number of books is 60, then what is the ratio of the number of books on subject C1 to the average number of books per subject?

Ans
1. 3 : 7
2. 2 : 3
3. 3 : 5
4. 2 : 5 ✔

Question ID : **264330157066**
Option 1 ID : **264330615638**
Option 2 ID : **264330615636**
Option 3 ID : **264330615637**
Option 4 ID : **264330615635**
Status : **Answered**
Chosen Option : **2**

Q.18 Find the value of $\frac{\cos 37^\circ}{\sin 53^\circ} - \cos 47^\circ \operatorname{cosec} 43^\circ$.

Ans
✔ 1. 0
✘ 2. −1
✘ 3. 2
✘ 4. 1

Question ID : **264330158293**
Option 1 ID : **264330620533**
Option 2 ID : **264330620534**
Option 3 ID : **264330620531**
Option 4 ID : **264330620532**
Status : **Not Answered**
Chosen Option : **--**

Q.19 **The volume of a sphere is given by 130977 cm^3. Its surface area (in cm^2) is:**

Ans
✘ 1. 16847
✔ 2. 12474
✘ 3. 17424
✘ 4. 14274

Question ID : **264330145111**
Option 1 ID : **264330568701**
Option 2 ID : **264330568702**
Option 3 ID : **264330568700**
Option 4 ID : **264330568699**
Status : **Answered**
Chosen Option : **2**

Q.20 **The speed of a boat in standing water is 6 km/h and the speed of the stream is 2.5 km/h. A man rows to a place at a distance of 59.5 kilometres and comes back to the starting point. The total time taken by him is:**

Ans
✘ 1. 16 hours
✔ 2. 24 hours
✘ 3. 22 hours
✘ 4. 18 hours

Question ID : **264330103627**
Option 1 ID : **264330406813**
Option 2 ID : **264330406816**
Option 3 ID : **264330406815**
Option 4 ID : **264330406814**
Status : **Answered**
Chosen Option : **2**

Adda247 GET IT ON Google Play

Q.21 **The table below shows the number of students commuting to school by different modes of transport:**

Modes of transport	School bus	Bicycle	Walking	Other vehicles
No. of boys	80	280	130	200
No. of girls	140	190	90	250

Which mode of transport is used by maximum number of students?

Ans
✔ 1. Bicycle
✘ 2. Walking
✘ 3. Other vehicles
✘ 4. School bus

Question ID : **264330165073**
Option 1 ID : **264330647420**
Option 2 ID : **264330647421**
Option 3 ID : **264330647422**
Option 4 ID : **264330647419**
Status : **Answered**
Chosen Option : **1**

Q.22 **A boat covers a distance of 72 km downstream in 6 hours, while it takes 12 hours to cover the same distance upstream. What is the speed of the boat in still water?**

Ans
✘ 1. 6 km/h
✔ 2. 9 km/h
✘ 3. 10 km/h
✘ 4. 8 km/h

Question ID : **264330145097**
Option 1 ID : **264330568644**
Option 2 ID : **264330568646**
Option 3 ID : **264330568645**
Option 4 ID : **264330568643**
Status : **Answered**
Chosen Option : **2**

Q.23

Simplify: $5\frac{1}{3}-\left\{4\frac{1}{3}+\left(3\frac{1}{3}\div\overline{2\frac{1}{3}-\frac{1}{3}}\right)\right\}$

Ans
✘ 1. $\frac{2}{3}$
✘ 2. $\frac{1}{3}$
✘ 3. $-\frac{1}{3}$
✔ 4. $-\frac{2}{3}$

Question ID : **26433074218**
Option 1 ID : **264330290993**
Option 2 ID : **264330290995**
Option 3 ID : **264330290994**
Option 4 ID : **264330290992**
Status : **Answered**
Chosen Option : **4**

Q.24 Simplify $\frac{1-\frac{3}{7}\div\frac{9}{49}\times\frac{3}{14}}{1+\frac{3}{5}\div\frac{1}{25}\times\frac{1}{30}}$.

Ans

✗ 1. $\frac{1}{7}$

✗ 2. $\frac{1}{6}$

✓ 3. $\frac{1}{3}$

✗ 4. $\frac{1}{5}$

Question ID : **26433074445**
Option 1 ID : **264330291869**
Option 2 ID : **264330291870**
Option 3 ID : **264330291871**
Option 4 ID : **264330291868**
Status : **Answered**
Chosen Option : **3**

Q.25 **In an election between two candidates, 80% of the voters cast their votes, out of which 5% votes were declared invalid. A candidate got 9500 votes which were 80% of the valid votes. Find the total number of voters enrolled in that election.**

Ans

✗ 1. 14780

✗ 2. 15100

✓ 3. 15625

✗ 4. 16100

Question ID : **264330158382**
Option 1 ID : **264330620887**
Option 2 ID : **264330620888**
Option 3 ID : **264330620889**
Option 4 ID : **264330620890**
Status : **Answered**
Chosen Option : **4**

Q.26 **An inlet pipe can fill an empty tank in 3.6 hours, while an outlet pipe can drain a completely-filled tank in 6.3 hours. If both the pipes are opened simultaneously when the tank is empty, in how many hours will the tank get completely filled?**

Ans

✗ 1. 9.0

✓ 2. 8.4

✗ 3. 8.1

✗ 4. 8.7

Question ID : **264330103286**
Option 1 ID : **264330405452**
Option 2 ID : **264330405450**
Option 3 ID : **264330405449**
Option 4 ID : **264330405451**
Status : **Answered**
Chosen Option : **2**

Adda247 GET IT ON Google Play

Q.27 **Avi sold a house to Bhargav at a gain of 10% and Bhargav sold it to Chetan at a gain of 20%. If Chetan paid ₹2,64,00,000 for it, then at what price must Avi have purchased it?**

Ans
✔ 1. ₹2,00,00,000
✘ 2. ₹2,30,00,000
✘ 3. ₹2,50,00,000
✘ 4. ₹1,75,00,000

Question ID : **264330126573**
Option 1 ID : **264330495967**
Option 2 ID : **264330495966**
Option 3 ID : **264330495964**
Option 4 ID : **264330495965**
Status : **Answered**
Chosen Option : **1**

Q.28

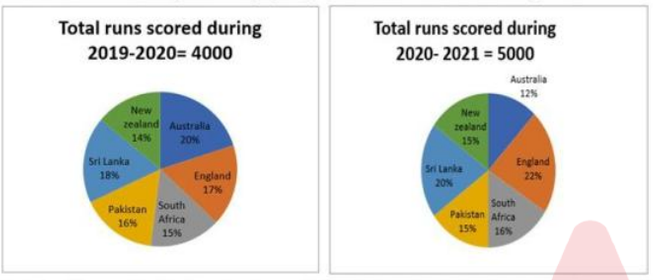

The pie chart 1 given below shows the runs scored by a player against 6 different countries during 2019-2020. Pie chart 2 shows the runs scored by the same player against the same 6 countries during 2020-2021.

Find the difference between the total runs scored against New Zealand and Pakistan during 2019-2020 and the total runs scored against Sri Lanka and Pakistan during 2020-2021.

Ans
✘ 1. 500
✘ 2. 600
✘ 3. 650
✔ 4. 550

Question ID : **264330158400**
Option 1 ID : **264330620960**
Option 2 ID : **264330620961**
Option 3 ID : **264330620962**
Option 4 ID : **264330620959**
Status : **Answered**
Chosen Option : **4**

Q.29 Find the total surface area of a sphere whose volume is $\frac{256}{3}\pi\ cm^3$.

Ans
✘ 1. $48\ \pi\ cm^2$
✔ 2. $64\ \pi\ cm^2$
✘ 3. $38\ \pi\ cm^2$
✘ 4. $56\ \pi\ cm^2$

Question ID : **264330103635**
Option 1 ID : **264330406847**
Option 2 ID : **264330406845**
Option 3 ID : **264330406848**
Option 4 ID : **264330406846**
Status : **Answered**
Chosen Option : **2**

Adda247 GET IT ON Google Play

Q.30 **If k(tan 45° sin 60°) = cos 60 ° cot 30 ° , then the value of k is:**

Ans
✔ 1. 1
✘ 2. 2
✘ 3. $\frac{1}{\sqrt{3}}$
✘ 4. $\sqrt{3}$

Question ID : **264330157746**
Option 1 ID : **264330618343**
Option 2 ID : **264330618346**
Option 3 ID : **264330618345**
Option 4 ID : **264330618344**
Status : **Not Answered**
Chosen Option : **--**

Q.31 **An inspector is 288 metres behind a thief. The inspector runs 42 metres and the thief runs 30 metres in a minute. In how much time will the inspector catch the thief?**

Ans
✔ 1. 24 minutes
✘ 2. 19 minutes
✘ 3. 21 minutes
✘ 4. 20 minutes

Question ID : **264330145067**
Option 1 ID : **264330568526**
Option 2 ID : **264330568523**
Option 3 ID : **264330568524**
Option 4 ID : **264330568525**
Status : **Answered**
Chosen Option : **1**

Q.32 **Three boys, on an average, are 25 years old, and their age are in the ratio of 3 : 5 : 7. What is the age of youngest boy'?**

Ans
✘ 1. 24 years
✘ 2. 21 years
✘ 3. 12 years
✔ 4. 15 years

Question ID : **264330145048**
Option 1 ID : **264330568450**
Option 2 ID : **264330568449**
Option 3 ID : **264330568447**
Option 4 ID : **264330568448**
Status : **Answered**
Chosen Option : **4**

Adda247 GET IT ON Google Play

Q.33 Two numbers are in the ratio 12:7. If their HCF is 25, find the numbers.

Ans
1. 225, 135
2. 300, 175
3. 300, 50
4. 175, 120

Question ID : **264330102309**
Option 1 ID : **264330401701**
Option 2 ID : **264330401704**
Option 3 ID : **264330401703**
Option 4 ID : **264330401702**
Status : **Answered**
Chosen Option : **2**

Q.34 A dealer sells his goods at 10% loss on the cost price but uses 25% less weight. What is his profit percentage?

Ans
1. 35%
2. 20%
3. 25%
4. 15%

Question ID : **264330102345**
Option 1 ID : **264330401847**
Option 2 ID : **264330401845**
Option 3 ID : **264330401848**
Option 4 ID : **264330401846**
Status : **Answered**
Chosen Option : **2**

Q.35 A and B undertake a project worth ₹36,000. A alone can do the work in 25 days. They worked together for 5 days. For the next five days, B worked alone. After that, A substituted B and completed the remaining work in 5 days. The share of A in the earnings is:

Ans
1. ₹14,400
2. ₹21,400
3. ₹14,600
4. ₹21,600

Question ID : **26433087395**
Option 1 ID : **264330343217**
Option 2 ID : **264330343220**
Option 3 ID : **264330343219**
Option 4 ID : **264330343218**
Status : **Answered**
Chosen Option : **4**

Adda247 GET IT ON Google Play

Q.36 **A shopkeeper has a sale of ₹5,445, ₹5,937, ₹5,865 and ₹6,562 for 4 consecutive days. If he gets an average sale of ₹6,050 for 5 days, then his sale on the fifth day is:**

Ans
✗ 1. ₹6,131
✗ 2. ₹6,341
✓ 3. ₹6,441
✗ 4. ₹6,231

Question ID : **264330165479**
Option 1 ID : **264330648995**
Option 2 ID : **264330648997**
Option 3 ID : **264330648998**
Option 4 ID : **264330648996**
Status : **Answered**
Chosen Option : **3**

Q.37 **Study the given table and answer the question that follows.**
The data given in the table is for the month of December 2022.

Company	Total number of employees	Number of female employees
P	4560	2210
Q	4258	1650
R	3052	1280
S	4350	1920

What is the difference between the number of male employees in company P and that in company R?

Ans
✗ 1. 592
✓ 2. 578
✗ 3. 605
✗ 4. 580

Question ID : **264330165502**
Option 1 ID : **264330649089**
Option 2 ID : **264330649087**
Option 3 ID : **264330649090**
Option 4 ID : **264330649088**
Status : **Answered**
Chosen Option : **2**

Q.38 The following table shows the mobile-addicted population of four different cities Hyderabad, Mumbai, Chennai, and Pune, and the ratio of males to females among them.

City	Mobile-Addicted population	Male : Female
Hyderabad	2,20,000	7 : 8
Mumbai	3,50,000	12 : 13
Chennai	2,00,000	11 : 9
Pune	1,50,000	9 : 11

Find the total number of addicted males in Chennai.

Ans
✓ 1. 1,10,000
✗ 2. 80,000
✗ 3. 1,00,000
✗ 4. 1,20,000

Question ID : **264330167242**
Option 1 ID : **264330655964**
Option 2 ID : **264330655966**
Option 3 ID : **264330655963**
Option 4 ID : **264330655965**
Status : **Answered**
Chosen Option : **1**

Adda247 GET IT ON Google Play

Q.39 **A company is manufacturing boxes of three types – plastic, wood and glass. The ratio of the numbers of plastic, wood and glass boxes is 2 : 3 : 5. The difference between the numbers of wood and glass boxes is 144. If the number of plastic boxes is increased by 25%, then what will be the number of plastic boxes now?**

Ans
✗ 1. 144
✗ 2. 360
✗ 3. 216
✓ 4. 180

Question ID : **264330103318**
Option 1 ID : **264330405577**
Option 2 ID : **264330405580**
Option 3 ID : **264330405579**
Option 4 ID : **264330405578**
Status : **Answered**
Chosen Option : **4**

Q.40 The fraction equivalent to $\frac{1}{5}\%$ is:

Ans
✗ 1. $\frac{1}{125}$
✗ 2. $\frac{1}{200}$
✗ 3. $\frac{1}{40}$
✓ 4. $\frac{1}{500}$

Question ID : **264330145076**
Option 1 ID : **264330568560**
Option 2 ID : **264330568561**
Option 3 ID : **264330568559**
Option 4 ID : **264330568562**
Status : **Answered**
Chosen Option : **4**

Q.41 **After deducing a commission of 20%, a DVD set costs ₹9,080. Its marked price is:**

Ans
✗ 1. ₹11,200
✓ 2. ₹11,350
✗ 3. ₹10,000
✗ 4. ₹10,100

Question ID : **264330130930**
Option 1 ID : **264330512832**
Option 2 ID : **264330512834**
Option 3 ID : **264330512831**
Option 4 ID : **264330512833**
Status : **Answered**
Chosen Option : **2**

Q.42 Anandi bought a smart watch from an electronic store for Rs.4,400. Since she had less money, she paid Rs.2,000 for down payment and the shopkeeper offered her an alternative to pay Rs.2,440 after 1 month. Find the rate of interest being charged at simple interest by the shopkeeper in this instalment option?

Ans
✔ 1. 20%
✘ 2. 10%
✘ 3. 22%
✘ 4. 15%

Question ID : **26433063338**
Option 1 ID : **264330248005**
Option 2 ID : **264330248006**
Option 3 ID : **264330248007**
Option 4 ID : **264330248004**
Status : **Answered**
Chosen Option : **1**

Q.43 PQR is a triangle. The bisectors of the internal angle ∠Q and external angle ∠R intersect at S. If ∠QSR = 40°, then ∠P is:

Ans
✘ 1. 40°
✘ 2. 60°
✔ 3. 80°
✘ 4. 30°

Question ID : **264330165660**
Option 1 ID : **264330649720**
Option 2 ID : **264330649721**
Option 3 ID : **264330649722**
Option 4 ID : **264330649719**
Status : **Answered**
Chosen Option : **3**

Q.44 If $x^4 + y^4 = x^2y^2$, then the value of $x^6 + y^6$ is:

Ans
✘ 1. 2
✔ 2. 0
✘ 3. 1
✘ 4. 3

Question ID : **264330157762**
Option 1 ID : **264330618409**
Option 2 ID : **264330618407**
Option 3 ID : **264330618408**
Option 4 ID : **264330618410**
Status : **Answered**
Chosen Option : **1**

Adda247 GET IT ON Google Play

Q.45 The given table shows the number of students from 4 schools during 2022-2023.

Schools	Total no. of students	Boys	Girls
A	2060	1339	721
B	1880	1034	846
C	2200	990	1210
D	1680	924	756

What is the percentage of girls in school B?

Ans
✗ 1. 65%
✓ 2. 45%
✗ 3. 60%
✗ 4. 55%

Question ID : **264330165489**
Option 1 ID : **264330649038**
Option 2 ID : **264330649035**
Option 3 ID : **264330649037**
Option 4 ID : **264330649036**
Status : **Answered**
Chosen Option : **2**

Q.46 E, F, G, and H are four points lying on the circumference of a circle to make a cyclic quadrilateral. If ∠FGH = 57°, then what will be the measure of the ∠HEF?

Ans
✗ 1. 33°
✓ 2. 123°
✗ 3. 93°
✗ 4. 143°

Question ID : **264330165694**
Option 1 ID : **264330649855**
Option 2 ID : **264330649857**
Option 3 ID : **264330649856**
Option 4 ID : **264330649858**
Status : **Answered**
Chosen Option : **2**

Q.47 The square root of $(\frac{1}{4}) \times (\frac{1}{9}) \times (\frac{1}{25}) \times (\frac{1}{49}) \div (\frac{36}{121})$ is:

Ans
✓ 1. $\frac{11}{1260}$
✗ 2. $\frac{1260}{11}$
✗ 3. $\frac{11}{12.60}$
✗ 4. $\frac{1}{1260}$

Question ID : **26433063987**
Option 1 ID : **264330250540**
Option 2 ID : **264330250542**
Option 3 ID : **264330250543**
Option 4 ID : **264330250541**
Status : **Answered**
Chosen Option : **1**

Adda247 GET IT ON Google Play

Q.48 **If the radius of a hemispherical balloon increases from 4 cm to 7 cm as air is pumped into it, find the ratio of the surface area of the new balloon to its original.**

Ans
✗ 1. 16 : 21
✓ 2. 49 : 16
✗ 3. 20 : 49
✗ 4. 21 : 12

Question ID : **264330103638**
Option 1 ID : **264330406860**
Option 2 ID : **264330406857**
Option 3 ID : **264330406859**
Option 4 ID : **264330406858**
Status : **Answered**
Chosen Option : **2**

Q.49 The sales of batteries (in lakhs) manufactured by a company over the years are shown in the given table.

YEAR	TYPES OF BATTERIES					
	4AH	7AH	32AH	35AH	55AH	Total
1992	75	144	114	102	108	543
1993	90	126	102	84	126	528
1994	96	114	75	105	135	525
1995	105	90	150	90	75	510
1996	90	75	135	75	90	465
1997	105	60	165	45	120	495
1998	115	85	160	100	145	605

Which type of battery had the highest total sales over the last seven years?

Ans
✓ 1. 32 AH
✗ 2. 35 AH
✗ 3. 4 AH
✗ 4. 55 AH

Question ID : **264330145025**
Option 1 ID : **264330568356**
Option 2 ID : **264330568357**
Option 3 ID : **264330568355**
Option 4 ID : **264330568358**
Status : **Answered**
Chosen Option : **1**

Adda247 GET IT ON Google Play

Q.50 **Study the given table and answer the question that follows.**
The table shows the number of students studying in 6 different classes of 6 different schools.

Schools	V	VI	VII	VIII	IX	X
P	152	160	145	156	147	144
Q	148	166	150	155	157	143
R	161	152	140	145	143	165
S	159	142	149	140	142	168
T	147	144	158	163	154	150
U	150	160	162	160	160	140
Total	917	924	904	919	903	910

Which class has the maximum number of students from all schools together?

Ans
✗ 1. X
✗ 2. VII
✓ 3. VI
✗ 4. V

Question ID : **264330157724**
Option 1 ID : **264330618258**
Option 2 ID : **264330618257**
Option 3 ID : **264330618256**
Option 4 ID : **264330618255**
Status : **Answered**
Chosen Option : **3**

Section : **English Comprehension**

Q.1 **Select the most appropriate synonym of the given word.**

Spontaneous

Ans
✗ 1. Attractive
✗ 2. Exhaustive
✓ 3. Instinctive
✗ 4. Acquisitive

Question ID : **264330163330**
Option 1 ID : **264330640622**
Option 2 ID : **264330640621**
Option 3 ID : **264330640619**
Option 4 ID : **264330640620**
Status : **Answered**
Chosen Option : **3**

Q.2 **Some words in the following sentence have been underlined and given as options.**
Select the option that contains a spelling error.
The <u>rolling</u> waves on the <u>beach</u> were so <u>trainquil</u> and <u>soothing</u>.

Ans
✗ 1. beach
✓ 2. trainquil
✗ 3. soothing
✗ 4. rolling

Question ID : **264330121270**
Option 1 ID : **264330475284**
Option 2 ID : **264330475285**
Option 3 ID : **264330475286**
Option 4 ID : **264330475283**
Status : **Answered**
Chosen Option : **2**

Adda247 GET IT ON Google Play

Q.3 **Parts of the following sentence have been given as options. Select the option that contains an error.**
Rani was extreme upset with her results this year.

Ans
✔ 1. extreme upset
✘ 2. this year
✘ 3. with her results
✘ 4. Rani was

Question ID : **264330134123**
Option 1 ID : **264330525516**
Option 2 ID : **264330525518**
Option 3 ID : **264330525517**
Option 4 ID : **264330525515**
Status : **Answered**
Chosen Option : **1**

Q.4 **Four words have been underlined in the given sentence of which one word has a spelling error. Identify the incorrectly spelt word.**
The tiger thrshed (A) against his chains (B) in the cage at the circus (C) but nobody paid him any heed (D).

Ans
✔ 1. thrshed
✘ 2. circus
✘ 3. chains
✘ 4. heed

Question ID : **264330122806**
Option 1 ID : **264330481291**
Option 2 ID : **264330481293**
Option 3 ID : **264330481292**
Option 4 ID : **264330481294**
Status : **Answered**
Chosen Option : **1**

Q.5 **Select the most appropriate meaning of the underlined idiom.**

We've sent a very strong protest letter. That should make them sit up and take notice.

Ans
✘ 1. Follow
✘ 2. Attend
✘ 3. Observe
✔ 4. Consider

Question ID : **26433099070**
Option 1 ID : **264330388916**
Option 2 ID : **264330388915**
Option 3 ID : **264330388913**
Option 4 ID : **264330388914**
Status : **Answered**
Chosen Option : **4**

Adda247 GET IT ON Google Play

Q.6 **Select the most appropriate ANTONYM of the given word.**

Defunct

Ans
1. Stoicism
2. Extant
3. Convoluted
4. Redundant

Question ID : **264330163400**
Option 1 ID : **264330640881**
Option 2 ID : **264330640882**
Option 3 ID : **264330640880**
Option 4 ID : **264330640879**
Status : **Answered**
Chosen Option : **1**

Q.7 **You are preparing a speech for the upcoming function. Select a synonym for the highlighted word to make it better.**
The education system must evolve to keep pace with the rapid changes in the job market.

Ans
1. Emanate
2. Censor
3. Demolish
4. Conceal

Question ID : **264330121903**
Option 1 ID : **264330477768**
Option 2 ID : **264330477770**
Option 3 ID : **264330477767**
Option 4 ID : **264330477769**
Status : **Answered**
Chosen Option : **1**

Q.8 **Select the option that will improve the underlined part of the given sentence.**
The village Seoni is located 113 km <u>away from the capital city of MP, Bhopal</u>.

Ans
1. adjacent from city capital of MP, Bhopal
2. far from the capital city of MP, Bhopal
3. near from the city capital of MP, Bhopal
4. proximate from capital of MP, Bhopal

Question ID : **264330145290**
Option 1 ID : **264330569415**
Option 2 ID : **264330569418**
Option 3 ID : **264330569416**
Option 4 ID : **264330569417**
Status : **Answered**
Chosen Option : **2**

Adda247 GET IT ON Google Play

Q.9 Select the sentence that has a spelling error.

A- Keeping cities clean and free of germs is particularly essential for keeping their residents healthy.
B- Our health depends not just on our nutrition and personal hygeine but also on how we clean our cities and surroundings.
C- The spread of various diseases is intricately linked to the deteriorating state of public health condition.
D- The good news is that waste management, to keep cities clean, is now getting attention through the Swachh Bharat Mission.

Ans
✗ 1. The good news is that waste management, to keep cities clean, is now getting attention through the Swachh Bharat Mission.
✗ 2. The spread of various diseases is intricately linked to the deteriorating state of public health condition.
✗ 3. Keeping cities clean and free of germs is particularly essential for keeping their residents healthy.
✓ 4. Our health depends not just on our nutrition and personal hygeine but also on how we clean our cities and surroundings.

Question ID : **264330141564**
Option 1 ID : **264330554594**
Option 2 ID : **264330554593**
Option 3 ID : **264330554591**
Option 4 ID : **264330554592**
Status : **Answered**
Chosen Option : **4**

Q.10 Select the most appropriate option that can substitute the underlined word in the given sentence.
The new professor is liked by his students for his <u>amiable</u> approach.

Ans
✗ 1. simple
✗ 2. strict
✗ 3. academic
✓ 4. friendly

Question ID : **264330117217**
Option 1 ID : **264330460932**
Option 2 ID : **264330460929**
Option 3 ID : **264330460931**
Option 4 ID : **264330460930**
Status : **Answered**
Chosen Option : **4**

Q.11 Select the option that can be used as a one-word substitute for the given group of words.

Spoken or done without any previous thought or preparation

Ans
✗ 1. Inaugural
✗ 2. Maiden
✓ 3. Extempore
✗ 4. Initiative

Question ID : **26433088197**
Option 1 ID : **264330346381**
Option 2 ID : **264330346382**
Option 3 ID : **264330346384**
Option 4 ID : **264330346383**
Status : **Answered**
Chosen Option : **3**

Adda247 GET IT ON Google Play

Q.12 **Select the option that can be used as a one-word substitute for the given group of words.**

A place where coins are made

Ans
✗ 1. Trough
✗ 2. Post Office
✗ 3. Grove
✓ 4. Mint

Question ID : **26433088757**
Option 1 ID : **264330348582**
Option 2 ID : **264330348583**
Option 3 ID : **264330348581**
Option 4 ID : **264330348584**
Status : **Answered**
Chosen Option : **4**

Q.13 **Select the most appropriate ANTONYM of the given word.**
Vague

Ans
✗ 1. Elegant
✗ 2. Regal
✓ 3. Definite
✗ 4. Dwarf

Question ID : **264330164276**
Option 1 ID : **264330644329**
Option 2 ID : **264330644330**
Option 3 ID : **264330644327**
Option 4 ID : **264330644328**
Status : **Answered**
Chosen Option : **4**

Q.14 **Select the option that can be used as a one-word substitute for the given group of words.**

Something of monstrous size or power

Ans
✗ 1. Bulk
✗ 2. Amazon
✗ 3. Heavyweight
✓ 4. Behemoth

Question ID : **26433088439**
Option 1 ID : **264330347342**
Option 2 ID : **264330347341**
Option 3 ID : **264330347344**
Option 4 ID : **264330347343**
Status : **Answered**
Chosen Option : **4**

Adda247 GET IT ON Google Play

Q.15 Select the most appropriate idiomatic expression to fill in the blank.

Our Director took a meeting and asked us to express our views on _____ of the new HR policy.

Ans
✗ 1. the bandwagon
✓ 2. the pros and cons
✗ 3. the hook
✗ 4. the ups and downs

Question ID : **26433092080**
Option 1 ID : **264330361644**
Option 2 ID : **264330361641**
Option 3 ID : **264330361643**
Option 4 ID : **264330361642**
Status : **Answered**
Chosen Option : **2**

Q.16 Select the most appropriate idiom that can substitute the underlined segment in the given sentence.
He got a <u>burst of energy</u> and started digging again.

Ans
✗ 1. took bull by the horns
✗ 2. a fancy of someone
✓ 3. second wind
✗ 4. heart on the sleeve

Question ID : **264330117164**
Option 1 ID : **264330460723**
Option 2 ID : **264330460724**
Option 3 ID : **264330460721**
Option 4 ID : **264330460722**
Status : **Answered**
Chosen Option : **3**

Q.17 Select the most appropriate ANTONYM of the given word.
Brave

Ans
✗ 1. Elegant
✗ 2. Cordial
✓ 3. Cowardly
✗ 4. Courageous

Question ID : **264330164167**
Option 1 ID : **264330643922**
Option 2 ID : **264330643919**
Option 3 ID : **264330643921**
Option 4 ID : **264330643920**
Status : **Answered**
Chosen Option : **3**

Adda247 GET IT ON Google Play

Q.18 Select the most appropriate synonym of the given word.

Behold

Ans
✔ 1. Look
✘ 2. Burden
✘ 3. Fortunate
✘ 4. Predict

Question ID : **264330163370**
Option 1 ID : **264330640769**
Option 2 ID : **264330640770**
Option 3 ID : **264330640768**
Option 4 ID : **264330640767**
Status : **Answered**
Chosen Option : **2**

Q.19 Select the most appropriate option that can substitute the underlined segment in the given sentence.

A gust of wind came abruptly and our sand castle <u>toppled</u>.

Ans
✔ 1. tumbled down
✘ 2. ran after
✘ 3. turned up
✘ 4. blew out

Question ID : **26433099884**
Option 1 ID : **264330392127**
Option 2 ID : **264330392126**
Option 3 ID : **264330392128**
Option 4 ID : **264330392125**
Status : **Answered**
Chosen Option : **1**

Q.20 Parts of the following sentence have been given as options. One of them may contain an error. Select the part that contains the error from the given options. If you don't find any error, mark 'No error' as your answer.

Luckily, I managed to get a room in the college hostel, and I move in there.

Ans
✔ 1. and I move in there
✘ 2. Luckily, I managed to get a room
✘ 3. in the college hostel
✘ 4. No error

Question ID : **26433090493**
Option 1 ID : **264330355423**
Option 2 ID : **264330355421**
Option 3 ID : **264330355422**
Option 4 ID : **264330355424**
Status : **Answered**
Chosen Option : **1**

Adda247 GET IT ON Google Play

Q.21 Select the most appropriate meaning of the given idiom.
Open your heart

Ans
✗ 1. Immediately think of something
✓ 2. Share your deepest feelings
✗ 3. Feel relieved because the stress is removed
✗ 4. Could do something very easily

Question ID : **264330135999**
Option 1 ID : **264330532838**
Option 2 ID : **264330532835**
Option 3 ID : **264330532836**
Option 4 ID : **264330532837**
Status : **Answered**
Chosen Option : **2**

Q.22 Select the most appropriate one-word substitution of the given group of words.

A list of source materials that are used or consulted in the preparation of a work or that are referred to in the text.

Ans
✓ 1. Bibliography
✗ 2. Bibliophile
✗ 3. Bibliotheca
✗ 4. Bibliomemoir

Question ID : **26433090850**
Option 1 ID : **264330356810**
Option 2 ID : **264330356809**
Option 3 ID : **264330356812**
Option 4 ID : **264330356811**
Status : **Answered**
Chosen Option : **1**

Q.23 Select the most appropriate idiom to fill in the blank.

The company had some initial problems, but now it is _____.

Ans
✗ 1. flying like a rock
✗ 2. flying the nest
✗ 3. flying a kite
✓ 4. flying high

Question ID : **264330163338**
Option 1 ID : **264330640654**
Option 2 ID : **264330640653**
Option 3 ID : **264330640651**
Option 4 ID : **264330640652**
Status : **Answered**
Chosen Option : **4**

Adda247 GET IT ON Google Play

Q.24 **Select the most appropriate meaning of the given idiom.**
Burn one's bridges

Ans
✗ 1. Working very hard
✓ 2. Impossible to return to an earlier state
✗ 3. Having an overnight success
✗ 4. Attack on one's enemy

Question ID : **264330135902**
Option 1 ID : **264330532464**
Option 2 ID : **264330532463**
Option 3 ID : **264330532466**
Option 4 ID : **264330532465**
Status : **Answered**
Chosen Option : **2**

Q.25 **Select the option that can be used as a one-word substitute for the given group of words.**

An ability to do several things at the same time.

Ans
✗ 1. Indictment
✗ 2. Blasphemy
✗ 3. Unitasking
✓ 4. Multitasking

Question ID : **26433088967**
Option 1 ID : **264330349408**
Option 2 ID : **264330349407**
Option 3 ID : **264330349405**
Option 4 ID : **264330349406**
Status : **Answered**
Chosen Option : **4**

Q.26 **Select the most appropriate meaning of the underlined idiom that can be substituted in the following sentence.**

Right now, <u>my hands are full</u>.

Ans
✗ 1. My hands are filled up
✗ 2. My hands are swollen
✗ 3. I'm very tired
✓ 4. I'm very busy

Question ID : **26433094758**
Option 1 ID : **264330371865**
Option 2 ID : **264330371866**
Option 3 ID : **264330371868**
Option 4 ID : **264330371867**
Status : **Answered**
Chosen Option : **4**

Adda247 GET IT ON Google Play

Q.27 Select the INCORRECTLY spelt word.

Ans
1. Click
2. Caricature
3. Cumbersome
4. Cumolative

Question ID : **26433089392**
Option 1 ID : **264330351072**
Option 2 ID : **264330351070**
Option 3 ID : **264330351071**
Option 4 ID : **264330351069**
Status : **Answered**
Chosen Option : **2**

Q.28 Select the most appropriate ANTONYM of the given word.
Credit

Ans
1. Litigate
2. Install
3. Debit
4. Impute

Question ID : **26433096221**
Option 1 ID : **264330377640**
Option 2 ID : **264330377639**
Option 3 ID : **264330377637**
Option 4 ID : **264330377638**
Status : **Answered**
Chosen Option : **3**

Q.29 Select the most appropriate meaning of the given idiom.
Boil the ocean

Ans
1. Something very big
2. Something which gets hot gradually
3. Try to do something impossible
4. To make someone very angry

Question ID : **264330135901**
Option 1 ID : **264330532460**
Option 2 ID : **264330532461**
Option 3 ID : **264330532462**
Option 4 ID : **264330532459**
Status : **Answered**
Chosen Option : **3**

Adda247 GET IT ON Google Play

Q.30 **The following sentence has been split into four segments. Identify the segment that contains a grammatical error.**
"You look so young! / When did you completed your graduation?" / asked Rekha / to her neighbour.

Ans
✗ 1. to her neighbour
✓ 2. When did you completed your graduation?
✗ 3. asked Rekha
✗ 4. You look so young!

Question ID : **264330139157**
Option 1 ID : **264330545206**
Option 2 ID : **264330545204**
Option 3 ID : **264330545205**
Option 4 ID : **264330545203**
Status : **Answered**
Chosen Option : **2**

Q.31 **Select the correct spelling of the incorrectly spelt word.**

Diplomats believe that buraucratic delays are inevitable.

Ans
✗ 1. inivitable
✗ 2. burocratic
✗ 3. beleave
✓ 4. bureaucratic

Question ID : **26433088980**
Option 1 ID : **264330349458**
Option 2 ID : **264330349457**
Option 3 ID : **264330349460**
Option 4 ID : **264330349459**
Status : **Answered**
Chosen Option : **4**

Q.32 **Select the option that can be used as a one-word substitute for the given group of words.**

The compulsion to tell lies

Ans
✗ 1. Pyromania
✗ 2. Nymphomania
✗ 3. Megalomania
✓ 4. Mythomania

Question ID : **26433088995**
Option 1 ID : **264330349519**
Option 2 ID : **264330349520**
Option 3 ID : **264330349517**
Option 4 ID : **264330349518**
Status : **Not Answered**
Chosen Option : **--**

Adda247 GET IT ON Google Play

Q.33 **Select the most appropriate ANTONYM of the word 'hinderance' in the given sentence and choose the correct option.**

The refreshing breeze blew through the open window, bringing relief from the summer heat.

Ans
- ✗ 1. Bringing
- ✗ 2. Blew
- ✗ 3. Refreshing
- ✓ 4. Relief

Question ID : **264330163537**
Option 1 ID : **264330641405**
Option 2 ID : **264330641404**
Option 3 ID : **264330641403**
Option 4 ID : **264330641406**
Status : **Answered**
Chosen Option : **4**

Q.34 **The following sentence has been divided into parts. One of them may contain an error. Select the part that contains the error from the given options. If you don't find any error, mark 'No error' as your answer.**
Neem tastes / a little bitterly, / but is very useful.

Ans
- ✓ 1. a little bitterly
- ✗ 2. Neem tastes
- ✗ 3. but is very useful
- ✗ 4. No error

Question ID : **264330117146**
Option 1 ID : **264330460654**
Option 2 ID : **264330460653**
Option 3 ID : **264330460655**
Option 4 ID : **264330460656**
Status : **Answered**
Chosen Option : **1**

Q.35 **Select the option that can be used as a one-word substitute for the given group of words.**
Someone who pretends to have certain moral standards while secretively that person practices those very moral lapses.

Ans
- ✗ 1. Sinner
- ✗ 2. Actor
- ✗ 3. Spy
- ✓ 4. Hypocrite

Question ID : **26433088806**
Option 1 ID : **264330348778**
Option 2 ID : **264330348777**
Option 3 ID : **264330348780**
Option 4 ID : **264330348779**
Status : **Answered**
Chosen Option : **4**

Adda247 GET IT ON Google Play

Q.36 Select the most appropriate idiomatic expression to substitute for the underlined segment in the given sentence.

I had <u>to work late in the night</u> for nearly three months to write my first book.

Ans
- ✗ 1. to take a back seat
- ✓ 2. to burn the midnight oil
- ✗ 3. to blow a fuse
- ✗ 4. to look through coloured glasses

Question ID : **26433092082**
Option 1 ID : **264330361650**
Option 2 ID : **264330361652**
Option 3 ID : **264330361649**
Option 4 ID : **264330361651**
Status : **Answered**
Chosen Option : **2**

Q.37 Select the option that can be used as a one-word substitute for the given group of words.

A person who does not eat any animal product

Ans
- ✗ 1. Vegetarian
- ✗ 2. Veggie
- ✓ 3. Vegan
- ✗ 4. Non-vegetarian

Question ID : **26433088897**
Option 1 ID : **264330349133**
Option 2 ID : **264330349136**
Option 3 ID : **264330349135**
Option 4 ID : **264330349134**
Status : **Answered**
Chosen Option : **3**

Q.38 Select the most appropriate meaning of the underlined idiom.
You must <u>lie in the bed you have made</u>.

Ans
- ✓ 1. Face the unpleasant consequences of your own acts
- ✗ 2. Sleep on the bed you made yourself
- ✗ 3. Sleep in your own bed
- ✗ 4. Be contended always

Question ID : **26433098330**
Option 1 ID : **264330385975**
Option 2 ID : **264330385974**
Option 3 ID : **264330385973**
Option 4 ID : **264330385976**
Status : **Answered**
Chosen Option : **1**

Adda247 GET IT ON Google Play

Q.39 The following sentence has been split into four segments. Identify the segment that contains a grammatical error.

The postman / delivers the letters / through hand, / door to door.

Ans
- ✗ 1. The postman
- ✗ 2. delivers the letters
- ✗ 3. door to door
- ✓ 4. through hand

Question ID : **264330145282**
Option 1 ID : **264330569383**
Option 2 ID : **264330569384**
Option 3 ID : **264330569386**
Option 4 ID : **264330569385**
Status : **Answered**
Chosen Option : **4**

Q.40 Select the most appropriate ANTONYM of the given word.

Demolish

Ans
- ✗ 1. Inferior
- ✗ 2. Annihilate
- ✗ 3. Unmethodical
- ✓ 4. Fabricate

Question ID : **264330163373**
Option 1 ID : **264330640780**
Option 2 ID : **264330640781**
Option 3 ID : **264330640782**
Option 4 ID : **264330640779**
Status : **Answered**
Chosen Option : **1**

Comprehension:

In the following passage, some words have been deleted. Read the passage carefully and select the most appropriate option to fill in each blank.
It is said that everyone lives (1)_____ selling something. What you can (2)_____ from this statement is that teachers live by selling knowledge, philosophers live by selling wisdom and priests earn their living by selling spiritual comfort. Though it may be possible to measure the value of material goods in terms of money, it is extremely difficult to (3)_____ the true value of the services which people perform for us. There are times when we would (4)_____ give everything we possess to save our lives, yet we might grudge paying a surgeon a high fee for offering us precisely the same service. The (5)_____ of society are such that skills have to be paid for in the same way that goods are paid for at a shop.

SubQuestion No : 41

Q.41 Select the most appropriate option to fill in blank number 1.

Ans
- ✓ 1. by
- ✗ 2. over
- ✗ 3. of
- ✗ 4. into

Question ID : **264330163286**
Option 1 ID : **264330640448**
Option 2 ID : **264330640449**
Option 3 ID : **264330640450**
Option 4 ID : **264330640447**
Status : **Answered**
Chosen Option : **1**

Adda247 GET IT ON Google Play

Comprehension:

In the following passage, some words have been deleted. Read the passage carefully and select the most appropriate option to fill in each blank.
It is said that everyone lives (1)_____ selling something. What you can (2)_____ from this statement is that teachers live by selling knowledge, philosophers live by selling wisdom and priests earn their living by selling spiritual comfort. Though it may be possible to measure the value of material goods in terms of money, it is extremely difficult to (3)_____ the true value of the services which people perform for us. There are times when we would (4)_____ give everything we possess to save our lives, yet we might grudge paying a surgeon a high fee for offering us precisely the same service. The (5)_____ of society are such that skills have to be paid for in the same way that goods are paid for at a shop.

SubQuestion No : 42

Q.42 Select the most appropriate option to fill in blank number 2.

Ans
✗ 1. separate
✓ 2. derive
✗ 3. revive
✗ 4. choose

Question ID : **264330163287**
Option 1 ID : **264330640454**
Option 2 ID : **264330640453**
Option 3 ID : **264330640451**
Option 4 ID : **264330640452**
Status : **Answered**
Chosen Option : **2**

Comprehension:

In the following passage, some words have been deleted. Read the passage carefully and select the most appropriate option to fill in each blank.
It is said that everyone lives (1)_____ selling something. What you can (2)_____ from this statement is that teachers live by selling knowledge, philosophers live by selling wisdom and priests earn their living by selling spiritual comfort. Though it may be possible to measure the value of material goods in terms of money, it is extremely difficult to (3)_____ the true value of the services which people perform for us. There are times when we would (4)_____ give everything we possess to save our lives, yet we might grudge paying a surgeon a high fee for offering us precisely the same service. The (5)_____ of society are such that skills have to be paid for in the same way that goods are paid for at a shop.

SubQuestion No : 43

Q.43 Select the most appropriate option to fill in blank number 3.

Ans
✗ 1. extort
✗ 2. mock
✗ 3. conceal
✓ 4. estimate

Question ID : **264330163288**
Option 1 ID : **264330640456**
Option 2 ID : **264330640457**
Option 3 ID : **264330640455**
Option 4 ID : **264330640458**
Status : **Answered**
Chosen Option : **4**

Adda247 GET IT ON Google Play

Comprehension:

In the following passage, some words have been deleted. Read the passage carefully and select the most appropriate option to fill in each blank.
It is said that everyone lives (1)_____ selling something. What you can (2)_____ from this statement is that teachers live by selling knowledge, philosophers live by selling wisdom and priests earn their living by selling spiritual comfort. Though it may be possible to measure the value of material goods in terms of money, it is extremely difficult to (3)_____ the true value of the services which people perform for us. There are times when we would (4)_____ give everything we possess to save our lives, yet we might grudge paying a surgeon a high fee for offering us precisely the same service. The (5)_____ of society are such that skills have to be paid for in the same way that goods are paid for at a shop.

SubQuestion No : 44

Q.44 Select the most appropriate option to fill in blank number 4.

Ans
✔ 1. willingly
✘ 2. thoroughly
✘ 3. perfectly
✘ 4. thoughtfully

Question ID : **264330163289**
Option 1 ID : **264330640459**
Option 2 ID : **264330640460**
Option 3 ID : **264330640461**
Option 4 ID : **264330640462**
Status : **Answered**
Chosen Option : **1**

Comprehension:

In the following passage, some words have been deleted. Read the passage carefully and select the most appropriate option to fill in each blank.
It is said that everyone lives (1)_____ selling something. What you can (2)_____ from this statement is that teachers live by selling knowledge, philosophers live by selling wisdom and priests earn their living by selling spiritual comfort. Though it may be possible to measure the value of material goods in terms of money, it is extremely difficult to (3)_____ the true value of the services which people perform for us. There are times when we would (4)_____ give everything we possess to save our lives, yet we might grudge paying a surgeon a high fee for offering us precisely the same service. The (5)_____ of society are such that skills have to be paid for in the same way that goods are paid for at a shop.

SubQuestion No : 45

Q.45 Select the most appropriate option to fill in blank number 5.

Ans
✘ 1. obstacles
✘ 2. interferences
✔ 3. conditions
✘ 4. connections

Question ID : **264330163290**
Option 1 ID : **264330640466**
Option 2 ID : **264330640463**
Option 3 ID : **264330640465**
Option 4 ID : **264330640464**
Status : **Answered**
Chosen Option : **3**

Adda247 GET IT ON Google Play

Comprehension:

Read the given passage carefully and answer the questions that follow.
As a society, we have come a long way in terms of progress and development. We have eradicated diseases, explored space, and created technological wonders that were once thought impossible. Yet, there is still one issue that continues to plague us: stupidity.
Yes, stupidity. The thing that seems to be contagious and has been spreading faster than the common cold. It's everywhere you look - on social media, in politics, in the workplace. You can't escape it.
It's as if we've all collectively decided that intelligence and common sense are no longer important. Why bother using your brain when you can just rely on your gut feelings and conspiracy theories?
Take politics, for example. It used to be that politicians were expected to be knowledgeable and well-informed about the issues they were dealing with. Now, it seems that all you need is a catchy slogan and some empty promises to win an election.
And don't even get me started on social media. It's a breeding ground for stupidity. People will believe anything they read as long as it confirms their preconceived biases. And don't even think about trying to present them with actual facts and evidence. That's just a waste of time.
But it's not just individuals who are to blame for this epidemic of stupidity. Our education system is failing us as well. We're teaching our kids how to pass tests instead of how to think critically and solve problems. It's no wonder we have a generation of adults who can't even find their way around a basic math problem.
Of course, there are some who would argue that stupidity is just a different way of thinking. That it's a valid perspective that deserves to be respected. To those people, I say this: if you want to be stupid, go ahead. Just don't expect the rest of us to respect your opinions when they're based on nothing but ignorance and misinformation.
It's time for us to take a stand against stupidity. We need to start valuing intelligence and critical thinking again. We need to hold our leaders accountable for their actions and demand that they be knowledgeable and well-informed. We need to teach our children how to think, not just how to memorise.
It won't be easy, but it's a fight worth fighting. Because if we don't, we'll be stuck in a world where stupidity reigns supreme, and there's no telling what kind of damage that could do. So let's all do our part and start using our brains again. It's time to put an end to the epidemic of stupidity once and for all.

SubQuestion No : 46

Q.46 Which of the following techniques has been used by the author of the passage to convey the message?

Ans
✗ 1. Examples and anecdotes
✗ 2. Factual and chronological account
✓ 3. Humour and exaggeration
✗ 4. Parody and mimicry

Question ID : **264330165143**
Option 1 ID : **264330647677**
Option 2 ID : **264330647675**
Option 3 ID : **264330647676**
Option 4 ID : **264330647678**
Status : **Answered**
Chosen Option : **1**

Adda247 GET IT ON Google Play

Comprehension:

Read the given passage carefully and answer the questions that follow.
As a society, we have come a long way in terms of progress and development. We have eradicated diseases, explored space, and created technological wonders that were once thought impossible. Yet, there is still one issue that continues to plague us: stupidity.
Yes, stupidity. The thing that seems to be contagious and has been spreading faster than the common cold. It's everywhere you look - on social media, in politics, in the workplace. You can't escape it.
It's as if we've all collectively decided that intelligence and common sense are no longer important. Why bother using your brain when you can just rely on your gut feelings and conspiracy theories?
Take politics, for example. It used to be that politicians were expected to be knowledgeable and well-informed about the issues they were dealing with. Now, it seems that all you need is a catchy slogan and some empty promises to win an election.
And don't even get me started on social media. It's a breeding ground for stupidity. People will believe anything they read as long as it confirms their preconceived biases. And don't even think about trying to present them with actual facts and evidence. That's just a waste of time.
But it's not just individuals who are to blame for this epidemic of stupidity. Our education system is failing us as well. We're teaching our kids how to pass tests instead of how to think critically and solve problems. It's no wonder we have a generation of adults who can't even find their way around a basic math problem.
Of course, there are some who would argue that stupidity is just a different way of thinking. That it's a valid perspective that deserves to be respected. To those people, I say this: if you want to be stupid, go ahead. Just don't expect the rest of us to respect your opinions when they're based on nothing but ignorance and misinformation.
It's time for us to take a stand against stupidity. We need to start valuing intelligence and critical thinking again. We need to hold our leaders accountable for their actions and demand that they be knowledgeable and well-informed. We need to teach our children how to think, not just how to memorise.
It won't be easy, but it's a fight worth fighting. Because if we don't, we'll be stuck in a world where stupidity reigns supreme, and there's no telling what kind of damage that could do. So let's all do our part and start using our brains again. It's time to put an end to the epidemic of stupidity once and for all.

SubQuestion No : 47

Q.47 According to the passage, what is the solution to the issue of stupidity in society?

Ans

✗ 1. Embracing ignorance and misinformation

✗ 2. Teaching students how to pass tests

✗ 3. Electing politicians with catchy slogans

✓ 4. Encouraging critical thinking and problem-solving skills

Question ID : **264330165142**
Option 1 ID : **264330647671**
Option 2 ID : **264330647673**
Option 3 ID : **264330647674**
Option 4 ID : **264330647672**
Status : **Answered**
Chosen Option : **4**

Adda247 GET IT ON Google Play

Comprehension:

Read the given passage carefully and answer the questions that follow.
As a society, we have come a long way in terms of progress and development. We have eradicated diseases, explored space, and created technological wonders that were once thought impossible. Yet, there is still one issue that continues to plague us: stupidity.
Yes, stupidity. The thing that seems to be contagious and has been spreading faster than the common cold. It's everywhere you look - on social media, in politics, in the workplace. You can't escape it.
It's as if we've all collectively decided that intelligence and common sense are no longer important. Why bother using your brain when you can just rely on your gut feelings and conspiracy theories?
Take politics, for example. It used to be that politicians were expected to be knowledgeable and well-informed about the issues they were dealing with. Now, it seems that all you need is a catchy slogan and some empty promises to win an election.
And don't even get me started on social media. It's a breeding ground for stupidity. People will believe anything they read as long as it confirms their preconceived biases. And don't even think about trying to present them with actual facts and evidence. That's just a waste of time.
But it's not just individuals who are to blame for this epidemic of stupidity. Our education system is failing us as well. We're teaching our kids how to pass tests instead of how to think critically and solve problems. It's no wonder we have a generation of adults who can't even find their way around a basic math problem.
Of course, there are some who would argue that stupidity is just a different way of thinking. That it's a valid perspective that deserves to be respected. To those people, I say this: if you want to be stupid, go ahead. Just don't expect the rest of us to respect your opinions when they're based on nothing but ignorance and misinformation.
It's time for us to take a stand against stupidity. We need to start valuing intelligence and critical thinking again. We need to hold our leaders accountable for their actions and demand that they be knowledgeable and well-informed. We need to teach our children how to think, not just how to memorise.
It won't be easy, but it's a fight worth fighting. Because if we don't, we'll be stuck in a world where stupidity reigns supreme, and there's no telling what kind of damage that could do. So let's all do our part and start using our brains again. It's time to put an end to the epidemic of stupidity once and for all.

SubQuestion No : 48

Q.48 What is the tone of the passage?

Ans
✔ 1. Sarcastic
✘ 2. Serious
✘ 3. Melancholic
✘ 4. Joyful

Question ID : **264330165139**
Option 1 ID : **264330647660**
Option 2 ID : **264330647661**
Option 3 ID : **264330647662**
Option 4 ID : **264330647659**
Status : **Answered**
Chosen Option : **3**

Adda247 GET IT ON Google Play

Comprehension:

Read the given passage carefully and answer the questions that follow.
As a society, we have come a long way in terms of progress and development. We have eradicated diseases, explored space, and created technological wonders that were once thought impossible. Yet, there is still one issue that continues to plague us: stupidity.
Yes, stupidity. The thing that seems to be contagious and has been spreading faster than the common cold. It's everywhere you look - on social media, in politics, in the workplace. You can't escape it.
It's as if we've all collectively decided that intelligence and common sense are no longer important. Why bother using your brain when you can just rely on your gut feelings and conspiracy theories?
Take politics, for example. It used to be that politicians were expected to be knowledgeable and well-informed about the issues they were dealing with. Now, it seems that all you need is a catchy slogan and some empty promises to win an election.
And don't even get me started on social media. It's a breeding ground for stupidity. People will believe anything they read as long as it confirms their preconceived biases. And don't even think about trying to present them with actual facts and evidence. That's just a waste of time.
But it's not just individuals who are to blame for this epidemic of stupidity. Our education system is failing us as well. We're teaching our kids how to pass tests instead of how to think critically and solve problems. It's no wonder we have a generation of adults who can't even find their way around a basic math problem.
Of course, there are some who would argue that stupidity is just a different way of thinking. That it's a valid perspective that deserves to be respected. To those people, I say this: if you want to be stupid, go ahead. Just don't expect the rest of us to respect your opinions when they're based on nothing but ignorance and misinformation.
It's time for us to take a stand against stupidity. We need to start valuing intelligence and critical thinking again. We need to hold our leaders accountable for their actions and demand that they be knowledgeable and well-informed. We need to teach our children how to think, not just how to memorise.
It won't be easy, but it's a fight worth fighting. Because if we don't, we'll be stuck in a world where stupidity reigns supreme, and there's no telling what kind of damage that could do. So let's all do our part and start using our brains again. It's time to put an end to the epidemic of stupidity once and for all.

SubQuestion No : 49

Q.49 According to the author of the passage, who among the following is NOT responsible for the spread of stupidity?

Ans
✗ 1. Politicians
✗ 2. Education system
✗ 3. Individuals
✓ 4. Children

Question ID : **264330165140**
Option 1 ID : **264330647664**
Option 2 ID : **264330647665**
Option 3 ID : **264330647663**
Option 4 ID : **264330647666**
Status : **Answered**
Chosen Option : **4**

Adda247 GET IT ON Google Play

Comprehension:

Read the given passage carefully and answer the questions that follow.
As a society, we have come a long way in terms of progress and development. We have eradicated diseases, explored space, and created technological wonders that were once thought impossible. Yet, there is still one issue that continues to plague us: stupidity.
Yes, stupidity. The thing that seems to be contagious and has been spreading faster than the common cold. It's everywhere you look - on social media, in politics, in the workplace. You can't escape it.
It's as if we've all collectively decided that intelligence and common sense are no longer important. Why bother using your brain when you can just rely on your gut feelings and conspiracy theories?
Take politics, for example. It used to be that politicians were expected to be knowledgeable and well-informed about the issues they were dealing with. Now, it seems that all you need is a catchy slogan and some empty promises to win an election.
And don't even get me started on social media. It's a breeding ground for stupidity. People will believe anything they read as long as it confirms their preconceived biases. And don't even think about trying to present them with actual facts and evidence. That's just a waste of time.
But it's not just individuals who are to blame for this epidemic of stupidity. Our education system is failing us as well. We're teaching our kids how to pass tests instead of how to think critically and solve problems. It's no wonder we have a generation of adults who can't even find their way around a basic math problem.
Of course, there are some who would argue that stupidity is just a different way of thinking. That it's a valid perspective that deserves to be respected. To those people, I say this: if you want to be stupid, go ahead. Just don't expect the rest of us to respect your opinions when they're based on nothing but ignorance and misinformation.
It's time for us to take a stand against stupidity. We need to start valuing intelligence and critical thinking again. We need to hold our leaders accountable for their actions and demand that they be knowledgeable and well-informed. We need to teach our children how to think, not just how to memorise.
It won't be easy, but it's a fight worth fighting. Because if we don't, we'll be stuck in a world where stupidity reigns supreme, and there's no telling what kind of damage that could do. So let's all do our part and start using our brains again. It's time to put an end to the epidemic of stupidity once and for all.

SubQuestion No : 50

Q.50 What could be a suitable title for the passage?

Ans
✗ 1. The Evils of Social Media
✗ 2. The Benefits of Stupidity
✗ 3. The Joy of Living in a World of Ignorance
✓ 4. The Importance of Critical Thinking

Question ID : **264330165141**
Option 1 ID : **264330647667**
Option 2 ID : **264330647668**
Option 3 ID : **264330647670**
Option 4 ID : **264330647669**
Status : **Answered**
Chosen Option : **4**