Sub Inspector in Delhi Police and Central Armed Police Forces Examination 2023 Paper I

Roll Number	
Candidate Name	
Venue Name	
Exam Date	05/10/2023
Exam Time	12:30 PM - 2:30 PM
Subject	SICPO Paper I 2023

Section : **General Intelligence and Reasoning**

Q.1

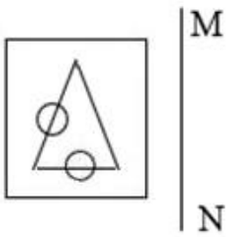

Select the correct mirror image of the given figure when the mirror is placed at line MN as shown.

Ans

✗ 1.

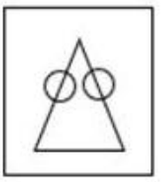

✓ 2.

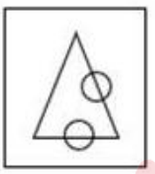

✗ 3.

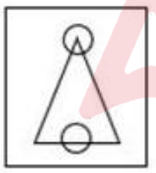

✗ 4.

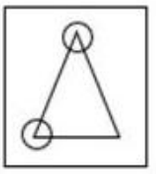

Question ID : **26433056628**
Option 1 ID : **264330221499**
Option 2 ID : **264330221497**
Option 3 ID : **264330221496**
Option 4 ID : **264330221498**
Status : **Answered**
Chosen Option : **2**

Adda247 GET IT ON Google Play

Q.2 **Two statements are given followed by Three conclusions numbered I, II and III. Assuming the statements to be true, even if they seem to be at variance with commonly known facts, decide which of the conclusions logically follow(s) from the statements.**
Statements:
All knives are guns.
Some bullets are knives.
Conclusions:
I. Some guns are bullets.
II. No bullet is a gun.
III. Some guns are knives.

Ans
✗ 1. Both conclusions II and III follow.
✓ 2. Both conclusions I and III follow.
✗ 3. Conclusions I, II and III follow.
✗ 4. Both conclusions I and II follow.

Question ID : **26433056066**
Option 1 ID : **264330219250**
Option 2 ID : **264330219249**
Option 3 ID : **264330219251**
Option 4 ID : **264330219248**
Status : **Answered**
Chosen Option : **2**

Q.3 **Select the correct option that indicates the arrangement of the given words in the order in which they appear in an English dictionary.**

1. Channel
2. Chariot
3. Charcoal
4. Chapel
5. Chamber
6. Chance

Ans
✓ 1. 5, 6, 1, 4, 3, 2
✗ 2. 5, 1, 6, 4, 3, 2
✗ 3. 5, 1, 6, 4, 2, 3
✗ 4. 5, 6, 1, 4, 2, 3

Question ID : **264330145374**
Option 1 ID : **264330569754**
Option 2 ID : **264330569751**
Option 3 ID : **264330569753**
Option 4 ID : **264330569752**
Status : **Answered**
Chosen Option : **1**

Q.4 **Select the option that represents the correct order of the given words as they would appear in an English dictionary?**
1.Sermonize
2.Serious
3.Servant
4.Session
5.Serrated

Ans
✗ 1. 3, 1, 5, 2, 4
✗ 2. 2, 3, 5, 1, 4
✗ 3. 3, 2, 5, 1, 4
✓ 4. 2, 1, 5, 3, 4

Question ID : **26433067243**
Option 1 ID : **264330263486**
Option 2 ID : **264330263485**
Option 3 ID : **264330263487**
Option 4 ID : **264330263484**
Status : **Answered**
Chosen Option : **4**

Adda247 GET IT ON Google Play

Q.5 **Select the option that is related to the third word in the same way as the second word is related to the first word.**
(The words must be considered as meaningful words and must not be related to each other based on the number of letters/number of consonants/vowels in the word.)

Pamper: Gratify :: Devour:?

Ans
✗ 1. Build
✓ 2. Ravage
✗ 3. Receive
✗ 4. Abstain

Question ID : **264330145404**
Option 1 ID : **264330569871**
Option 2 ID : **264330569873**
Option 3 ID : **264330569872**
Option 4 ID : **264330569874**
Status : **Not Answered**
Chosen Option : **--**

Q.6 **In a certain code language, 'CANADA' is written as 'XZMZWZ' and 'AFRICA' is written as 'ZUIRXZ'. How will 'DEPRESSION' be written in that language?**

Ans
✗ 1. XVKIVGGPLM
✓ 2. WVKIVHHRLM
✗ 3. XVKIVGGRLM
✗ 4. WVKIVGGPLM

Question ID : **26433079051**
Option 1 ID : **264330310211**
Option 2 ID : **264330310208**
Option 3 ID : **264330310209**
Option 4 ID : **264330310210**
Status : **Answered**
Chosen Option : **2**

Q.7 **Which letter-cluster will replace the question mark (?) to complete the given series?**
FMQX, DJSA, ?, ZDWG, XAYJ

Ans
✗ 1. BFUC
✗ 2. BGDU
✓ 3. BGUD
✗ 4. BEDF

Question ID : **26433076665**
Option 1 ID : **264330300724**
Option 2 ID : **264330300726**
Option 3 ID : **264330300725**
Option 4 ID : **264330300727**
Status : **Answered**
Chosen Option : **3**

Adda247 GET IT ON Google Play

Q.8 **Which of the following letters will replace the question mark (?) in the given series?**
B, D, G, K, P, ?

Ans
✔ 1. V
✘ 2. R
✘ 3. Q
✘ 4. S

Question ID : **264330106618**
Option 1 ID : **264330418773**
Option 2 ID : **264330418774**
Option 3 ID : **264330418775**
Option 4 ID : **264330418776**
Status : **Answered**
Chosen Option : **1**

Q.9 **Amsterdam is located to the South of Barcelona. Munich is to the West of Amsterdam. Detroit is to the East of Munich. Toronto is to the South of Detroit and to the South-East of Barcelona. What is the position of Amsterdam with respect to Detroit? (All positions are arranged in GRID pattern)**

Ans
✔ 1. West
✘ 2. North
✘ 3. South
✘ 4. East

Question ID : **26433068155**
Option 1 ID : **264330267133**
Option 2 ID : **264330267134**
Option 3 ID : **264330267135**
Option 4 ID : **264330267132**
Status : **Answered**
Chosen Option : **1**

Q.10 **Select the option that is related to the third term in the same way as the second term is related to the first term and the sixth term is related to the fifth term.**
98 : 115 :: 74 : ? :: 67 : 84

Ans
✘ 1. 85
✔ 2. 91
✘ 3. 95
✘ 4. 80

Question ID : **26433079158**
Option 1 ID : **264330310636**
Option 2 ID : **264330310638**
Option 3 ID : **264330310639**
Option 4 ID : **264330310637**
Status : **Answered**
Chosen Option : **2**

Adda247 GET IT ON Google Play

Q.11 **Six students P, Q, R, S, T and U are sitting around a circular table facing the centre. R is an immediate neighbour of both T and U. P is sitting third to the right of U. Q is sitting to the immediate left of S. S is sitting second to the right of P. Who is the immediate neigbour of both R and S?**

Ans
✗ 1. T
✗ 2. Q
✓ 3. U
✗ 4. P

Question ID : **264330145420**
Option 1 ID : **264330569937**
Option 2 ID : **264330569935**
Option 3 ID : **264330569938**
Option 4 ID : **264330569936**
Status : **Answered**
Chosen Option : **3**

Q.12 **A @ B means 'A is the husband of B'**
A & B means 'A is the mother of B'
A # B means 'A is the daughter of B'
If J # L @ Y & K @ Z, then how is J related to Z?

Ans
✗ 1. Brother's wife
✗ 2. Sister's husband
✓ 3. Husband's sister
✗ 4. Mother

Question ID : **264330126026**
Option 1 ID : **264330493779**
Option 2 ID : **264330493778**
Option 3 ID : **264330493776**
Option 4 ID : **264330493777**
Status : **Not Answered**
Chosen Option : **--**

Adda247

Q.13

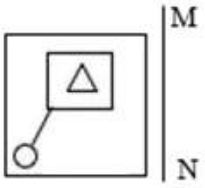

Select the correct mirror image of the given figure when the mirror is placed at line MN as shown.

Ans

✗ 1. 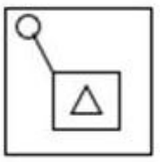

✗ 2. 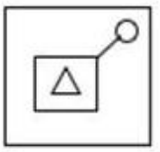

✓ 3. 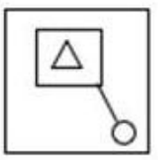

✗ 4. 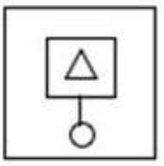

Question ID : **26433056629**
Option 1 ID : **264330221501**
Option 2 ID : **264330221502**
Option 3 ID : **264330221503**
Option 4 ID : **264330221500**
Status : **Answered**
Chosen Option : **3**

Q.14 If '+' means '–', '–' means '÷', '÷' means '×' and '×' means '+', then what will come in place of the (?) in the following equation?
300 – 2 + 50 × 3 ÷ 2 = ?

Ans
✗ 1. 23
✓ 2. 106
✗ 3. 61
✗ 4. 661

Question ID : **264330114253**
Option 1 ID : **264330449100**
Option 2 ID : **264330449097**
Option 3 ID : **264330449098**
Option 4 ID : **264330449099**
Status : **Answered**
Chosen Option : **2**

Adda247 GET IT ON Google Play

Q.15 **In a certain code language, 'BAKED' is written as 'CCNII' and 'COOK' is written as 'DQRO'. How will 'EATING' be written in that language?**

Ans
✗ 1. FDVMRM
✗ 2. FCWMTM
✗ 3. GDXNTN
✓ 4. FCWMSM

Question ID : **26433070266**
Option 1 ID : **264330275541**
Option 2 ID : **264330275543**
Option 3 ID : **264330275542**
Option 4 ID : **264330275540**
Status : **Answered**
Chosen Option : **4**

Q.16 **Select the option that is related to the fourth term in the same way as the first term is related to the second term and the fifth term is related to the sixth term.**
7 : 40 :: ? : 667 :: 39 : 1512

Ans
✗ 1. 34
✗ 2. 25
✗ 3. 47
✓ 4. 26

Question ID : **26433079357**
Option 1 ID : **264330311417**
Option 2 ID : **264330311416**
Option 3 ID : **264330311418**
Option 4 ID : **264330311419**
Status : **Not Answered**
Chosen Option : **--**

Adda247

Q.17

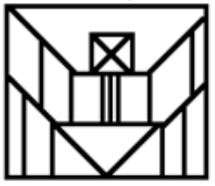

Select the option figure that is embedded in the given figure as its part (rotation is NOT allowed)

Ans

✗ 1. 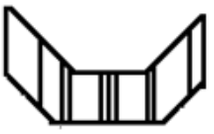

✗ 2. 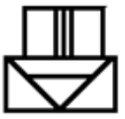

✓ 3. 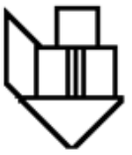

✗ 4. 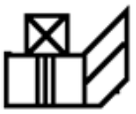

Question ID : **264330114742**
Option 1 ID : **264330451055**
Option 2 ID : **264330451053**
Option 3 ID : **264330451056**
Option 4 ID : **264330451054**
Status : **Answered**
Chosen Option : **3**

Adda247 GET IT ON Google Play

Q.18

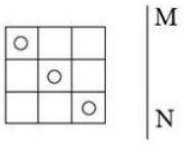

Select the correct mirror image of the given figure when the mirror is placed at line MN as shown.

Ans

✗ 1.
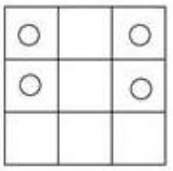

✗ 2.
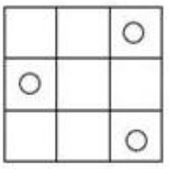

✗ 3.
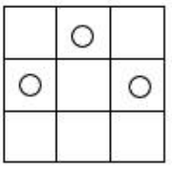

✓ 4.
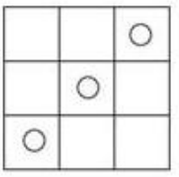

Question ID : **264330056621**
Option 1 ID : **264330221470**
Option 2 ID : **264330221471**
Option 3 ID : **264330221469**
Option 4 ID : **264330221468**
Status : **Answered**
Chosen Option : **4**

Q.19 **'A # B' means 'A is the brother of B'.**
'A * B' means 'A is the wife of B'.
'A $ B' means 'A is the daughter of B'.
'A = B' means 'A is the father of B'.
If P * V # D $ B = Z, then how is B related to P?

Ans

✗ 1. Wife

✗ 2. Husband

✓ 3. Husband's father

✗ 4. Brother

Question ID : **264330145386**
Option 1 ID : **264330569800**
Option 2 ID : **264330569799**
Option 3 ID : **264330569802**
Option 4 ID : **264330569801**
Status : **Not Answered**
Chosen Option : **--**

Adda247 GET IT ON Google Play

Q.20 **Select the set in which the numbers are related in the same way as are the numbers of the following set.**

(NOTE : Operations should be performed on the whole numbers, without breaking down the numbers into its constituent digits. E.g. 13 – Operations on 13 such as adding /subtracting /multiplying etc. to 13 can be performed. Breaking down 13 into 1 and 3 and then performing mathematical operations on 1 and 3 is NOT allowed)

(6, 15, 1)
(5, 6, 3)

Ans
✗ 1. (12,46,5)
✗ 2. (7,42,5)
✗ 3. (5,32,7)
✓ 4. (15,21,8)

Question ID : **264330145325**
Option 1 ID : **264330569555**
Option 2 ID : **264330569556**
Option 3 ID : **264330569557**
Option 4 ID : **264330569558**
Status : **Not Answered**
Chosen Option : **--**

Q.21 **In a certain code language, 'RING' is coded as 64 and 'WATCH' is coded as 125. How will 'BRACELET' be coded in the same language?**

Ans
✓ 1. 512
✗ 2. 504
✗ 3. 478
✗ 4. 343

Question ID : **264330132202**
Option 1 ID : **264330517906**
Option 2 ID : **264330517903**
Option 3 ID : **264330517905**
Option 4 ID : **264330517904**
Status : **Answered**
Chosen Option : **1**

Q.22 **In a certain code language, 'CHALK' is coded as 6-16-2-24-22 and 'BOARD' is coded as 4-30-2-36-8. How will 'PAPER' be coded in the same language?**

Ans
✗ 1. 32-2-32-12-36
✓ 2. 32-2-32-10-36
✗ 3. 36-2-36-12-32
✗ 4. 36-2-36-10-32

Question ID : **264330132203**
Option 1 ID : **264330517910**
Option 2 ID : **264330517907**
Option 3 ID : **264330517909**
Option 4 ID : **264330517908**
Status : **Answered**
Chosen Option : **2**

Adda247 GET IT ON Google Play

Q.23 **Two statements are given, followed by two conclusions numbered I and II. Assuming the statements to be true, even if they seem to be at variance with commonly known facts, decide which of the conclusions logically follow(s) from the statements.**
Statements:
All actors are singers.
Some musicians are dancers.
Conclusion:
I)All dancers are musicians.
II)Some singers are actors.

Ans
✗ 1. Neither Conclusion I nor II follows.
✓ 2. Only Conclusion II follows.
✗ 3. Both Conclusions I and II follow.
✗ 4. Only Conclusion I follows

Question ID : **26433067707**
Option 1 ID : **264330265343**
Option 2 ID : **264330265341**
Option 3 ID : **264330265342**
Option 4 ID : **264330265340**
Status : **Answered**
Chosen Option : **2**

Adda247

Adda247 GET IT ON Google Play

Q.24

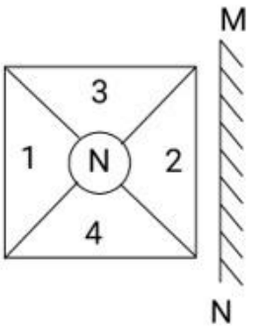

Select the correct mirror image of the given combination when the mirror is placed at 'MN' as shown below.

Ans

✔ 1.
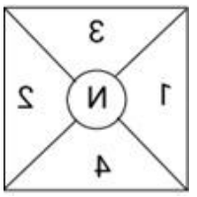

✘ 2.
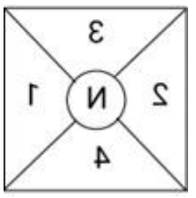

✘ 3.
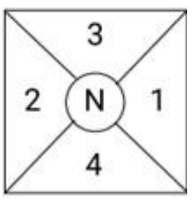

✘ 4.
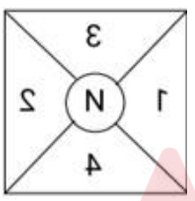

Question ID : **264330130774**
Option 1 ID : **264330512210**
Option 2 ID : **264330512209**
Option 3 ID : **264330512207**
Option 4 ID : **264330512208**
Status : **Answered**
Chosen Option : **1**

Adda247 GET IT ON Google Play

Q.25 **6 friends are sitting around a circular table. Vini, Urja and Tanvi are sitting facing the centre and two out of Abhay, Bala and Chan are not sitting facing the centre. Vini is sitting second to the left of Chan. Urja is sitting second to the right of Abhay. Bala is sitting third to the left of Tanvi. Chan is sitting second to the right of Tanvi. Abhay is sitting next to Vini.**
Who is sitting fourth to the right of Chan?

Ans
✗ 1. Tanvi
✗ 2. Urja
✓ 3. Vini
✗ 4. Bala

Question ID : **26433085628**
Option 1 ID : **264330336215**
Option 2 ID : **264330336213**
Option 3 ID : **264330336216**
Option 4 ID : **264330336214**
Status : **Not Answered**
Chosen Option : **--**

Q.26
If P denotes '×', Q denotes '÷', R denotes '+', and S denotes '-', then what will come in place of '?' in the following equation?

$\sqrt{256}$ P 3 S 66 Q 11 P 5 R 43 = ?

Ans
✗ 1. 72
✗ 2. 58
✓ 3. 61
✗ 4. 69

Question ID : **26433057630**
Option 1 ID : **264330225507**
Option 2 ID : **264330225504**
Option 3 ID : **264330225506**
Option 4 ID : **264330225505**
Status : **Answered**
Chosen Option : **3**

Adda247

Adda247 GET IT ON Google Play

Q.27

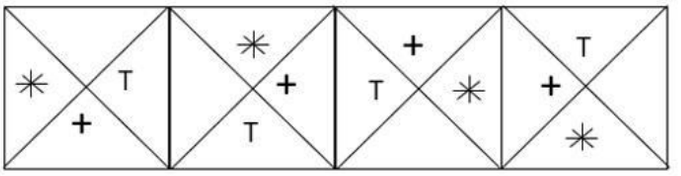

Which of the given figures when placed in the 5th position would continue the series that is established by the first four figures?

1 2 3 4

Ans

✔ 1.

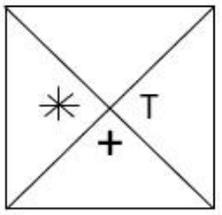

✘ 2.

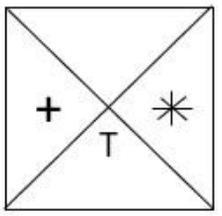

✘ 3.

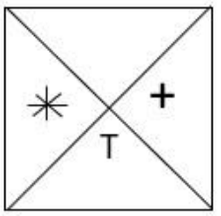

✘ 4.

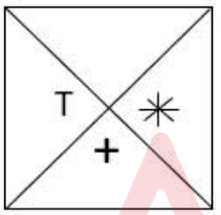

Question ID : **26433087306**
Option 1 ID : **264330342864**
Option 2 ID : **264330342863**
Option 3 ID : **264330342861**
Option 4 ID : **264330342862**
Status : **Answered**
Chosen Option : **1**

Q.28 In a certain code language, 'BABY' is coded as '29' and 'GENDER' is coded as '52'. How will 'CRIPPLE' be coded in that language?

Ans

✘ 1. 74

✘ 2. 84

✔ 3. 78

✘ 4. 88

Question ID : **26433079045**
Option 1 ID : **264330310184**
Option 2 ID : **264330310185**
Option 3 ID : **264330310186**
Option 4 ID : **264330310187**
Status : **Answered**
Chosen Option : **3**

Adda247 GET IT ON Google Play

Q.29 Which of the following numbers will replace the question mark (?) in the given series?
98, 126, 165, 216, 280, ?

Ans
✗ 1. 344
✓ 2. 358
✗ 3. 356
✗ 4. 348

Question ID : **26433069397**
Option 1 ID : **264330272103**
Option 2 ID : **264330272101**
Option 3 ID : **264330272102**
Option 4 ID : **264330272100**
Status : **Answered**
Chosen Option : **2**

Q.30 Three of the following letter-clusters are alike in some manner and one is different.
Select the one that is different.

Ans
✗ 1. NPOQ
✗ 2. XZYA
✗ 3. QSRT
✓ 4. PKQJ

Question ID : **264330180758**
Option 1 ID : **264330709002**
Option 2 ID : **264330709000**
Option 3 ID : **264330708999**
Option 4 ID : **264330709001**
Status : **Answered**
Chosen Option : **4**

Q.31 Three of the following letter-clusters are alike in some manner and one is different.
Select the one that is different.

Ans
✓ 1. AZBY
✗ 2. ZUYV
✗ 3. FAEB
✗ 4. UPTQ

Question ID : **264330145345**
Option 1 ID : **264330569636**
Option 2 ID : **264330569637**
Option 3 ID : **264330569635**
Option 4 ID : **264330569638**
Status : **Answered**
Chosen Option : **1**

Adda247 GET IT ON Google Play

Q.32 If '+' means '–', '–' means '×', '×' means '÷' and '÷' means '+', what will come in place of '?' in the following equation?
137 ÷ 80 × 5 - 4 + 34 = ?

Ans
✔ 1. 167
✘ 2. 235
✘ 3. 184
✘ 4. 141

Question ID : **264330101149**
Option 1 ID : **264330397141**
Option 2 ID : **264330397142**
Option 3 ID : **264330397143**
Option 4 ID : **264330397144**
Status : **Answered**
Chosen Option : **1**

Q.33

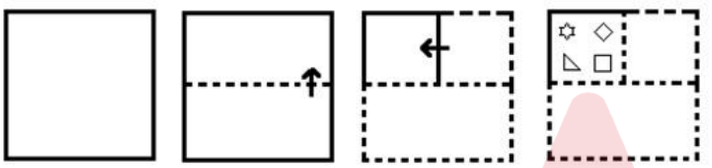

The sequence of folding a piece of paper and the manner in which the folded paper is cut is shown in the following figures. How would this paper look when unfolded?

Ans
✔ 1.
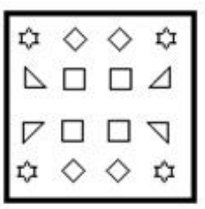
✘ 2.
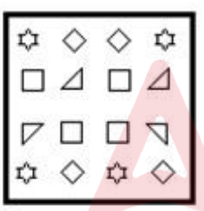
✘ 3.
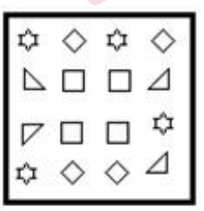
✘ 4.
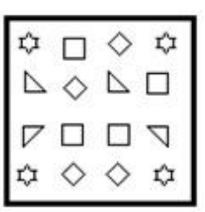

Question ID : **26433074793**
Option 1 ID : **264330293261**
Option 2 ID : **264330293262**
Option 3 ID : **264330293263**
Option 4 ID : **264330293260**
Status : **Answered**
Chosen Option : **1**

Adda247 GET IT ON Google Play

Q.34 **If '+' means '×', '×' means '–', '–' means '÷' and '÷' means '+', then what will come in place of the (?) in the following equation?**
150 – 5 + 3 ÷ 23 × 3 = ?

Ans
✗ 1. 145
✗ 2. 111
✗ 3. 155
✓ 4. 110

Question ID : **264330114252**
Option 1 ID : **264330449093**
Option 2 ID : **264330449096**
Option 3 ID : **264330449095**
Option 4 ID : **264330449094**
Status : **Answered**
Chosen Option : **4**

Q.35 Which of the following terms will replace the question mark (?) in the given series?

EQUE ? GOWC HNXB IMYA

Ans
✗ 1. FDVD
✗ 2. FIVD
✓ 3. FPVD
✗ 4. FEVD

Question ID : **26433085321**
Option 1 ID : **264330334985**
Option 2 ID : **264330334986**
Option 3 ID : **264330334987**
Option 4 ID : **264330334988**
Status : **Answered**
Chosen Option : **3**

Adda247

Adda247 GET IT ON Google Play

Q.36

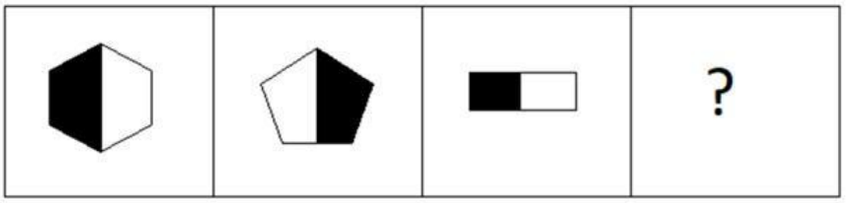

Select the figure that will come next in the following figure series.

Ans

✗ 1.

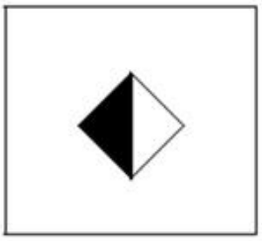

✗ 2.

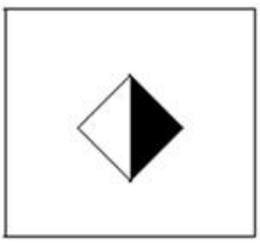

✓ 3.

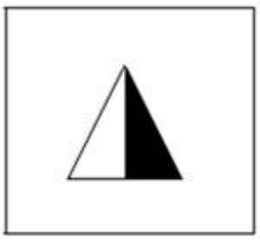

✗ 4.

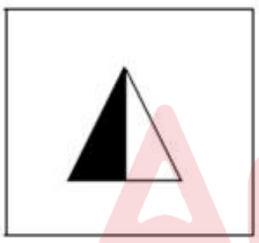

Adda247

Question ID : **26433087078**
Option 1 ID : **264330341956**
Option 2 ID : **264330341955**
Option 3 ID : **264330341953**
Option 4 ID : **264330341954**
Status : **Answered**
Chosen Option : **3**

Adda247 GET IT ON Google Play

Q.37 **Two statements are given, followed by two conclusions numbered I and II. Assuming the statements to be true, even if they seem to be at variance with commonly known facts, decide which of the conclusions logically follow(s) from the statements.**
Statements:
All cardiologists are doctors.
Some cardiologists are neurologists.
Conclusions:
I) Some doctors are cardiologists.
II) Some doctors are neurologists.

Ans
✔ 1. Both Conclusions I and II follow.
✘ 2. Neither Conclusion I nor II follows.
✘ 3. Only Conclusion I follows.
✘ 4. Only Conclusion II follows

Question ID : **26433067700**
Option 1 ID : **264330265314**
Option 2 ID : **264330265315**
Option 3 ID : **264330265312**
Option 4 ID : **264330265313**
Status : **Answered**
Chosen Option : **1**

Q.38 **If '+' means '÷' , '–' means '+' , '×' means '–' and '÷' means '×', then what will come in place of (?) in the given equation?**

5 ÷ 2 – 20 + 5 × 2 =?

Ans
✔ 1. 12
✘ 2. 15
✘ 3. 20
✘ 4. 10

Question ID : **264330145292**
Option 1 ID : **264330569424**
Option 2 ID : **264330569423**
Option 3 ID : **264330569426**
Option 4 ID : **264330569425**
Status : **Answered**
Chosen Option : **1**

Q.39 Which of the following numbers will replace the question mark (?) in the given series?

$96, 12, \frac{3}{2}, ?, \frac{3}{128}$

Ans
✘ 1. $\frac{3}{12}$
✘ 2. $\frac{1}{128}$
✘ 3. $\frac{3}{64}$
✔ 4. $\frac{3}{16}$

Question ID : **26433092494**
Option 1 ID : **264330363267**
Option 2 ID : **264330363268**
Option 3 ID : **264330363266**
Option 4 ID : **264330363265**
Status : **Answered**
Chosen Option : **4**

Adda247 GET IT ON Google Play

Q.40

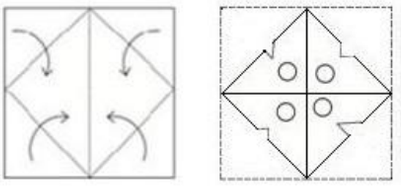

A paper is folded and cut as shown. How will it appear when unfolded?

Ans

✗ 1. 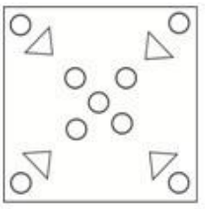

✗ 2. 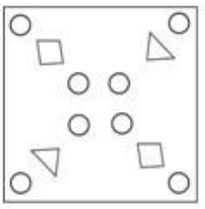

✓ 3. 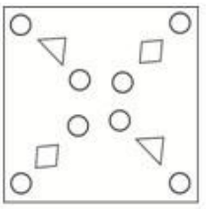

✗ 4. 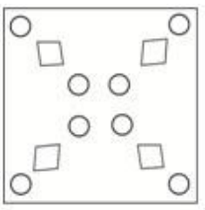

Question ID : **26433040796**
Option 1 ID : **264330159660**
Option 2 ID : **264330159662**
Option 3 ID : **264330159659**
Option 4 ID : **264330159661**
Status : **Answered**
Chosen Option : **4**

Adda247 GET IT ON Google Play

Q.41 Which of the following numbers will replace the question mark (?) in the given series?

18, 6, 2, ?, $\frac{2}{9}$

Ans

✗ 1. $\frac{1}{3}$

✗ 2. $\frac{1}{9}$

✓ 3. $\frac{2}{3}$

✗ 4. 1

Question ID : **26433092493**
Option 1 ID : **264330363261**
Option 2 ID : **264330363264**
Option 3 ID : **264330363262**
Option 4 ID : **264330363263**
Status : **Answered**
Chosen Option : **3**

Adda247

Adda247 GET IT ON Google Play

Q.42

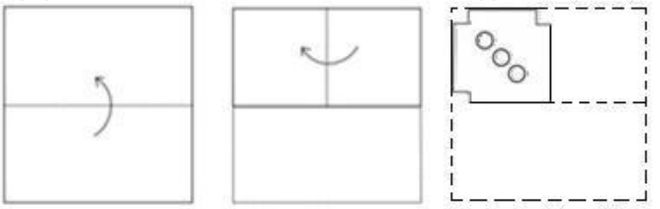

A paper is folded and cut as shown. How will it appear when unfolded?

Ans

✗ 1.

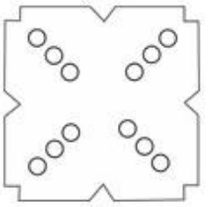

✓ 2.

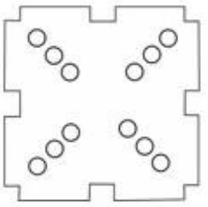

✗ 3.

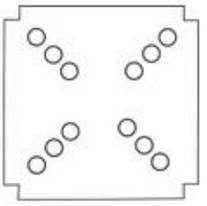

✗ 4.

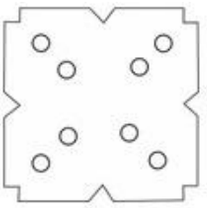

Question ID : **26433040797**
Option 1 ID : **264330159665**
Option 2 ID : **264330159664**
Option 3 ID : **264330159663**
Option 4 ID : **264330159666**
Status : **Answered**
Chosen Option : **2**

Q.43 Param drives 8 km towards north from point A. He takes a right turn and drives 8 km. Again he takes a right turn and drives 4 km. Finally, he takes a right turn and drives 8 km to reach point B. How far and towards which direction should he drive in order to reach point A again?

Ans

✗ 1. 5 km towards north

✓ 2. 4 km towards south

✗ 3. 6 km towards east

✗ 4. 3 km towards west

Question ID : **26433068275**
Option 1 ID : **264330267613**
Option 2 ID : **264330267612**
Option 3 ID : **264330267615**
Option 4 ID : **264330267614**
Status : **Answered**
Chosen Option : **2**

Adda247 GET IT ON Google Play

Q.44

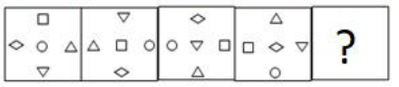

Select the figure that will replace the question mark (?) in the following figure series.

Ans

✔ 1. 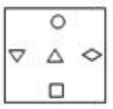

✘ 2. 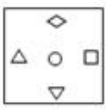

✘ 3. 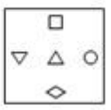

✘ 4. 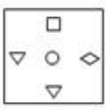

Question ID : **264330145489**
Option 1 ID : **264330570212**
Option 2 ID : **264330570214**
Option 3 ID : **264330570211**
Option 4 ID : **264330570213**
Status : **Not Answered**
Chosen Option : **--**

Q.45 Three Statements are given followed by Three conclusions numbered I, II and III. Assuming the statements to be true, even if they seem to be at variance with commonly known facts, decide which of the conclusions logically follow(s) from the statements.

Statements:
All elephants are fishes.
No fish is a tiger.
Some deer are elephants.

Conclusions:
I. Some fishes are deer.
II. No elephant is a deer.
III. Some tigers are fishes.

Ans

✘ 1. Both conclusions I and III follow.

✘ 2. Only conclusion II follows.

✘ 3. Both conclusions I and II follow.

✔ 4. Only conclusion I follows.

Question ID : **264330145342**
Option 1 ID : **264330569624**
Option 2 ID : **264330569625**
Option 3 ID : **264330569623**
Option 4 ID : **264330569626**
Status : **Answered**
Chosen Option : **4**

Q.46 If A denotes '+', B denotes '×', C denotes '−', and D denotes '÷', then what will be the value of the following expression?

17 B 3 A 14 D 7 C 5 = ?

Ans
✔ 1. 48
✘ 2. 38
✘ 3. 29
✘ 4. 57

Question ID : **26433085381**
Option 1 ID : **264330335228**
Option 2 ID : **264330335226**
Option 3 ID : **264330335227**
Option 4 ID : **264330335225**
Status : **Answered**
Chosen Option : **1**

Q.47 Which number will replace the question mark (?) in the following series?
28, 30, ?, 188, 754, 3772

Ans
✘ 1. 120
✔ 2. 62
✘ 3. 60
✘ 4. 122

Question ID : **26433068967**
Option 1 ID : **264330270381**
Option 2 ID : **264330270382**
Option 3 ID : **264330270380**
Option 4 ID : **264330270383**
Status : **Answered**
Chosen Option : **2**

Q.48 Which of the following interchange of numbers (not digit) would make the given equation correct?
16 × 5 ÷ 20 + 6 + 50 = 40

Ans
✔ 1. 40, 50
✘ 2. 6, 40
✘ 3. 20, 40
✘ 4. 5, 40

Question ID : **264330129640**
Option 1 ID : **264330507929**
Option 2 ID : **264330507926**
Option 3 ID : **264330507927**
Option 4 ID : **264330507928**
Status : **Answered**
Chosen Option : **1**

Adda247 GET IT ON Google Play

Q.49 Select the set in which the numbers are related in the same way as are the numbers of the following sets.
(NOTE : Operations should be performed on the whole numbers, without breaking down the numbers into its constituent digits. E.g. 13- Operations on 13 such as adding/subtracting/multiplying etc. to 13 can be performed. Breaking down 13 into 1 and 3 and then performing mathematical operations on 1 and 3 is not allowed.)
(12,14, 38)
(6, 23, 35)

Ans
1. (8, 10, 24)
2. (19, 9, 38)
3. (16, 11, 43)
4. (4, 5, 20)

Question ID : **26433057452**
Option 1 ID : **264330224794**
Option 2 ID : **264330224793**
Option 3 ID : **264330224795**
Option 4 ID : **264330224792**
Status : **Answered**
Chosen Option : **3**

Q.50 Select the option that is related to the third word in the same way as the second word is related to the first word.
(The words must be considered as meaningful words and must not be related to each other based on the number of letters/number of consonants/vowels in the word.)
Pencil : Lead :: Pen : ?

Ans
1. Black
2. Gas
3. Ink
4. Water

Question ID : **26433087292**
Option 1 ID : **264330342805**
Option 2 ID : **264330342806**
Option 3 ID : **264330342808**
Option 4 ID : **264330342807**
Status : **Answered**
Chosen Option : **3**

Section : **General Knowledge and General Awareness**

Q.1 The Delhi sultan, who succumbed to injuries as a result of his fall from horse was _____.

Ans
1. Iltutmish
2. Balban
3. Behram Shah
4. Qutubuddin Aibak

Question ID : **264330109004**
Option 1 ID : **264330428294**
Option 2 ID : **264330428295**
Option 3 ID : **264330428296**
Option 4 ID : **264330428293**
Status : **Answered**
Chosen Option : **4**

Adda247 GET IT ON Google Play

Q.2 M Balamuralikrishna is associated with which form of music?

Ans
1. Folk music ✗
2. Carnatic Sangeet ✓
3. Haveli Sangeet ✗
4. Hindustani Sangeet ✗

Question ID : **26433074857**
Option 1 ID : **264330293518**
Option 2 ID : **264330293517**
Option 3 ID : **264330293519**
Option 4 ID : **264330293516**
Status : **Answered**
Chosen Option : **1**

Q.3 Who among the following had written 'The Dark Room' that presents an Indian woman in stiff opposition to male domination?

Ans
1. Kuldip Nayyar ✗
2. RK Narayan ✓
3. Kazi Nazrul Islam ✗
4. Mulk Raj Anand ✗

Question ID : **264330145181**
Option 1 ID : **264330568980**
Option 2 ID : **264330568982**
Option 3 ID : **264330568979**
Option 4 ID : **264330568981**
Status : **Answered**
Chosen Option : **2**

Q.4 Which of the following is responsible for attending to disputes concerning recruitment and conditions of service of public personnel at the Centre?

Ans
1. Joint Administrative Tribunal ✗
2. The Settlement and Appellate Tribunal ✗
3. The Competition Appellate Tribunal ✗
4. Central Administrative Tribunal ✓

Question ID : **264330145263**
Option 1 ID : **264330569309**
Option 2 ID : **264330569308**
Option 3 ID : **264330569307**
Option 4 ID : **264330569310**
Status : **Not Answered**
Chosen Option : **--**

Q.5 What is the length of a bacterial cell?

Ans
1. 3 to 5 μm ✓
2. 1 to 40 μm ✗
3. 30 to 50 μm ✗
4. 0 to 3 μm ✗

Question ID : **264330145216**
Option 1 ID : **264330569121**
Option 2 ID : **264330569120**
Option 3 ID : **264330569122**
Option 4 ID : **264330569119**
Status : **Not Answered**
Chosen Option : **--**

Adda247 GET IT ON Google Play

Q.6 **According to National Statistical Office (NSO) data, India's average literacy rate in 2021 was _____.**

Ans
✗ 1. 78.71%
✗ 2. 76.70%
✓ 3. 77.70%
✗ 4. 70.50%

Question ID : **264330110661**
Option 1 ID : **264330434922**
Option 2 ID : **264330434923**
Option 3 ID : **264330434924**
Option 4 ID : **264330434921**
Status : **Answered**
Chosen Option : **2**

Q.7 **Which of the following can degrade detritus into simpler inorganic substances?**

Ans
✗ 1. Lichens
✓ 2. Fungal enzymes
✗ 3. Algae
✗ 4. Phytoplankton

Question ID : **264330145210**
Option 1 ID : **264330569095**
Option 2 ID : **264330569097**
Option 3 ID : **264330569096**
Option 4 ID : **264330569098**
Status : **Answered**
Chosen Option : **1**

Q.8 **The food component present in sugar is:**

Ans
✗ 1. protein
✗ 2. vitamins
✓ 3. carbohydrates
✗ 4. fats

Question ID : **26433086608**
Option 1 ID : **264330340075**
Option 2 ID : **264330340073**
Option 3 ID : **264330340074**
Option 4 ID : **264330340076**
Status : **Answered**
Chosen Option : **3**

Q.9 **Which of the following states has the lowest literacy rate in India according to census 2011?**

Ans
✓ 1. Bihar
✗ 2. Andhra Pradesh
✗ 3. Odisha
✗ 4. Haryana

Question ID : **264330166212**
Option 1 ID : **264330651918**
Option 2 ID : **264330651915**
Option 3 ID : **264330651917**
Option 4 ID : **264330651916**
Status : **Answered**
Chosen Option : **1**

Adda247 GET IT ON Google Play

Q.10 In test match cricket, how many minimum overs can a team play in a day?

Ans
1. 80 ✗
2. 90 ✓
3. 70 ✗
4. 60 ✗

Question ID : **264330118907**
Option 1 ID : **264330466285**
Option 2 ID : **264330466286**
Option 3 ID : **264330466284**
Option 4 ID : **264330466283**
Status : **Answered**
Chosen Option : **2**

Q.11 In a basketball game, how many players from one team play on the court at any given time?

Ans
1. 5 ✓
2. 6 ✗
3. 4 ✗
4. 7 ✗

Question ID : **264330109853**
Option 1 ID : **264330431689**
Option 2 ID : **264330431692**
Option 3 ID : **264330431691**
Option 4 ID : **264330431690**
Status : **Answered**
Chosen Option : **1**

Q.12 Which of the following places experiences extreme cold in winter and pleasant weather in summer?

Ans
1. Amritsar ✗
2. Leh ✓
3. Chennai ✗
4. New Delhi ✗

Question ID : **264330111910**
Option 1 ID : **264330439725**
Option 2 ID : **264330439726**
Option 3 ID : **264330439727**
Option 4 ID : **264330439728**
Status : **Answered**
Chosen Option : **4**

Q.13 French possessions in India were restored after the Battle of Wandiwash by the Treaty of _____ signed in the year 1763 between Britain and France.

Ans
1. Paris ✓
2. Surat ✗
3. Tordesillas ✗
4. Purandar ✗

Question ID : **264330165388**
Option 1 ID : **264330648631**
Option 2 ID : **264330648633**
Option 3 ID : **264330648634**
Option 4 ID : **264330648632**
Status : **Not Answered**
Chosen Option : **--**

Adda247 GET IT ON Google Play

Q.14 When did Heinrich Hertz discover the photoelectric effect and observe that shining ultraviolet light on the electrodes caused a change in voltage between them?

Ans
✗ 1. 1916
✗ 2. 1902
✗ 3. 1990
✓ 4. 1887

Question ID : **264330141667**
Option 1 ID : **264330554990**
Option 2 ID : **264330554989**
Option 3 ID : **264330554988**
Option 4 ID : **264330554987**
Status : **Not Answered**
Chosen Option : **--**

Q.15 Which of the following statements is correct?

Ans
✗ 1. Zinc oxide is a form of rust.
✗ 2. Copper can also turn into rust upon hydration.
✓ 3. Chemically rust is hydrated ferric oxide.
✗ 4. Chemically rust is non-hydrated ferric oxide.

Question ID : **264330111865**
Option 1 ID : **264330439548**
Option 2 ID : **264330439547**
Option 3 ID : **264330439545**
Option 4 ID : **264330439546**
Status : **Not Answered**
Chosen Option : **--**

Q.16 Ugadi is a _____ New Year celebrated in the month of March.

Ans
✗ 1. Marathi
✗ 2. Bengali
✓ 3. Telugu
✗ 4. Punjabi

Question ID : **26433054141**
Option 1 ID : **264330211549**
Option 2 ID : **264330211551**
Option 3 ID : **264330211550**
Option 4 ID : **264330211548**
Status : **Answered**
Chosen Option : **4**

Q.17 Ustad Asad Ali Khan is famous for which of the following schools of Dhrupad as an instrumentalist?

Ans
✗ 1. Gauri
✗ 2. Dagar
✗ 3. Nauhar
✓ 4. Khandarbani

Question ID : **264330145169**
Option 1 ID : **264330568932**
Option 2 ID : **264330568934**
Option 3 ID : **264330568933**
Option 4 ID : **264330568931**
Status : **Not Answered**
Chosen Option : **--**

Adda247 GET IT ON Google Play

Q.18 The drainage system formed when rivers discharge their waters from all directions in a lake or depression, as in the case of Loktak Lake in Manipur, is called _____.

Ans
✔ 1. centripetal
✘ 2. radial
✘ 3. trellis
✘ 4. dendritic

Question ID : **264330119650**
Option 1 ID : **264330468878**
Option 2 ID : **264330468876**
Option 3 ID : **264330468877**
Option 4 ID : **264330468875**
Status : **Not Answered**
Chosen Option : **--**

Q.19 Which report is NOT associated with Fundamental Rights?

Ans
✘ 1. Tej Bahadur Sapru Report
✔ 2. Sarkaria Commission Report
✘ 3. JB Kripalani Report
✘ 4. Motilal Nehru Report

Question ID : **264330130679**
Option 1 ID : **264330511829**
Option 2 ID : **264330511827**
Option 3 ID : **264330511830**
Option 4 ID : **264330511828**
Status : **Not Answered**
Chosen Option : **--**

Q.20 The preferred IUPAC name of Allyl bromide is:

Ans
✔ 1. 3-Bromopropene
✘ 2. 3-Bromobutene
✘ 3. 2-Bromopropene
✘ 4. 1-Bromopantene

Question ID : **264330111869**
Option 1 ID : **264330439563**
Option 2 ID : **264330439562**
Option 3 ID : **264330439561**
Option 4 ID : **264330439564**
Status : **Not Answered**
Chosen Option : **--**

Q.21 Kanaka Raju has been awarded Padma Shri in 2021 for which of the following folk dances?

Ans
✔ 1. Gussadi
✘ 2. Ganagor
✘ 3. Bhavai
✘ 4. Fugdi

Question ID : **264330145156**
Option 1 ID : **264330568880**
Option 2 ID : **264330568882**
Option 3 ID : **264330568879**
Option 4 ID : **264330568881**
Status : **Not Answered**
Chosen Option : **--**

Adda247 GET IT ON Google Play

Q.22 Articles 36 to 51 of the Indian Constitution deal with _____.

Ans
1. fundamental rights
2. fundamental duties
3. directive principles of state policy
4. preamble of Indian constitution

Question ID : **264330111528**
Option 1 ID : **264330438198**
Option 2 ID : **264330438199**
Option 3 ID : **264330438200**
Option 4 ID : **264330438197**
Status : **Answered**
Chosen Option : **3**

Q.23 Calculate the GDP at factor cost given in the following data.
GDP at market price = 600 crores
Consumption of fixed capital = 100 crores
Indirect taxes = 200 crores
Subsidies = 50 crores

Ans
1. 350 crores
2. 850 crores
3. 950 crores
4. 450 crores

Question ID : **264330145252**
Option 1 ID : **264330569263**
Option 2 ID : **264330569265**
Option 3 ID : **264330569266**
Option 4 ID : **264330569264**
Status : **Not Answered**
Chosen Option : **--**

Q.24 Which of the following was the major export item from India in 2021?

Ans
1. Automobiles
2. Jewellery
3. Petroleum products
4. Pharmaceuticals

Question ID : **264330112516**
Option 1 ID : **264330442149**
Option 2 ID : **264330442150**
Option 3 ID : **264330442152**
Option 4 ID : **264330442151**
Status : **Answered**
Chosen Option : **3**

Adda247 GET IT ON Google Play

Q.25 Tomb of Iltutmish was built in which year?

Ans
✗ 1. 1388 AD
✗ 2. 1458 AD
✓ 3. 1235 AD
✗ 4. 1199 AD

Question ID : **264330164849**
Option 1 ID : **264330646524**
Option 2 ID : **264330646525**
Option 3 ID : **264330646526**
Option 4 ID : **264330646523**
Status : **Answered**
Chosen Option : **3**

Q.26 Which of the following events took place in 1398?

Ans
✗ 1. Humayun's flight to Persia
✓ 2. Timur invasion of india
✗ 3. Babur's invasion of Delhi
✗ 4. Battle of Haldighati

Question ID : **26433091457**
Option 1 ID : **264330359195**
Option 2 ID : **264330359194**
Option 3 ID : **264330359193**
Option 4 ID : **264330359196**
Status : **Not Answered**
Chosen Option : **--**

Q.27 After how many days of absence from Parliament without permission will a Member of Parliament be disqualified?

Ans
✗ 1. 30 days
✗ 2. 50 days
✗ 3. 20 days
✓ 4. 60 days

Question ID : **264330133080**
Option 1 ID : **264330521372**
Option 2 ID : **264330521374**
Option 3 ID : **264330521373**
Option 4 ID : **264330521371**
Status : **Not Answered**
Chosen Option : **--**

Q.28 Which of the following statements is INCORRECT with regard to the Green Revolution?

Ans
✗ 1. It was funded by international agencies.
✓ 2. It was introduced in areas that were rain-fed.
✗ 3. It was targeted mainly at the wheat and rice-growing areas.
✗ 4. It was a government programme of agricultural modernisation.

Question ID : **264330168859**
Option 1 ID : **264330662248**
Option 2 ID : **264330662249**
Option 3 ID : **264330662250**
Option 4 ID : **264330662247**
Status : **Not Answered**
Chosen Option : **--**

Adda247 GET IT ON Google Play

Q.29 The Fundamental Rights in the Indian Constitution are inspired by the 'Bill of Rights' of which of the following countries?

Ans
✗ 1. Australia
✗ 2. Japan
✗ 3. The USSR
✓ 4. The USA

Question ID : **264330113390**
Option 1 ID : **264330445645**
Option 2 ID : **264330445648**
Option 3 ID : **264330445646**
Option 4 ID : **264330445647**
Status : **Answered**
Chosen Option : **4**

Q.30 Who succeeded Alivardi Khan as Nawab of Bengal?

Ans
✗ 1. Mir Jaffar
✓ 2. Siraj-ud-Daulah
✗ 3. Mir Kasim
✗ 4. Shaukat Jang

Question ID : **264330112183**
Option 1 ID : **264330440818**
Option 2 ID : **264330440820**
Option 3 ID : **264330440817**
Option 4 ID : **264330440819**
Status : **Not Answered**
Chosen Option : **--**

Q.31 Identify the correct statement about gravity.

Ans
✗ 1. The unit of g is the same as that of velocity.
✗ 2. The unit of g is the same as that of friction.
✗ 3. The unit of g is the same as that of mass.
✓ 4. The unit of g is the same as that of acceleration.

Question ID : **26433066663**
Option 1 ID : **264330261178**
Option 2 ID : **264330261177**
Option 3 ID : **264330261179**
Option 4 ID : **264330261176**
Status : **Answered**
Chosen Option : **4**

Adda247 GET IT ON Google Play

Q.32 Which of the following sets of statements are correct about Inter Tropical Convergence Zone (ITCZ)?
a. The ITCZ is a broad trough of low pressure in equatorial latitudes.
b. This is where the northeast and the southeast trade winds converge.
c. The ITCZ is the equatorial trough normally positioned about 5°N of the equator and remain there throughout the year.
d. The ITCZ moves over to the plane of Ganga in Summer.

Ans
✗ 1. a, b and c
✗ 2. Only a and c
✓ 3. a, b and d
✗ 4. Only b and c

Question ID : **264330169317**
Option 1 ID : **264330664048**
Option 2 ID : **264330664050**
Option 3 ID : **264330664047**
Option 4 ID : **264330664049**
Status : **Not Answered**
Chosen Option : **--**

Q.33 'Wings of Fire' is the autobiography of _____.

Ans
✗ 1. Zakir Husain
✗ 2. Rajendra Prasad
✓ 3. APJ Abdul Kalam
✗ 4. KR Narayanan

Question ID : **26433071673**
Option 1 ID : **264330281117**
Option 2 ID : **264330281119**
Option 3 ID : **264330281118**
Option 4 ID : **264330281116**
Status : **Answered**
Chosen Option : **3**

Q.34 The Harshacharita is written in Sanskrit by _____.

Ans
✗ 1. Harisena
✓ 2. Banabhatta
✗ 3. Harshavardhana
✗ 4. Nagasena

Question ID : **264330165569**
Option 1 ID : **264330649358**
Option 2 ID : **264330649356**
Option 3 ID : **264330649357**
Option 4 ID : **264330649355**
Status : **Answered**
Chosen Option : **2**

Adda247 GET IT ON Google Play

Q.35 Which of the following policy measures is NOT a step towards liberalisation?

Ans
1. Increase in equity limit of foreign investment
2. Enhancement in tariffs
3. Removal of industrial licensing for certain industries
4. Removal of requirement of registration for certain industries

Question ID : **26433064578**
Option 1 ID : **264330252907**
Option 2 ID : **264330252906**
Option 3 ID : **264330252904**
Option 4 ID : **264330252905**
Status : **Not Answered**
Chosen Option : **--**

Q.36 The Madhya Pradesh government conferred the Dhananjayans, a celebrated _____ couple from Chennai, with the prestigious Rashtriya Kalidas Samman for 2019-2020.

Ans
1. Sattriya
2. Kathakali
3. Kuchipudi
4. Bharatanatyam

Question ID : **26433054510**
Option 1 ID : **264330213026**
Option 2 ID : **264330213025**
Option 3 ID : **264330213024**
Option 4 ID : **264330213027**
Status : **Answered**
Chosen Option : **4**

Q.37 The _____ Five-Year Plan was the first plan to focus on gender issues, women empowerment and the growing inequalities amongst the states and inter-regional disparities.

Ans
1. Sixth
2. Third
3. Fourth
4. Fifth

Question ID : **264330145249**
Option 1 ID : **264330569251**
Option 2 ID : **264330569254**
Option 3 ID : **264330569253**
Option 4 ID : **264330569252**
Status : **Answered**
Chosen Option : **1**

Adda247 GET IT ON Google Play

Q.38 Who was the Lieutenant Governor of Jammu and Kashmir in October 2022?

Ans
1. Satya Pal Malik ✗
2. Girish Chandra Murmu ✗
3. Manoj Sinha ✓
4. NN Vohra ✗

Question ID : **264330113441**
Option 1 ID : **264330445852**
Option 2 ID : **264330445849**
Option 3 ID : **264330445851**
Option 4 ID : **264330445850**
Status : **Answered**
Chosen Option : **3**

Q.39 Which of the following is a source of tax revenue?

Ans
1. Penalties ✗
2. Customs ✓
3. Profits ✗
4. Grants ✗

Question ID : **264330145239**
Option 1 ID : **264330569213**
Option 2 ID : **264330569214**
Option 3 ID : **264330569211**
Option 4 ID : **264330569212**
Status : **Answered**
Chosen Option : **2**

Q.40 _____ are NOT considered surface water.

Ans
1. Oceans ✗
2. Lakes ✗
3. Rivers ✗
4. Aquifers ✓

Question ID : **264330163231**
Option 1 ID : **264330640238**
Option 2 ID : **264330640237**
Option 3 ID : **264330640235**
Option 4 ID : **264330640236**
Status : **Answered**
Chosen Option : **4**

Q.41 Bharatanatyam is traditionally performed to which type of music?

Ans
1. Carnatic ✓
2. Baul ✗
3. Hindustani ✗
4. Lavani ✗

Question ID : **26433092387**
Option 1 ID : **264330362838**
Option 2 ID : **264330362839**
Option 3 ID : **264330362837**
Option 4 ID : **264330362840**
Status : **Not Answered**
Chosen Option : **--**

Adda247 GET IT ON Google Play

Q.42 **Cricket became an international game with the formation of the Imperial Cricket Conference (ICC) in the year _____.**

Ans
✗ 1. 1947
✗ 2. 1951
✓ 3. 1909
✗ 4. 1921

Question ID : **26433055190**
Option 1 ID : **264330215747**
Option 2 ID : **264330215745**
Option 3 ID : **264330215744**
Option 4 ID : **264330215746**
Status : **Answered**
Chosen Option : **3**

Q.43 **_____ is characterized by abundant dissolved oxygen, sunlight, nutrients, generally high wave energies and water motion, and, in the intertidal subzone, alternating submergence and exposure.**

Ans
✗ 1. The Lentic Zone
✗ 2. The Limnetic Zone
✓ 3. The Littoral Zone
✗ 4. The Benthic Zone

Question ID : **26433064210**
Option 1 ID : **264330251433**
Option 2 ID : **264330251434**
Option 3 ID : **264330251432**
Option 4 ID : **264330251435**
Status : **Not Answered**
Chosen Option : **--**

Q.44 **The first Indian who won a medal in World Athletics Championship is_____.**

Ans
✗ 1. Neeraj Chopra
✓ 2. Anju Bobby George
✗ 3. Murali Sreeshankar
✗ 4. Annu Rani

Question ID : **264330109687**
Option 1 ID : **264330431026**
Option 2 ID : **264330431025**
Option 3 ID : **264330431027**
Option 4 ID : **264330431028**
Status : **Answered**
Chosen Option : **1**

Q.45 **Which ecosystem is the only one that does NOT thrive on solar energy?**

Ans
✗ 1. Marine organisms
✗ 2. Phytoplanktons
✓ 3. Deep sea hydro-thermal ecosystem
✗ 4. Nitrogen fixing bacteria

Question ID : **26433086751**
Option 1 ID : **264330340647**
Option 2 ID : **264330340646**
Option 3 ID : **264330340648**
Option 4 ID : **264330340645**
Status : **Not Answered**
Chosen Option : **--**

Adda247 GET IT ON Google Play

Q.46 Nauroz is celebrated by which of the following communities in India?

Ans
✗ 1. Buddhist
✗ 2. Jain
✗ 3. Sikh
✓ 4. Parsi

Question ID : **264330164803**
Option 1 ID : **264330646342**
Option 2 ID : **264330646341**
Option 3 ID : **264330646339**
Option 4 ID : **264330646340**
Status : **Not Answered**
Chosen Option : **--**

Q.47 Match the columns.

Seaport	State
1. Tuticorin Port	a. West Bengal
2. Haldia Port	b. Tamil Nadu
3. Mangalore Port	c. Karnataka

Ans
✓ 1. 1-b, 2-a, 3-c
✗ 2. 1-a, 2-b, 3-c
✗ 3. 1-c, 2-a, 3-b
✗ 4. 1-c, 2-b, 3-a

Question ID : **264330132721**
Option 1 ID : **264330519980**
Option 2 ID : **264330519979**
Option 3 ID : **264330519981**
Option 4 ID : **264330519982**
Status : **Answered**
Chosen Option : **1**

Q.48 Aluna Kabuini is associated with which of the following dances?

Ans
✗ 1. Mohiniyattam
✗ 2. Kathak
✓ 3. Manipuri
✗ 4. Sattriya

Question ID : **264330164797**
Option 1 ID : **264330646316**
Option 2 ID : **264330646315**
Option 3 ID : **264330646317**
Option 4 ID : **264330646318**
Status : **Not Answered**
Chosen Option : **--**

Adda247 GET IT ON Google Play

Q.49 Identify the INCORRECT statement for the universal law of gravitation.

Ans
✗ 1. It is the force that binds us to earth
✓ 2. It is the force causing tides due to the stars and earth
✗ 3. It is the forces that assists motion of the moon around earth
✗ 4. It is the force keeps motion of planets around the Sun

Question ID : **264330103818**
Option 1 ID : **264330407573**
Option 2 ID : **264330407576**
Option 3 ID : **264330407574**
Option 4 ID : **264330407575**
Status : **Not Answered**
Chosen Option : **--**

Q.50 In the Interim Government formed on 2 September 1946, Liaquat Ali Khan was given the charge of:

Ans
✗ 1. the Home Ministry
✓ 2. the Finance Ministry
✗ 3. the External Affairs Ministry
✗ 4. the Defence Ministry

Question ID : **264330106645**
Option 1 ID : **264330418881**
Option 2 ID : **264330418882**
Option 3 ID : **264330418883**
Option 4 ID : **264330418884**
Status : **Not Answered**
Chosen Option : **--**

Section : **Quantitative Aptitude**

Adda247

Q.1

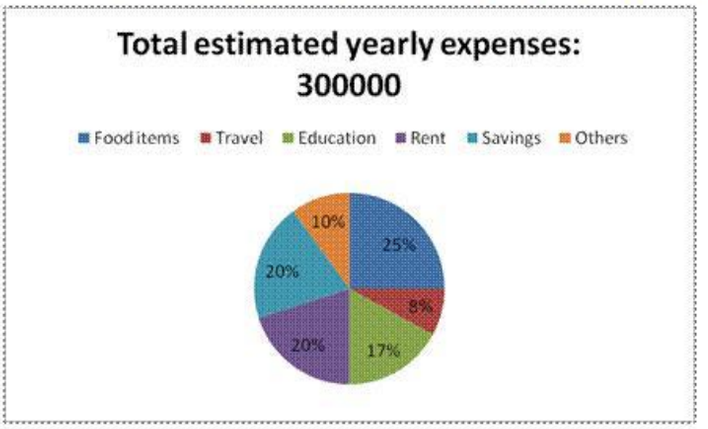

Study the following pie chart and answer the below question:

How much per cent is more expense on rent than the expense on others?

Ans
1. 10%
2. 150%
3. 50%
4. 100%

Question ID : **264330158397**
Option 1 ID : **264330620947**
Option 2 ID : **264330620950**
Option 3 ID : **264330620948**
Option 4 ID : **264330620949**
Status : **Answered**
Chosen Option : **4**

Q.2 A person sold two cars for ₹60,000 each. On one, he gained 20% while on the other he lost 20%. Find the percentage of his gain or loss.

Ans
1. Gain 4%
2. Loss 4%
3. Loss 2%
4. No profit and no loss

Question ID : **264330130383**
Option 1 ID : **264330510645**
Option 2 ID : **264330510644**
Option 3 ID : **264330510646**
Option 4 ID : **264330510643**
Status : **Answered**
Chosen Option : **2**

Q.3 The LCM of 96, 132 and 438 is:

Ans
1. 86084
2. 67055
3. 85046
4. 77088

Question ID : **26433064884**
Option 1 ID : **264330254129**
Option 2 ID : **264330254131**
Option 3 ID : **264330254128**
Option 4 ID : **264330254130**
Status : **Answered**
Chosen Option : **4**

Adda247 GET IT ON Google Play

Q.4 **Three candidates contested an election and won 1136, 7636 and 11628 votes, respectively. What percentage of the total votes did the winning candidate get?**

Ans
✗ 1. 45
✗ 2. 49
✗ 3. 33
✓ 4. 57

Question ID : **264330145050**
Option 1 ID : **264330568457**
Option 2 ID : **264330568456**
Option 3 ID : **264330568458**
Option 4 ID : **264330568455**
Status : **Not Answered**
Chosen Option : **--**

Q.5 **Ram has 12 hens and 5 cows, Shyam has 18 hens and 9 cows, Preetham has 4 hens and 8 cows, and Vinay has 10 hens and 7 cows. Who has a greater ratio of hens to cows?**

Ans
✗ 1. Preetham
✗ 2. Shyam
✓ 3. Ram
✗ 4. Vinay

Question ID : **264330104253**
Option 1 ID : **264330409316**
Option 2 ID : **264330409313**
Option 3 ID : **264330409314**
Option 4 ID : **264330409315**
Status : **Answered**
Chosen Option : **3**

Q.6 **A sphere and another solid hemisphere have the same surface area. The ratio of their volumes is:**

Ans
✗ 1. $2\sqrt{3} : 8$
✗ 2. $3\sqrt{3} : 8$
✓ 3. $3\sqrt{3} : 4$
✗ 4. $\sqrt{3} : 4$

Question ID : **264330123007**
Option 1 ID : **264330482093**
Option 2 ID : **264330482094**
Option 3 ID : **264330482092**
Option 4 ID : **264330482091**
Status : **Answered**
Chosen Option : **2**

Adda247 GET IT ON Google Play

Q.7 The curved surface area of a solid cylinder of height 15 cm is 660 cm^2. What is the volume (in cm^3) of the cylinder? (Take $\pi = \frac{22}{7}$)

Ans
1. 2060
2. 2540
3. 2310 ✔
4. 3210

Question ID : **264330145115**
Option 1 ID : **264330568717**
Option 2 ID : **264330568715**
Option 3 ID : **264330568716**
Option 4 ID : **264330568718**
Status : **Answered**
Chosen Option : **3**

Q.8 The total surface area of a cone whose radius is 3 cm and height is 4 cm is:

Ans
1. $\frac{425}{7}$ cm^2
2. $\frac{501}{9}$ cm^2
3. $\frac{475}{8}$ cm^2
4. $\frac{528}{7}$ cm^2 ✔

Question ID : **264330103752**
Option 1 ID : **264330407313**
Option 2 ID : **264330407315**
Option 3 ID : **264330407314**
Option 4 ID : **264330407316**
Status : **Answered**
Chosen Option : **4**

Q.9 Julie and Soma start from the same point and walk in opposite directions. Julie walks 4 km/h faster than Soma. After 4 hours they are 40 km apart. How fast did each walk?

Ans
1. Julie – 8 km/h; Soma – 4 km/h
2. Julie – 7 km/h; Soma – 3 km/h ✔
3. Julie – 9 km/h; Soma – 5 km/h
4. Julie – 10 km/h; Soma – 6 km/h

Question ID : **264330103741**
Option 1 ID : **264330407270**
Option 2 ID : **264330407269**
Option 3 ID : **264330407271**
Option 4 ID : **264330407272**
Status : **Answered**
Chosen Option : **4**

Adda247 GET IT ON Google Play

Q.10 **Arbind has 650 kg of wheat. A part of which he sells at 9% profit and the rest at 19% profit to get 15% profit on the whole. What is the quantity (in kg) of wheat sold by Arbind at 9% profit?**

Ans
✔ 1. 260
✘ 2. 195
✘ 3. 455
✘ 4. 390

Question ID : **264330108980**
Option 1 ID : **264330428197**
Option 2 ID : **264330428199**
Option 3 ID : **264330428200**
Option 4 ID : **264330428198**
Status : **Answered**
Chosen Option : **1**

Q.11 **What is the LCM of 0.15, 0.18 and 0.45?**

Ans
✔ 1. 0.9
✘ 2. 0.09
✘ 3. 0.81
✘ 4. 0.6

Question ID : **26433063279**
Option 1 ID : **264330247770**
Option 2 ID : **264330247769**
Option 3 ID : **264330247771**
Option 4 ID : **264330247768**
Status : **Answered**
Chosen Option : **2**

Q.12 **A train of length 180 m takes 40 seconds to cross a tunnel of length 500 m. What is the speed of the train, in km/h?**

Ans
✘ 1. 71.2
✔ 2. 61.2
✘ 3. 80.5
✘ 4. 52.5

Question ID : **264330145033**
Option 1 ID : **264330568389**
Option 2 ID : **264330568388**
Option 3 ID : **264330568390**
Option 4 ID : **264330568387**
Status : **Answered**
Chosen Option : **2**

Q.13 Find the value of $\frac{\sin^2 39^\circ+\sin^2(90^\circ-39^\circ)}{\cos^2 35^\circ+\cos^2(90^\circ-35^\circ)}+3\tan 25^\circ \tan 75^\circ$:

Ans
1. 2
2. 4
3. 3
4. 1

Question ID : **264330158422**
Option 1 ID : **264330621049**
Option 2 ID : **264330621047**
Option 3 ID : **264330621048**
Option 4 ID : **264330621050**
Status : **Answered**
Chosen Option : **3**

Q.14 Which of the following ratios is the greatest?

Ans
1. 2 : 5
2. 7 : 10
3. 5 : 6
4. 1 : 3

Question ID : **264330145075**
Option 1 ID : **264330568556**
Option 2 ID : **264330568558**
Option 3 ID : **264330568557**
Option 4 ID : **264330568555**
Status : **Answered**
Chosen Option : **3**

Q.15 Find the LCM of 20, 30, 45 and 65.

Ans
1. 2000
2. 2340
3. 2240
4. 180

Question ID : **26433063435**
Option 1 ID : **264330248393**
Option 2 ID : **264330248394**
Option 3 ID : **264330248392**
Option 4 ID : **264330248395**
Status : **Answered**
Chosen Option : **2**

Q.16 The greatest possible length that can be used to measure exactly the lengths of 3 m 15 cm, 5 m, and 6 m 85 cm is:

Ans
1. 9 cm
2. 11 cm
3. 7 cm
4. 5 cm

Question ID : **26433091512**
Option 1 ID : **264330359415**
Option 2 ID : **264330359416**
Option 3 ID : **264330359414**
Option 4 ID : **264330359413**
Status : **Answered**
Chosen Option : **4**

Adda247 GET IT ON Google Play

Q.17 If $\frac{x}{4y} = \frac{3}{4}$, then the value of $\frac{2x + 3y}{x - 2y}$ is:

Ans
1. 7
2. 9
3. 6
4. 8

Question ID : **264330157771**
Option 1 ID : **264330618444**
Option 2 ID : **264330618446**
Option 3 ID : **264330618443**
Option 4 ID : **264330618445**
Status : **Answered**
Chosen Option : **2**

Q.18 The difference between a discount of 30% on ₹5,000 and two successive discounts of 15% and 25% on the same amount is:

Ans
1. ₹315.50
2. ₹350.50
3. ₹312.50
4. ₹412.50

Question ID : **264330104509**
Option 1 ID : **264330410337**
Option 2 ID : **264330410340**
Option 3 ID : **264330410338**
Option 4 ID : **264330410339**
Status : **Answered**
Chosen Option : **3**

Q.19 Two circles with centres P and Q of radii 6 cm and 4 cm, respectively, touch each other internally. If the perpendicular bisector of PQ meets the bigger circle in A and B, then the value of AB is:

Ans
1. $\sqrt{5}$ cm
2. $2\sqrt{35}$ cm
3. $\sqrt{35}$ cm
4. $2\sqrt{5}$ cm

Question ID : **264330163483**
Option 1 ID : **264330641194**
Option 2 ID : **264330641192**
Option 3 ID : **264330641191**
Option 4 ID : **264330641193**
Status : **Answered**
Chosen Option : **4**

Adda247 GET IT ON Google Play

Q.20 **The monthly income of an employee was ₹26,500 and his monthly expenditure was ₹22,000. Next year his income increased by 20% and his expenditure increased by 15%. Find the percentage increase in his savings.**

Ans

✗ 1. $44\frac{7}{9}\%$

✗ 2. $44\frac{8}{9}\%$

✗ 3. $44\frac{5}{9}\%$

✓ 4. $44\frac{4}{9}\%$

Question ID : **264330157712**
Option 1 ID : **264330618209**
Option 2 ID : **264330618210**
Option 3 ID : **264330618208**
Option 4 ID : **264330618207**
Status : **Answered**
Chosen Option : **4**

Q.21 **Find the value of sin (50 ° + A) - cos (40 ° - A).**

Ans

✗ 1. 2

✓ 2. 0

✗ 3. −1

✗ 4. 1

Question ID : **264330157748**
Option 1 ID : **264330618354**
Option 2 ID : **264330618351**
Option 3 ID : **264330618353**
Option 4 ID : **264330618352**
Status : **Answered**
Chosen Option : **2**

Q.22 **A sum amounts to ₹7,656 in 4 years and to ₹8,120 in 5 years at a certain simple interest rate per cent per annum. The rate of interest is:**

Ans

✗ 1. 4%

✗ 2. 3%

✗ 3. 7%

✓ 4. 8%

Question ID : **264330165156**
Option 1 ID : **264330647723**
Option 2 ID : **264330647725**
Option 3 ID : **264330647724**
Option 4 ID : **264330647726**
Status : **Answered**
Chosen Option : **4**

Q.23 If $a - \frac{1}{a} = 4$, then the value of $a + \frac{1}{a}$ is:

Ans
1. $5\sqrt{5}$
2. $4\sqrt{5}$
3. $2\sqrt{5}$
4. $3\sqrt{5}$

Question ID : **264330157764**
Option 1 ID : **264330618418**
Option 2 ID : **264330618417**
Option 3 ID : **264330618415**
Option 4 ID : **264330618416**
Status : **Answered**
Chosen Option : **3**

Q.24 Vipin can do a piece of work in 2 days; Vaibhav can do the same work in 3 days and Chirag can do the same work in 6 days. If they start working together, how many days will they take to complete the work?

Ans
1. 3
2. 1
3. 5
4. 4

Question ID : **264330102374**
Option 1 ID : **264330401963**
Option 2 ID : **264330401964**
Option 3 ID : **264330401961**
Option 4 ID : **264330401962**
Status : **Answered**
Chosen Option : **2**

Q.25 Two successive discounts of 30% and 20% are equivalent to a single discount of:

Ans
1. 44%
2. 52%
3. 45%
4. 50%

Question ID : **264330129421**
Option 1 ID : **264330507050**
Option 2 ID : **264330507053**
Option 3 ID : **264330507052**
Option 4 ID : **264330507051**
Status : **Answered**
Chosen Option : **1**

Adda247 GET IT ON Google Play

Q.26 The LCM of $x^2 - 8x + 15$ and $x^2 - 5x + 6$ is:

Ans
✗ 1. $(x-2)(x-3)^2(x-5)$
✗ 2. $(x+5)(x+2)(x+3)$
✗ 3. $(x+5)(x-2)(x-3)$
✓ 4. $(x-5)(x-2)(x-3)$

Question ID : **26433063990**
Option 1 ID : **264330250554**
Option 2 ID : **264330250555**
Option 3 ID : **264330250552**
Option 4 ID : **264330250553**
Status : **Answered**
Chosen Option : **4**

Q.27 The average of 45 numbers was found to be 39. Later on, it was detected that a number 65 was misread as 56. Find the correct average of the given numbers.

Ans
✓ 1. 39.2
✗ 2. 37.2
✗ 3. 38.2
✗ 4. 36.2

Question ID : **264330104283**
Option 1 ID : **264330409436**
Option 2 ID : **264330409434**
Option 3 ID : **264330409435**
Option 4 ID : **264330409433**
Status : **Answered**
Chosen Option : **1**

Q.28 Robert takes twice as much time as Tom and thrice as much time as George to complete a work. If working together, they can complete it in 23 hours, then find the time that Tom will take to complete the work.

Ans
✗ 1. 46 hours
✓ 2. 69 hours
✗ 3. 11 hours
✗ 4. 39 hours

Question ID : **26433083054**
Option 1 ID : **264330326051**
Option 2 ID : **264330326050**
Option 3 ID : **264330326052**
Option 4 ID : **264330326049**
Status : **Answered**
Chosen Option : **2**

Adda247

Adda247 GET IT ON Google Play

Q.29 **Two metallic balls P and Q are such that the diameter of P is four times the diameter of Q. What is the ratio between the volumes of P and Q?**

Ans
✗ 1. $32:1$
✗ 2. $16:1$
✗ 3. $8:1$
✓ 4. $64:1$

Question ID : **264330104212**
Option 1 ID : **264330409151**
Option 2 ID : **264330409150**
Option 3 ID : **264330409149**
Option 4 ID : **264330409152**
Status : **Answered**
Chosen Option : **4**

Q.30 **A runner runs a 750-metre race in 54 seconds. Find the runner's speed (in km/h).**

Ans
✗ 1. 40
✗ 2. 30
✗ 3. 14
✓ 4. 50

Question ID : **264330145069**
Option 1 ID : **264330568533**
Option 2 ID : **264330568532**
Option 3 ID : **264330568531**
Option 4 ID : **264330568534**
Status : **Answered**
Chosen Option : **4**

Q.31 **Out of two concentric circles, the radius of the outer circle is 6 cm and the chord PQ of the length 10 cm is a tangent to the inner circle. Find the radius (in cm) of the inner circle.**

Ans
✗ 1. 4
✗ 2. $\sqrt{7}$
✗ 3. $\sqrt{13}$
✓ 4. $\sqrt{11}$

Question ID : **264330163484**
Option 1 ID : **264330641198**
Option 2 ID : **264330641195**
Option 3 ID : **264330641197**
Option 4 ID : **264330641196**
Status : **Answered**
Chosen Option : **4**

Adda247 GET IT ON Google Play

Q.32 **Simplify the following.**
9 × 2 ÷ 3 of 24 - 3 ÷ 2 × (6 - 7) × 2 + 3 ÷ 3 of 5

Ans
✗ 1. 3
✗ 2. $\frac{9}{20}$
✗ 3. 4
✓ 4. $\frac{69}{20}$

Question ID : **26433073054**
Option 1 ID : **264330286410**
Option 2 ID : **264330286409**
Option 3 ID : **264330286411**
Option 4 ID : **264330286408**
Status : **Answered**
Chosen Option : **4**

Q.33 **What will be the area of a plot of quadrilateral shape, one of whose diagonals is 20 m and lengths of the perpendiculars from the opposite vertices on it are 12 m and 18 m, respectively?**

Ans
✗ 1. 400 m^2
✗ 2. 250 m^2
✗ 3. 200 m^2
✓ 4. 300 m^2

Question ID : **264330145136**
Option 1 ID : **264330568802**
Option 2 ID : **264330568800**
Option 3 ID : **264330568799**
Option 4 ID : **264330568801**
Status : **Not Answered**
Chosen Option : **--**

Q.34 In a survey, 200 respondents were asked whether they owned a vehicle or not. Their responses are tabulated below. What percentage of respondents do NOT own a car?

		Men	Women
Own Vehicle	Scooter	30	20
	Car	25	10
	Both	15	5
Do not own vehicle		50	45

Ans
✗ 1. 68.5%
✗ 2. 75%
✗ 3. 65%
✓ 4. 72.5%

Question ID : **264330167240**
Option 1 ID : **264330655956**
Option 2 ID : **264330655958**
Option 3 ID : **264330655955**
Option 4 ID : **264330655957**
Status : **Not Answered**
Chosen Option : **--**

Adda247 GET IT ON Google Play

Q.35 Study the given table and answer the question that follows.

The table shows the number of students studying in six different classes of six different schools.

School	Class V	Class VI	Class VII	Class VIII	Class IX	Class X
P	152	160	145	156	147	144
Q	148	166	150	155	157	143
R	161	152	140	145	143	165
S	159	142	149	140	142	168
T	147	144	158	163	154	150
U	150	160	162	160	161	140
Total	917	924	904	919	904	910

The number of students studying in class VII from school U is what percentage of the total number of students from all the classes together from that school (rounded off to 2 digits after decimal)?

Ans
1. 16.48%
2. 18.25%
3. 15.63%
4. 17.36%

Question ID : **264330145101**
Option 1 ID : **264330568660**
Option 2 ID : **264330568662**
Option 3 ID : **264330568659**
Option 4 ID : **264330568661**
Status : **Answered**
Chosen Option : **4**

Q.36 Study the following table carefully and answer the questions based on it.

The following table shows the domestic sales of vehicles of four manufacturers from 2010 to 2015.

Manufacturer	2010	2011	2012	2013	2014	2015
A	560000	580000	600000	620000	650000	680000
B	540000	590000	570000	630000	710000	550000
C	610000	580000	620000	680000	690000	630000
D	630000	570000	700000	690000	700000	640000

With respect to which of the following combinations, is the sales of vehicles lowest over the given period?

Ans
1. A, 2010
2. B, 2015
3. B, 2010
4. A, 2011

Question ID : **26433074318**
Option 1 ID : **264330291393**
Option 2 ID : **264330291395**
Option 3 ID : **264330291392**
Option 4 ID : **264330291394**
Status : **Not Answered**
Chosen Option : **--**

Adda247 GET IT ON Google Play

Q.37 If $\sin\theta + \cos\theta = \frac{\sqrt{11}}{3}$, then what is $\sin\theta - \cos\theta$?

Ans

✗ 1. $\frac{\sqrt{7}}{4}$

✓ 2. $\frac{\sqrt{7}}{3}$

✗ 3. $\frac{\sqrt{5}}{3}$

✗ 4. $\frac{\sqrt{5}}{2}$

Question ID : **264330130415**
Option 1 ID : **264330510772**
Option 2 ID : **264330510774**
Option 3 ID : **264330510771**
Option 4 ID : **264330510773**
Status : **Answered**
Chosen Option : **3**

Q.38 **The following table shows the marks obtained out of 100, by 5 students in 5 different subjects.**

Students	Hindi	English	Maths	Science	Social
Ravi	78	84	88	75	79
Abhishek	84	86	78	89	80
Ayush	88	80	90	82	85
Rohit	72	85	88	89	78
Aryan	86	88	77	79	89

What are the total marks scored by Ayush in all the subjects?

Ans

✗ 1. 435

✗ 2. 465

✗ 3. 445

✓ 4. 425

Question ID : **264330158617**
Option 1 ID : **264330621828**
Option 2 ID : **264330621830**
Option 3 ID : **264330621829**
Option 4 ID : **264330621827**
Status : **Answered**
Chosen Option : **4**

Adda247 GET IT ON Google Play

Q.39 **A family earns ₹75,000, out of which 10% is saved. 30% of the expenditure is incurred on education, while ₹30,375 is spent on health and the remaining amount is spent on food. What is the percentage of food expenditure to the total income?**

Ans
✗ 1. 32.5%
✓ 2. 22.5%
✗ 3. 20%
✗ 4. 21.5%

Question ID : **264330103314**
Option 1 ID : **264330405562**
Option 2 ID : **264330405564**
Option 3 ID : **264330405563**
Option 4 ID : **264330405561**
Status : **Not Answered**
Chosen Option : **--**

Q.40 **Study the given table and answer the question that follows.**
The table shows the number of employees in five different organisations A, B, C, D and E in different departments.

Dept ↓ Org→	A	B	C	D	E
HR	1050	1015	976	888	1004
Finance	1017	960	786	1025	963
Marketing	1382	1384	1275	1300	1290
Production	1542	1545	4550	1570	1580
Accounts	786	745	801	800	735
Legal	48	54	36	30	53
Total	5825	5703	5424	5613	5625

Which organisation has maximum number of employees?

Ans
✓ 1. A
✗ 2. B
✗ 3. D
✗ 4. E

Question ID : **264330157715**
Option 1 ID : **264330618219**
Option 2 ID : **264330618220**
Option 3 ID : **264330618221**
Option 4 ID : **264330618222**
Status : **Answered**
Chosen Option : **1**

Q.41 **Find the amount (integral value only) if a sum of ₹6,500 is being borrowed at 10% interest per annum for 2 years if interest is compounded half-yearly.**

Ans
✗ 1. ₹8,250
✗ 2. ₹7,650
✗ 3. ₹8,150
✓ 4. ₹7,900

Question ID : **264330145056**
Option 1 ID : **264330568481**
Option 2 ID : **264330568480**
Option 3 ID : **264330568482**
Option 4 ID : **264330568479**
Status : **Answered**
Chosen Option : **4**

Adda247 GET IT ON Google Play

Q.42 **A can do a certain piece of work in 2.4 times the number of days in which B and C together can do it. If A and B together can do the said piece of work in 27 days and C alone can do it in 75 days, then how many days will B take to do this piece of work alone?**

Ans
✗ 1. 54
✗ 2. 48
✓ 3. 45
✗ 4. 42

Question ID : **264330114535**
Option 1 ID : **264330450228**
Option 2 ID : **264330450226**
Option 3 ID : **264330450225**
Option 4 ID : **264330450227**
Status : **Not Answered**
Chosen Option : **--**

Q.43 **Two circles touch each other externally at C. AB is a direct common tangent to the two circles, A and B are points of contact and ∠CAB = 55°. Then ∠ACB is:**

Ans
✗ 1. 35°
✓ 2. 90°
✗ 3. 55°
✗ 4. 45°

Question ID : **264330165663**
Option 1 ID : **264330649732**
Option 2 ID : **264330649733**
Option 3 ID : **264330649731**
Option 4 ID : **264330649734**
Status : **Not Answered**
Chosen Option : **--**

Q.44 The following table shows the data of 10th grade students of Portland High school.

	Boys	Girls
Enrolled in Science	25	20
Not enrolled in Science	20	30

What is the approximate percentage of the 10th grade boys of Portland High school who are NOT enrolled in Science?

Ans
✗ 1. 22.22%
✗ 2. 55.55%
✗ 3. 33.33%
✓ 4. 44.44%

Question ID : **264330167243**
Option 1 ID : **264330655970**
Option 2 ID : **264330655968**
Option 3 ID : **264330655967**
Option 4 ID : **264330655969**
Status : **Answered**
Chosen Option : **4**

Adda247 GET IT ON Google Play

Q.45

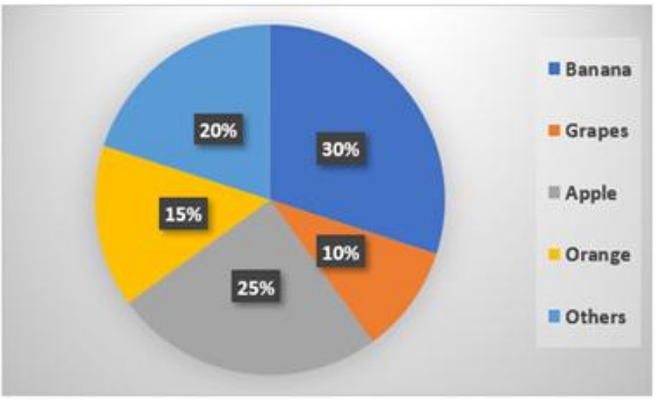

Study the given pie-chart and answer the question that follows.
The pie-chart shows the sale of different fruits in a shop in a day.

If a total of 1200 kg of fruits were sold in a day, find the difference between sales of grapes and oranges (in kg).

Ans
✔ 1. 60
✘ 2. 55
✘ 3. 65
✘ 4. 45

Question ID : **264330157736**
Option 1 ID : **264330618305**
Option 2 ID : **264330618304**
Option 3 ID : **264330618306**
Option 4 ID : **264330618303**
Status : **Answered**
Chosen Option : **1**

Q.46 Study the given table chart carefully and answer the question that follows.
The given table represents the number of employees in five different organisations, i.e., A, B, C, D and E in 2019, 2020, 2021 and 2022.

Organisation	Years			
	2019	2020	2021	2022
A	4000	7800	2600	5200
B	3800	9200	9100	7300
C	4500	5500	7800	3250
D	7000	3800	8000	4650
E	6600	6200	7600	2880

The ratio of the number of employees in 2019 in organisations D and E taken together to that in 2021 in the same organisations is:

Ans
✘ 1. 9 : 14
✘ 2. 39 : 34
✘ 3. 14 : 9
✔ 4. 34 : 39

Question ID : **264330165171**
Option 1 ID : **264330647785**
Option 2 ID : **264330647784**
Option 3 ID : **264330647786**
Option 4 ID : **264330647783**
Status : **Answered**
Chosen Option : **4**

Adda247 GET IT ON Google Play

Q.47 If $\tan\theta + \cot\theta = 2$, θ is an acute angle, then find the value of $2\tan^{25}\theta + 3\cot^{20}\theta + 5\tan^{30}\theta\cot^{15}\theta$.

Ans
1. 8
2. 6
3. 10
4. 12

Question ID : **264330145126**
Option 1 ID : **264330568760**
Option 2 ID : **264330568759**
Option 3 ID : **264330568761**
Option 4 ID : **264330568762**
Status : **Not Answered**
Chosen Option : **--**

Q.48 In an equilateral △PQR, S is point on the side QR such that QR = 3QS. If PQ = 9 cm, then what will be the length (in cm) of PS?

Ans
1. $\sqrt{60}$
2. $\sqrt{63}$
3. $\sqrt{62}$
4. $\sqrt{61}$

Question ID : **264330165691**
Option 1 ID : **264330649843**
Option 2 ID : **264330649846**
Option 3 ID : **264330649845**
Option 4 ID : **264330649844**
Status : **Not Answered**
Chosen Option : **--**

Q.49 By selling a table for ₹1,596, Aarav loses 24%. At what price (in ₹) should he sell it to gain 24%?

Ans
1. 3196
2. 3024
3. 1979
4. 2604

Question ID : **264330102341**
Option 1 ID : **264330401830**
Option 2 ID : **264330401831**
Option 3 ID : **264330401829**
Option 4 ID : **264330401832**
Status : **Answered**
Chosen Option : **4**

Adda247 GET IT ON Google Play

Q.50 **What will be the least number which when doubled will be exactly divisible by 12, 14, 16 and 18?**

Ans
✗ 1. 636
✗ 2. 428
✓ 3. 504
✗ 4. 226

Question ID : **26433075091**
Option 1 ID : **264330294455**
Option 2 ID : **264330294453**
Option 3 ID : **264330294454**
Option 4 ID : **264330294452**
Status : **Answered**
Chosen Option : **3**

Section : **English Comprehension**

Q.1 **Select the most appropriate ANTONYM for the highlighted word.**
They drank some spurious drink and fainted.

Ans
✗ 1. curious
✗ 2. artificial
✗ 3. nefarious
✓ 4. genuine

Question ID : **264330120740**
Option 1 ID : **264330473176**
Option 2 ID : **264330473175**
Option 3 ID : **264330473177**
Option 4 ID : **264330473178**
Status : **Not Answered**
Chosen Option : **--**

Q.2 **Select the option that can be used as a one-word substitute for the underlined group of words.**

Children and adolescents with <u>a morbid compulsion to steal</u> experience a growing sense of tension just before stealing, followed by pleasure, relief or gratification during or just after stealing.

Ans
✗ 1. Pyromania
✓ 2. Kleptomania
✗ 3. Dipsomania
✗ 4. Megalomania

Question ID : **26433088834**
Option 1 ID : **264330348889**
Option 2 ID : **264330348892**
Option 3 ID : **264330348891**
Option 4 ID : **264330348890**
Status : **Answered**
Chosen Option : **2**

Adda247 GET IT ON Google Play

Q.3 **Select the most appropriate idiom for the given situation focusing on the underlined segment.**

I know every detail of his accident because I <u>heard the facts directly</u> from him.

Ans
- ✗ 1. Speak of the devil
- ✗ 2. Get something out of your system
- ✗ 3. Pour one's heart out
- ✓ 4. Straight from horse's mouth

Question ID : **264330163407**
Option 1 ID : **264330640909**
Option 2 ID : **264330640908**
Option 3 ID : **264330640907**
Option 4 ID : **264330640910**
Status : **Answered**
Chosen Option : **4**

Q.4 **Select the option that can be used as a one-word substitute for the given group of words.**
Study of coins

Ans
- ✗ 1. Philately
- ✗ 2. Antiquary
- ✓ 3. Numismatics
- ✗ 4. Apothecary

Question ID : **26433088808**
Option 1 ID : **264330348787**
Option 2 ID : **264330348786**
Option 3 ID : **264330348788**
Option 4 ID : **264330348785**
Status : **Answered**
Chosen Option : **3**

Q.5 **Select the most appropriate option that can substitute the underlined segment in the given sentence. If there is no need to substitute it, select 'No substitution'.**
The teacher asked the students to <u>be quite</u> during the exam.

Ans
- ✗ 1. No substitution
- ✓ 2. be quiet
- ✗ 3. have quiet
- ✗ 4. been quiet

Question ID : **264330137494**
Option 1 ID : **264330538598**
Option 2 ID : **264330538595**
Option 3 ID : **264330538597**
Option 4 ID : **264330538596**
Status : **Answered**
Chosen Option : **2**

Adda247 GET IT ON Google Play

Q.6 **Select the most appropriate option that can substitute the underlined segment in the given sentence.**

The platter was <u>insipid</u>, so we refused to pay the bill.

Ans
- ✗ 1. full of flavours
- ✗ 2. filled with dirt
- ✗ 3. full of spices
- ✓ 4. lacking taste

Question ID : **26433099886**
Option 1 ID : **264330392135**
Option 2 ID : **264330392134**
Option 3 ID : **264330392133**
Option 4 ID : **264330392136**
Status : **Not Answered**
Chosen Option : **--**

Q.7 **Select the most appropriate meaning of the underlined idiom.**
Doctors are raising <u>hue and cry</u> against the RTH bill.

Ans
- ✗ 1. Enquire
- ✓ 2. Protest
- ✗ 3. Postpone
- ✗ 4. Abandon

Question ID : **264330139489**
Option 1 ID : **264330546388**
Option 2 ID : **264330546387**
Option 3 ID : **264330546390**
Option 4 ID : **264330546389**
Status : **Answered**
Chosen Option : **1**

Q.8 **Select the most appropriate meaning of the underlined idiom.**

Technology has become <u>a part and parcel</u> of modern lifestyle.

Ans
- ✗ 1. an obstacle
- ✗ 2. a myth
- ✗ 3. a useless part
- ✓ 4. an integral part

Question ID : **26433099086**
Option 1 ID : **264330388978**
Option 2 ID : **264330388980**
Option 3 ID : **264330388977**
Option 4 ID : **264330388979**
Status : **Answered**
Chosen Option : **4**

Adda247 GET IT ON Google Play

Q.9 Select the most appropriate synonym of the given word.

Major

Ans
1. Diligent
2. Shallow
3. Considerable
4. Creviced

Question ID : **264330120279**
Option 1 ID : **264330471369**
Option 2 ID : **264330471370**
Option 3 ID : **264330471368**
Option 4 ID : **264330471367**
Status : **Answered**
Chosen Option : **1**

Q.10 Select the most appropriate option to fill in the blank.

Being courteous _____ costs you nothing.

Ans
1. No article required
2. an
3. a
4. the

Question ID : **264330145276**
Option 1 ID : **264330569362**
Option 2 ID : **264330569361**
Option 3 ID : **264330569360**
Option 4 ID : **264330569359**
Status : **Answered**
Chosen Option : **4**

Q.11 Select the most appropriate meaning of the given idiom.
Hear someone out

Ans
1. Let someone complete what they are saying
2. Hear from far away
3. Dismiss someone from listening to you
4. Keep someone out

Question ID : **264330137448**
Option 1 ID : **264330538417**
Option 2 ID : **264330538416**
Option 3 ID : **264330538415**
Option 4 ID : **264330538418**
Status : **Answered**
Chosen Option : **1**

Adda247 GET IT ON Google Play

Q.12 Select the most appropriate ANTONYM of the given word.

Ethical

Ans
1. Discord
2. Joyous
3. Mourning
4. Immoral ✔

Question ID : **264330163377**
Option 1 ID : **264330640796**
Option 2 ID : **264330640798**
Option 3 ID : **264330640795**
Option 4 ID : **264330640797**
Status : **Not Answered**
Chosen Option : **--**

Q.13 Select the most appropriate synonym of the given word.
Vagrancy

Ans
1. Vagueness
2. Exploration
3. Vagabond ✔
4. Fragrance

Question ID : **26433099848**
Option 1 ID : **264330391989**
Option 2 ID : **264330391992**
Option 3 ID : **264330391991**
Option 4 ID : **264330391990**
Status : **Not Answered**
Chosen Option : **--**

Q.14 Select the most appropriate meaning of the given idiom.
Build castles in the air

Ans
1. To make useless efforts
2. To talk pointlessly
3. To make imaginary schemes ✔
4. To build a palatial house

Question ID : **264330117183**
Option 1 ID : **264330460793**
Option 2 ID : **264330460795**
Option 3 ID : **264330460794**
Option 4 ID : **264330460796**
Status : **Answered**
Chosen Option : **3**

Adda247 GET IT ON Google Play

Q.15 Select the most appropriate meaning of the given idiom.

Bite your tongue

Ans
- ✗ 1. To scold someone verbally
- ✗ 2. To drink very heavily
- ✓ 3. To avoid saying something
- ✗ 4. To have something explored

Question ID : **26433092310**
Option 1 ID : **264330362538**
Option 2 ID : **264330362537**
Option 3 ID : **264330362539**
Option 4 ID : **264330362540**
Status : **Answered**
Chosen Option : **3**

Q.16 Select the option that will improve the underlined part of the given sentence. In case no improvement is needed, select 'No improvement required'.
Lily <u>has dedicate</u> her life towards becoming a doctor.

Ans
- ✗ 1. had dedicate
- ✗ 2. is dedicate
- ✗ 3. No improvement required
- ✓ 4. has dedicated

Question ID : **26433060758**
Option 1 ID : **264330237805**
Option 2 ID : **264330237806**
Option 3 ID : **264330237807**
Option 4 ID : **264330237804**
Status : **Answered**
Chosen Option : **4**

Q.17 Select the most appropriate synonym of the given word.

Diabolical

Ans
- ✓ 1. Malicious
- ✗ 2. Sycophant
- ✗ 3. Celestial
- ✗ 4. Sophisticated

Question ID : **264330163395**
Option 1 ID : **264330640860**
Option 2 ID : **264330640862**
Option 3 ID : **264330640859**
Option 4 ID : **264330640861**
Status : **Not Answered**
Chosen Option : **--**

Adda247 GET IT ON Google Play

Q.18 Select the INCORRECTLY spelt word

Ans
1. Legitimate
2. Exagerate
3. Propagate
4. Promulgate

Question ID : **26433089354**
Option 1 ID : **264330350919**
Option 2 ID : **264330350917**
Option 3 ID : **264330350918**
Option 4 ID : **264330350920**
Status : **Answered**
Chosen Option : **2**

Q.19 Select the most appropriate ANTONYM of the underlined word in the given sentence.

The court <u>absolved</u> the defendant of all charges due to lack of evidence.

Ans
1. accused
2. condemned
3. attacked
4. criticised

Question ID : **264330164569**
Option 1 ID : **264330645464**
Option 2 ID : **264330645466**
Option 3 ID : **264330645463**
Option 4 ID : **264330645465**
Status : **Not Answered**
Chosen Option : **--**

Q.20 Select the correctly spelt sentence.

Ans
1. The country's GDP bloomed despite the ongoing war situation.
2. The country's GDP bloomed dispete the ongoing war situation.
3. The country's GDP bloomed despete the ongoing war sitution
4. The country's GDP bloomed dispite the ongoing war situation.

Question ID : **26433088907**
Option 1 ID : **264330349175**
Option 2 ID : **264330349174**
Option 3 ID : **264330349173**
Option 4 ID : **264330349176**
Status : **Answered**
Chosen Option : **1**

Q.21 Select the most appropriate ANTONYM of the given word.
Calm

Ans
1. Turbulent
2. Shocked
3. Variable
4. Confused

Question ID : **26433099659**
Option 1 ID : **264330391242**
Option 2 ID : **264330391243**
Option 3 ID : **264330391241**
Option 4 ID : **264330391244**
Status : **Answered**
Chosen Option : **4**

Adda247 GET IT ON Google Play

Q.22 **Select the most appropriate option that can substitute the underlined segment in the given sentence. If there is no need to substitute it, select 'No substitution required'.**

The cat climbed a tree and perched itself on a branch.

Ans
- ✗ 1. parched
- ✓ 2. No substitution required
- ✗ 3. perked
- ✗ 4. perished

Question ID : **26433090851**
Option 1 ID : **264330356813**
Option 2 ID : **264330356816**
Option 3 ID : **264330356815**
Option 4 ID : **264330356814**
Status : **Answered**
Chosen Option : **1**

Q.23 **Select the INCORRECTLY spelt word from the underlined words in the following sentence.**
But he waited with the inconceivable patience and persistancy of the race; besides, he was certain, the cat was a creature of absolute convictions and his faith in his deductions never wavered.

Ans
- ✗ 1. inconceivable
- ✗ 2. deductions
- ✗ 3. convictions
- ✓ 4. persistancy

Question ID : **264330141160**
Option 1 ID : **264330552983**
Option 2 ID : **264330552986**
Option 3 ID : **264330552985**
Option 4 ID : **264330552984**
Status : **Answered**
Chosen Option : **4**

Q.24 **The following sentence has been divided into parts. One of them may contain an error. Select the part that contains the error from the given options. If you don't find any error, mark 'No error' as your answer.**
I am sure Helena / would passes / with flying colours.

Ans
- ✓ 1. would passes
- ✗ 2. No error
- ✗ 3. I am sure Helena
- ✗ 4. with flying colours

Question ID : **26433060175**
Option 1 ID : **264330235533**
Option 2 ID : **264330235535**
Option 3 ID : **264330235532**
Option 4 ID : **264330235534**
Status : **Not Answered**
Chosen Option : **--**

Adda247 GET IT ON Google Play

Q.25 **Select the most appropriate option that can substitute the underlined segment in the given sentence.**

The manager noticed a <u>discrepancy</u> between the two audit reports.

Ans
1. deliberate mistake
2. selfish interest
3. major difference ✔
4. great similarity

Question ID : **26433099882**
Option 1 ID : **264330392119**
Option 2 ID : **264330392118**
Option 3 ID : **264330392120**
Option 4 ID : **264330392117**
Status : **Not Answered**
Chosen Option : **--**

Q.26 **Select the most appropriate option that can substitute the underlined segment in the given sentence. If there is no need to substitute it, select 'No substitution required'.**
<u>Despite of</u> an injury, he won the match.

Ans
1. No substitution required
2. In spite off
3. Despite ✔
4. In despite of

Question ID : **26433070776**
Option 1 ID : **264330277563**
Option 2 ID : **264330277561**
Option 3 ID : **264330277560**
Option 4 ID : **264330277562**
Status : **Answered**
Chosen Option : **3**

Q.27 **Identify the error in tense and choose the correct form of the verb in present tense from the following options.**
My teacher often forget the name of students.

Ans
1. was forgetting
2. have been forgetting
3. forgot
4. forgets ✔

Question ID : **26433059189**
Option 1 ID : **264330231634**
Option 2 ID : **264330231633**
Option 3 ID : **264330231632**
Option 4 ID : **264330231635**
Status : **Not Answered**
Chosen Option : **--**

Adda247 GET IT ON Google Play

Q.28 **Select the most appropriate idiom to fill in the blank and complete the meaning of the sentence.**

Most of the ministers are concerned with the _____ of office than the service of man.

Ans
- ✗ 1. leaps and bounds
- ✓ 2. loaves and fishes
- ✗ 3. wear and tear
- ✗ 4. Herculean task

Question ID : **264330120611**
Option 1 ID : **264330472686**
Option 2 ID : **264330472685**
Option 3 ID : **264330472684**
Option 4 ID : **264330472683**
Status : **Not Answered**
Chosen Option : **--**

Q.29 **Select the most appropriate meaning of the given idiom.**
To let the cat out of the bag

Ans
- ✗ 1. To hide the truth
- ✗ 2. To be in a hurry
- ✗ 3. To be careful
- ✓ 4. To reveal a secret

Question ID : **264330139774**
Option 1 ID : **264330547512**
Option 2 ID : **264330547513**
Option 3 ID : **264330547514**
Option 4 ID : **264330547511**
Status : **Answered**
Chosen Option : **4**

Q.30 **Select the most appropriate ANTONYM of the given word.**

Sluggish

Ans
- ✗ 1. Abnormal
- ✗ 2. Utterly
- ✓ 3. Swift
- ✗ 4. Slow

Question ID : **264330163378**
Option 1 ID : **264330640800**
Option 2 ID : **264330640801**
Option 3 ID : **264330640802**
Option 4 ID : **264330640799**
Status : **Not Answered**
Chosen Option : **--**

Adda247 GET IT ON Google Play

Q.31 Select the most appropriate meaning of the given idiom.
Pull yourself together

Ans
✗ 1. Feel agitated
✗ 2. Encourage the rich
✓ 3. Calm down after an upsetting incident
✗ 4. Discourage the orphans

Question ID : **264330117375**
Option 1 ID : **264330461541**
Option 2 ID : **264330461542**
Option 3 ID : **264330461544**
Option 4 ID : **264330461543**
Status : **Not Answered**
Chosen Option : **--**

Q.32 The following sentence has been divided into parts. One of them may contain an error. Select the part that contains the error from the given options. If you don't find any error, mark 'No error' as your answer.

He are very thirsty. / Give him / a little water to drink.

Ans
✗ 1. Give him
✗ 2. a little water to drink
✓ 3. He are very thirsty
✗ 4. No error

Question ID : **264330120598**
Option 1 ID : **264330472632**
Option 2 ID : **264330472633**
Option 3 ID : **264330472631**
Option 4 ID : **264330472634**
Status : **Answered**
Chosen Option : **3**

Q.33 Select the most appropriate meaning of the underlined idiom.
I did not even listen to him; he was only <u>talking through his hat</u>.

Ans
✗ 1. Talking non-stop
✗ 2. Talking garrulously
✓ 3. Talking nonsense
✗ 4. Talking ignorantly

Question ID : **26433099632**
Option 1 ID : **264330391142**
Option 2 ID : **264330391143**
Option 3 ID : **264330391144**
Option 4 ID : **264330391141**
Status : **Not Answered**
Chosen Option : **--**

Adda247 GET IT ON Google Play

Q.34 **Select the option that can be used as a one-word substitute for the given group of words.**
A person who eats too much

Ans
✔ 1. Glutton
✘ 2. Garrulous
✘ 3. Greedy
✘ 4. Gullible

Question ID : **264330164301**
Option 1 ID : **264330644421**
Option 2 ID : **264330644419**
Option 3 ID : **264330644422**
Option 4 ID : **264330644420**
Status : **Answered**
Chosen Option : **1**

Q.35 **Select the most appropriate ANTONYM of the given word.**
Profane

Ans
✘ 1. Perverse
✘ 2. Immaterial
✔ 3. Divine
✘ 4. Barnyard

Question ID : **264330165263**
Option 1 ID : **264330648145**
Option 2 ID : **264330648144**
Option 3 ID : **264330648143**
Option 4 ID : **264330648146**
Status : **Not Answered**
Chosen Option : **--**

Q.36 **Select the most appropriate option that can substitute the underlined segment in the given sentence.**
Fifty rupees <u>feels</u> too much for such a pen.

Ans
✘ 1. looks
✘ 2. minds
✘ 3. price
✔ 4. seems

Question ID : **26433098972**
Option 1 ID : **264330388538**
Option 2 ID : **264330388539**
Option 3 ID : **264330388540**
Option 4 ID : **264330388537**
Status : **Not Answered**
Chosen Option : **--**

Adda247 GET IT ON Google Play

Q.37 Select the most appropriate ANTONYM of the given word.

Hideous

Ans
✔ 1. Attractive
✘ 2. Restorative
✘ 3. Lament
✘ 4. Healthful

Question ID : **264330163427**
Option 1 ID : **264330640985**
Option 2 ID : **264330640986**
Option 3 ID : **264330640984**
Option 4 ID : **264330640983**
Status : **Not Answered**
Chosen Option : **--**

Q.38 Identify the option that rectifies the underlined spelling error in the given sentence.
<u>Mountainering</u> is now looked upon as the king of sports.

Ans
✘ 1. Mounteineering
✘ 2. Mountainearing
✔ 3. Mountaineering
✘ 4. Mountainouring

Question ID : **264330117253**
Option 1 ID : **264330461070**
Option 2 ID : **264330461072**
Option 3 ID : **264330461069**
Option 4 ID : **264330461071**
Status : **Answered**
Chosen Option : **3**

Q.39 The following sentence has been split into four segments. Identify the segment that contains a grammatical error.
One of their freighters, / a Neptune, / will be leaving/ in two weeks.

Ans
✘ 1. One of their freighters
✘ 2. will be leaving
✘ 3. in two weeks
✔ 4. a Neptune

Question ID : **264330117236**
Option 1 ID : **264330461001**
Option 2 ID : **264330461003**
Option 3 ID : **264330461004**
Option 4 ID : **264330461002**
Status : **Not Answered**
Chosen Option : **--**

Adda247 GET IT ON Google Play

Q.40 Select the INCORRECTLY spelt word.

Ans
✗ 1. Commission
✓ 2. Comutter
✗ 3. Committee
✗ 4. Camouflage

Question ID : **264330123025**
Option 1 ID : **264330482163**
Option 2 ID : **264330482165**
Option 3 ID : **264330482164**
Option 4 ID : **264330482166**
Status : **Answered**
Chosen Option : **2**

Comprehension:

In the following passage some words have been deleted. Read the passage carefully and select the most appropriate option to fill in each blank.
The concept of motivation focuses on explaining what 'moves' behaviour. In fact, the term (1)_____ is derived from the Latin word 'movere', referring to movement of activity. Most of our everyday explanation of (2)_____ is given in terms of motives. Motives also help in making (3)_____ about behaviour. A person will work hard in school, in sports, in business, in music, and in many other situations, if he/she has a very strong need for (4)_____. Hence, motives are the general states that enable us to make predictions about behaviour in many different situations. In other words, motivation is one of the (5)_____ of behaviour. Instincts, drives, needs, goals, and incentives come under the broad cluster of motivation.

SubQuestion No : 41

Q.41 Select the most appropriate option to fill in blank number 1.

Ans
✗ 1. psychology
✗ 2. human behaviour
✗ 3. instinct
✓ 4. motivation

Question ID : **264330163364**
Option 1 ID : **264330640743**
Option 2 ID : **264330640745**
Option 3 ID : **264330640746**
Option 4 ID : **264330640744**
Status : **Answered**
Chosen Option : **4**

Adda247 GET IT ON Google Play

Comprehension:

In the following passage some words have been deleted. Read the passage carefully and select the most appropriate option to fill in each blank.
The concept of motivation focuses on explaining what 'moves' behaviour. In fact, the term (1)_____ is derived from the Latin word 'movere', referring to movement of activity. Most of our everyday explanation of (2)_____ is given in terms of motives. Motives also help in making (3)_____ about behaviour. A person will work hard in school, in sports, in business, in music, and in many other situations, if he/she has a very strong need for (4)_____. Hence, motives are the general states that enable us to make predictions about behaviour in many different situations. In other words, motivation is one of the (5)_____ of behaviour. Instincts, drives, needs, goals, and incentives come under the broad cluster of motivation.

SubQuestion No : 42

Q.42 Select the most appropriate option to fill in blank number 2.

Ans
✔ 1. behaviour
✘ 2. goal
✘ 3. incentive
✘ 4. motivation

Question ID : **264330163365**
Option 1 ID : **264330640750**
Option 2 ID : **264330640749**
Option 3 ID : **264330640747**
Option 4 ID : **264330640748**
Status : **Answered**
Chosen Option : **1**

Comprehension:

In the following passage some words have been deleted. Read the passage carefully and select the most appropriate option to fill in each blank.
The concept of motivation focuses on explaining what 'moves' behaviour. In fact, the term (1)_____ is derived from the Latin word 'movere', referring to movement of activity. Most of our everyday explanation of (2)_____ is given in terms of motives. Motives also help in making (3)_____ about behaviour. A person will work hard in school, in sports, in business, in music, and in many other situations, if he/she has a very strong need for (4)_____. Hence, motives are the general states that enable us to make predictions about behaviour in many different situations. In other words, motivation is one of the (5)_____ of behaviour. Instincts, drives, needs, goals, and incentives come under the broad cluster of motivation.

SubQuestion No : 43

Q.43 Select the most appropriate option to fill in blank number 3.

Ans
✘ 1. clarifications
✔ 2. predictions
✘ 3. directions
✘ 4. decisions

Question ID : **264330163366**
Option 1 ID : **264330640752**
Option 2 ID : **264330640753**
Option 3 ID : **264330640751**
Option 4 ID : **264330640754**
Status : **Answered**
Chosen Option : **4**

Adda247 GET IT ON Google Play

Comprehension:

In the following passage some words have been deleted. Read the passage carefully and select the most appropriate option to fill in each blank.
The concept of motivation focuses on explaining what 'moves' behaviour. In fact, the term (1)_____ is derived from the Latin word 'movere', referring to movement of activity. Most of our everyday explanation of (2)_____ is given in terms of motives. Motives also help in making (3)_____ about behaviour. A person will work hard in school, in sports, in business, in music, and in many other situations, if he/she has a very strong need for (4)_____. Hence, motives are the general states that enable us to make predictions about behaviour in many different situations. In other words, motivation is one of the (5)_____ of behaviour. Instincts, drives, needs, goals, and incentives come under the broad cluster of motivation.

SubQuestion No : 44

Q.44 Select the most appropriate option to fill in blank number 4.

Ans
✔ 1. achievements
✘ 2. motivation
✘ 3. desire
✘ 4. grow

Question ID : **264330163367**
Option 1 ID : **264330640756**
Option 2 ID : **264330640758**
Option 3 ID : **264330640757**
Option 4 ID : **264330640755**
Status : **Answered**
Chosen Option : **1**

Comprehension:

In the following passage some words have been deleted. Read the passage carefully and select the most appropriate option to fill in each blank.
The concept of motivation focuses on explaining what 'moves' behaviour. In fact, the term (1)_____ is derived from the Latin word 'movere', referring to movement of activity. Most of our everyday explanation of (2)_____ is given in terms of motives. Motives also help in making (3)_____ about behaviour. A person will work hard in school, in sports, in business, in music, and in many other situations, if he/she has a very strong need for (4)_____. Hence, motives are the general states that enable us to make predictions about behaviour in many different situations. In other words, motivation is one of the (5)_____ of behaviour. Instincts, drives, needs, goals, and incentives come under the broad cluster of motivation.

SubQuestion No : 45

Q.45 Select the most appropriate option to fill in blank number 5.

Ans
✘ 1. meaning
✘ 2. causes
✘ 3. ways
✔ 4. determinants

Question ID : **264330163368**
Option 1 ID : **264330640761**
Option 2 ID : **264330640759**
Option 3 ID : **264330640762**
Option 4 ID : **264330640760**
Status : **Answered**
Chosen Option : **4**

Adda247 GET IT ON Google Play

Comprehension:

Read the given passage carefully and answer the questions that follow.
The rise of social media has undoubtedly changed the way we communicate with one another. It has connected people from all over the world and provided a platform for voices that were once silenced. However, as with any form of communication, social media has its downsides.
One of the most significant downsides is the spread of misinformation. With the rise of social media, anyone can become a content creator, which means that anyone can share information without fact-checking or considering the consequences. This has led to a proliferation of false information, from conspiracy theories to hoaxes, that can quickly spread and cause harm.
One recent example of this is the COVID-19 pandemic. Social media has played a significant role in the spread of misinformation about the virus and the vaccines. False claims about the safety and effectiveness of the vaccines have caused many people to be hesitant or outright refuse to get vaccinated. This, in turn, has led to the prolongation of the pandemic and the loss of many lives.
The spread of misinformation on social media is not a new phenomenon. In fact, it has been around for centuries. However, the speed and ease with which misinformation can spread on social media have made it a particularly pernicious problem in our modern world.
Throughout history, misinformation has been used to sow discord and manipulate people. For example, during World War II, the Nazi regime used propaganda to spread false information about Jews, Roma, and other targeted groups in order to justify their persecution and ultimately their extermination. Similarly, during the Cold War, both the United States and the Soviet Union used propaganda to demonise one another and sway public opinion.
The difference now is that social media has made it easier than ever to spread false information. A single post or tweet can reach millions of people within seconds, and it can be difficult to counteract the effects of that misinformation once it has spread.
So, what can we do about it? The answer is not simple, but it starts with education. We need to teach people how to think critically, how to fact-check, and how to discern between credible sources and fake news. We also need to hold social media companies accountable for the content on their platforms and ensure that they are doing their part to combat the spread of misinformation.
In short, the rise of social media has given us a powerful tool for communication, but we must use it wisely. We must be vigilant against the spread of misinformation and work together to ensure that the information we consume and share is accurate and reliable.

SubQuestion No : 46

Q.46 What is the ANTONYM of the word 'accurate', " as used in the passage?

Ans
✗ 1. Correct
✓ 2. Inexact
✗ 3. Precise
✗ 4. Reliable

Question ID : **264330165147**
Option 1 ID : **264330647690**
Option 2 ID : **264330647688**
Option 3 ID : **264330647687**
Option 4 ID : **264330647689**
Status : **Answered**
Chosen Option : **1**

Adda247 GET IT ON Google Play

Comprehension:

Read the given passage carefully and answer the questions that follow.
The rise of social media has undoubtedly changed the way we communicate with one another. It has connected people from all over the world and provided a platform for voices that were once silenced. However, as with any form of communication, social media has its downsides.
One of the most significant downsides is the spread of misinformation. With the rise of social media, anyone can become a content creator, which means that anyone can share information without fact-checking or considering the consequences. This has led to a proliferation of false information, from conspiracy theories to hoaxes, that can quickly spread and cause harm.
One recent example of this is the COVID-19 pandemic. Social media has played a significant role in the spread of misinformation about the virus and the vaccines. False claims about the safety and effectiveness of the vaccines have caused many people to be hesitant or outright refuse to get vaccinated. This, in turn, has led to the prolongation of the pandemic and the loss of many lives.
The spread of misinformation on social media is not a new phenomenon. In fact, it has been around for centuries. However, the speed and ease with which misinformation can spread on social media have made it a particularly pernicious problem in our modern world.
Throughout history, misinformation has been used to sow discord and manipulate people. For example, during World War II, the Nazi regime used propaganda to spread false information about Jews, Roma, and other targeted groups in order to justify their persecution and ultimately their extermination. Similarly, during the Cold War, both the United States and the Soviet Union used propaganda to demonise one another and sway public opinion.
The difference now is that social media has made it easier than ever to spread false information. A single post or tweet can reach millions of people within seconds, and it can be difficult to counteract the effects of that misinformation once it has spread.
So, what can we do about it? The answer is not simple, but it starts with education. We need to teach people how to think critically, how to fact-check, and how to discern between credible sources and fake news. We also need to hold social media companies accountable for the content on their platforms and ensure that they are doing their part to combat the spread of misinformation.
In short, the rise of social media has given us a powerful tool for communication, but we must use it wisely. We must be vigilant against the spread of misinformation and work together to ensure that the information we consume and share is accurate and reliable.

SubQuestion No : 47

Q.47 Identify the main theme of the passage.

Ans

✗ 1. The role of education in combating misinformation.

✓ 2. The dangers of spreading false information on social media.

✗ 3. The significance of propaganda and misinformation.

✗ 4. The benefits of social media for communication.

Question ID : **264330165145**
Option 1 ID : **264330647682**
Option 2 ID : **264330647681**
Option 3 ID : **264330647680**
Option 4 ID : **264330647679**
Status : **Answered**
Chosen Option : **1**

Adda247 GET IT ON Google Play

Comprehension:

Read the given passage carefully and answer the questions that follow.
The rise of social media has undoubtedly changed the way we communicate with one another. It has connected people from all over the world and provided a platform for voices that were once silenced. However, as with any form of communication, social media has its downsides.
One of the most significant downsides is the spread of misinformation. With the rise of social media, anyone can become a content creator, which means that anyone can share information without fact-checking or considering the consequences. This has led to a proliferation of false information, from conspiracy theories to hoaxes, that can quickly spread and cause harm.
One recent example of this is the COVID-19 pandemic. Social media has played a significant role in the spread of misinformation about the virus and the vaccines. False claims about the safety and effectiveness of the vaccines have caused many people to be hesitant or outright refuse to get vaccinated. This, in turn, has led to the prolongation of the pandemic and the loss of many lives.
The spread of misinformation on social media is not a new phenomenon. In fact, it has been around for centuries. However, the speed and ease with which misinformation can spread on social media have made it a particularly pernicious problem in our modern world.
Throughout history, misinformation has been used to sow discord and manipulate people. For example, during World War II, the Nazi regime used propaganda to spread false information about Jews, Roma, and other targeted groups in order to justify their persecution and ultimately their extermination. Similarly, during the Cold War, both the United States and the Soviet Union used propaganda to demonise one another and sway public opinion.
The difference now is that social media has made it easier than ever to spread false information. A single post or tweet can reach millions of people within seconds, and it can be difficult to counteract the effects of that misinformation once it has spread.
So, what can we do about it? The answer is not simple, but it starts with education. We need to teach people how to think critically, how to fact-check, and how to discern between credible sources and fake news. We also need to hold social media companies accountable for the content on their platforms and ensure that they are doing their part to combat the spread of misinformation.
In short, the rise of social media has given us a powerful tool for communication, but we must use it wisely. We must be vigilant against the spread of misinformation and work together to ensure that the information we consume and share is accurate and reliable.

SubQuestion No : 48

Q.48 According to the passage, which of the following is NOT a cause of the spread of false information on social media?

Ans
✗ 1. Lack of education and critical thinking skills among social media users.
✗ 2. Inability to discern between credible sources and fake news.
✗ 3. Social media companies' failure to regulate false information on their platforms.
✓ 4. The desire of people to engage in controversial and sensational content.

Question ID : **264330165146**
Option 1 ID : **264330647685**
Option 2 ID : **264330647683**
Option 3 ID : **264330647686**
Option 4 ID : **264330647684**
Status : **Not Answered**
Chosen Option : **--**

Adda247 GET IT ON Google Play

Comprehension:

Read the given passage carefully and answer the questions that follow.
The rise of social media has undoubtedly changed the way we communicate with one another. It has connected people from all over the world and provided a platform for voices that were once silenced. However, as with any form of communication, social media has its downsides.
One of the most significant downsides is the spread of misinformation. With the rise of social media, anyone can become a content creator, which means that anyone can share information without fact-checking or considering the consequences. This has led to a proliferation of false information, from conspiracy theories to hoaxes, that can quickly spread and cause harm.
One recent example of this is the COVID-19 pandemic. Social media has played a significant role in the spread of misinformation about the virus and the vaccines. False claims about the safety and effectiveness of the vaccines have caused many people to be hesitant or outright refuse to get vaccinated. This, in turn, has led to the prolongation of the pandemic and the loss of many lives.
The spread of misinformation on social media is not a new phenomenon. In fact, it has been around for centuries. However, the speed and ease with which misinformation can spread on social media have made it a particularly pernicious problem in our modern world.
Throughout history, misinformation has been used to sow discord and manipulate people. For example, during World War II, the Nazi regime used propaganda to spread false information about Jews, Roma, and other targeted groups in order to justify their persecution and ultimately their extermination. Similarly, during the Cold War, both the United States and the Soviet Union used propaganda to demonise one another and sway public opinion.
The difference now is that social media has made it easier than ever to spread false information. A single post or tweet can reach millions of people within seconds, and it can be difficult to counteract the effects of that misinformation once it has spread.
So, what can we do about it? The answer is not simple, but it starts with education. We need to teach people how to think critically, how to fact-check, and how to discern between credible sources and fake news. We also need to hold social media companies accountable for the content on their platforms and ensure that they are doing their part to combat the spread of misinformation.
In short, the rise of social media has given us a powerful tool for communication, but we must use it wisely. We must be vigilant against the spread of misinformation and work together to ensure that the information we consume and share is accurate and reliable.

SubQuestion No : 49

Q.49 What is the author's opinion of social media in this passage?

Ans

✗ 1. Social media has had a mostly positive impact on society, despite some drawbacks.

✗ 2. Social media is responsible for the spread of false information, but its impact on society is otherwise neutral.

✓ 3. Social media has changed the way we communicate, but has also brought about significant negative consequences.

✗ 4. Social media is a powerful tool for communication that has many benefits.

Question ID : **264330165148**
Option 1 ID : **264330647692**
Option 2 ID : **264330647694**
Option 3 ID : **264330647693**
Option 4 ID : **264330647691**
Status : **Answered**
Chosen Option : **3**

Adda247 GET IT ON Google Play

Comprehension:

Read the given passage carefully and answer the questions that follow.
The rise of social media has undoubtedly changed the way we communicate with one another. It has connected people from all over the world and provided a platform for voices that were once silenced. However, as with any form of communication, social media has its downsides.
One of the most significant downsides is the spread of misinformation. With the rise of social media, anyone can become a content creator, which means that anyone can share information without fact-checking or considering the consequences. This has led to a proliferation of false information, from conspiracy theories to hoaxes, that can quickly spread and cause harm.
One recent example of this is the COVID-19 pandemic. Social media has played a significant role in the spread of misinformation about the virus and the vaccines. False claims about the safety and effectiveness of the vaccines have caused many people to be hesitant or outright refuse to get vaccinated. This, in turn, has led to the prolongation of the pandemic and the loss of many lives.
The spread of misinformation on social media is not a new phenomenon. In fact, it has been around for centuries. However, the speed and ease with which misinformation can spread on social media have made it a particularly pernicious problem in our modern world.
Throughout history, misinformation has been used to sow discord and manipulate people. For example, during World War II, the Nazi regime used propaganda to spread false information about Jews, Roma, and other targeted groups in order to justify their persecution and ultimately their extermination. Similarly, during the Cold War, both the United States and the Soviet Union used propaganda to demonise one another and sway public opinion.
The difference now is that social media has made it easier than ever to spread false information. A single post or tweet can reach millions of people within seconds, and it can be difficult to counteract the effects of that misinformation once it has spread.
So, what can we do about it? The answer is not simple, but it starts with education. We need to teach people how to think critically, how to fact-check, and how to discern between credible sources and fake news. We also need to hold social media companies accountable for the content on their platforms and ensure that they are doing their part to combat the spread of misinformation.
In short, the rise of social media has given us a powerful tool for communication, but we must use it wisely. We must be vigilant against the spread of misinformation and work together to ensure that the information we consume and share is accurate and reliable.

SubQuestion No : 50

Q.50 What is the author's purpose in writing this passage?

Ans

✔ 1. To warn readers of the dangers of spreading false information on social media.

✘ 2. To provide an in-depth analysis of the benefits of social media for communication.

✘ 3. To explain the history of propaganda and misinformation and its impact on society.

✘ 4. To persuade readers to delete their social media accounts.

Question ID : **264330165149**
Option 1 ID : **264330647697**
Option 2 ID : **264330647695**
Option 3 ID : **264330647696**
Option 4 ID : **264330647698**
Status : **Not Answered**
Chosen Option : **--**