SSC
Selection Post

Previous Year Paper
(Matriculation Level)
27 June, 2023 Shift 1

Test Prime

ALL EXAMS, ONE SUBSCRIPTION

70,000+ Mock Tests

Personalised Report Card

Unlimited Re-Attempt

600+ Exam Covered

Previous Year Papers

500% Refund

IBPS

NABARD

INDIAN RAILWAYS

ATTEMPT FREE MOCK NOW

Phase-XI/2023/Selection Posts and Selection Posts/Ladakh/2023

Roll Number	
Candidate Name	
Venue Name	
Exam Date	27/06/2023
Exam Time	9:00 AM - 10:00 AM
Subject	Selection Post Matriculation Level

Section : **General Intelligence**

Q.1 In a code language, 'BANYAN' is written as 'EDQBDQ' and 'LAUNCH' is written as 'ODXQFK'. How will 'STRIKER' be written in that language?

Ans
✔ 1. VWULNHU
✘ 2. SCFIRET
✘ 3. ELBURPT
✘ 4. UNDARSA

Question ID : **26433056264**
Status : **Answered**
Chosen Option : **1**

Q.2 Select the option that indicates the correct arrangement of the given words in a logical and meaningful order.
1. Month
2. Day
3. Year
4. Hour
5. Minute

Ans
✘ 1. 3, 4, 2, 1, 5
✔ 2. 3, 1, 2, 4, 5
✘ 3. 3, 1, 2, 5, 4
✘ 4. 3, 2, 1, 4, 5

Question ID : **264330125997**
Status : **Answered**
Chosen Option : **2**

Q.3 Which of the following numbers will replace the question mark (?) in the given series?
54, 46, 34, 26, 14 , ?

Ans
✘ 1. 5
✘ 2. 7
✔ 3. 6
✘ 4. 8

Question ID : **264330142987**
Status : **Answered**
Chosen Option : **3**

Q.4 Select the option that represents the letters that, when sequentially placed from left to right in the blanks below, will complete the letter series.

M _ O_ _ N O _ _ N _ P M _ O _

Ans
✔ 1. N P M P M O N P
✘ 2. N P O P M O P O
✘ 3. N P M P M P M N
✘ 4. O P M P M O P M

Question ID : **264330142848**
Status : **Answered**
Chosen Option : **1**

Q.5 Select the option that is related to the third word in the same way as the second word is related to the first word. (The words must be considered as meaningful English words and must NOT be related to each other based on the number of letters/number of consonants/vowels in the word)
Omelette : Egg :: Road : ?

Ans
✘ 1. Ore
✘ 2. Latex
✔ 3. Asphalt
✘ 4. Flax

Question ID : **264330142866**
Status : **Answered**
Chosen Option : **3**

Q.6 'A # B' means 'A is the brother of B'.
'A @ B' means 'A is the daughter of B'.
'A & B' means 'A is the husband of B'.
'A % B' means 'A is the wife of B'.
If L @ M % F # Q & P @ N, then how is F related to P?

Ans
✘ 1. Husband
✘ 2. Brother
✔ 3. Husband's brother
✘ 4. Father

Question ID : **264330142900**
Status : **Answered**
Chosen Option : **3**

Q.7 Select the option that represents the correct order of the given words as they would appear in an English dictionary.

1. Devoted
2. Determine
3. Devastating
4. Diaphragm
5. Diagnose
6. Different

Ans
✘ 1. 2, 3, 1, 4, 6, 5
✘ 2. 2, 1, 5, 4, 6, 3
✔ 3. 2, 3, 1, 5, 4, 6
✘ 4. 2, 3, 1, 5, 6, 4

Question ID : **264330142924**
Status : **Answered**
Chosen Option : **3**

Q.8 Three statements are given followed by four conclusions numbered I, II, III and IV. Assuming the statements to be true, even if they seem to be at variance with commonly known facts, decide which of the conclusions logically follow(s) from the statements.

Statements:
Some parrots are pigs.
Some pigs are poles.
All poles are pets.

Conclusions:
I. Some poles are pigs.
II. Some pets are parrots.
III. All the parrots are pets.
IV. Some pets are pigs.

Ans
✗ 1. Only conclusion III follows
✓ 2. Only conclusions I and IV follow
✗ 3. Only conclusion IV follows
✗ 4. Only conclusions I and II follow

Question ID : **264330142957**
Status : **Answered**
Chosen Option : **2**

Q.9 'A # B' means 'A is the wife of B'.
'A @ B' means 'A is the father of B'.
'A % B' means 'A is the sister of B'.
'A & B' means 'A is the daughter of B'.
If A % G & H # B @ Z % M, then how is H related to M?

Ans
✗ 1. Mother-in-law
✗ 2. Daughter
✗ 3. Son
✓ 4. Mother

Question ID : **26433068265**
Status : **Answered**
Chosen Option : **4**

Q.10 Select the option that represents the letters that, when sequentially placed from left to right in the blanks, will complete the letter series.
R M _ G _ M _ _ R _ T G _ M T _

Ans
✓ 1. T R T G M R G
✗ 2. T R G T G M R
✗ 3. T M T G M T G
✗ 4. T R G T M R G

Question ID : **26433056778**
Status : **Answered**
Chosen Option : **1**

Q.11 Select the option that is related to the fourth term in the same way as the first term is related to the second term and the fifth term is related to the sixth term
16 : 36 :: ? : 50 :: 9 : 22

Ans
✓ 1. 23
✗ 2. 34
✗ 3. 22
✗ 4. 31

Question ID : **26433040808**
Status : **Answered**
Chosen Option : **1**

Q.12

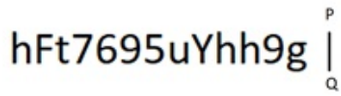

Select the correct mirror image of the given combination when the mirror is placed at 'PQ' as shown below.

Ans

✗ 1. 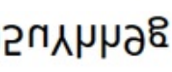

✗ 2. 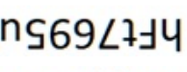

✗ 3. hFt7695uYhh9g

✓ 4. 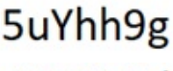

Question ID : **264330143274**
Status : **Answered**
Chosen Option : **4**

Q.13 **Select the option that is related to the fifth term in the same way as the second term is related to the first term and the fourth term is related to the third term.**
VISION : IVISNO :: COLOUR : OCOLRU :: YELLOW : ?

Ans
✗ 1. LEYWOL
✓ 2. EYLLWO
✗ 3. WOLLEY
✗ 4. EYLOLW

Question ID : **264330142844**
Status : **Answered**
Chosen Option : **2**

Q.14 **Select the correct combination of mathematical signs to sequentially replace the * signs and to balance the given equation.**
289 * 121 * 154 * 307 * (34 * 3) * 2

Ans
✗ 1. ÷, −, +, −, ×, =
✗ 2. ×, +, −, =, +, ÷
✓ 3. +, −, =, −, ×, ÷
✗ 4. ÷, +, −, ×, +, =

Question ID : **26433057643**
Status : **Not Answered**
Chosen Option : **--**

Q.15 **Which letter-cluster will replace the question mark (?) and complete the given series?**
CURB, ESPC, ?, IOLE, KMJF

Ans
✓ 1. GQND
✗ 2. HRND
✗ 3. GRND
✗ 4. HQND

Question ID : **264330142914**
Status : **Answered**
Chosen Option : **1**

Q.16 Select the option that is related to the third word in the same way as the second word is related to the first word. (The words must be considered as meaningful English words and must NOT be related to each other based on the number of letters/number of consonants/vowels in the word)

Choreographer : Ballet :: Dramatist : ?

Ans
1. Design
2. Play
3. Composition
4. Movie

Question ID : **264330142864**
Status : **Answered**
Chosen Option : **4**

Q.17

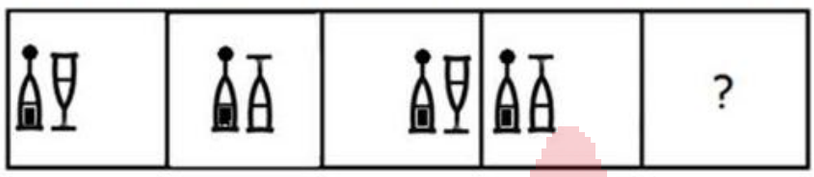

Select the figure that will come next in the following figure series.

Ans

1. 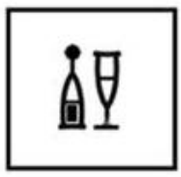

2. 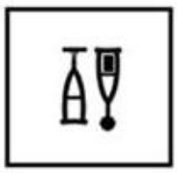

3. 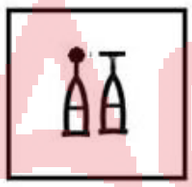

4. 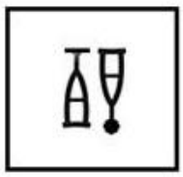

Question ID : **264330143286**
Status : **Answered**
Chosen Option : **1**

Q.18

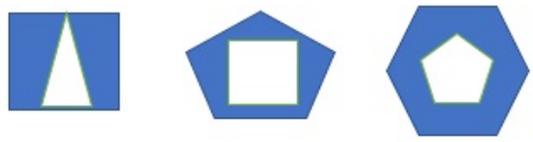

Select the figure that will come next in the following figure series.

Ans

✗ 1.

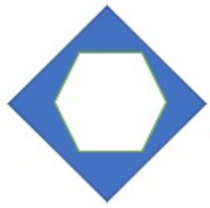

✓ 2.

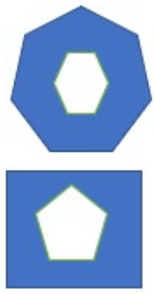

✗ 3.

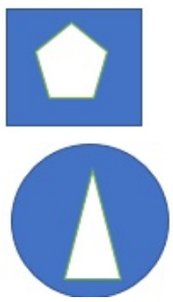

✗ 4.

Question ID : **264330143285**
Status : **Answered**
Chosen Option : **2**

Q.19 **Select the correct combination of mathematical signs to sequentially replace the * signs and to balance the given equation.**
119 * 7 * 63 * 24 * 3 * 8

Ans

✓ 1. ÷, +, –, ×, =

✗ 2. –, +, ÷, ×, =

✗ 3. +, ÷, ×, –, =

✗ 4. +, ÷, –, ×, =

Question ID : **264330142886**
Status : **Answered**
Chosen Option : **1**

Q.20 **Select the option that is related to the fifth term in the same way as the second term is related to the first term and the fourth term is related to the third term.**
INPUT : STOMH :: OUTPUT : STOSTN :: SOLVE : ?

Ans

✓ 1. DUKNR

✗ 2. TPMXF

✗ 3. DUMPT

✗ 4. PTUKD

Question ID : **264330142841**
Status : **Answered**
Chosen Option : **1**

Q.21 Three statements are given followed by three conclusions numbered I, II and III. Assuming the statements to be true, even if they seem to be at variance with commonly known facts, decide which of the conclusions logically follow(s) from the statements.

Statements:
Some cribs are pants.
No crib is a tap.
All pants are shells.

Conclusions:
I. All shells being cribs is a possibility.
II. At least some taps are not cribs.
III. Some pants are not taps.

Ans
✗ 1. Only conclusions I and III follow
✗ 2. Only conclusions II and III follow
✗ 3. Only conclusion I follows
✓ 4. All conclusions I, II and III follow

Question ID : **264330142954**
Status : **Answered**
Chosen Option : **2**

Q.22 Select the option that indicates the correct arrangement of the given words in the order in which they appear in an English dictionary.
1. Bunion
2. Bureau
3. Bundle
4. Bunting
5. Bungle

Ans
✗ 1. 4, 5, 1, 3, 2
✗ 2. 4, 5, 3, 1, 2
✗ 3. 5, 3, 4, 2, 1
✓ 4. 3, 5, 1, 4, 2

Question ID : **264330126643**
Status : **Answered**
Chosen Option : **4**

Q.23 Three statements are given, followed by three conclusions numbered I, II and III. Assuming the statements to be true, even if they seem to be at variance with commonly known facts, decide which of the conclusions logically follow(s) from the statements.

Statements:
All computers are footballs.
Some footballs are round.
Some round are stools.

Conclusions:
I. Some footballs are computers.
II. Some round are footballs.
III. Some stools are round.

Ans
✓ 1. All the conclusions follow
✗ 2. Only conclusions II and III follow
✗ 3. Only conclusions I and II follow
✗ 4. Only conclusions I and III follow

Question ID : **26433092649**
Status : **Answered**
Chosen Option : **1**

Q.24 Three statements are followed by three conclusions numbered I, II and III. You have to consider these statements to be true, even if they seem to be at variance with commonly known facts. Decide which of the given conclusions logically follow(s) from the given statements.

Statements:
Most suits are trousers.
Some shirts are ties.
All suitcases are watches.

Conclusions:
(I) All trousers are suits.
(II) Some shirts are suitcases.
(III) Some shirts are not watches.

Ans
✗ 1. Either conclusion I or conclusion III follows
✓ 2. None of the conclusions follow
✗ 3. Only conclusion II follows
✗ 4. Only conclusion I follows

Question ID : **264330142978**
Status : **Answered**
Chosen Option : **1**

Q.25 Select the combination of letters that when sequentially placed in the blanks of the given series, will complete the series.
G_BAGS_BGSBC_SB_

Ans
✗ 1. DGSB
✗ 2. SCBD
✗ 3. BDSC
✓ 4. SBGD

Question ID : **26433057816**
Status : **Answered**
Chosen Option : **4**

Section : **General Awareness**

Q.1 Which water-soluble vitamin found in various foods, including liver, milk, eggs and fish, helps to keep your body's blood and nerve cells healthy?

Ans
✗ 1. Vitamin C
✓ 2. Vitamin B12
✗ 3. Vitamin E
✗ 4. Vitamin A

Question ID : **264330142714**
Status : **Answered**
Chosen Option : **4**

Q.2 According to the Census of India 2011, which of the following groups of union territories has the highest literacy rate?

Ans
✗ 1. Chandigarh and Andaman & Nicobar
✗ 2. Delhi and Chandigarh
✗ 3. Delhi and Lakshadweep
✓ 4. Lakshadweep and Daman & Diu

Question ID : **264330142800**
Status : **Answered**
Chosen Option : **2**

Q.3 Which of the following classical dance forms is related to the worship of Lord Jagannath?

Ans
✔ 1. Odissi
✘ 2. Kathak
✘ 3. Sattriya
✘ 4. Bharatanatyam

Question ID : **264330141227**
Status : **Answered**
Chosen Option : **1**

Q.4 Who among the following personalities has received both Grammy and Oscar awards?

Ans
✘ 1. Jawed Akhtar
✘ 2. Jagjit Singh
✔ 3. Gulzar
✘ 4. Amitabh Bhattacharya

Question ID : **264330141387**
Status : **Answered**
Chosen Option : **4**

Q.5 Who among the following launched the Virtual Smart Grid Knowledge Centre and Innovation Park in March 2022?

Ans
✘ 1. Giriraj Singh
✘ 2. Kiren Rijiju
✘ 3. Hardeep Singh Puri
✔ 4. Raj Kumar Singh

Question ID : **26433061837**
Status : **Answered**
Chosen Option : **3**

Q.6 Who was the first Sultan of the Delhi Sultanate to start military expeditions into southern India?

Ans
✘ 1. Ghiyasuddin Balban
✔ 2. Alauddin Khalji
✘ 3. Muhammad Tughluq
✘ 4. Shamsuddin Iltutmish

Question ID : **26433089872**
Status : **Answered**
Chosen Option : **2**

Q.7 Which of the following harvest festivals is celebrated in Karnataka in the months of November-December?

Ans
✘ 1. Hampi
✘ 2. Dasara
✔ 3. Huthri
✘ 4. Kambala

Question ID : **264330141230**
Status : **Answered**
Chosen Option : **2**

Q.8 Padma Awardee Sudha Singh is a sports person in which of the following fields?

Ans
✔ 1. Athletics
✘ 2. Shooting
✘ 3. Swimming
✘ 4. Table Tennis

Question ID : **264330142688**
Status : **Answered**
Chosen Option : **1**

Q.9 Who among the following national leaders was called 'Grand Old Man of India' in British India?

Ans
✘ 1. Gopal Krishna Gokhale
✔ 2. Dadabhai Naoroji
✘ 3. Prithvis Chandra Ray
✘ 4. Mahadev Govind Ranade

Question ID : **26433065564**
Status : **Answered**
Chosen Option : **2**

Q.10 Who became only the third Indian to win a singles tennis match at Olympics in July 2021?

Ans
✘ 1. Ramkumar Ramanathan
✔ 2. Sumit Nagal
✘ 3. Mukund Sasikumar
✘ 4. Prajnesh Gunneswaran

Question ID : **264330142687**
Status : **Answered**
Chosen Option : **4**

Q.11 India was named 'Bharat' after the name of the Bharat clan. In which of the following Vedas is this clan first mentioned?

Ans
✘ 1. Atharvaveda
✘ 2. Yajurveda
✘ 3. Samaveda
✔ 4. Rigveda

Question ID : **264330142801**
Status : **Answered**
Chosen Option : **4**

Q.12 The Hoysaleshvara temple was built with which of the following stones by a Hoysala king in 1150?

Ans
✔ 1. Dark Schist Stone
✘ 2. White Marble
✘ 3. Sandstone
✘ 4. Grey Basalt

Question ID : **26433090743**
Status : **Answered**
Chosen Option : **1**

Q.13 Which potassium salt is a mineral supplement used to treat or prevent low levels of potassium in the blood?

Ans
✔ 1. Potassium chloride
✘ 2. Potassium iodide
✘ 3. Potassium citrate
✘ 4. Potassium nitrate

Question ID : **26433055754**
Status : **Answered**
Chosen Option : **2**

Q.14 What is the rank of India in the production of rice globally? (As of year 2020)

Ans
✘ 1. Third
✔ 2. Second
✘ 3. Fourth
✘ 4. First

Question ID : **26433086895**
Status : **Answered**
Chosen Option : **4**

Q.15 Which of the following autobiographies was written by the Indian film actor Balraj Sahni?

Ans
✘ 1. The Act of Life
✘ 2. Main Ek Harfanmaula
✔ 3. Meri Filmi Aatmakatha
✘ 4. I Am Not an Island

Question ID : **264330141402**
Status : **Not Answered**
Chosen Option : **--**

Q.16 Which are the only major rivers of south India that flow into the Arabian sea?

Ans
✘ 1. The Chambal and the Kosi
✘ 2. The Mahanadi and the Brahmaputra
✘ 3. The Krishna and the Cauvery
✔ 4. The Narmada and the Tapti

Question ID : **26433081918**
Status : **Answered**
Chosen Option : **4**

Q.17 What is the basic requirement for an ecosystem to function and sustain?

Ans
✔ 1. Input of solar energy
✘ 2. Soil structure
✘ 3. Organisms
✘ 4. Micro-organisms

Question ID : **26433064762**
Status : **Answered**
Chosen Option : **1**

Q.18 In which of the following years was the first edition of the Thomas Cup, an international men's team championship in badminton organised?

Ans
✔ 1. 1949
✘ 2. 1952
✘ 3. 1955
✘ 4. 1961

Question ID : **26433059364**
Status : **Not Answered**
Chosen Option : **--**

Q.19 Rani Gaidinliu is associated with which of the following movements?

Ans
✔ 1. Heraka
✘ 2. Meira Paibi
✘ 3. Nupi Lan
✘ 4. Nisha Bandh

Question ID : **26433099173**
Status : **Not Attempted and Marked For Review**
Chosen Option : **--**

Q.20 In January 2022, The Union Cabinet, chaired by Prime Minister Narendra Modi, approved the extension of the tenure of the National Commission for Safai Karamcharis (NCSK) for _____ years beyond 31 March 2022.

Ans
✘ 1. five
✘ 2. four
✔ 3. three
✘ 4. two

Question ID : **26433081806**
Status : **Not Attempted and Marked For Review**
Chosen Option : **--**

Q.21 To which state of India did Fathima Beevi, the first woman Supreme Court Judge of India, belong?

Ans
✔ 1. Kerala
✘ 2. Andhra Pradesh
✘ 3. Tamil Nadu
✘ 4. Karnataka

Question ID : **264330113427**
Status : **Answered**
Chosen Option : **3**

Q.22 Ratikant Mohapatra, an awardee of 'Sangeet Natak Akademi Award', is known for which of the following classical dances of India?

Ans
✔ 1. Odissi
✘ 2. Manipuri
✘ 3. Kathak
✘ 4. Kathakali

Question ID : **26433097103**
Status : **Answered**
Chosen Option : **3**

Q.23 As per the 2011 census of India, the male literacy rate in India is _____.

Ans
1. 88.61%
2. 70.55%
3. 64.72%
4. 82.14%

Question ID : **26433089251**
Status : **Answered**
Chosen Option : **4**

Q.24 Which of the following Articles of the Constitution of India defines that the Fundamental Duties are only meant for the Indian Citizens and not for foreigners?

Ans
1. Article 46 B
2. Article 51 A
3. Article 67 A
4. Article 81 C

Question ID : **26433086790**
Status : **Answered**
Chosen Option : **2**

Q.25 Name the instrument that is used by meteorologist to measure the solar radiation from the region of the hemisphere of incidence on a flat surface?

Ans
1. Hygrometer
2. Barometer
3. Pyranometer
4. Anemometer

Question ID : **264330142718**
Status : **Answered**
Chosen Option : **3**

Section : **Quantitative Aptitude**

Q.1 In a circular race along a track of length 3600 m, X and Y run at speeds of 27 km/h and 45 km/h, respectively. Suppose they start at the same time and in the same direction, when will they meet again at the starting point?

Ans
1. 1440 sec
2. 720 sec
3. 2200 sec
4. 1200 sec

Question ID : **26433083092**
Status : **Not Answered**
Chosen Option : **--**

Q.2 Aravind deposited ₹18,500 for 5 years at simple interest. After 5 years, he received ₹4,625 as interest. The annual rate of interest was:

Ans
1. 6%
2. 6.5%
3. 5%
4. 7%

Question ID : **264330142260**
Status : **Answered**
Chosen Option : **3**

Q.3 A grocer sells pulses at a profit of 13% and uses weights which are 24% less than the market weight. The percentage of profit (correct to 2 decimal places) earned by him will be:

Ans
1. 45.56%
2. 37.75%
3. 48.68%
4. 42.35%

Question ID : **26433081473**
Status : **Answered**
Chosen Option : **3**

Q.4 Which of the following numbers is NOT divisible by 72?

Ans
1. 359784
2. 426816
3. 486280
4. 754344

Question ID : **264330142676**
Status : **Not Attempted and Marked For Review**
Chosen Option : **--**

Q.5 The third proportional of 16 and 24 will be _____.

Ans
1. 40
2. 30
3. 36
4. 32

Question ID : **264330142532**
Status : **Answered**
Chosen Option : **3**

Q.6 Class A has 20 students scoring average marks of 75, and class B has 30 students scoring average marks of 60. What is the average of both the classes together?

Ans
1. 64
2. 66
3. 68
4. 62

Question ID : **264330103604**
Status : **Answered**
Chosen Option : **2**

Q.7 A number is first increased by 5% and then it is further increased by 20%. The original number is increased by:

Ans
1. 16%
2. 30%
3. 18%
4. 26%

Question ID : **264330142551**
Status : **Answered**
Chosen Option : **4**

Q.8 Marked price of a TV is listed at ₹24,500. If it's selling price is ₹20,090, then what is the discount percentage?

Ans
1. 22%
2. 18%
3. 20%
4. 15%

Question ID : **264330102755**
Status : **Answered**
Chosen Option : **2**

Q.9 A, B and C can separately complete a work in 20, 25 and 30 days, respectively. If A works on the first day alone, B on second day alone and C on the third day alone, and this sequence goes on further, in how many days will the entire work be finished?

Ans
1. $25\frac{4}{15}$
2. $24\frac{1}{75}$
3. $25\frac{1}{75}$
4. $24\frac{4}{15}$

Question ID : **26433075571**
Status : **Answered**
Chosen Option : **4**

Q.10 The mean weight of 32 students in a school is 50 kg. If the weight of the teacher be included, the mean rises by 500 grams. Find the weight of the teacher.

Ans
1. 63.5 kg
2. 66.5 kg
3. 65.5 kg
4. 64.5 kg

Question ID : **26433058655**
Status : **Answered**
Chosen Option : **1**

Q.11 The internal and external diameters of a hollow hemispherical bowl are 6 cm and 10 cm, respectively. If it is melted and recast into a solid cylinder of diameter 14 cm, what is the height of the cylinder in cm?

Ans
1. 1.1
2. 1.22
3. 1.33
4. 1

Question ID : **26433041645**
Status : **Not Answered**
Chosen Option : **--**

Q.12 Food is available for 27 days for 35 students in a hostel. For how many days will this food be sufficient for 45 students?

Ans
1. 25
2. 22
3. 23
4. 21

Question ID : **26433061084**
Status : **Answered**
Chosen Option : **4**

Q.13 If the cost price is 66% of the selling price, then what is the profit percentage (correct to 2 decimal places)?

Ans
1. 51.52%
2. 50.52%
3. 60.25%
4. 55.62%

Question ID : **264330142239**
Status : **Answered**
Chosen Option : **1**

Q.14 Venkat spends 65% of his income and is able to save ₹1,100 per month. His monthly expenses (correct up to two decimals) are:

Ans
1. ₹2,024.85
2. ₹2,042.85
3. ₹2,402.85
4. ₹2,240.85

Question ID : **26433076372**
Status : **Answered**
Chosen Option : **2**

Q.15 The simple interest earned on ₹7,000 in 2 years at the rate of R% per annum equals to the simple interest earned on ₹5,000 at the rate of 5% per annum in 14 years. The value of R (in percentage) is:

Ans
1. 28%
2. 15%
3. 25%
4. 20%

Question ID : **264330102358**
Status : **Answered**
Chosen Option : **3**

Q.16 Somesh is a shopkeeper who gives two successive discounts on an umbrella marked ₹560. The first discount given is 17%. If the customer Mahesh pays ₹420 for the umbrella, then find the second discount given (correct to two places of decimals).

Ans
1. 4.69%
2. 9.64%
3. 6.49%
4. 6.94%

Question ID : **264330130089**
Status : **Not Answered**
Chosen Option : **--**

Q.17 The sum of two numbers 10373 + 24871 is divisible by:

Ans
1. 7
2. 8
3. 6
4. 13

Question ID : **264330142548**
Status : **Answered**
Chosen Option : **3**

Q.18 The students in three batches of a dance class are in ratio 2 : 3 : 5. If 20 students increase in each batch the ratio changes to 4 : 5 : 7. Find the total number of students in the three batches before the increase.

Ans
1. 120
2. 100
3. 150
4. 80

Question ID : **264330142664**
Status : **Answered**
Chosen Option : **2**

Q.19 If the cost price is 94% of the selling price, then find the profit percentage.

Ans
1. 6.5%
2. 4.6%
3. 6.4%
4. 5.6%

Question ID : **26433076175**
Status : **Answered**
Chosen Option : **3**

Q.20 Find the length of a diagonal of a cuboid whose dimensions are 12 m, 10 m and 8 m. (up to one decimal point)

Ans
1. 18m
2. 16.5m
3. 17m
4. 17.54m

Question ID : **26433075511**
Status : **Answered**
Chosen Option : **2**

Q.21 If 20% of a number is subtracted from a second number and the second number decreases to its 70%, then what is the ratio of the first number to the second number?

Ans
1. 3:2
2. 4:3
3. 2:3
4. 3:4

Question ID : **26433075650**
Status : **Not Answered**
Chosen Option : **--**

Q.22 If $C = \frac{2}{3}$ of D and $D = \frac{3}{8}$ of E, then find the ratio of C : E.

Ans
1. 4:1
2. 1:4
3. 3:4
4. 1:3

Question ID : **264330142554**
Status : **Answered**
Chosen Option : **2**

Q.23 A person covers 48 km at the speed of 8 km/h, 36 km at the speed of 18 km/h and 16 km at the speed of 8 km/h. What is his average speed in covering the whole distance?

Ans
1. 9 km/h
2. 11 km/h
3. 10.5 km/h
4. 10 km/h

Question ID : **264330142262**
Status : **Not Answered**
Chosen Option : **--**

Q.24 An item is bought on a condition that three equal instalments of ₹3,993 are to be paid at a rate of 10% compound interest, compounded annually. The cost of the item is:

Ans
✗ 1. ₹10,000
✗ 2. ₹9,050
✗ 3. ₹9,590
✓ 4. ₹9,930

Question ID : **264330103731**
Status : **Not Answered**
Chosen Option : **--**

Q.25 In Class I, there are 12 students of average age 20 years and in Class II, there are 16 students of average age 23 years. What will be the approximate average age for all the students of these two classes?

Ans
✗ 1. 20.7 years
✗ 2. 1.53 years
✓ 3. 21.7 years
✗ 4. 43 years

Question ID : **26433073121**
Status : **Answered**
Chosen Option : **1**

Section : **English Language**

Q.1 Select the most appropriate meaning of the given idiom.

He brought his servant to book for breaking the beautiful showpiece.

Ans
✓ 1. Scolded his servant
✗ 2. Relieved his servant
✗ 3. Rewarded his servant
✗ 4. Sent his servant away

Question ID : **264330122973**
Status : **Not Answered**
Chosen Option : **--**

Q.2 Select the most appropriate meaning of the given idiom.

Easier said than done

Ans
✓ 1. Not as easy as it appears to be
✗ 2. Not as moderate as it appears to be
✗ 3. Not as restricted as it appears to be
✗ 4. Not as difficult as it appears to be

Question ID : **26433061014**
Status : **Answered**
Chosen Option : **1**

Q.3 Select the correct spelling of the underlined word from the options.

She is the most underated cricketer in the country.

Ans
1. underateed
2. underatted
3. undderated
4. underrated

Question ID : **26433088782**
Status : **Answered**
Chosen Option : **2**

Q.4 Select the option that can be used as a one-word substitute for the underlined group of words in the given sentence.

Adversity always presents opportunities for the examination of one's own conscious thoughts and feelings.

Ans
1. introspection
2. judgement
3. evaluation
4. cognition

Question ID : **26433073850**
Status : **Answered**
Chosen Option : **1**

Q.5 Select the most appropriate synonym of the underlined word in the following sentence.

Biosphere reserves are 'learning places for sustainable development'.

Ans
1. brief
2. maintainable
3. temporary
4. unsuitable

Question ID : **26433059798**
Status : **Answered**
Chosen Option : **2**

Q.6 Select the option that expresses the given sentence in indirect speech.
Aravind said, "My teacher is correcting the answer sheets."

Ans
1. Aravind said his teacher was be corrected the answer sheets.
2. Aravind said that his teacher is being correcting the answer sheets.
3. Aravind said that his teacher was correcting the answer sheets.
4. Aravind said that teacher is corrected the answer sheets.

Question ID : **264330135982**
Status : **Answered**
Chosen Option : **3**

Q.7 Select the option that can be used as a one-word substitute for the given group of words.

The wide variety of shared and different personal and group characteristics among human beings

Ans
✔ 1. Diversity
✘ 2. Viscosity
✘ 3. Community
✘ 4. Intensity

Question ID : **26433060300**
Status : **Answered**
Chosen Option : **3**

Q.8 Select the most appropriate meaning of the given idiom.

To show a clean pair of heels

Ans
✘ 1. To clean shoes fast
✘ 2. Show clean shoes
✘ 3. Show clean feet
✔ 4. To run fast

Question ID : **26433098328**
Status : **Answered**
Chosen Option : **4**

Q.9 Fill in the blank with the most appropriate word that can be used here based on the given context.

We as human beings usually tend to forget that life itself is an accumulated process of _____.

Ans
✔ 1. learning
✘ 2. recalling
✘ 3. remembering
✘ 4. testing

Question ID : **26433059829**
Status : **Answered**
Chosen Option : **1**

Q.10 Parts of the following sentence have been underlined and given as options. Select the option that contains a spelling error.

In the <u>unscientific</u> age or community, there are official <u>repositories</u> of wisdom, such as <u>Egyptian</u> <u>preists</u> and Tibetan Lamas.

Ans
✘ 1. repositories
✘ 2. Egyptian
✘ 3. unscientific
✔ 4. preists

Question ID : **26433088434**
Status : **Answered**
Chosen Option : **1**

Q.11 Select the idiom that gives the most appropriate meaning of the underlined phrase in the following sentence.

'Honesty is the best policy' does not remain valid in the present times of corruption and greed.

Ans
1. Go through thick and thin
2. Put up
3. Keep pace with
4. Hold good

Question ID : **26433086436**
Status : **Answered**
Chosen Option : **1**

Q.12 Select the most appropriate option to fill in the blank.
You must _____ what you cannot cure.

Ans
1. embracing
2. endure
3. state
4. take

Question ID : **26433060056**
Status : **Answered**
Chosen Option : **2**

Q.13 Identify the most appropriate ANTONYM of the underlined word in the given sentence.

Precious stones are expensive because they are not common.

Ans
1. Abundant
2. Rare
3. Natural
4. Extinct

Question ID : **26433060801**
Status : **Answered**
Chosen Option : **2**

Q.14 Choose the correct spelling of the underlined word in the given sentence.

We are going on a hiking expidition.

Ans
1. expedition
2. expedetion
3. exhipidition
4. ixpedition

Question ID : **26433084611**
Status : **Answered**
Chosen Option : **1**

Q.15 Select the option that expresses the given sentence in active voice.
The manager was being scolded by Rushikesh.

Ans
✔ 1. Rushikesh was scolding the manager.
✘ 2. Rushikesh scolded the manager.
✘ 3. Rushikesh has been scolding the manager.
✘ 4. Rushikesh will be scolding the manager.

Question ID : **264330134203**
Status : **Answered**
Chosen Option : **1**

Comprehension:

In the following passage, some words have been deleted. Read the passage carefully and select the most appropriate option to fill in each blank.

Power foods are foods that provide (1) _____ levels of nutrients like fibre, potassium and minerals. With people becoming increasingly health conscious today, a lot of fitness trainers encourage their clients to include these foods in their daily diet to (2) _____ muscle development. There are various ways of incorporating power foods in your daily diet. Of course, the key to enjoying power foods is proper preparation of these foods, the (3) _____ of season-fresh foods and identifying your choice of flavour among power foods.
Some of the recommended power food combinations are those that are prepared in our kitchens on a regular basis. Take for instance, the combination of chickpeas and onions. This combination is a powerful source of iron which is required by the body to transport oxygen to its various parts. Iron (4) _____ can lead to anaemia, fatigue, brain fog and tiredness. A study by the Journal of Agricultural and Food Chemistry says that sulphur compounds in onion and garlic help in the absorption of iron and zinc from chickpeas. The combination is a hit with teenagers who need to be (5) _____ about getting iron in their diet. A quick way to prepare this power food is to make a chickpea salad with chopped onions, chaat masala and cilantro.

SubQuestion No : 16

Q.16 Select the most appropriate option to fill in blank number 1.

Ans
✘ 1. thriving
✔ 2. rich
✘ 3. flourishing
✘ 4. prosperous

Question ID : **26433072017**
Status : **Answered**
Chosen Option : **2**

Comprehension:

In the following passage, some words have been deleted. Read the passage carefully and select the most appropriate option to fill in each blank.

Power foods are foods that provide (1) _____ levels of nutrients like fibre, potassium and minerals. With people becoming increasingly health conscious today, a lot of fitness trainers encourage their clients to include these foods in their daily diet to (2) _____ muscle development. There are various ways of incorporating power foods in your daily diet. Of course, the key to enjoying power foods is proper preparation of these foods, the (3) _____ of season-fresh foods and identifying your choice of flavour among power foods.
Some of the recommended power food combinations are those that are prepared in our kitchens on a regular basis. Take for instance, the combination of chickpeas and onions. This combination is a powerful source of iron which is required by the body to transport oxygen to its various parts. Iron (4) _____ can lead to anaemia, fatigue, brain fog and tiredness. A study by the Journal of Agricultural and Food Chemistry says that sulphur compounds in onion and garlic help in the absorption of iron and zinc from chickpeas. The combination is a hit with teenagers who need to be (5) _____ about getting iron in their diet. A quick way to prepare this power food is to make a chickpea salad with chopped onions, chaat masala and cilantro.

SubQuestion No : 17

Q.17 Select the most appropriate option to fill in blank number 2.

Ans
✗ 1. spike
✗ 2. magnify
✗ 3. intensify
✓ 4. increase

Question ID : **26433072018**
Status : **Answered**
Chosen Option : **4**

Comprehension:

In the following passage, some words have been deleted. Read the passage carefully and select the most appropriate option to fill in each blank.

Power foods are foods that provide (1) _____ levels of nutrients like fibre, potassium and minerals. With people becoming increasingly health conscious today, a lot of fitness trainers encourage their clients to include these foods in their daily diet to (2) _____ muscle development. There are various ways of incorporating power foods in your daily diet. Of course, the key to enjoying power foods is proper preparation of these foods, the (3) _____ of season-fresh foods and identifying your choice of flavour among power foods.
Some of the recommended power food combinations are those that are prepared in our kitchens on a regular basis. Take for instance, the combination of chickpeas and onions. This combination is a powerful source of iron which is required by the body to transport oxygen to its various parts. Iron (4) _____ can lead to anaemia, fatigue, brain fog and tiredness. A study by the Journal of Agricultural and Food Chemistry says that sulphur compounds in onion and garlic help in the absorption of iron and zinc from chickpeas. The combination is a hit with teenagers who need to be (5) _____ about getting iron in their diet. A quick way to prepare this power food is to make a chickpea salad with chopped onions, chaat masala and cilantro.

SubQuestion No : 18

Q.18 Select the most appropriate option to fill in blank number 3.

Ans
✗ 1. wield
✗ 2. apply
✗ 3. handle
✓ 4. use

Question ID : **26433072019**
Status : **Answered**
Chosen Option : **1**

Comprehension:

In the following passage, some words have been deleted. Read the passage carefully and select the most appropriate option to fill in each blank.

Power foods are foods that provide (1) _____ levels of nutrients like fibre, potassium and minerals. With people becoming increasingly health conscious today, a lot of fitness trainers encourage their clients to include these foods in their daily diet to (2) _____ muscle development. There are various ways of incorporating power foods in your daily diet. Of course, the key to enjoying power foods is proper preparation of these foods, the (3) _____ of season-fresh foods and identifying your choice of flavour among power foods.
Some of the recommended power food combinations are those that are prepared in our kitchens on a regular basis. Take for instance, the combination of chickpeas and onions. This combination is a powerful source of iron which is required by the body to transport oxygen to its various parts. Iron (4) _____ can lead to anaemia, fatigue, brain fog and tiredness. A study by the Journal of Agricultural and Food Chemistry says that sulphur compounds in onion and garlic help in the absorption of iron and zinc from chickpeas. The combination is a hit with teenagers who need to be (5) _____ about getting iron in their diet. A quick way to prepare this power food is to make a chickpea salad with chopped onions, chaat masala and cilantro.

SubQuestion No : 19

Q.19 Select the most appropriate option to fill in blank number 4.

Ans
✔ 1. deficiency
✘ 2. inadequacy
✘ 3. lack
✘ 4. drought

Question ID : **26433072020**
Status : **Answered**
Chosen Option : **1**

Comprehension:

In the following passage, some words have been deleted. Read the passage carefully and select the most appropriate option to fill in each blank.

Power foods are foods that provide (1) _____ levels of nutrients like fibre, potassium and minerals. With people becoming increasingly health conscious today, a lot of fitness trainers encourage their clients to include these foods in their daily diet to (2) _____ muscle development. There are various ways of incorporating power foods in your daily diet. Of course, the key to enjoying power foods is proper preparation of these foods, the (3) _____ of season-fresh foods and identifying your choice of flavour among power foods.
Some of the recommended power food combinations are those that are prepared in our kitchens on a regular basis. Take for instance, the combination of chickpeas and onions. This combination is a powerful source of iron which is required by the body to transport oxygen to its various parts. Iron (4) _____ can lead to anaemia, fatigue, brain fog and tiredness. A study by the Journal of Agricultural and Food Chemistry says that sulphur compounds in onion and garlic help in the absorption of iron and zinc from chickpeas. The combination is a hit with teenagers who need to be (5) _____ about getting iron in their diet. A quick way to prepare this power food is to make a chickpea salad with chopped onions, chaat masala and cilantro.

SubQuestion No : 20

Q.20 Select the most appropriate option to fill in blank number 5.

Ans
✘ 1. vibrant
✔ 2. diligent
✘ 3. swamped
✘ 4. immersed

Question ID : **26433072021**
Status : **Answered**
Chosen Option : **1**

Comprehension:

Read the given passage and answer the questions that follow.

"For me, trees have always been the most penetrating preachers. I revere them when they live in tribes and families, in forests and groves. And even more I revere them when they stand alone. They are like lonely persons. Not like hermits who have stolen away out of some weakness, but like great, solitary men, like Beethoven and Nietzsche. In their highest boughs the world rustles, their roots rest in infinity; but they do not lose themselves there, they struggle with all the force of their lives for one thing only: to fulfil themselves according to their own laws, to build up their own form, to represent themselves. Nothing is holier, nothing is more exemplary than a beautiful, strong tree. When a tree is cut down and reveals its naked death-wound to the sun, one can read its whole history in the luminous, inscribed disk of its trunk: in the rings of its years, its scars, all the struggle, all the suffering, all the sickness, all the happiness and prosperity stand truly written, the narrow years and the luxurious years, the attacks withstood, the storms endured. And every young farm-boy knows that the hardest and noblest wood has the narrowest rings, that high on the mountains and in continuing danger the most indestructible, the strongest, the ideal trees grow."

SubQuestion No : 21

Q.21 Where can one read the complete history of a tree?

Ans
- ✗ 1. On its leaves in sunny days
- ✗ 2. On its branches when it is full-grown
- ✗ 3. On its skin when it is counted
- ✓ 4. On its trunk when it is cut down

Question ID : **26433076129**
Status : **Answered**
Chosen Option : **1**

Comprehension:

Read the given passage and answer the questions that follow.

"For me, trees have always been the most penetrating preachers. I revere them when they live in tribes and families, in forests and groves. And even more I revere them when they stand alone. They are like lonely persons. Not like hermits who have stolen away out of some weakness, but like great, solitary men, like Beethoven and Nietzsche. In their highest boughs the world rustles, their roots rest in infinity; but they do not lose themselves there, they struggle with all the force of their lives for one thing only: to fulfil themselves according to their own laws, to build up their own form, to represent themselves. Nothing is holier, nothing is more exemplary than a beautiful, strong tree. When a tree is cut down and reveals its naked death-wound to the sun, one can read its whole history in the luminous, inscribed disk of its trunk: in the rings of its years, its scars, all the struggle, all the suffering, all the sickness, all the happiness and prosperity stand truly written, the narrow years and the luxurious years, the attacks withstood, the storms endured. And every young farm-boy knows that the hardest and noblest wood has the narrowest rings, that high on the mountains and in continuing danger the most indestructible, the strongest, the ideal trees grow."

SubQuestion No : 22

Q.22 Where does the world rustle, according to the given passage?

Ans
- ✗ 1. Around the trunk of trees
- ✗ 2. Over the forest in the sunny days
- ✓ 3. In the highest boughs of trees
- ✗ 4. In the deepest roots of trees

Question ID : **26433076128**
Status : **Not Answered**
Chosen Option : **--**

Comprehension:

Read the given passage and answer the questions that follow.

"For me, trees have always been the most penetrating preachers. I revere them when they live in tribes and families, in forests and groves. And even more I revere them when they stand alone. They are like lonely persons. Not like hermits who have stolen away out of some weakness, but like great, solitary men, like Beethoven and Nietzsche. In their highest boughs the world rustles, their roots rest in infinity; but they do not lose themselves there, they struggle with all the force of their lives for one thing only: to fulfil themselves according to their own laws, to build up their own form, to represent themselves. Nothing is holier, nothing is more exemplary than a beautiful, strong tree. When a tree is cut down and reveals its naked death-wound to the sun, one can read its whole history in the luminous, inscribed disk of its trunk: in the rings of its years, its scars, all the struggle, all the suffering, all the sickness, all the happiness and prosperity stand truly written, the narrow years and the luxurious years, the attacks withstood, the storms endured. And every young farm-boy knows that the hardest and noblest wood has the narrowest rings, that high on the mountains and in continuing danger the most indestructible, the strongest, the ideal trees grow."

SubQuestion No : 23

Q.23 Select the most suitable word given in the passage that means 'very good and perfect'.

Ans

✗ 1. Holier

✗ 2. Penetrating

✗ 3. Luminous

✓ 4. Exemplary

Question ID : **26433076130**
Status : **Not Answered**
Chosen Option : **--**

Comprehension:

Read the given passage and answer the questions that follow.

"For me, trees have always been the most penetrating preachers. I revere them when they live in tribes and families, in forests and groves. And even more I revere them when they stand alone. They are like lonely persons. Not like hermits who have stolen away out of some weakness, but like great, solitary men, like Beethoven and Nietzsche. In their highest boughs the world rustles, their roots rest in infinity; but they do not lose themselves there, they struggle with all the force of their lives for one thing only: to fulfil themselves according to their own laws, to build up their own form, to represent themselves. Nothing is holier, nothing is more exemplary than a beautiful, strong tree. When a tree is cut down and reveals its naked death-wound to the sun, one can read its whole history in the luminous, inscribed disk of its trunk: in the rings of its years, its scars, all the struggle, all the suffering, all the sickness, all the happiness and prosperity stand truly written, the narrow years and the luxurious years, the attacks withstood, the storms endured. And every young farm-boy knows that the hardest and noblest wood has the narrowest rings, that high on the mountains and in continuing danger the most indestructible, the strongest, the ideal trees grow."

SubQuestion No : 24

Q.24 Which of the following labels is most appropriate for the author of the given passage?

Ans

✗ 1. Arrogant theorist

✗ 2. Nostalgic dreamer

✓ 3. Environment enthusiast

✗ 4. Social activist

Question ID : **26433076132**
Status : **Not Answered**
Chosen Option : **--**

Comprehension:

Read the given passage and answer the questions that follow.

"For me, trees have always been the most penetrating preachers. I revere them when they live in tribes and families, in forests and groves. And even more I revere them when they stand alone. They are like lonely persons. Not like hermits who have stolen away out of some weakness, but like great, solitary men, like Beethoven and Nietzsche. In their highest boughs the world rustles, their roots rest in infinity; but they do not lose themselves there, they struggle with all the force of their lives for one thing only: to fulfil themselves according to their own laws, to build up their own form, to represent themselves. Nothing is holier, nothing is more exemplary than a beautiful, strong tree. When a tree is cut down and reveals its naked death-wound to the sun, one can read its whole history in the luminous, inscribed disk of its trunk: in the rings of its years, its scars, all the struggle, all the suffering, all the sickness, all the happiness and prosperity stand truly written, the narrow years and the luxurious years, the attacks withstood, the storms endured. And every young farm-boy knows that the hardest and noblest wood has the narrowest rings, that high on the mountains and in continuing danger the most indestructible, the strongest, the ideal trees grow."

SubQuestion No : 25

Q.25 What is the tone of the speaker?

Ans

✔ 1. Emotional

✘ 2. Apathetic

✘ 3. Vituperative

✘ 4. Sarcastic

Question ID : **26433076131**
Status : **Not Answered**
Chosen Option : **--**