Quiz Date: 26th June 2020

Direction (1-3): Study the following information carefully and answer the questions given below:
A is 10m North of B. C is 12m West of D. E is 5m South of F. B is 8m East of D. F is 10m West of A. G is 5m North of C.

Q1. What is the direction of G with respect to E?
(a) West
(b) East
(c) North-east
(d) North
(e) None of these

Q2. What is the shortest distance between D and G?
(a) 10m
(b) 11m
(c) 12m
(d) 13m
(e) None of these

Q3. If H is in the exactly between C and D then, H is in which direction with respect to F?
(a) North
(b) South
(c) South-east
(d) South-west
(e) None of these

Directions (4-6): Study the following information carefully and answer the questions given below:
Point Q is 20m to the North of Point P. Point Q is 10m to the west of Point R. Point R is 10m to the North of Point S. Point T is 10m to the East of Point S. Point U is 10m to the South of Point T.

Q4.In which direction is Point P with respect to Point U?
(a) North
(b) North West
(c) West
(d) South East
(e) None of these

Q5.What is the total distance from the point P to Point T?
(a) 40m
(b) 50m
(c) 60m
(d) 70m

(e) None of these

Q6. If Point X is 10m to the South of Point S then in which direction is point U with respect to Point X?
(a) North
(b) West
(c) East
(d) South East
(e) None of these

Directions (7-9): Study the following information carefully and answer the questions given below:
Point S is 10m in East direction from point O. Point Q is 10m in North direction from point O. Point U is 10m in South direction from point O. Point P is 10m in West direction from point O. Point R is 10m in North-East direction from point O. Point T is 10m in South-East direction from point O.

Q7.In which direction is point R with respect to Point P?
(a) North East
(b) North
(c) South
(d) East
(e) None of these

Q8. What is the shortest distance between point U and Point S?
(a) 10
(b) $20\sqrt{2}$
(c) $10\sqrt{2}$
(d) 20
(e) None of these

Q9. In which direction is point Q with respect to point T?
(a) North East
(b) North
(c) East
(d) North West
(e) None of these

Direction (10-12): Study the following information carefully and answer the questions given below:
Point A is 10m west of Point B. Point C is 10m to the north of Point B. Point D is 5m to the east of Point C. Point E is 5m to the north of Point D. Point F is 15m to the west of Point E. Point G is 5m to the south of Point F. Point H is 5m to west of Point G.

Q10. In which direction is E with respect to A?
(a) West

(b) East
(c) North-east
(d) North
(e) None of these

Q11. What is the shortest distance between C and E?
(a) 10m
(b) 5m
(c) 11m
(d) $5\sqrt{2}$m
(e) None of these

Q12. If Point Z is exactly in between E and F then, D is in which direction with respect to Z?
(a) North
(b) South
(c) South-east
(d) South-west
(e) None of these

Directions (13-15): Study the following information carefully and answer the questions given below:
Three persons i.e. P, Q and R starts their journey from point O. P walks 10m in the East direction then turns to his left and walks for 10m. Q walks 10m in the West direction then turns to his left and walks for 10m. R walks 10m in the South direction then turns to his left and walks for 10m.

Q13. R is in which direction with respect to P now?
(a) North East
(b) North
(c) South
(d) East
(e) None of these

Q14. What is the shortest distance between Q and P?
(a) 10m
(b) $20\sqrt{2}$ m
(c) $10\sqrt{2}$m
(d) 20m
(e) None of these

Q15.

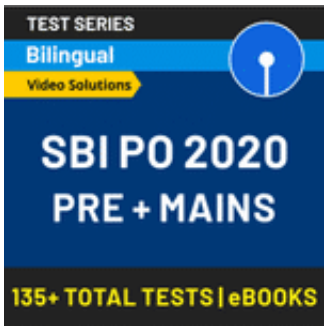

In which direction is Q with respect to R?
(a) North East
(b) North
(c) West
(d) North West

(e) None of these

Solutions

Solutions (1-3):

S1. Ans. (a)

Sol.

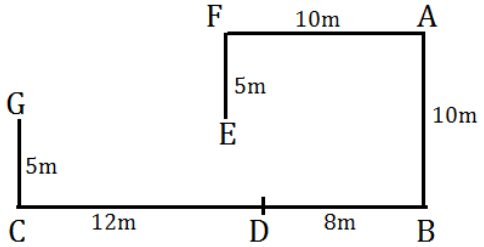

S2. Ans. (d)

Sol.

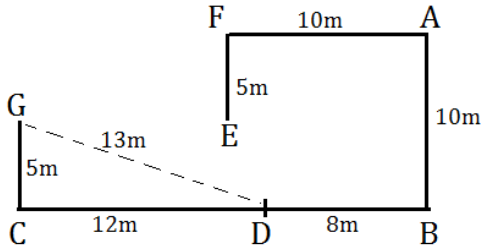

S3. Ans. (d)

Sol.

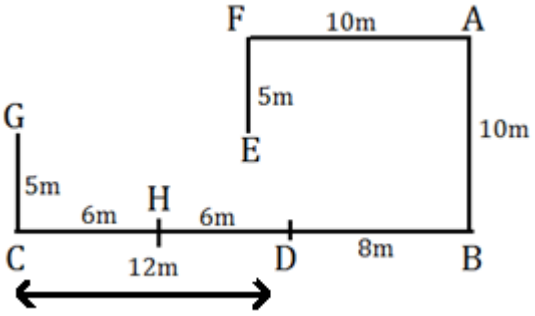

Solutions (4-6):

S4. Ans. (c)

Sol.

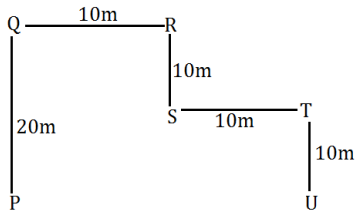

S5. Ans. (b)
Sol.

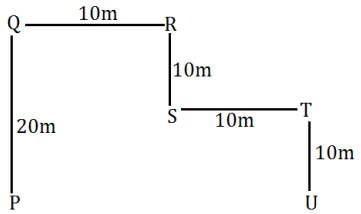

S6. Ans. (c)
Sol.

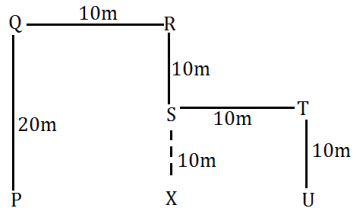

Solutions (7-9):

S7. Ans. (a)

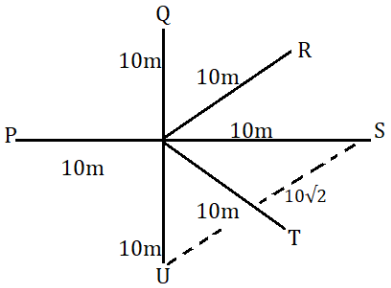

Sol.

S8. Ans. (c)
Sol.

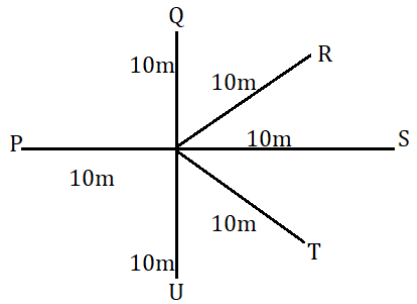

S9. Ans. (d)
Sol.

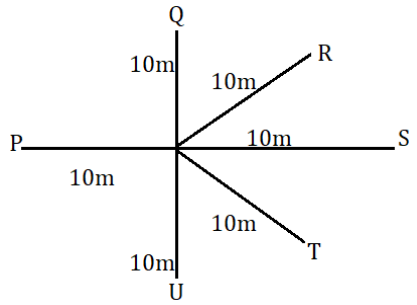

Solutions (10-12)

S10. Ans. (c)
Sol.

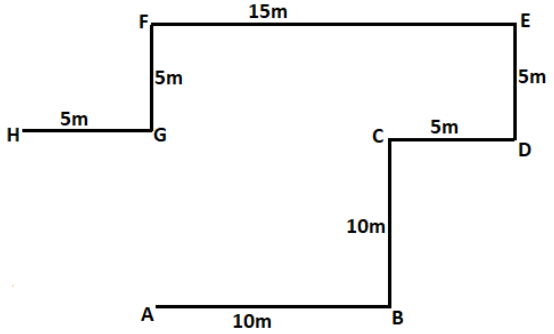

S11. Ans. (d)

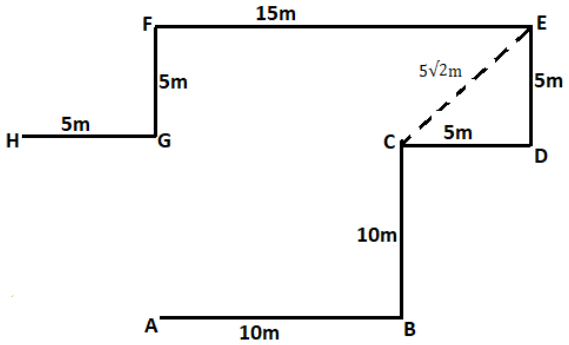

Sol:
S12. Ans. (c)

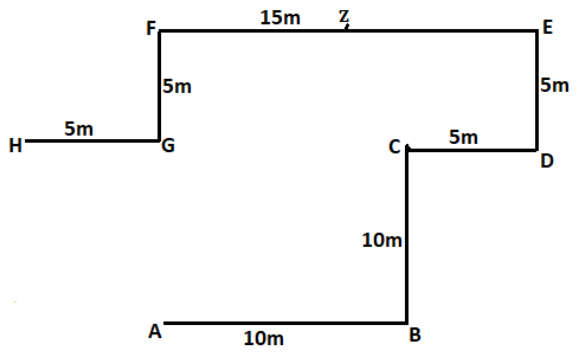

Sol:
Solution (13-15):

S13. Ans. (c)
Sol.

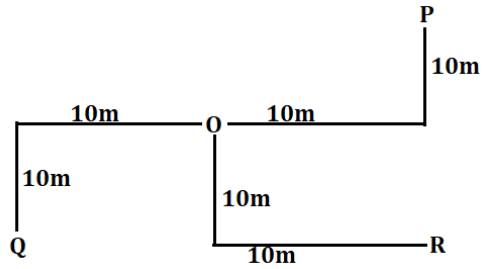

S14. Ans. (b)

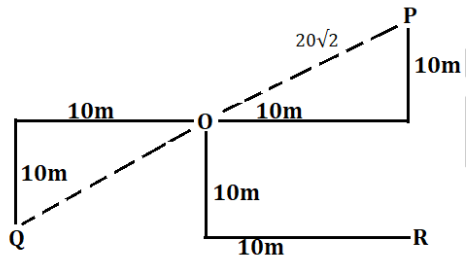

Sol.

S15. Ans. (c)
Sol.

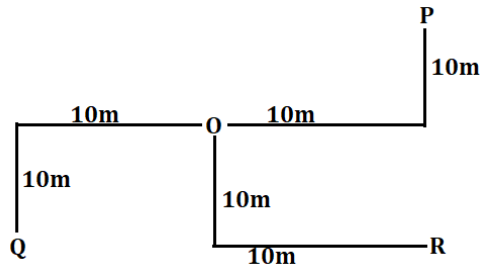

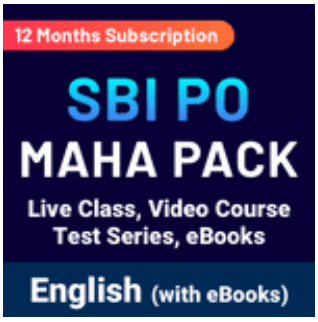

For any Banking/Insurance exam Assistance, Give a Missed call @ 01141183264